図形の回転問題Ｂ（９ます）

お手本と同じように図を矢印の方向に回転させます。
それぞれどのようになりますか？ 正しいものに〇をつけましょう。

－ お手本 －

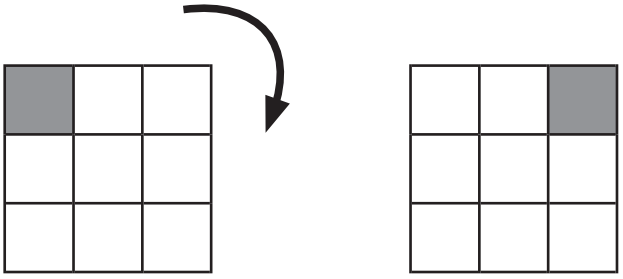

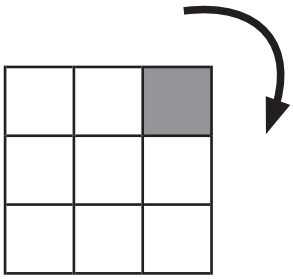

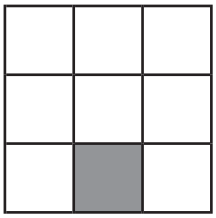

（　　）

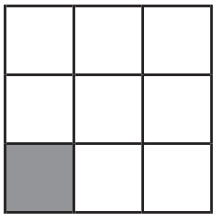

（　　）

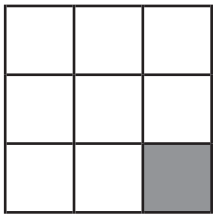

（　　）

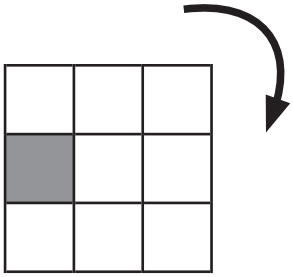

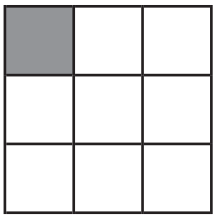

（　　）

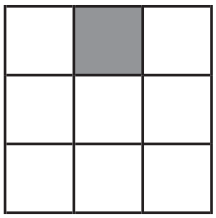

（　　）

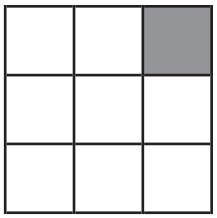

（　　）

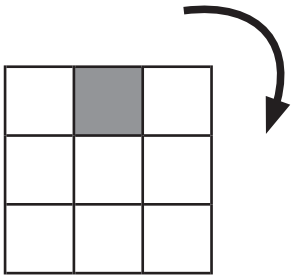

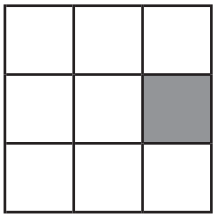

（　　）

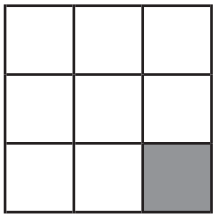

（　　）

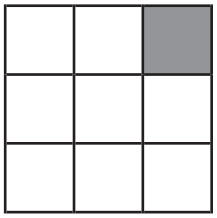

（　　）