月　　日

引き算

さくらんぼ計算（繰り下がりのある引き算）B

次の計算をしましょう。

① 15 − 9 ＝ □

② 11 − 8 ＝ □

③ 12 − 8 ＝ □

④ 14 − 7 ＝ □

⑤ 13 − 7 ＝ □

⑥ 14 − 9 ＝ □

⑦ 11 − 9 ＝ □

⑧ 11 − 7 ＝ □

⑨ 11 − 4 ＝ □

⑩ 14 − 5 ＝ □