月　　日

引き算　さくらんぼ計算（繰り下がりのある引き算）B

次の計算をしましょう。

① 11 − 5 ＝ □

② 13 − 9 ＝ □

③ 15 − 8 ＝ □

④ 12 − 8 ＝ □

⑤ 14 − 7 ＝ □

⑥ 12 − 8 ＝ □

⑦ 11 − 4 ＝ □

⑧ 15 − 8 ＝ □

⑨ 12 − 6 ＝ □

⑩ 17 − 8 ＝ □