月　　日

引き算　さくらんぼ計算（繰り下がりのある引き算）B

次の計算をしましょう。

① 17 − 9 ＝ □

② 15 − 9 ＝ □

③ 11 − 8 ＝ □

④ 16 − 8 ＝ □

⑤ 13 − 9 ＝ □

⑥ 13 − 7 ＝ □

⑦ 13 − 9 ＝ □

⑧ 16 − 7 ＝ □

⑨ 12 − 8 ＝ □

⑩ 17 − 8 ＝ □