月　　日

引き算　さくらんぼ計算（繰り下がりのある引き算）A

次の計算をしましょう。

① 13 − 7 ＝ □

② 13 − 6 ＝ □

③ 17 − 9 ＝ □

④ 12 − 5 ＝ □

⑤ 12 − 5 ＝ □

⑥ 11 − 4 ＝ □

⑦ 11 − 2 ＝ □

⑧ 11 − 7 ＝ □

⑨ 11 − 3 ＝ □

⑩ 16 − 7 ＝ □