






ひ ざん  
引き算

くろまる かぞ ひ ざん  
黒丸を数えて引き算 (STEP1)

くろまる かず かぞ けいざん  
黒丸の数を数えながら計算しましょう。

問1

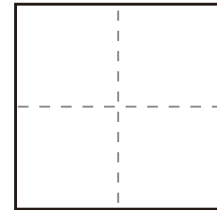
				
				

4







—

|

=



問2

5

—

|

=

