○○時の時計を見つけよう【AI】

問題と同じ時間の時計を見つけて（　）に○をつけましょう。

① 1時の時計を見つけよう

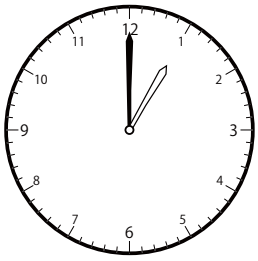

（　　）

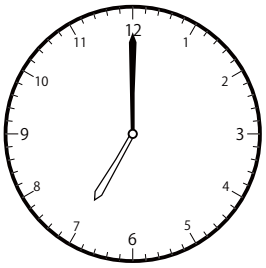

（　　）

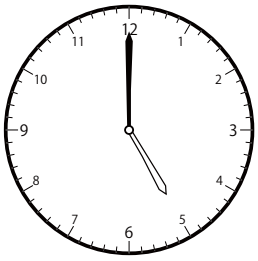

（　　）

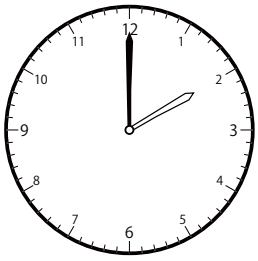

（　　）

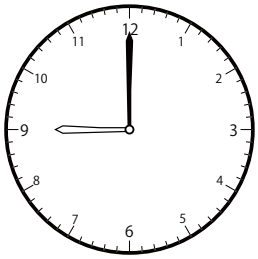

（　　）

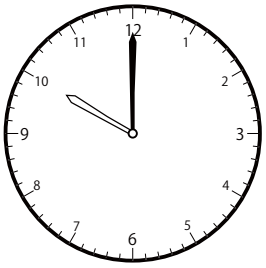

（　　）

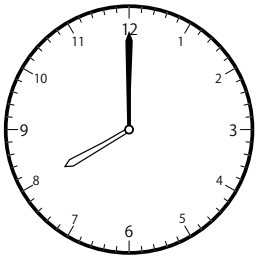

（　　）

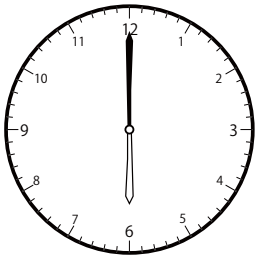

（　　）

② 2時の時計を見つけよう

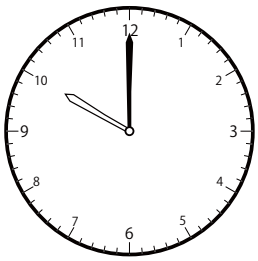

（　　）

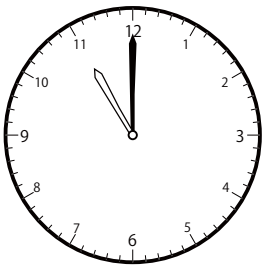

（　　）

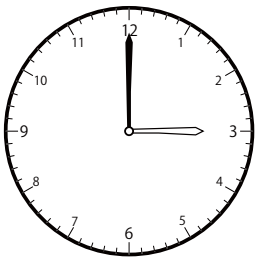

（　　）

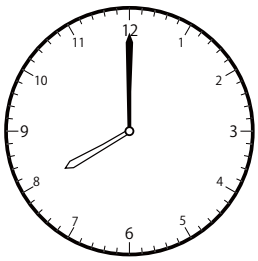

（　　）

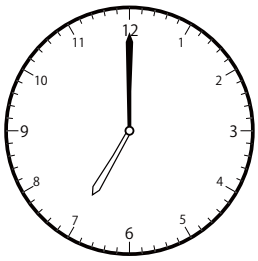

（　　）

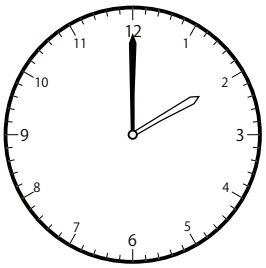

（　　）

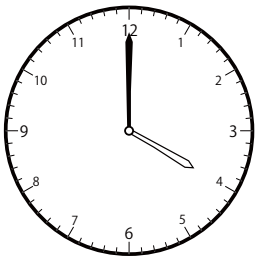

（　　）

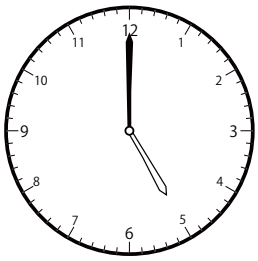

（　　）

○○時の時計を見つけよう【AI】

問題と同じ時間の時計を見つけて（　）に○をつけましょう。

① 3時の時計を見つけよう

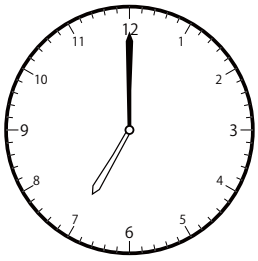
（　　）

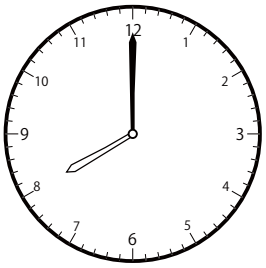
（　　）

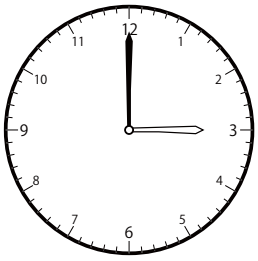
（　　）

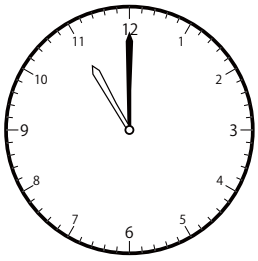
（　　）

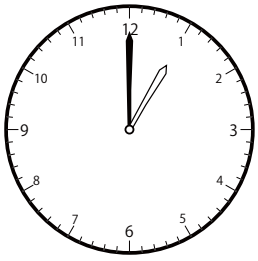
（　　）

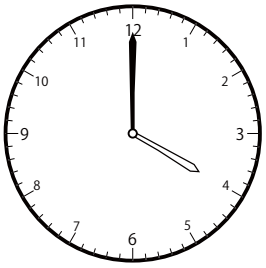
（　　）

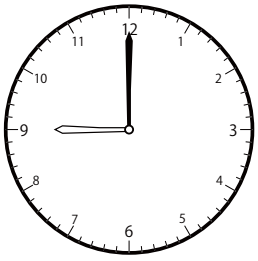
（　　）

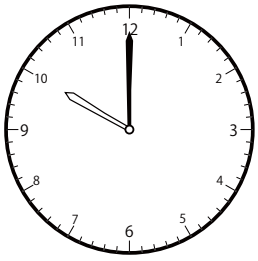
（　　）

② 4時の時計を見つけよう

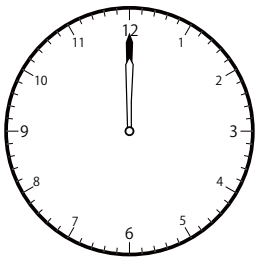
（　　）

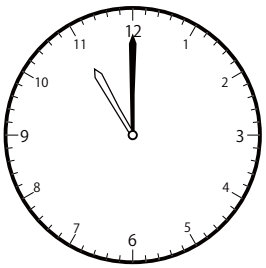
（　　）

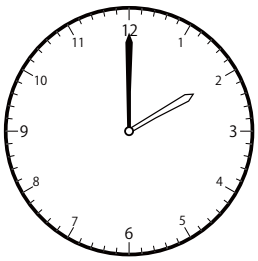
（　　）

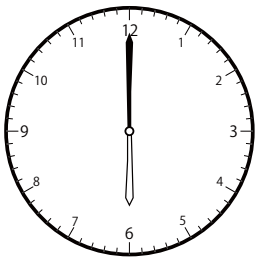
（　　）

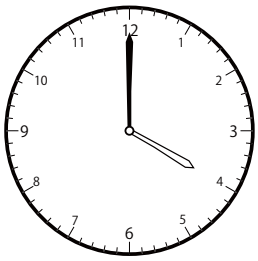
（　　）

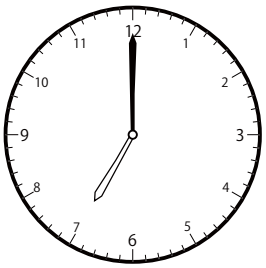
（　　）

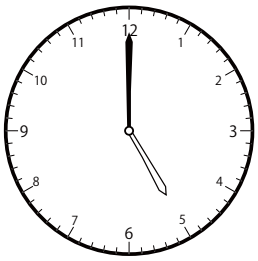
（　　）

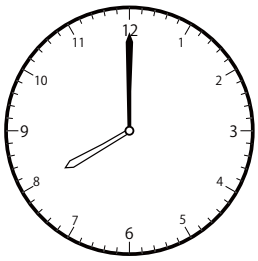
（　　）

○○時の時計を見つけよう【AI】

問題と同じ時間の時計を見つけて（　）に○をつけましょう。

① 5時の時計を見つけよう

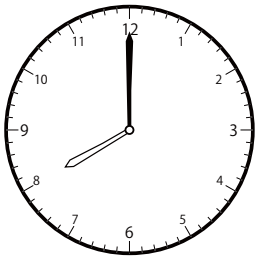
（　　）

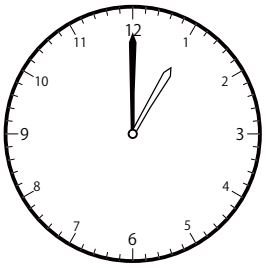
（　　）

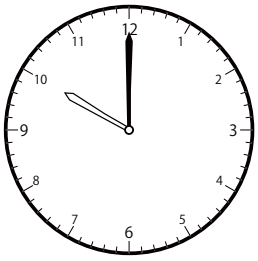
（　　）

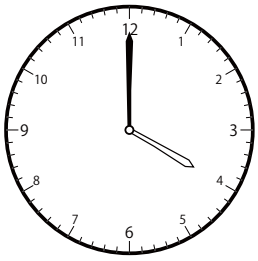
（　　）

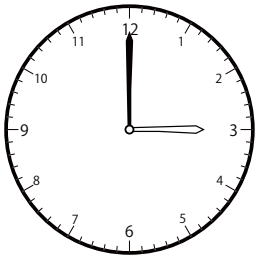
（　　）

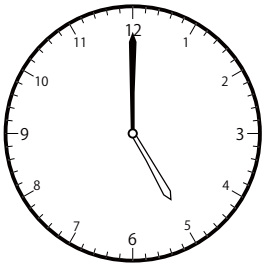
（　　）

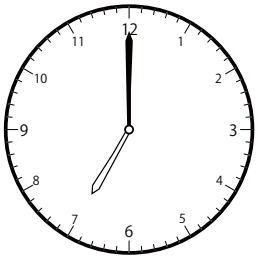
（　　）

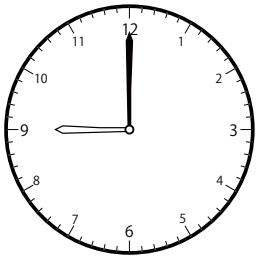
（　　）

② 6時の時計を見つけよう

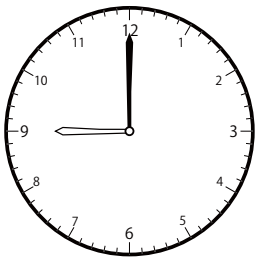
（　　）

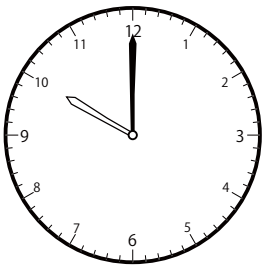
（　　）

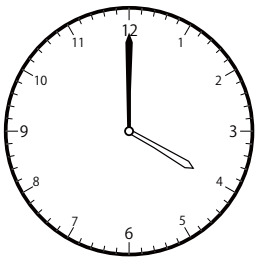
（　　）

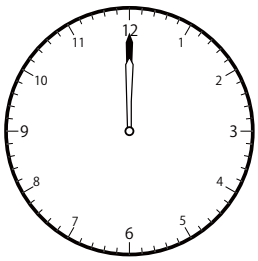
（　　）

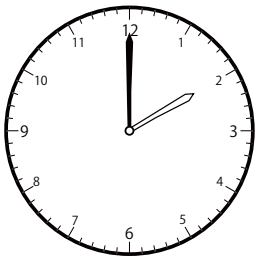
（　　）

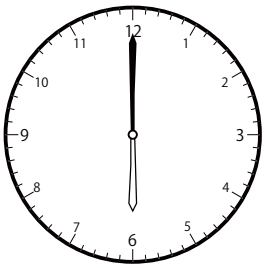
（　　）

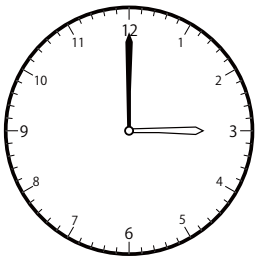
（　　）

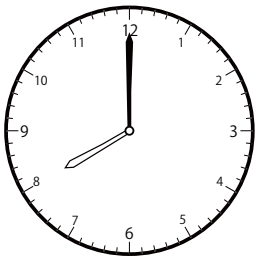
（　　）

○○時の時計を見つけよう【AI】

問題と同じ時間の時計を見つけて（　）に○をつけましょう。

① 7時の時計を見つけよう

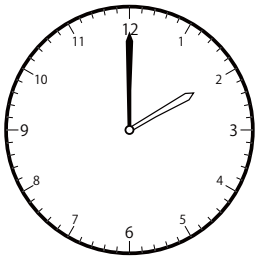
（　　）

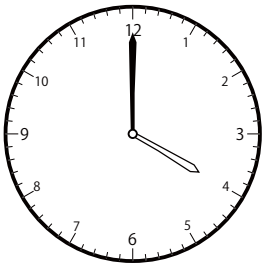
（　　）

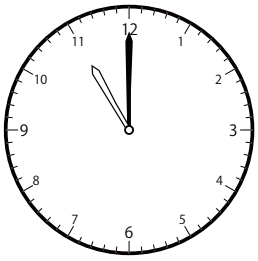
（　　）

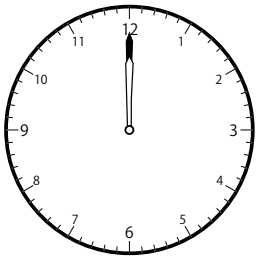
（　　）

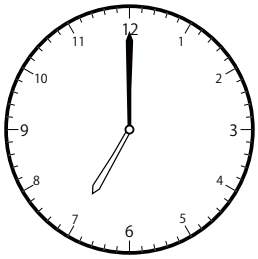
（　　）

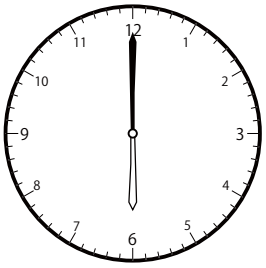
（　　）

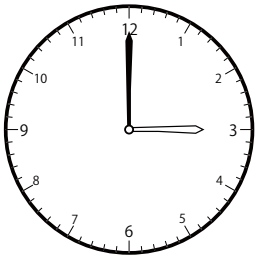
（　　）

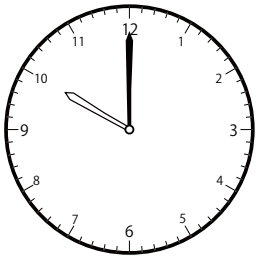
（　　）

② 8時の時計を見つけよう

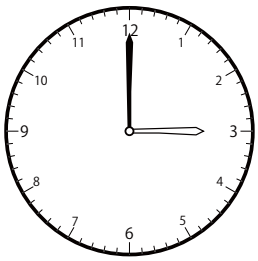
（　　）

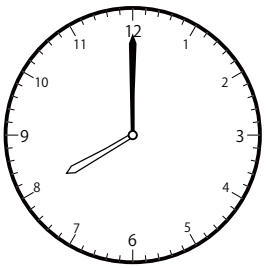
（　　）

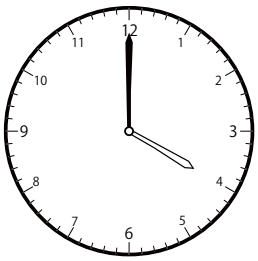
（　　）

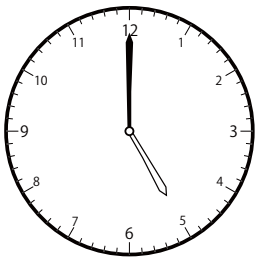
（　　）

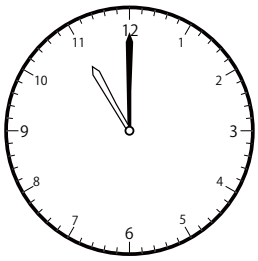
（　　）

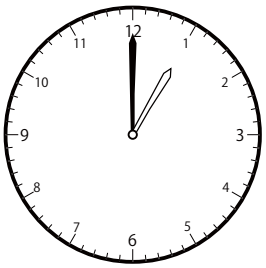
（　　）

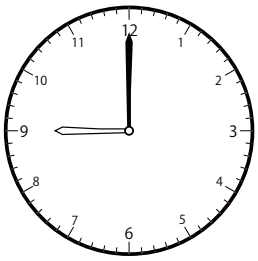
（　　）

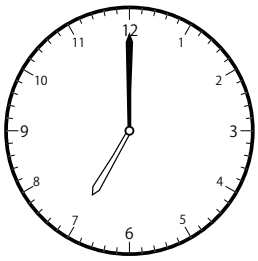
（　　）

○○時の時計を見つけよう【AI】
問題と同じ時間の時計を見つけて（　）に○をつけましょう。

① 9時の時計を見つけよう

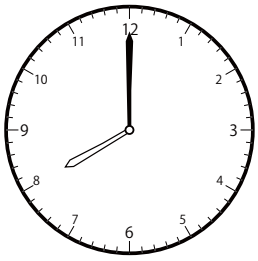
（　　）

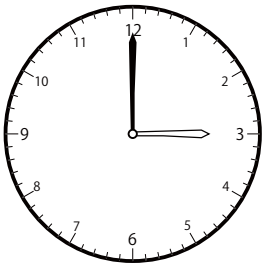
（　　）

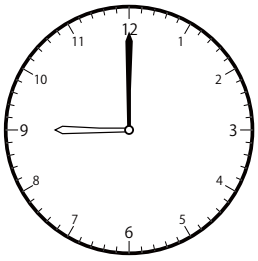
（　　）

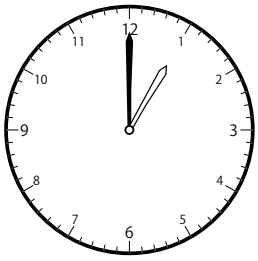
（　　）

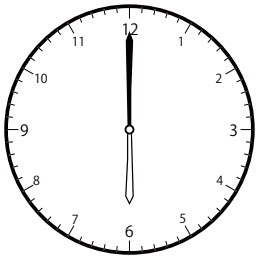
（　　）

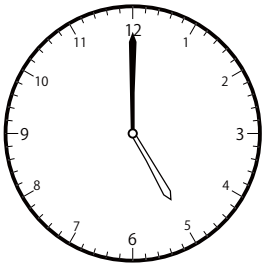
（　　）

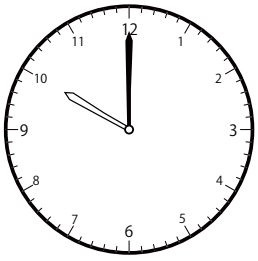
（　　）

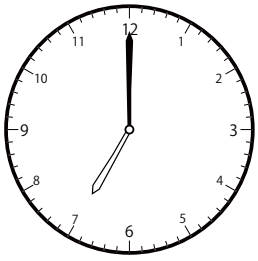
（　　）

② 10時の時計を見つけよう

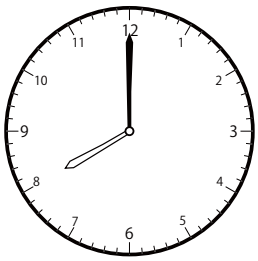
（　　）

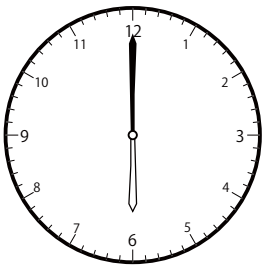
（　　）

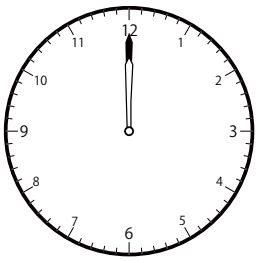
（　　）

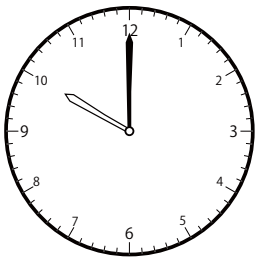
（　　）

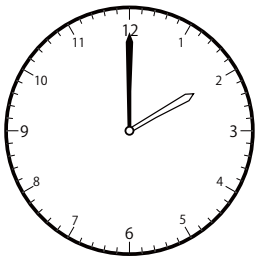
（　　）

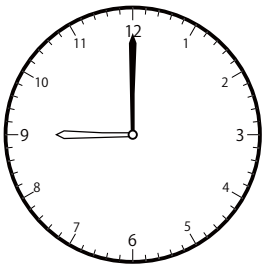
（　　）

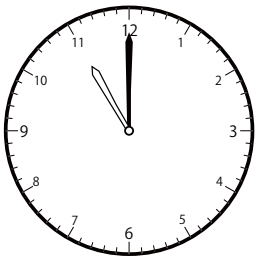
（　　）

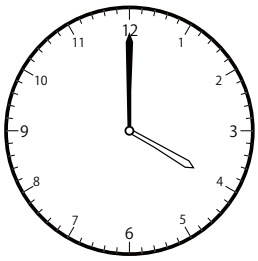
（　　）

○○時の時計を見つけよう【AI】

問題と同じ時間の時計を見つけて（　）に○をつけましょう。

① 11時の時計を見つけよう

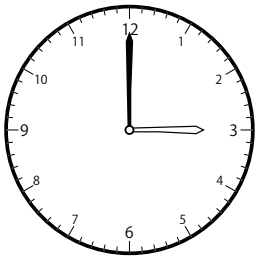
（　　）

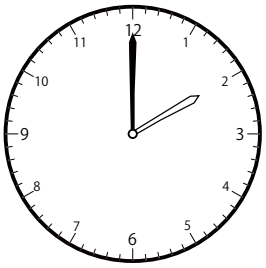
（　　）

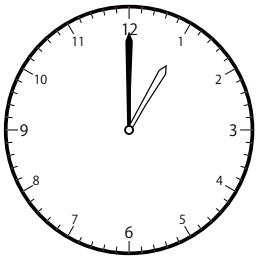
（　　）

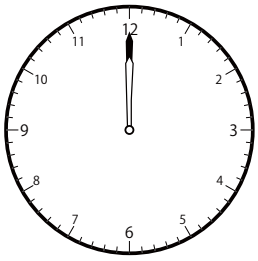
（　　）

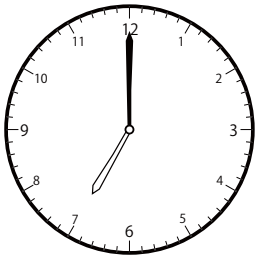
（　　）

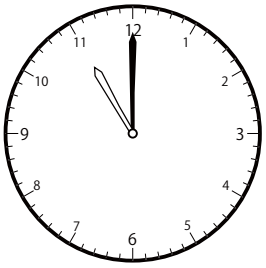
（　　）

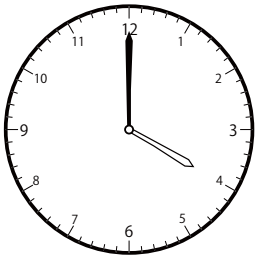
（　　）

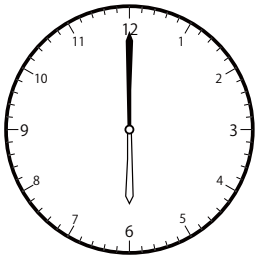
（　　）

② 12時の時計を見つけよう

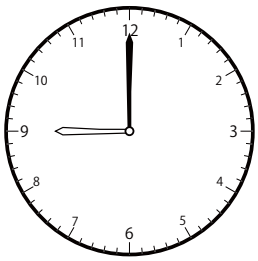
（　　）

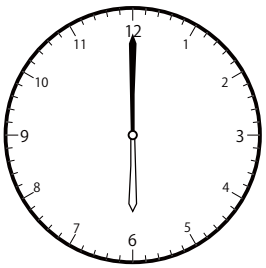
（　　）

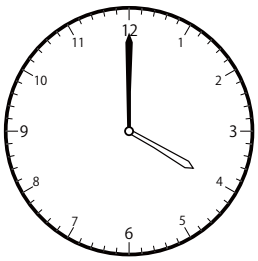
（　　）

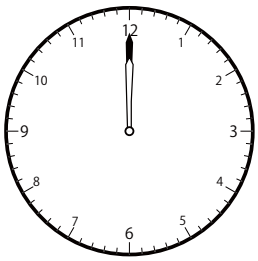
（　　）

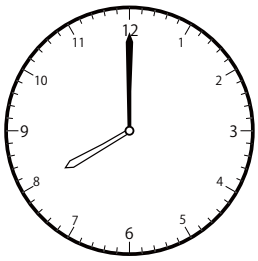
（　　）

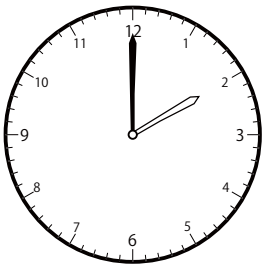
（　　）

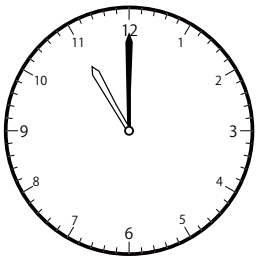
（　　）

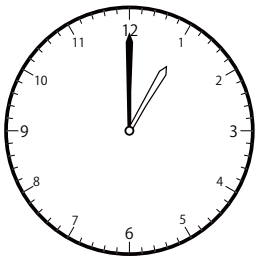
（　　）

○○時の時計を見つけよう【AI】

問題と同じ時間の時計を見つけて（　）に○をつけましょう。

① 9時の時計を見つけよう

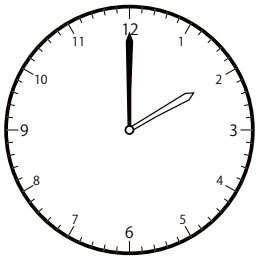
（　　）

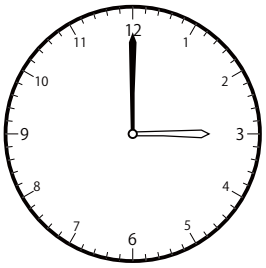
（　　）

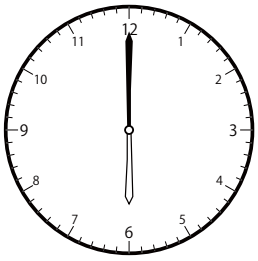
（　　）

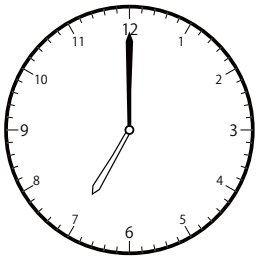
（　　）

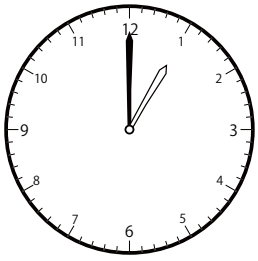
（　　）

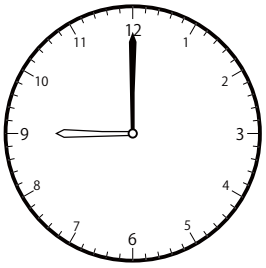
（　　）

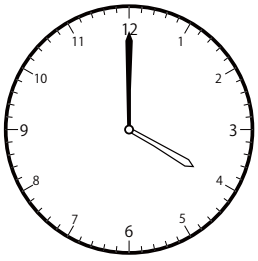
（　　）

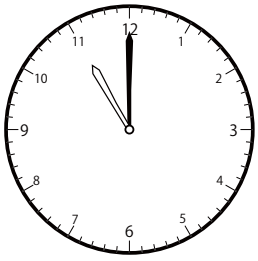
（　　）

② 10時の時計を見つけよう

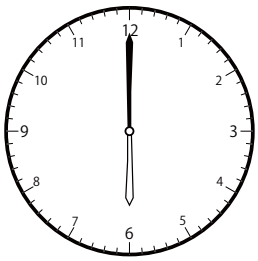
（　　）

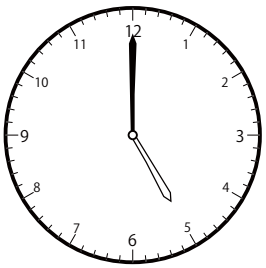
（　　）

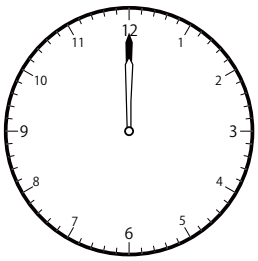
（　　）

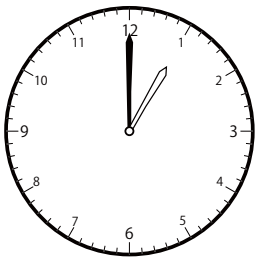
（　　）

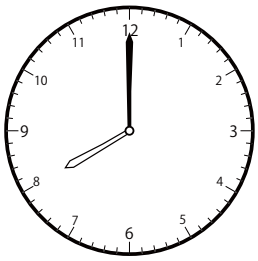
（　　）

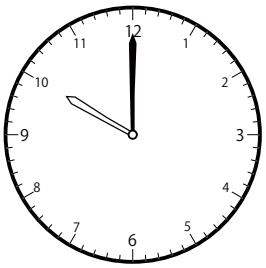
（　　）

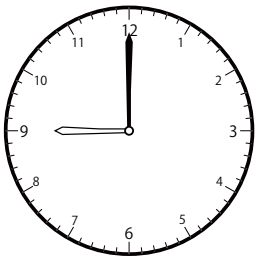
（　　）

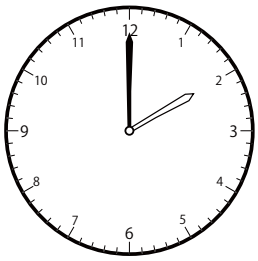
（　　）

○○時の時計を見つけよう【AI】
問題と同じ時間の時計を見つけて（　）に○をつけましょう。

① 4時の時計を見つけよう

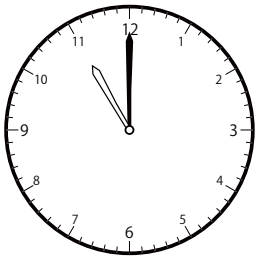
（　　）

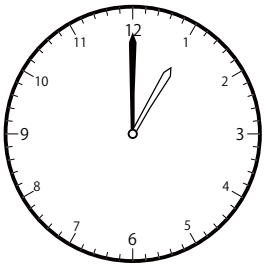
（　　）

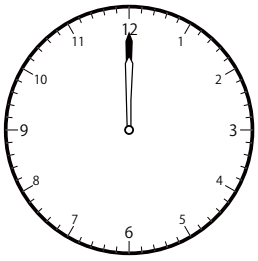
（　　）

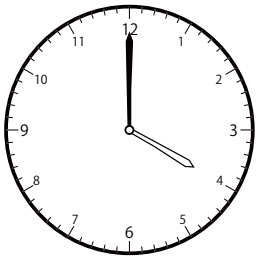
（　　）

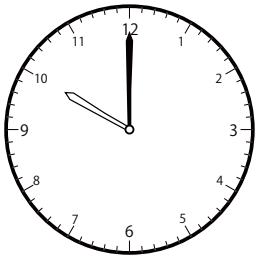
（　　）

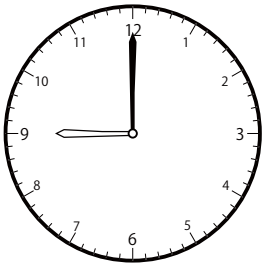
（　　）

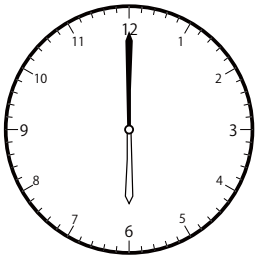
（　　）

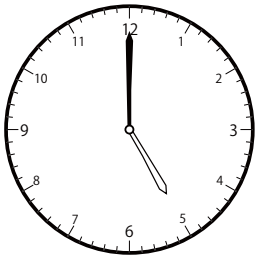
（　　）

② 7時の時計を見つけよう

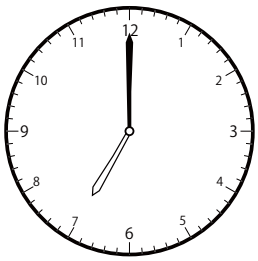
（　　）

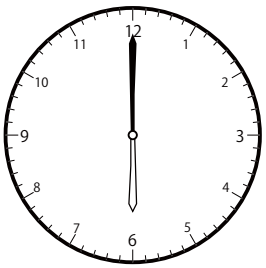
（　　）

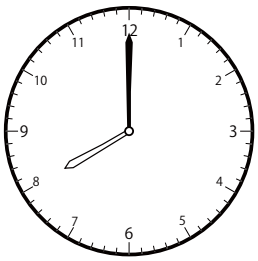
（　　）

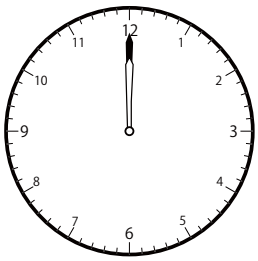
（　　）

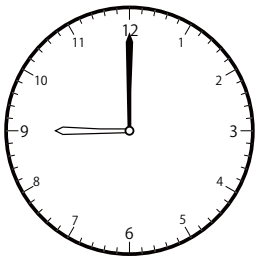
（　　）

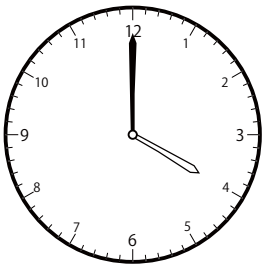
（　　）

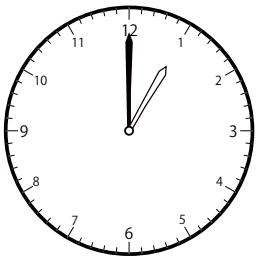
（　　）

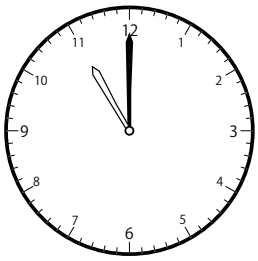
（　　）

○○時の時計を見つけよう【AI】

問題と同じ時間の時計を見つけて（　）に○をつけましょう。

① 12時の時計を見つけよう

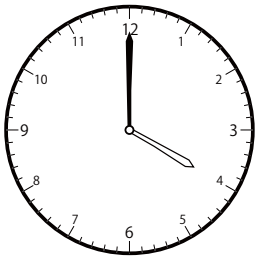
（　　）

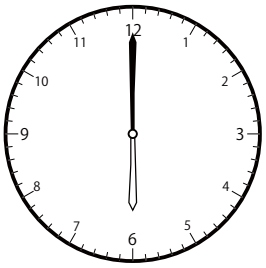
（　　）

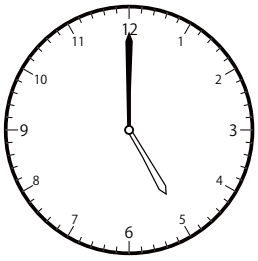
（　　）

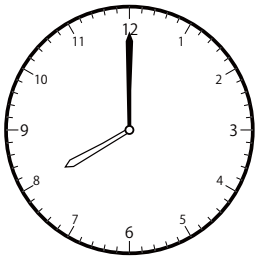
（　　）

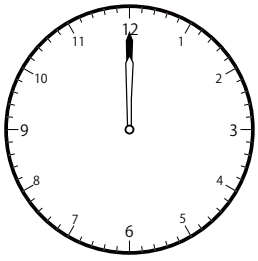
（　　）

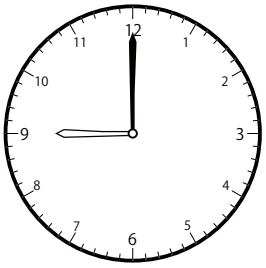
（　　）

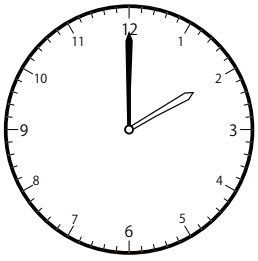
（　　）

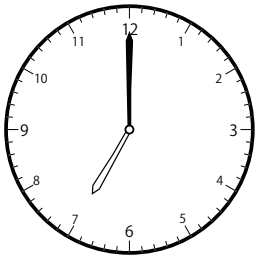
（　　）

② 8時の時計を見つけよう

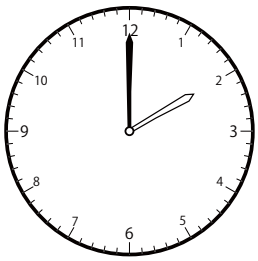
（　　）

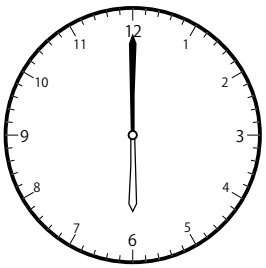
（　　）

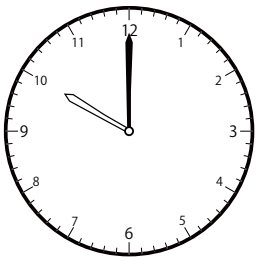
（　　）

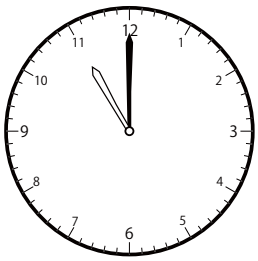
（　　）

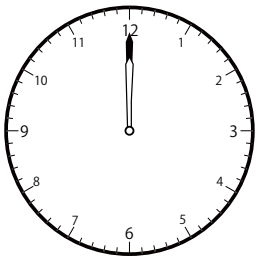
（　　）

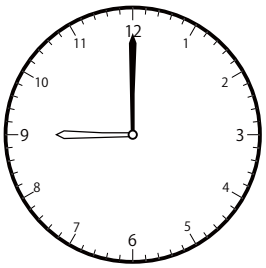
（　　）

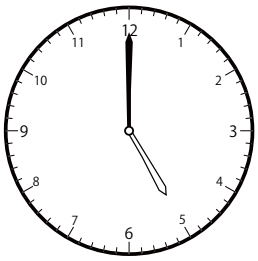
（　　）

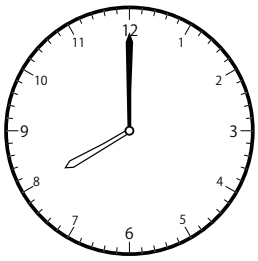
（　　）

○○時の時計を見つけよう【AI】

問題と同じ時間の時計を見つけて（　）に○をつけましょう。

① 3時の時計を見つけよう

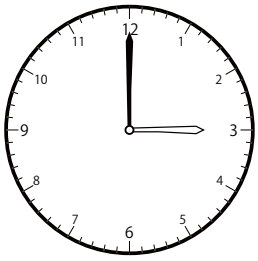
（　　）

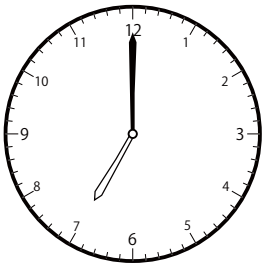
（　　）

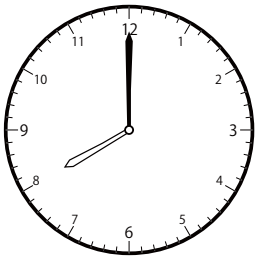
（　　）

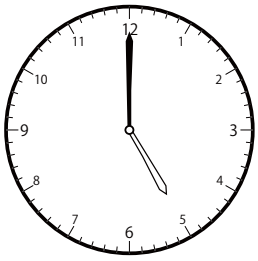
（　　）

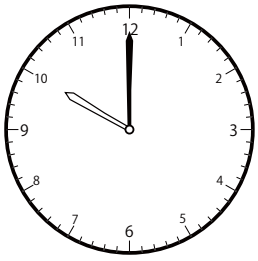
（　　）

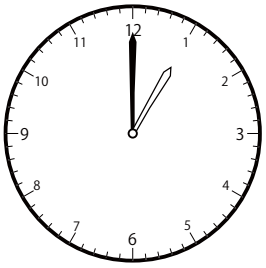
（　　）

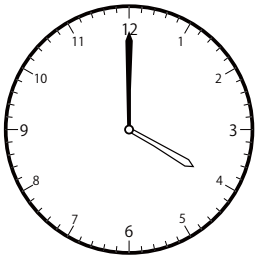
（　　）

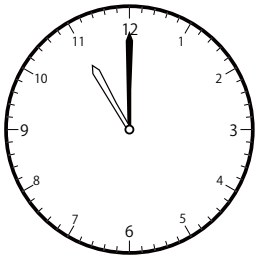
（　　）

② 2時の時計を見つけよう

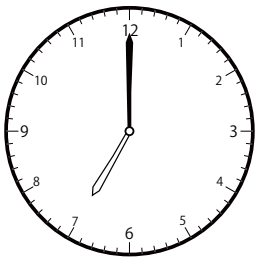
（　　）

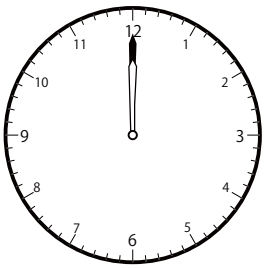
（　　）

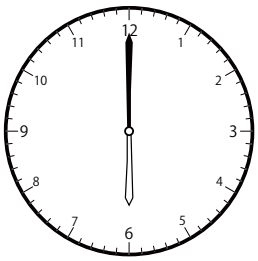
（　　）

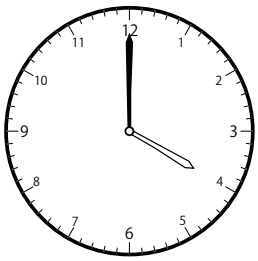
（　　）

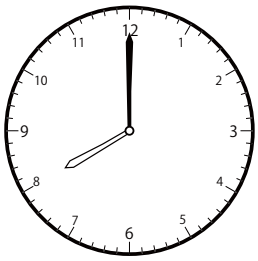
（　　）

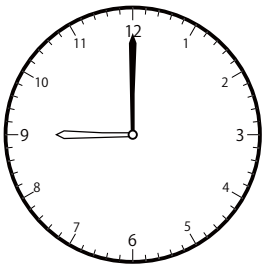
（　　）

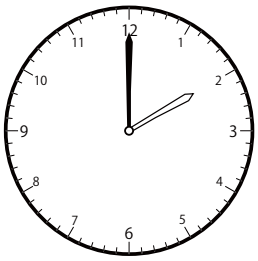
（　　）

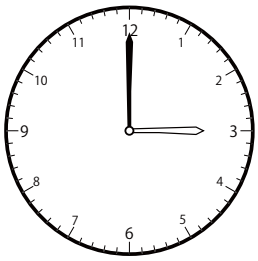
（　　）

○○時の時計を見つけよう【AI】

問題と同じ時間の時計を見つけて（　）に○をつけましょう。

① 1時の時計を見つけよう

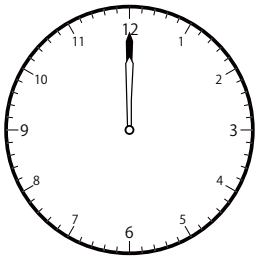

（　　）

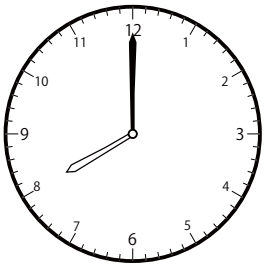

（　　）

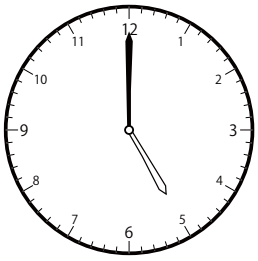

（　　）

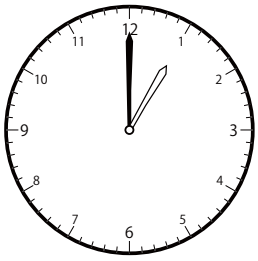

（　　）

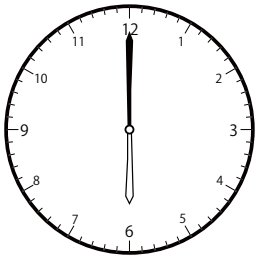

（　　）

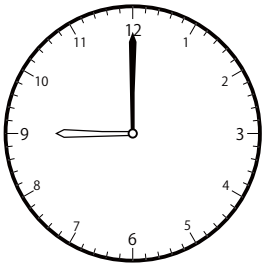

（　　）

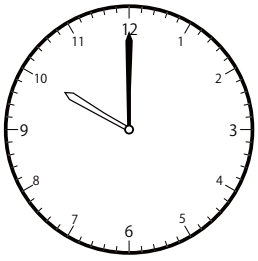

（　　）

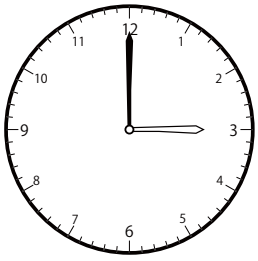

（　　）

② 6時の時計を見つけよう

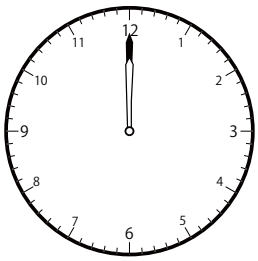

（　　）

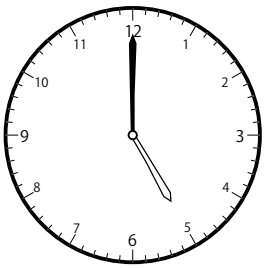

（　　）

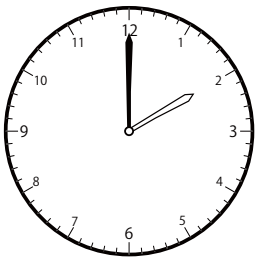

（　　）

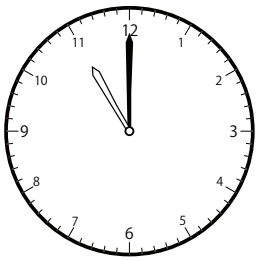

（　　）

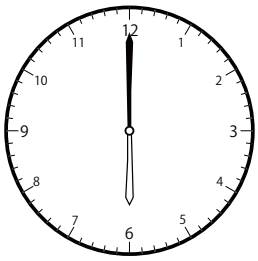

（　　）

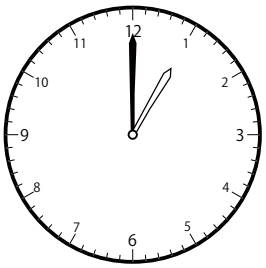

（　　）

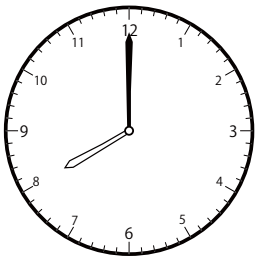

（　　）

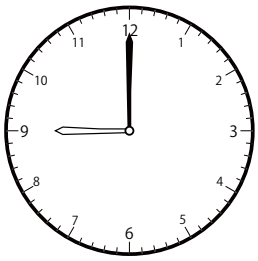

（　　）

○○時の時計を見つけよう【AI】

問題と同じ時間の時計を見つけて（　）に○をつけましょう。

① 11時の時計を見つけよう

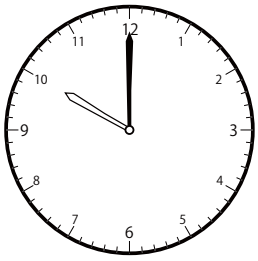
（　　）

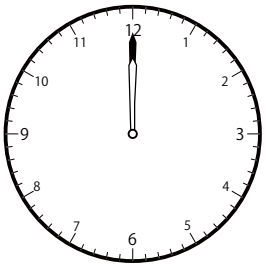
（　　）

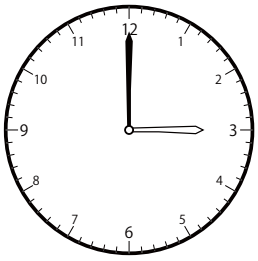
（　　）

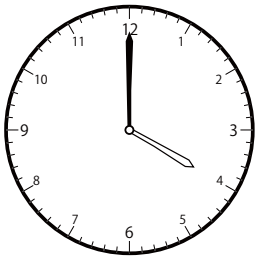
（　　）

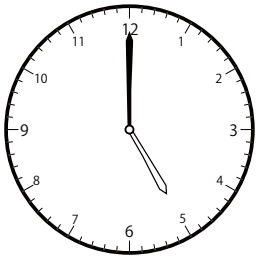
（　　）

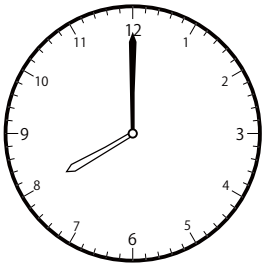
（　　）

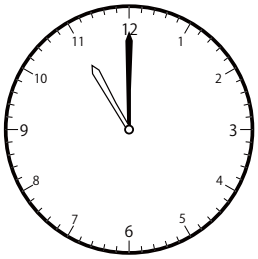
（　　）

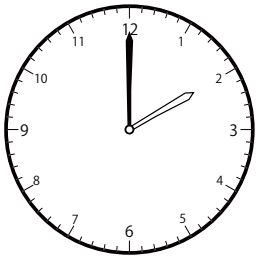
（　　）

② 5時の時計を見つけよう

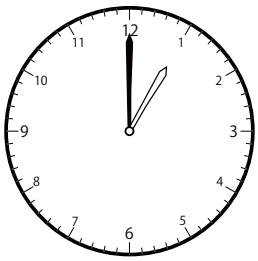
（　　）

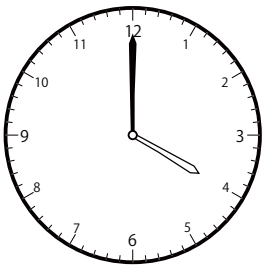
（　　）

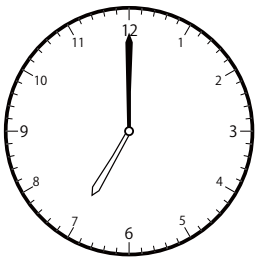
（　　）

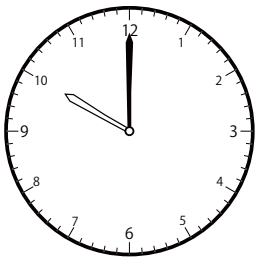
（　　）

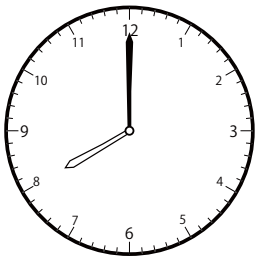
（　　）

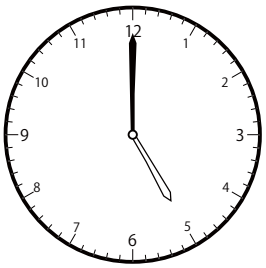
（　　）

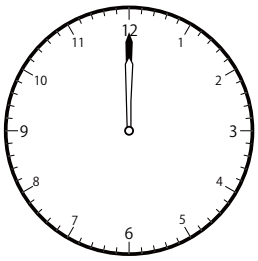
（　　）

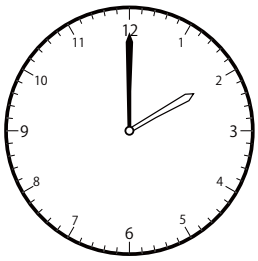
（　　）

○○時の時計を見つけよう【AI】
問題と同じ時間の時計を見つけて（　）に○をつけましょう。

① 8時の時計を見つけよう

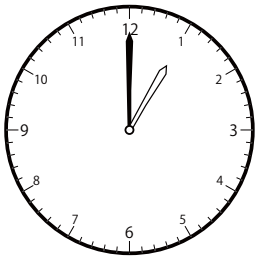
（　　）

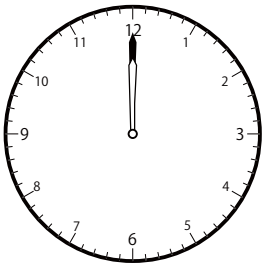
（　　）

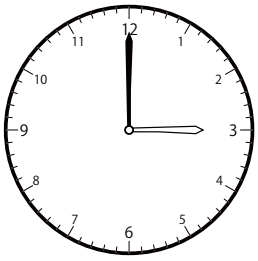
（　　）

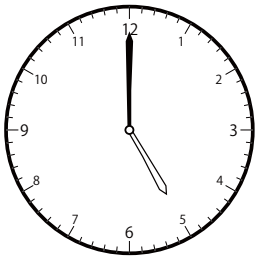
（　　）

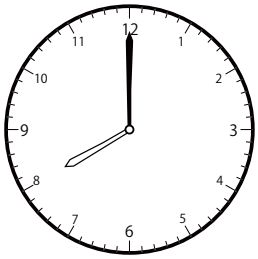
（　　）

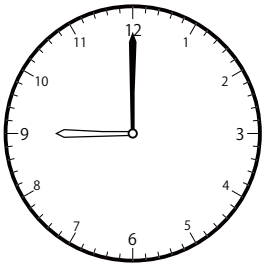
（　　）

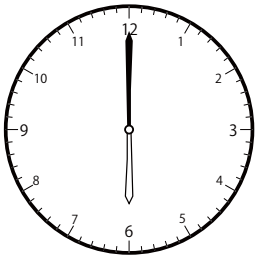
（　　）

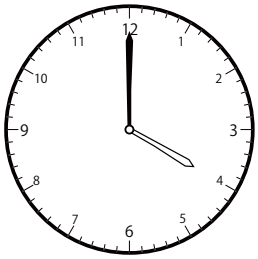
（　　）

② 9時の時計を見つけよう

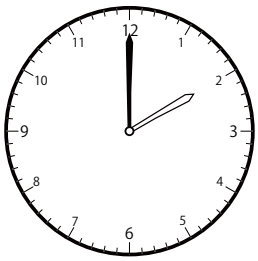
（　　）

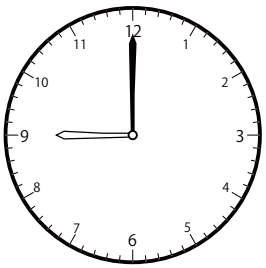
（　　）

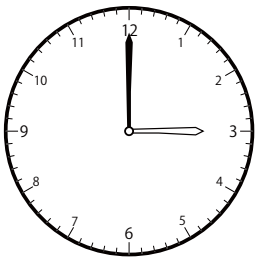
（　　）

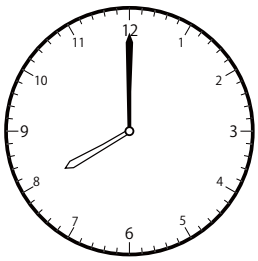
（　　）

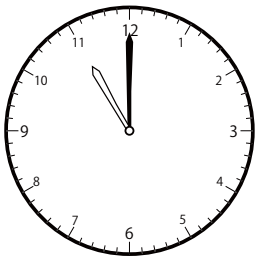
（　　）

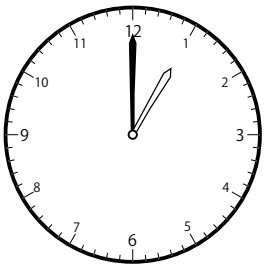
（　　）

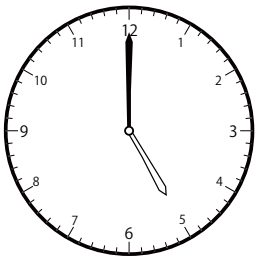
（　　）

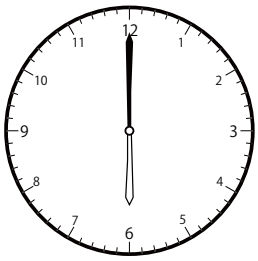
（　　）

○○時の時計を見つけよう【AI】
問題と同じ時間の時計を見つけて（　）に○をつけましょう。

① 7時の時計を見つけよう

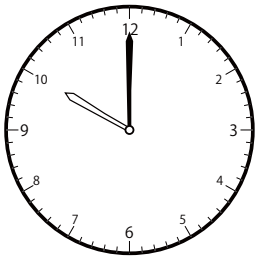
（　　）

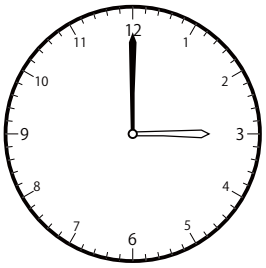
（　　）

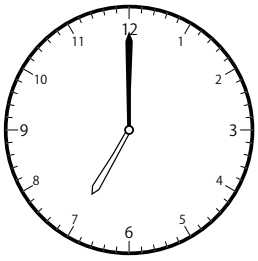
（　　）

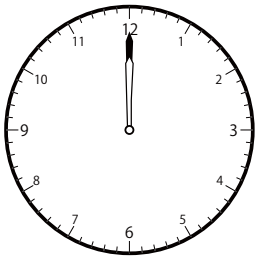
（　　）

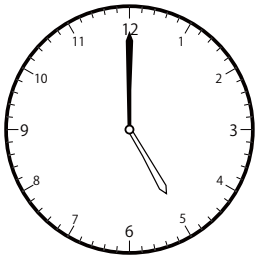
（　　）

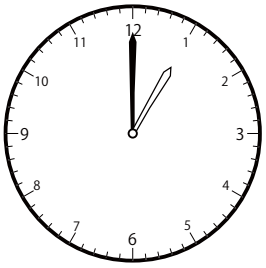
（　　）

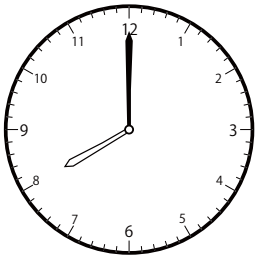
（　　）

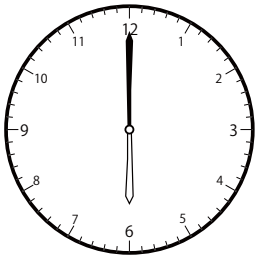
（　　）

② 10時の時計を見つけよう

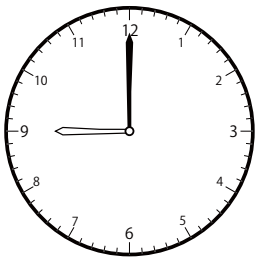
（　　）

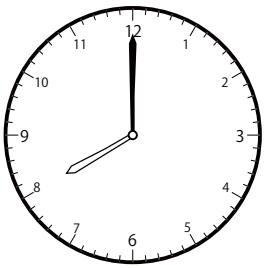
（　　）

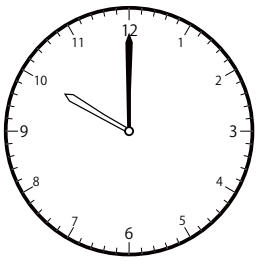
（　　）

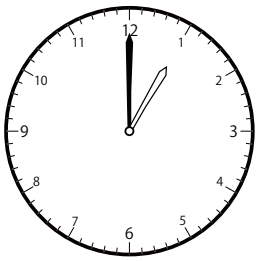
（　　）

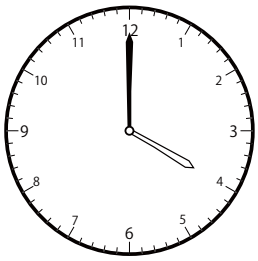
（　　）

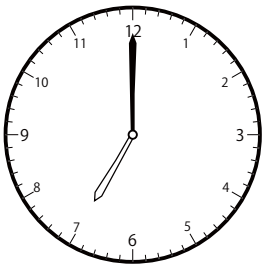
（　　）

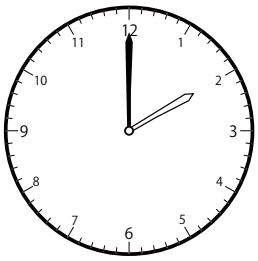
（　　）

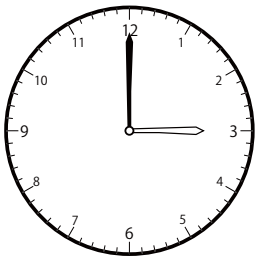
（　　）

○○時の時計を見つけよう【AI】

問題と同じ時間の時計を見つけて（　）に○をつけましょう。

① 1時の時計を見つけよう

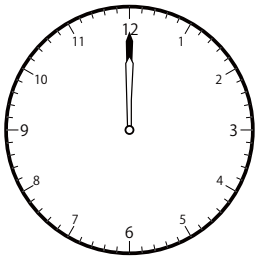
（　　）

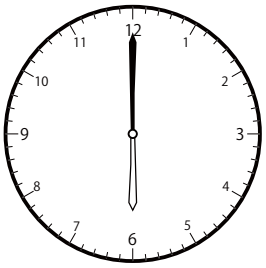
（　　）

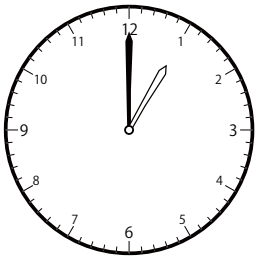
（　　）

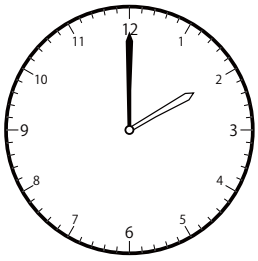
（　　）

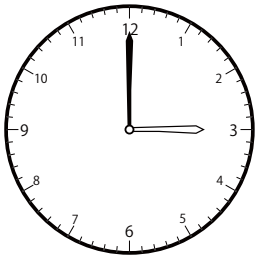
（　　）

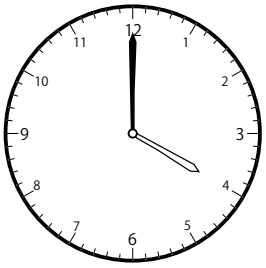
（　　）

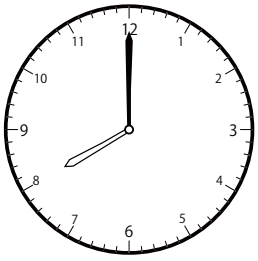
（　　）

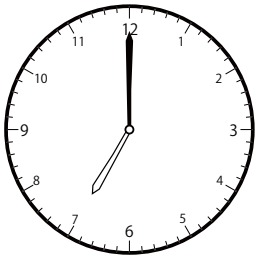
（　　）

② 4時の時計を見つけよう

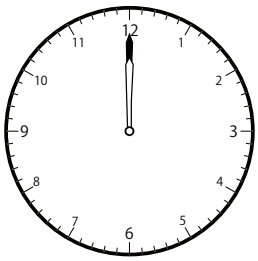
（　　）

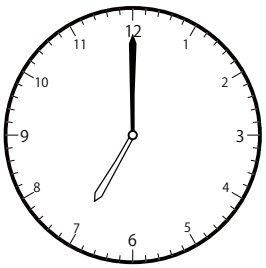
（　　）

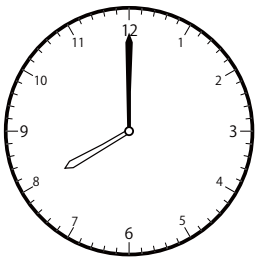
（　　）

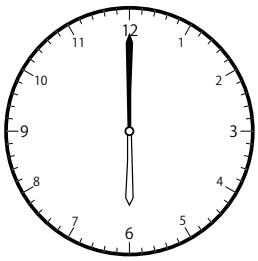
（　　）

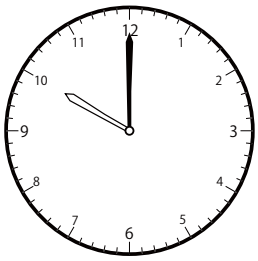
（　　）

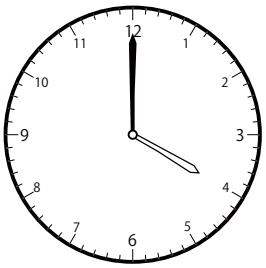
（　　）

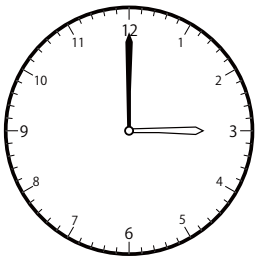
（　　）

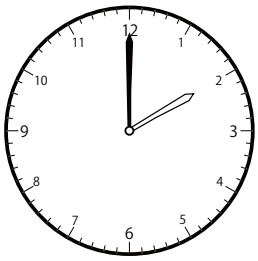
（　　）

○○時の時計を見つけよう【AI】

問題と同じ時間の時計を見つけて（　）に○をつけましょう。

① 12時の時計を見つけよう

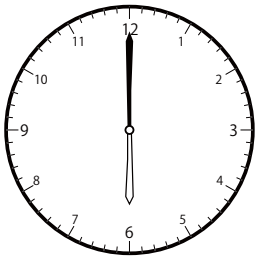
（　　）

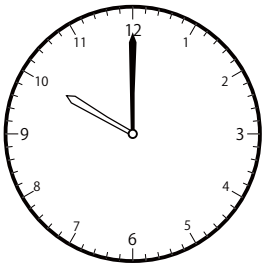
（　　）

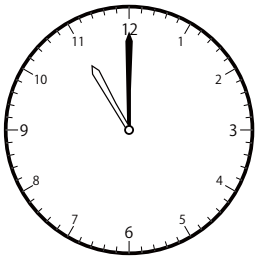
（　　）

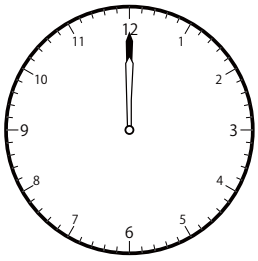
（　　）

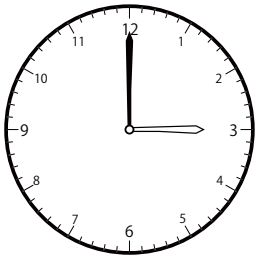
（　　）

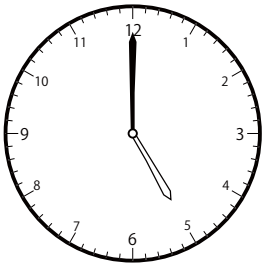
（　　）

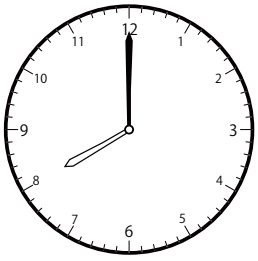
（　　）

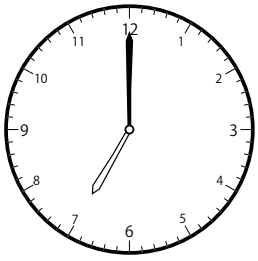
（　　）

② 3時の時計を見つけよう

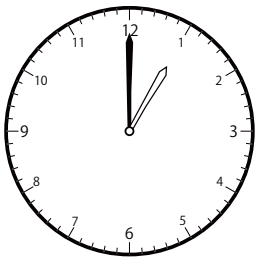
（　　）

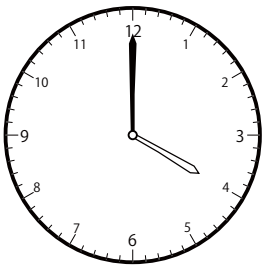
（　　）

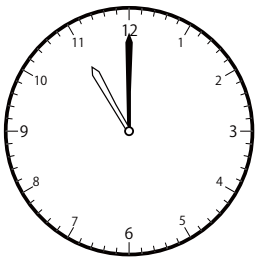
（　　）

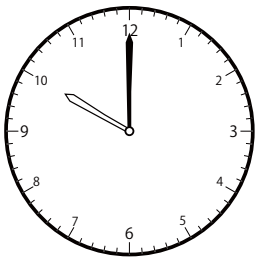
（　　）

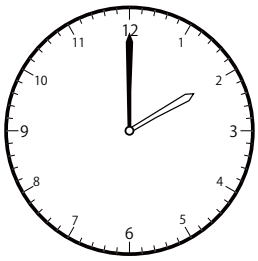
（　　）

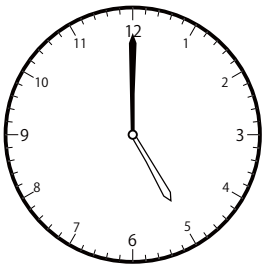
（　　）

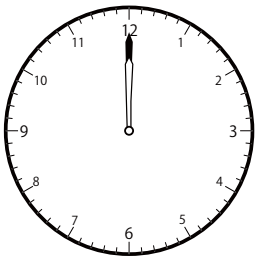
（　　）

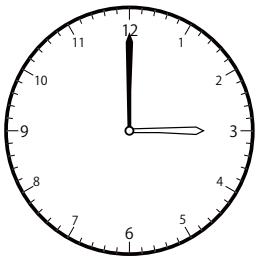
（　　）

○○時の時計を見つけよう【AI】
問題と同じ時間の時計を見つけて（　）に○をつけましょう。

① 5時の時計を見つけよう

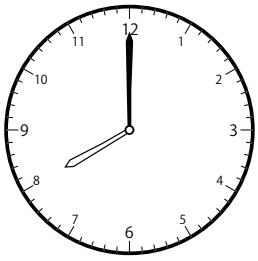
（　　）

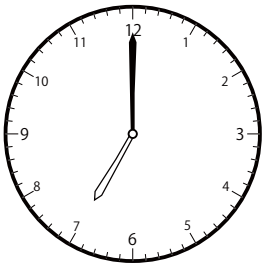
（　　）

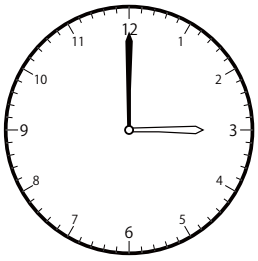
（　　）

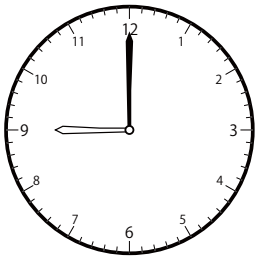
（　　）

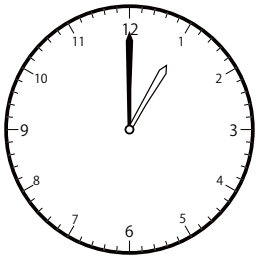
（　　）

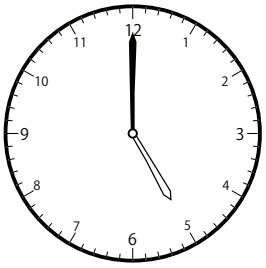
（　　）

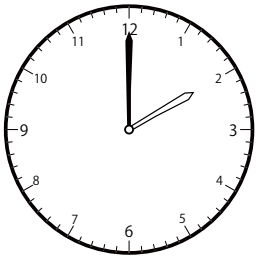
（　　）

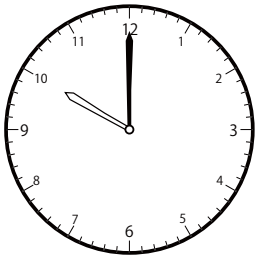
（　　）

② 11時の時計を見つけよう

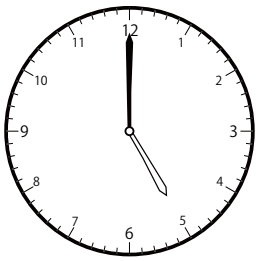
（　　）

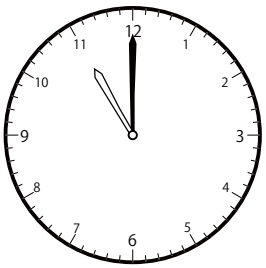
（　　）

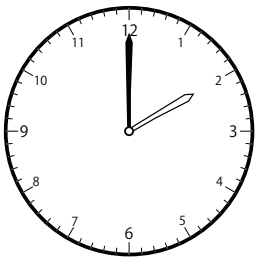
（　　）

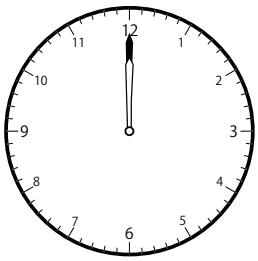
（　　）

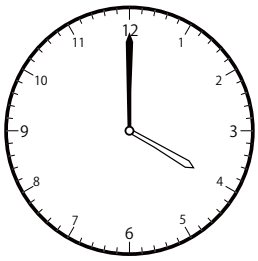
（　　）

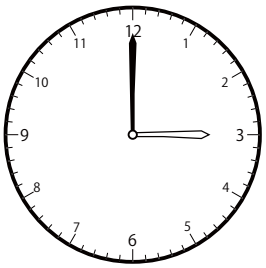
（　　）

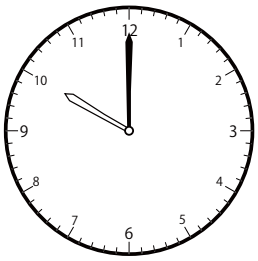
（　　）

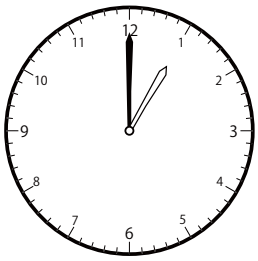
（　　）

○○時の時計を見つけよう【AI】

問題と同じ時間の時計を見つけて（　）に○をつけましょう。

① 2時の時計を見つけよう

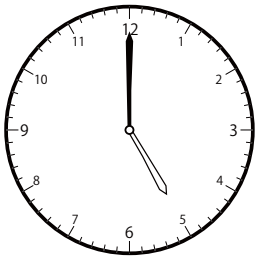
（　　）

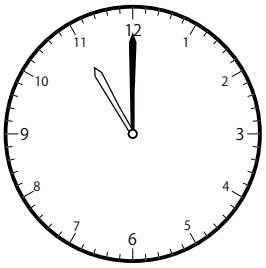
（　　）

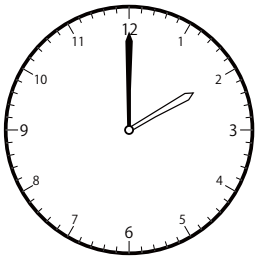
（　　）

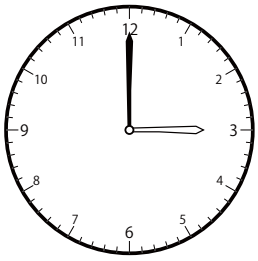
（　　）

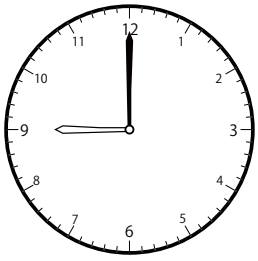
（　　）

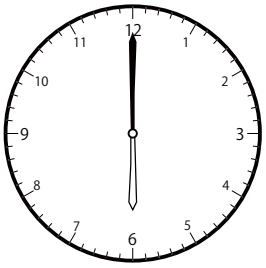
（　　）

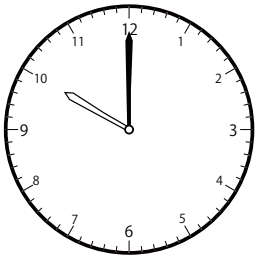
（　　）

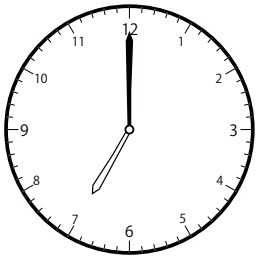
（　　）

② 6時の時計を見つけよう

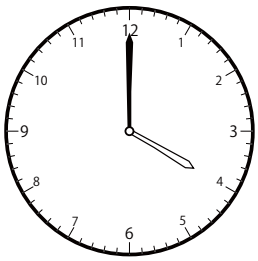
（　　）

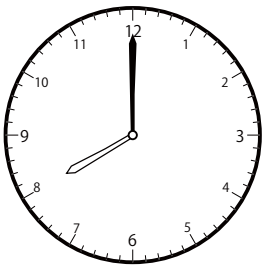
（　　）

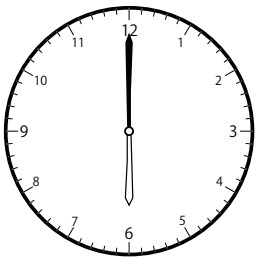
（　　）

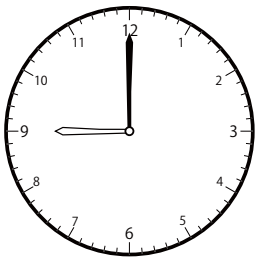
（　　）

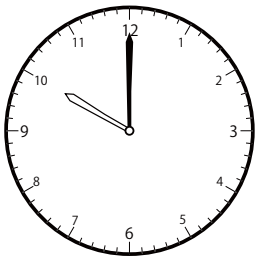
（　　）

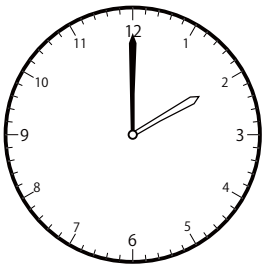
（　　）

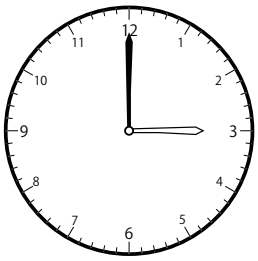
（　　）

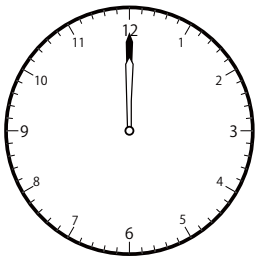
（　　）

○○時の時計を見つけよう【AI】

問題と同じ時間の時計を見つけて（　）に○をつけましょう。

① 4時の時計を見つけよう

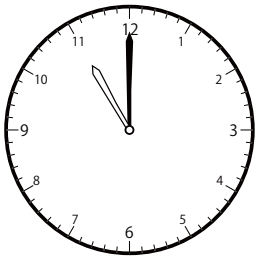
（　　）

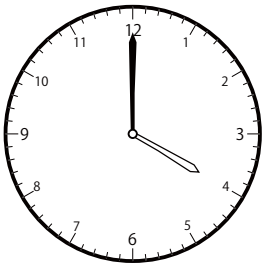
（　　）

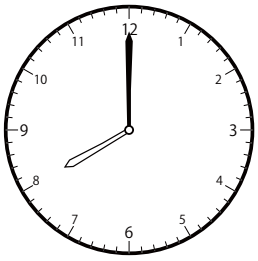
（　　）

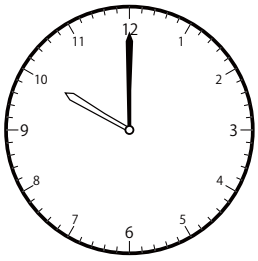
（　　）

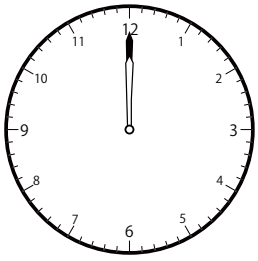
（　　）

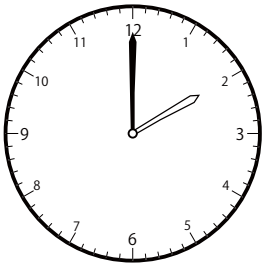
（　　）

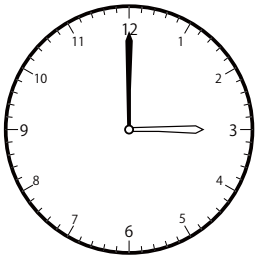
（　　）

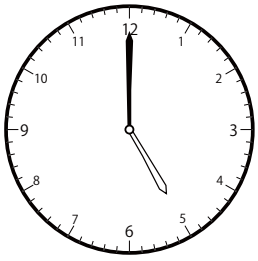
（　　）

② 11時の時計を見つけよう

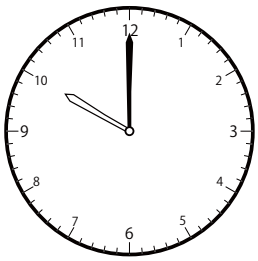
（　　）

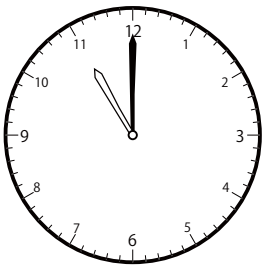
（　　）

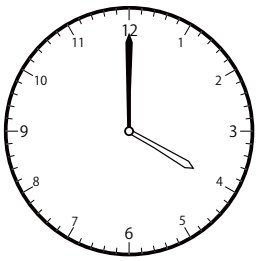
（　　）

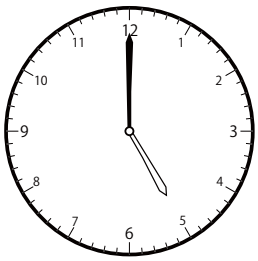
（　　）

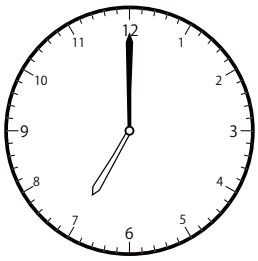
（　　）

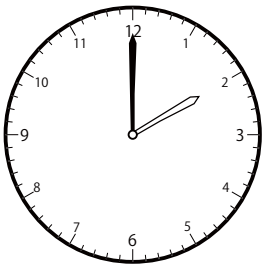
（　　）

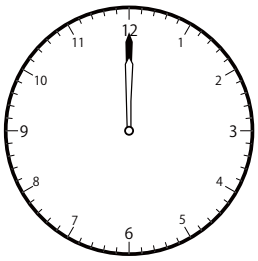
（　　）

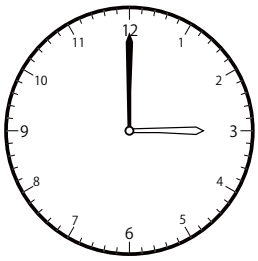
（　　）

○○時の時計を見つけよう【AI】

問題と同じ時間の時計を見つけて（　）に○をつけましょう。

① 9時の時計を見つけよう

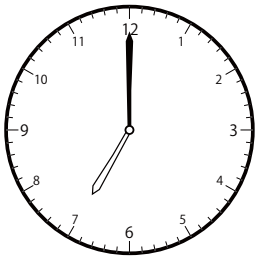
（　　）

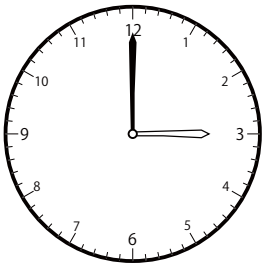
（　　）

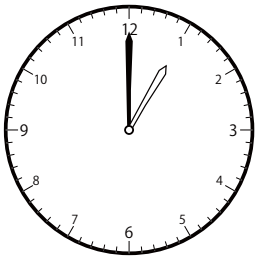
（　　）

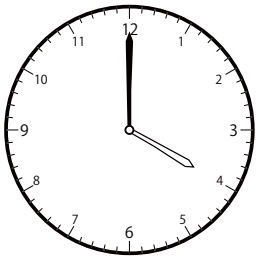
（　　）

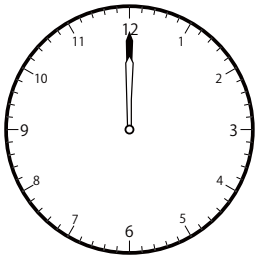
（　　）

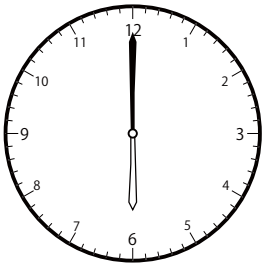
（　　）

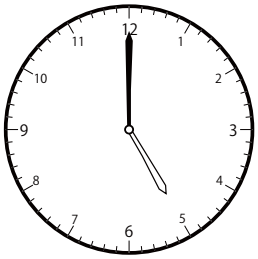
（　　）

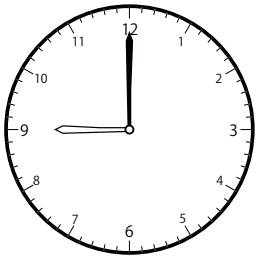
（　　）

② 10時の時計を見つけよう

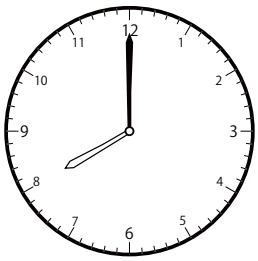
（　　）

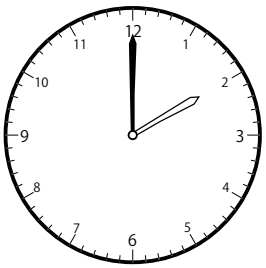
（　　）

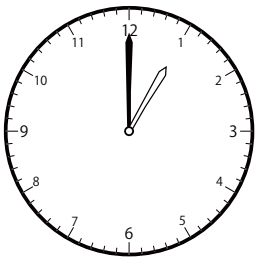
（　　）

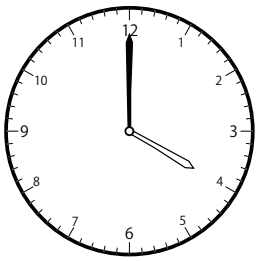
（　　）

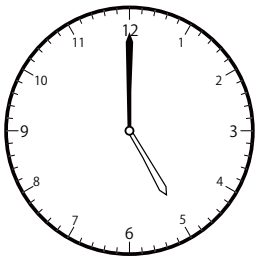
（　　）

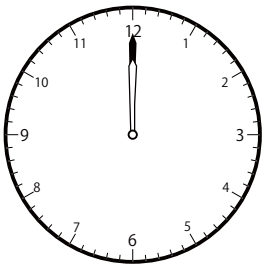
（　　）

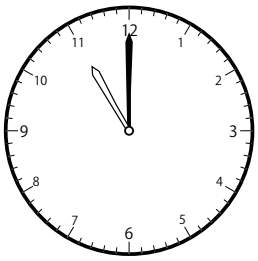
（　　）

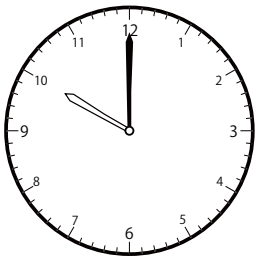
（　　）

○○時の時計を見つけよう【AI】

問題と同じ時間の時計を見つけて（　）に○をつけましょう。

① 3時の時計を見つけよう

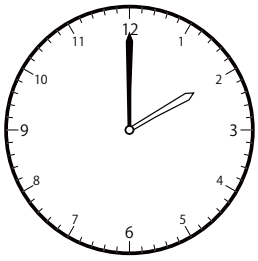
（　　）

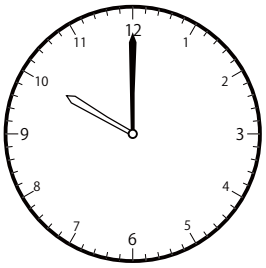
（　　）

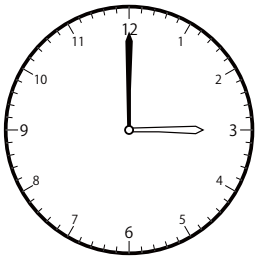
（　　）

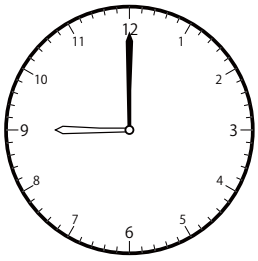
（　　）

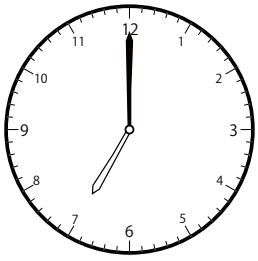
（　　）

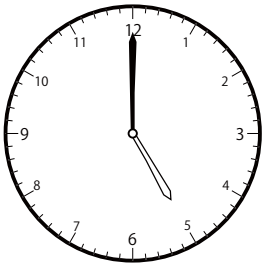
（　　）

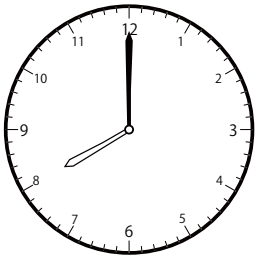
（　　）

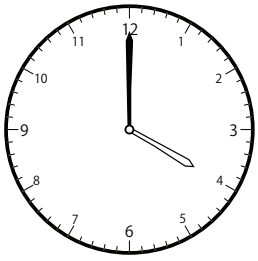
（　　）

② 6時の時計を見つけよう

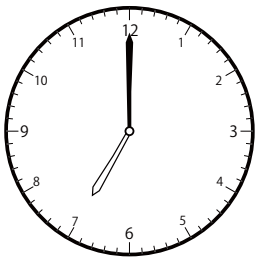
（　　）

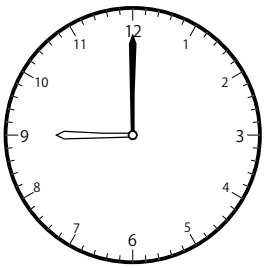
（　　）

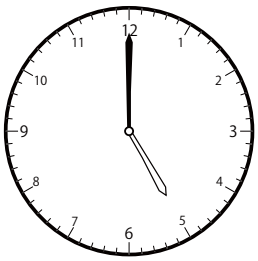
（　　）

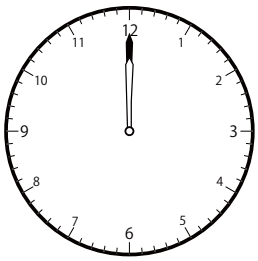
（　　）

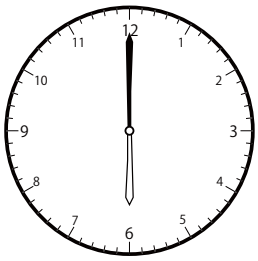
（　　）

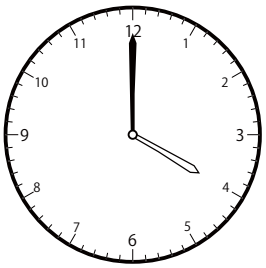
（　　）

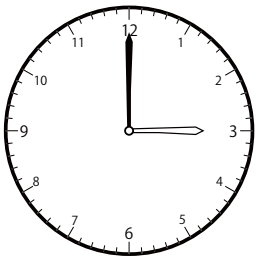
（　　）

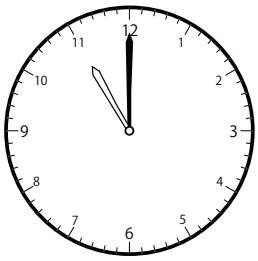
（　　）

○○時の時計を見つけよう【AI】

問題と同じ時間の時計を見つけて（　）に○をつけましょう。

① 7時の時計を見つけよう

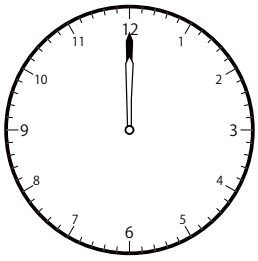
（　　）

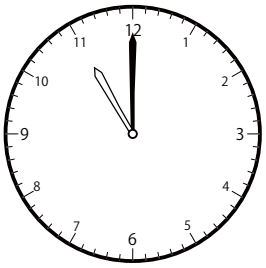
（　　）

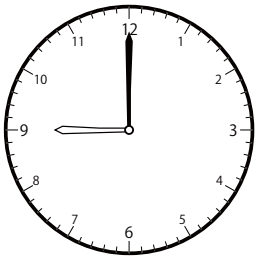
（　　）

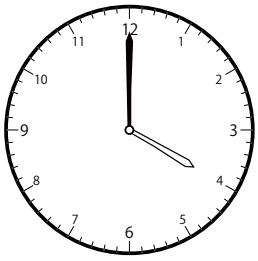
（　　）

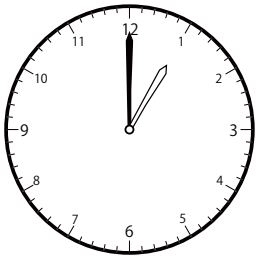
（　　）

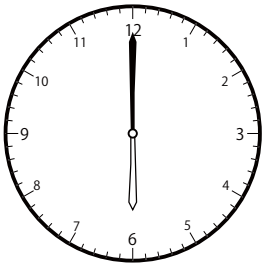
（　　）

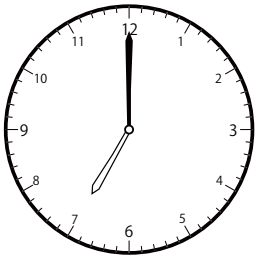
（　　）

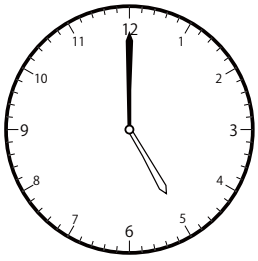
（　　）

② 2時の時計を見つけよう

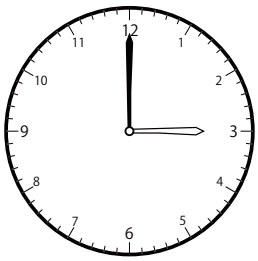
（　　）

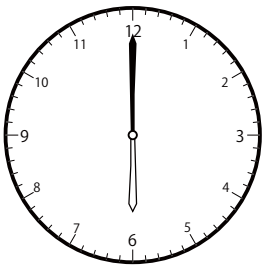
（　　）

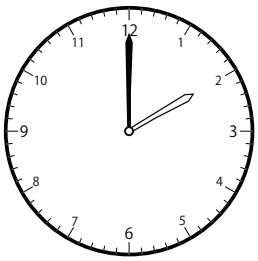
（　　）

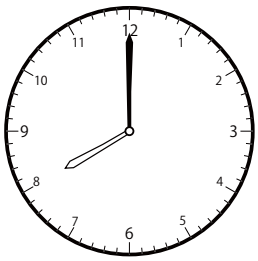
（　　）

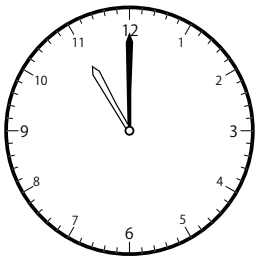
（　　）

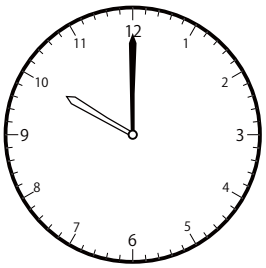
（　　）

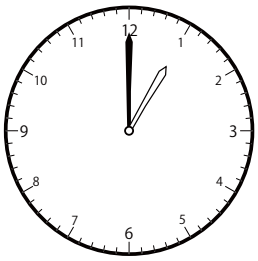
（　　）

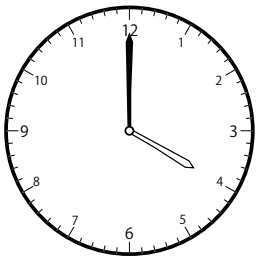
（　　）

○○時の時計を見つけよう【AI】

問題と同じ時間の時計を見つけて（　）に○をつけましょう。

① 1時の時計を見つけよう

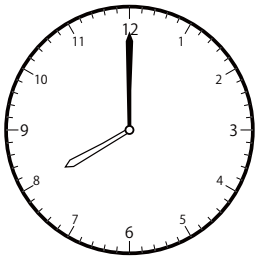
（　　）

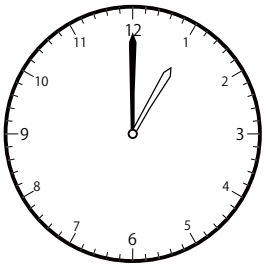
（　　）

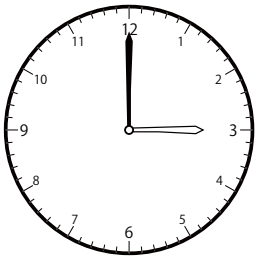
（　　）

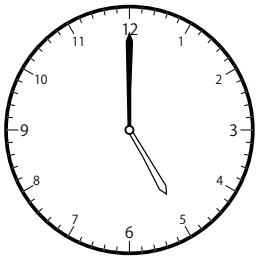
（　　）

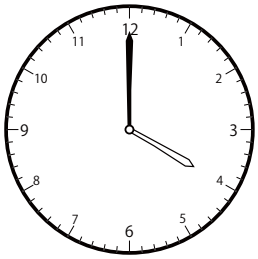
（　　）

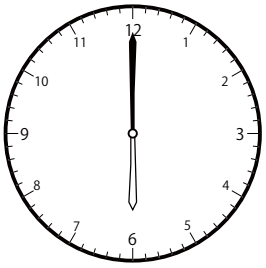
（　　）

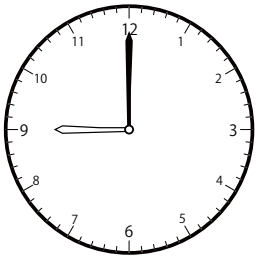
（　　）

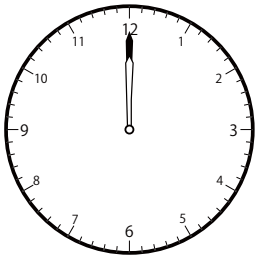
（　　）

② 12時の時計を見つけよう

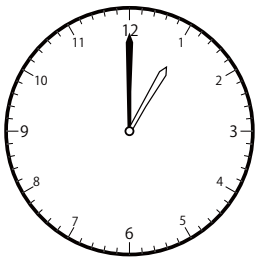
（　　）

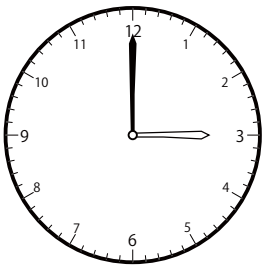
（　　）

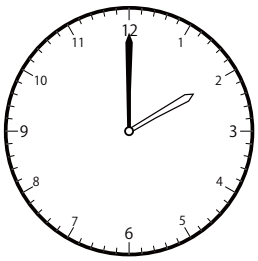
（　　）

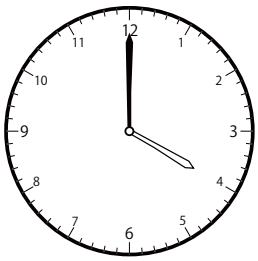
（　　）

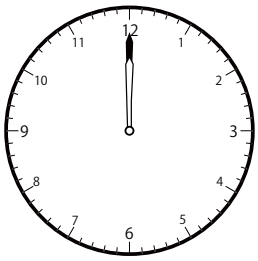
（　　）

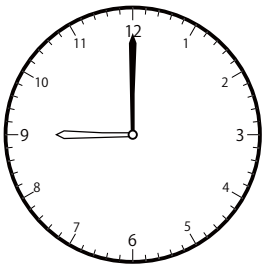
（　　）

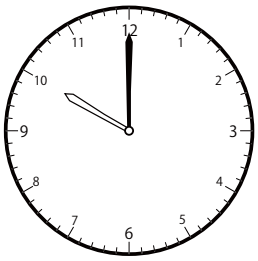
（　　）

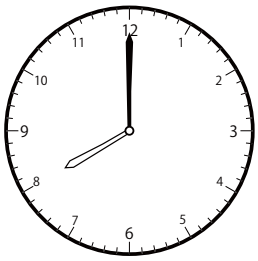
（　　）

○○時の時計を見つけよう【AI】

問題と同じ時間の時計を見つけて（　）に○をつけましょう。

① 5時の時計を見つけよう

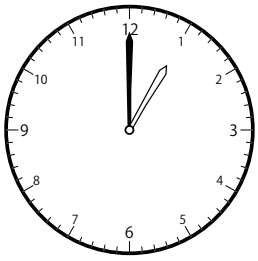
（　　）

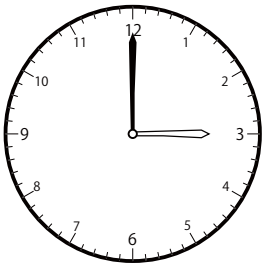
（　　）

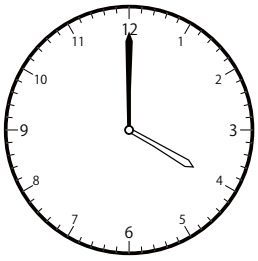
（　　）

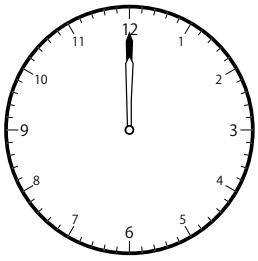
（　　）

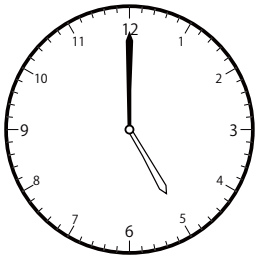
（　　）

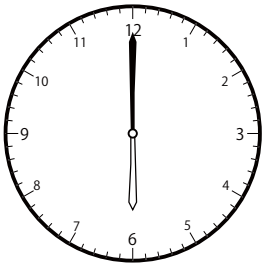
（　　）

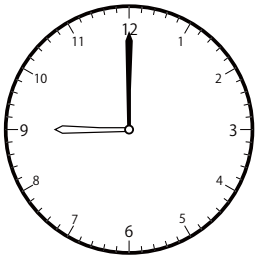
（　　）

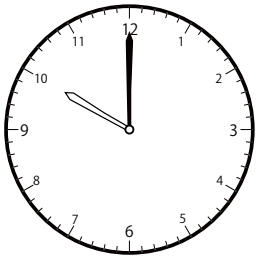
（　　）

② 8時の時計を見つけよう

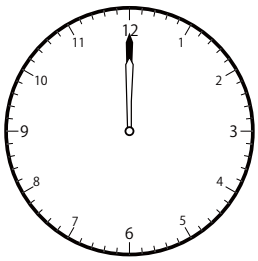
（　　）

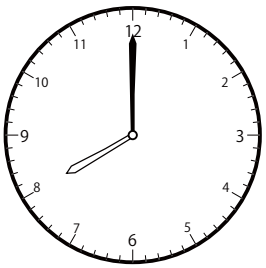
（　　）

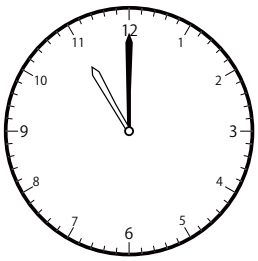
（　　）

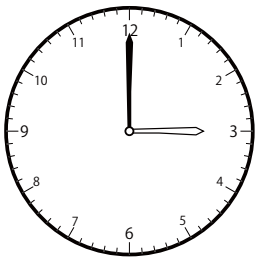
（　　）

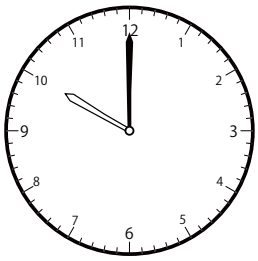
（　　）

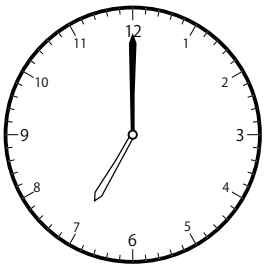
（　　）

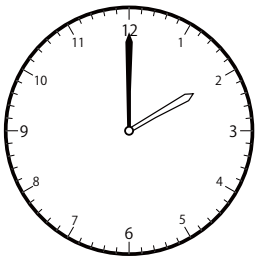
（　　）

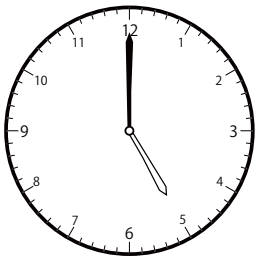
（　　）