○○時１分 単位の時計を見つけよう【E3】

問題と同じ時間の時計を見つけて（　）に○をつけましょう。

答え

① １時 4 分の時計を見つけよう

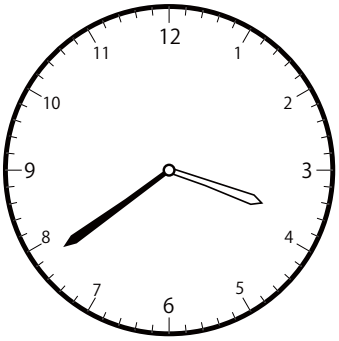

（　　）

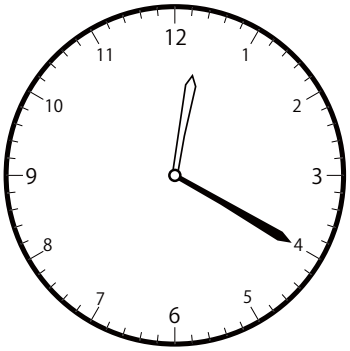

（　　）

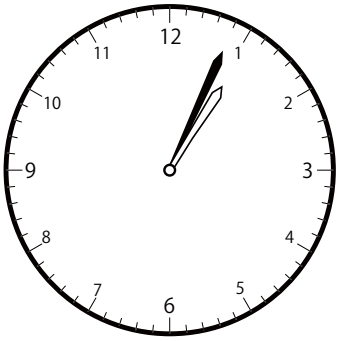

（○）

② 11 時 21 分の時計を見つけよう

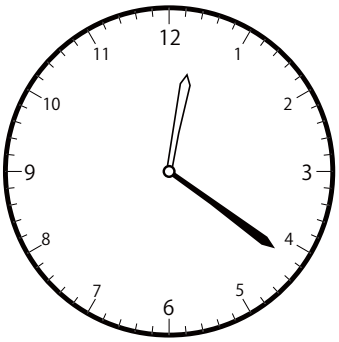

（　　）

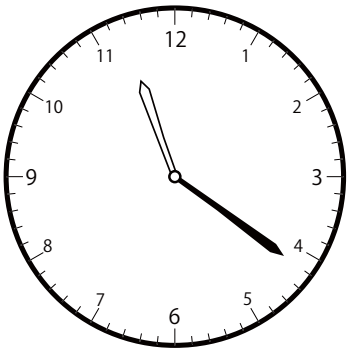

（○）

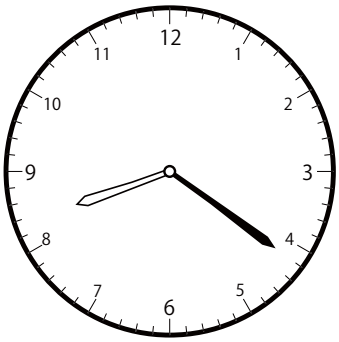

（　　）

③ 2 時 45 分の時計を見つけよう

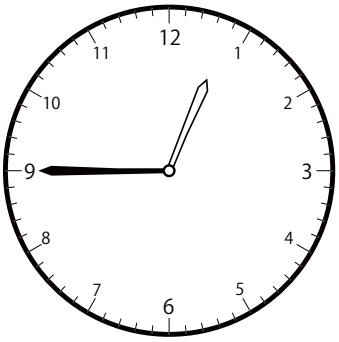

（　　）

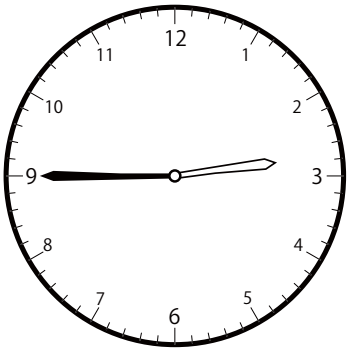

（○）

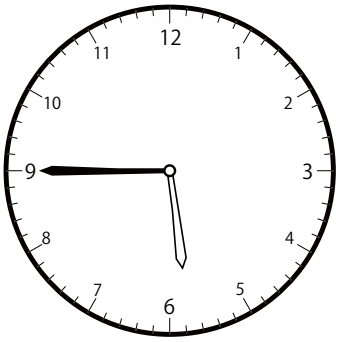

（　　）

○○時１分 単位の時計を見つけよう【E3】

問題と同じ時間の時計を見つけて（　）に○をつけましょう。

答え

① １時 34分の時計を見つけよう

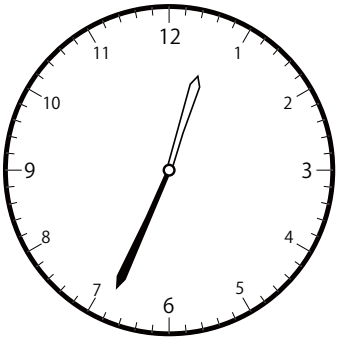

（　　）

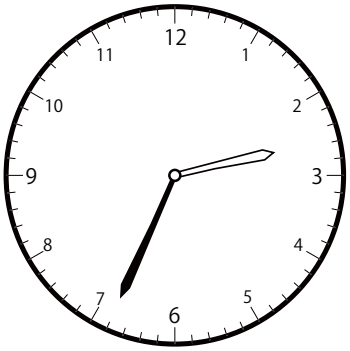

（　　）

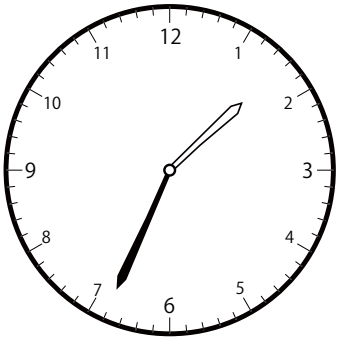

（○）

② 12時 32分の時計を見つけよう

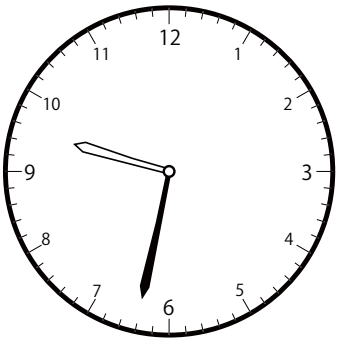

（　　）

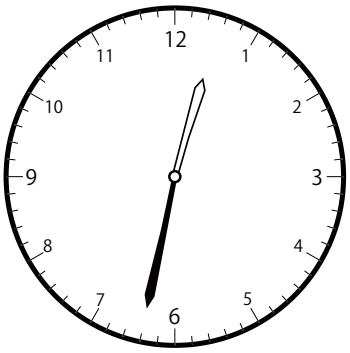

（○）

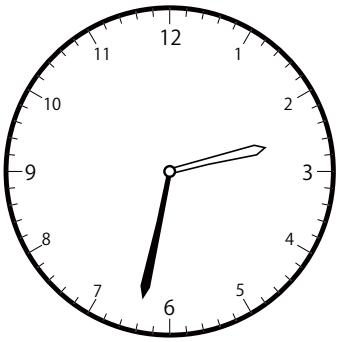

（　　）

③ 8時 12分の時計を見つけよう

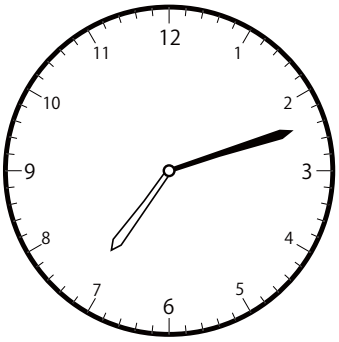

（　　）

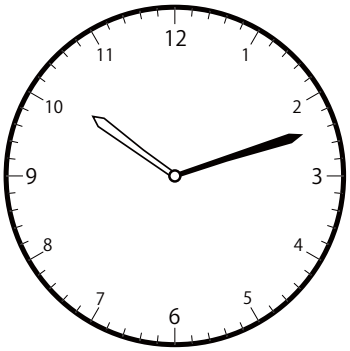

（　　）

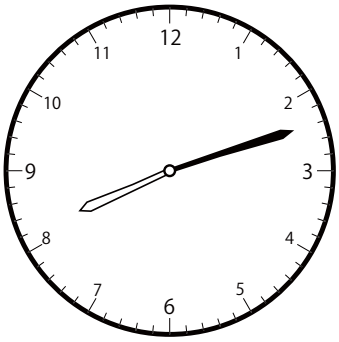

（○）

○○時１分 単位の時計を見つけよう【E3】

問題と同じ時間の時計を見つけて（　）に○をつけましょう。

答え

① 4時26分の時計を見つけよう

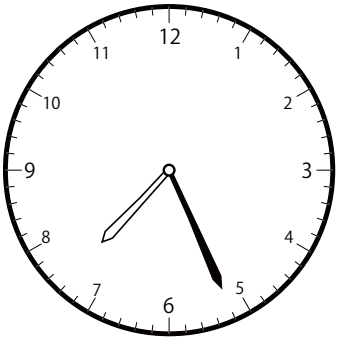

（　　）

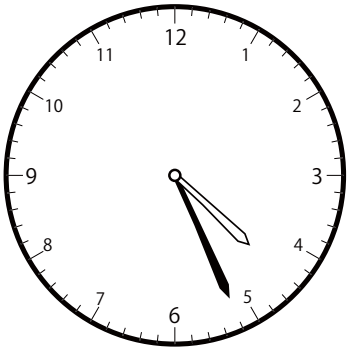

（○）

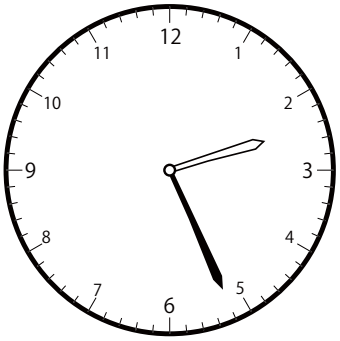

（　　）

② 4時58分の時計を見つけよう

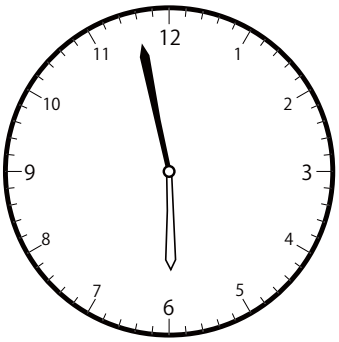

（　　）

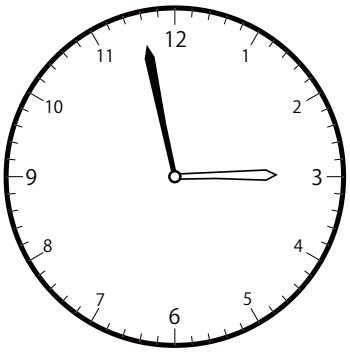

（　　）

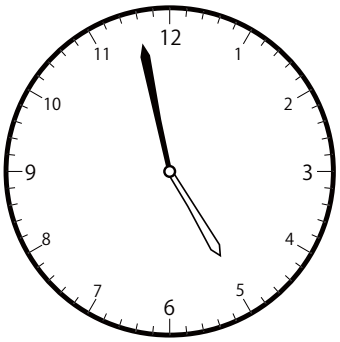

（○）

③ １時31分の時計を見つけよう

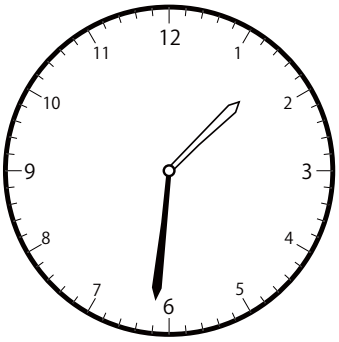

（○）

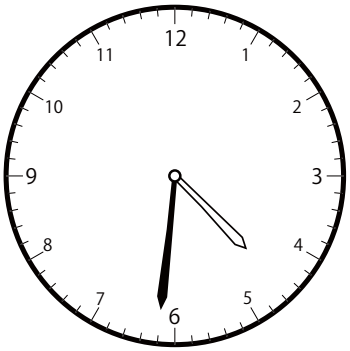

（　　）

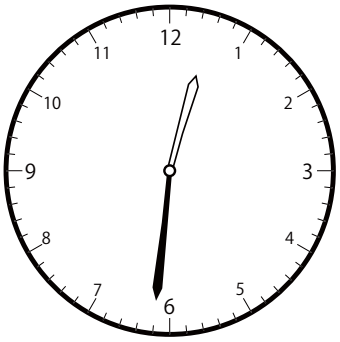

（　　）

○○時１分 単位の時計を見つけよう【E3】

問題と同じ時間の時計を見つけて（　）に○をつけましょう。

答え

① 6時 11分の時計を見つけよう

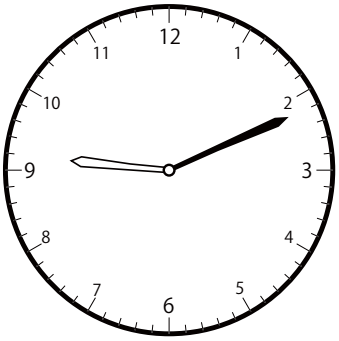

（　　）

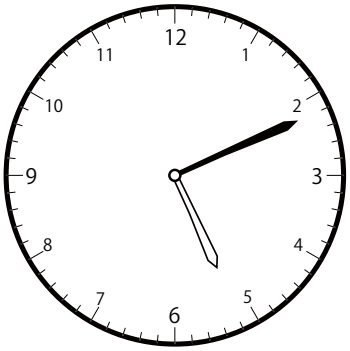

（　　）

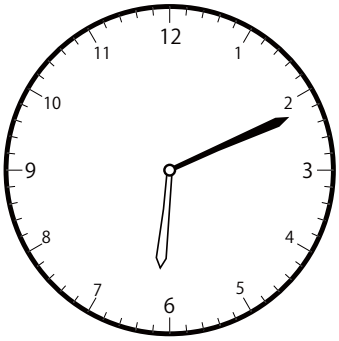

（○）

② 11時 48分の時計を見つけよう

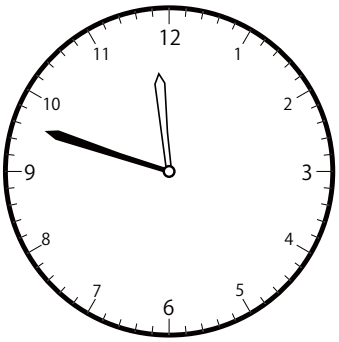

（○）

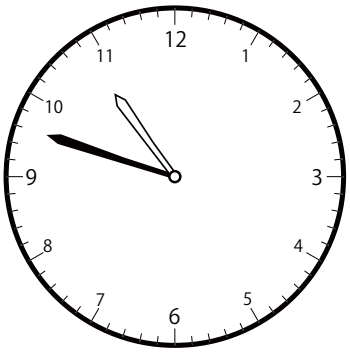

（　　）

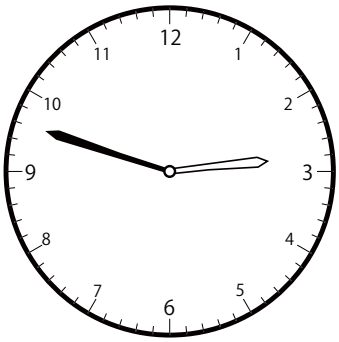

（　　）

③ 7時 51分の時計を見つけよう

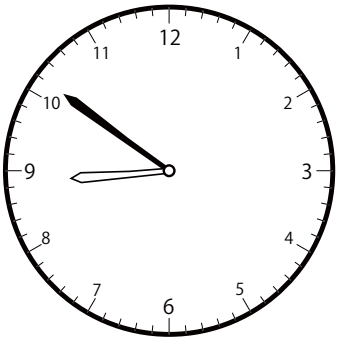

（　　）

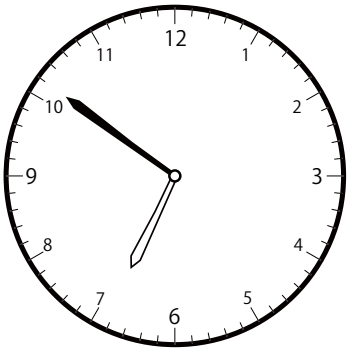

（　　）

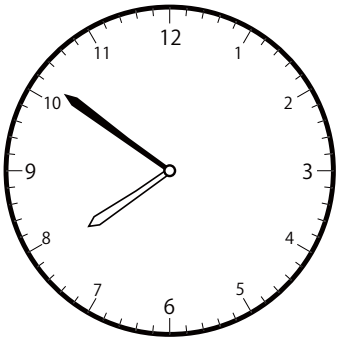

（○）

○○時１分 単位の時計を見つけよう【E3】

問題と同じ時間の時計を見つけて（　）に○をつけましょう。

答え

① 10時 27分の時計を見つけよう

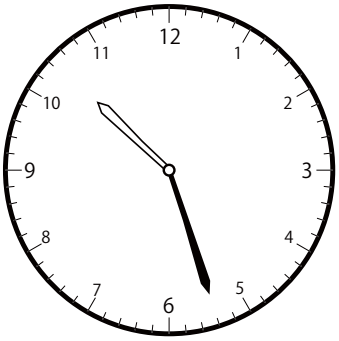

（○）

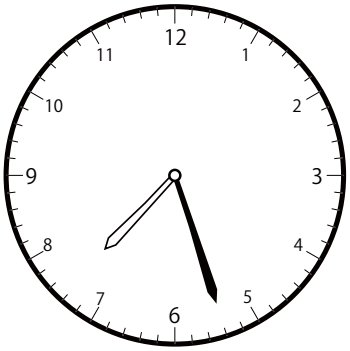

（　）

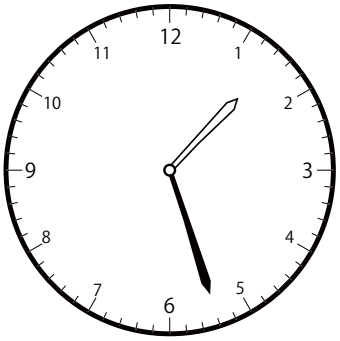

（　）

② 6時 56分の時計を見つけよう

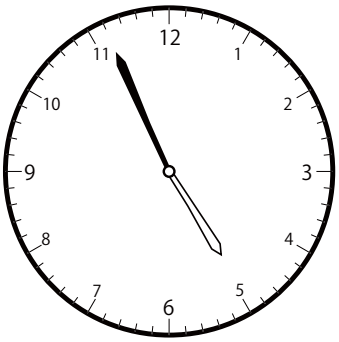

（　）

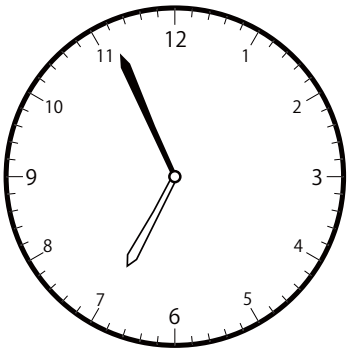

（○）

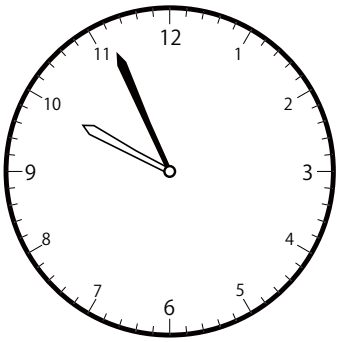

（　）

③ 10時 37分の時計を見つけよう

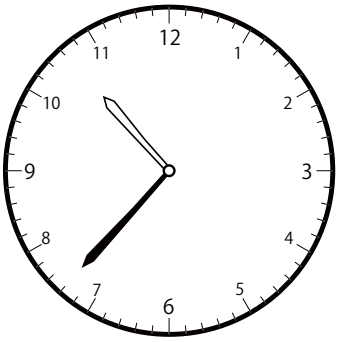

（○）

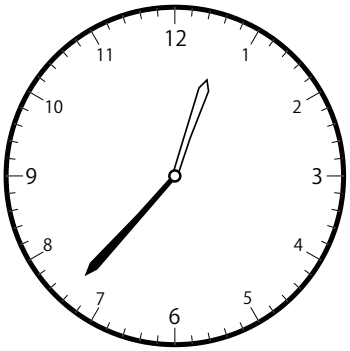

（　）

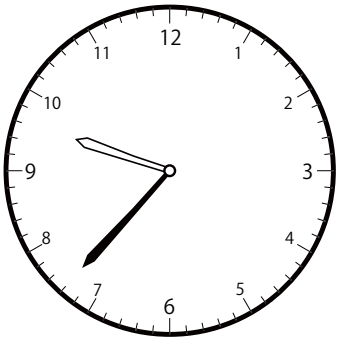

（　）

○○時１分 単位の時計を見つけよう【E3】

問題と同じ時間の時計を見つけて（　）に○をつけましょう。

答え

① １時 22 分の時計を見つけよう

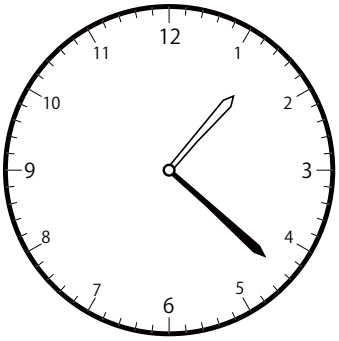

（○）

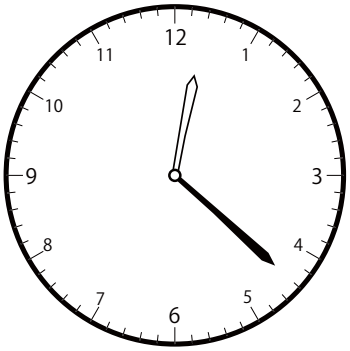

（　　）

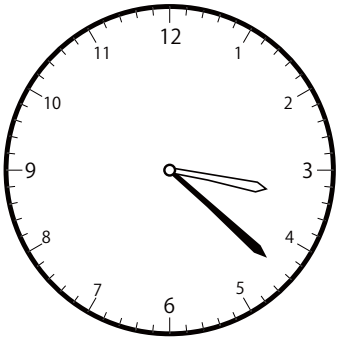

（　　）

② 6 時 36 分の時計を見つけよう

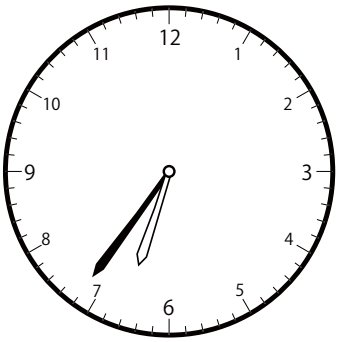

（○）

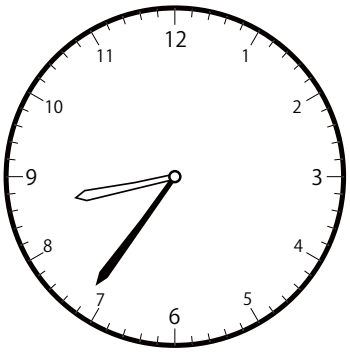

（　　）

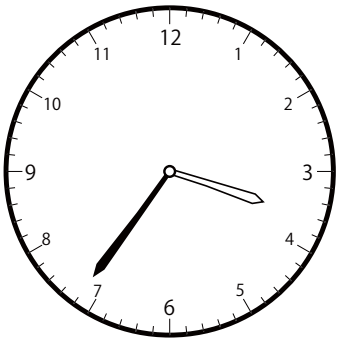

（　　）

③ 7 時 43 分の時計を見つけよう

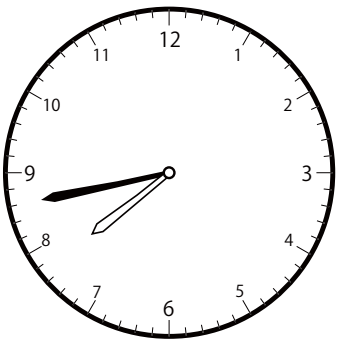

（○）

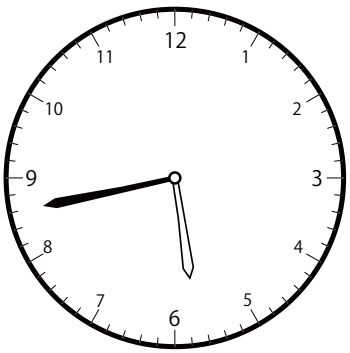

（　　）

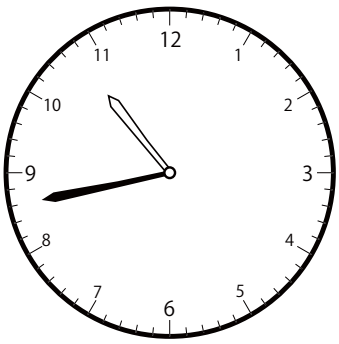

（　　）

○○時１分 単位の時計を見つけよう【E3】

問題と同じ時間の時計を見つけて（　）に○をつけましょう。

答え

① 2時41分の時計を見つけよう

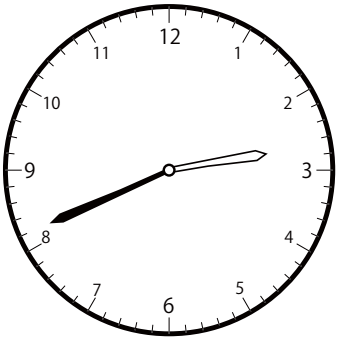

（○）

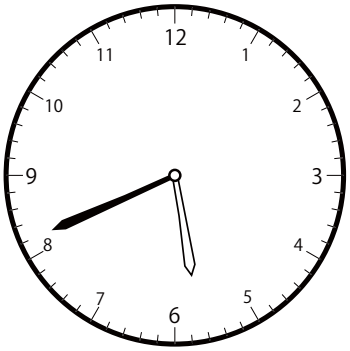

（　　）

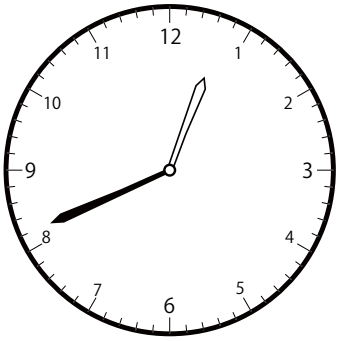

（　　）

② 6時14分の時計を見つけよう

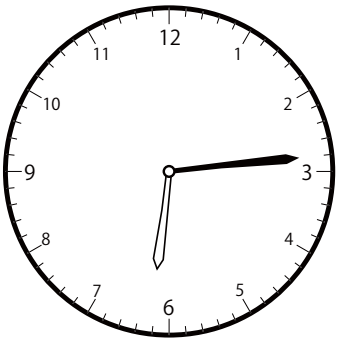

（○）

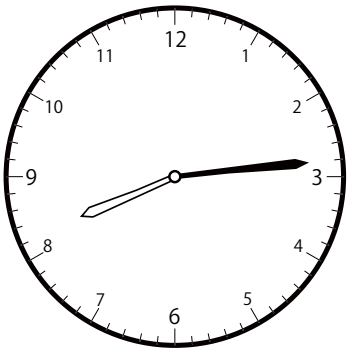

（　　）

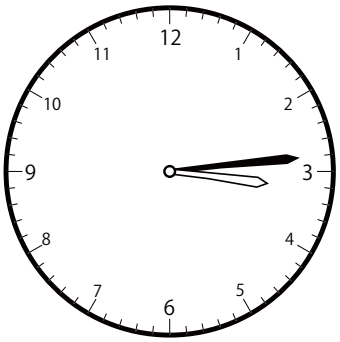

（　　）

③ 11時0分の時計を見つけよう

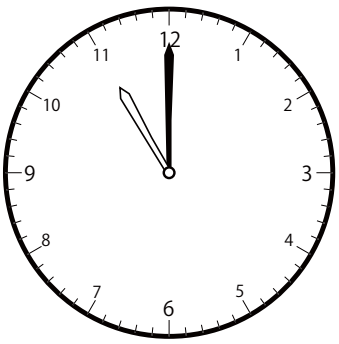

（○）

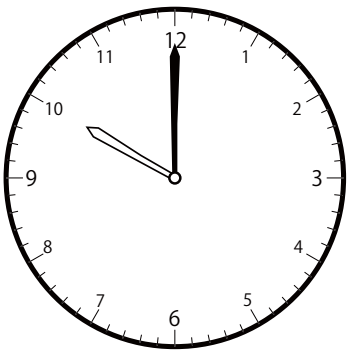

（　　）

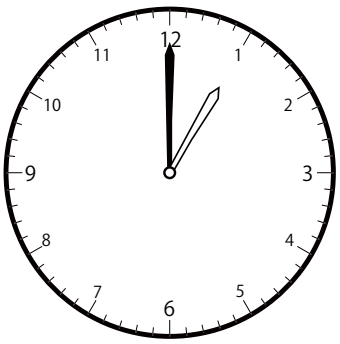

（　　）

○○時１分 単位の時計を見つけよう【E3】

問題と同じ時間の時計を見つけて（　）に○をつけましょう。

答え

① 11時 20分の時計を見つけよう

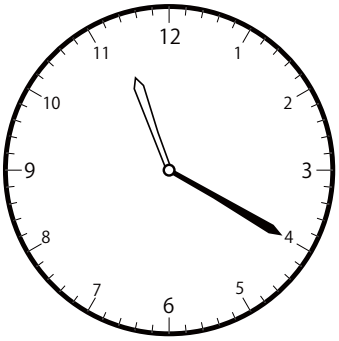

（○）

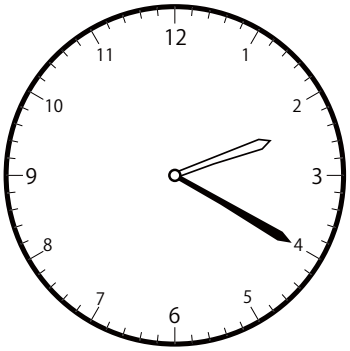

（　）

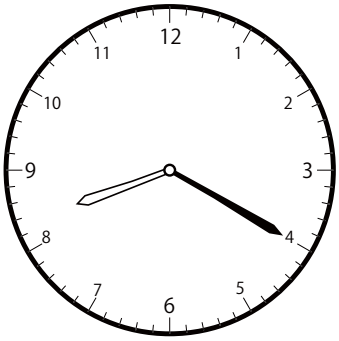

（　）

② １時 53分の時計を見つけよう

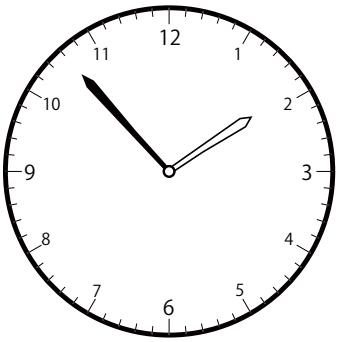

（○）

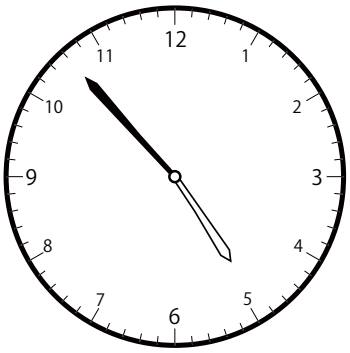

（　）

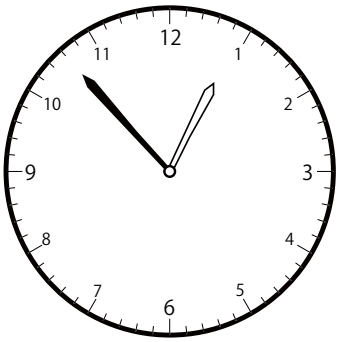

（　）

③ 8時 14分の時計を見つけよう

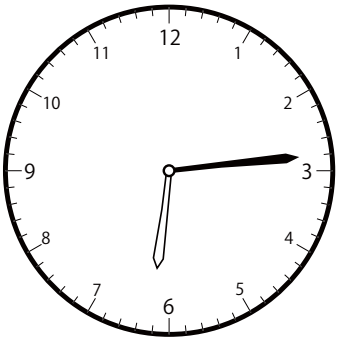

（　）

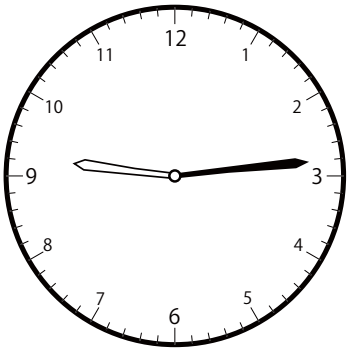

（　）

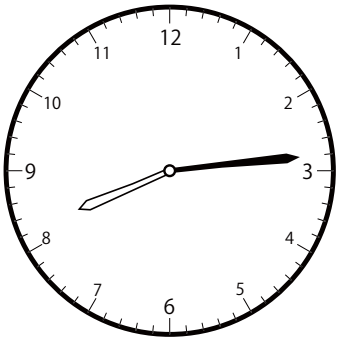

（○）

○○時１分 単位の時計を見つけよう【E3】

問題と同じ時間の時計を見つけて（　）に○をつけましょう。

答え

① 10時 49分の時計を見つけよう

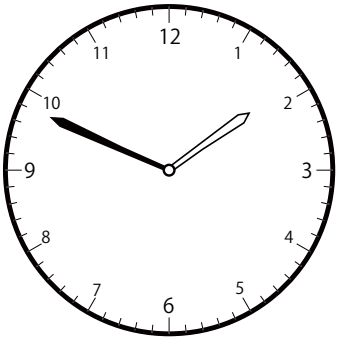

（　　）

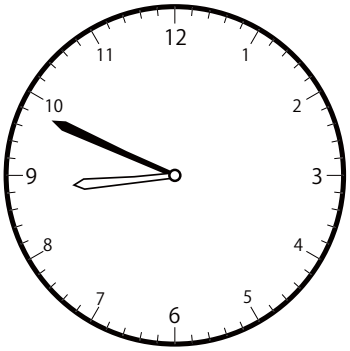

（　　）

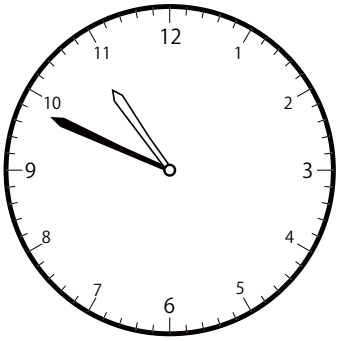

（○）

② 7時 44分の時計を見つけよう

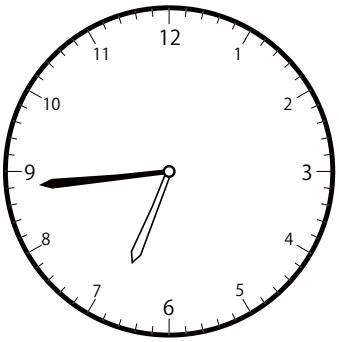

（　　）

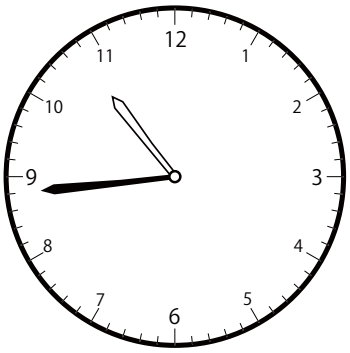

（　　）

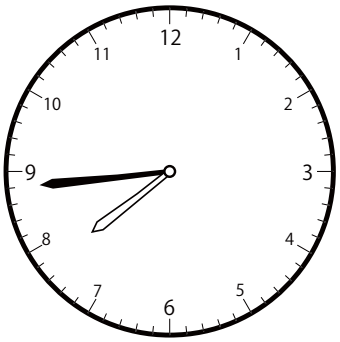

（○）

③ 2時 39分の時計を見つけよう

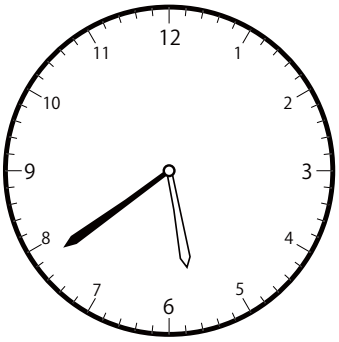

（　　）

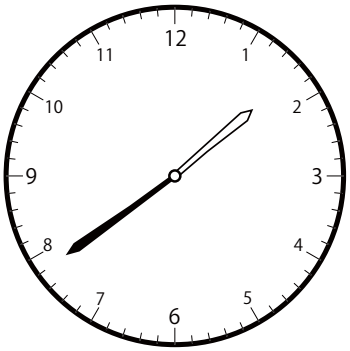

（　　）

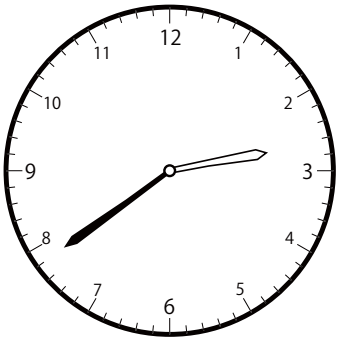

（○）

○○時１分 単位の時計を見つけよう【E3】

問題と同じ時間の時計を見つけて（　）に○をつけましょう。

答え

① １時 50分の時計を見つけよう

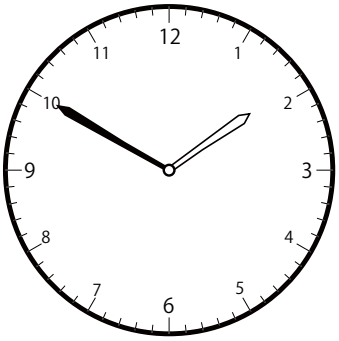

（○）

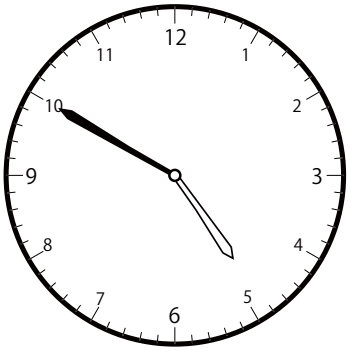

（　　）

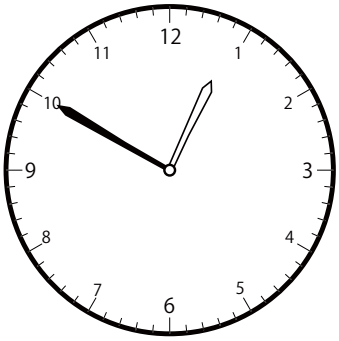

（　　）

② 2時 50分の時計を見つけよう

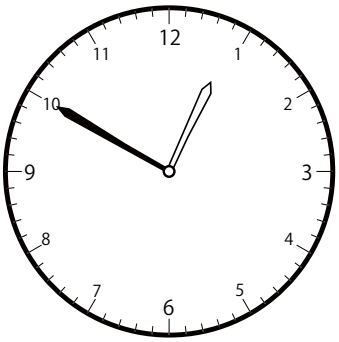

（　　）

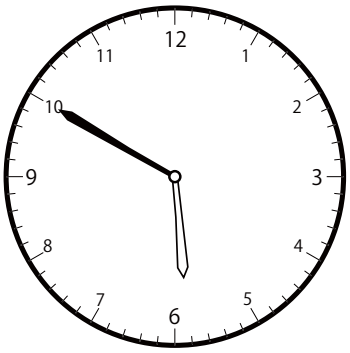

（　　）

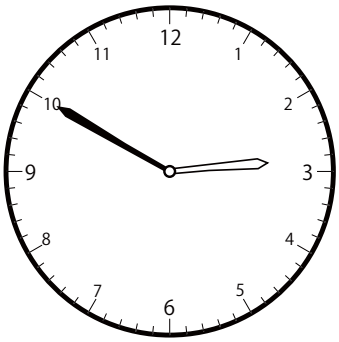

（○）

③ 7時 25分の時計を見つけよう

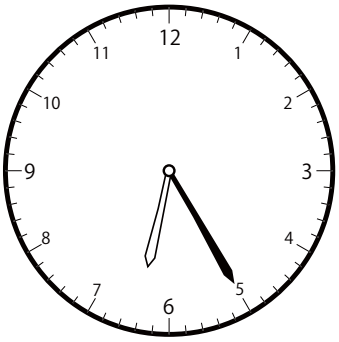

（　　）

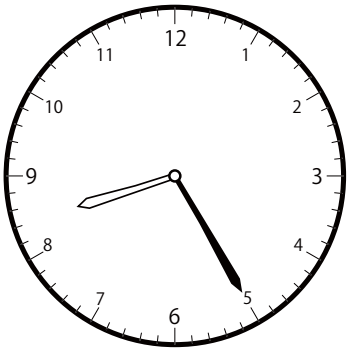

（　　）

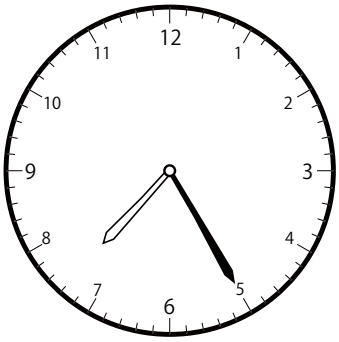

（○）

○○時１分 単位の時計を見つけよう【E3】

問題と同じ時間の時計を見つけて（　）に○をつけましょう。

答え

① 5時56分の時計を見つけよう

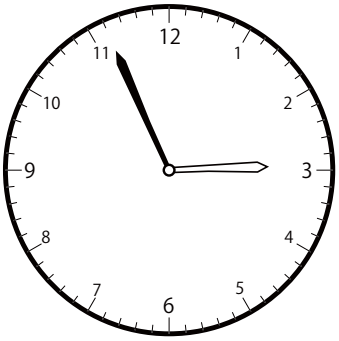

（　　）

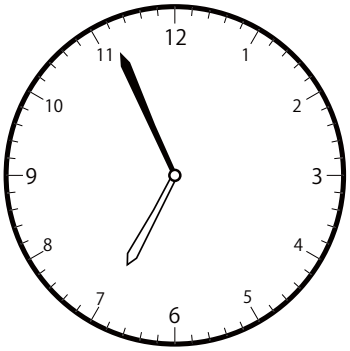

（　　）

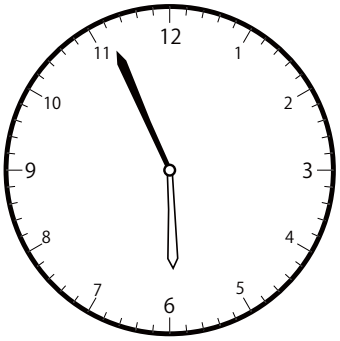

（○）

② １時20分の時計を見つけよう

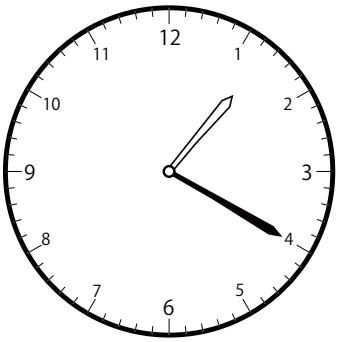

（○）

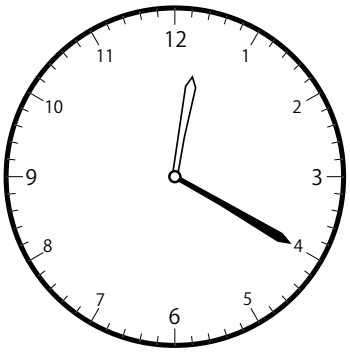

（　　）

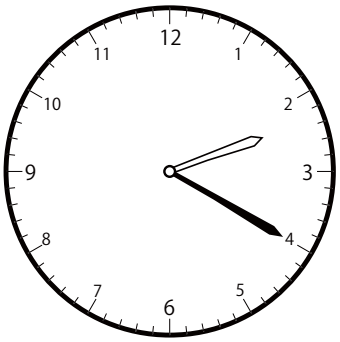

（　　）

③ 8時28分の時計を見つけよう

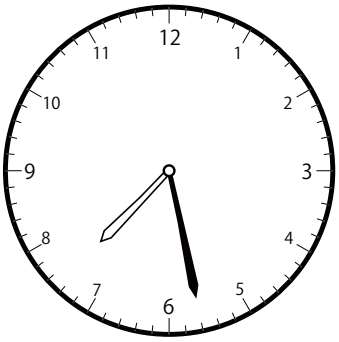

（　　）

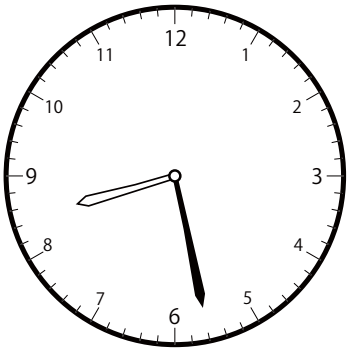

（○）

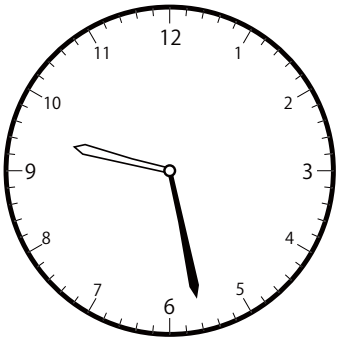

（　　）

○○時１分 単位の時計を見つけよう【E3】

問題と同じ時間の時計を見つけて（　）に○をつけましょう。

答え

① 3時 59分の時計を見つけよう

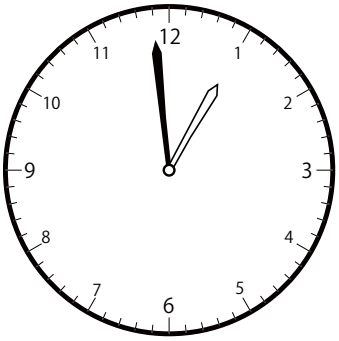

（　　）

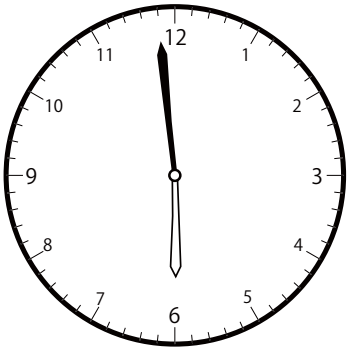

（　　）

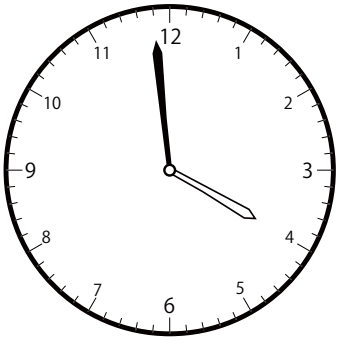

（○）

② 2時 19分の時計を見つけよう

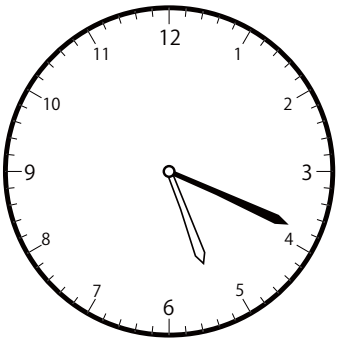

（　　）

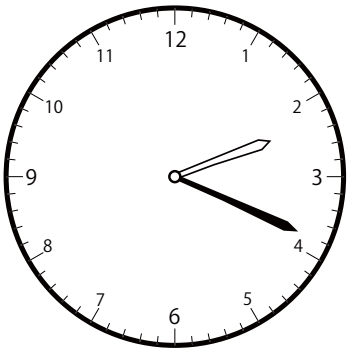

（○）

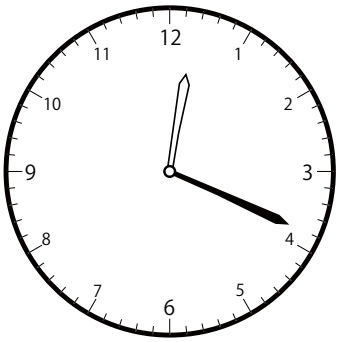

（　　）

③ 12時 6分の時計を見つけよう

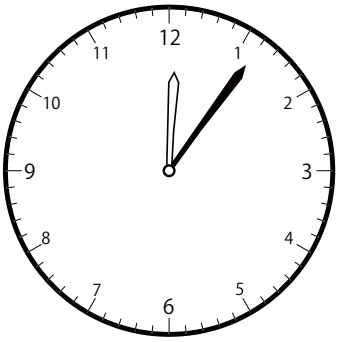

（○）

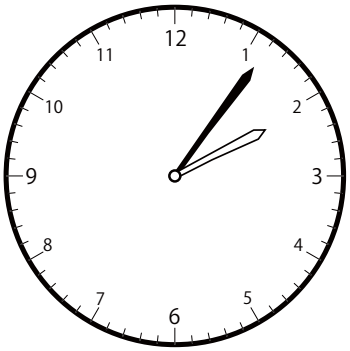

（　　）

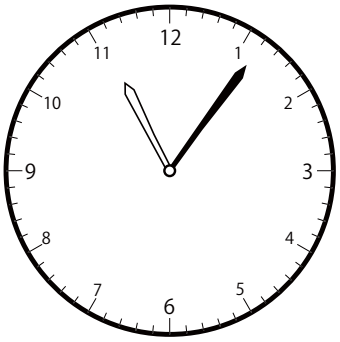

（　　）

○○時１分 単位の時計を見つけよう【E3】

問題と同じ時間の時計を見つけて（　）に○をつけましょう。

答え

① １時 40 分の時計を見つけよう

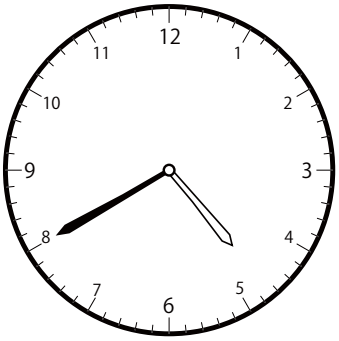

（　　）

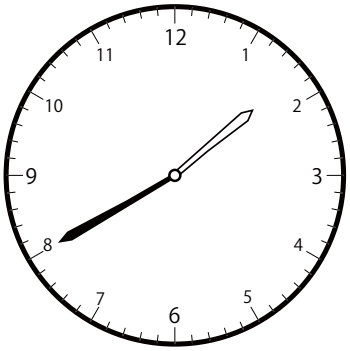

（○）

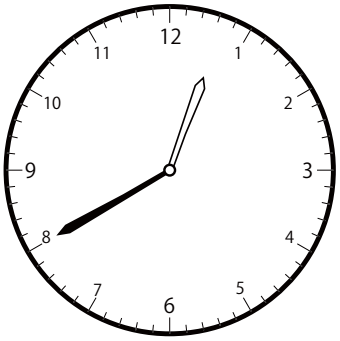

（　　）

② １時 29 分の時計を見つけよう

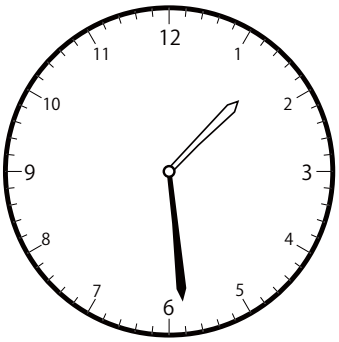

（○）

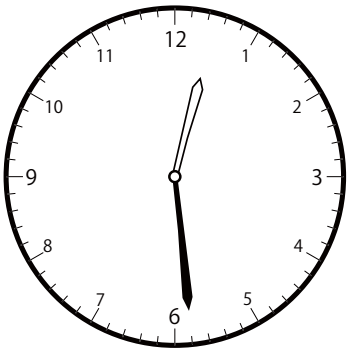

（　　）

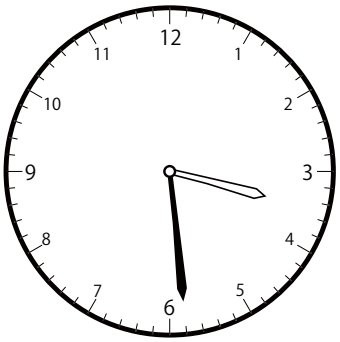

（　　）

③ 8 時 43 分の時計を見つけよう

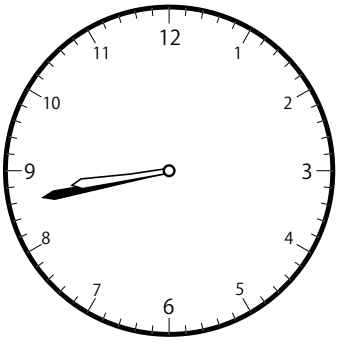

（○）

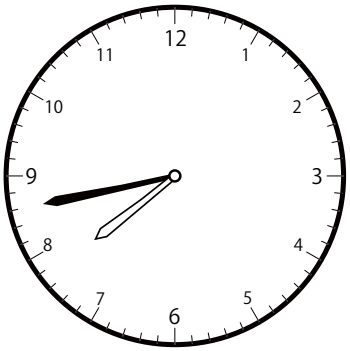

（　　）

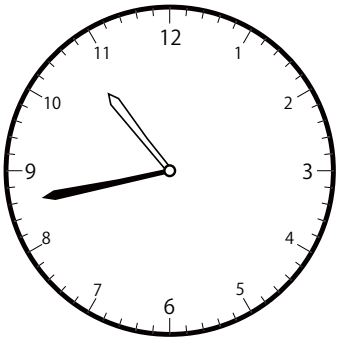

（　　）

○○時１分 単位の時計を見つけよう【E3】

問題と同じ時間の時計を見つけて（　）に○をつけましょう。

答え

① 4時 8分の時計を見つけよう

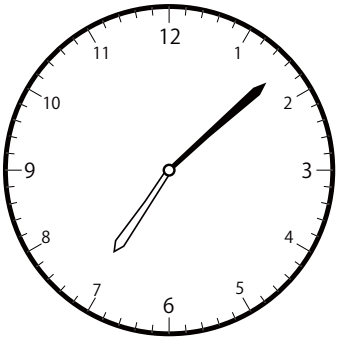

（　　）

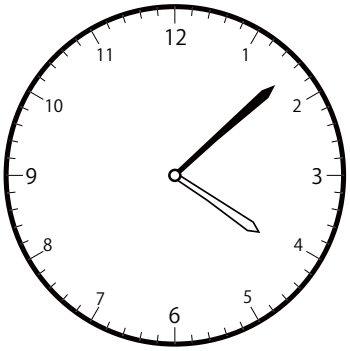

（○）

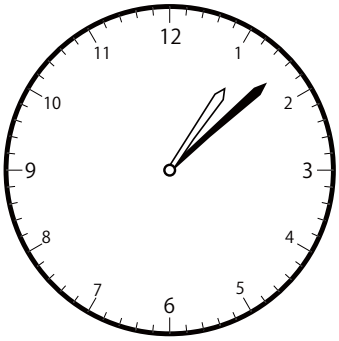

（　　）

② 3時 53分の時計を見つけよう

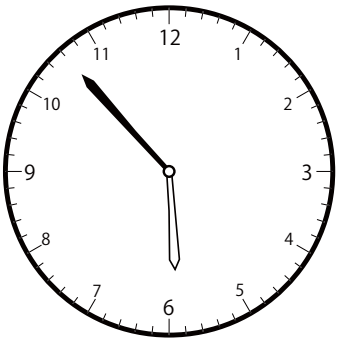

（　　）

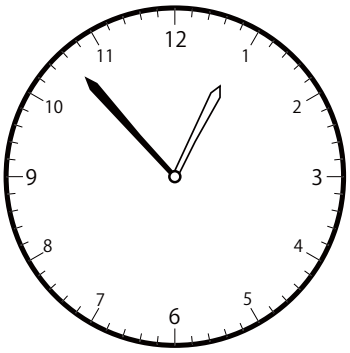

（　　）

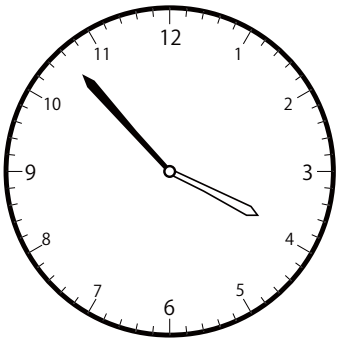

（○）

③ 7時 52分の時計を見つけよう

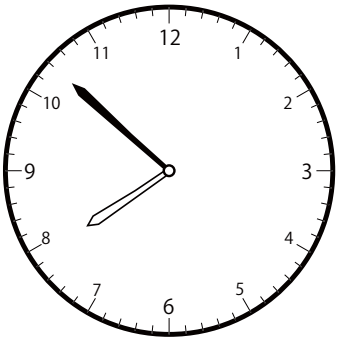

（○）

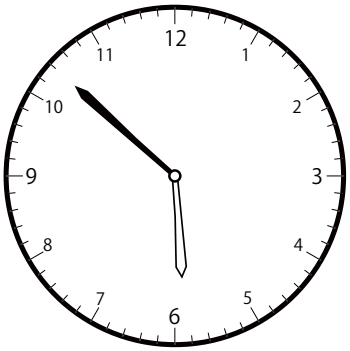

（　　）

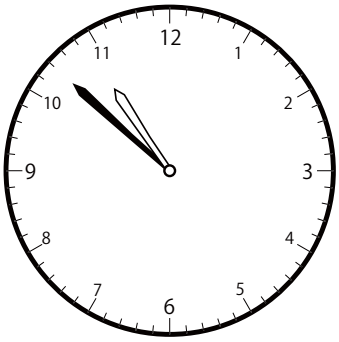

（　　）

○○時１分 単位の時計を見つけよう【E3】

問題と同じ時間の時計を見つけて（　）に○をつけましょう。

答え

① 12時 52分の時計を見つけよう

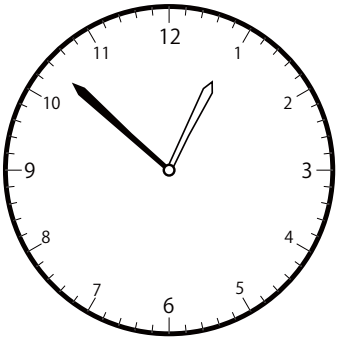

（○）

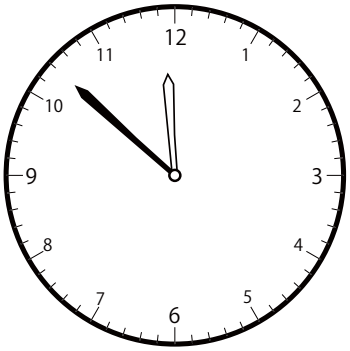

（　）

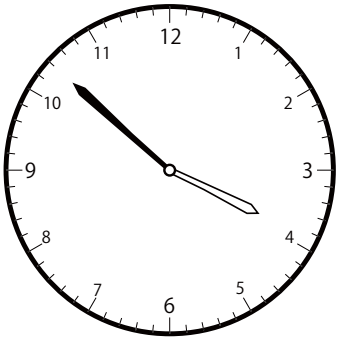

（　）

② 2時 21分の時計を見つけよう

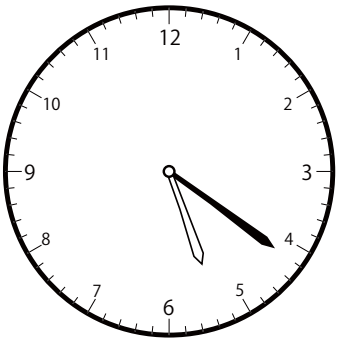

（　）

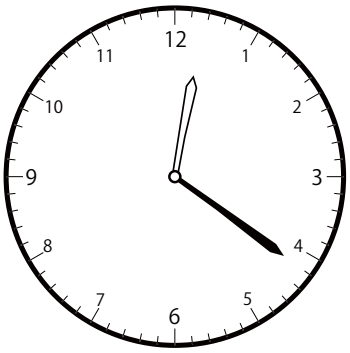

（　）

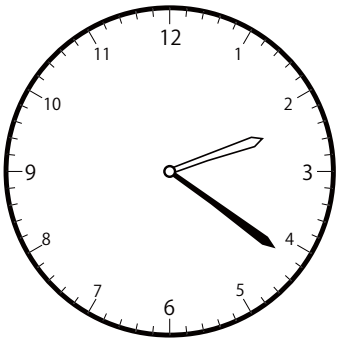

（○）

③ 4時 36分の時計を見つけよう

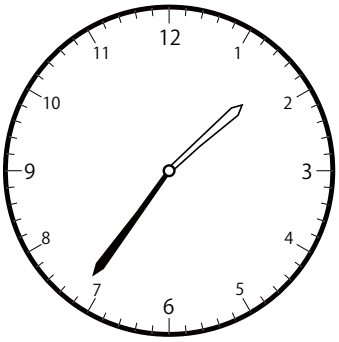

（　）

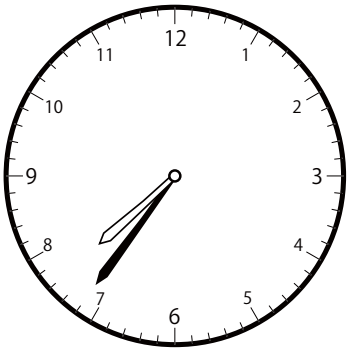

（　）

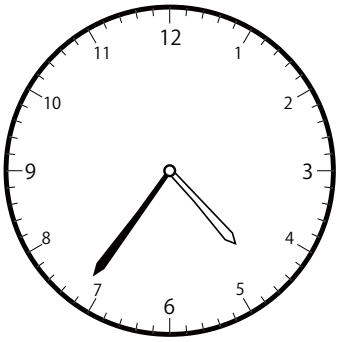

（○）

○○時１分 単位の時計を見つけよう【E3】

問題と同じ時間の時計を見つけて（　）に○をつけましょう。

答え

① 8時21分の時計を見つけよう

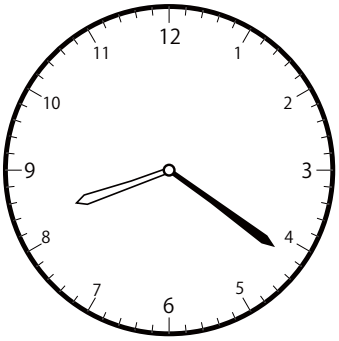

（○）

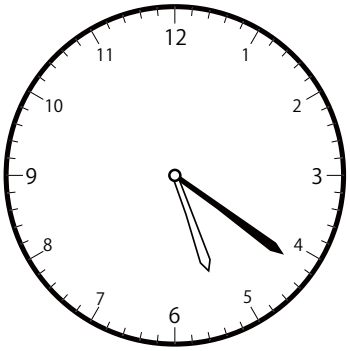

（　）

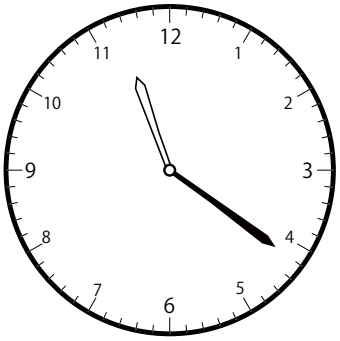

（　）

② 3時38分の時計を見つけよう

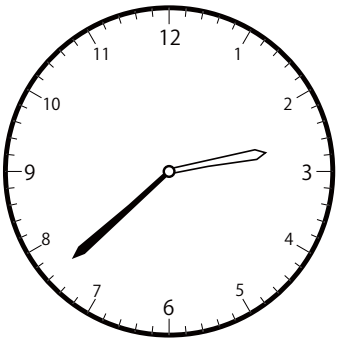

（　）

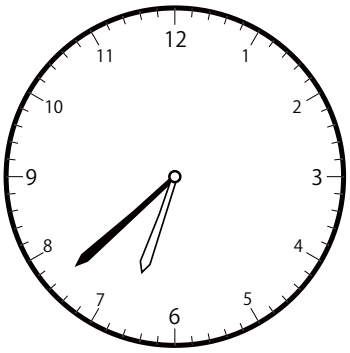

（　）

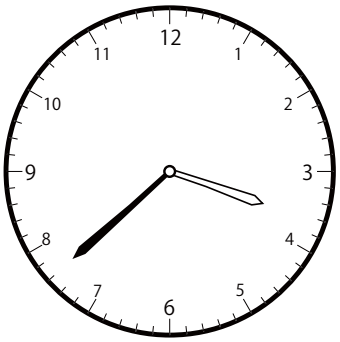

（○）

③ 12時37分の時計を見つけよう

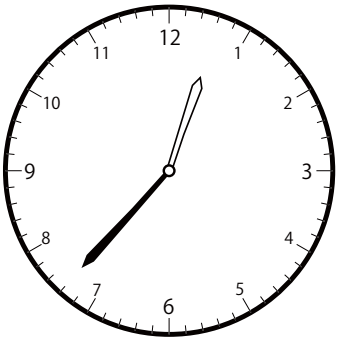

（○）

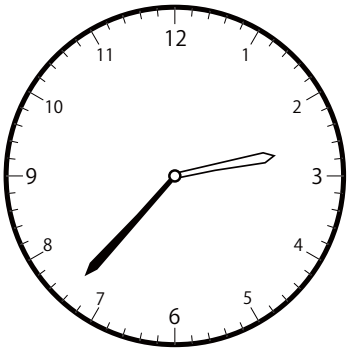

（　）

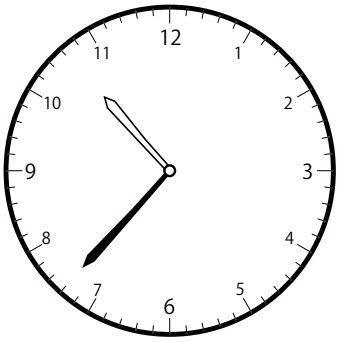

（　）