○○時１分 単位の時計を見つけよう【E2】

問題と同じ時間の時計を見つけて（　）に○をつけましょう。

答え

① 7時40分の時計を見つけよう

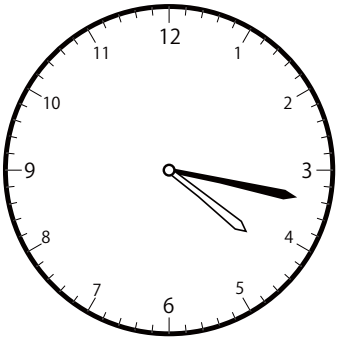

（　　）

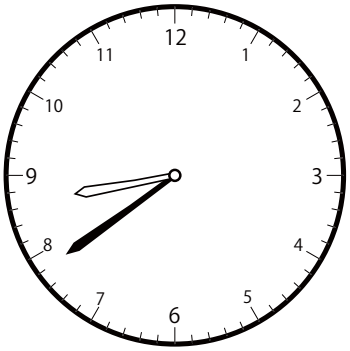

（　　）

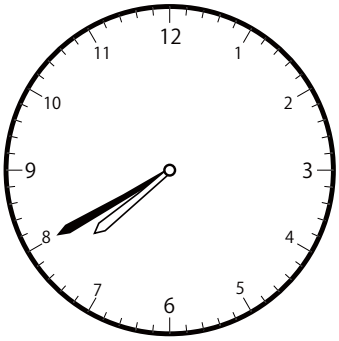

（○）

② 4時39分の時計を見つけよう

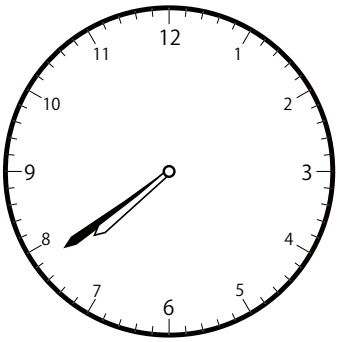

（　　）

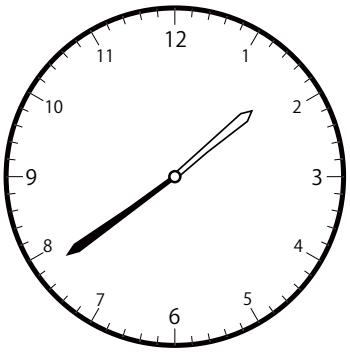

（　　）

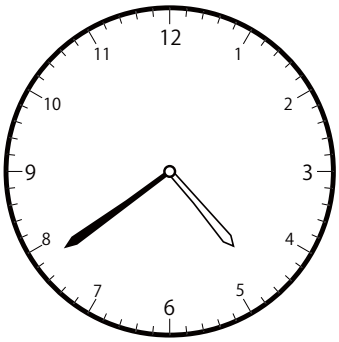

（○）

③ 11時5分の時計を見つけよう

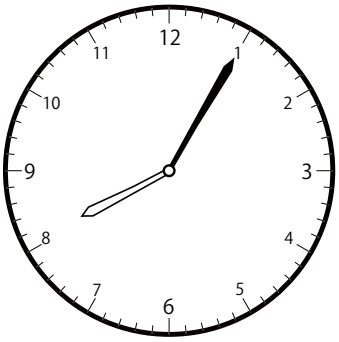

（　　）

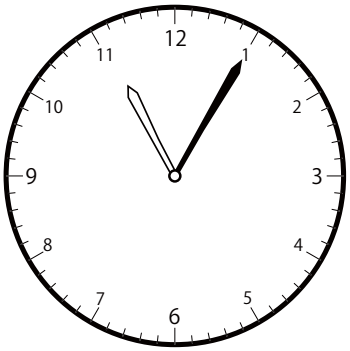

（○）

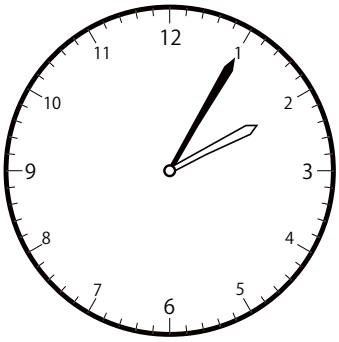

（　　）

○○時１分 単位の時計を見つけよう【E2】

問題と同じ時間の時計を見つけて（　）に○をつけましょう。

答え

① 12時 4分の時計を見つけよう

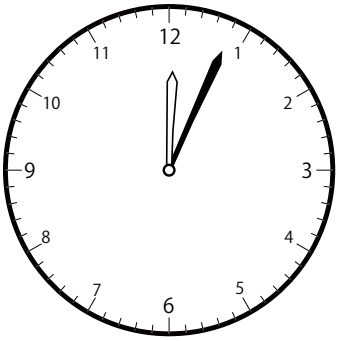

（○）

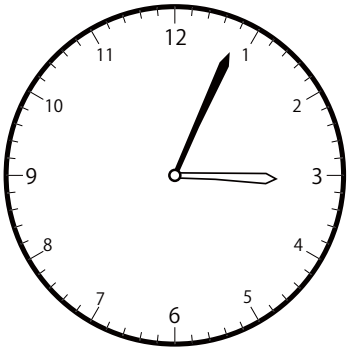

（　）

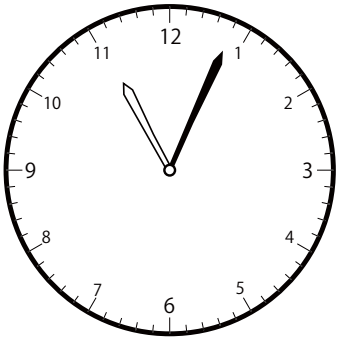

（　）

② 11時 9分の時計を見つけよう

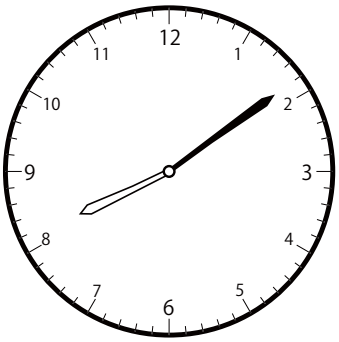

（　）

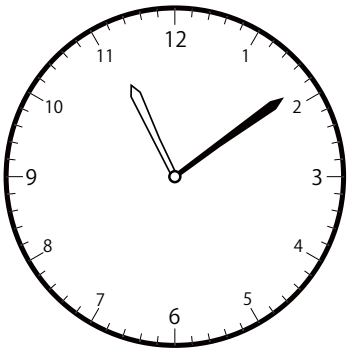

（○）

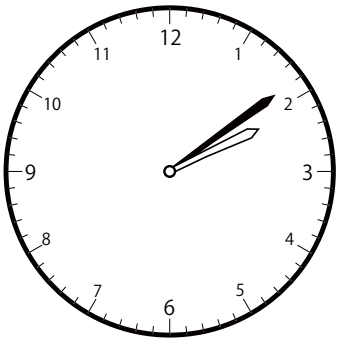

（　）

③ 12時 34分の時計を見つけよう

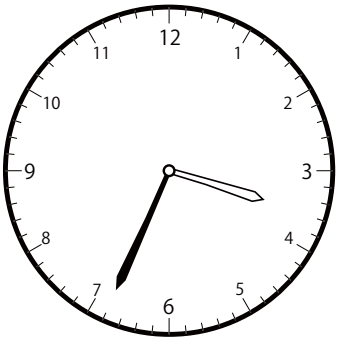

（　）

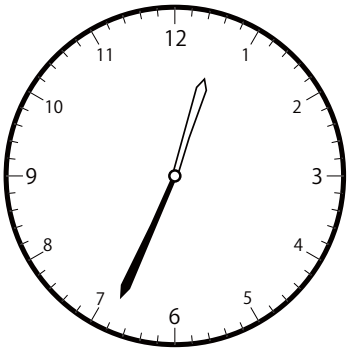

（○）

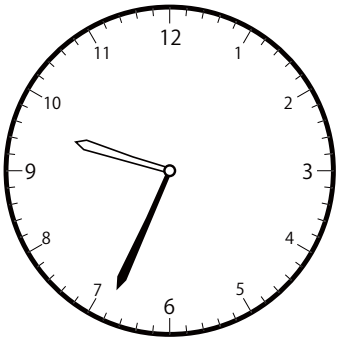

（　）

○○時１分 単位の時計を見つけよう【E2】

問題と同じ時間の時計を見つけて（　）に○をつけましょう。

答え

① 3時 39分の時計を見つけよう

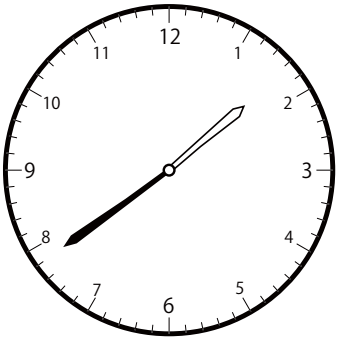

（　　）

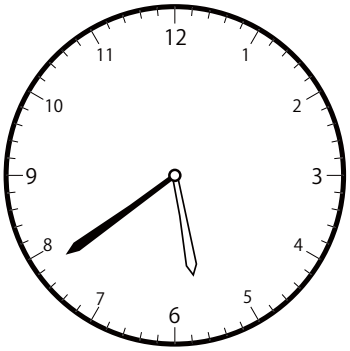

（　　）

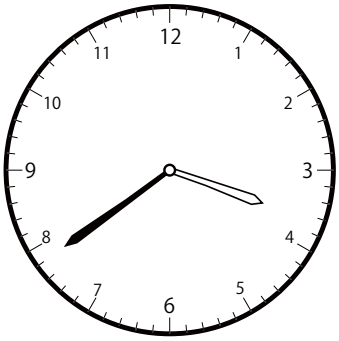

（○）

② 11時 50分の時計を見つけよう

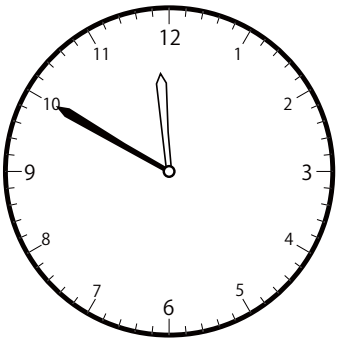

（○）

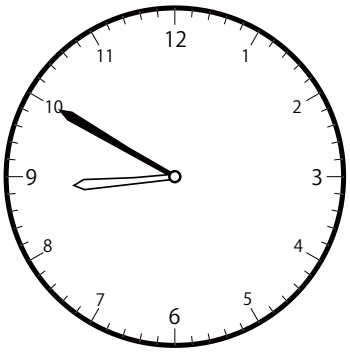

（　　）

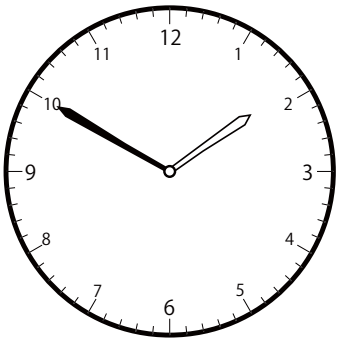

（　　）

③ 6時 15分の時計を見つけよう

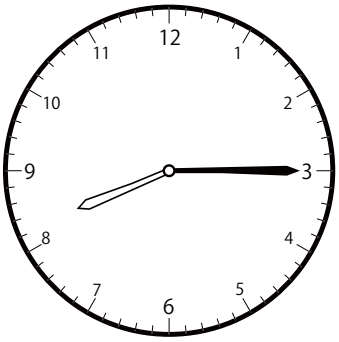

（　　）

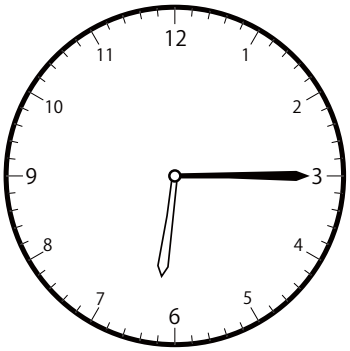

（○）

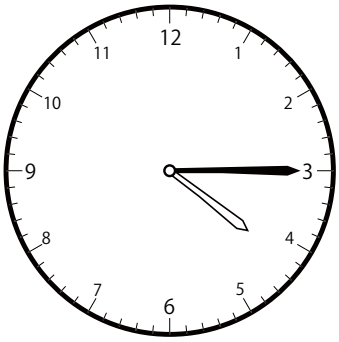

（　　）

○○時１分 単位の時計を見つけよう【E2】

問題と同じ時間の時計を見つけて（　）に○をつけましょう。

答え

① 10時 25分の時計を見つけよう

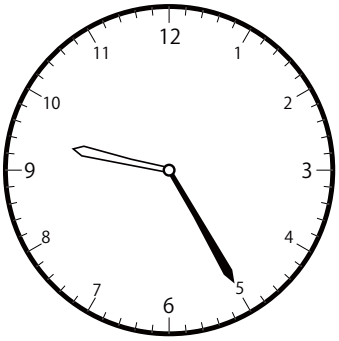

（　　）

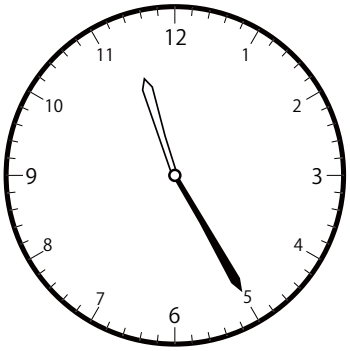

（　　）

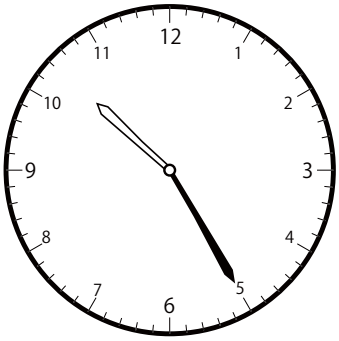

（○）

② 4時 27分の時計を見つけよう

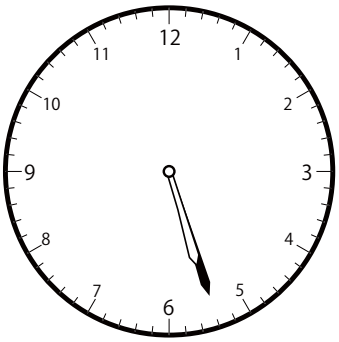

（　　）

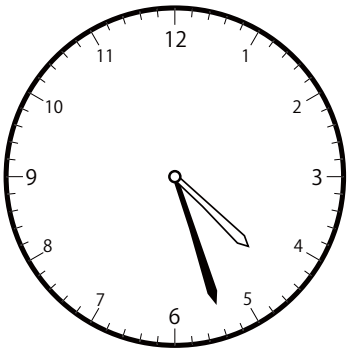

（○）

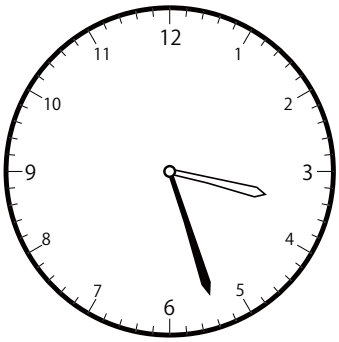

（　　）

③ １時 48分の時計を見つけよう

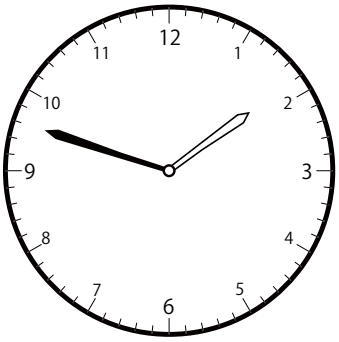

（○）

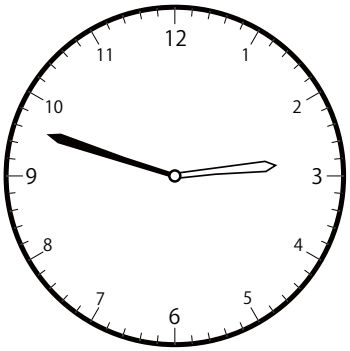

（　　）

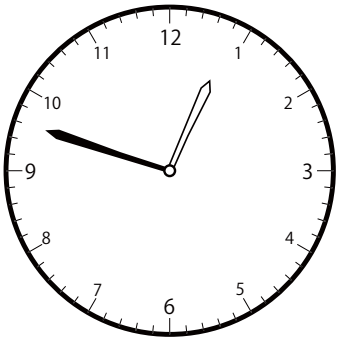

（　　）

○○時１分 単位の時計を見つけよう【E2】

問題と同じ時間の時計を見つけて（　）に○をつけましょう。

答え

① 12時 18分の時計を見つけよう

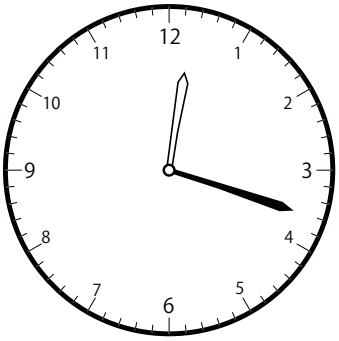

（○）

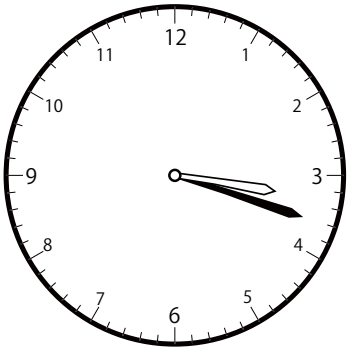

（　　）

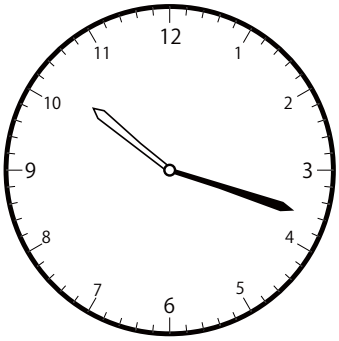

（　　）

② 12時 53分の時計を見つけよう

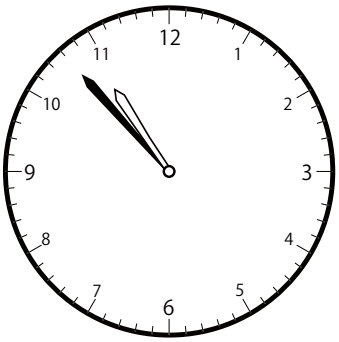

（　　）

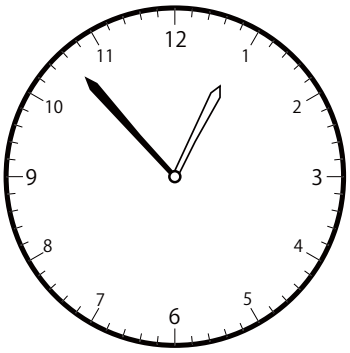

（○）

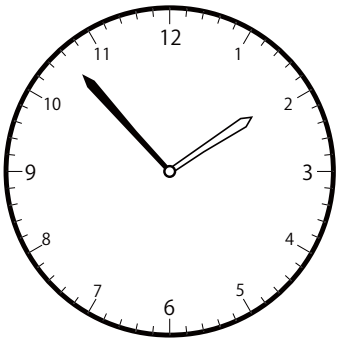

（　　）

③ 8時 44分の時計を見つけよう

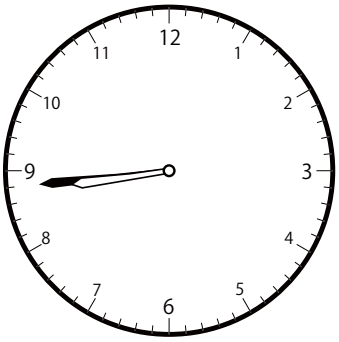

（○）

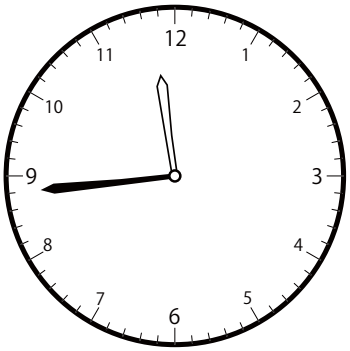

（　　）

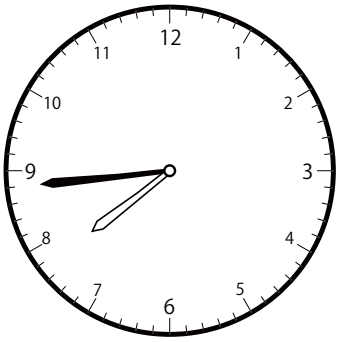

（　　）

○○時１分 単位の時計を見つけよう【E2】

問題と同じ時間の時計を見つけて（　）に○をつけましょう。

答え

① 8時 8分の時計を見つけよう

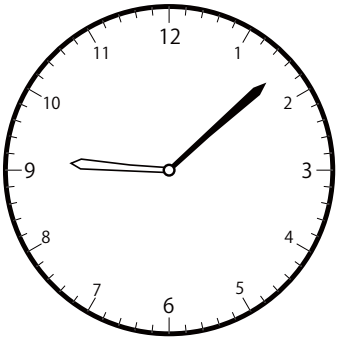

（　　）

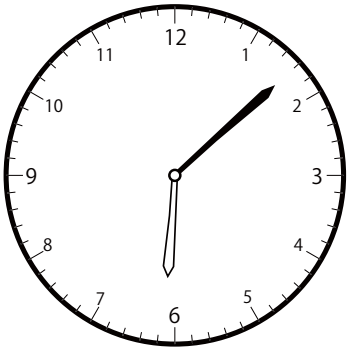

（　　）

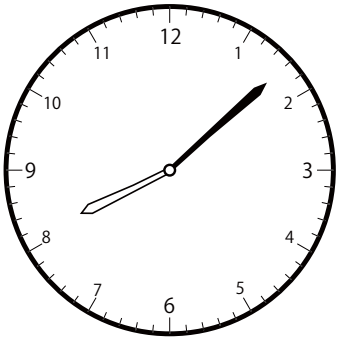

（○）

② 6時 18分の時計を見つけよう

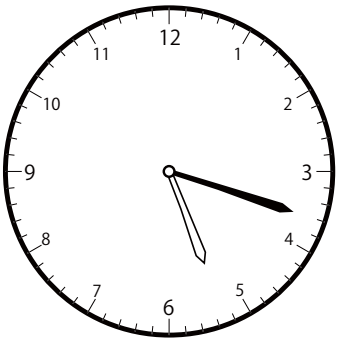

（　　）

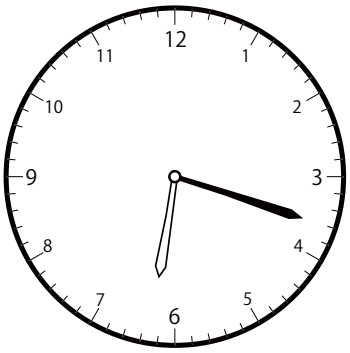

（○）

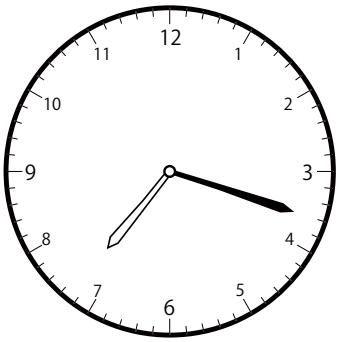

（　　）

③ 6時 43分の時計を見つけよう

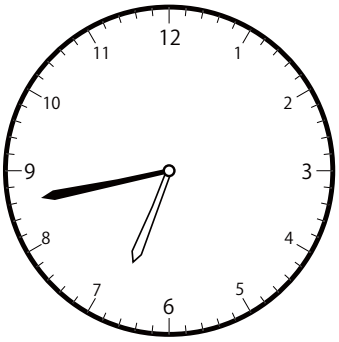

（○）

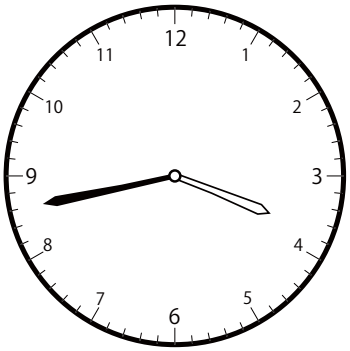

（　　）

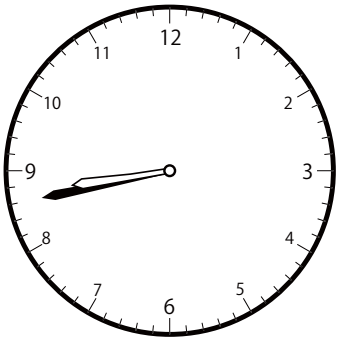

（　　）

○○時１分 単位の時計を見つけよう【E2】

問題と同じ時間の時計を見つけて（　）に○をつけましょう。

答え

① 8時 9分の時計を見つけよう

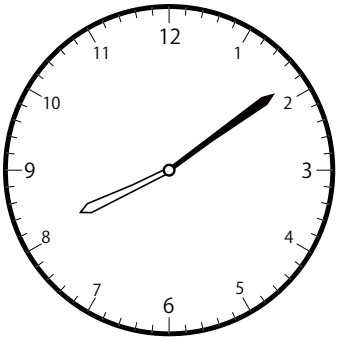

（○）

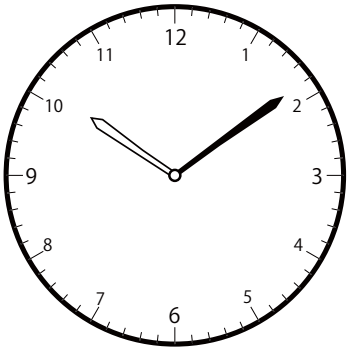

（　　）

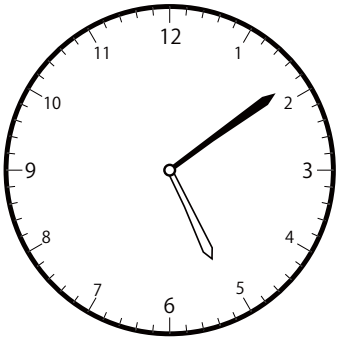

（　　）

② 9時 59分の時計を見つけよう

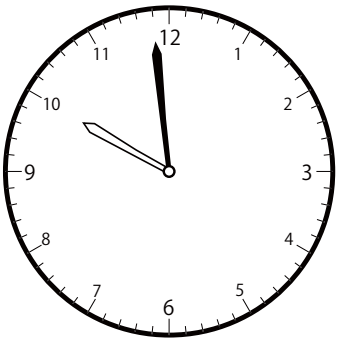

（○）

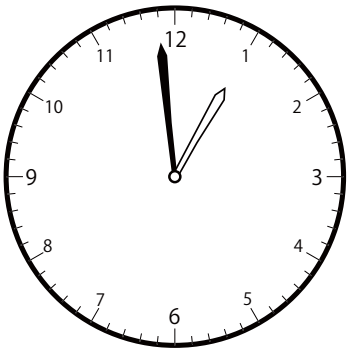

（　　）

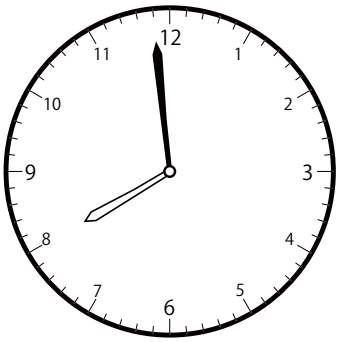

（　　）

③ 5時 46分の時計を見つけよう

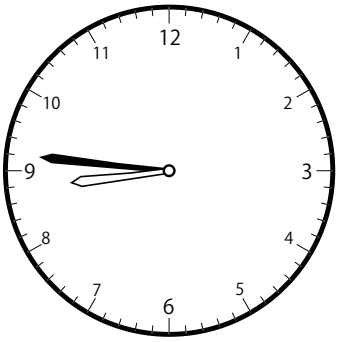

（　　）

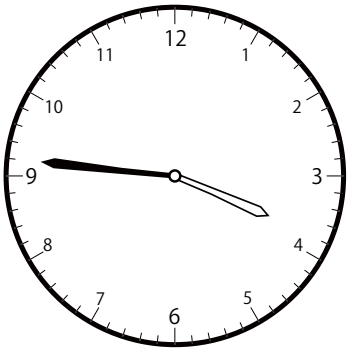

（　　）

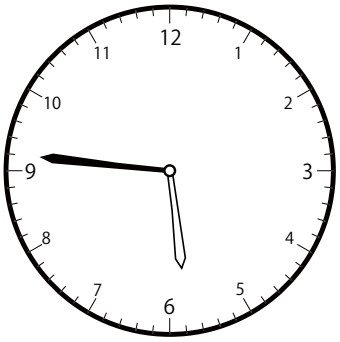

（○）

○○時１分 単位の時計を見つけよう【E2】

問題と同じ時間の時計を見つけて（　）に○をつけましょう。

答え

① 5時34分の時計を見つけよう

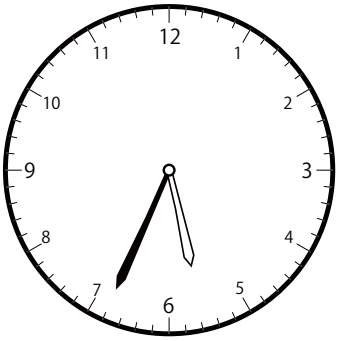

（○）

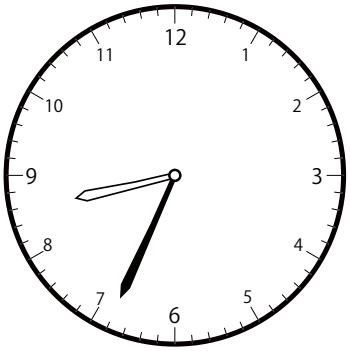

（　）

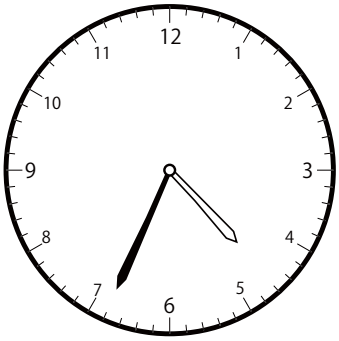

（　）

② 7時18分の時計を見つけよう

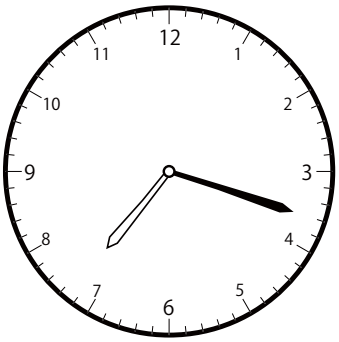

（○）

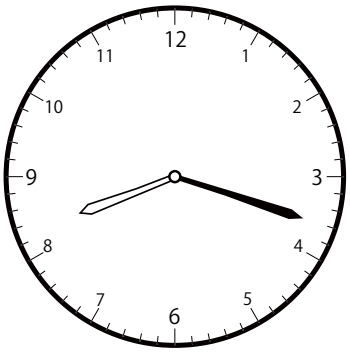

（　）

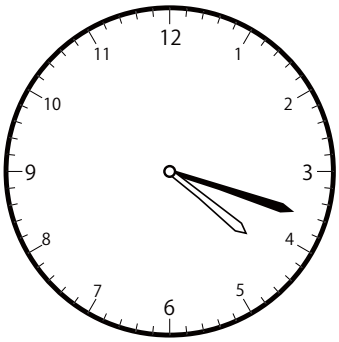

（　）

③ 6時53分の時計を見つけよう

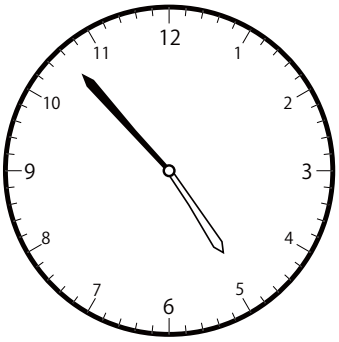

（　）

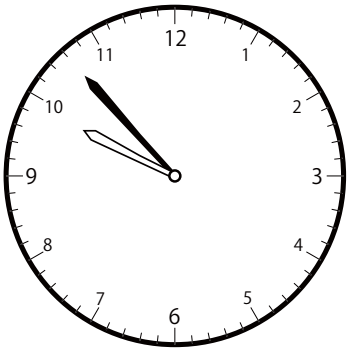

（　）

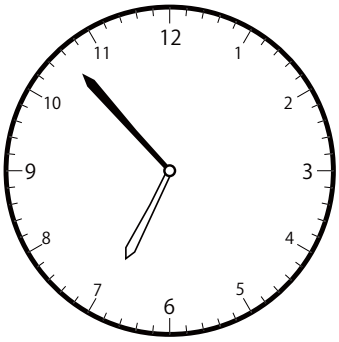

（○）

○○時１分 単位の時計を見つけよう【E2】

問題と同じ時間の時計を見つけて（　）に○をつけましょう。

答え

① 7時33分の時計を見つけよう

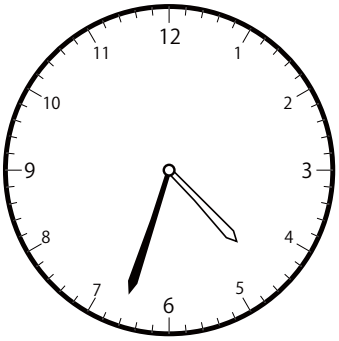

（　　）

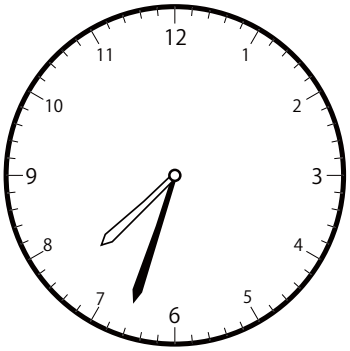

（○）

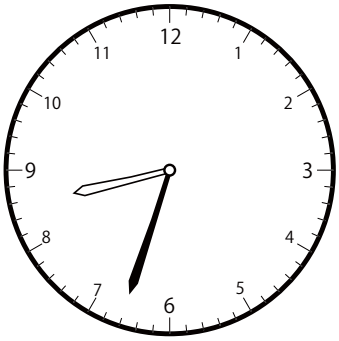

（　　）

② 5時 8分の時計を見つけよう

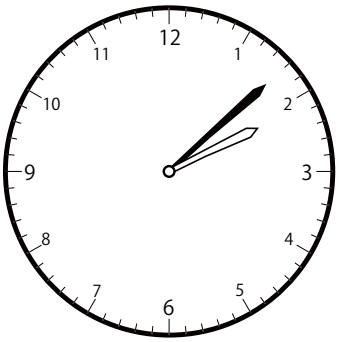

（　　）

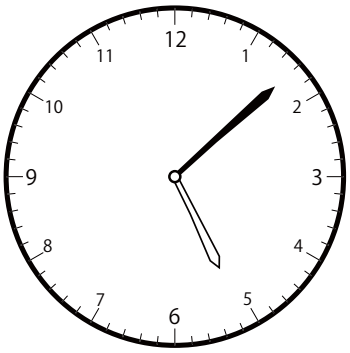

（○）

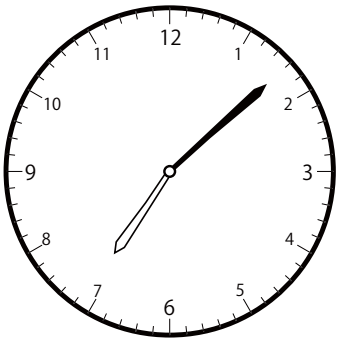

（　　）

③ 9時 9分の時計を見つけよう

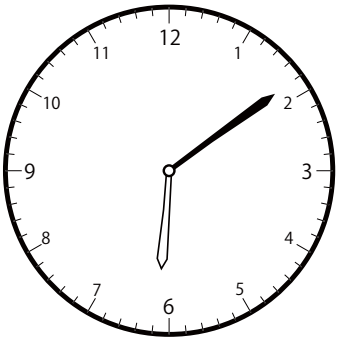

（　　）

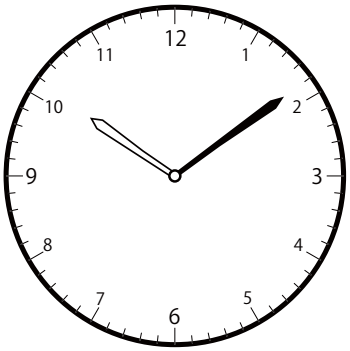

（　　）

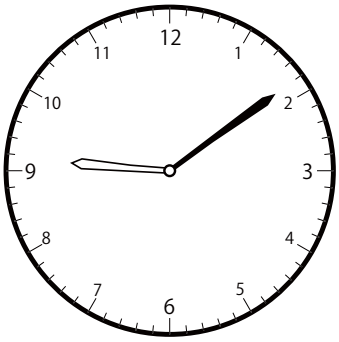

（○）

○○時１分 単位の時計を見つけよう【E2】

問題と同じ時間の時計を見つけて（　）に○をつけましょう。

答え

① 7時26分の時計を見つけよう

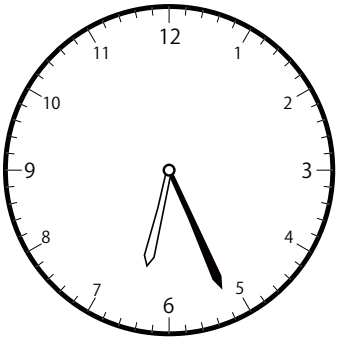

（　　）

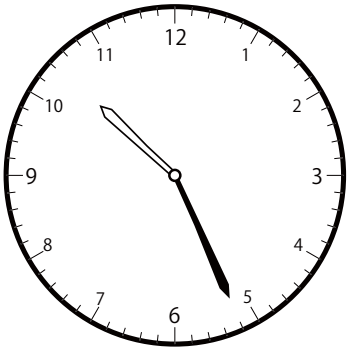

（　　）

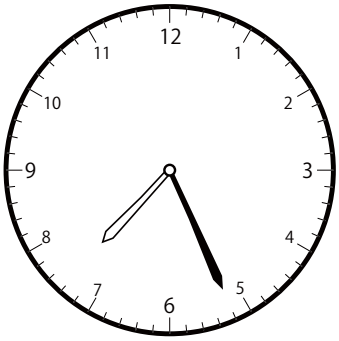

（○）

② 6時54分の時計を見つけよう

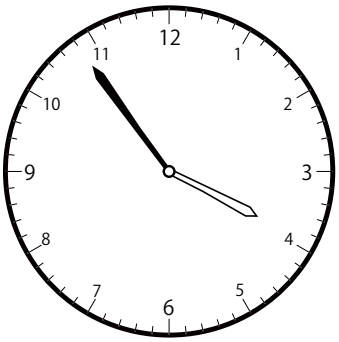

（　　）

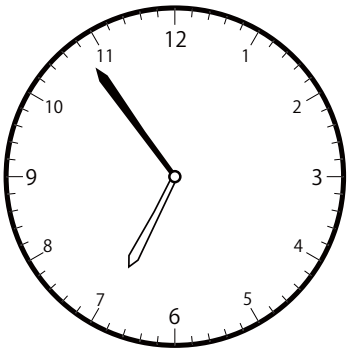

（○）

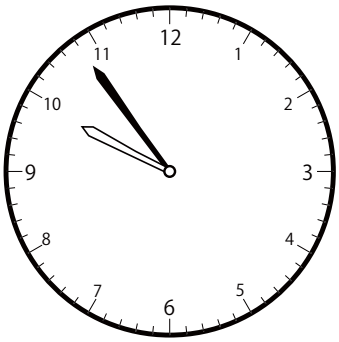

（　　）

③ 2時11分の時計を見つけよう

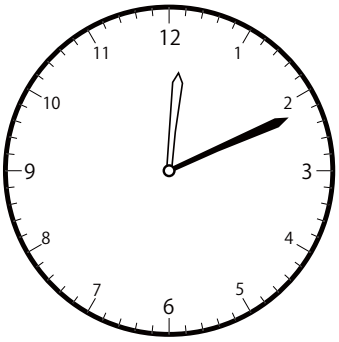

（　　）

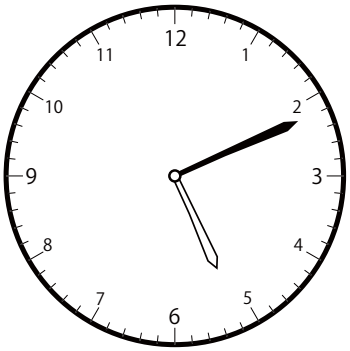

（　　）

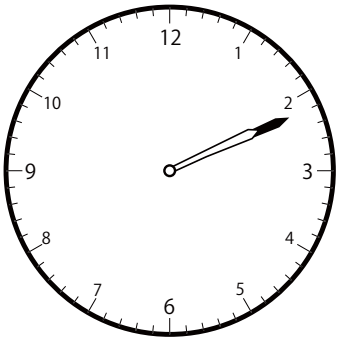

（○）

○○時１分 単位の時計を見つけよう【E2】

問題と同じ時間の時計を見つけて（　）に○をつけましょう。

答え

① 2時29分の時計を見つけよう

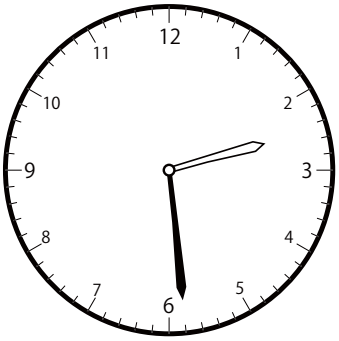

（○）

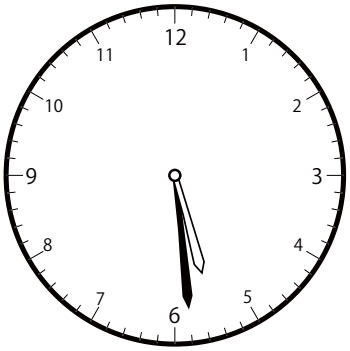

（　　）

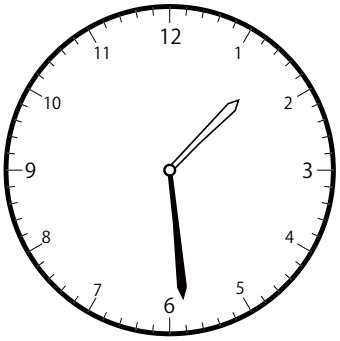

（　　）

② 1時26分の時計を見つけよう

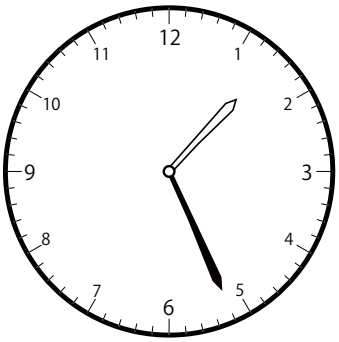

（○）

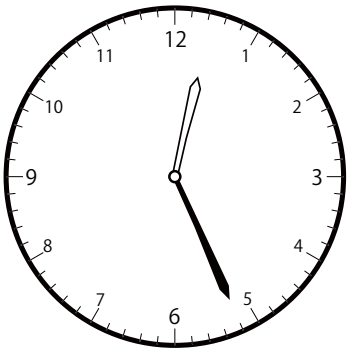

（　　）

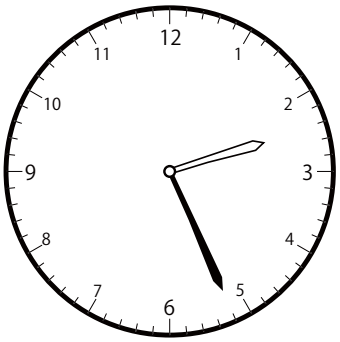

（　　）

③ 5時43分の時計を見つけよう

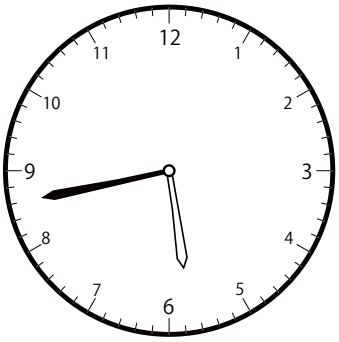

（○）

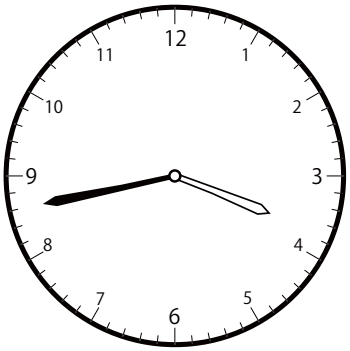

（　　）

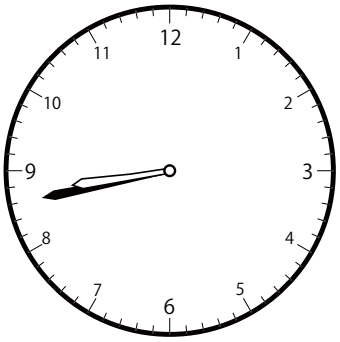

（　　）

○○時１分 単位の時計を見つけよう【E2】

問題と同じ時間の時計を見つけて（　）に○をつけましょう。

答え

① １時 25分の時計を見つけよう

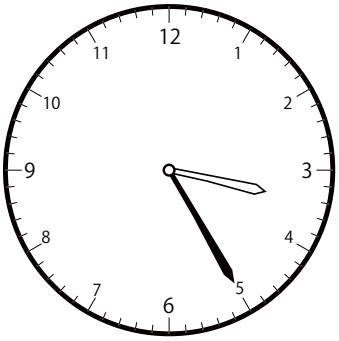

（　　）

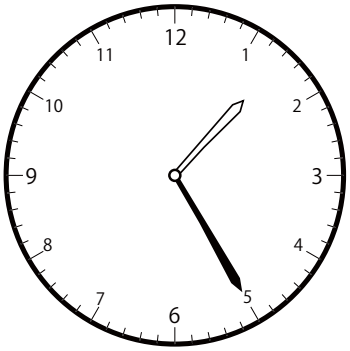

（○）

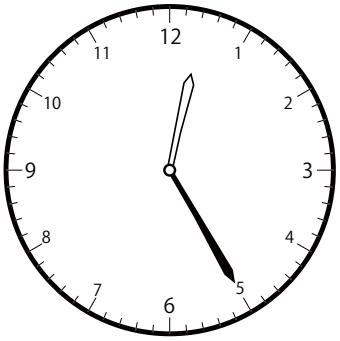

（　　）

② 12時 55分の時計を見つけよう

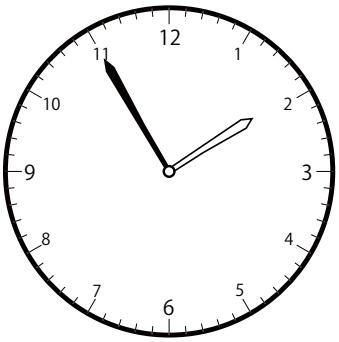

（　　）

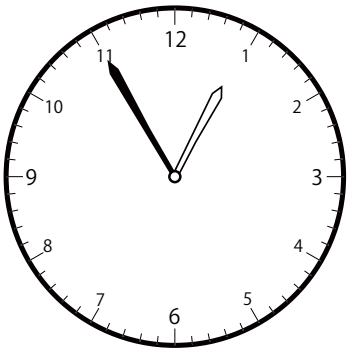

（○）

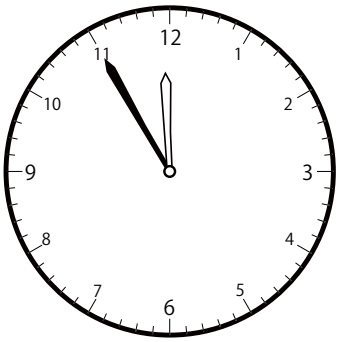

（　　）

③ 7時 13分の時計を見つけよう

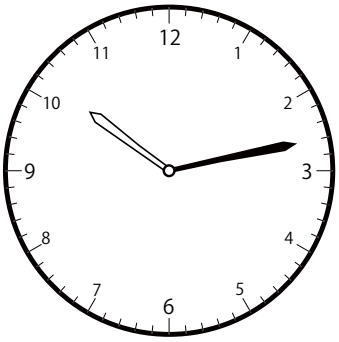

（　　）

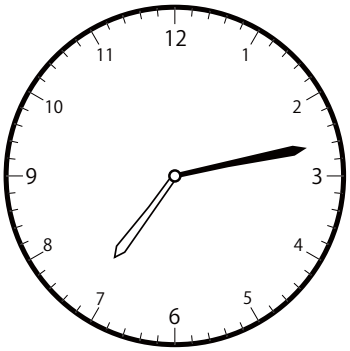

（○）

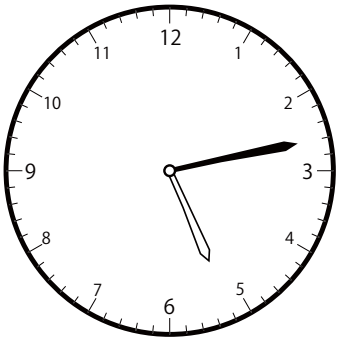

（　　）

○○時１分 単位の時計を見つけよう【E2】

問題と同じ時間の時計を見つけて（　）に○をつけましょう。

答え

① 4時56分の時計を見つけよう

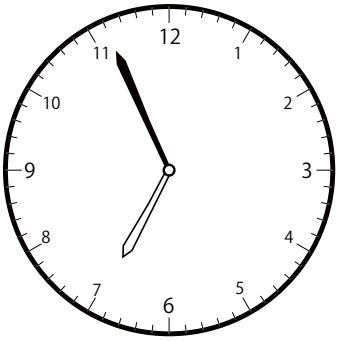

（　　）

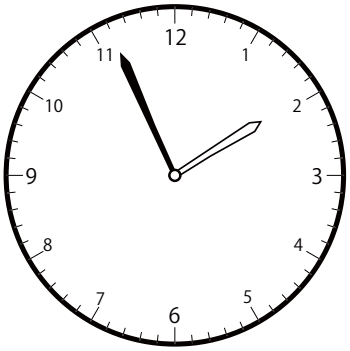

（　　）

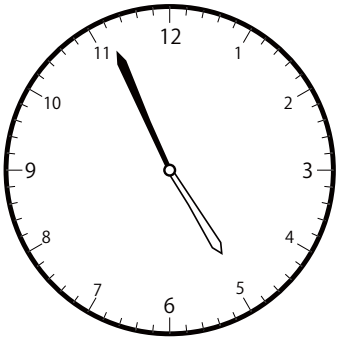

（○）

② 1時13分の時計を見つけよう

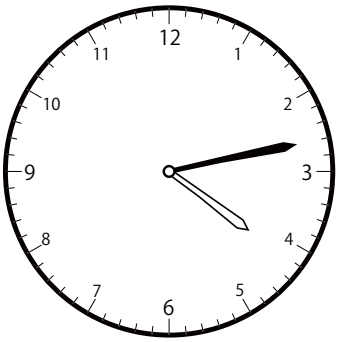

（　　）

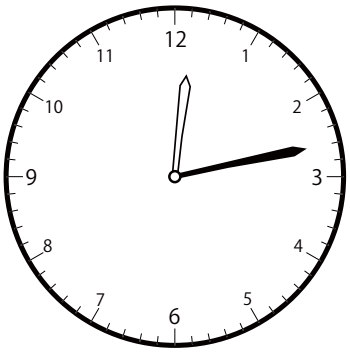

（　　）

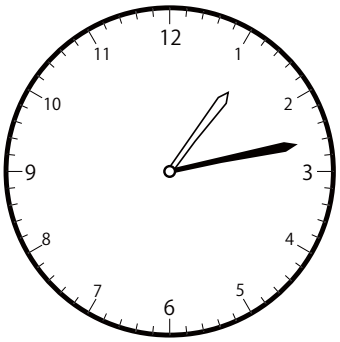

（○）

③ 12時17分の時計を見つけよう

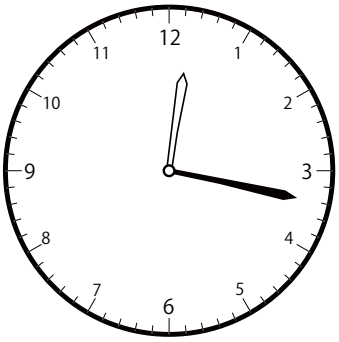

（○）

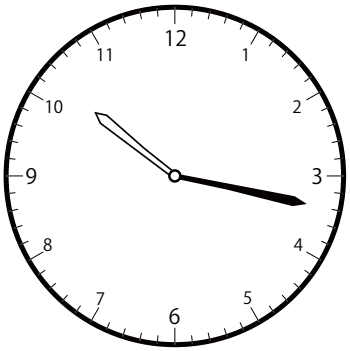

（　　）

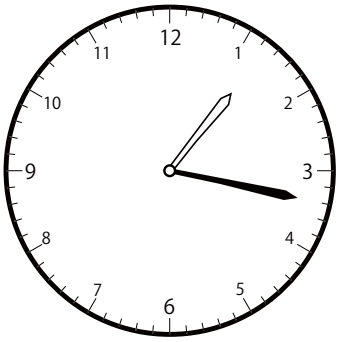

（　　）

○○時１分 単位の時計を見つけよう【E2】

問題と同じ時間の時計を見つけて（　）に○をつけましょう。

答え

① 6時39分の時計を見つけよう

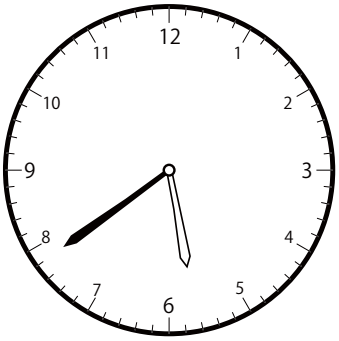

（　　）

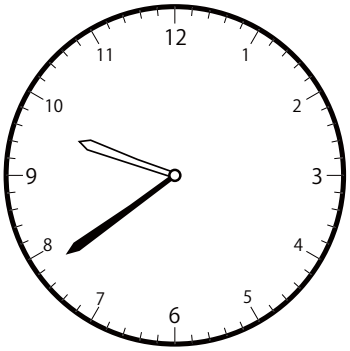

（　　）

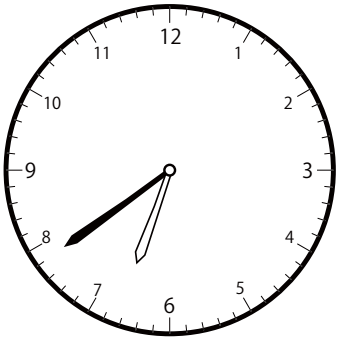

（○）

② 6時30分の時計を見つけよう

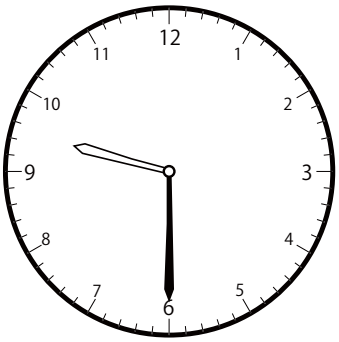

（　　）

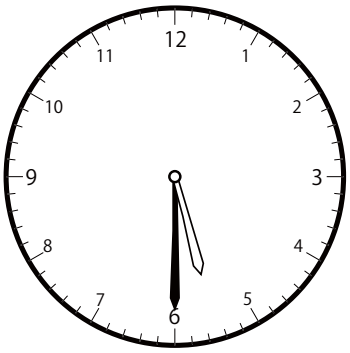

（　　）

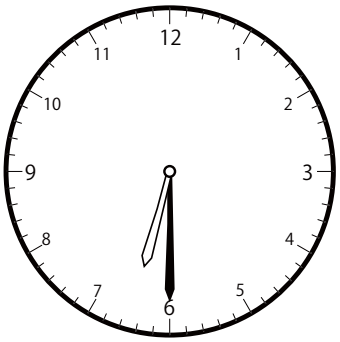

（○）

③ 6時37分の時計を見つけよう

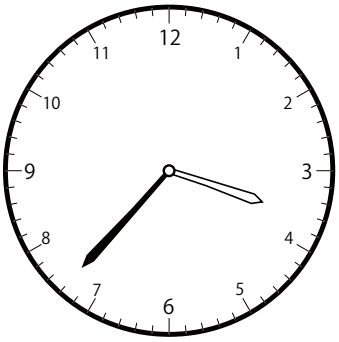

（　　）

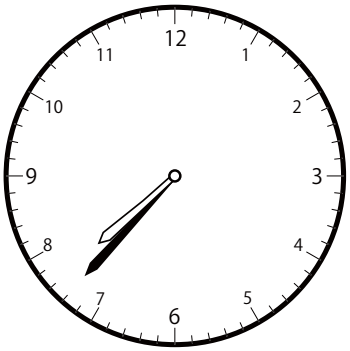

（　　）

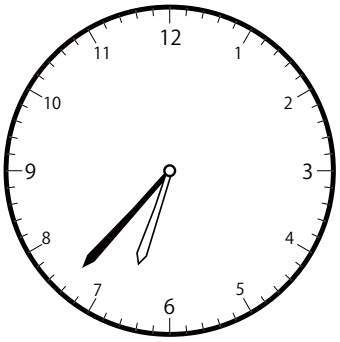

（○）

○○時１分 単位の時計を見つけよう【E2】

問題と同じ時間の時計を見つけて（　）に○をつけましょう。

答え

① １時 44 分の時計を見つけよう

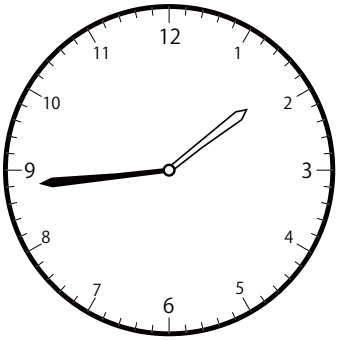

（○）

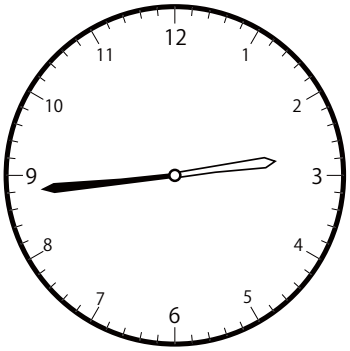

（　　）

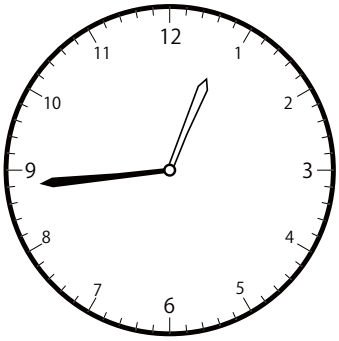

（　　）

② １時 41 分の時計を見つけよう

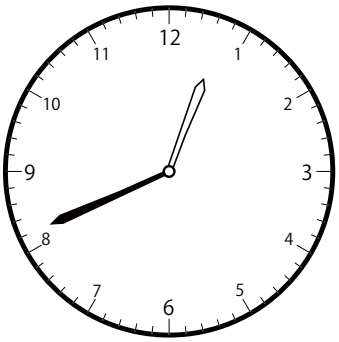

（　　）

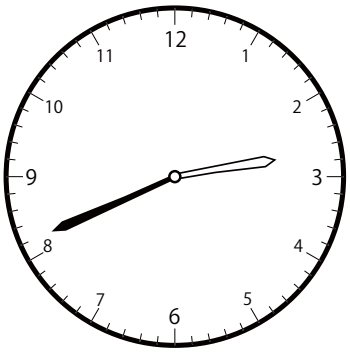

（　　）

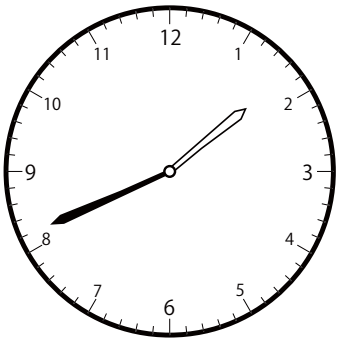

（○）

③ 3 時 52 分の時計を見つけよう

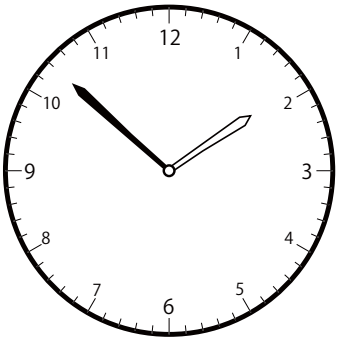

（　　）

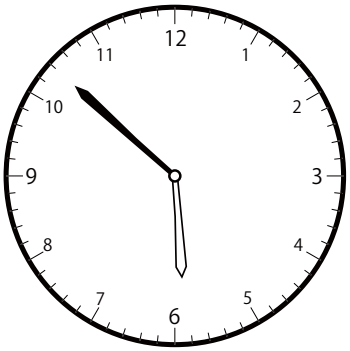

（　　）

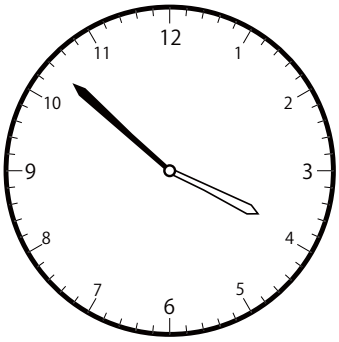

（○）

○○時１分 単位の時計を見つけよう【E2】

問題と同じ時間の時計を見つけて（　）に○をつけましょう。

答え

① 8時30分の時計を見つけよう

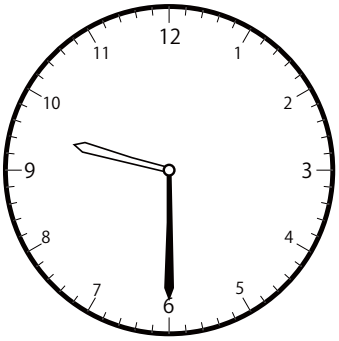

（　　）

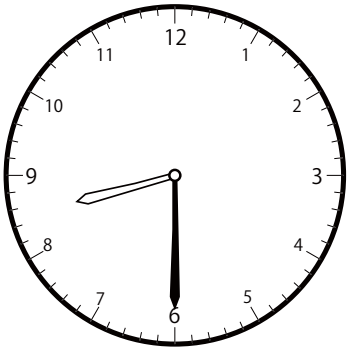

（○）

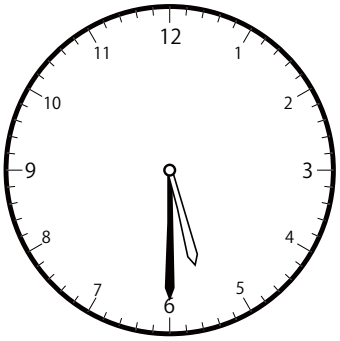

（　　）

② 3時25分の時計を見つけよう

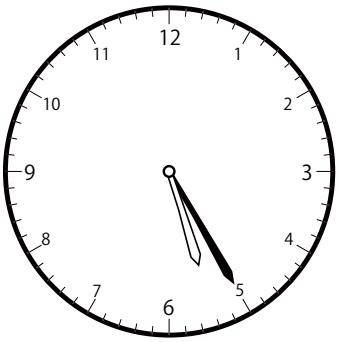

（　　）

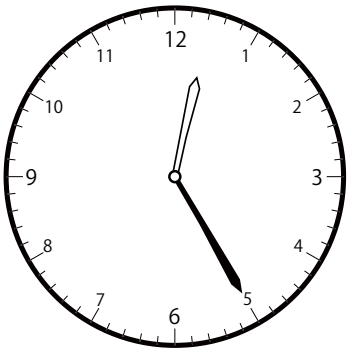

（　　）

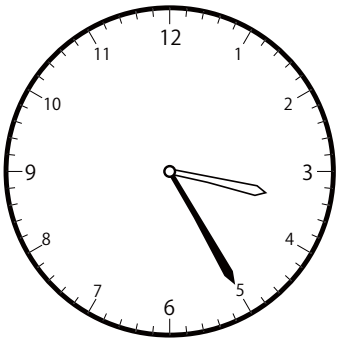

（○）

③ 7時17分の時計を見つけよう

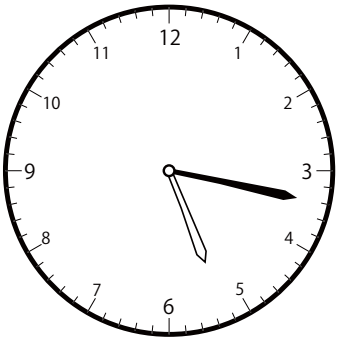

（　　）

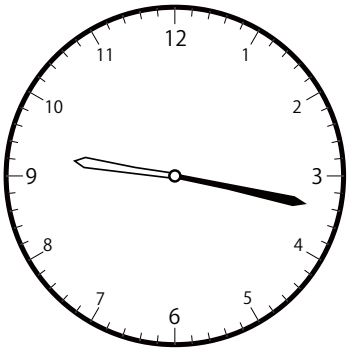

（　　）

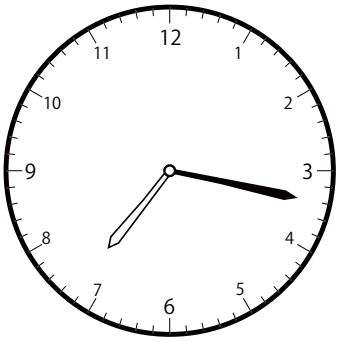

（○）