○○時１分 単位の時計を見つけよう【E1】

問題と同じ時間の時計を見つけて（　）に○をつけましょう。

答え

① 8時 25分の時計を見つけよう

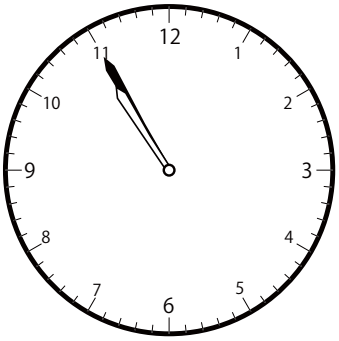

（　　）

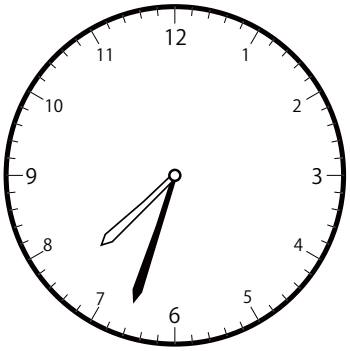

（　　）

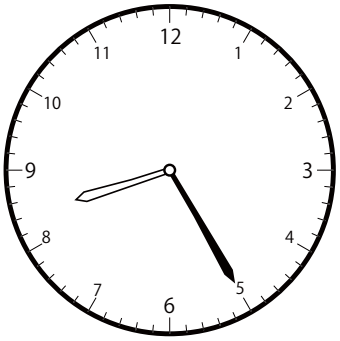

（○）

② 4時 43分の時計を見つけよう

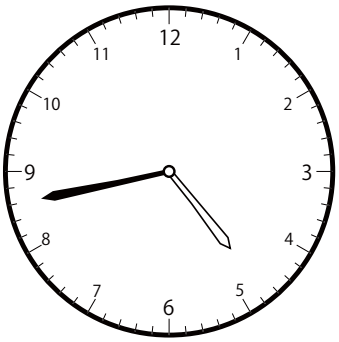

（○）

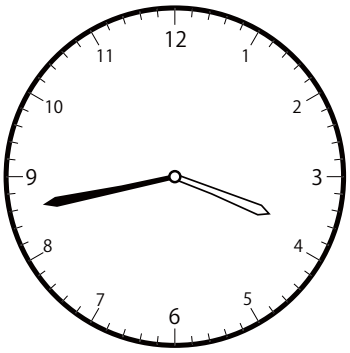

（　　）

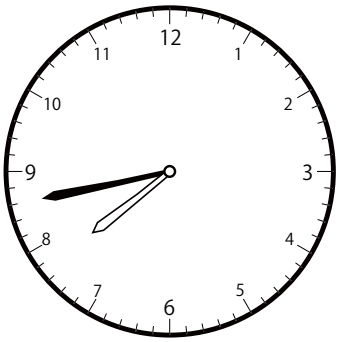

（　　）

③ 11時 29分の時計を見つけよう

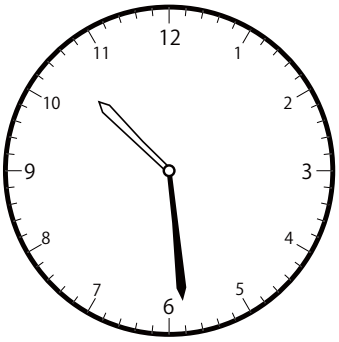

（　　）

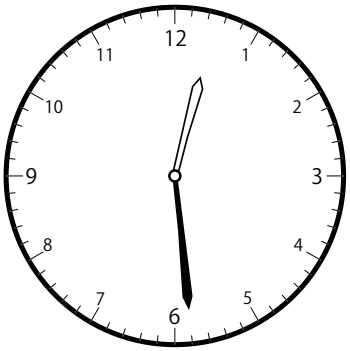

（　　）

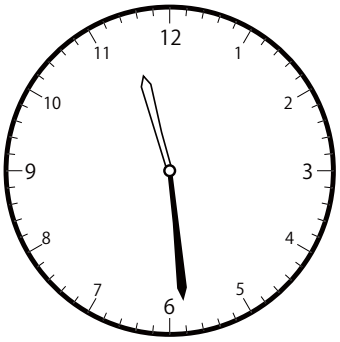

（○）

○○時１分 単位の時計を見つけよう【E1】

問題と同じ時間の時計を見つけて（　）に○をつけましょう。

答え

① １時 27分の時計を見つけよう

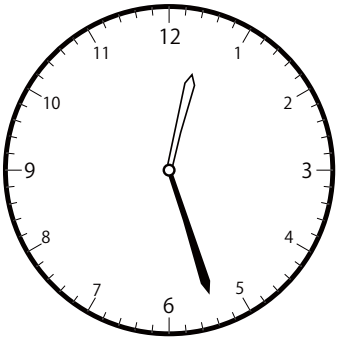

（　　）

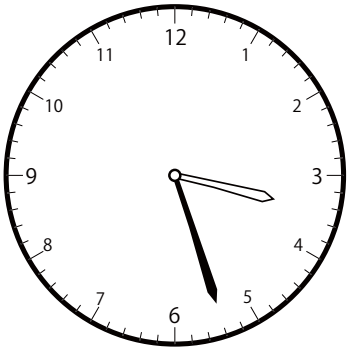

（　　）

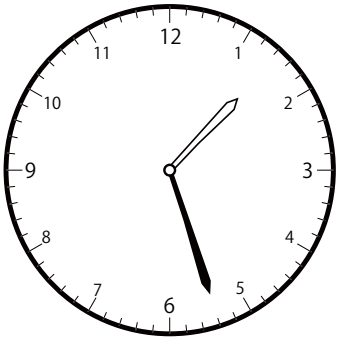

（○）

② 9時 27分の時計を見つけよう

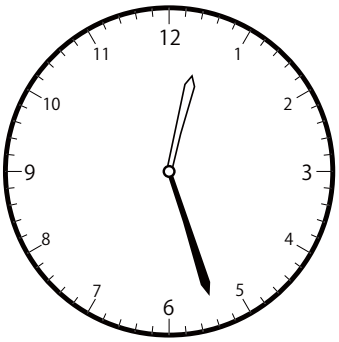

（　　）

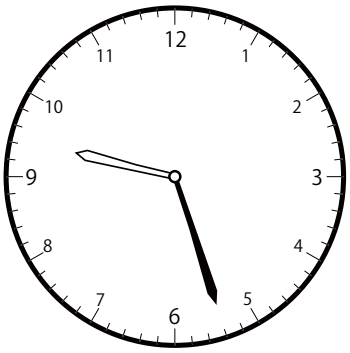

（○）

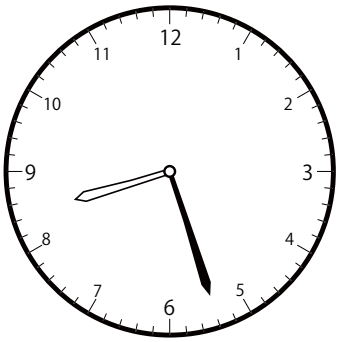

（　　）

③ 7時 42分の時計を見つけよう

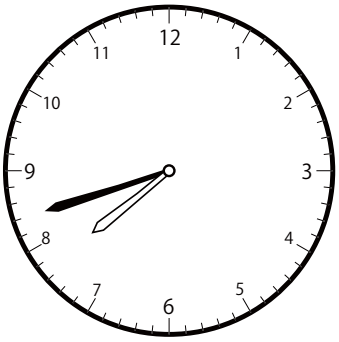

（○）

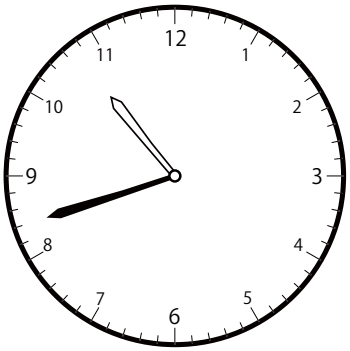

（　　）

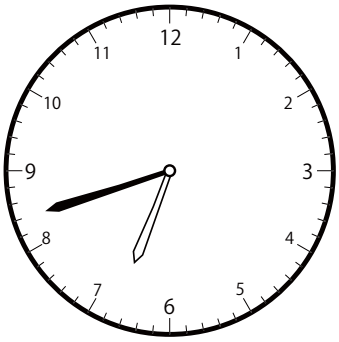

（　　）

○○時１分 単位の時計を見つけよう【E1】

問題と同じ時間の時計を見つけて（　）に○をつけましょう。

答え

① 9時 4分の時計を見つけよう

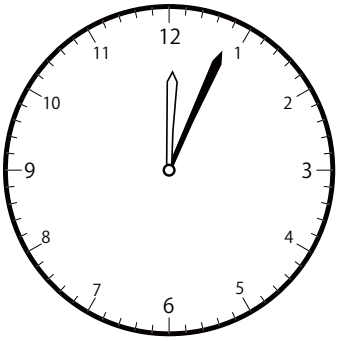

（　　）

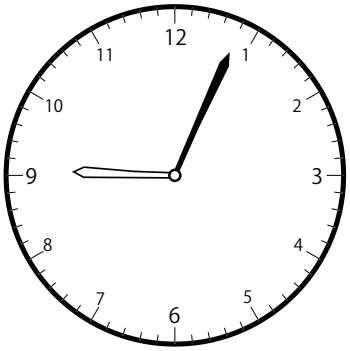

（○）

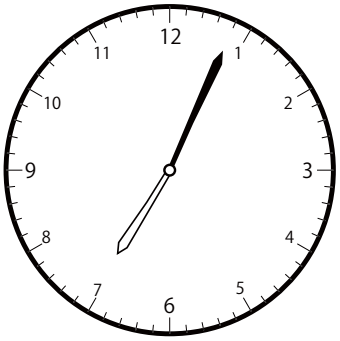

（　　）

② 1時 12分の時計を見つけよう

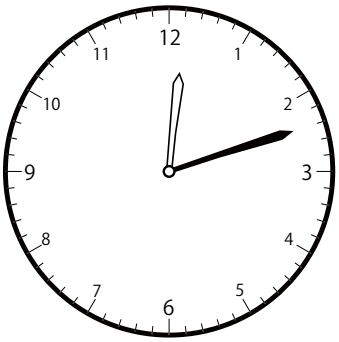

（　　）

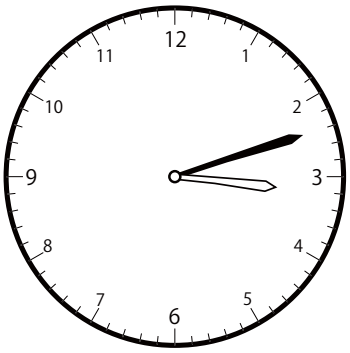

（　　）

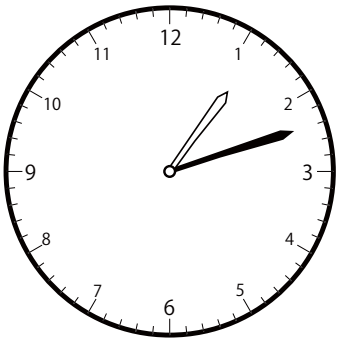

（○）

③ 6時 33分の時計を見つけよう

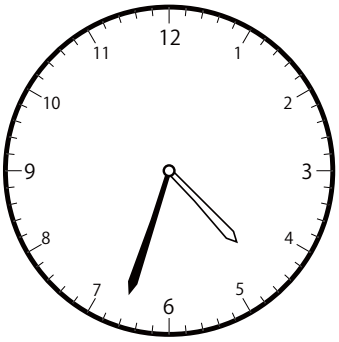

（　　）

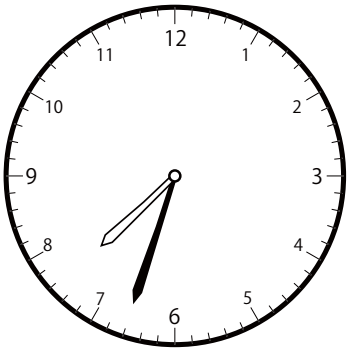

（　　）

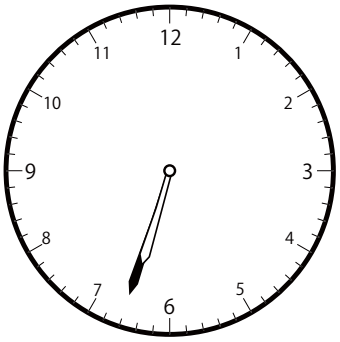

（○）

○○時１分 単位の時計を見つけよう【E1】

問題と同じ時間の時計を見つけて（　）に○をつけましょう。

答え

① 5時 37分の時計を見つけよう

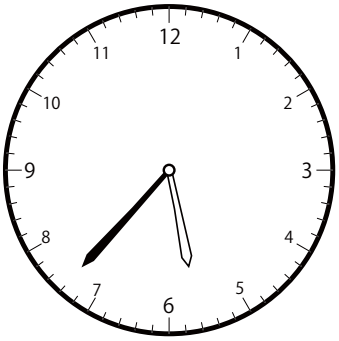

（○）

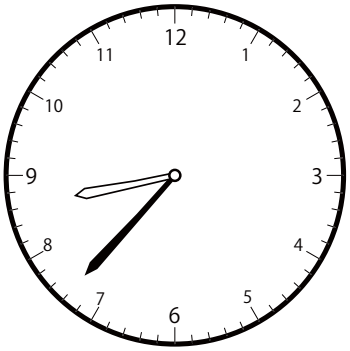

（　）

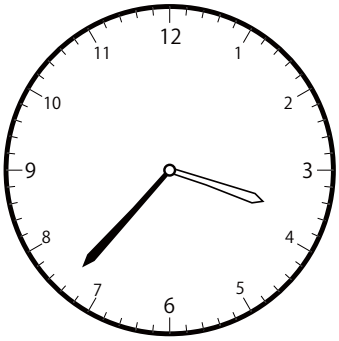

（　）

② 10時 17分の時計を見つけよう

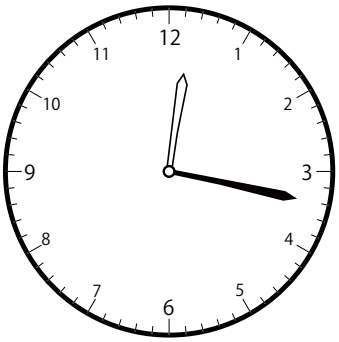

（　）

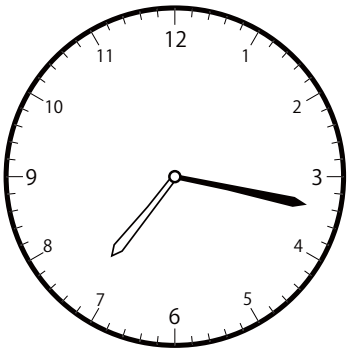

（　）

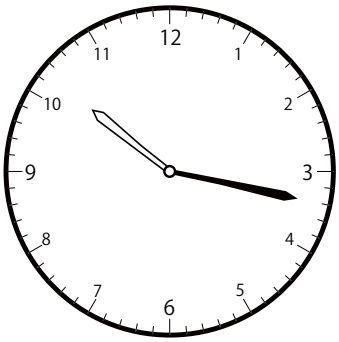

（○）

③ 5時 50分の時計を見つけよう

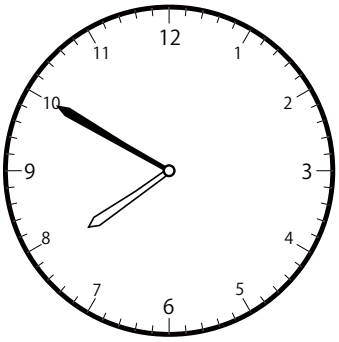

（　）

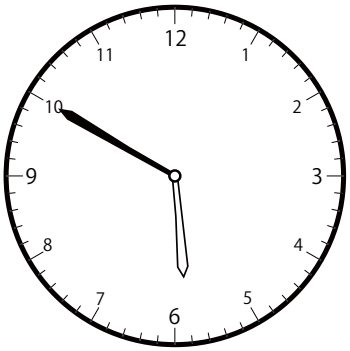

（○）

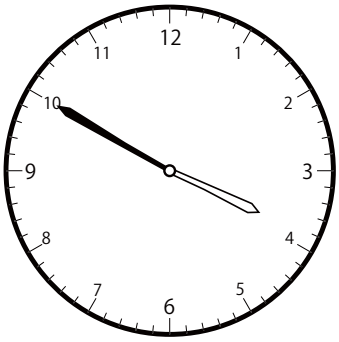

（　）

○○時１分 単位の時計を見つけよう【E1】

問題と同じ時間の時計を見つけて（　）に○をつけましょう。

答え

① 5時35分の時計を見つけよう

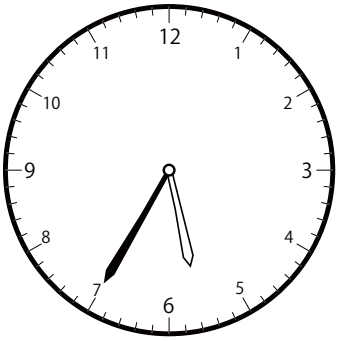

（○）

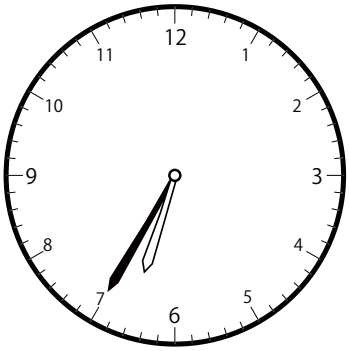

（　　）

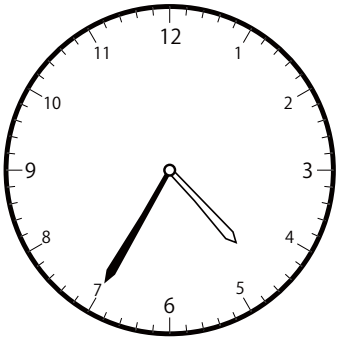

（　　）

② 1時49分の時計を見つけよう

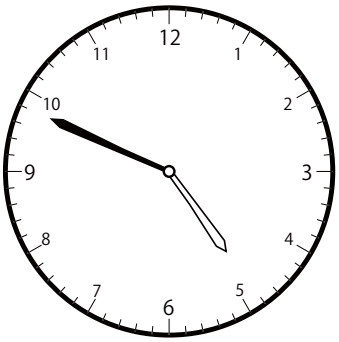

（　　）

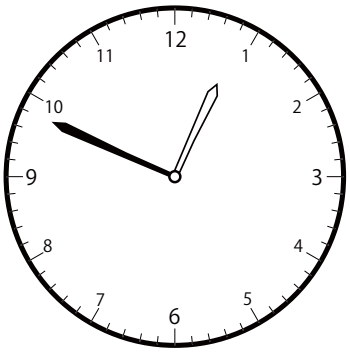

（　　）

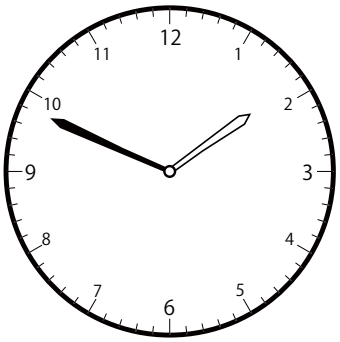

（○）

③ 5時25分の時計を見つけよう

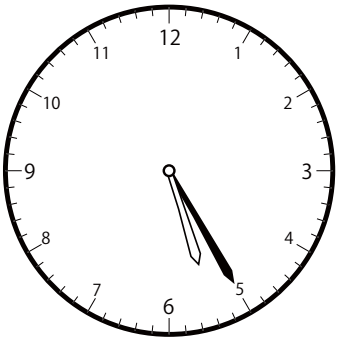

（○）

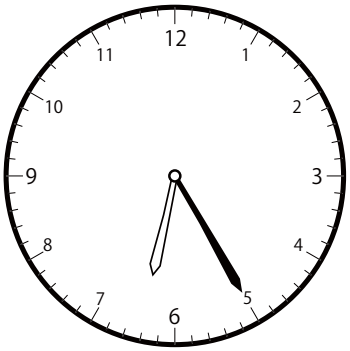

（　　）

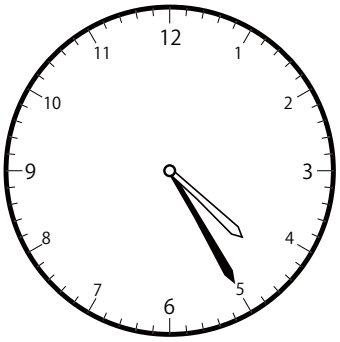

（　　）

○○時１分 単位の時計を見つけよう【E1】

問題と同じ時間の時計を見つけて（　）に○をつけましょう。

答え

① 7時54分の時計を見つけよう

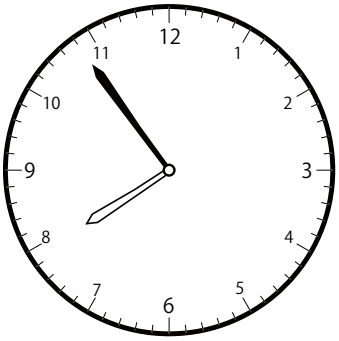

（○）

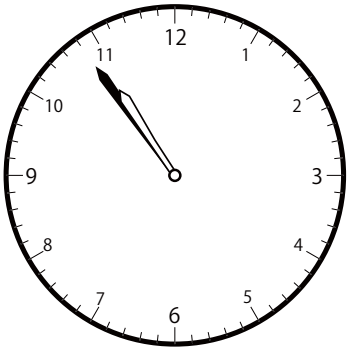

（　　）

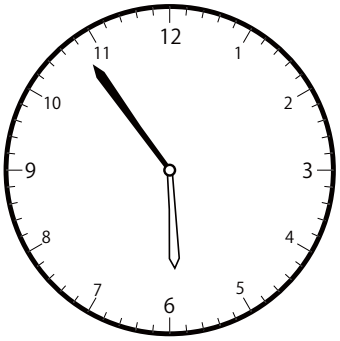

（　　）

② 2時17分の時計を見つけよう

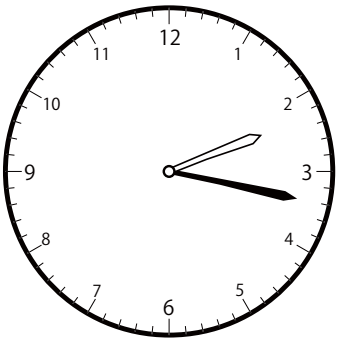

（○）

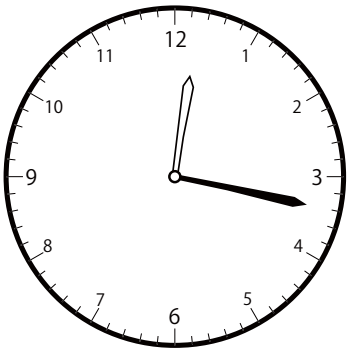

（　　）

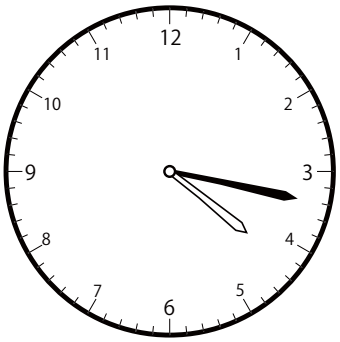

（　　）

③ 5時51分の時計を見つけよう

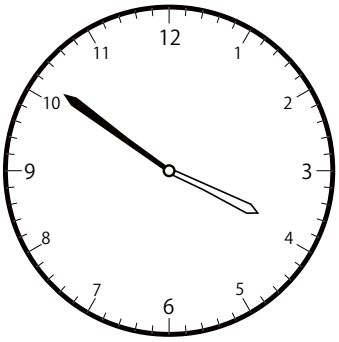

（　　）

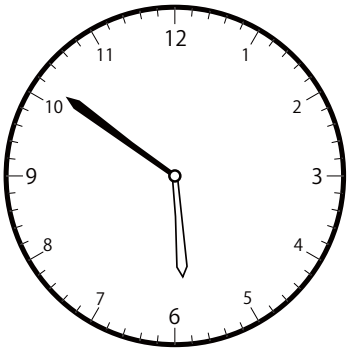

（○）

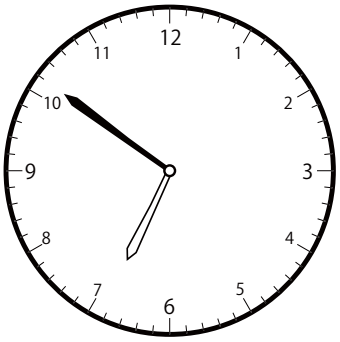

（　　）

○○時１分 単位の時計を見つけよう【E1】

問題と同じ時間の時計を見つけて（　）に○をつけましょう。

答え

① 12時 56分の時計を見つけよう

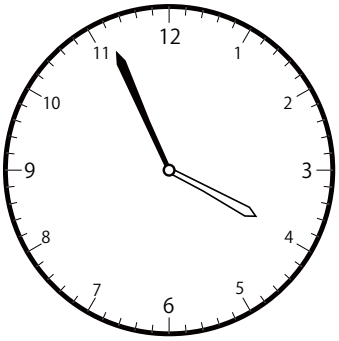

（　　）

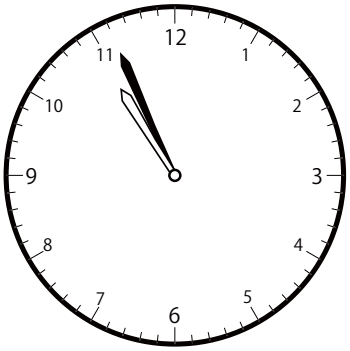

（　　）

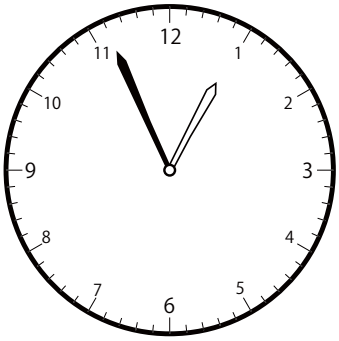

（○）

② 3時 32分の時計を見つけよう

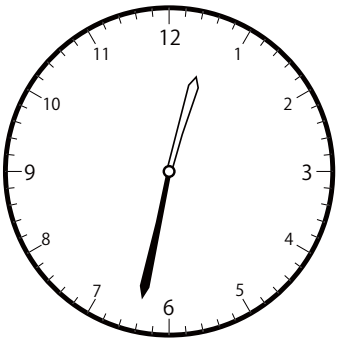

（　　）

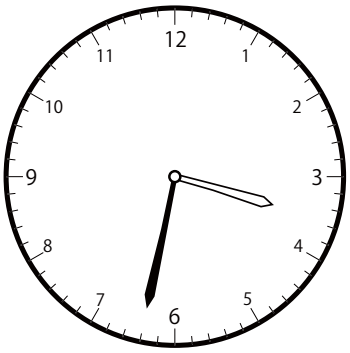

（○）

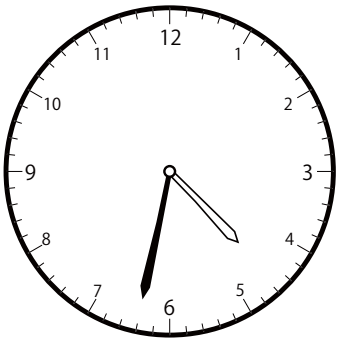

（　　）

③ 9時 5分の時計を見つけよう

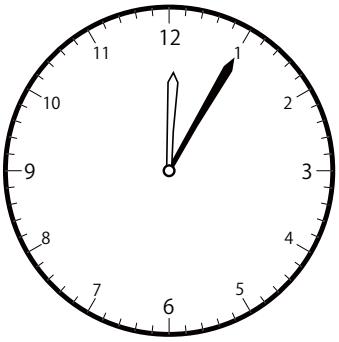

（　　）

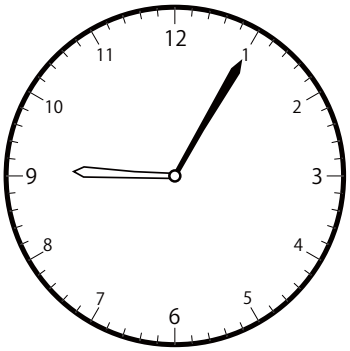

（○）

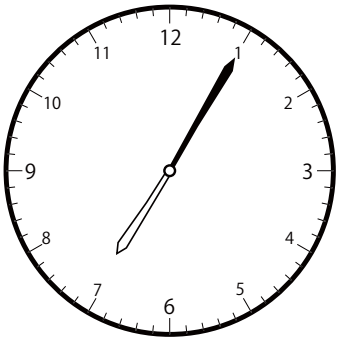

（　　）

○○時１分 単位の時計を見つけよう【E1】

問題と同じ時間の時計を見つけて（　）に○をつけましょう。

答え

① 8時31分の時計を見つけよう

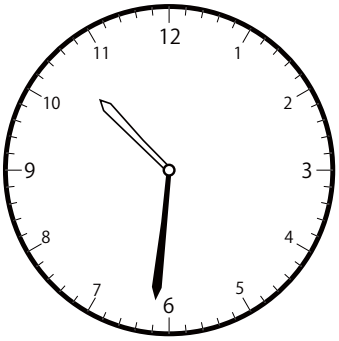

（　　）

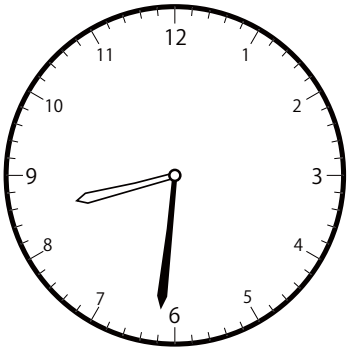

（○）

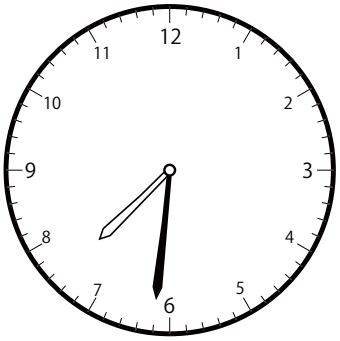

（　　）

② 10時32分の時計を見つけよう

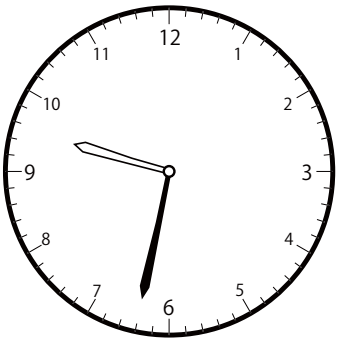

（　　）

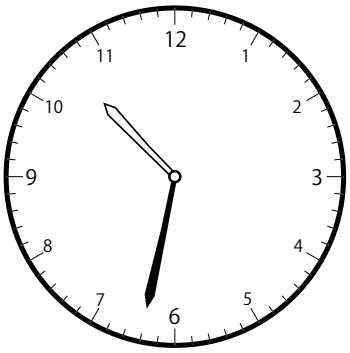

（○）

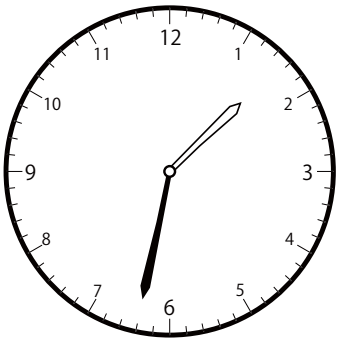

（　　）

③ 3時26分の時計を見つけよう

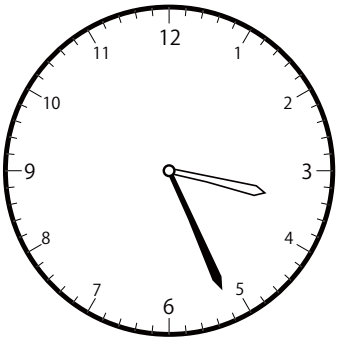

（○）

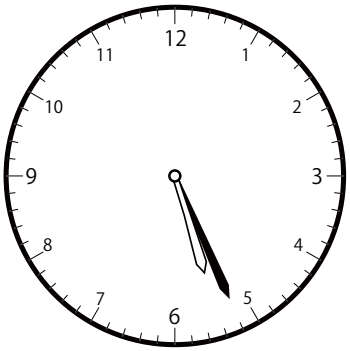

（　　）

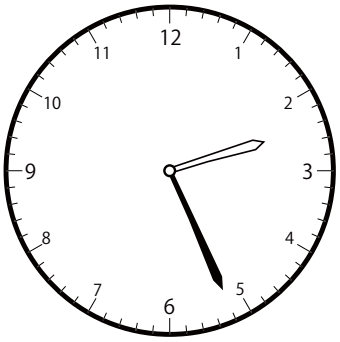

（　　）

○○時１分 単位の時計を見つけよう【E1】

問題と同じ時間の時計を見つけて（　）に○をつけましょう。

答え

① 11時 37分の時計を見つけよう

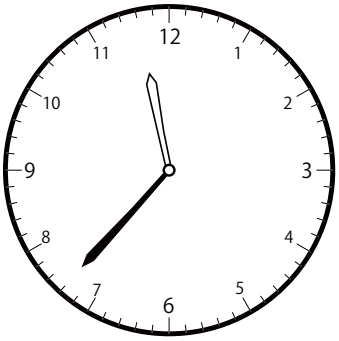

（○）

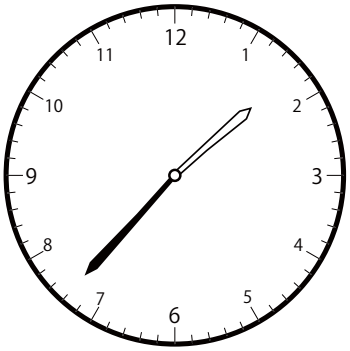

（　　）

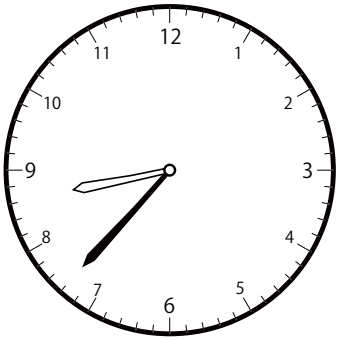

（　　）

② 6時 59分の時計を見つけよう

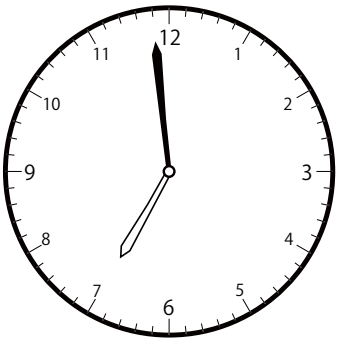

（○）

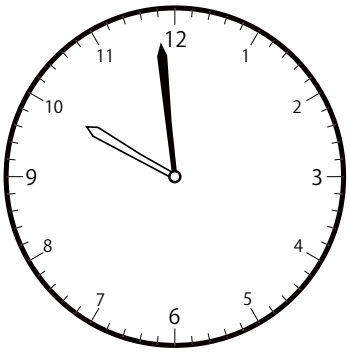

（　　）

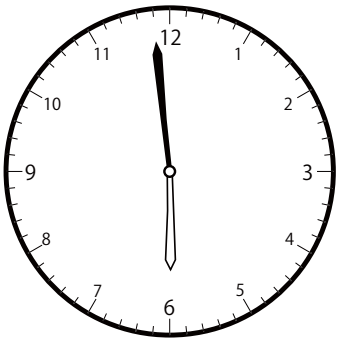

（　　）

③ 5時 27分の時計を見つけよう

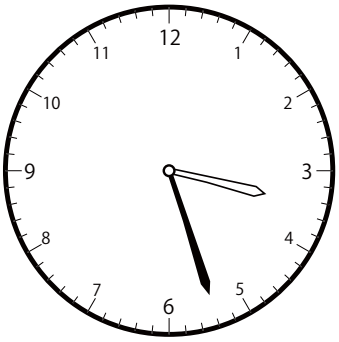

（　　）

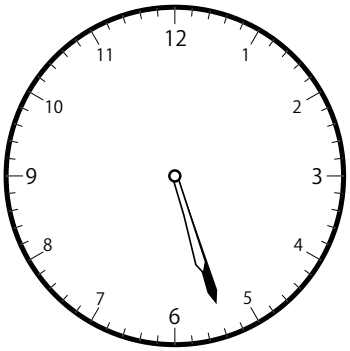

（○）

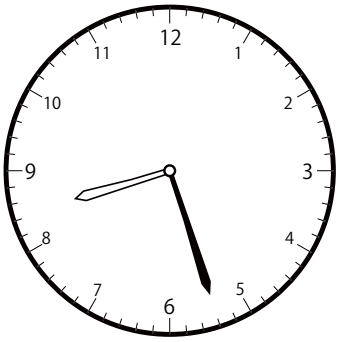

（　　）

○○時１分 単位の時計を見つけよう【E1】

問題と同じ時間の時計を見つけて（　）に○をつけましょう。

答え

① 4時 6分の時計を見つけよう

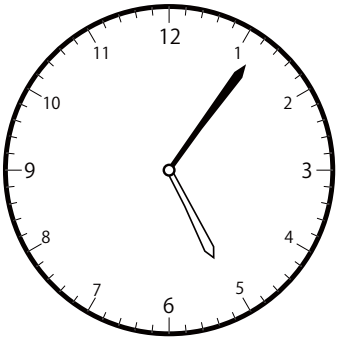

（　　）

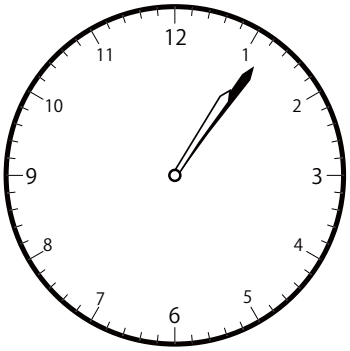

（　　）

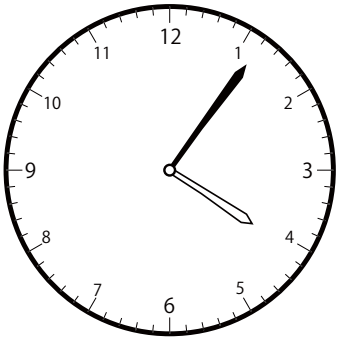

（○）

② 8時 3分の時計を見つけよう

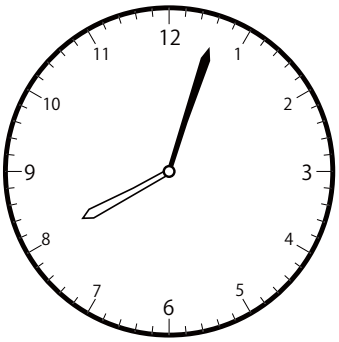

（○）

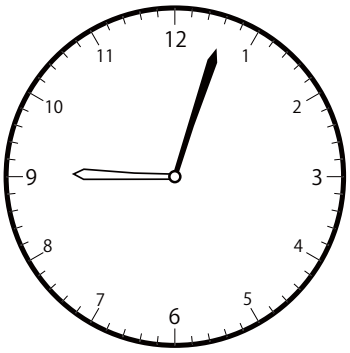

（　　）

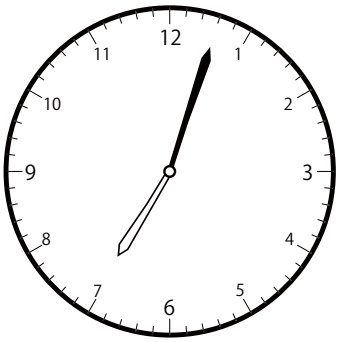

（　　）

③ 2時 25分の時計を見つけよう

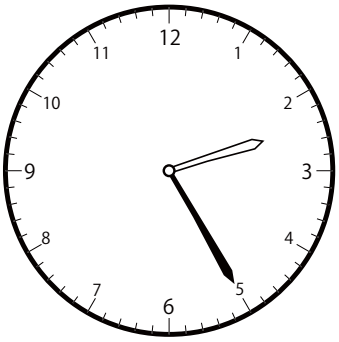

（○）

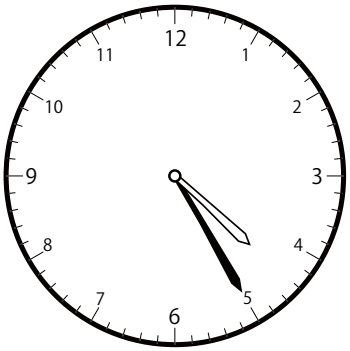

（　　）

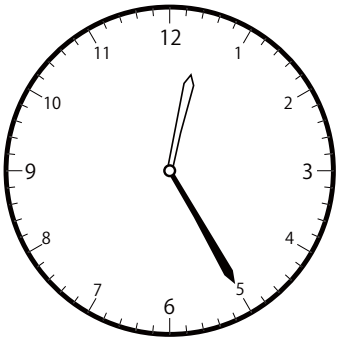

（　　）

○○時１分 単位の時計を見つけよう【E1】

問題と同じ時間の時計を見つけて（　）に○をつけましょう。

答え

① 4時 28分の時計を見つけよう

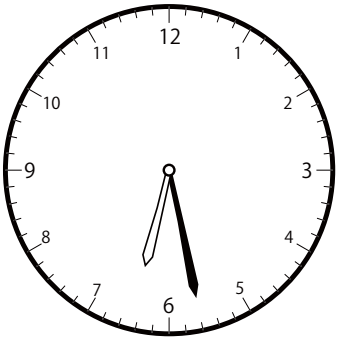

（　　）

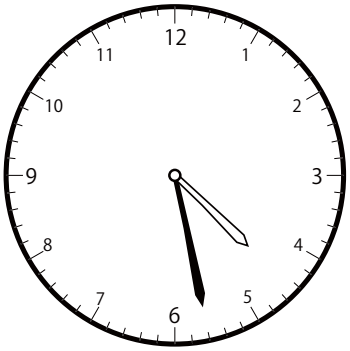

（○）

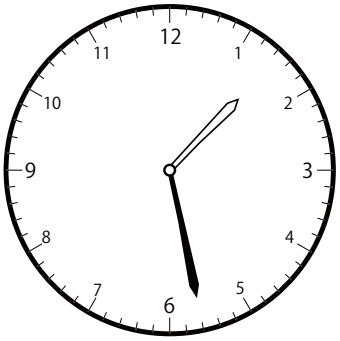

（　　）

② 10時 13分の時計を見つけよう

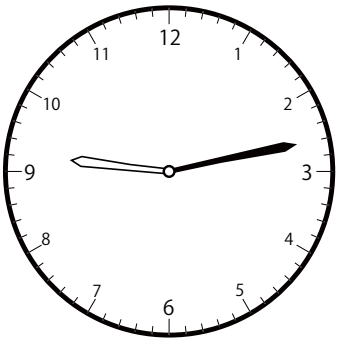

（　　）

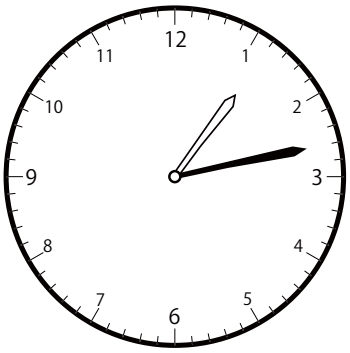

（　　）

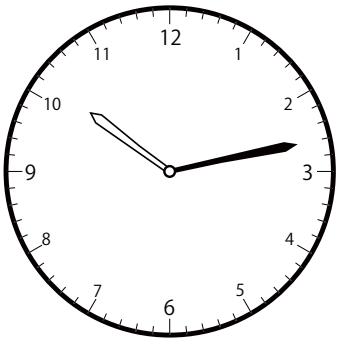

（○）

③ 9時 39分の時計を見つけよう

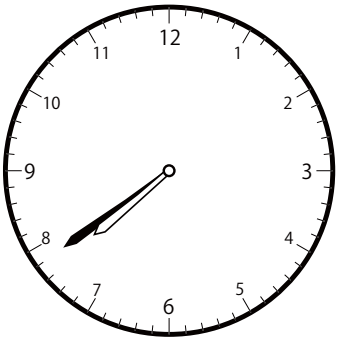

（　　）

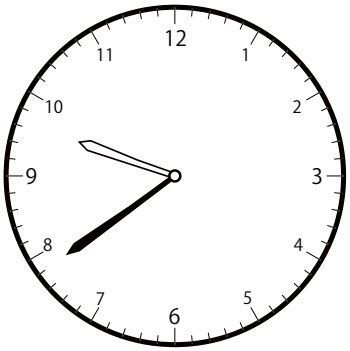

（○）

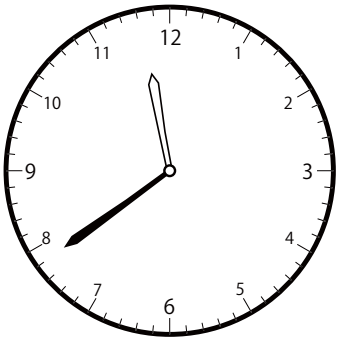

（　　）

○○時１分 単位の時計を見つけよう【E1】

問題と同じ時間の時計を見つけて（　）に○をつけましょう。

答え

① １時 47 分の時計を見つけよう

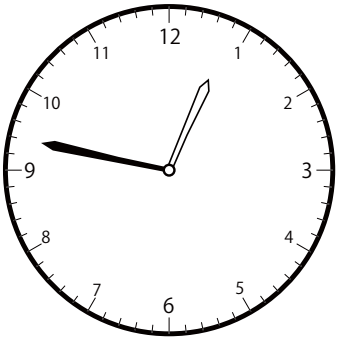

（　　）

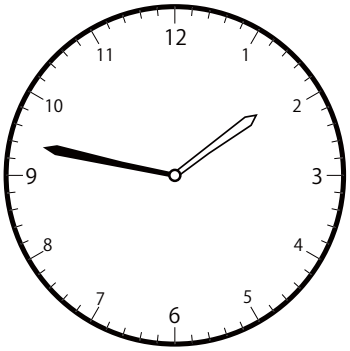

（○）

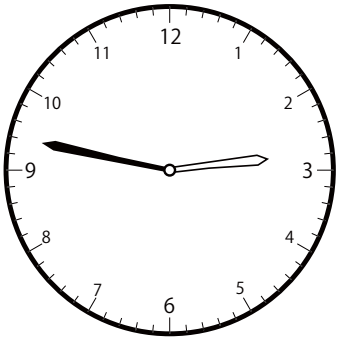

（　　）

② 8 時 32 分の時計を見つけよう

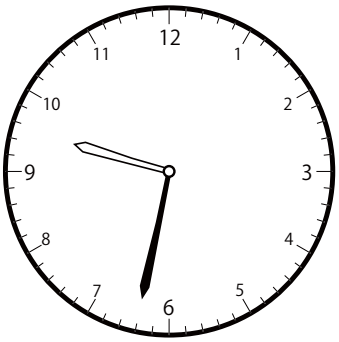

（　　）

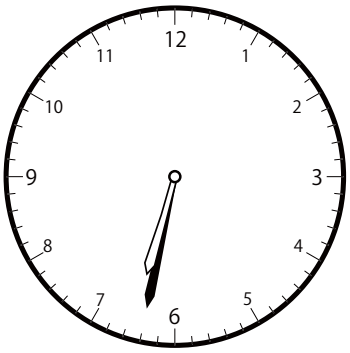

（　　）

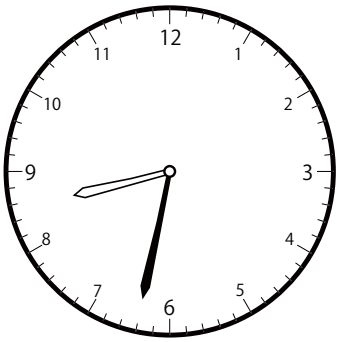

（○）

③ 3 時 35 分の時計を見つけよう

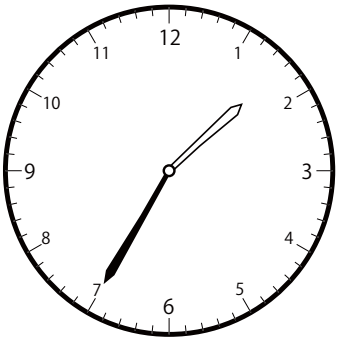

（　　）

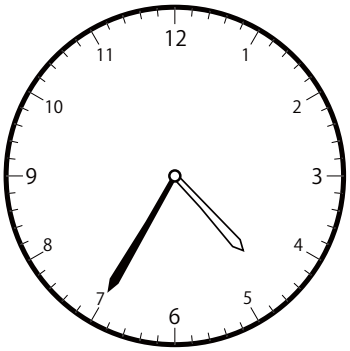

（　　）

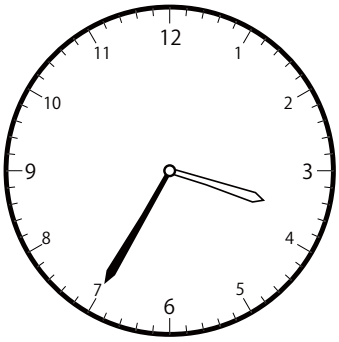

（○）

○○時１分 単位の時計を見つけよう【E1】

問題と同じ時間の時計を見つけて（　）に○をつけましょう。

答え

① 6時 34分の時計を見つけよう

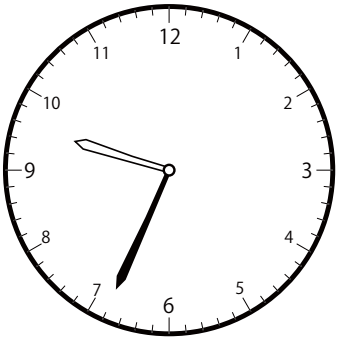

（　　）

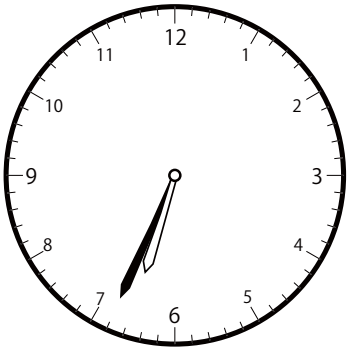

（○）

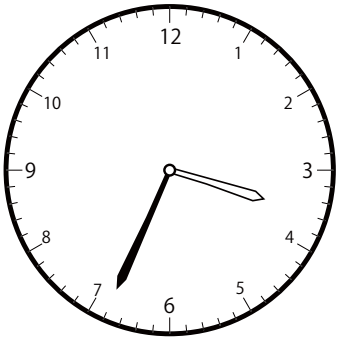

（　　）

② 6時 32分の時計を見つけよう

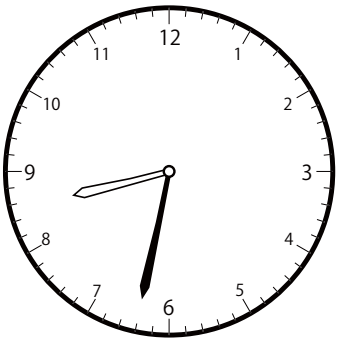

（　　）

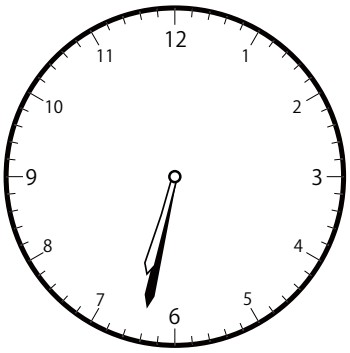

（○）

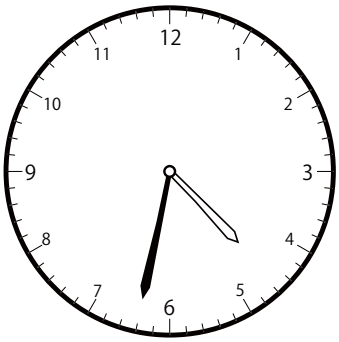

（　　）

③ 12時 14分の時計を見つけよう

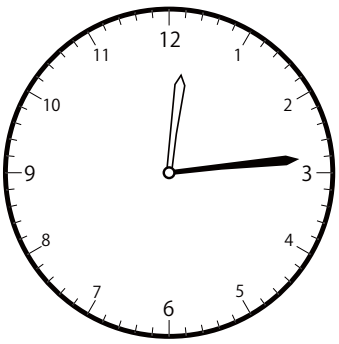

（○）

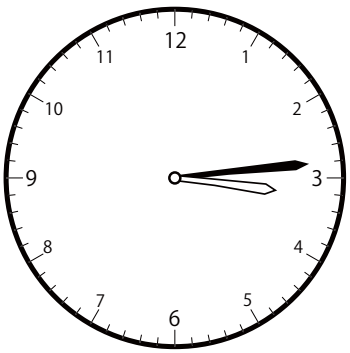

（　　）

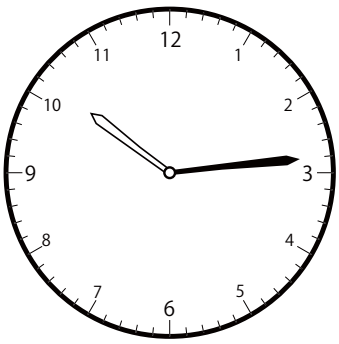

（　　）

○○時１分 単位の時計を見つけよう【E1】

問題と同じ時間の時計を見つけて（　）に○をつけましょう。

答え

① 5時 12分の時計を見つけよう

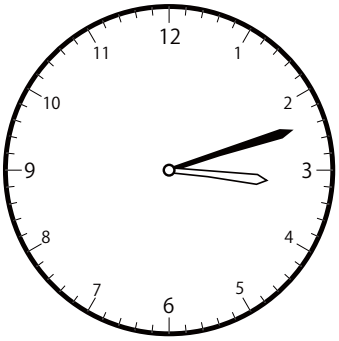

（　　）

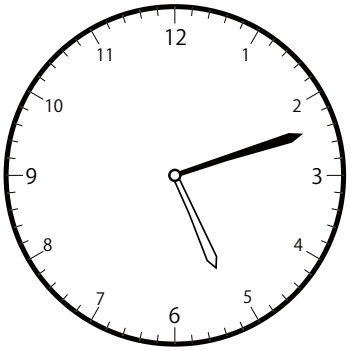

（○）

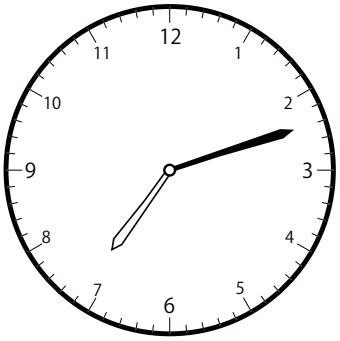

（　　）

② 8時 11分の時計を見つけよう

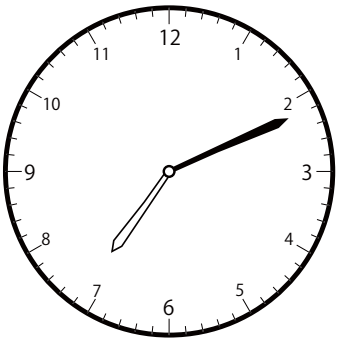

（　　）

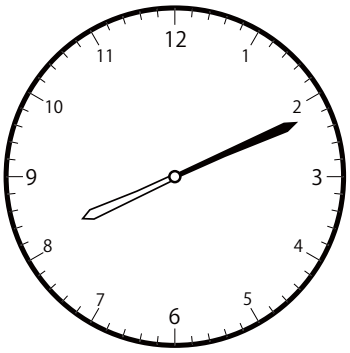

（○）

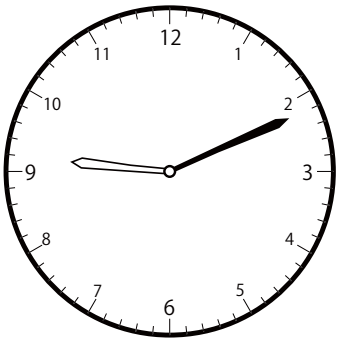

（　　）

③ 3時 51分の時計を見つけよう

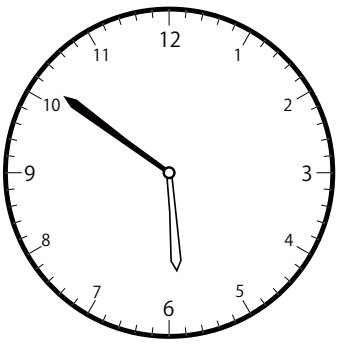

（　　）

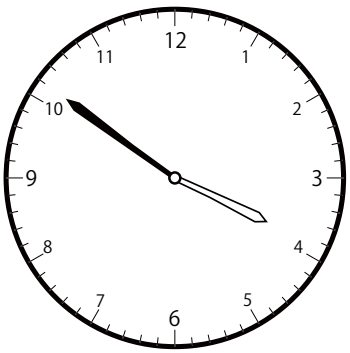

（○）

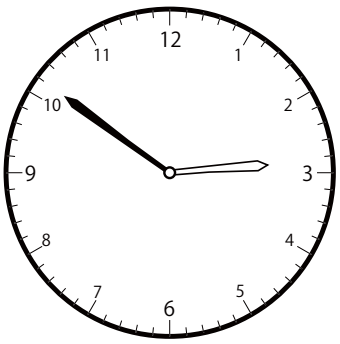

（　　）

○○時１分 単位の時計を見つけよう【E1】

問題と同じ時間の時計を見つけて（　）に○をつけましょう。

答え

① 5時55分の時計を見つけよう

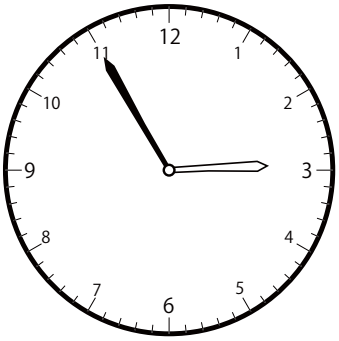

（　　）

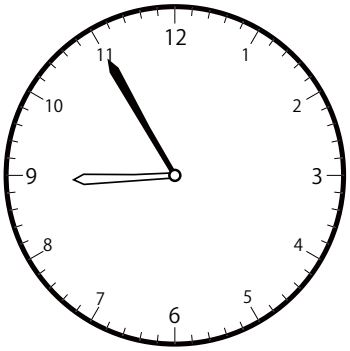

（　　）

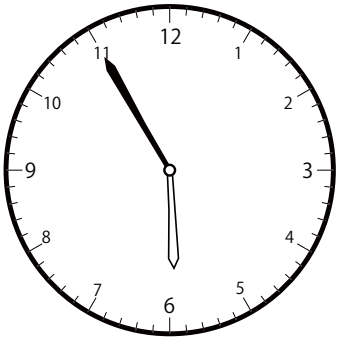

（○）

② 4時31分の時計を見つけよう

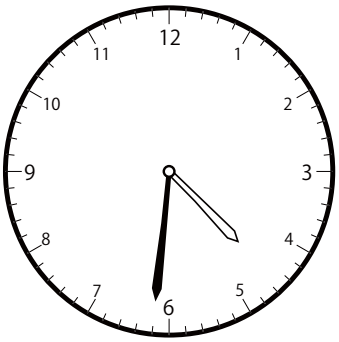

（○）

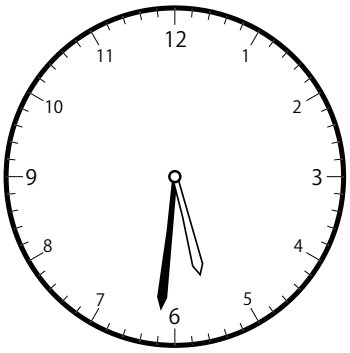

（　　）

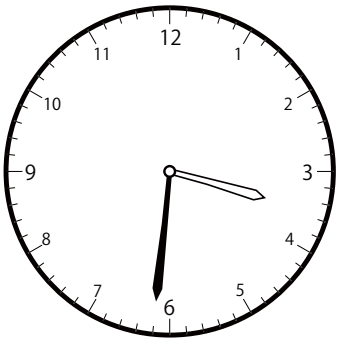

（　　）

③ 10時53分の時計を見つけよう

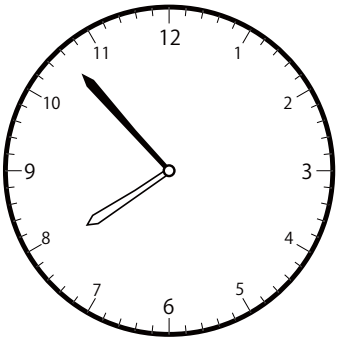

（　　）

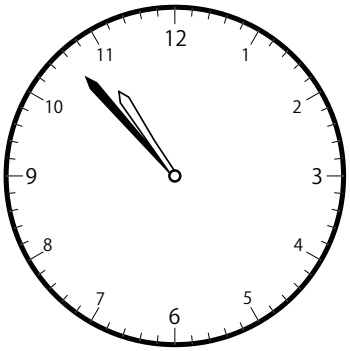

（○）

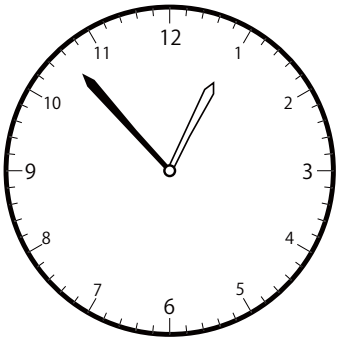

（　　）

○○時１分 単位の時計を見つけよう【E1】

問題と同じ時間の時計を見つけて（　）に○をつけましょう。

答え

① 6時 7分の時計を見つけよう

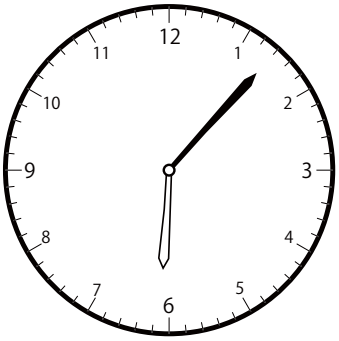

（○）

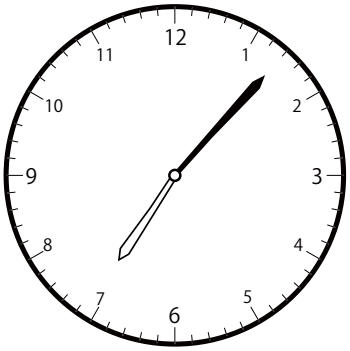

（　）

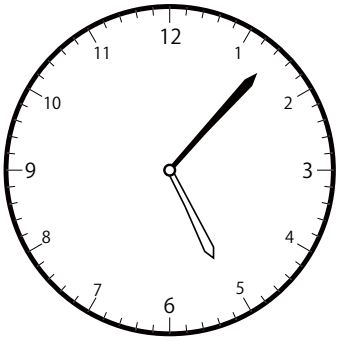

（　）

② 2時 15分の時計を見つけよう

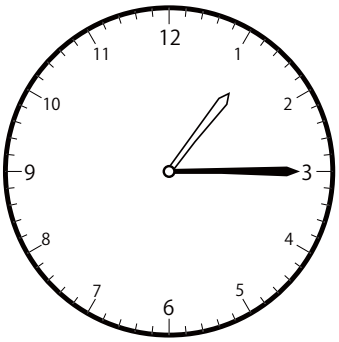

（　）

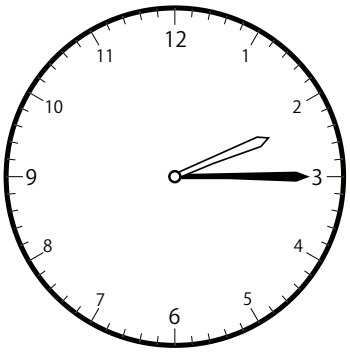

（○）

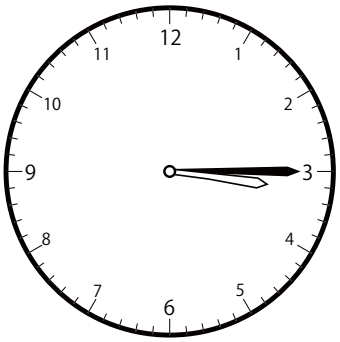

（　）

③ 12時 47分の時計を見つけよう

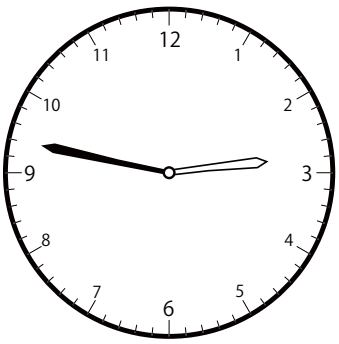

（　）

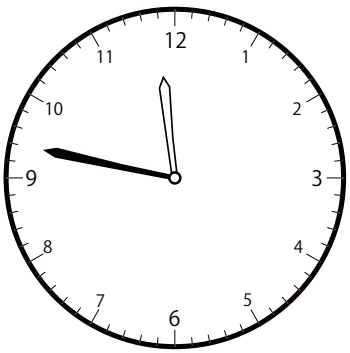

（　）

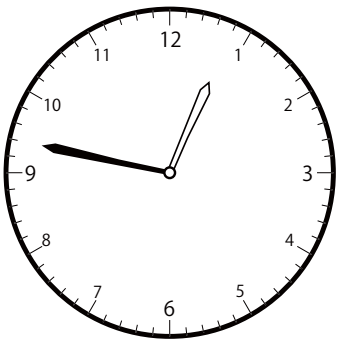

（○）