○○時５分 単位の時計を見つけよう【D1】

問題と同じ時間の時計を見つけて（　）に○をつけましょう。

答え

① 1時 0分の時計を見つけよう

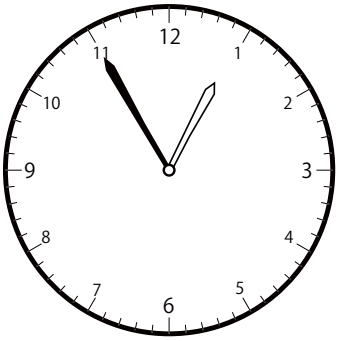

（　　）

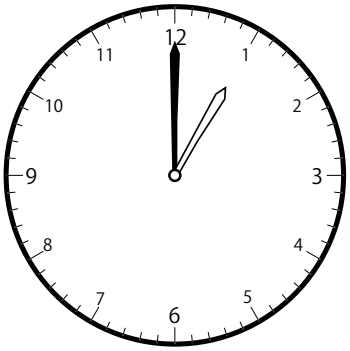

（○）

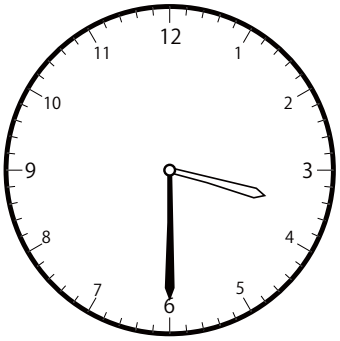

（　　）

② 1時 5分の時計を見つけよう

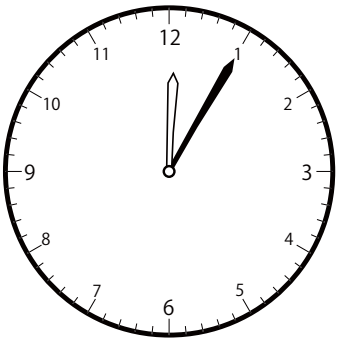

（　　）

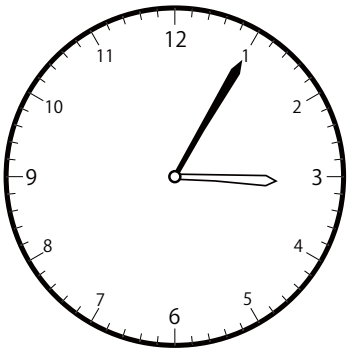

（　　）

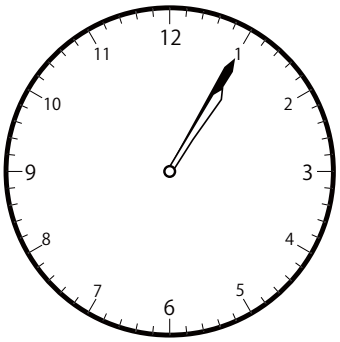

（○）

③ 1時 10分の時計を見つけよう

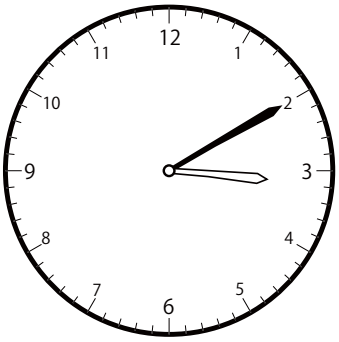

（　　）

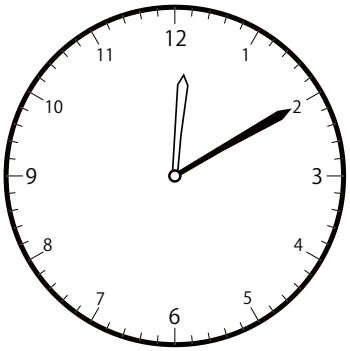

（　　）

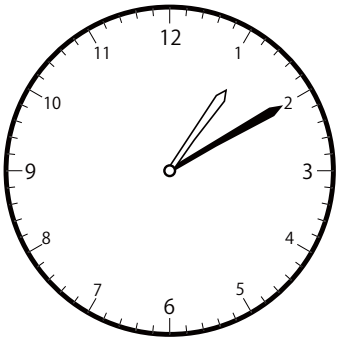

（○）

○○時５分 単位の時計を見つけよう【D1】

問題と同じ時間の時計を見つけて（　）に○をつけましょう。

答え

① 1時 15分の時計を見つけよう

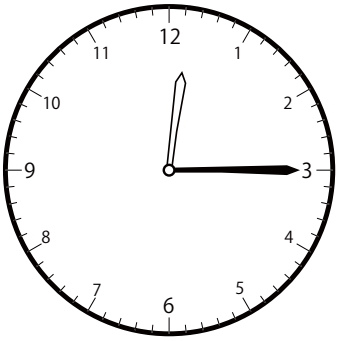

（　　）

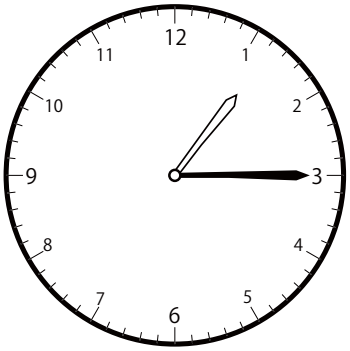

（○）

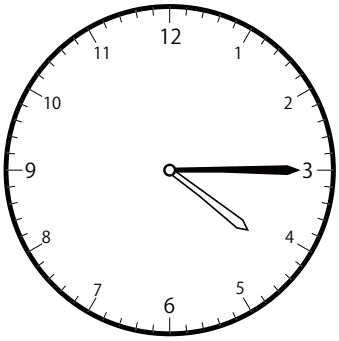

（　　）

② 1時 20分の時計を見つけよう

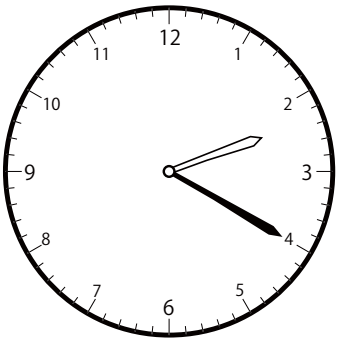

（　　）

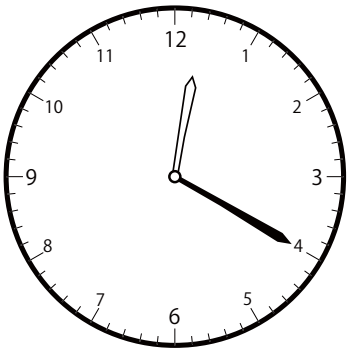

（　　）

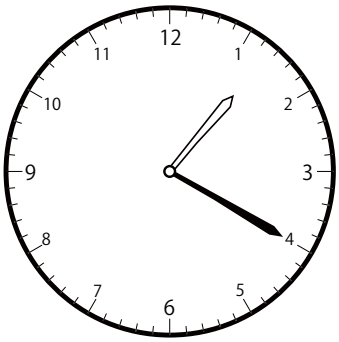

（○）

③ 1時 25分の時計を見つけよう

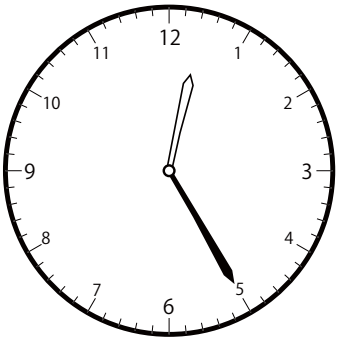

（　　）

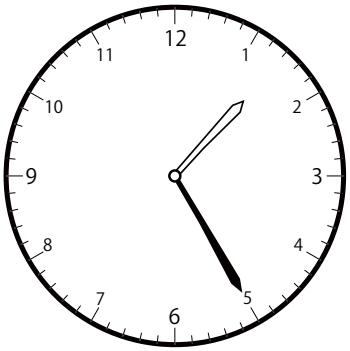

（○）

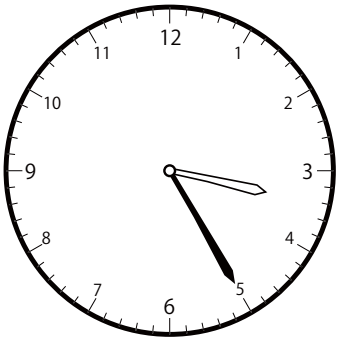

（　　）

○○時５分 単位の時計を見つけよう【D1】

問題と同じ時間の時計を見つけて（　）に○をつけましょう。

答え

① 1時 30分の時計を見つけよう

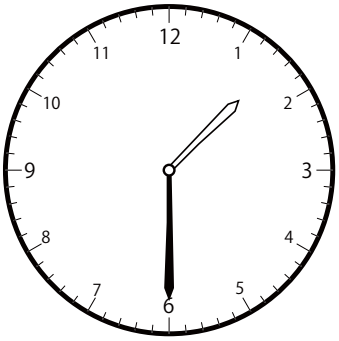

（○）

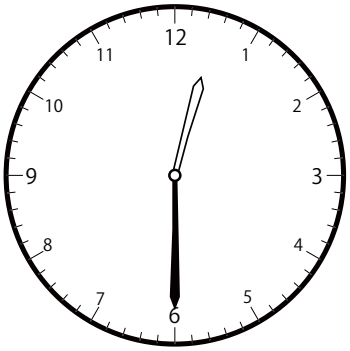

（　　）

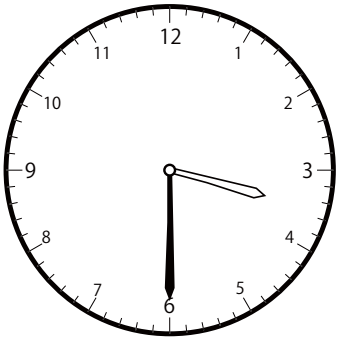

（　　）

② 1時 35分の時計を見つけよう

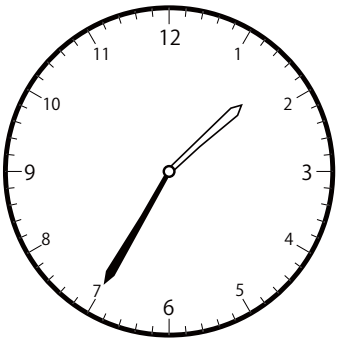

（○）

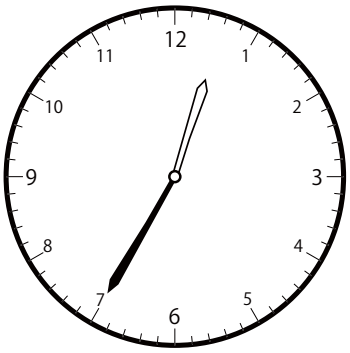

（　　）

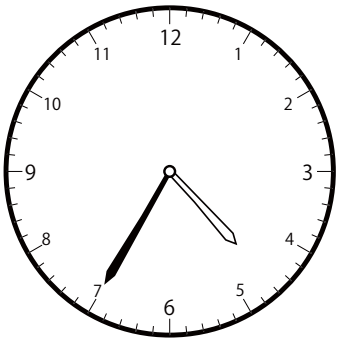

（　　）

③ 1時 40分の時計を見つけよう

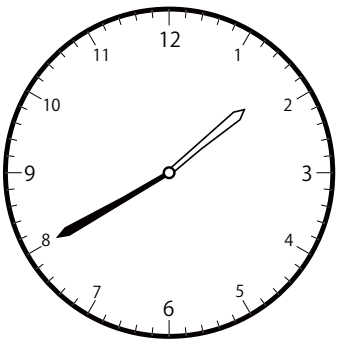

（○）

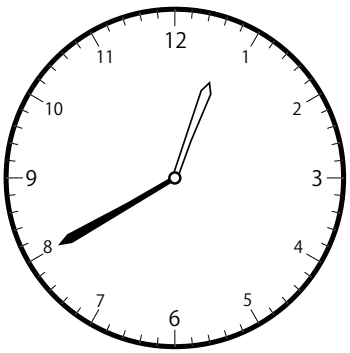

（　　）

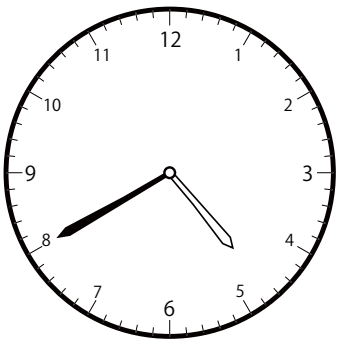

（　　）

○○時５分 単位の時計を見つけよう【D1】

問題と同じ時間の時計を見つけて（　）に○をつけましょう。

答え

① 1時 45分の時計を見つけよう

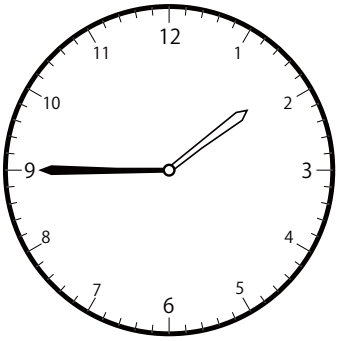

（○）

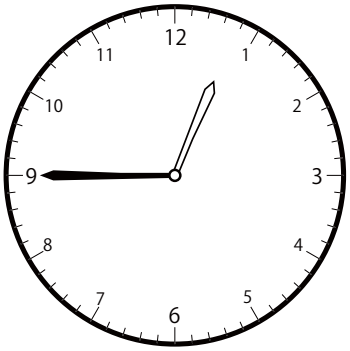

（　　）

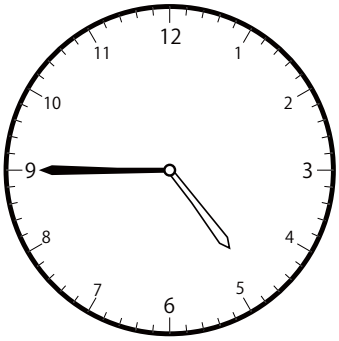

（　　）

② 1時 50分の時計を見つけよう

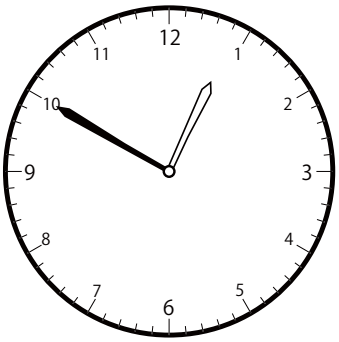

（　　）

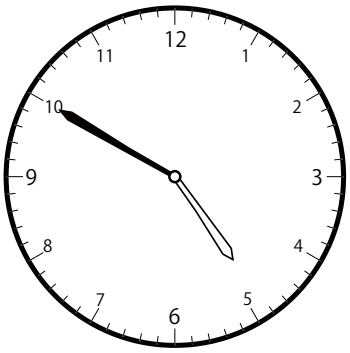

（　　）

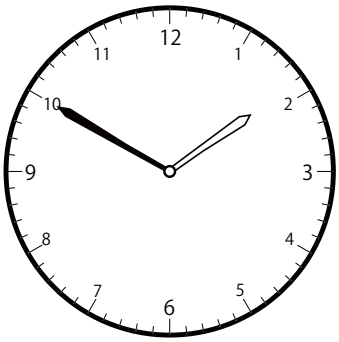

（○）

③ 1時 55分の時計を見つけよう

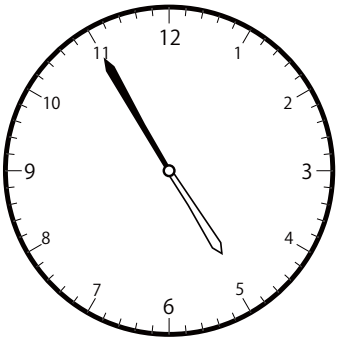

（　　）

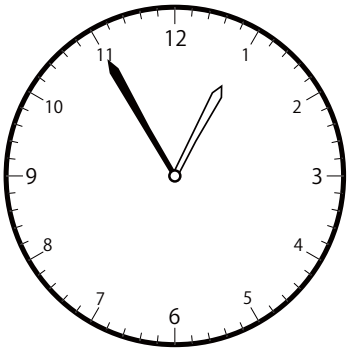

（　　）

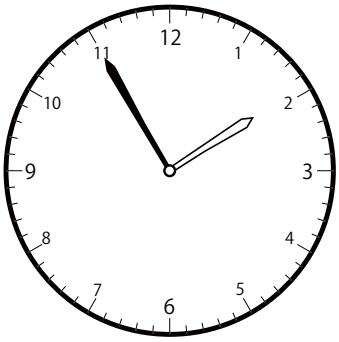

（○）

○○時５分 単位の時計を見つけよう【D1】

問題と同じ時間の時計を見つけて（　）に○をつけましょう。

答え

① 2時 0分の時計を見つけよう

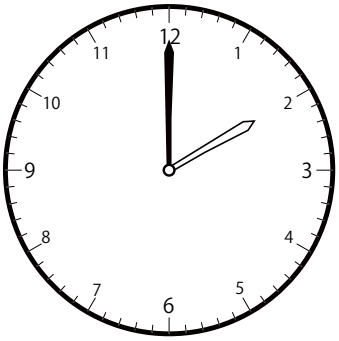

（○）

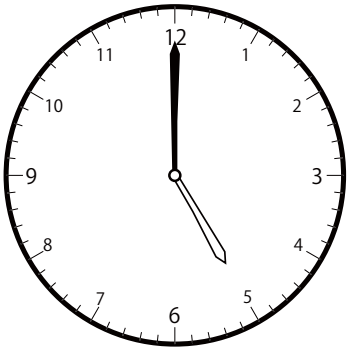

（　　）

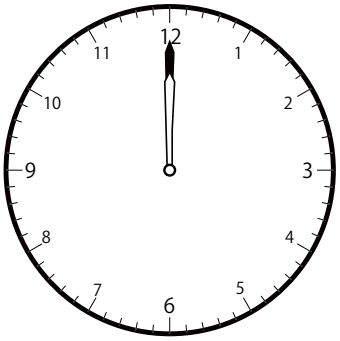

（　　）

② 2時 5分の時計を見つけよう

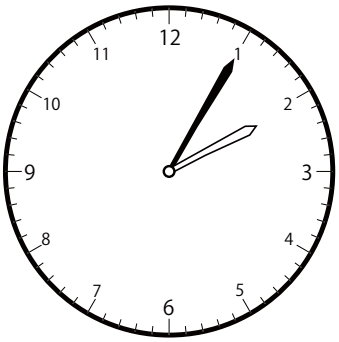

（○）

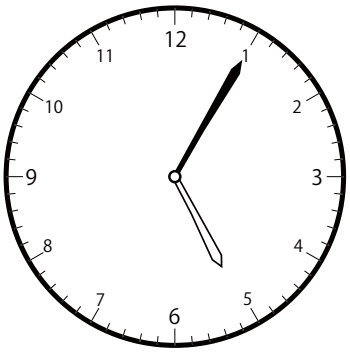

（　　）

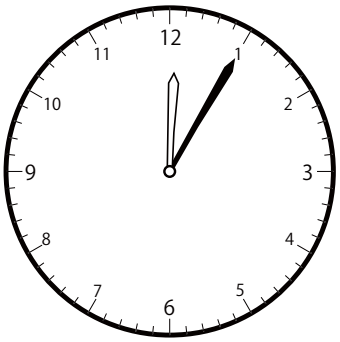

（　　）

③ 2時 10分の時計を見つけよう

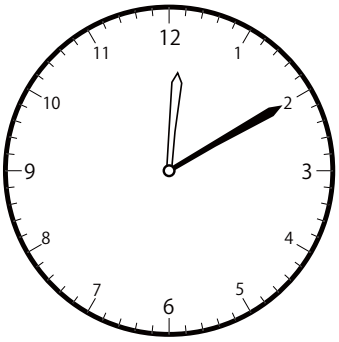

（　　）

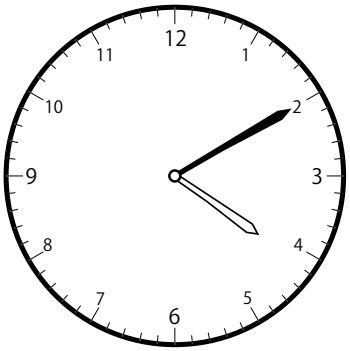

（　　）

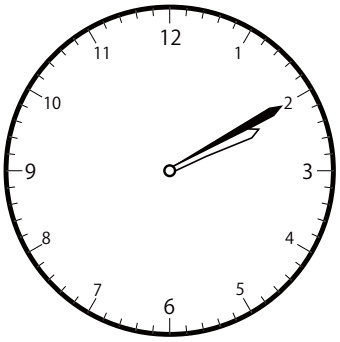

（○）

○○時５分 単位の時計を見つけよう【DI】

問題と同じ時間の時計を見つけて（　）に○をつけましょう。

答え

① 2時 15分の時計を見つけよう

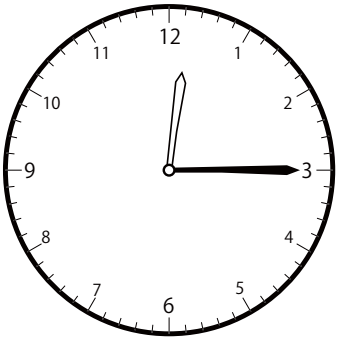

（　　）

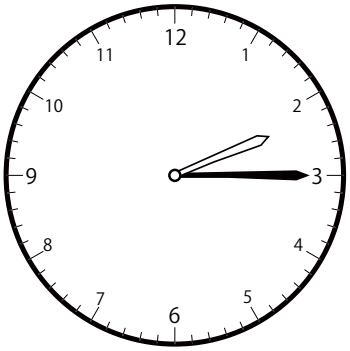

（○）

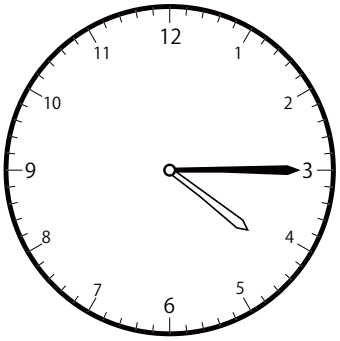

（　　）

② 2時 20分の時計を見つけよう

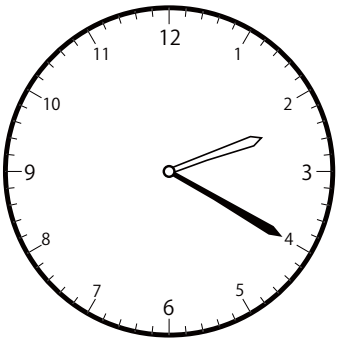

（○）

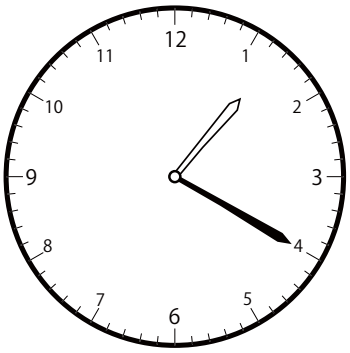

（　　）

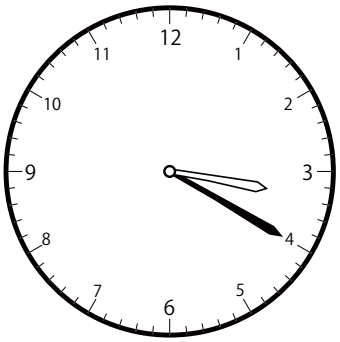

（　　）

③ 2時 25分の時計を見つけよう

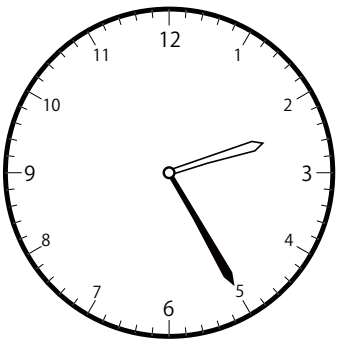

（○）

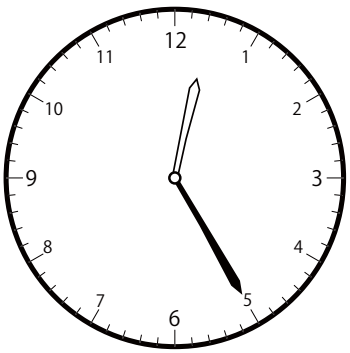

（　　）

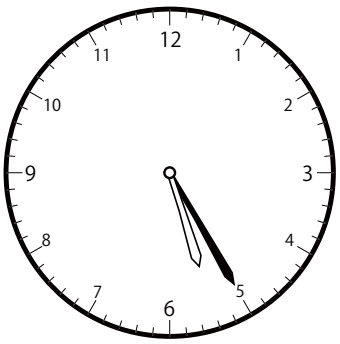

（　　）

○○時５分 単位の時計を見つけよう【DI】

問題と同じ時間の時計を見つけて（　）に○をつけましょう。

答え

① 2時30分の時計を見つけよう

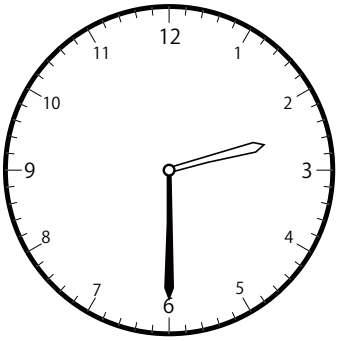

（○）

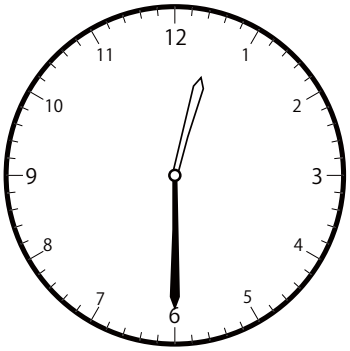

（　　）

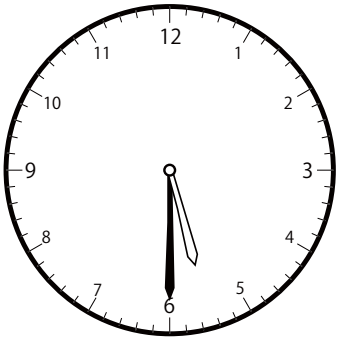

（　　）

② 2時35分の時計を見つけよう

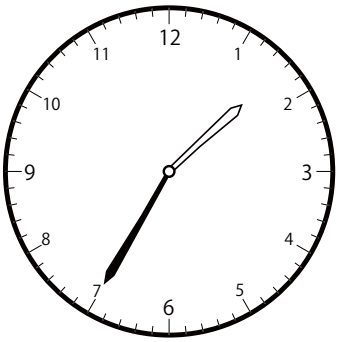

（　　）

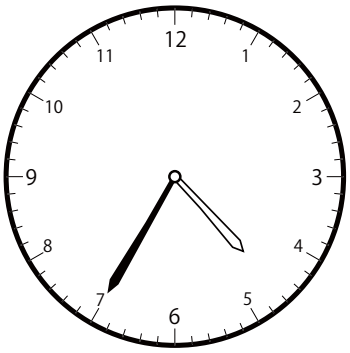

（　　）

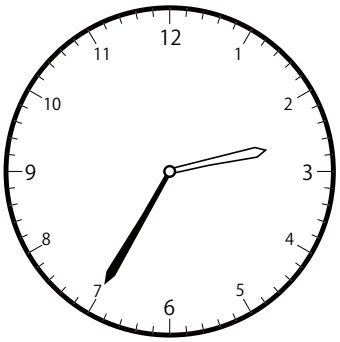

（○）

③ 2時40分の時計を見つけよう

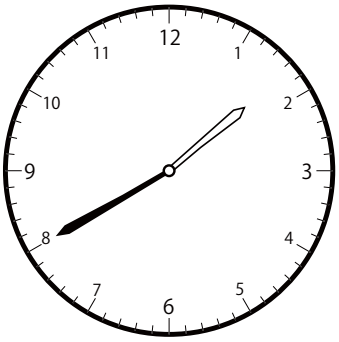

（　　）

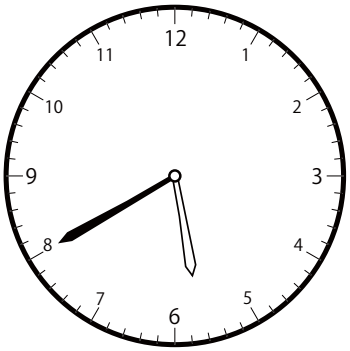

（　　）

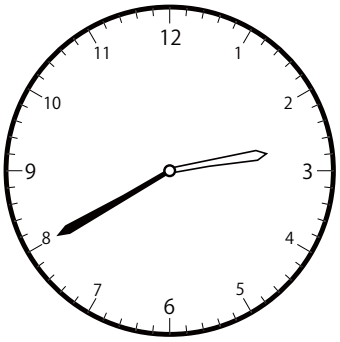

（○）

○○時５分 単位の時計を見つけよう【DI】

問題と同じ時間の時計を見つけて（　）に○をつけましょう。

答え

① 2時45分の時計を見つけよう

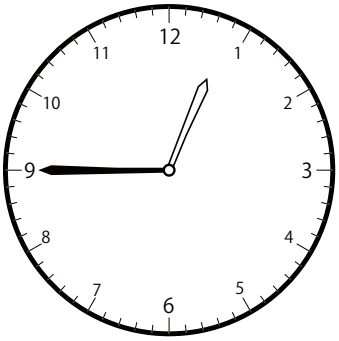

（　　）

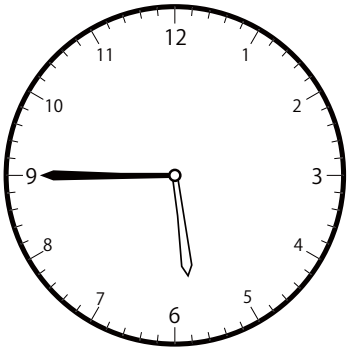

（　　）

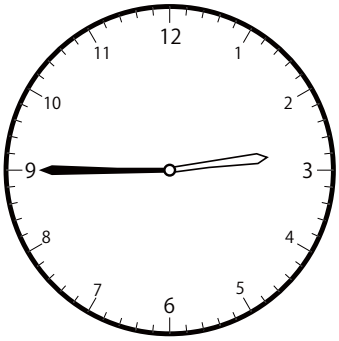

（○）

② 2時50分の時計を見つけよう

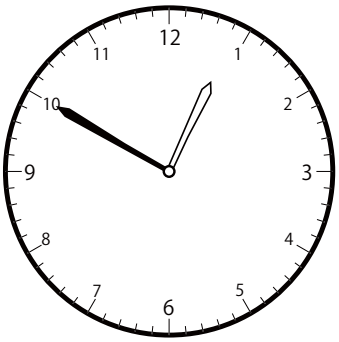

（　　）

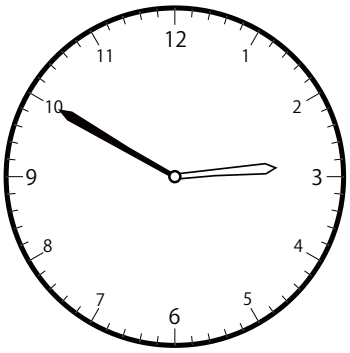

（○）

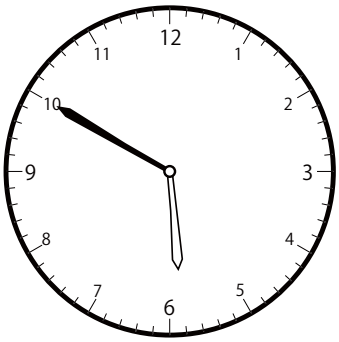

（　　）

③ 2時55分の時計を見つけよう

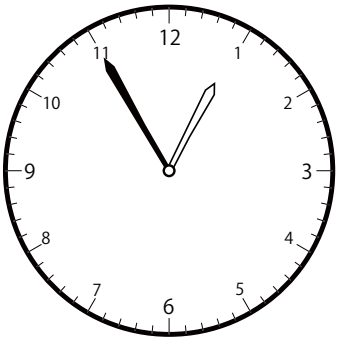

（　　）

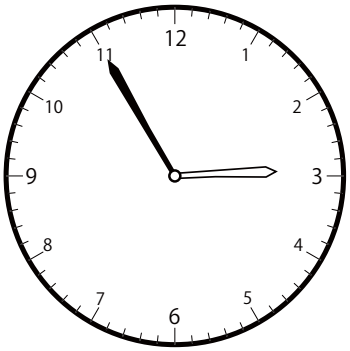

（○）

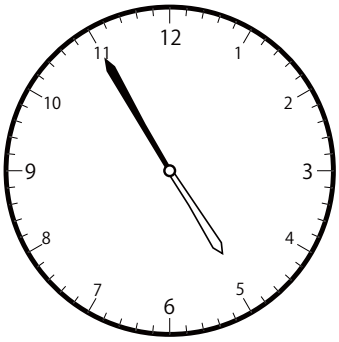

（　　）

○○時５分 単位の時計を見つけよう【DI】

問題と同じ時間の時計を見つけて（　）に○をつけましょう。

答え

① 3時 0分の時計を見つけよう

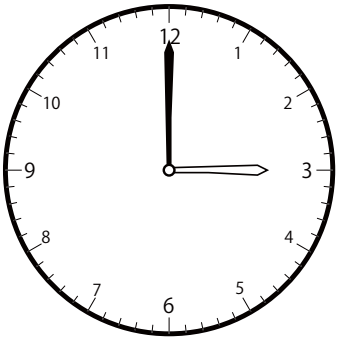

（○）

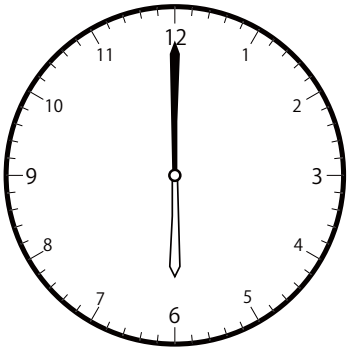

（　　）

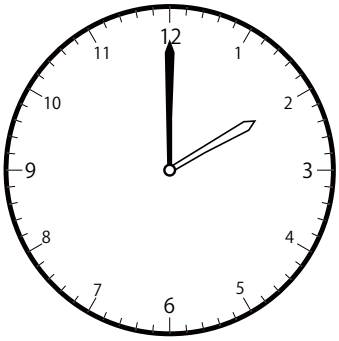

（　　）

② 3時 5分の時計を見つけよう

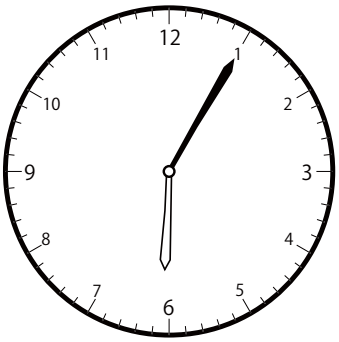

（　　）

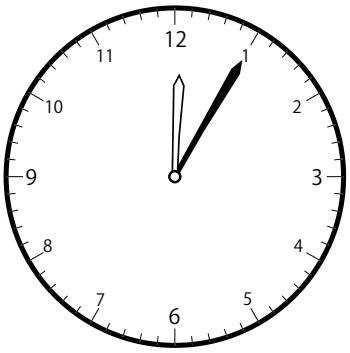

（　　）

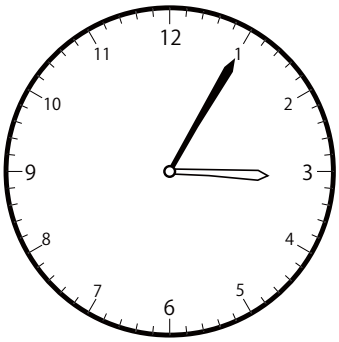

（○）

③ 3時 10分の時計を見つけよう

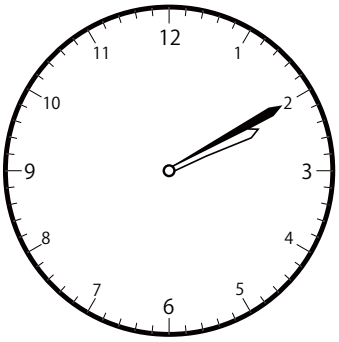

（　　）

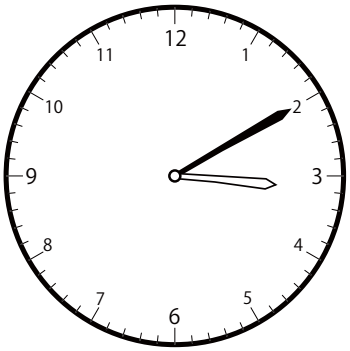

（○）

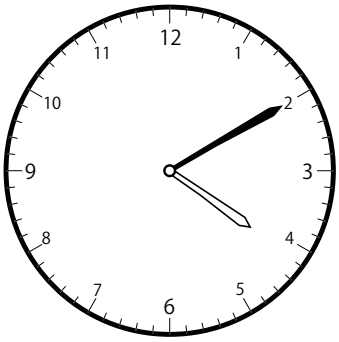

（　　）

○○時５分 単位の時計を見つけよう【DI】

問題と同じ時間の時計を見つけて（　）に○をつけましょう。

答え

① 3時 15分の時計を見つけよう

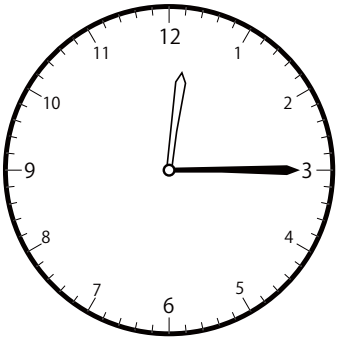

（　　）

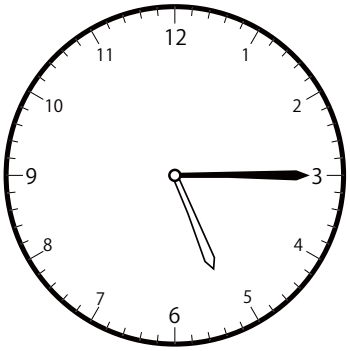

（　　）

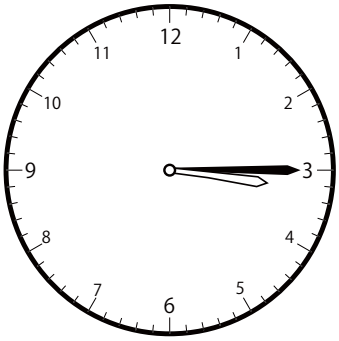

（○）

② 3時 20分の時計を見つけよう

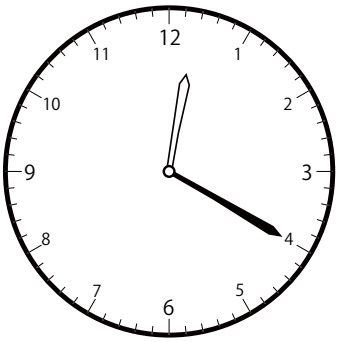

（　　）

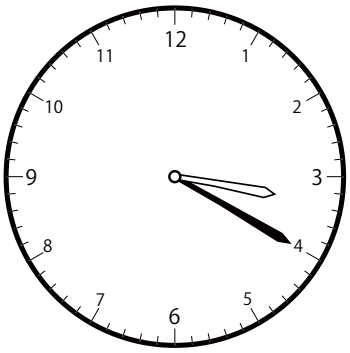

（○）

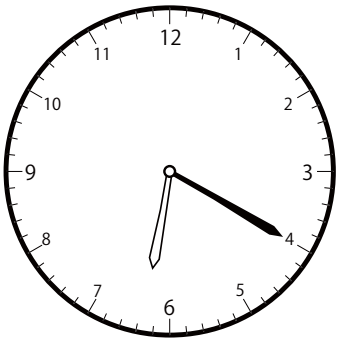

（　　）

③ 3時 25分の時計を見つけよう

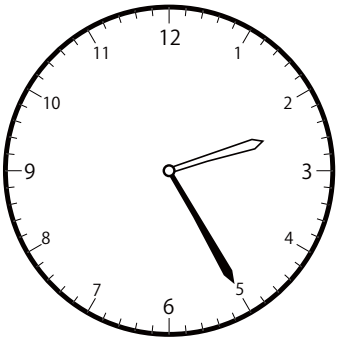

（　　）

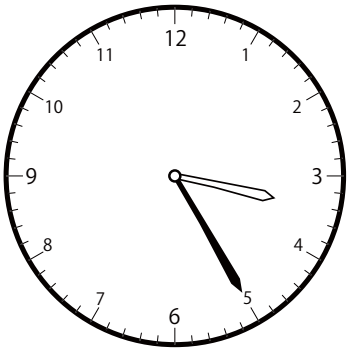

（○）

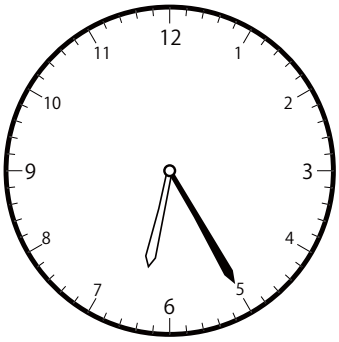

（　　）

○○時５分 単位の時計を見つけよう【D1】

問題と同じ時間の時計を見つけて（　）に○をつけましょう。

答え

① 3時30分の時計を見つけよう

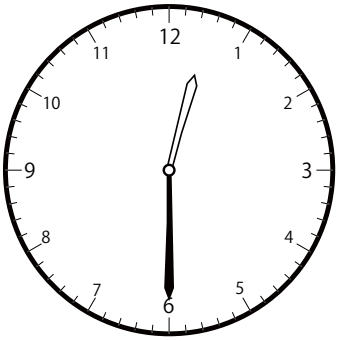

（　　）

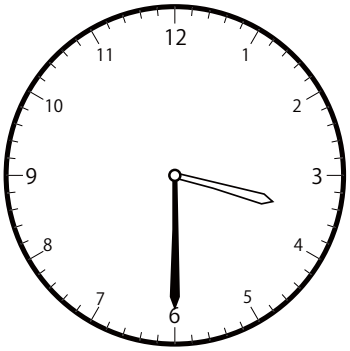

（○）

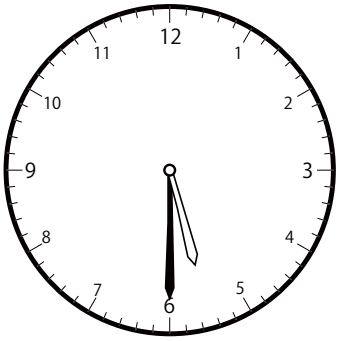

（　　）

② 3時35分の時計を見つけよう

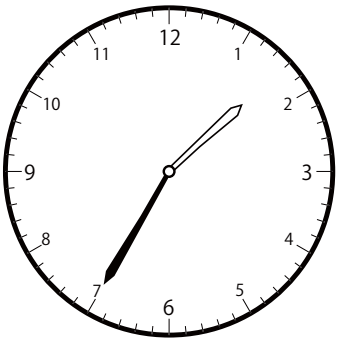

（　　）

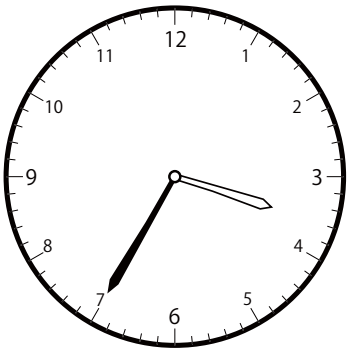

（○）

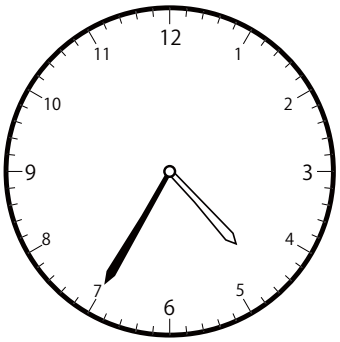

（　　）

③ 3時40分の時計を見つけよう

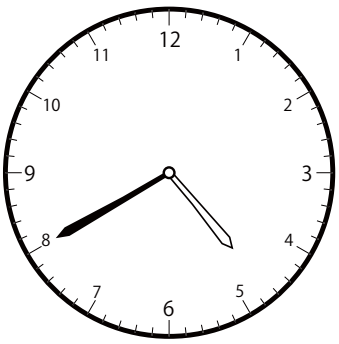

（　　）

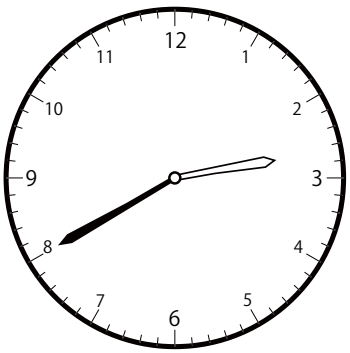

（　　）

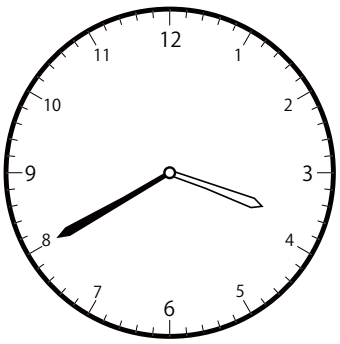

（○）

○○時５分 単位の時計を見つけよう【DI】

問題と同じ時間の時計を見つけて（　）に○をつけましょう。

答え

① 3時45分の時計を見つけよう

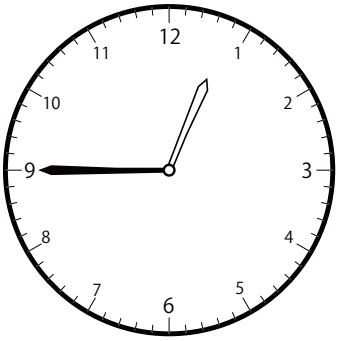

（　　）

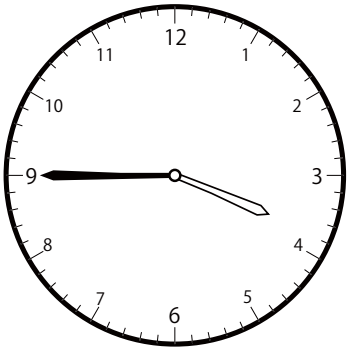

（○）

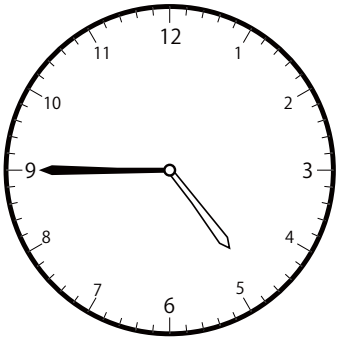

（　　）

② 3時50分の時計を見つけよう

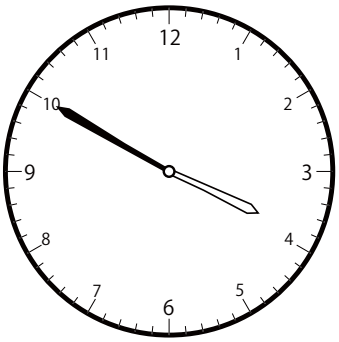

（○）

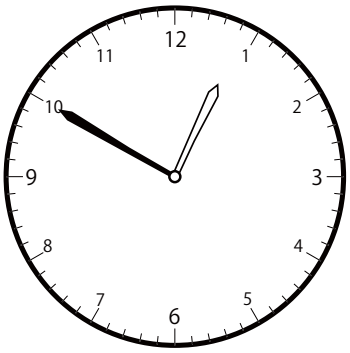

（　　）

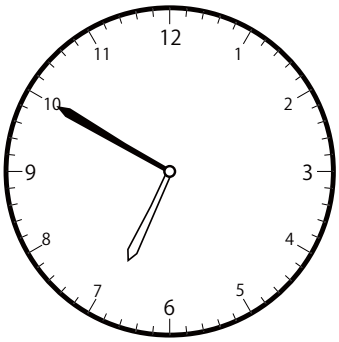

（　　）

③ 3時55分の時計を見つけよう

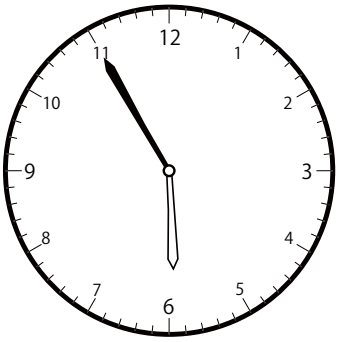

（　　）

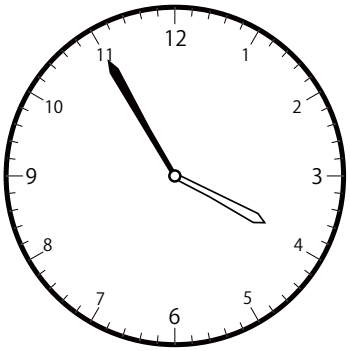

（○）

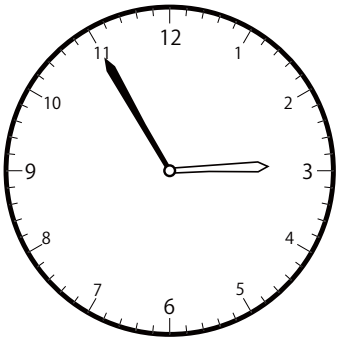

（　　）

○○時５分 単位の時計を見つけよう【D1】

問題と同じ時間の時計を見つけて（　）に○をつけましょう。

答え

① 4時 0分の時計を見つけよう

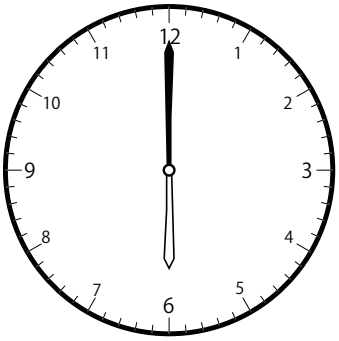

（　　）

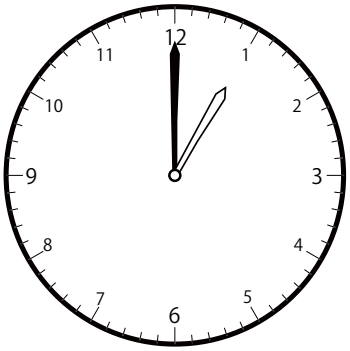

（　　）

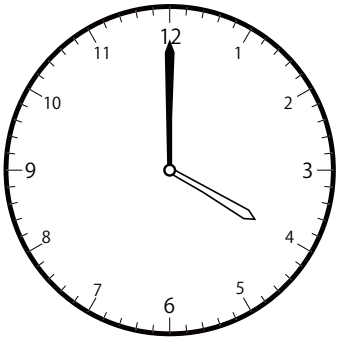

（○）

② 4時 5分の時計を見つけよう

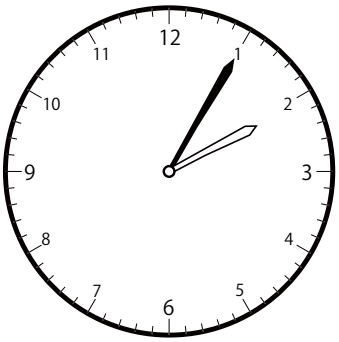

（　　）

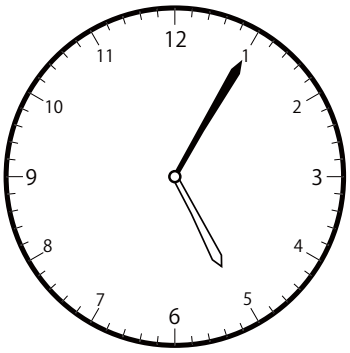

（　　）

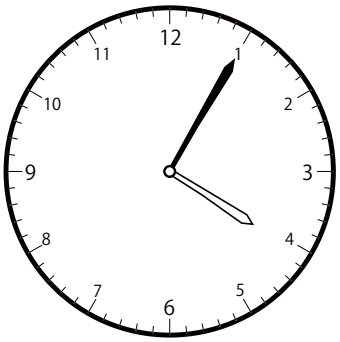

（○）

③ 4時 10分の時計を見つけよう

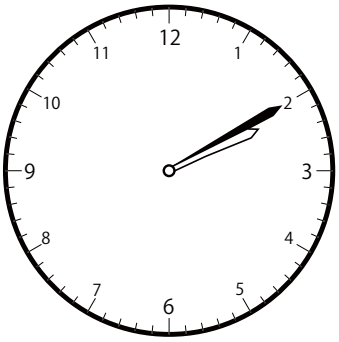

（　　）

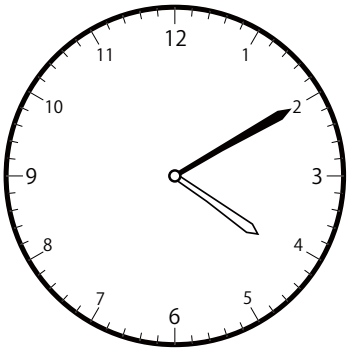

（○）

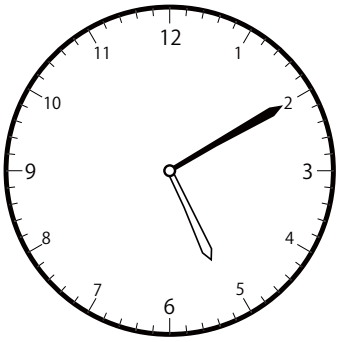

（　　）

○○時５分 単位の時計を見つけよう【D1】

問題と同じ時間の時計を見つけて（　）に○をつけましょう。

答え

① 4時 15分の時計を見つけよう

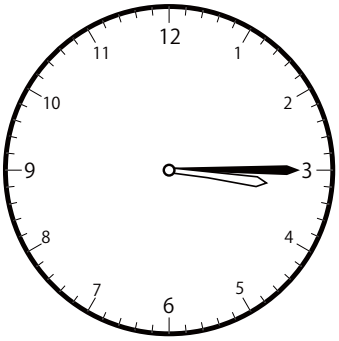

（　　）

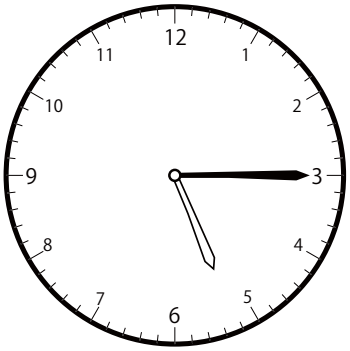

（　　）

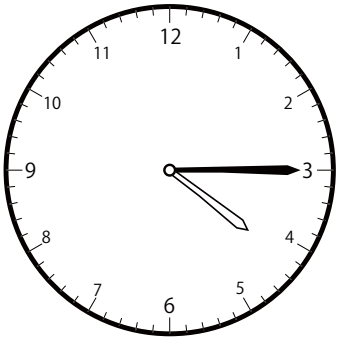

（○）

② 4時 20分の時計を見つけよう

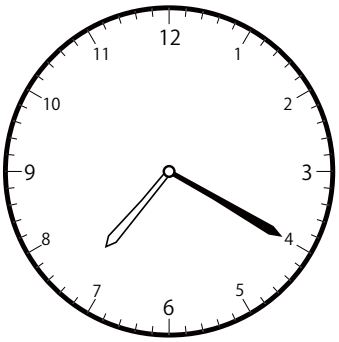

（　　）

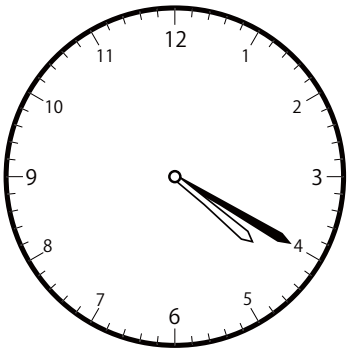

（○）

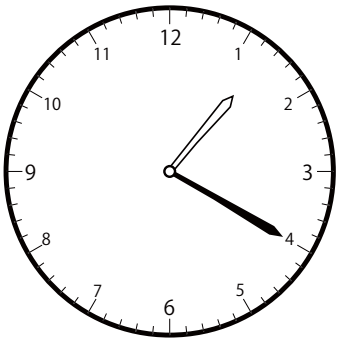

（　　）

③ 4時 25分の時計を見つけよう

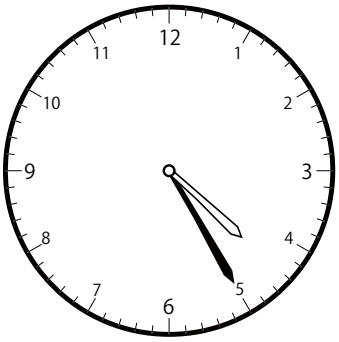

（○）

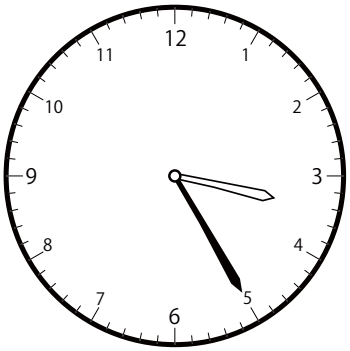

（　　）

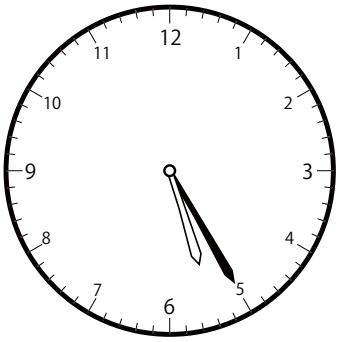

（　　）

○○時５分 単位の時計を見つけよう【DI】

問題と同じ時間の時計を見つけて（　）に○をつけましょう。

答え

① 4時30分の時計を見つけよう

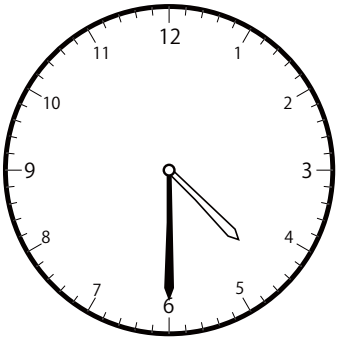

（○）

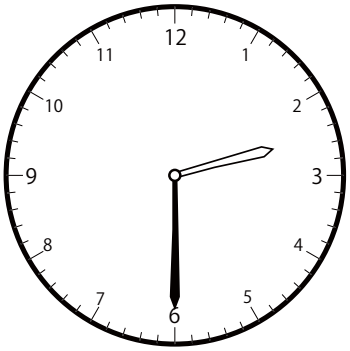

（　　）

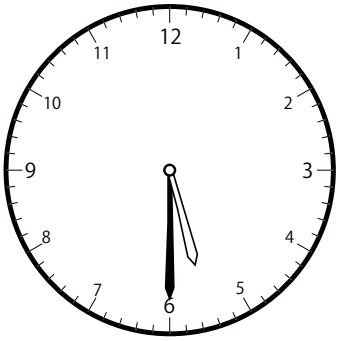

（　　）

② 4時35分の時計を見つけよう

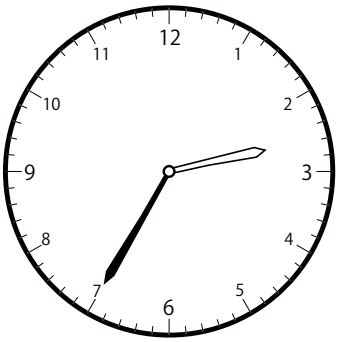

（　　）

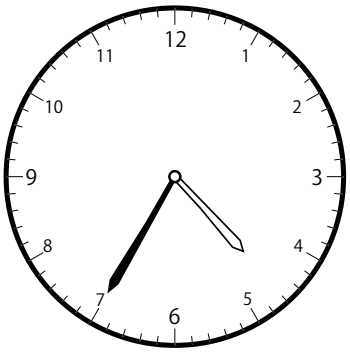

（○）

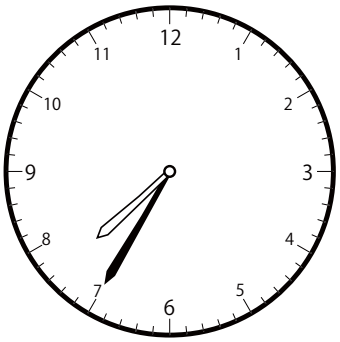

（　　）

③ 4時40分の時計を見つけよう

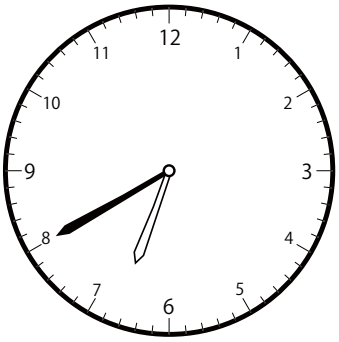

（　　）

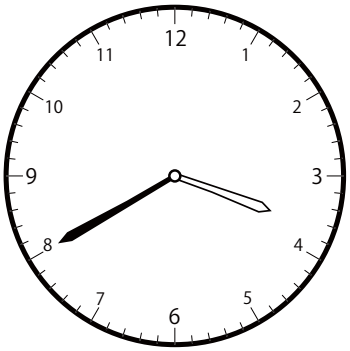

（　　）

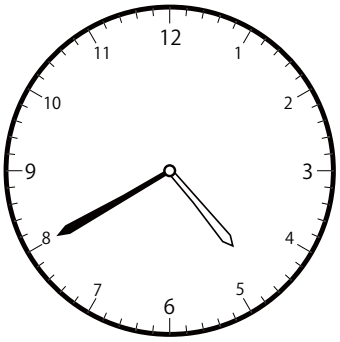

（○）

○○時５分 単位の時計を見つけよう【D1】

問題と同じ時間の時計を見つけて（　）に○をつけましょう。

答え

① 4時45分の時計を見つけよう

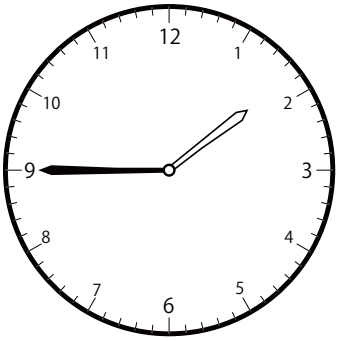

（　　）

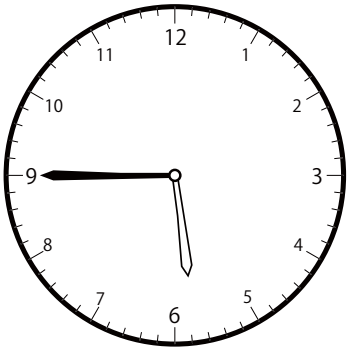

（　　）

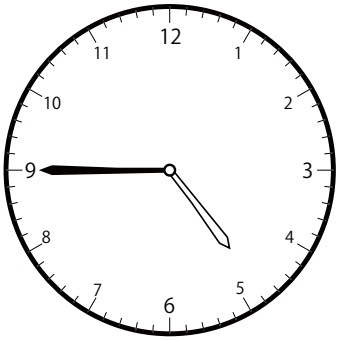

（○）

② 4時50分の時計を見つけよう

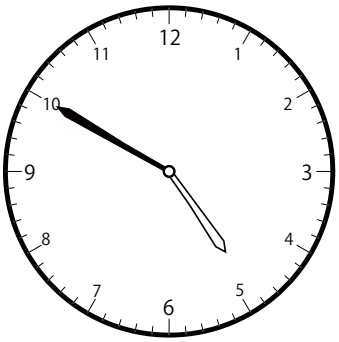

（○）

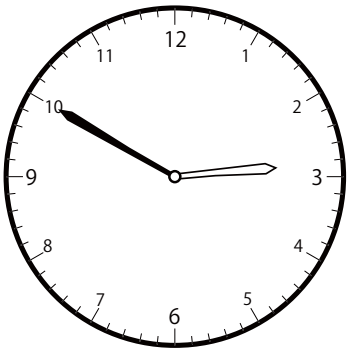

（　　）

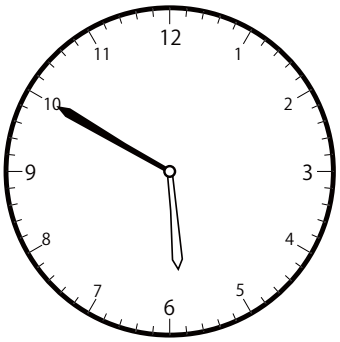

（　　）

③ 4時55分の時計を見つけよう

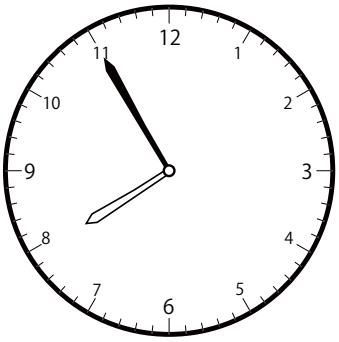

（　　）

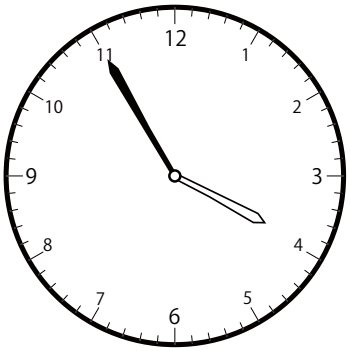

（　　）

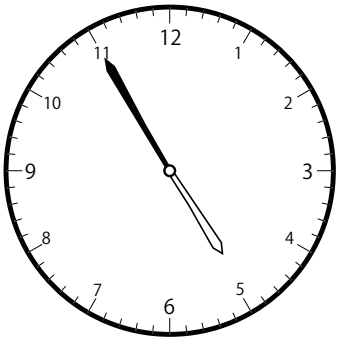

（○）

○○時５分 単位の時計を見つけよう【D1】

問題と同じ時間の時計を見つけて（　）に○をつけましょう。

答え

① 5時 0分の時計を見つけよう

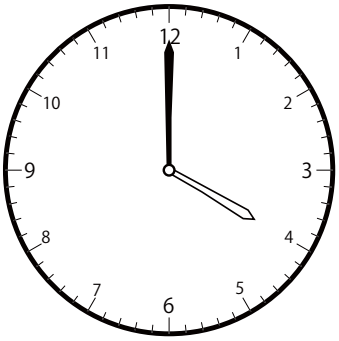

（　　）

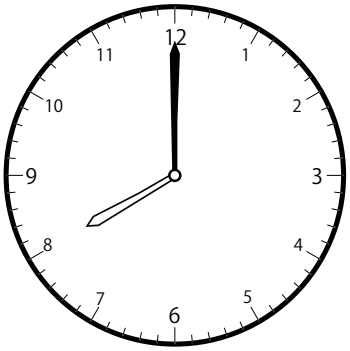

（　　）

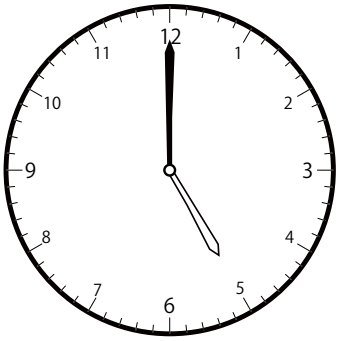

（○）

② 5時 5分の時計を見つけよう

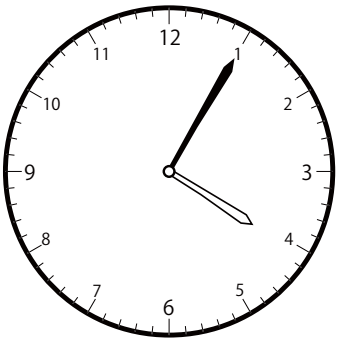

（　　）

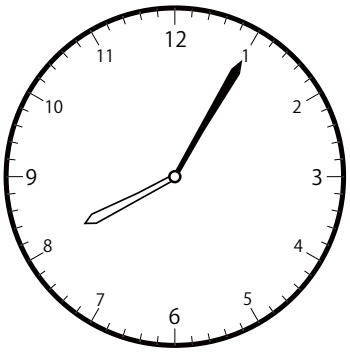

（　　）

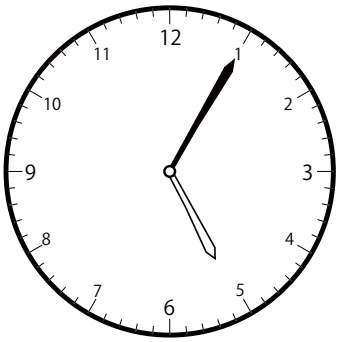

（○）

③ 5時 10分の時計を見つけよう

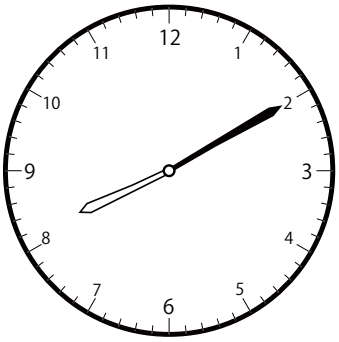

（　　）

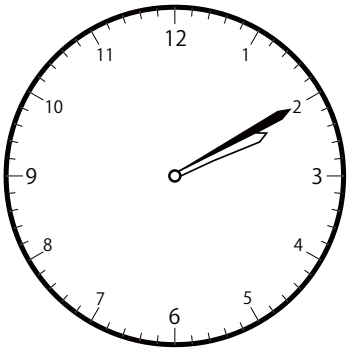

（　　）

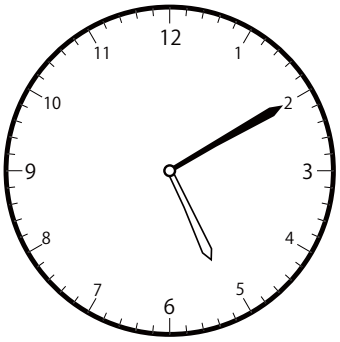

（○）

○○時５分 単位の時計を見つけよう【D1】

問題と同じ時間の時計を見つけて（　）に○をつけましょう。

答え

① 5時 15分の時計を見つけよう

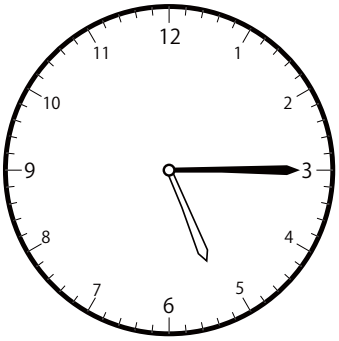

（○）

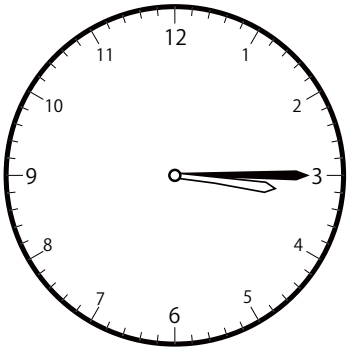

（　）

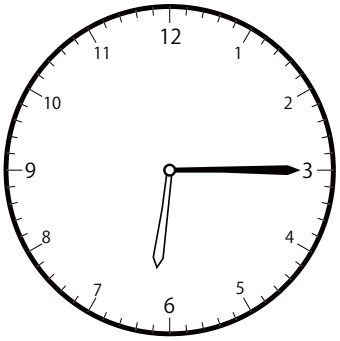

（　）

② 5時 20分の時計を見つけよう

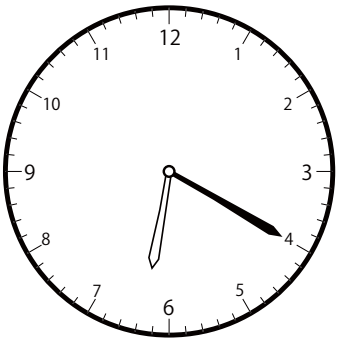

（　）

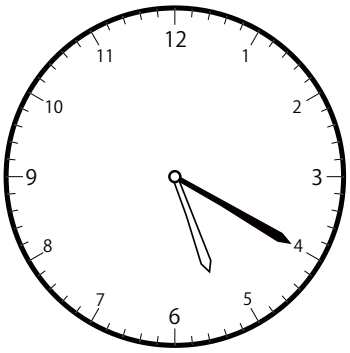

（○）

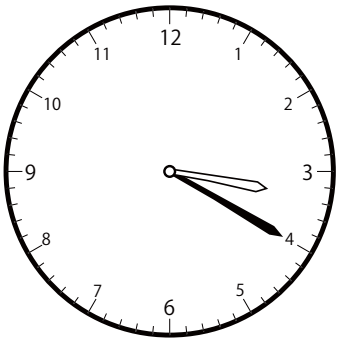

（　）

③ 5時 25分の時計を見つけよう

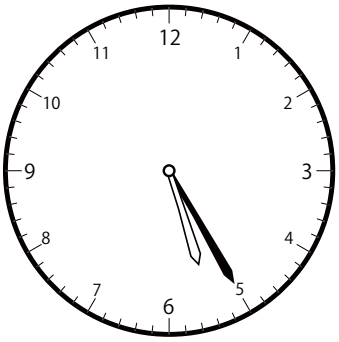

（○）

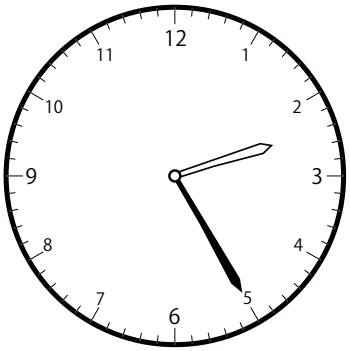

（　）

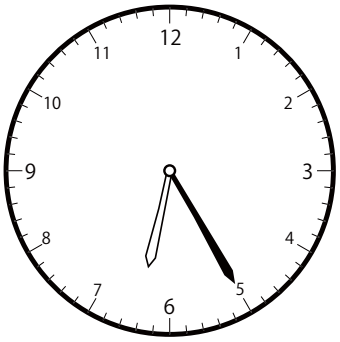

（　）

○○時５分 単位の時計を見つけよう【DI】

問題と同じ時間の時計を見つけて（　）に○をつけましょう。

答え

① 5時30分の時計を見つけよう

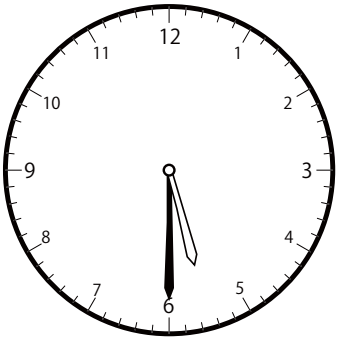

（○）

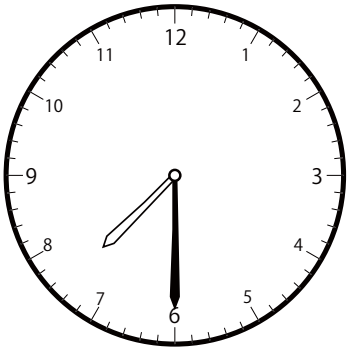

（　　）

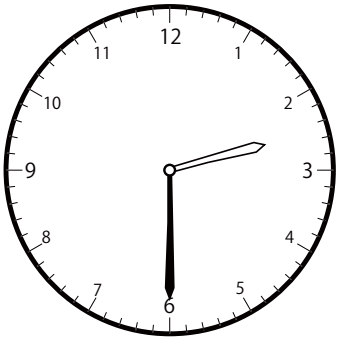

（　　）

② 5時35分の時計を見つけよう

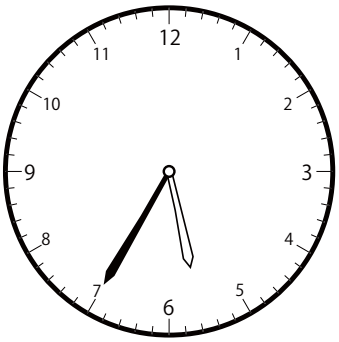

（○）

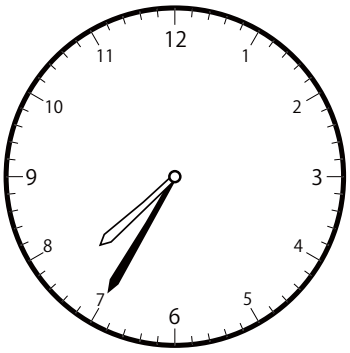

（　　）

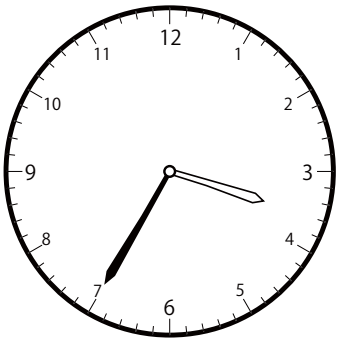

（　　）

③ 5時40分の時計を見つけよう

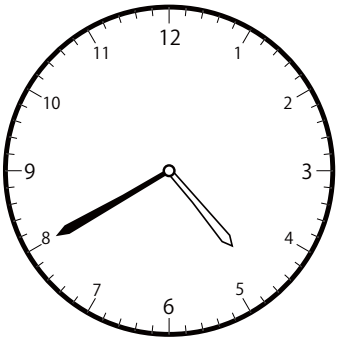

（　　）

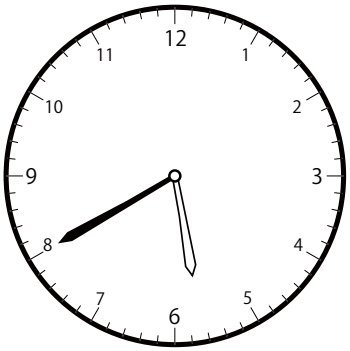

（○）

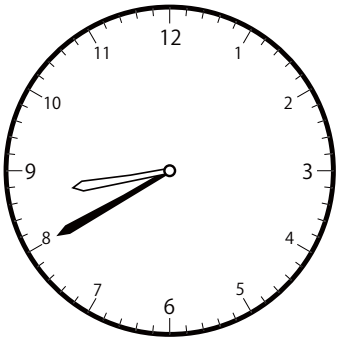

（　　）

○○時５分 単位の時計を見つけよう【DI】

問題と同じ時間の時計を見つけて（　）に○をつけましょう。

答え

① 5時45分の時計を見つけよう

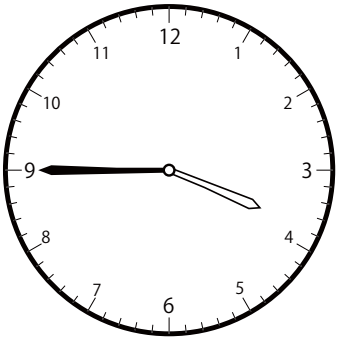

（　　）

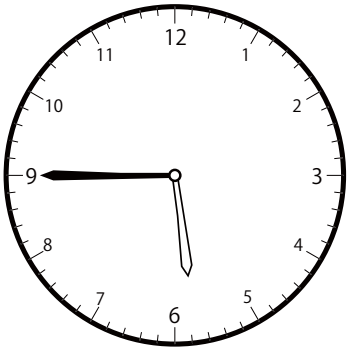

（○）

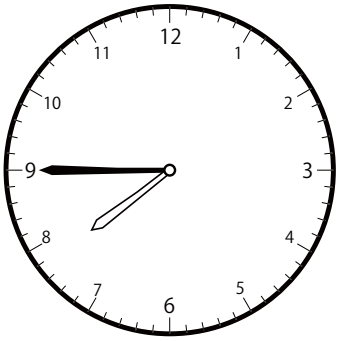

（　　）

② 5時50分の時計を見つけよう

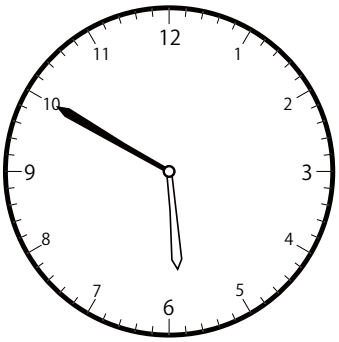

（○）

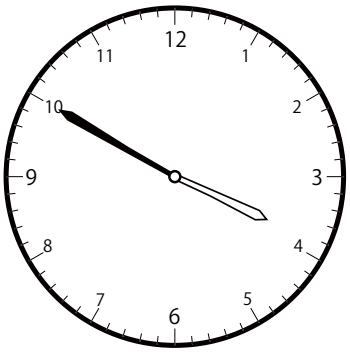

（　　）

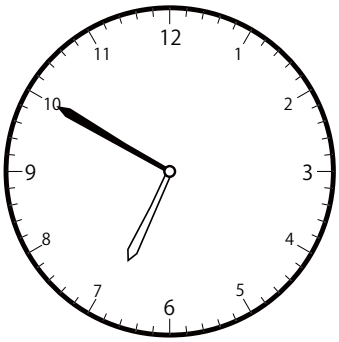

（　　）

③ 5時55分の時計を見つけよう

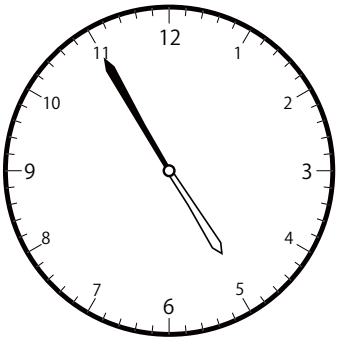

（　　）

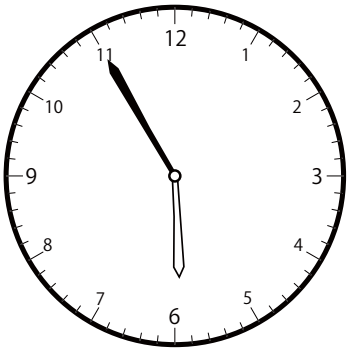

（○）

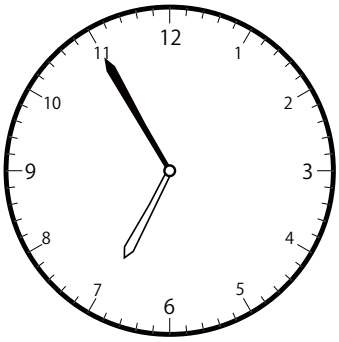

（　　）

○○時５分 単位の時計を見つけよう【D1】

問題と同じ時間の時計を見つけて（　）に○をつけましょう。

答え

① 6時 0分の時計を見つけよう

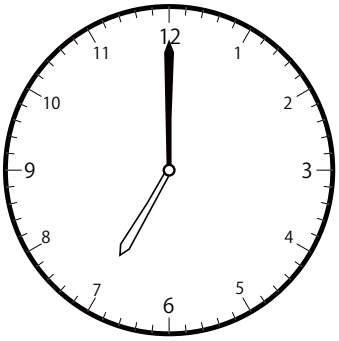

（　　）

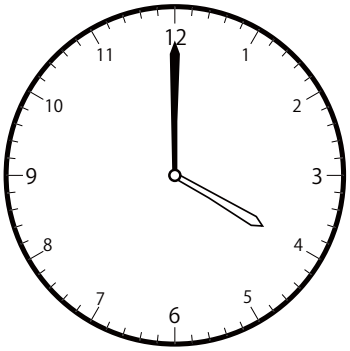

（　　）

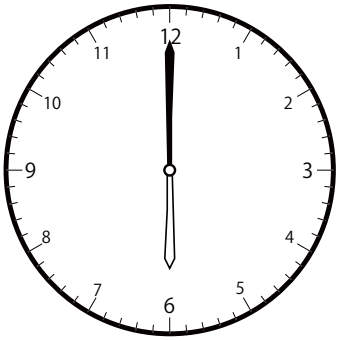

（○）

② 6時 5分の時計を見つけよう

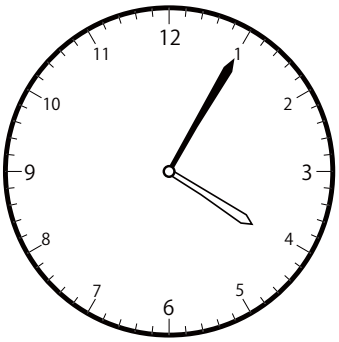

（　　）

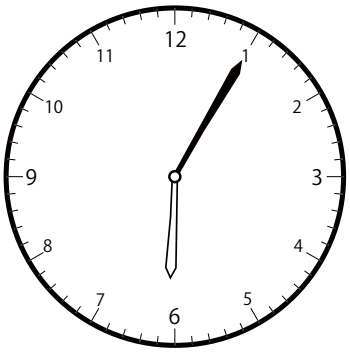

（○）

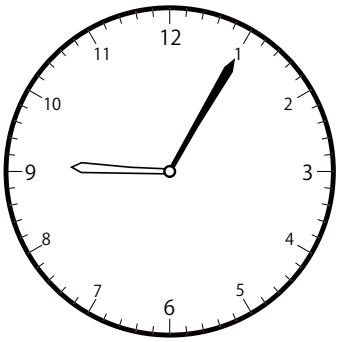

（　　）

③ 6時 10分の時計を見つけよう

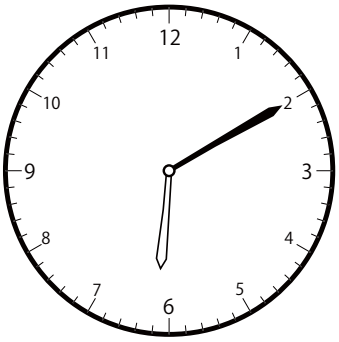

（○）

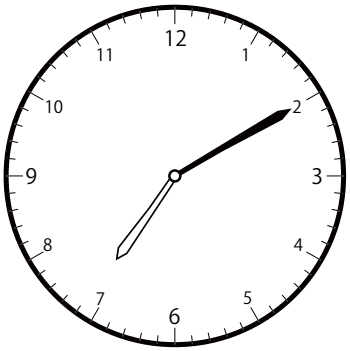

（　　）

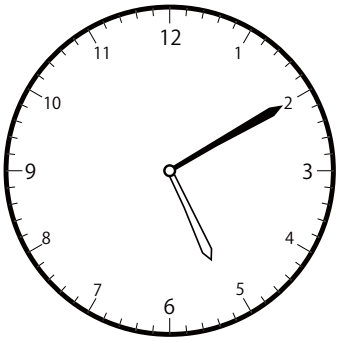

（　　）

○○時５分 単位の時計を見つけよう【DI】

問題と同じ時間の時計を見つけて（　）に○をつけましょう。

答え

① 6時 15分の時計を見つけよう

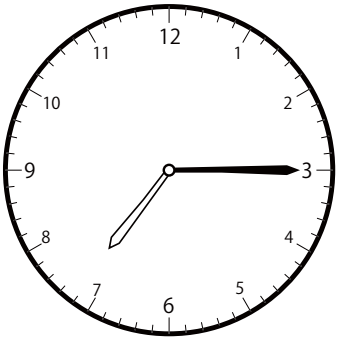

（　　）

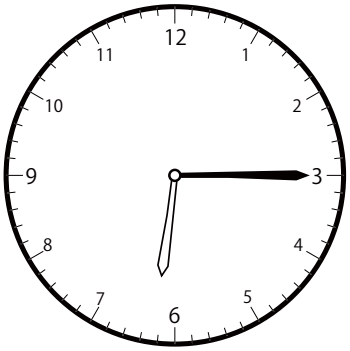

（○）

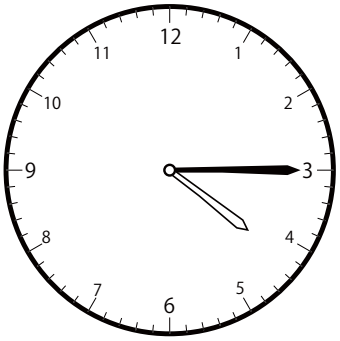

（　　）

② 6時 20分の時計を見つけよう

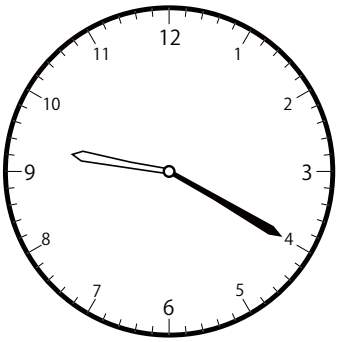

（　　）

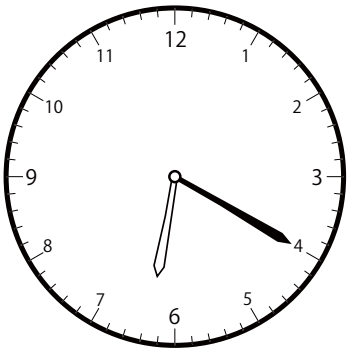

（○）

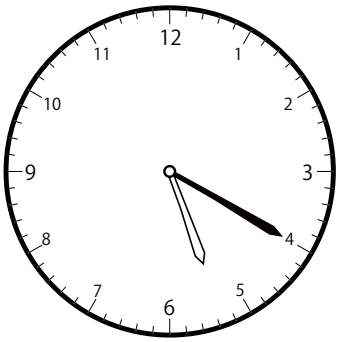

（　　）

③ 6時 25分の時計を見つけよう

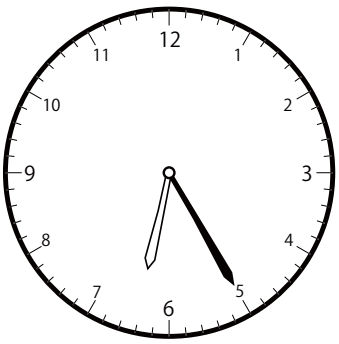

（○）

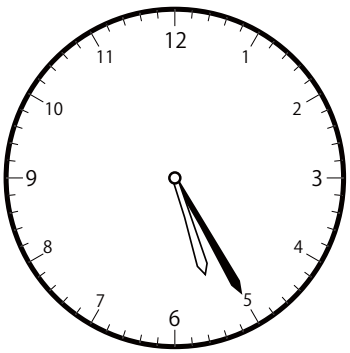

（　　）

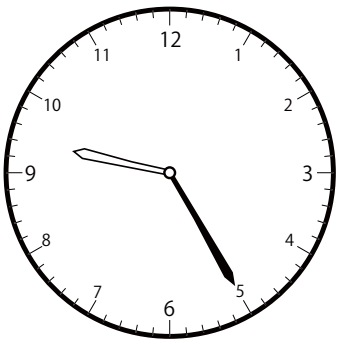

（　　）

○○時５分 単位の時計を見つけよう【DI】

問題と同じ時間の時計を見つけて（　）に○をつけましょう。

答え

① 6時30分の時計を見つけよう

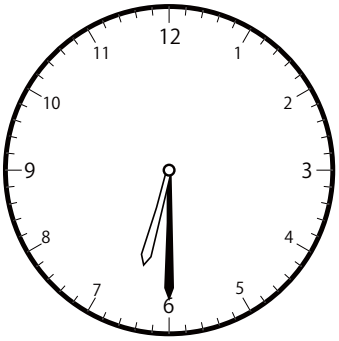

（○）

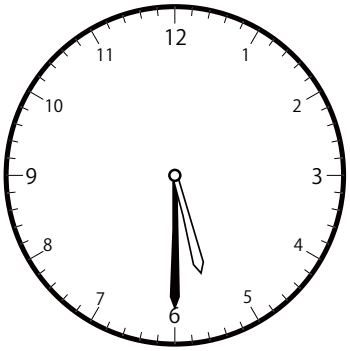

（　　）

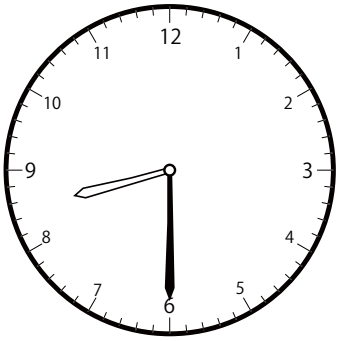

（　　）

② 6時35分の時計を見つけよう

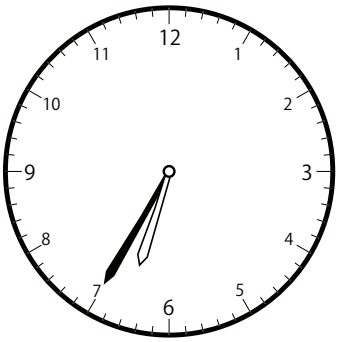

（○）

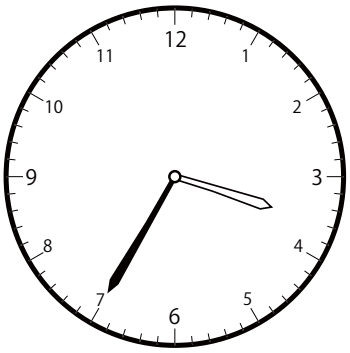

（　　）

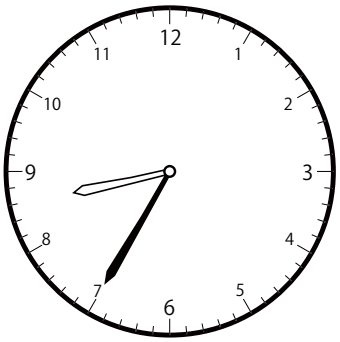

（　　）

③ 6時40分の時計を見つけよう

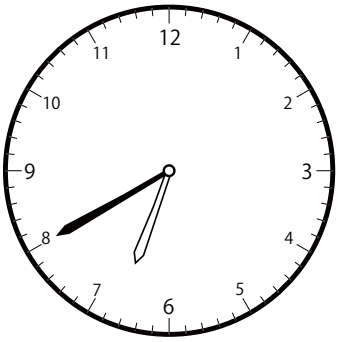

（○）

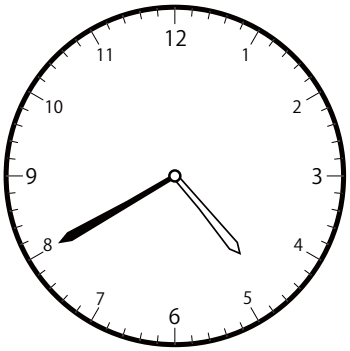

（　　）

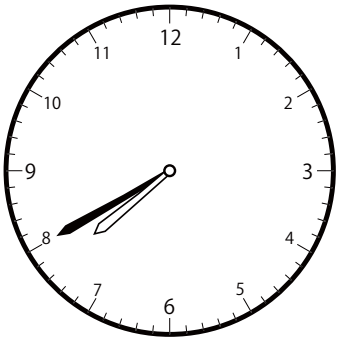

（　　）

○○時５分 単位の時計を見つけよう【DI】

問題と同じ時間の時計を見つけて（　）に○をつけましょう。

答え

① 6時45分の時計を見つけよう

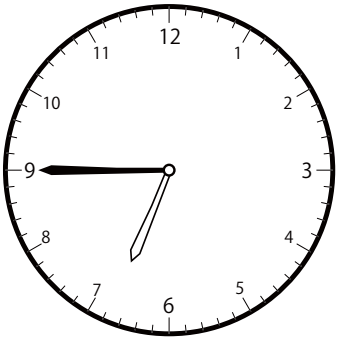

（○）

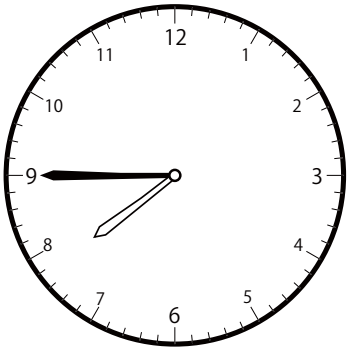

（　　）

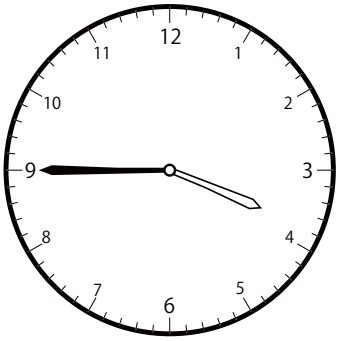

（　　）

② 6時50分の時計を見つけよう

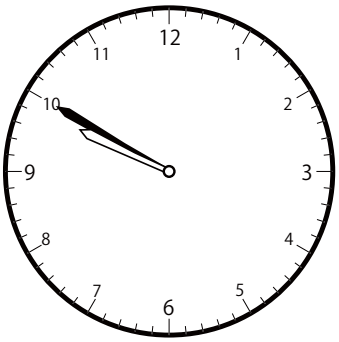

（　　）

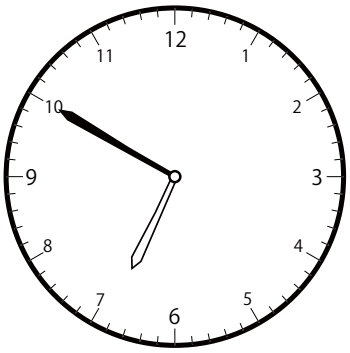

（○）

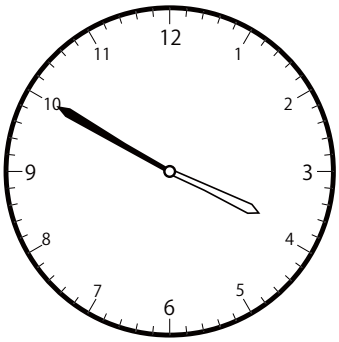

（　　）

③ 6時55分の時計を見つけよう

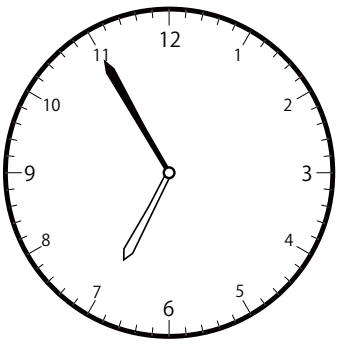

（○）

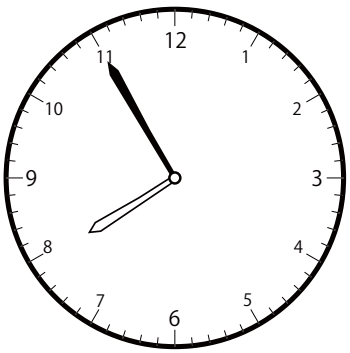

（　　）

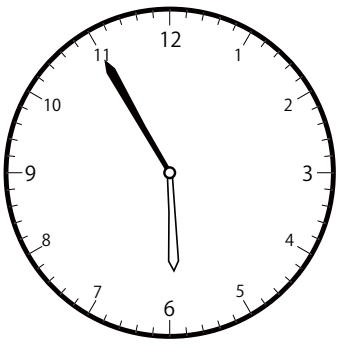

（　　）

○○時５分 単位の時計を見つけよう【DI】

問題と同じ時間の時計を見つけて（　）に○をつけましょう。

答え

① 7時 0分の時計を見つけよう

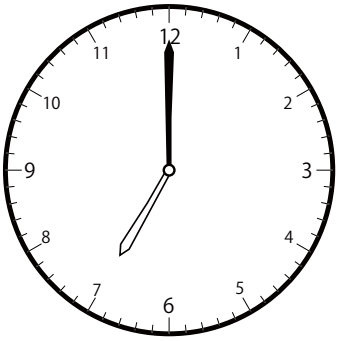

（○）

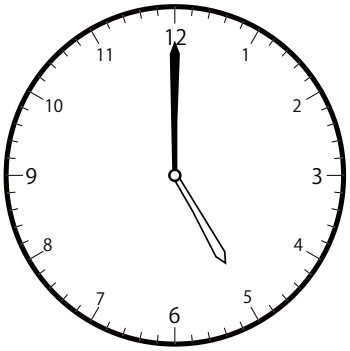

（　）

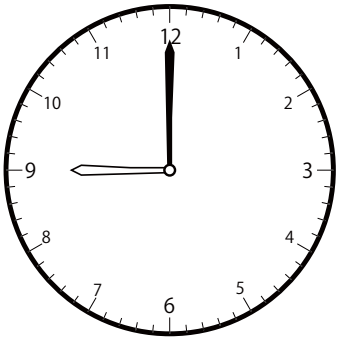

（　）

② 7時 5分の時計を見つけよう

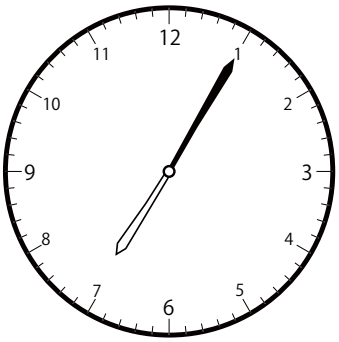

（○）

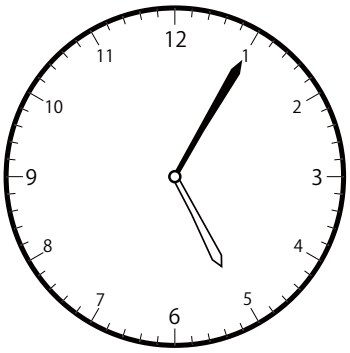

（　）

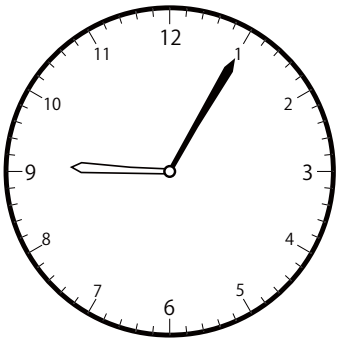

（　）

③ 7時 10分の時計を見つけよう

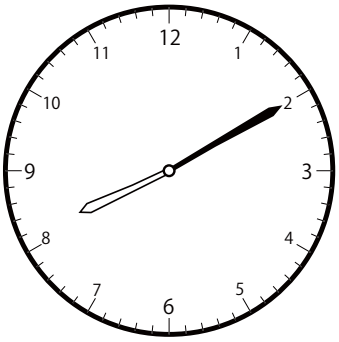

（　）

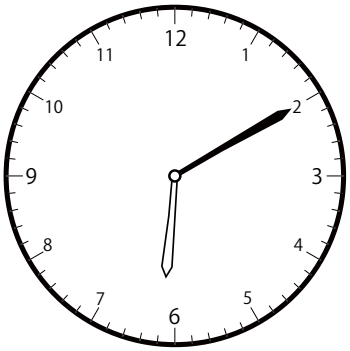

（　）

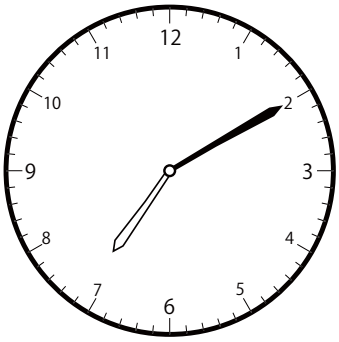

（○）

○○時５分 単位の時計を見つけよう【DI】

問題と同じ時間の時計を見つけて（　）に○をつけましょう。

答え

① 7時 15分の時計を見つけよう

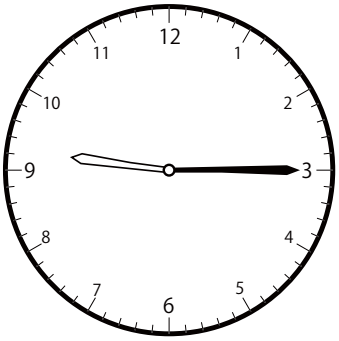

（　　）

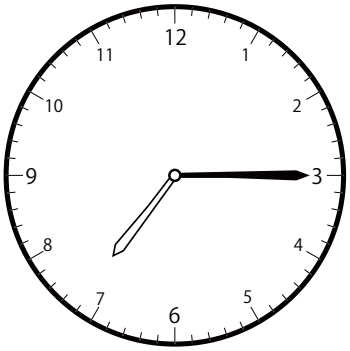

（○）

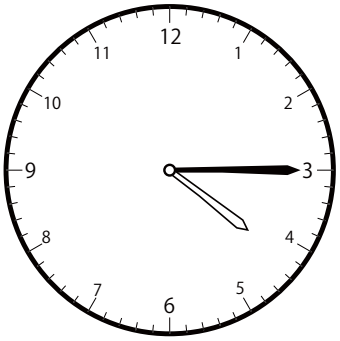

（　　）

② 7時 20分の時計を見つけよう

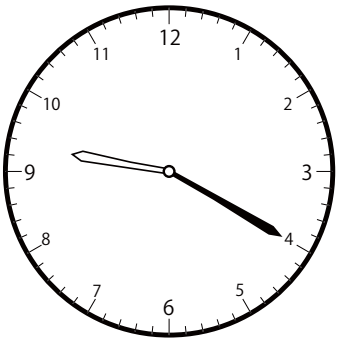

（　　）

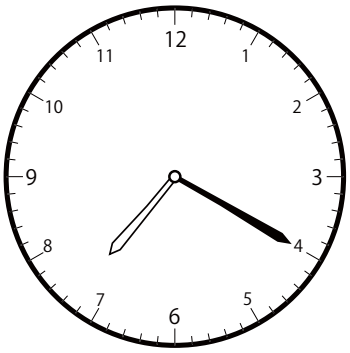

（○）

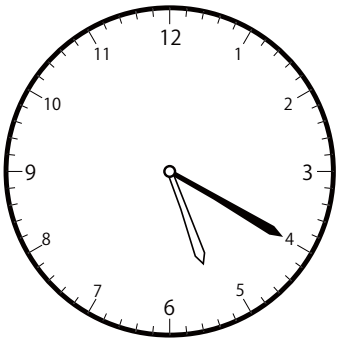

（　　）

③ 7時 25分の時計を見つけよう

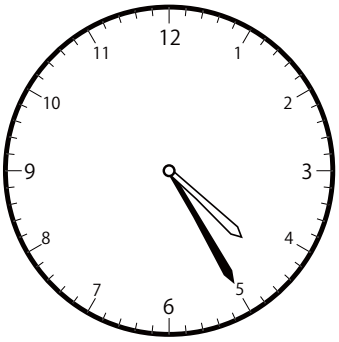

（　　）

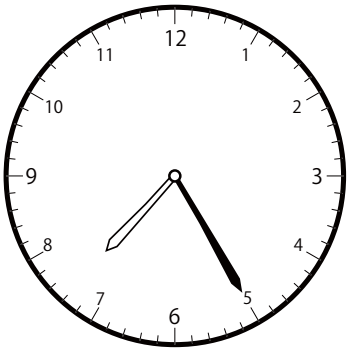

（○）

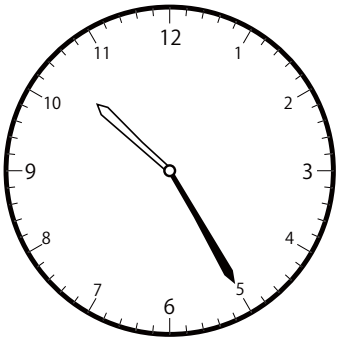

（　　）

○○時５分 単位の時計を見つけよう【DI】

問題と同じ時間の時計を見つけて（　）に○をつけましょう。

答え

① 7時30分の時計を見つけよう

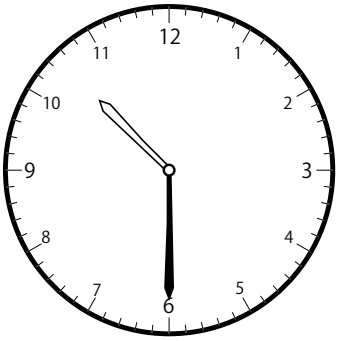

（　　）

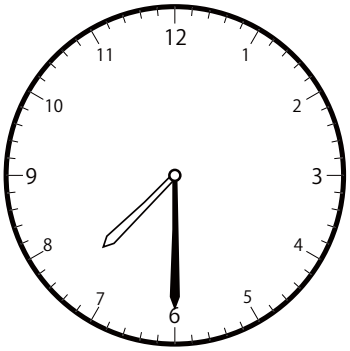

（○）

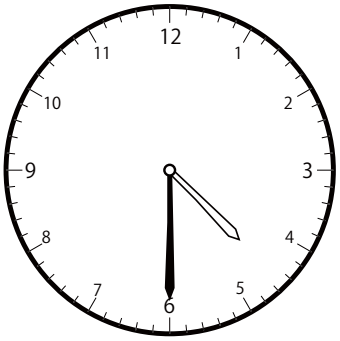

（　　）

② 7時35分の時計を見つけよう

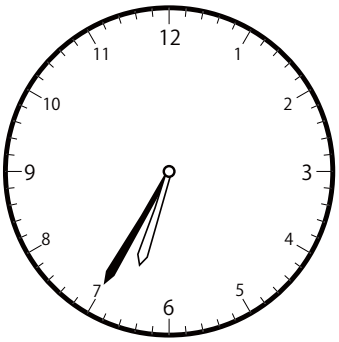

（　　）

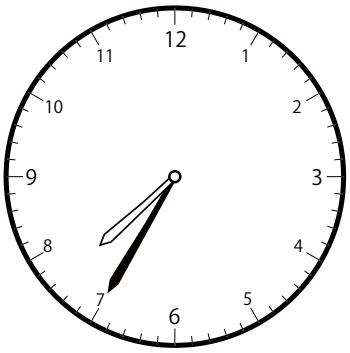

（○）

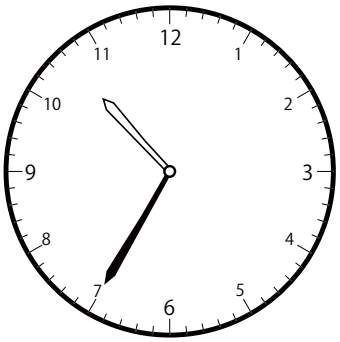

（　　）

③ 7時40分の時計を見つけよう

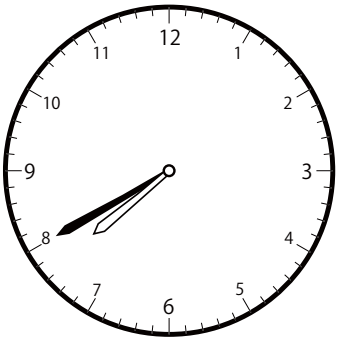

（○）

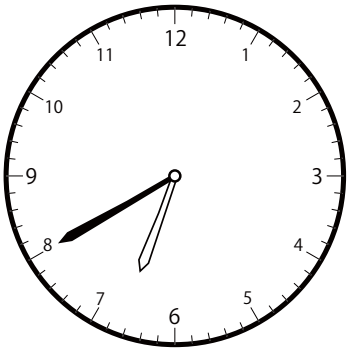

（　　）

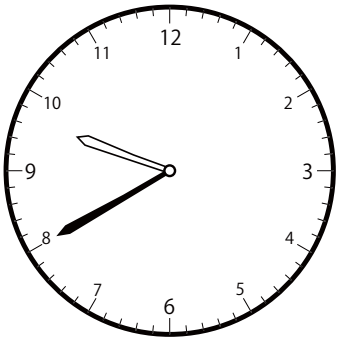

（　　）

○○時５分 単位の時計を見つけよう【DI】

問題と同じ時間の時計を見つけて（　）に○をつけましょう。

答え

① 7時45分の時計を見つけよう

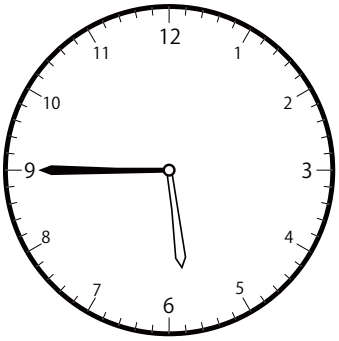

（　　）

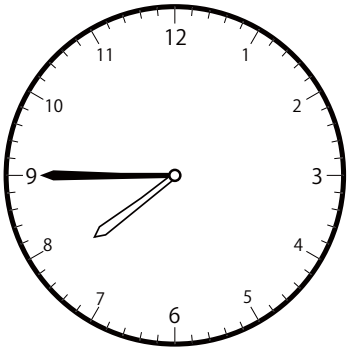

（○）

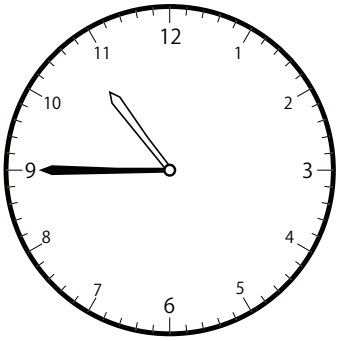

（　　）

② 7時50分の時計を見つけよう

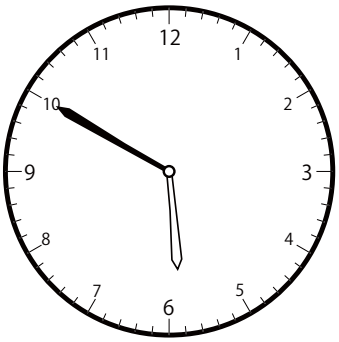

（　　）

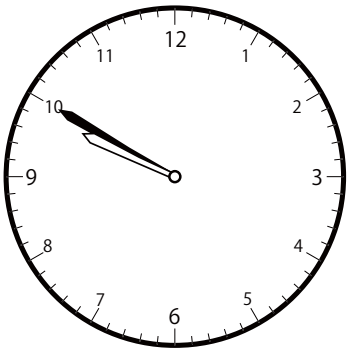

（　　）

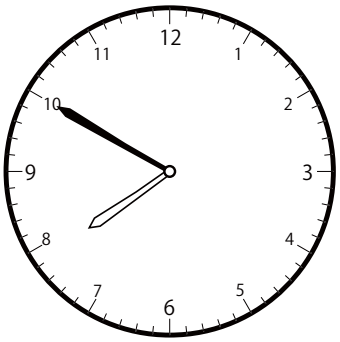

（○）

③ 7時55分の時計を見つけよう

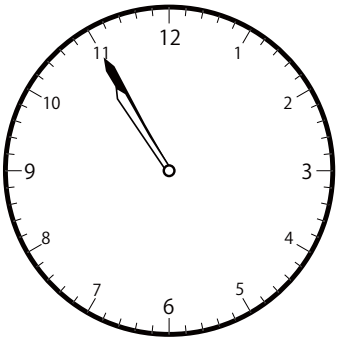

（　　）

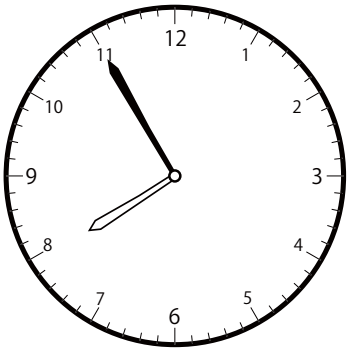

（○）

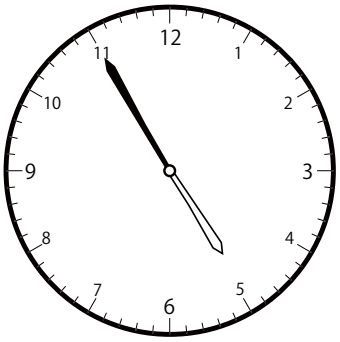

（　　）

○○時５分 単位の時計を見つけよう【DI】

問題と同じ時間の時計を見つけて（　）に○をつけましょう。

答え

① 8時 0分の時計を見つけよう

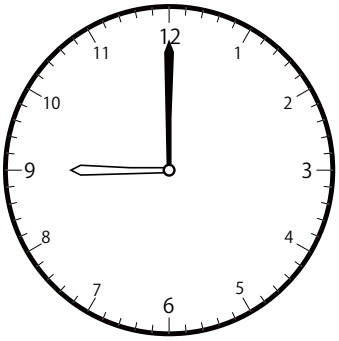

（　　）

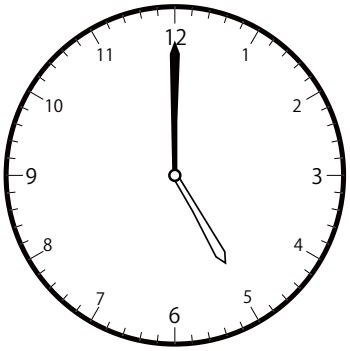

（　　）

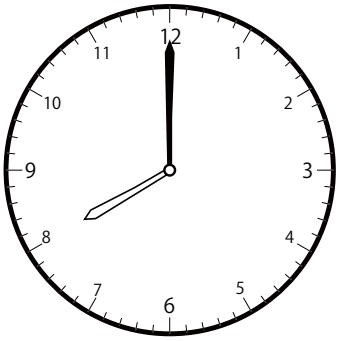

（○）

② 8時 5分の時計を見つけよう

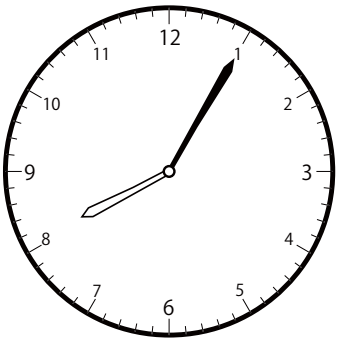

（○）

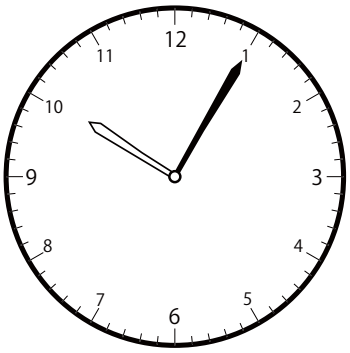

（　　）

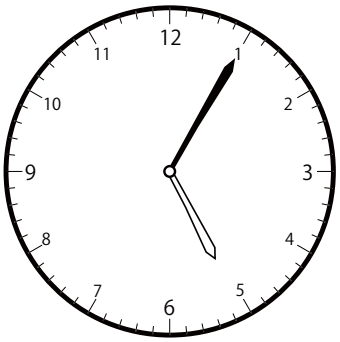

（　　）

③ 8時 10分の時計を見つけよう

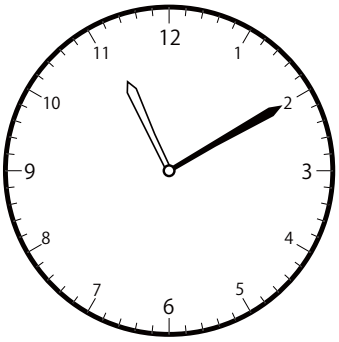

（　　）

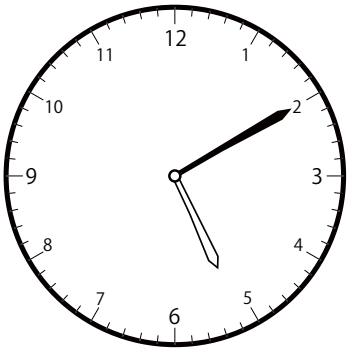

（　　）

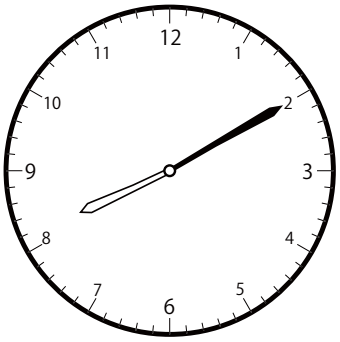

（○）

○○時５分 単位の時計を見つけよう【DI】

問題と同じ時間の時計を見つけて（　）に○をつけましょう。

答え

① 8時 15分の時計を見つけよう

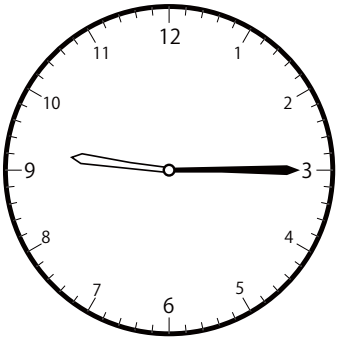

（　　）

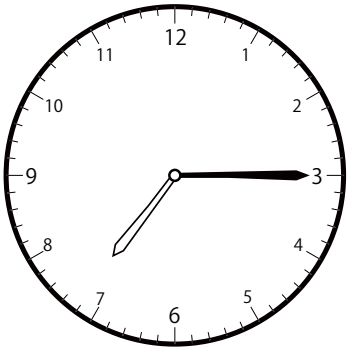

（　　）

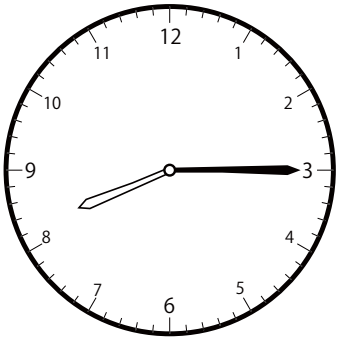

（○）

② 8時 20分の時計を見つけよう

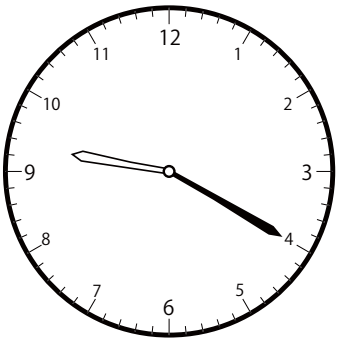

（　　）

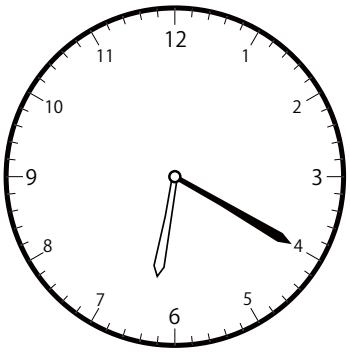

（　　）

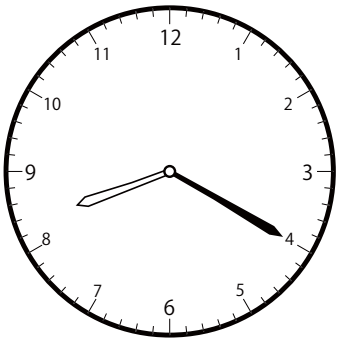

（○）

③ 8時 25分の時計を見つけよう

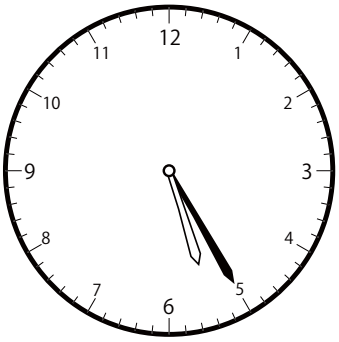

（　　）

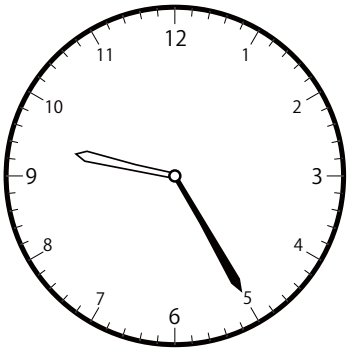

（　　）

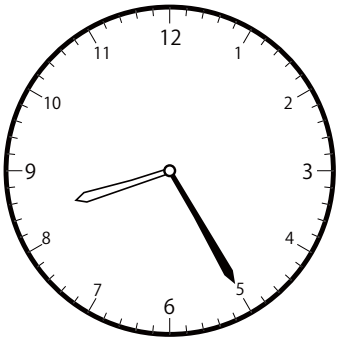

（○）

○○時５分 単位の時計を見つけよう【D1】

問題と同じ時間の時計を見つけて（　）に○をつけましょう。

答え

① 8時30分の時計を見つけよう

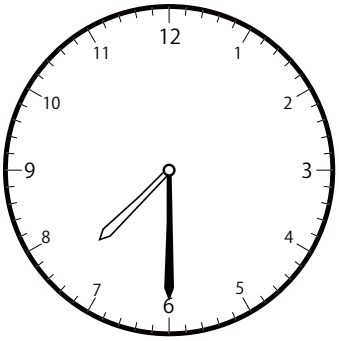

（　　）

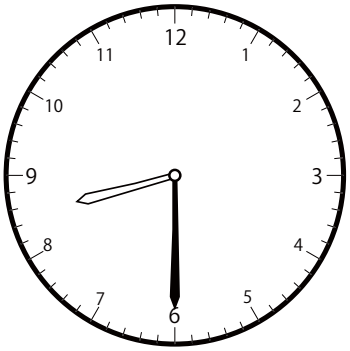

（○）

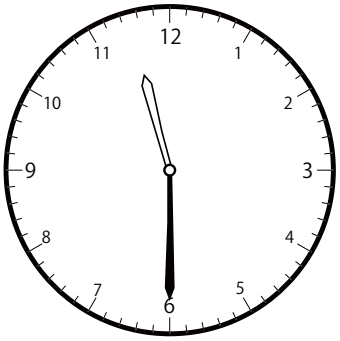

（　　）

② 8時35分の時計を見つけよう

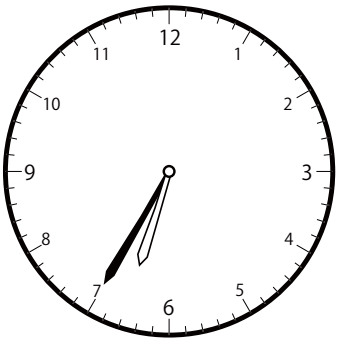

（　　）

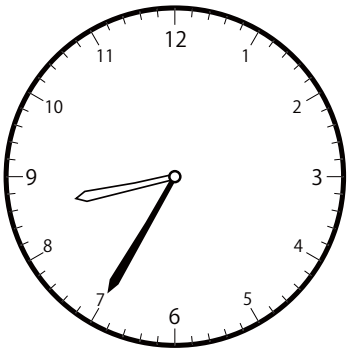

（○）

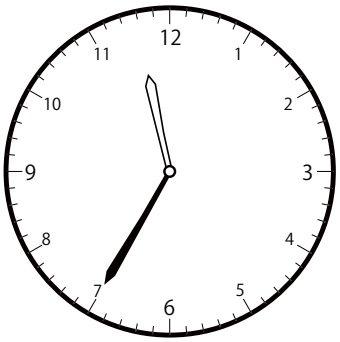

（　　）

③ 8時40分の時計を見つけよう

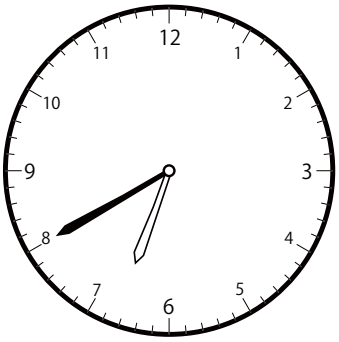

（　　）

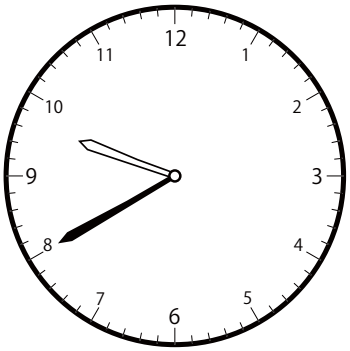

（　　）

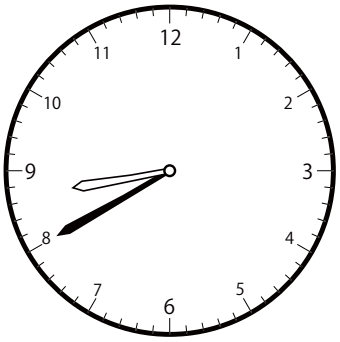

（○）

○○時５分 単位の時計を見つけよう【DI】

問題と同じ時間の時計を見つけて（　）に○をつけましょう。

答え

① 8時45分の時計を見つけよう

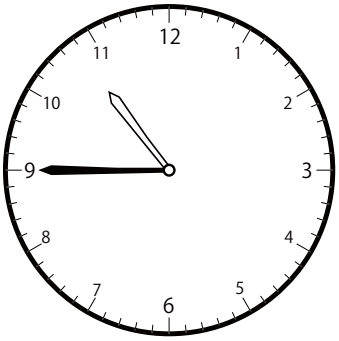

（　　）

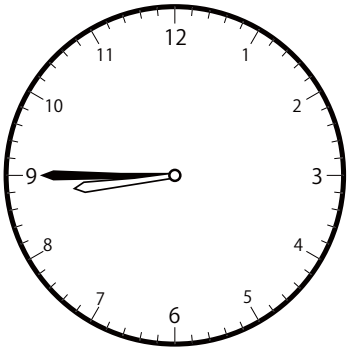

（○）

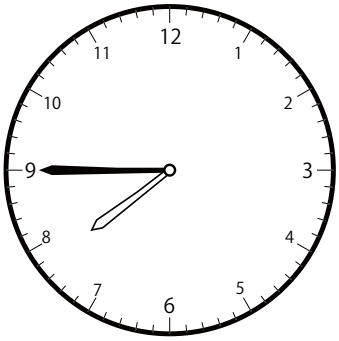

（　　）

② 8時50分の時計を見つけよう

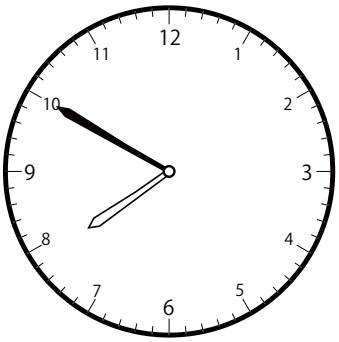

（　　）

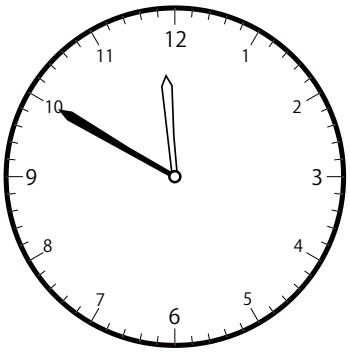

（　　）

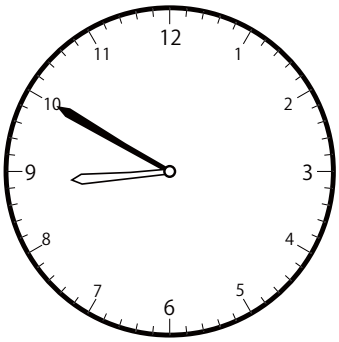

（○）

③ 8時55分の時計を見つけよう

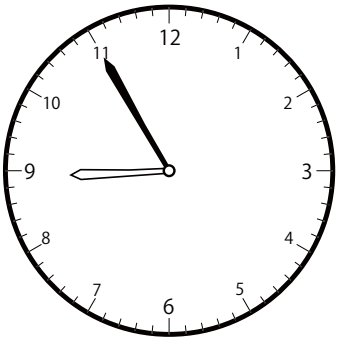

（○）

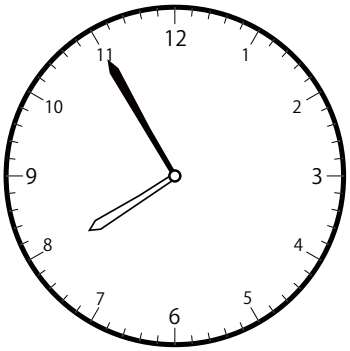

（　　）

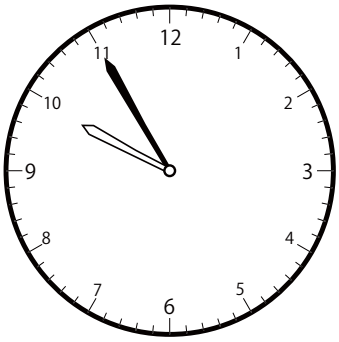

（　　）

○○時５分 単位の時計を見つけよう【DI】

問題と同じ時間の時計を見つけて（　）に○をつけましょう。

答え

① 9時 0分の時計を見つけよう

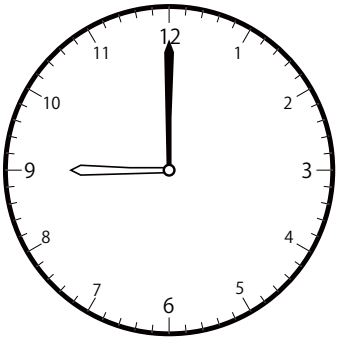

（○）

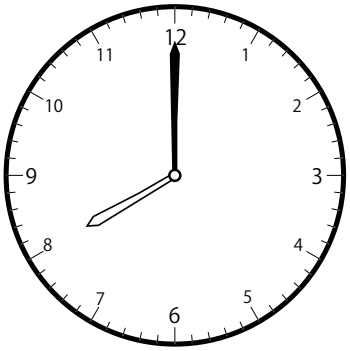

（　）

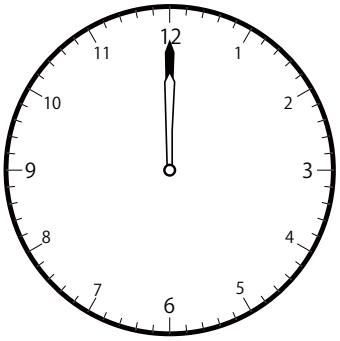

（　）

② 9時 5分の時計を見つけよう

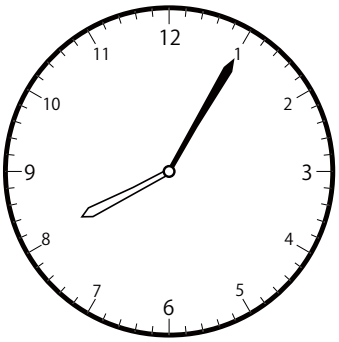

（　）

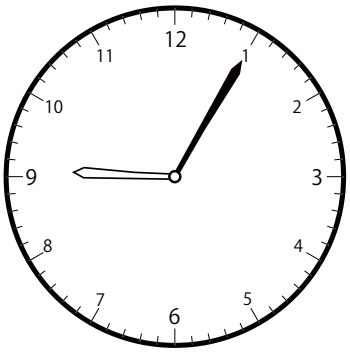

（○）

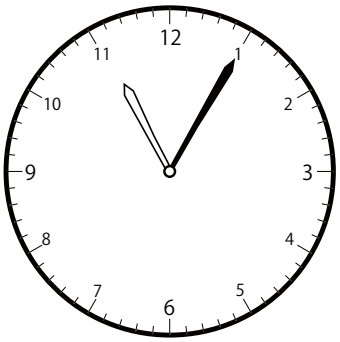

（　）

③ 9時 10分の時計を見つけよう

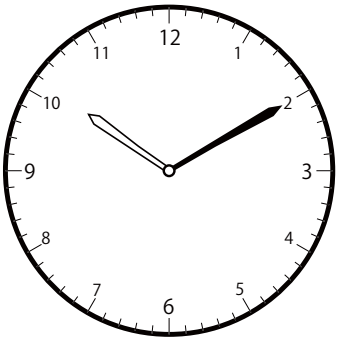

（　）

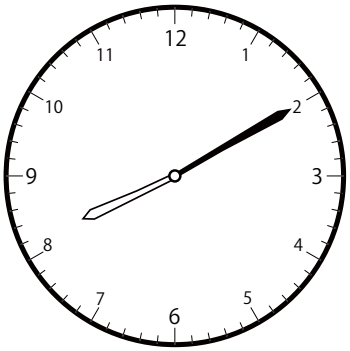

（　）

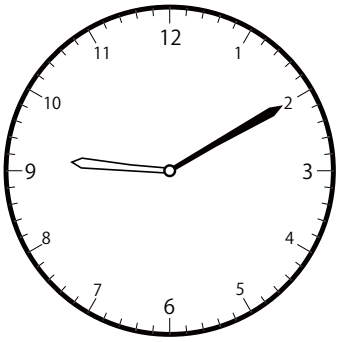

（○）

○○時５分 単位の時計を見つけよう【DI】

問題と同じ時間の時計を見つけて（　）に○をつけましょう。

答え

① 9時 15分の時計を見つけよう

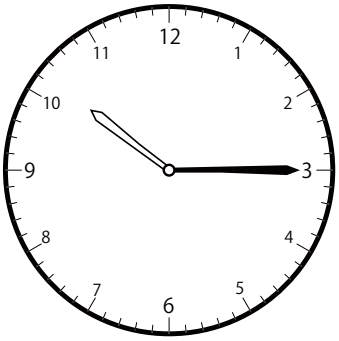

（　　）

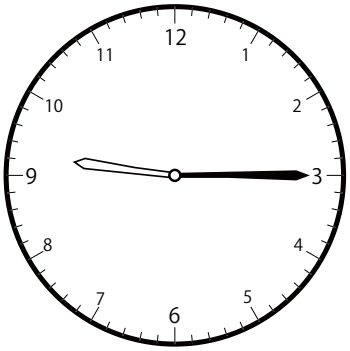

（○）

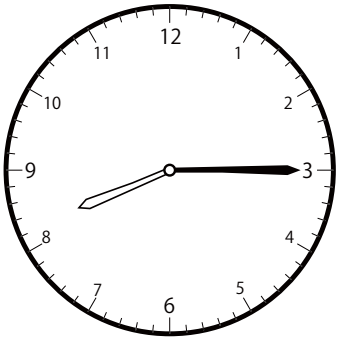

（　　）

② 9時 20分の時計を見つけよう

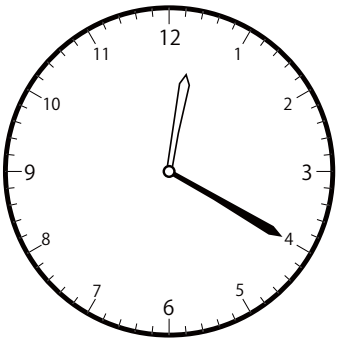

（　　）

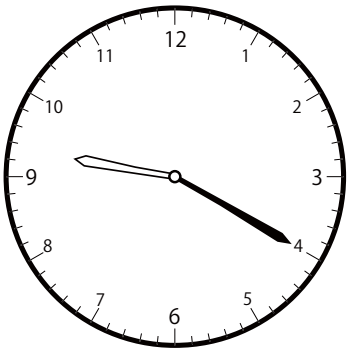

（○）

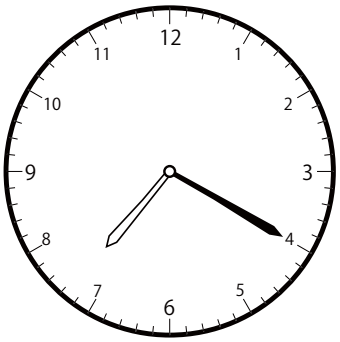

（　　）

③ 9時 25分の時計を見つけよう

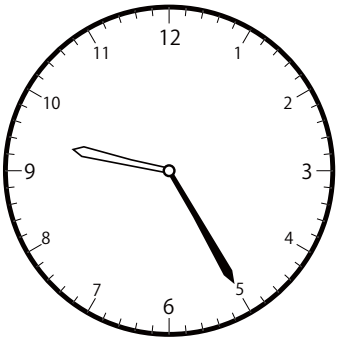

（○）

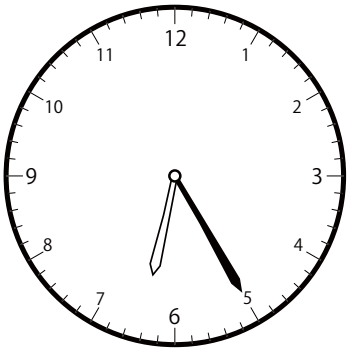

（　　）

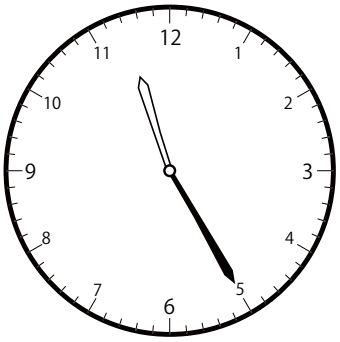

（　　）

○○時５分 単位の時計を見つけよう【DI】

問題と同じ時間の時計を見つけて（　）に○をつけましょう。

答え

① 9時30分の時計を見つけよう

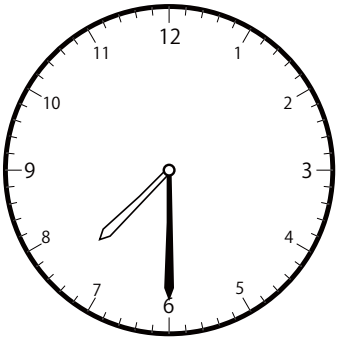

（　　）

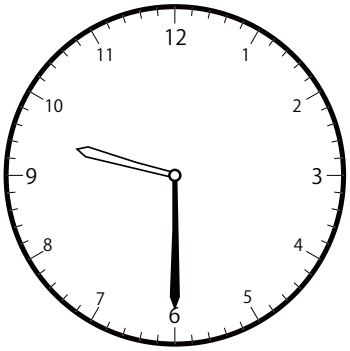

（○）

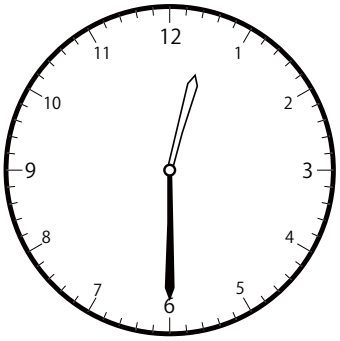

（　　）

② 9時35分の時計を見つけよう

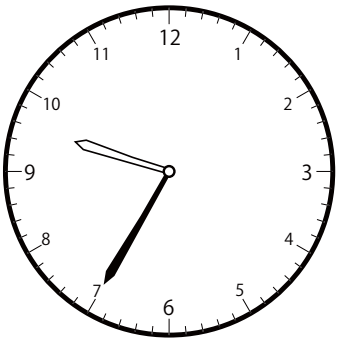

（○）

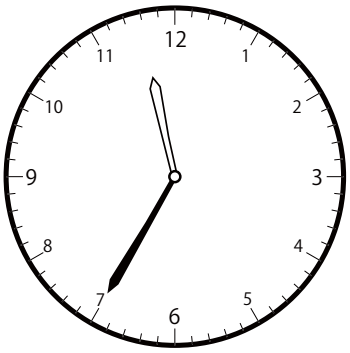

（　　）

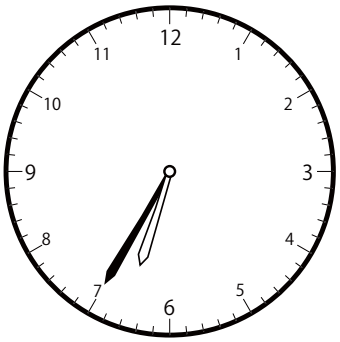

（　　）

③ 9時40分の時計を見つけよう

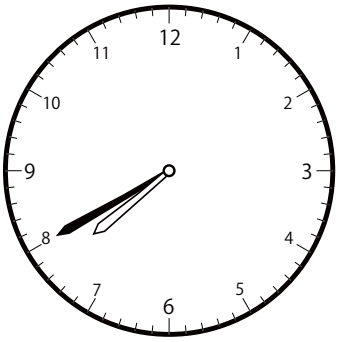

（　　）

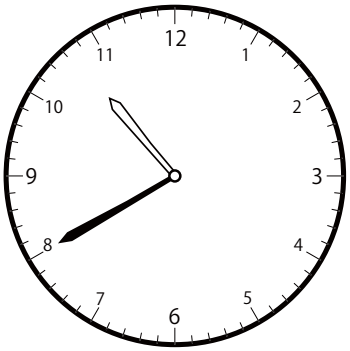

（　　）

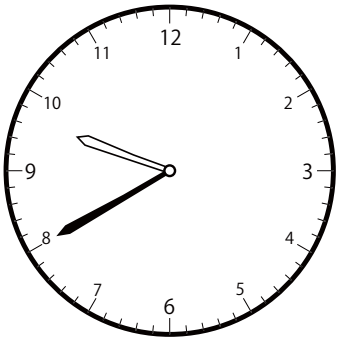

（○）

○○時５分 単位の時計を見つけよう【DI】

問題と同じ時間の時計を見つけて（　）に○をつけましょう。

答え

① 9時45分の時計を見つけよう

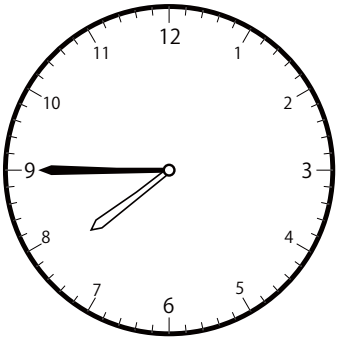

（　　）

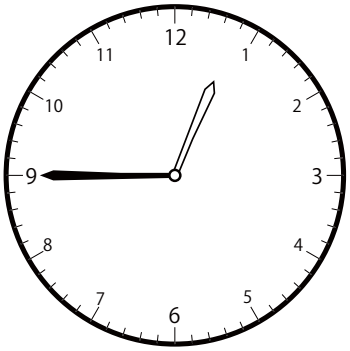

（　　）

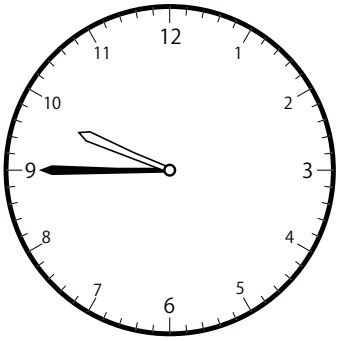

（○）

② 9時50分の時計を見つけよう

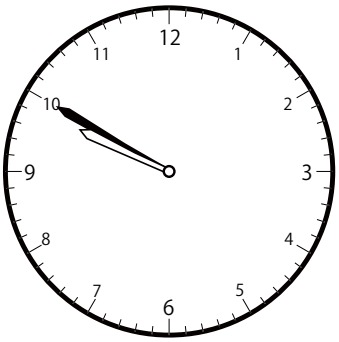

（○）

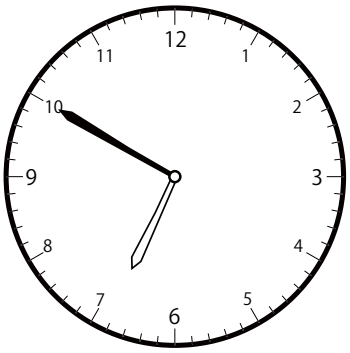

（　　）

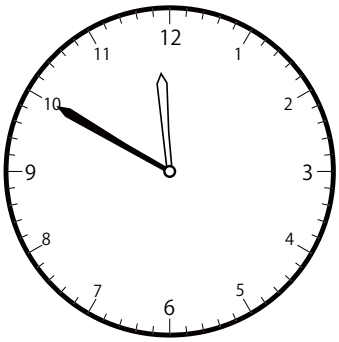

（　　）

③ 9時55分の時計を見つけよう

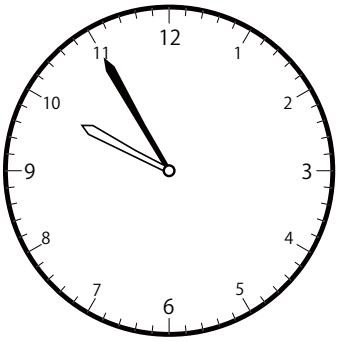

（○）

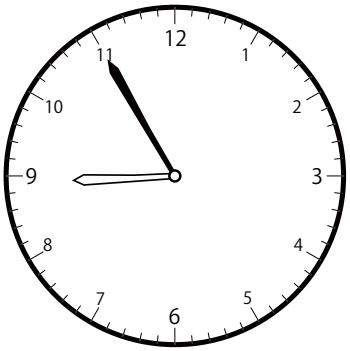

（　　）

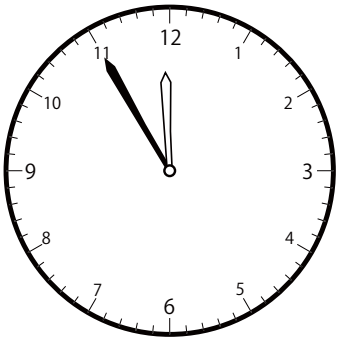

（　　）

○○時５分 単位の時計を見つけよう【DI】

問題と同じ時間の時計を見つけて（　）に○をつけましょう。

答え

① 10時 0 分の時計を見つけよう

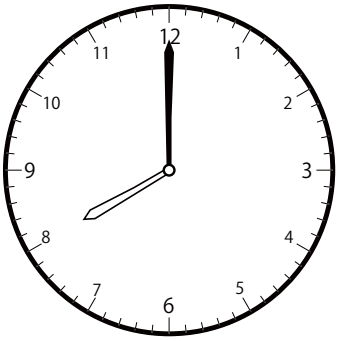

（　　）

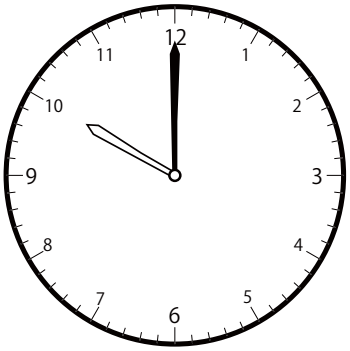

（○）

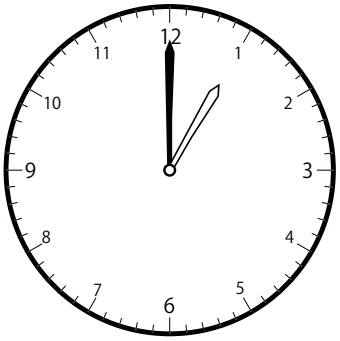

（　　）

② 10時 5 分の時計を見つけよう

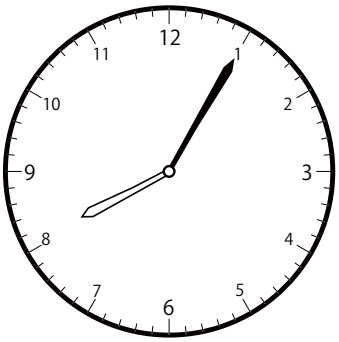

（　　）

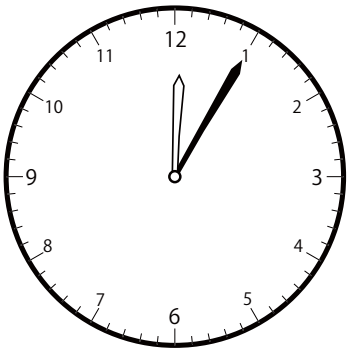

（　　）

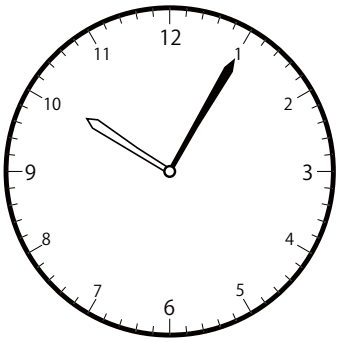

（○）

③ 10時 10 分の時計を見つけよう

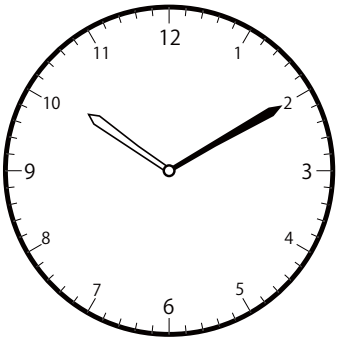

（○）

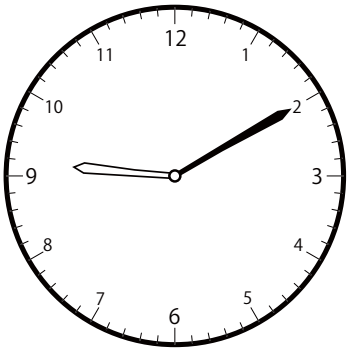

（　　）

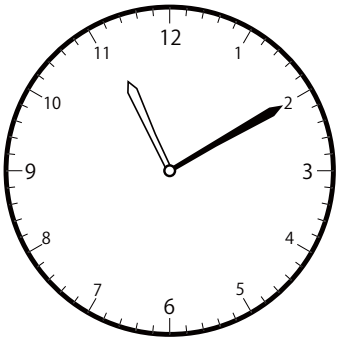

（　　）

○○時５分 単位の時計を見つけよう【DI】

問題と同じ時間の時計を見つけて（　）に○をつけましょう。

答え

① 10時 15分の時計を見つけよう

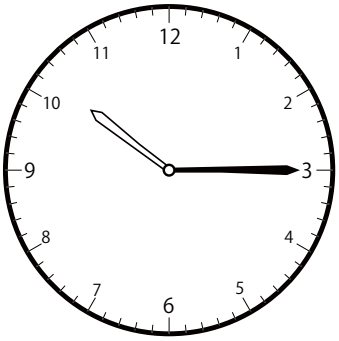

（○）

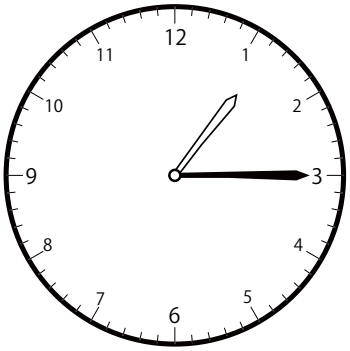

（　　）

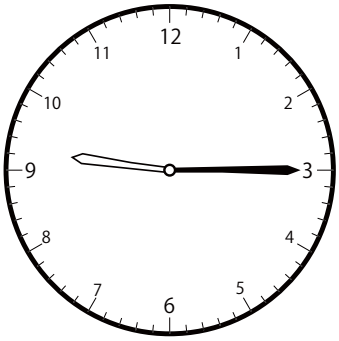

（　　）

② 10時 20分の時計を見つけよう

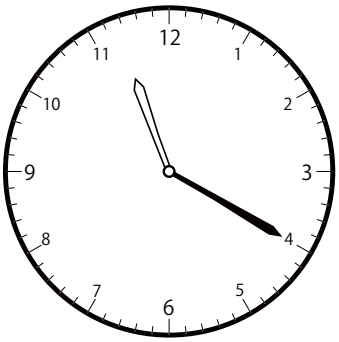

（　　）

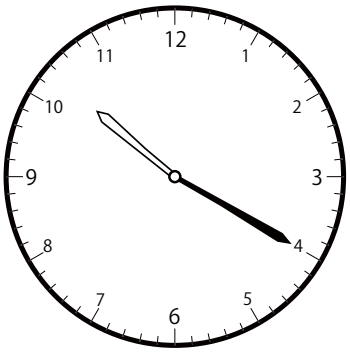

（○）

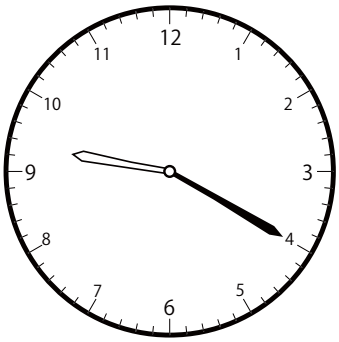

（　　）

③ 10時 25分の時計を見つけよう

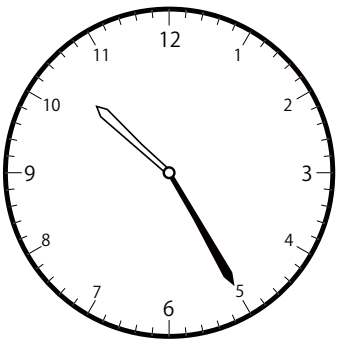

（○）

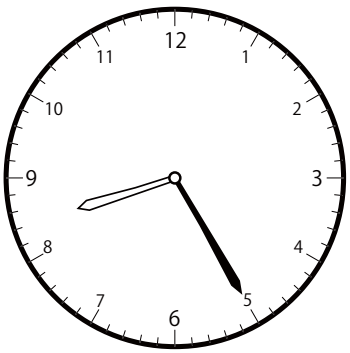

（　　）

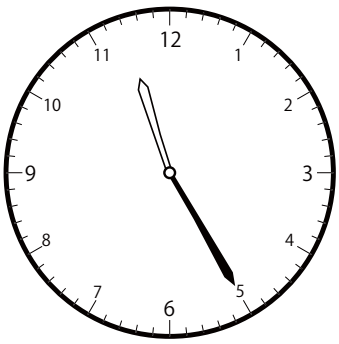

（　　）

○○時５分 単位の時計を見つけよう【D1】

問題と同じ時間の時計を見つけて（　）に○をつけましょう。

答え

① 10時 30分の時計を見つけよう

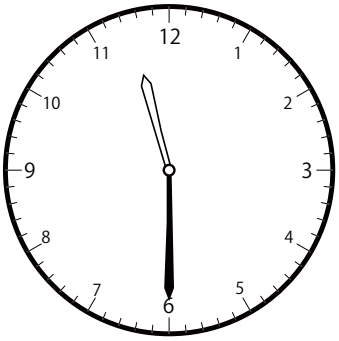

（　　）

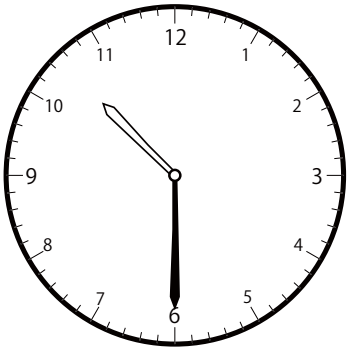

（○）

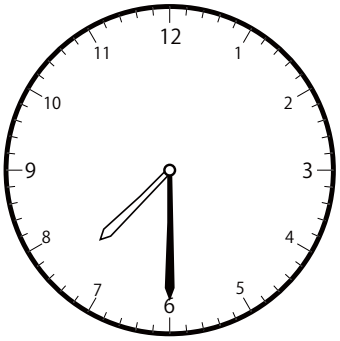

（　　）

② 10時 35分の時計を見つけよう

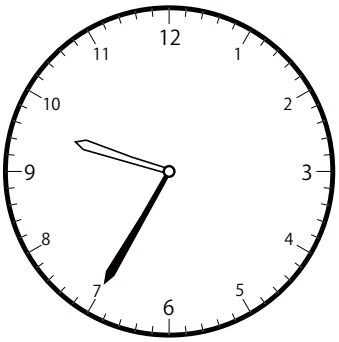

（　　）

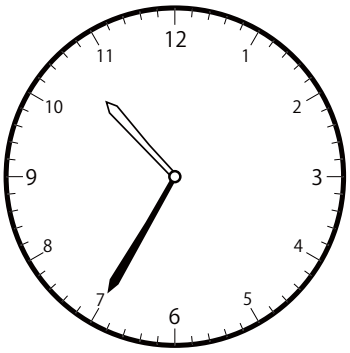

（○）

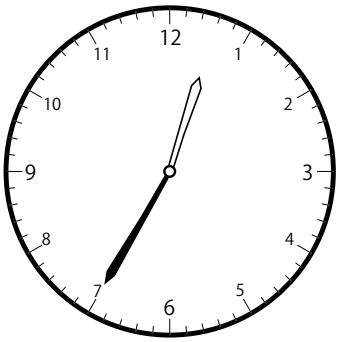

（　　）

③ 10時 40分の時計を見つけよう

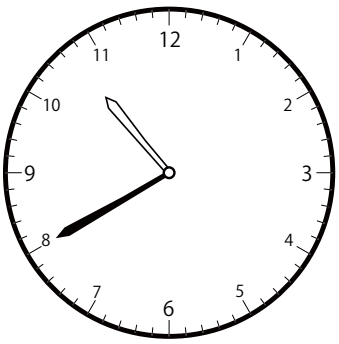

（○）

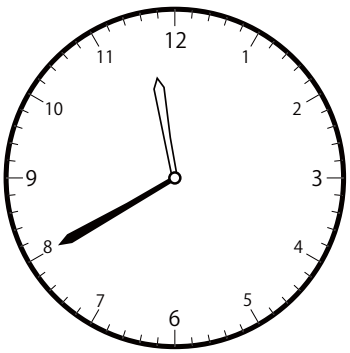

（　　）

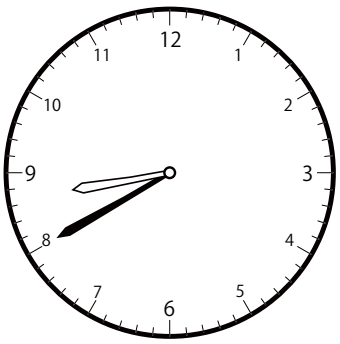

（　　）

○○時５分 単位の時計を見つけよう【DI】
問題と同じ時間の時計を見つけて（　）に○をつけましょう。

答え

① 10時 45分の時計を見つけよう

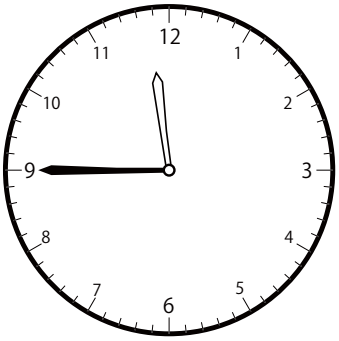

（　　）

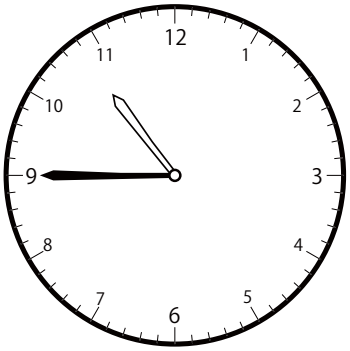

（○）

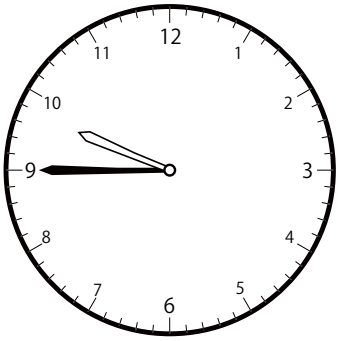

（　　）

② 10時 50分の時計を見つけよう

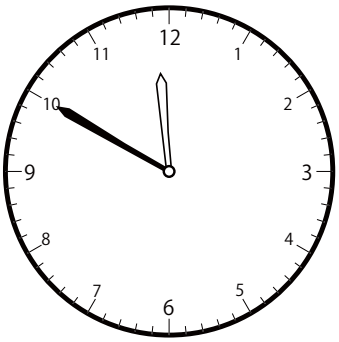

（　　）

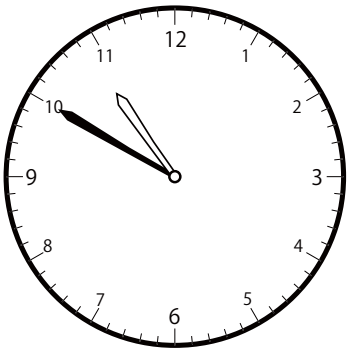

（○）

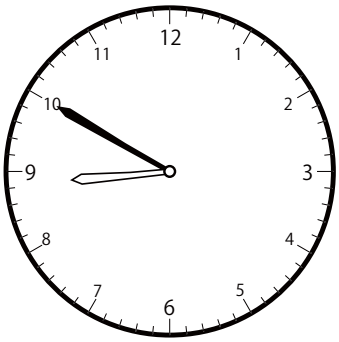

（　　）

③ 10時 55分の時計を見つけよう

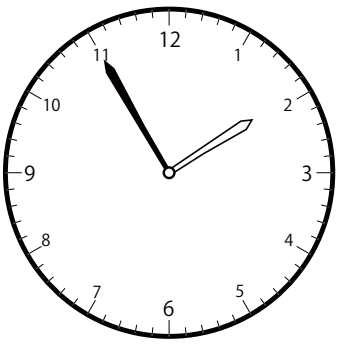

（　　）

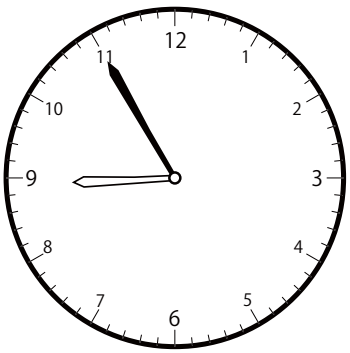

（　　）

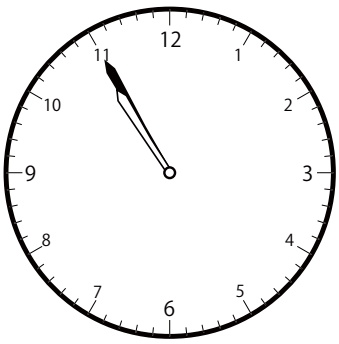

（○）

○○時５分 単位の時計を見つけよう【D1】

問題と同じ時間の時計を見つけて（　）に○をつけましょう。

答え

① 11時 0分の時計を見つけよう

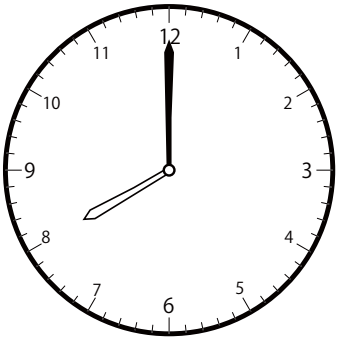

（　　）

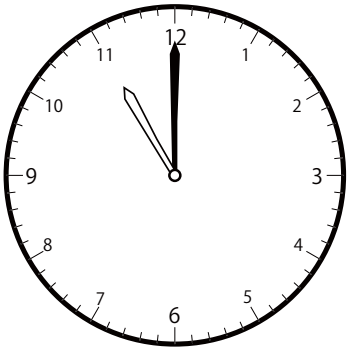

（○）

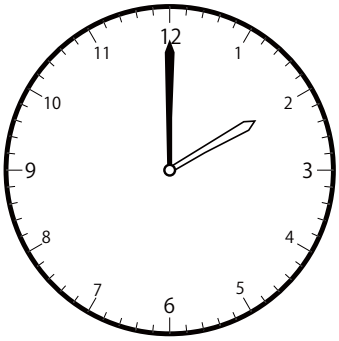

（　　）

② 11時 5分の時計を見つけよう

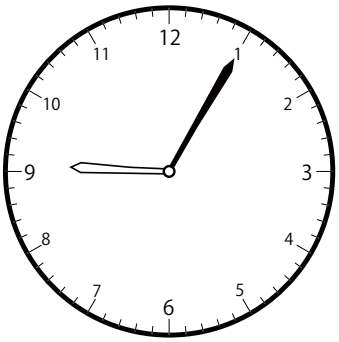

（　　）

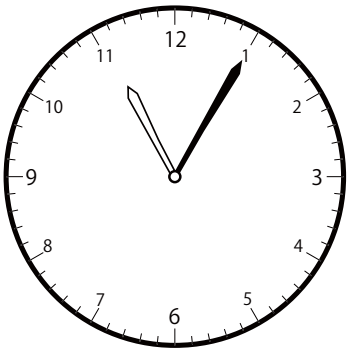

（○）

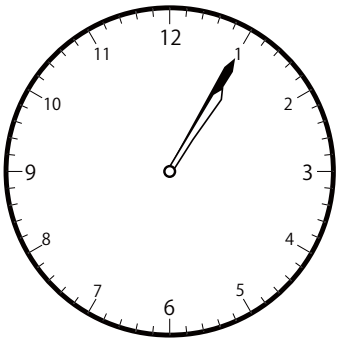

（　　）

③ 11時 10分の時計を見つけよう

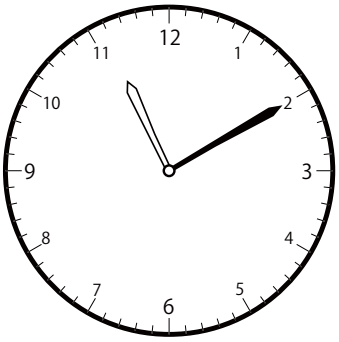

（○）

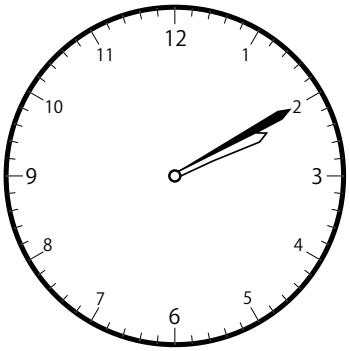

（　　）

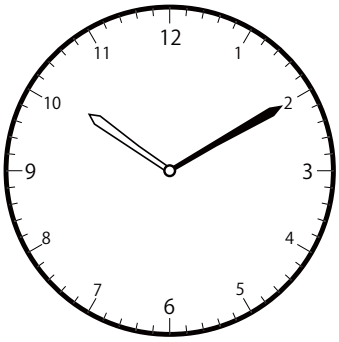

（　　）

○○時５分 単位の時計を見つけよう【DI】

問題と同じ時間の時計を見つけて（　）に○をつけましょう。

答え

① 11時 15分の時計を見つけよう

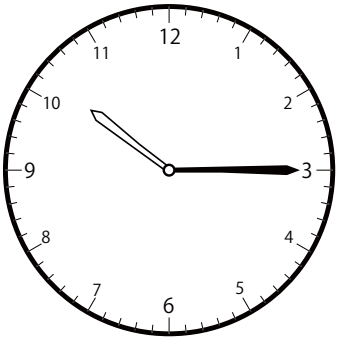

（　　）

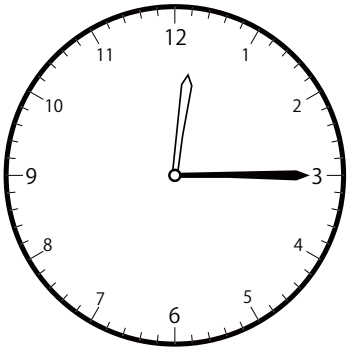

（　　）

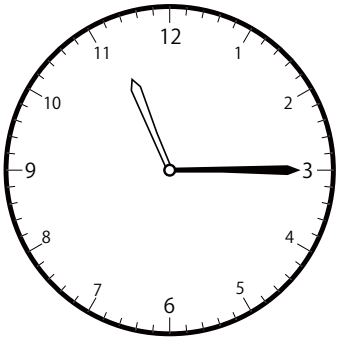

（○）

② 11時 20分の時計を見つけよう

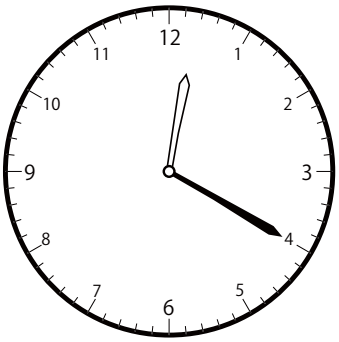

（　　）

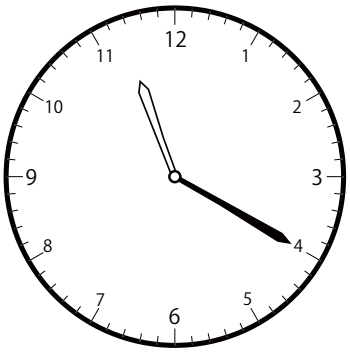

（○）

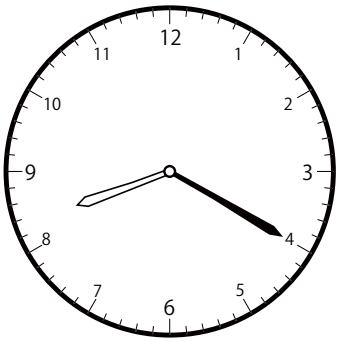

（　　）

③ 11時 25分の時計を見つけよう

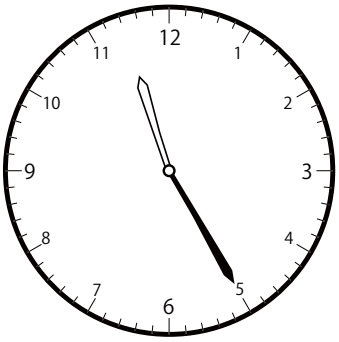

（○）

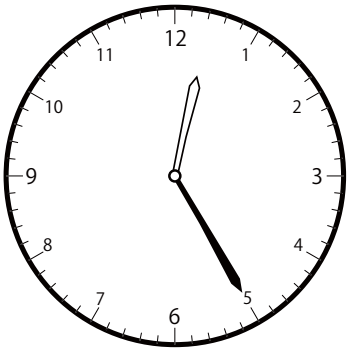

（　　）

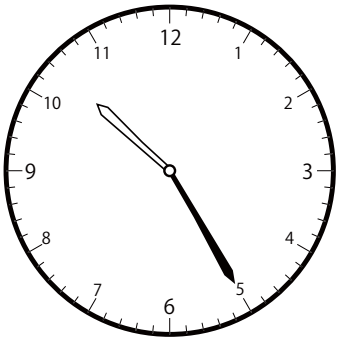

（　　）

○○時５分 単位の時計を見つけよう【DI】

問題と同じ時間の時計を見つけて（　）に○をつけましょう。

答え

① 11時 30分の時計を見つけよう

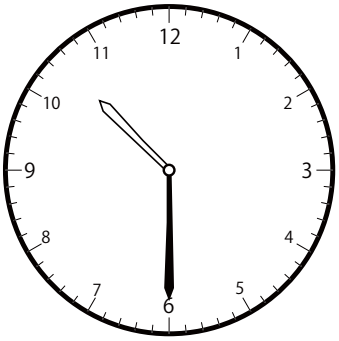

（　　）

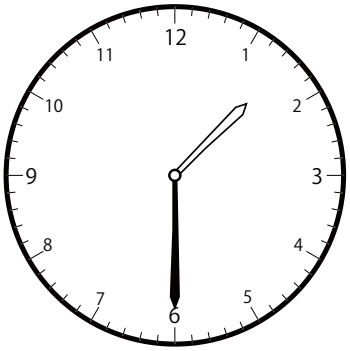

（　　）

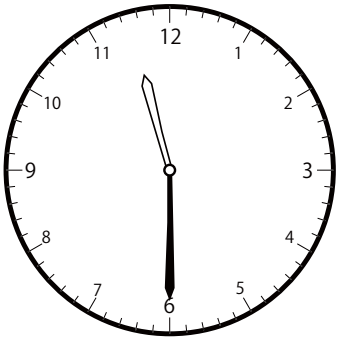

（○）

② 11時 35分の時計を見つけよう

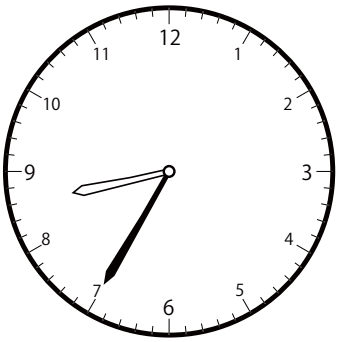

（　　）

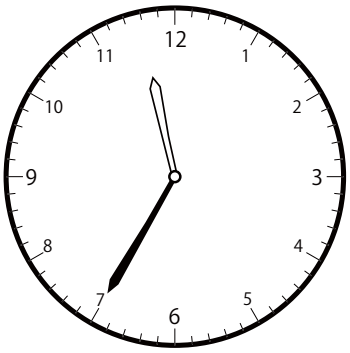

（○）

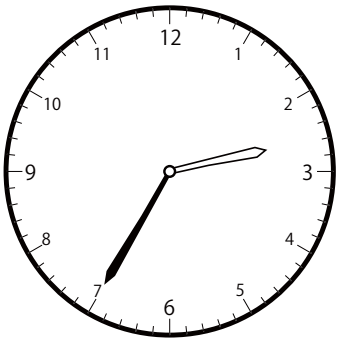

（　　）

③ 11時 40分の時計を見つけよう

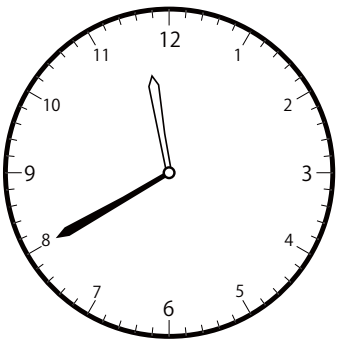

（○）

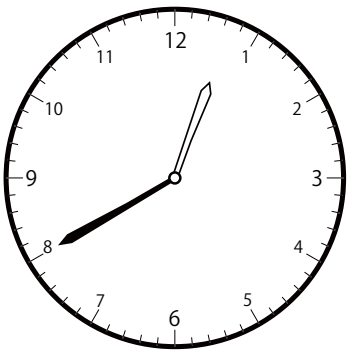

（　　）

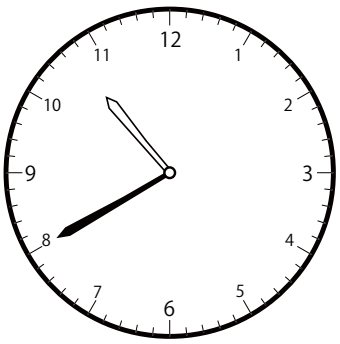

（　　）

○○時５分 単位の時計を見つけよう【DI】

問題と同じ時間の時計を見つけて（　）に○をつけましょう。

答え

① 11時 45分の時計を見つけよう

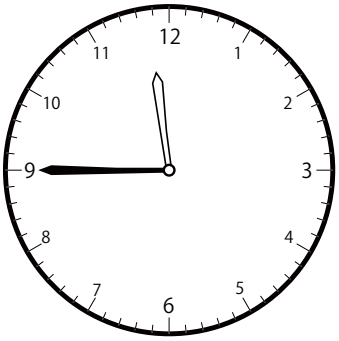

（○）

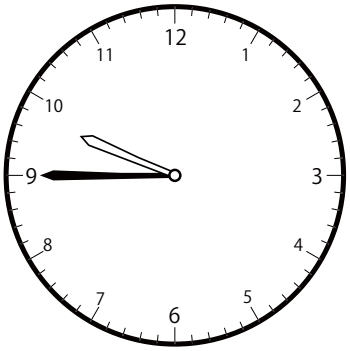

（　　）

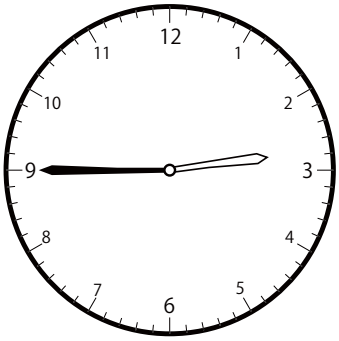

（　　）

② 11時 50分の時計を見つけよう

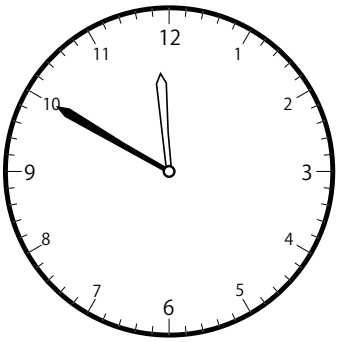

（○）

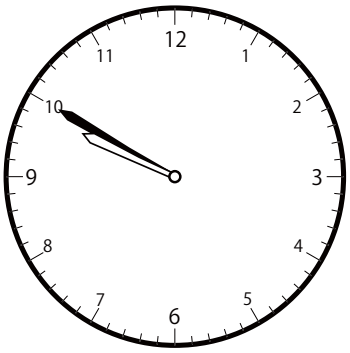

（　　）

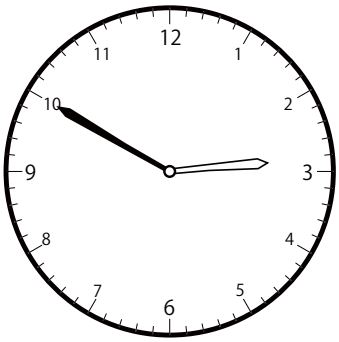

（　　）

③ 11時 55分の時計を見つけよう

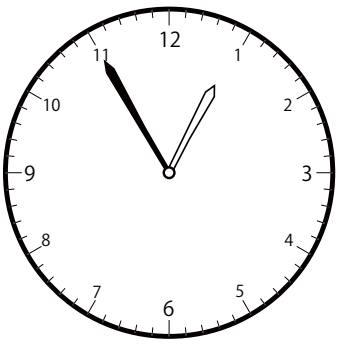

（　　）

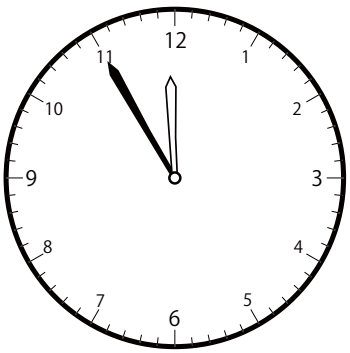

（○）

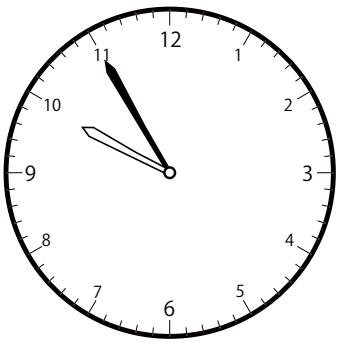

（　　）

○○時５分 単位の時計を見つけよう【DI】

問題と同じ時間の時計を見つけて（　）に○をつけましょう。

答え

① 12時 0 分の時計を見つけよう

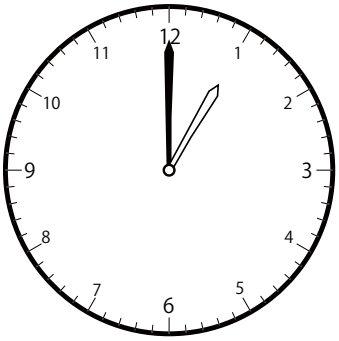

（　　）

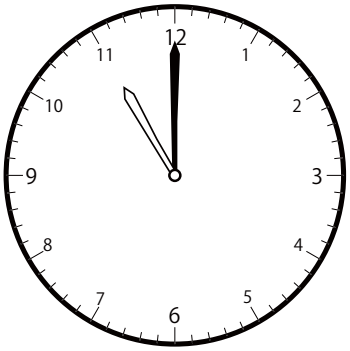

（　　）

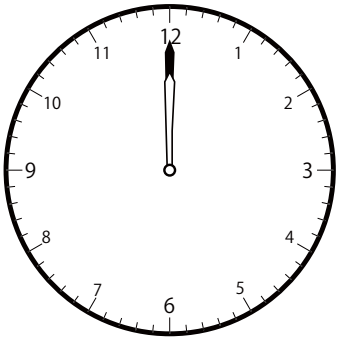

（○）

② 12時 5 分の時計を見つけよう

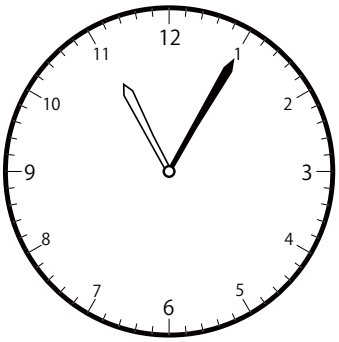

（　　）

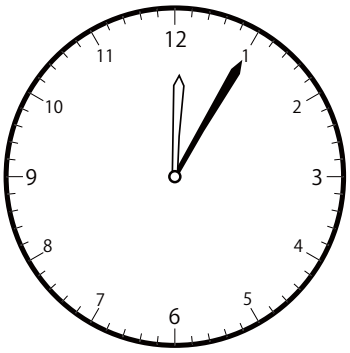

（○）

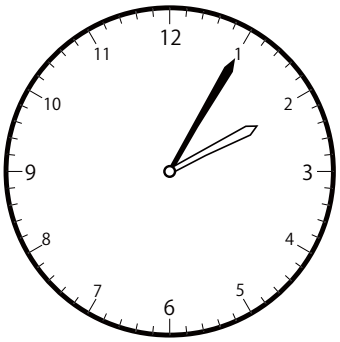

（　　）

③ 12時 10 分の時計を見つけよう

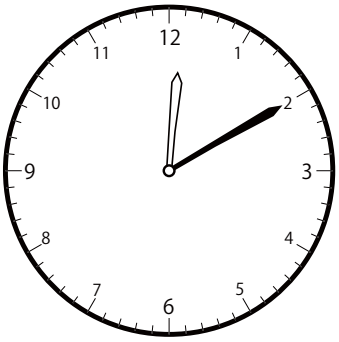

（○）

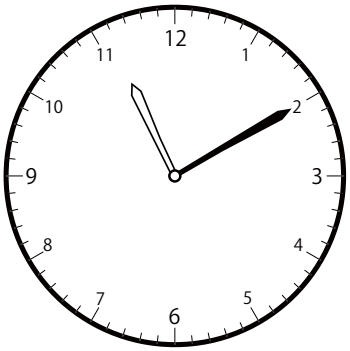

（　　）

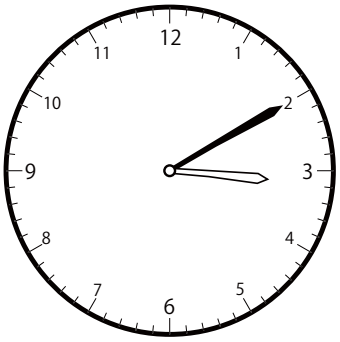

（　　）

○○時５分 単位の時計を見つけよう【D1】

問題と同じ時間の時計を見つけて（　）に○をつけましょう。

答え

① 12時 15分の時計を見つけよう

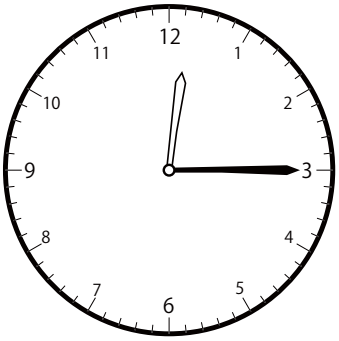

（○）

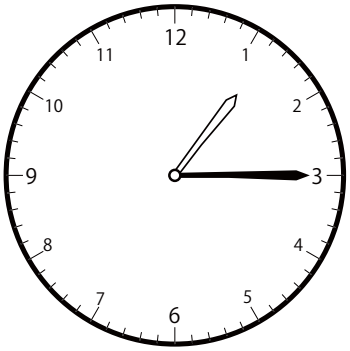

（　）

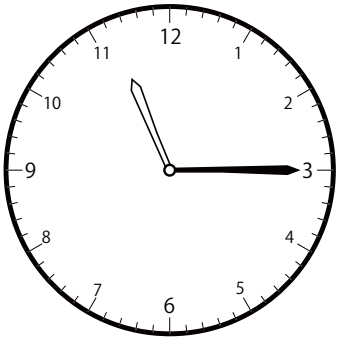

（　）

② 12時 20分の時計を見つけよう

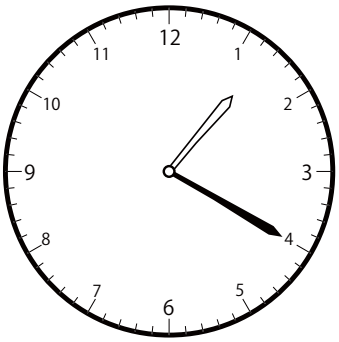

（　）

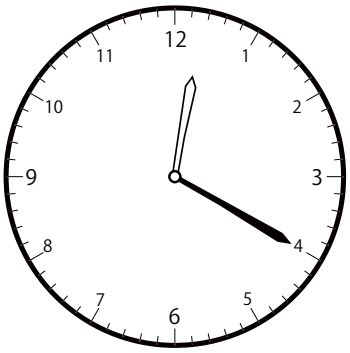

（○）

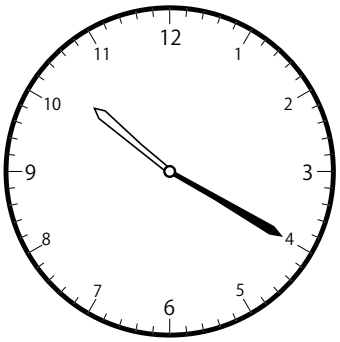

（　）

③ 12時 25分の時計を見つけよう

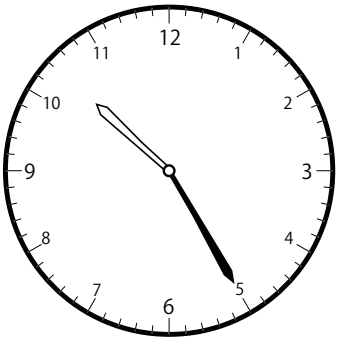

（　）

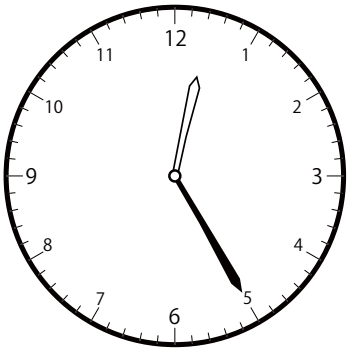

（○）

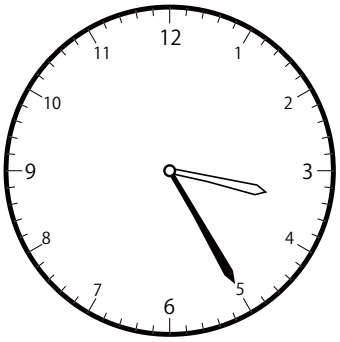

（　）

○○時５分 単位の時計を見つけよう【D1】

問題と同じ時間の時計を見つけて（　）に○をつけましょう。

答え

① 12時 30分の時計を見つけよう

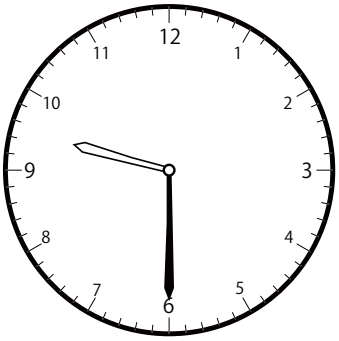

（　　）

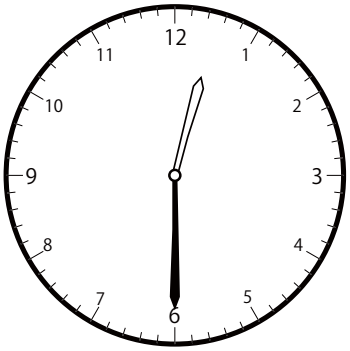

（○）

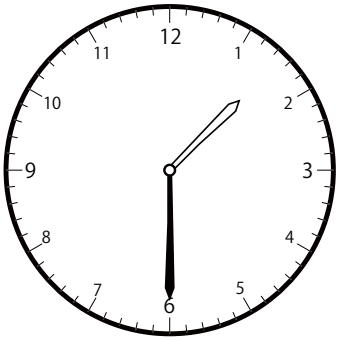

（　　）

② 12時 35分の時計を見つけよう

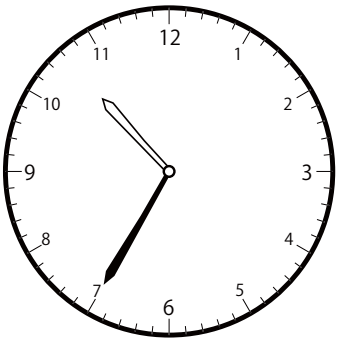

（　　）

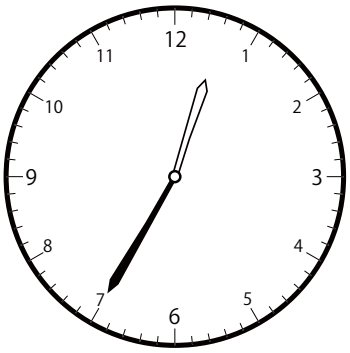

（○）

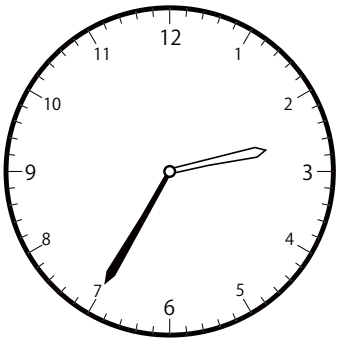

（　　）

③ 12時 40分の時計を見つけよう

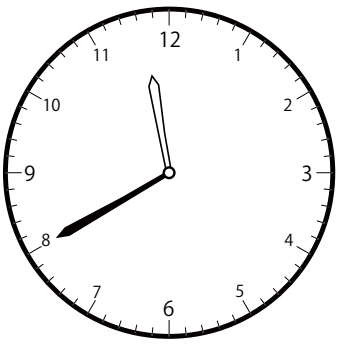

（　　）

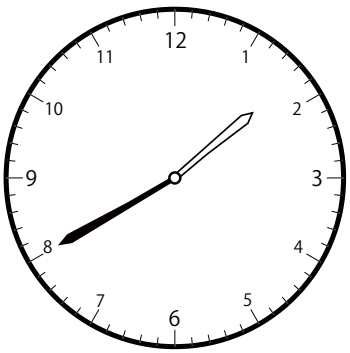

（　　）

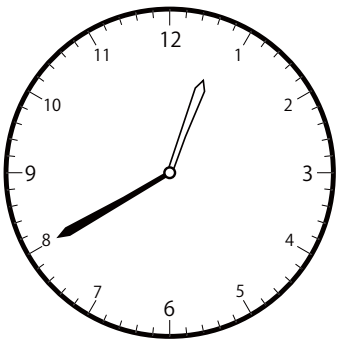

（○）

○○時５分 単位の時計を見つけよう【D1】

問題と同じ時間の時計を見つけて（　）に○をつけましょう。

答え

① 12時 45分の時計を見つけよう

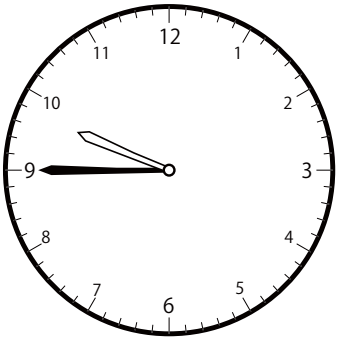

（　　）

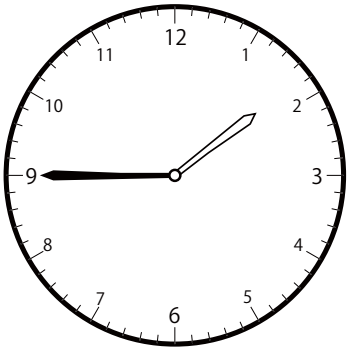

（　　）

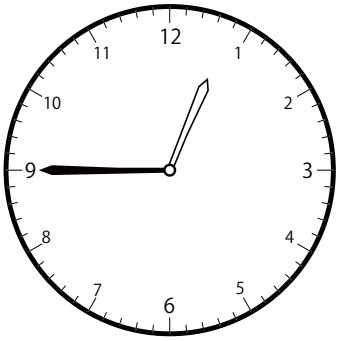

（○）

② 12時 50分の時計を見つけよう

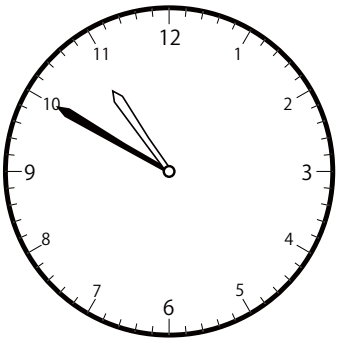

（　　）

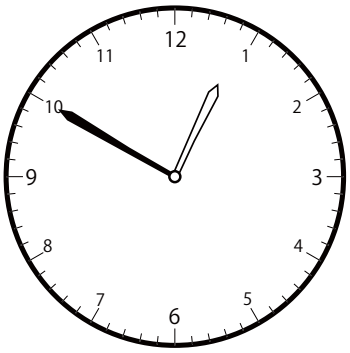

（○）

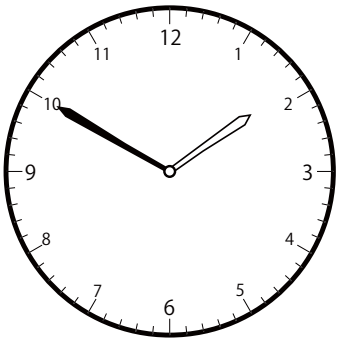

（　　）

③ 12時 55分の時計を見つけよう

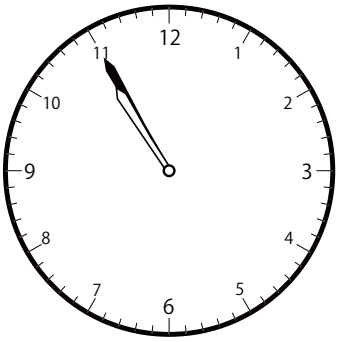

（　　）

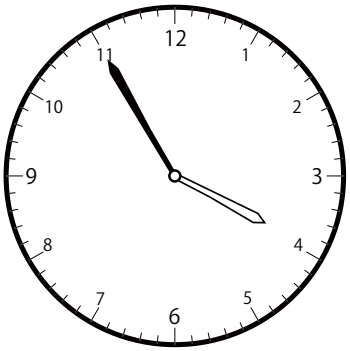

（　　）

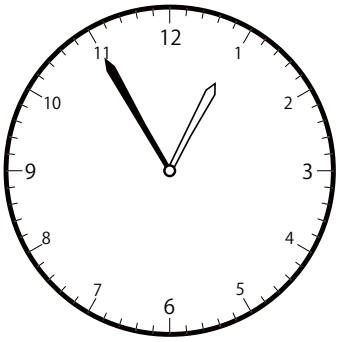

（○）