○○時 15分 単位の時計を見つけよう【C1】

問題と同じ時間の時計を見つけて（　）に○をつけましょう。

① 4時 45分の時計を見つけよう

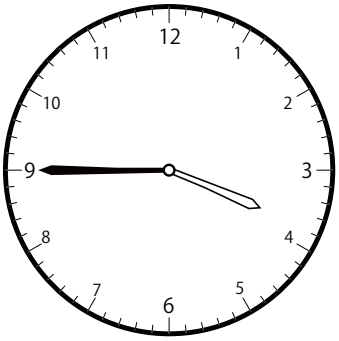

（　　）

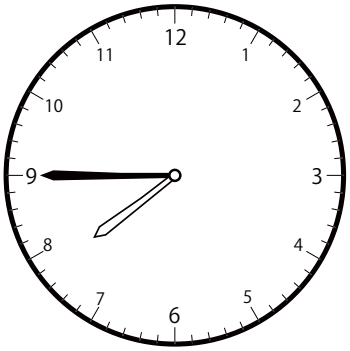

（　　）

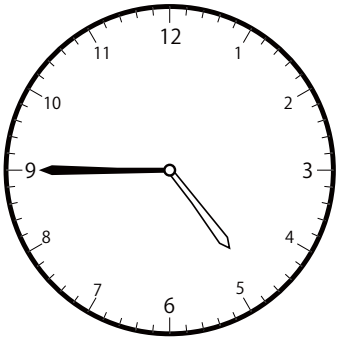

（　　）

② 5時 0分の時計を見つけよう

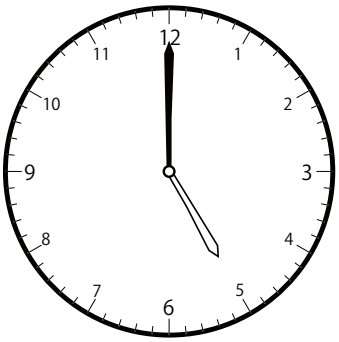

（　　）

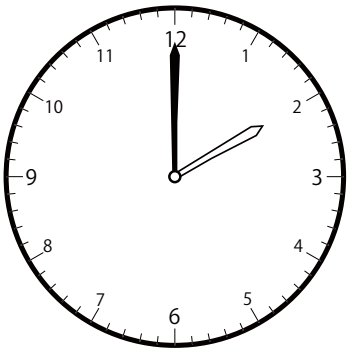

（　　）

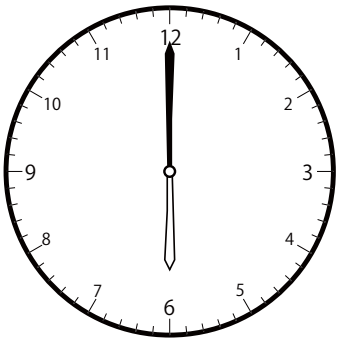

（　　）

③ 5時 15分の時計を見つけよう

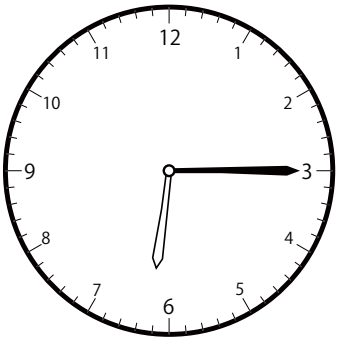

（　　）

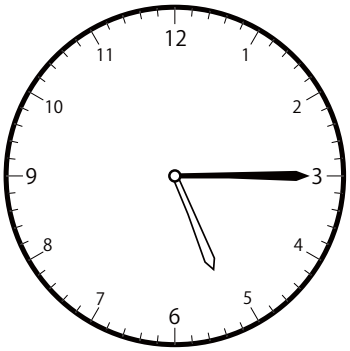

（　　）

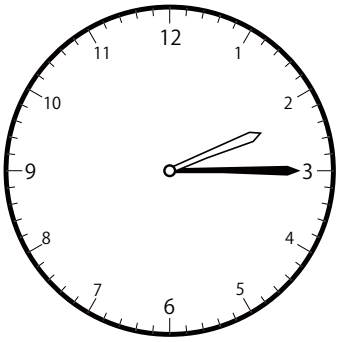

（　　）