○○時15分 単位の時計を見つけよう【C1】

問題と同じ時間の時計を見つけて（　）に○をつけましょう。

① 10時45分の時計を見つけよう

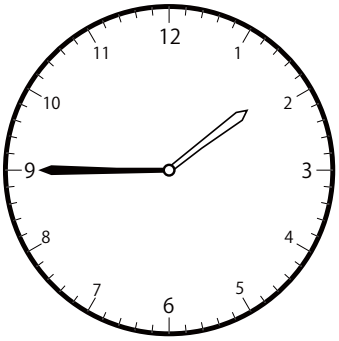

（　　）

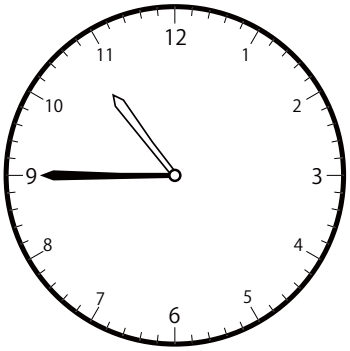

（　　）

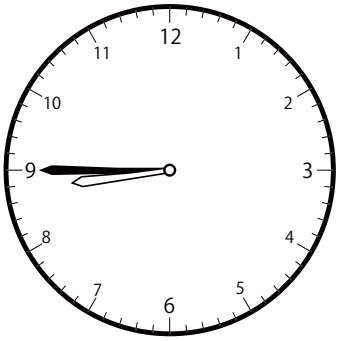

（　　）

② 1時30分の時計を見つけよう

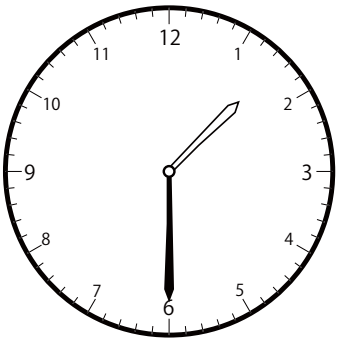

（　　）

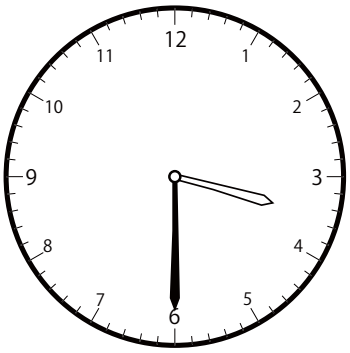

（　　）

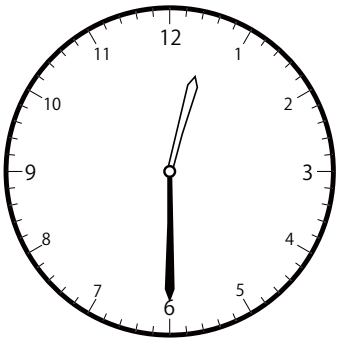

（　　）

③ 6時30分の時計を見つけよう

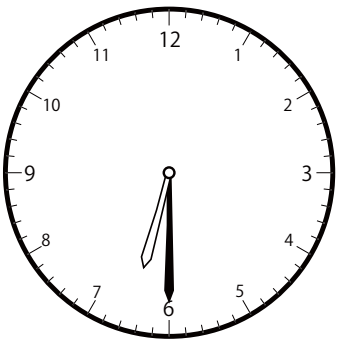

（　　）

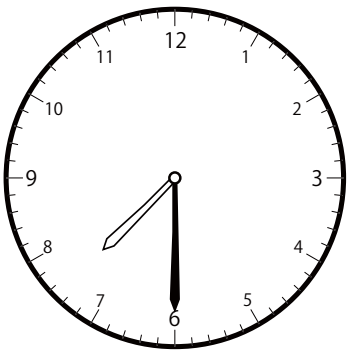

（　　）

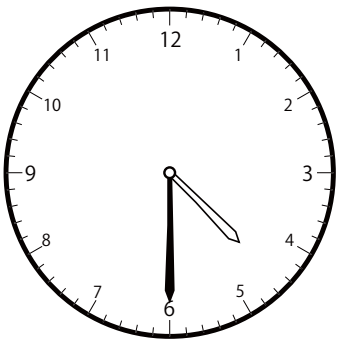

（　　）