○○時15分 単位の時計を見つけよう【C1】

問題と同じ時間の時計を見つけて（　）に○をつけましょう。

① 1時 0分の時計を見つけよう

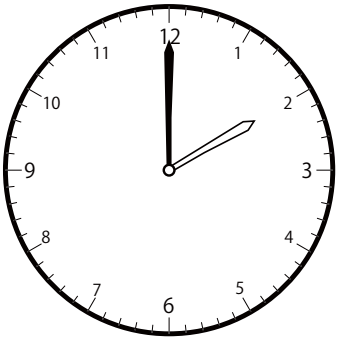

（　　）

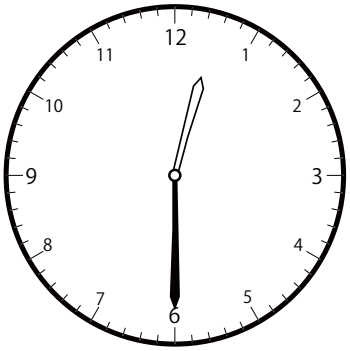

（　　）

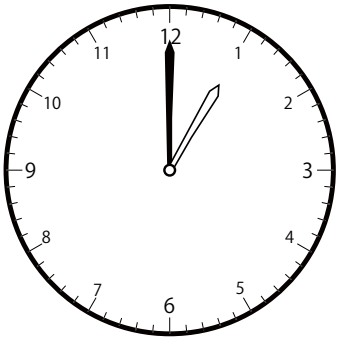

（　　）

② 1時 15分の時計を見つけよう

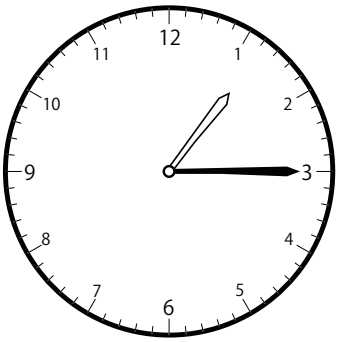

（　　）

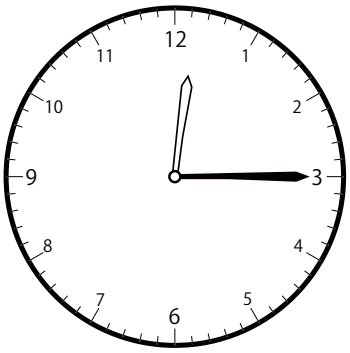

（　　）

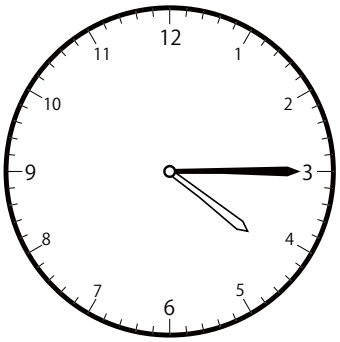

（　　）

③ 1時 30分の時計を見つけよう

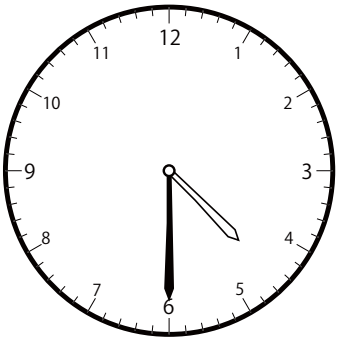

（　　）

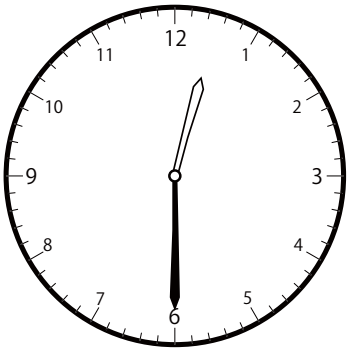

（　　）

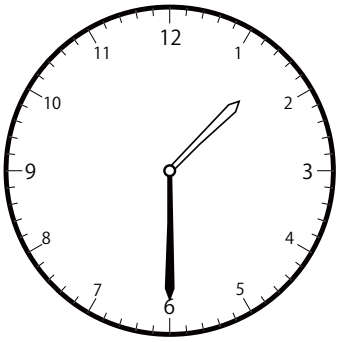

（　　）

○○時15分 単位の時計を見つけよう【C1】

問題と同じ時間の時計を見つけて（　）に○をつけましょう。

① 1時45分の時計を見つけよう

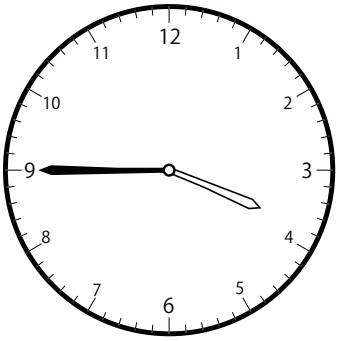

（　　）

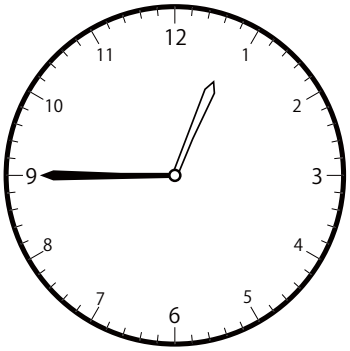

（　　）

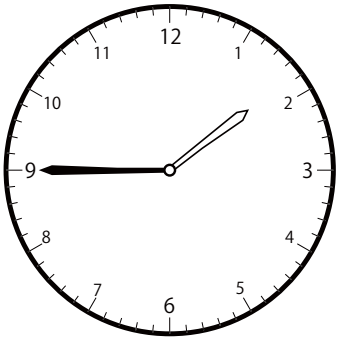

（　　）

② 2時0分の時計を見つけよう

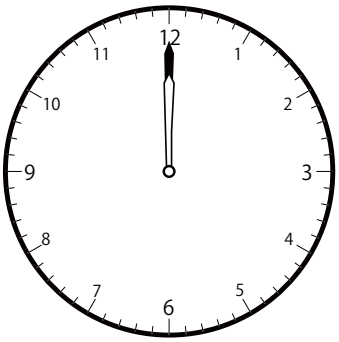

（　　）

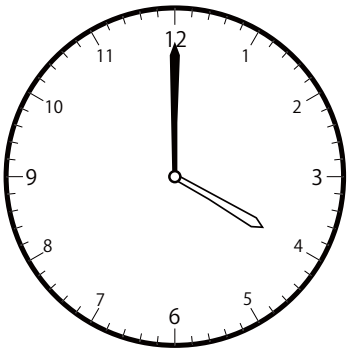

（　　）

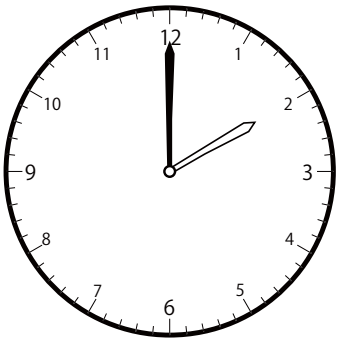

（　　）

③ 2時15分の時計を見つけよう

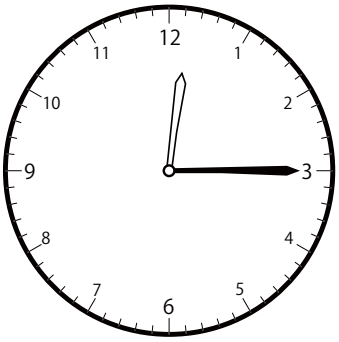

（　　）

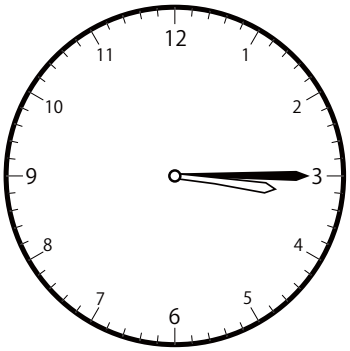

（　　）

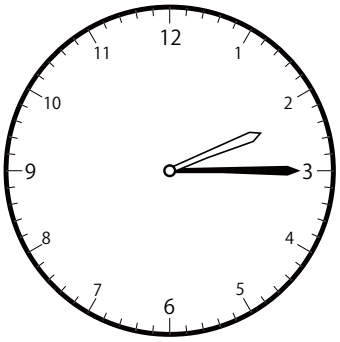

（　　）

○○時15分 単位の時計を見つけよう【C1】

問題と同じ時間の時計を見つけて（　）に○をつけましょう。

① 2時30分の時計を見つけよう

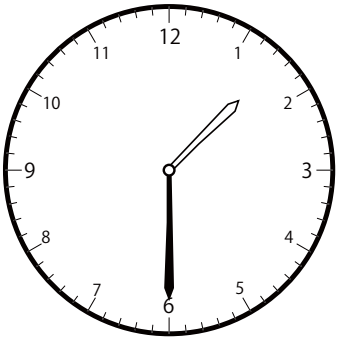

（　　）

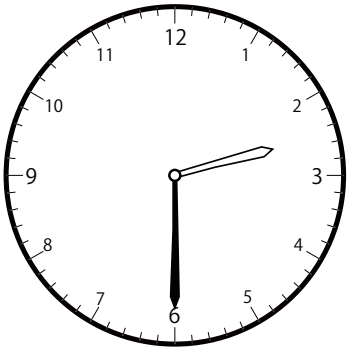

（　　）

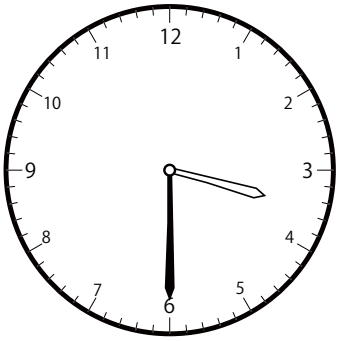

（　　）

② 2時45分の時計を見つけよう

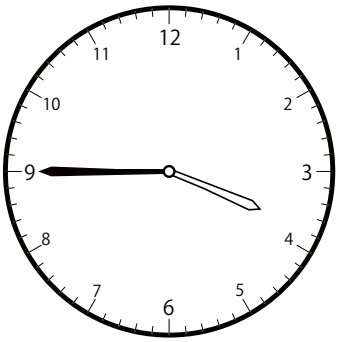

（　　）

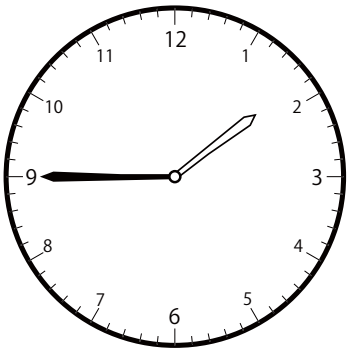

（　　）

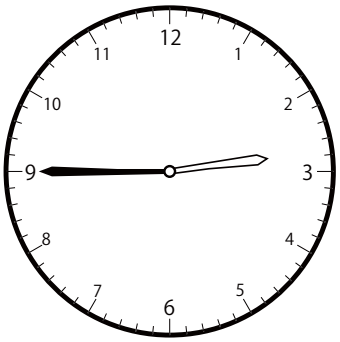

（　　）

③ 3時0分の時計を見つけよう

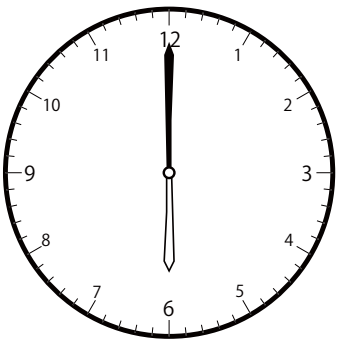

（　　）

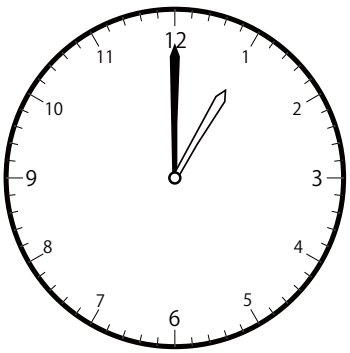

（　　）

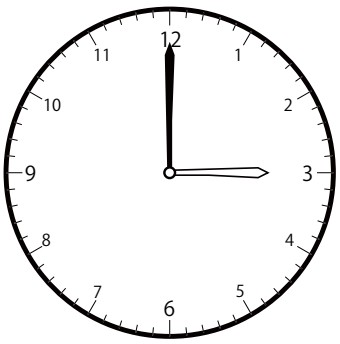

（　　）

○○時 15分 単位の時計を見つけよう【C1】

問題と同じ時間の時計を見つけて（　）に○をつけましょう。

① 3時 15分の時計を見つけよう

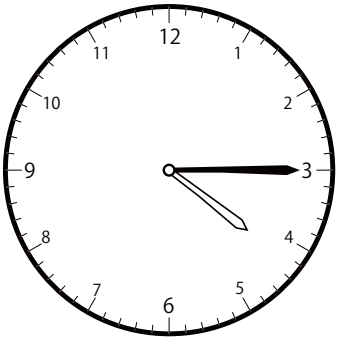

（　　）

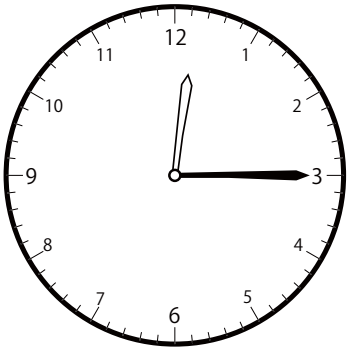

（　　）

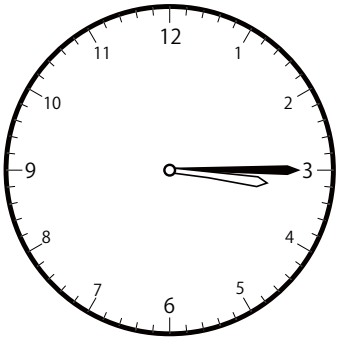

（　　）

② 3時 30分の時計を見つけよう

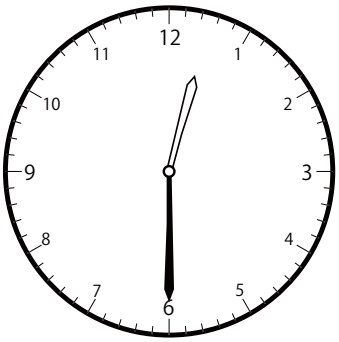

（　　）

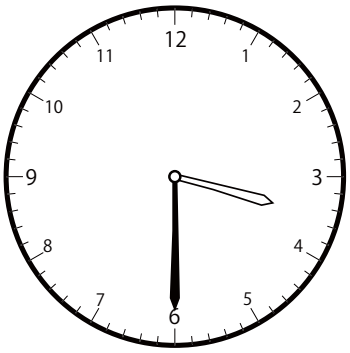

（　　）

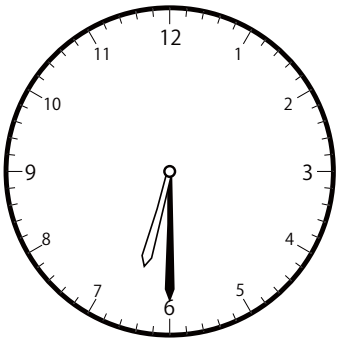

（　　）

③ 3時 45分の時計を見つけよう

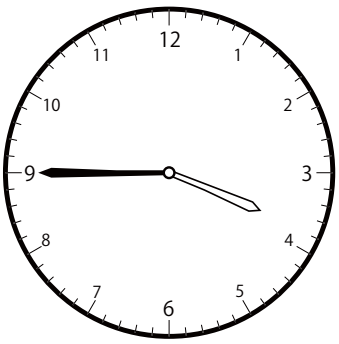

（　　）

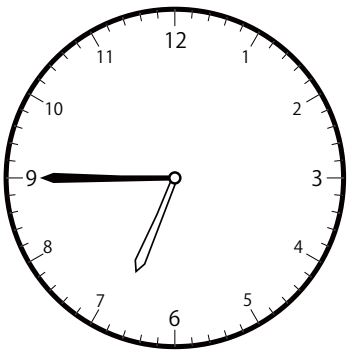

（　　）

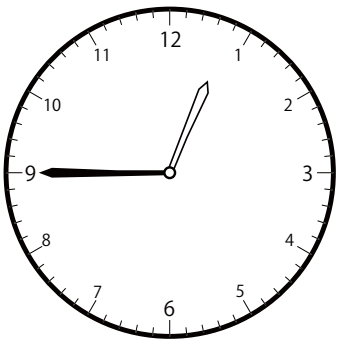

（　　）

○○時15分 単位の時計を見つけよう【C1】

問題と同じ時間の時計を見つけて（　）に○をつけましょう。

① 4時 0分の時計を見つけよう

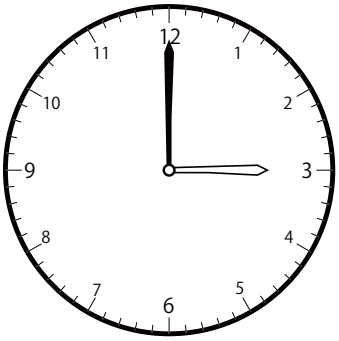

（　　）

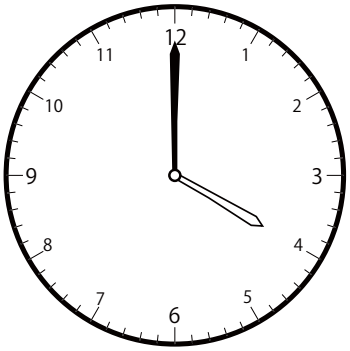

（　　）

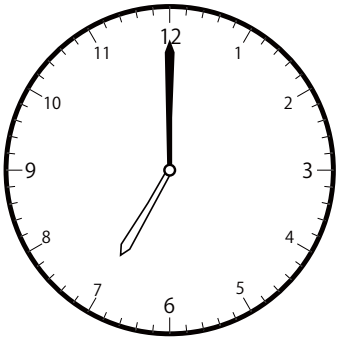

（　　）

② 4時 15分の時計を見つけよう

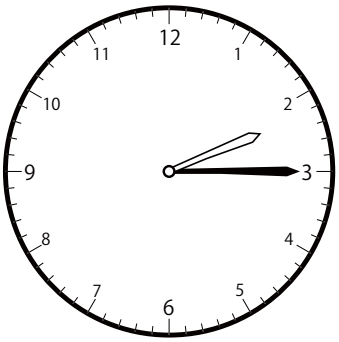

（　　）

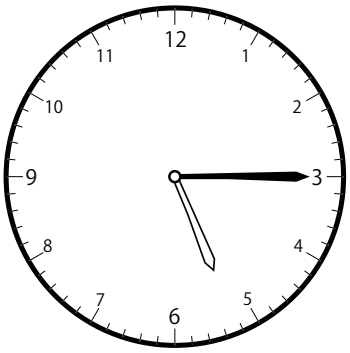

（　　）

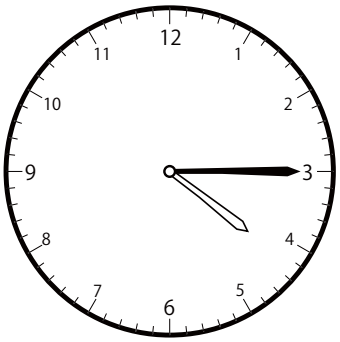

（　　）

③ 4時 30分の時計を見つけよう

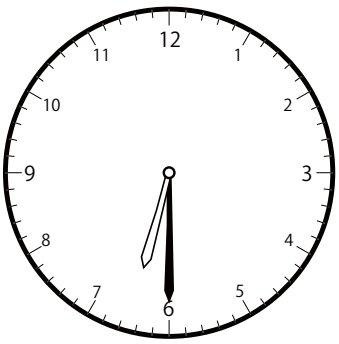

（　　）

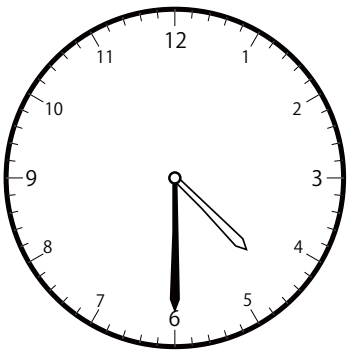

（　　）

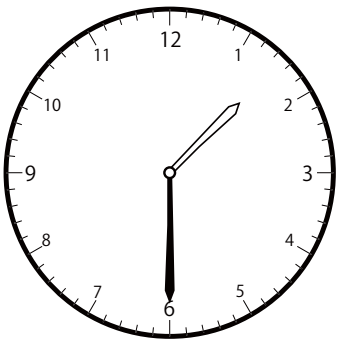

（　　）

○○時 15分 単位の時計を見つけよう【C1】

問題と同じ時間の時計を見つけて（　）に○をつけましょう。

① 4時 45分の時計を見つけよう

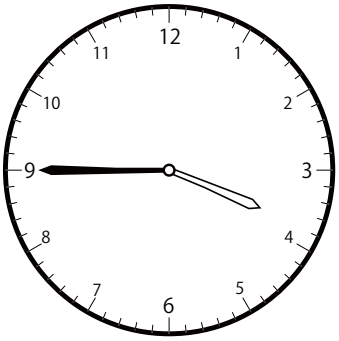

（　　）

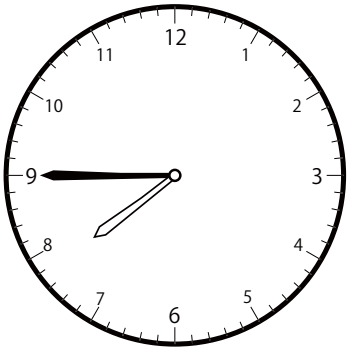

（　　）

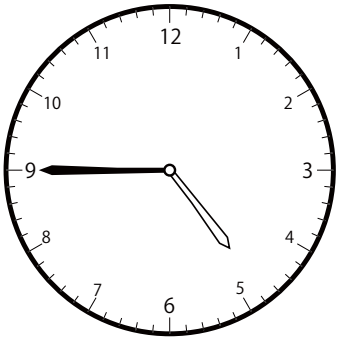

（　　）

② 5時 0分の時計を見つけよう

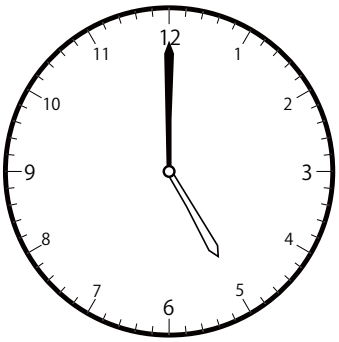

（　　）

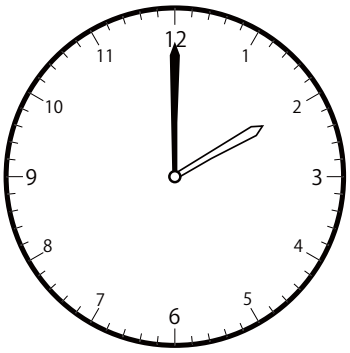

（　　）

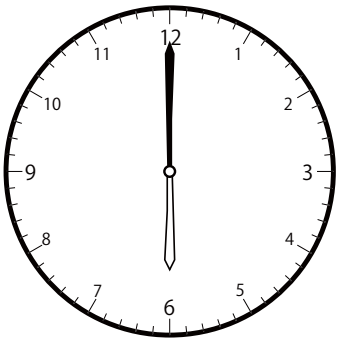

（　　）

③ 5時 15分の時計を見つけよう

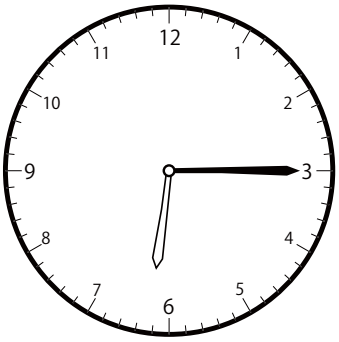

（　　）

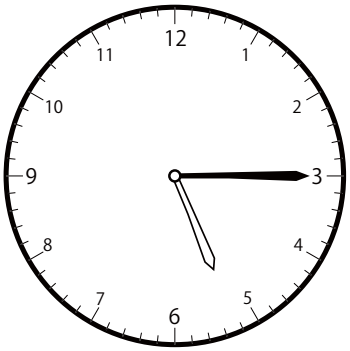

（　　）

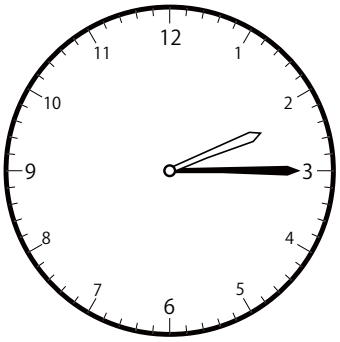

（　　）

○○時15分 単位の時計を見つけよう【C1】

問題と同じ時間の時計を見つけて（　）に○をつけましょう。

① 5時30分の時計を見つけよう

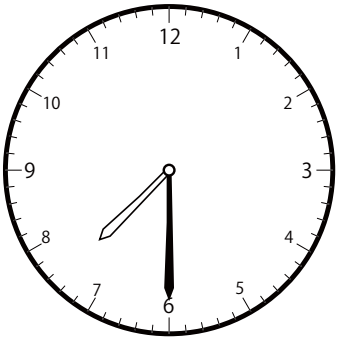

（　　）

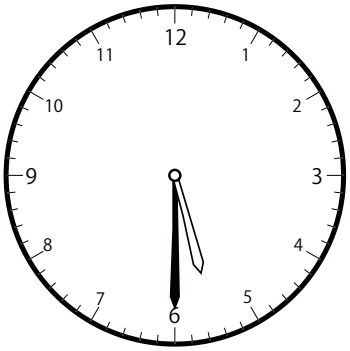

（　　）

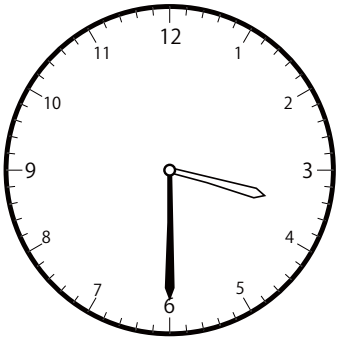

（　　）

② 5時45分の時計を見つけよう

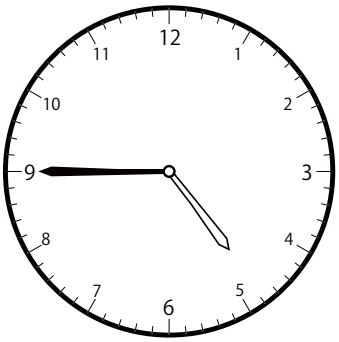

（　　）

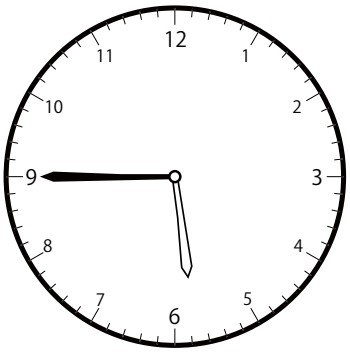

（　　）

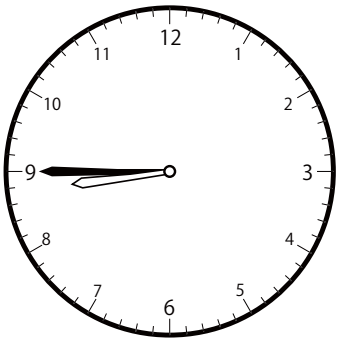

（　　）

③ 6時0分の時計を見つけよう

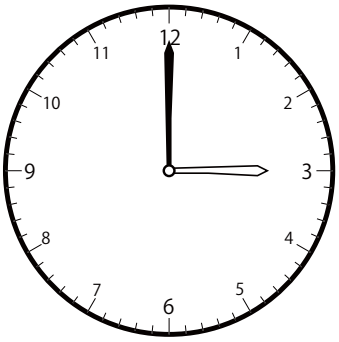

（　　）

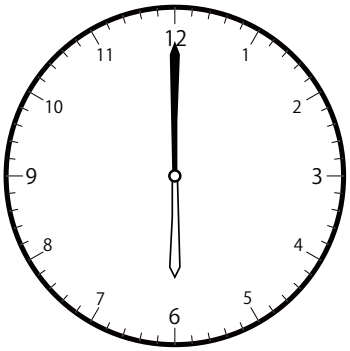

（　　）

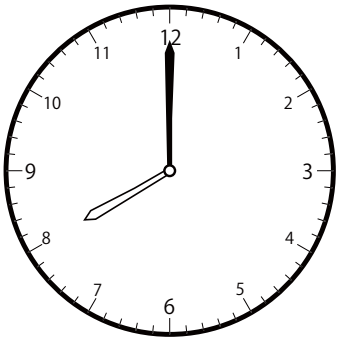

（　　）

○○時15分 単位の時計を見つけよう【C1】

問題と同じ時間の時計を見つけて（　）に○をつけましょう。

① 6時15分の時計を見つけよう

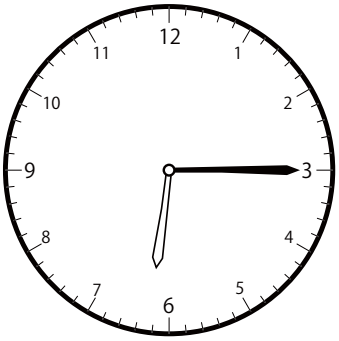

（　　）

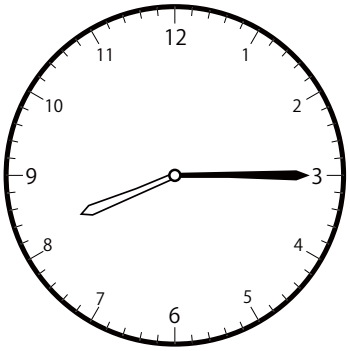

（　　）

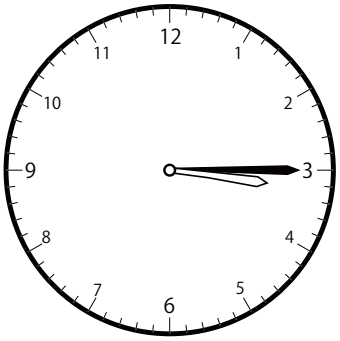

（　　）

② 6時30分の時計を見つけよう

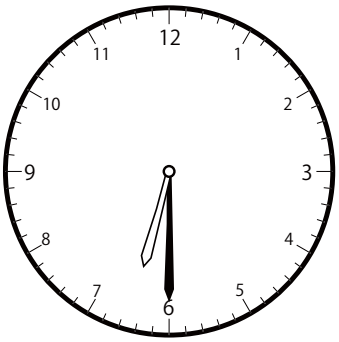

（　　）

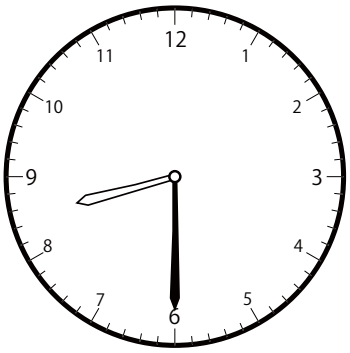

（　　）

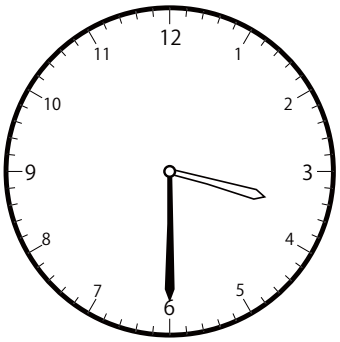

（　　）

③ 6時45分の時計を見つけよう

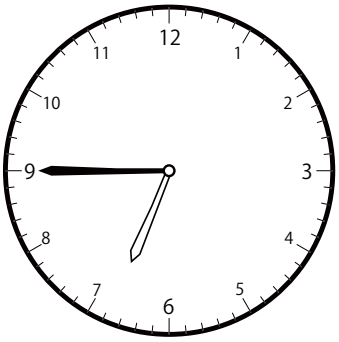

（　　）

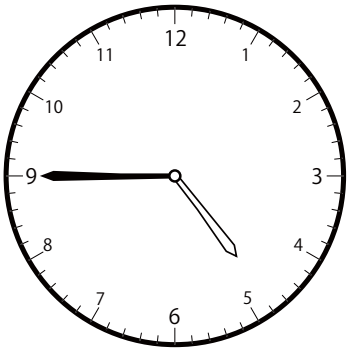

（　　）

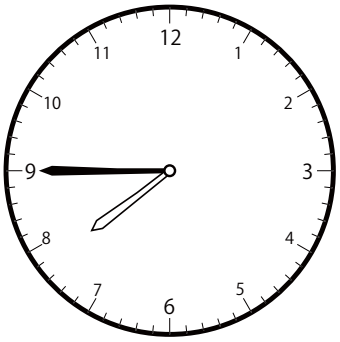

（　　）

○○時15分 単位の時計を見つけよう【C1】

問題と同じ時間の時計を見つけて（　）に○をつけましょう。

① 7時 0分の時計を見つけよう

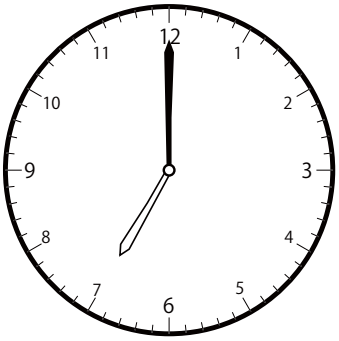

（　　）

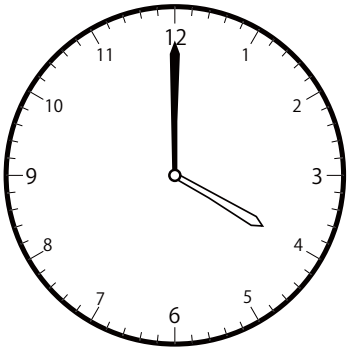

（　　）

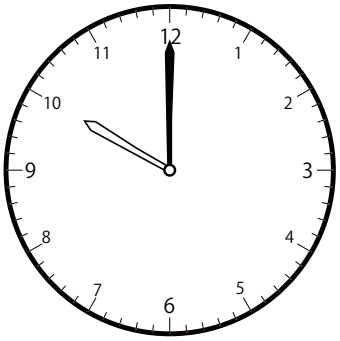

（　　）

② 7時 15分の時計を見つけよう

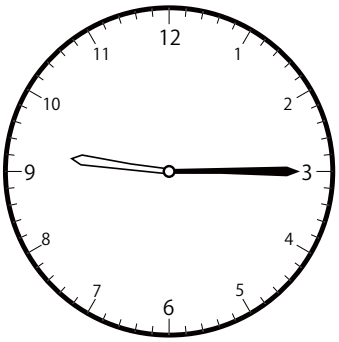

（　　）

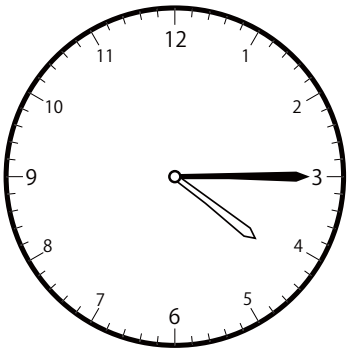

（　　）

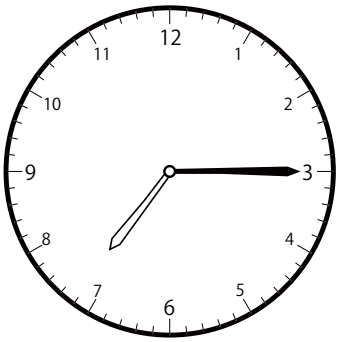

（　　）

③ 7時 30分の時計を見つけよう

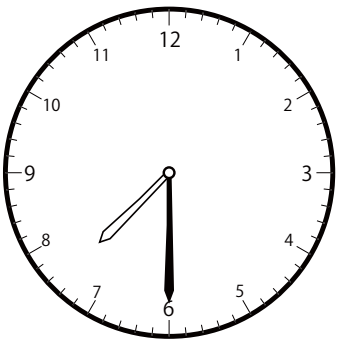

（　　）

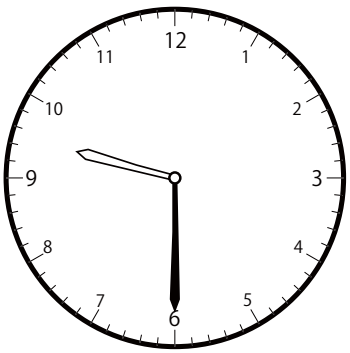

（　　）

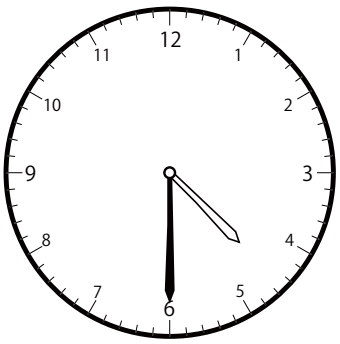

（　　）

○○時15分 単位の時計を見つけよう【C1】

問題と同じ時間の時計を見つけて（　）に○をつけましょう。

① 7時45分の時計を見つけよう

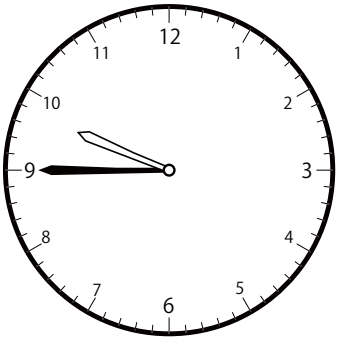

（　　）

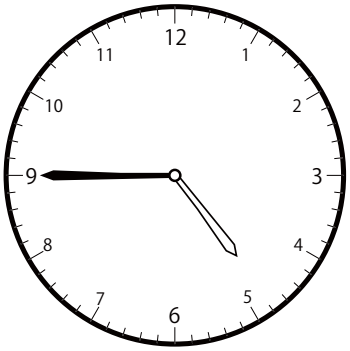

（　　）

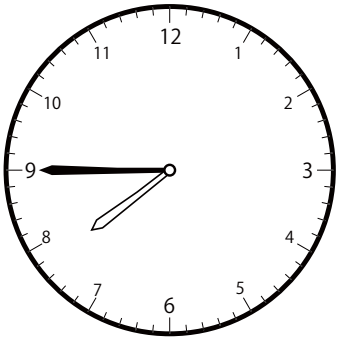

（　　）

② 8時0分の時計を見つけよう

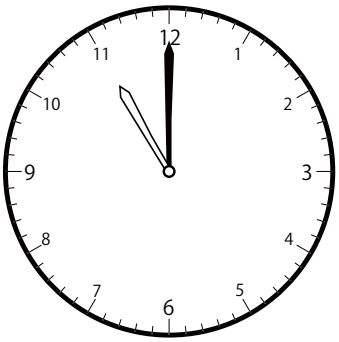

（　　）

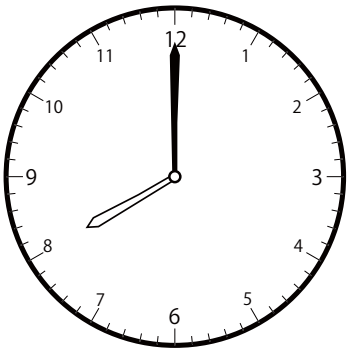

（　　）

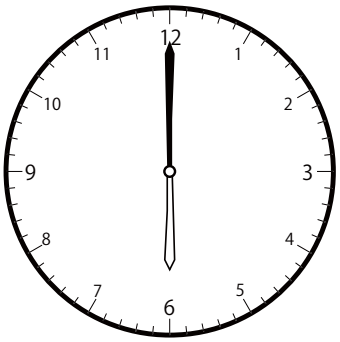

（　　）

③ 8時15分の時計を見つけよう

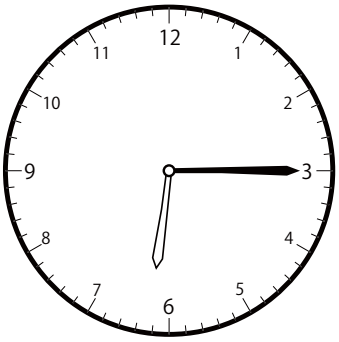

（　　）

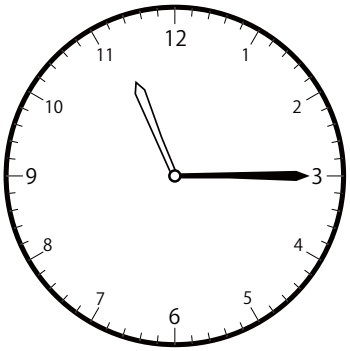

（　　）

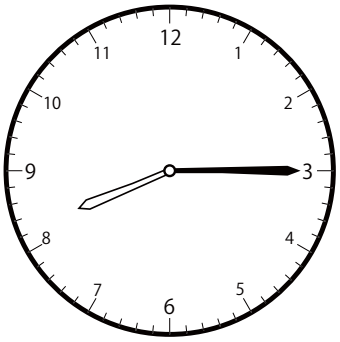

（　　）

○○時15分 単位の時計を見つけよう【C1】

問題と同じ時間の時計を見つけて（　）に○をつけましょう。

① 8時30分の時計を見つけよう

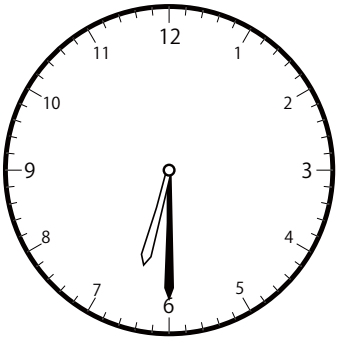

（　　）

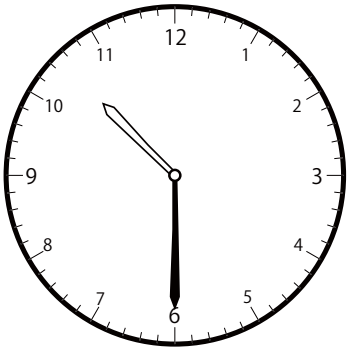

（　　）

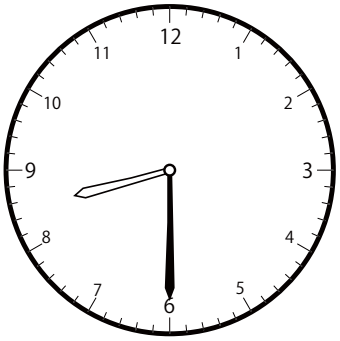

（　　）

② 8時45分の時計を見つけよう

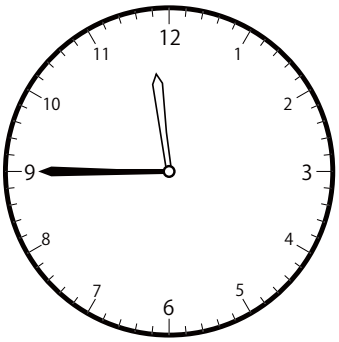

（　　）

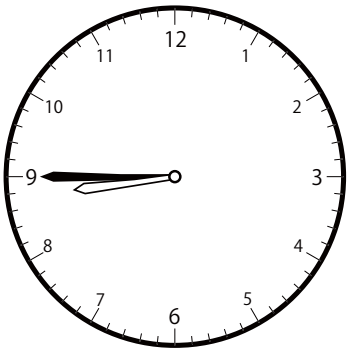

（　　）

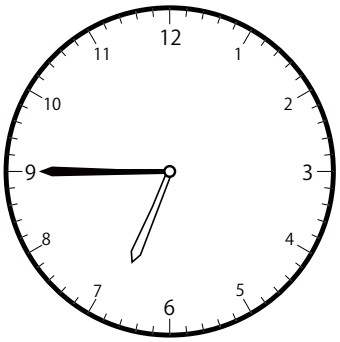

（　　）

③ 9時0分の時計を見つけよう

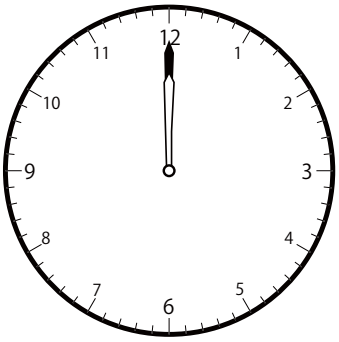

（　　）

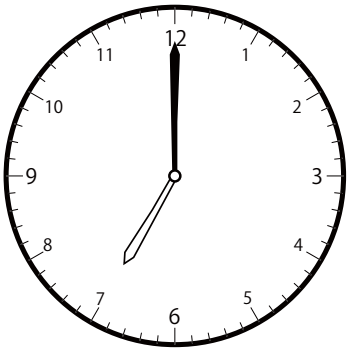

（　　）

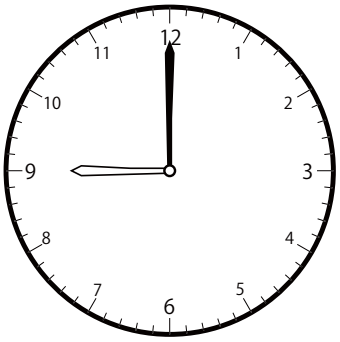

（　　）

○○時15分 単位の時計を見つけよう【C1】

問題と同じ時間の時計を見つけて（　）に○をつけましょう。

① 9時 15分の時計を見つけよう

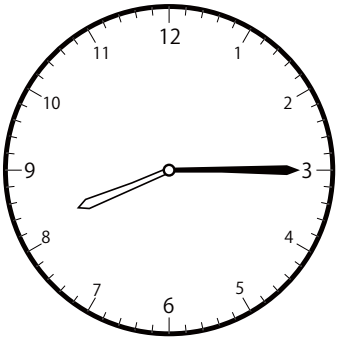

（　　）

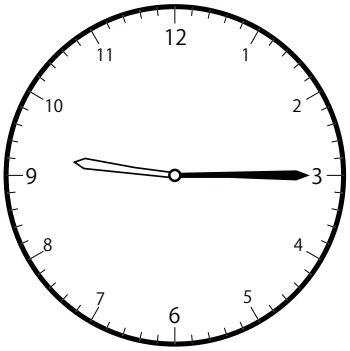

（　　）

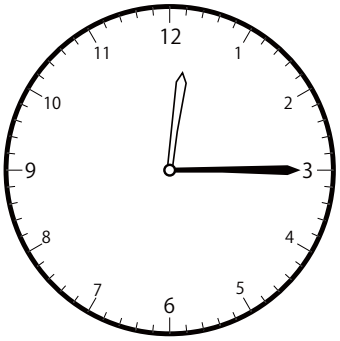

（　　）

② 9時 30分の時計を見つけよう

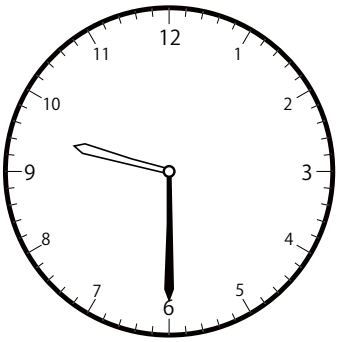

（　　）

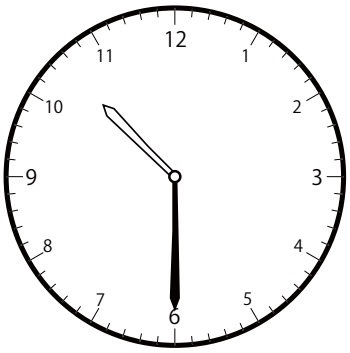

（　　）

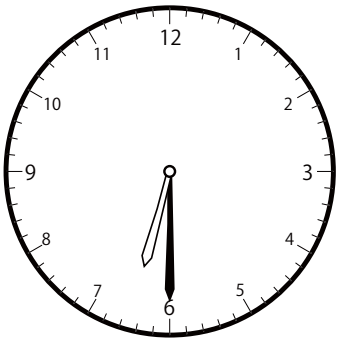

（　　）

③ 9時 45分の時計を見つけよう

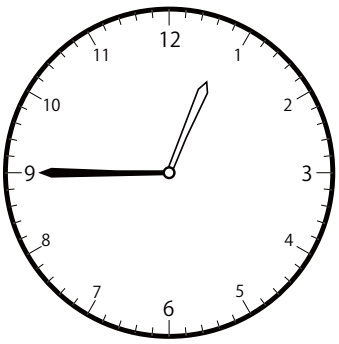

（　　）

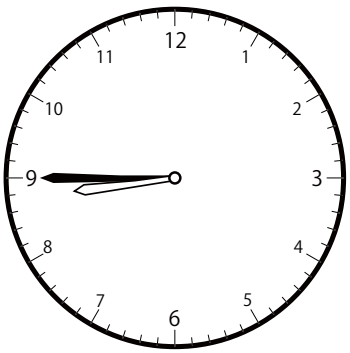

（　　）

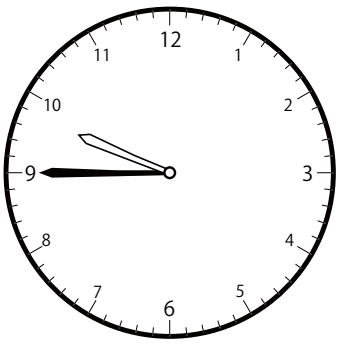

（　　）

○○時15分 単位の時計を見つけよう【C1】

問題と同じ時間の時計を見つけて（　）に○をつけましょう。

① 10時 0分の時計を見つけよう

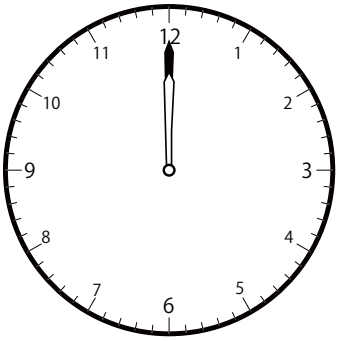

（　　）

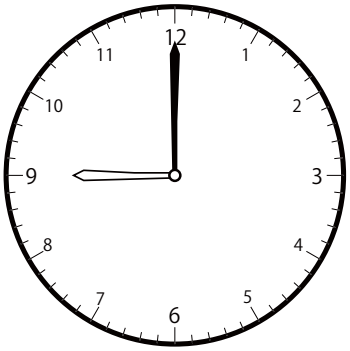

（　　）

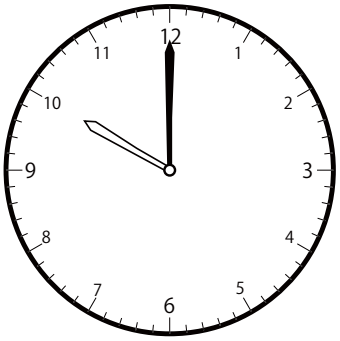

（　　）

② 10時 15分の時計を見つけよう

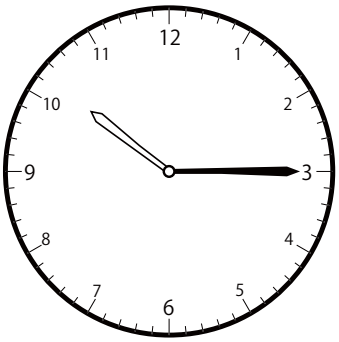

（　　）

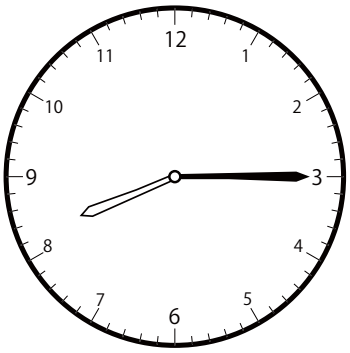

（　　）

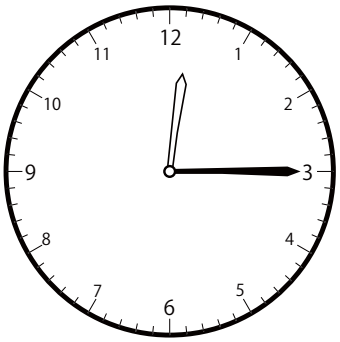

（　　）

③ 10時 30分の時計を見つけよう

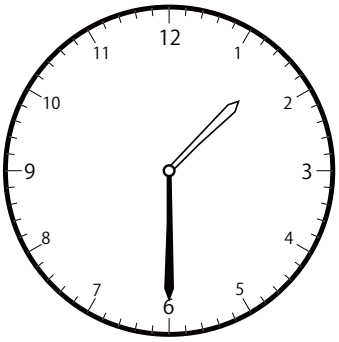

（　　）

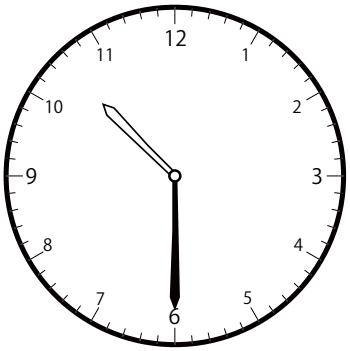

（　　）

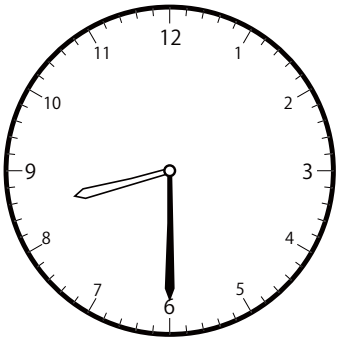

（　　）

○○時15分 単位の時計を見つけよう【C1】

問題と同じ時間の時計を見つけて（　）に○をつけましょう。

① 10時 45分の時計を見つけよう

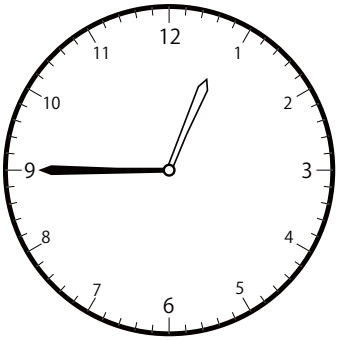

（　　）

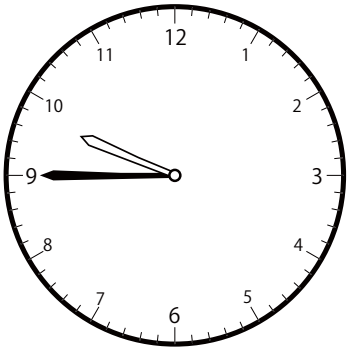

（　　）

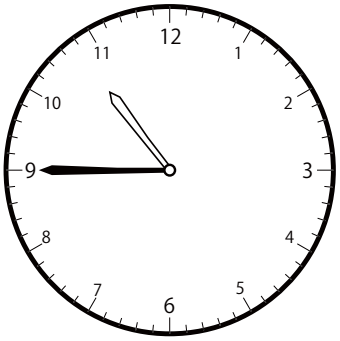

（　　）

② 11時 0分の時計を見つけよう

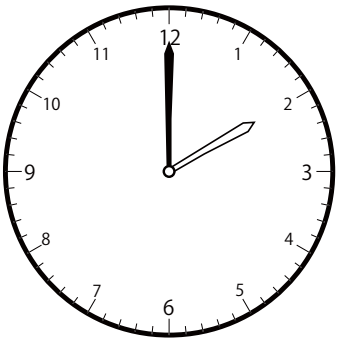

（　　）

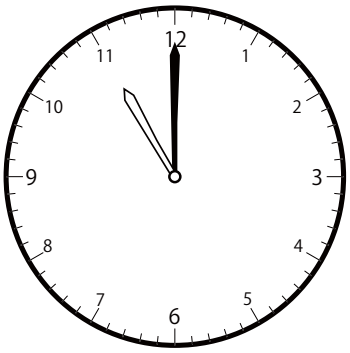

（　　）

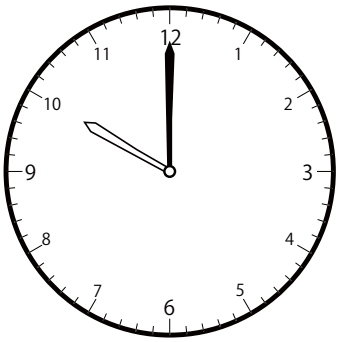

（　　）

③ 11時 15分の時計を見つけよう

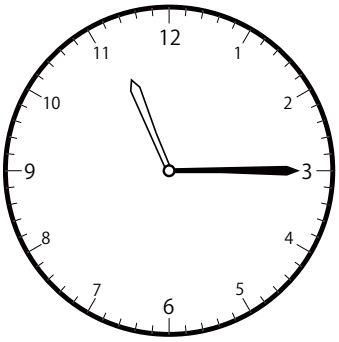

（　　）

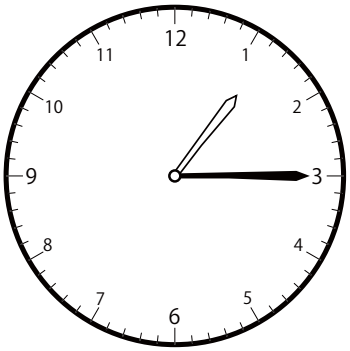

（　　）

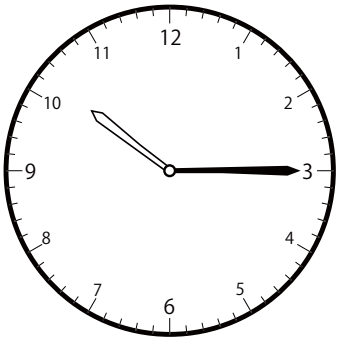

（　　）

○○時15分 単位の時計を見つけよう【C1】

問題と同じ時間の時計を見つけて（　）に○をつけましょう。

① 11時30分の時計を見つけよう

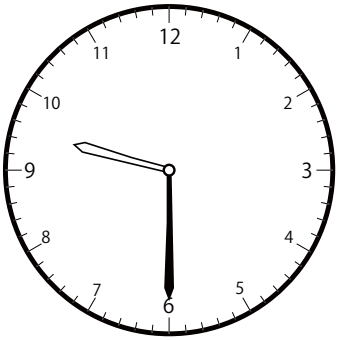

（　　）

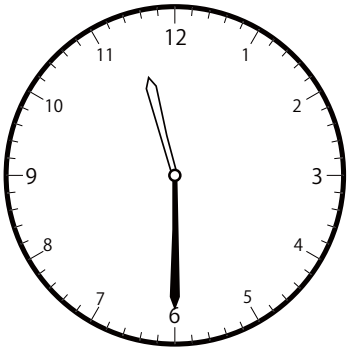

（　　）

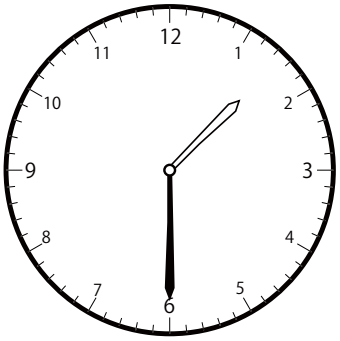

（　　）

② 11時45分の時計を見つけよう

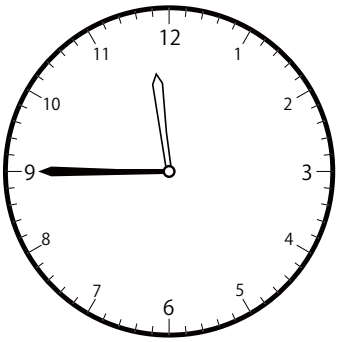

（　　）

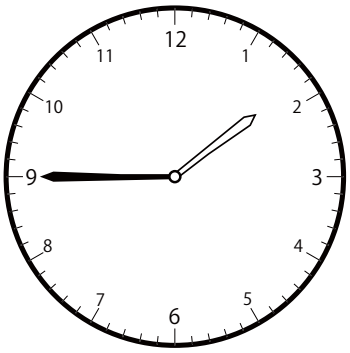

（　　）

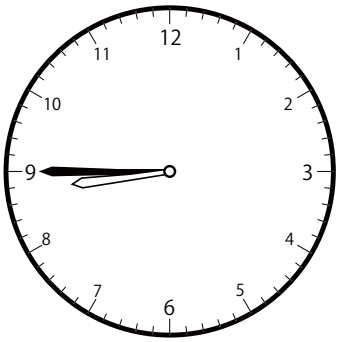

（　　）

③ 12時 0分の時計を見つけよう

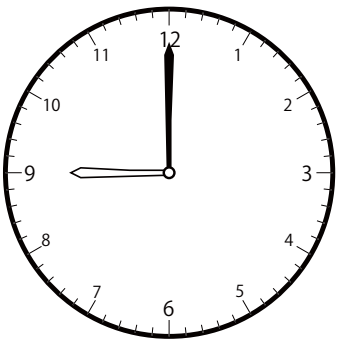

（　　）

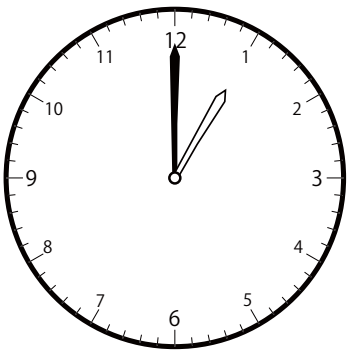

（　　）

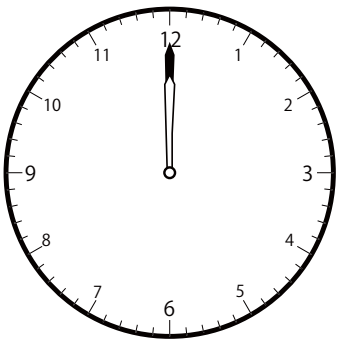

（　　）

○○時15分 単位の時計を見つけよう【C1】

問題と同じ時間の時計を見つけて（　）に○をつけましょう。

① 12時 15分の時計を見つけよう

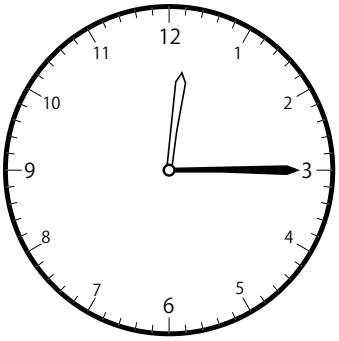

（　　）

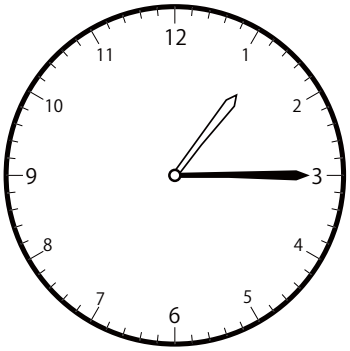

（　　）

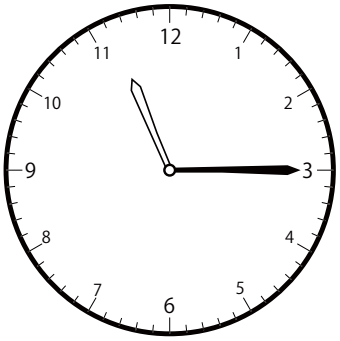

（　　）

② 12時 30分の時計を見つけよう

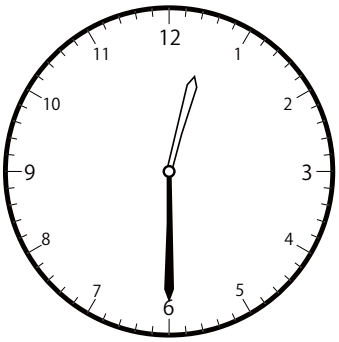

（　　）

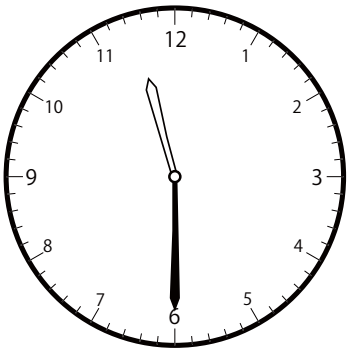

（　　）

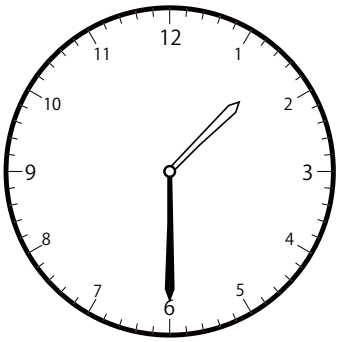

（　　）

③ 12時 45分の時計を見つけよう

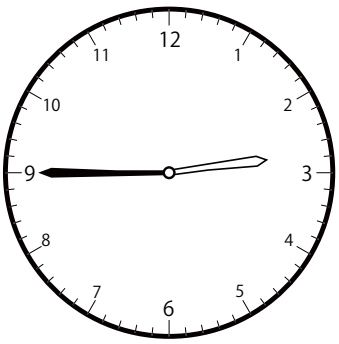

（　　）

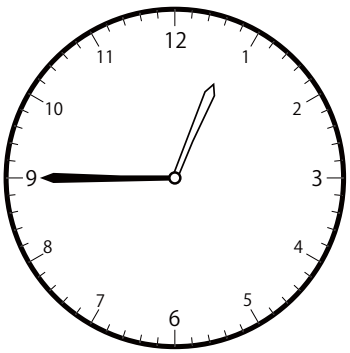

（　　）

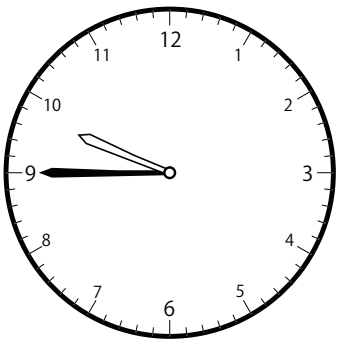

（　　）

○○時15分 単位の時計を見つけよう【C1】

問題と同じ時間の時計を見つけて（　）に○をつけましょう。

① 5時30分の時計を見つけよう

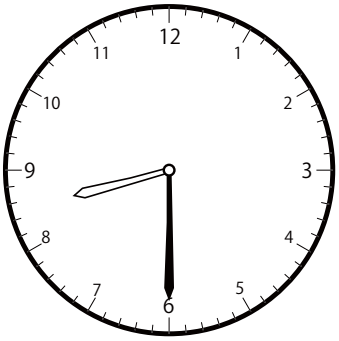

（　　）

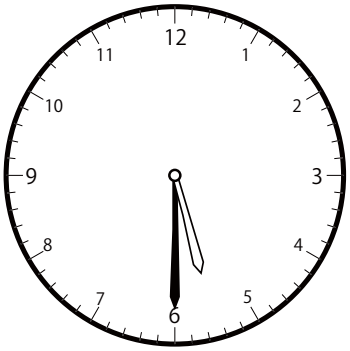

（　　）

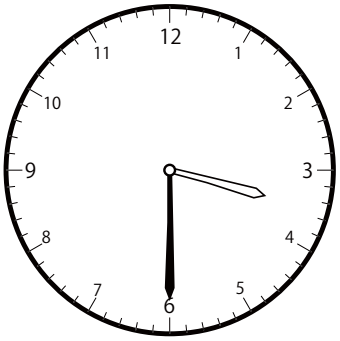

（　　）

② 9時15分の時計を見つけよう

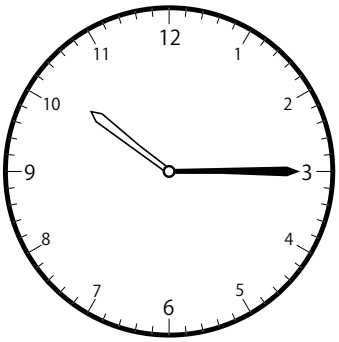

（　　）

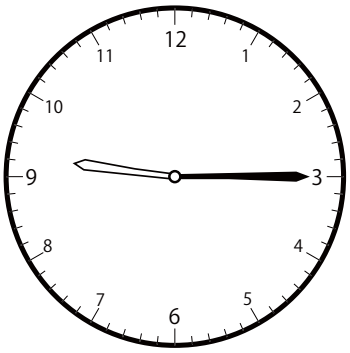

（　　）

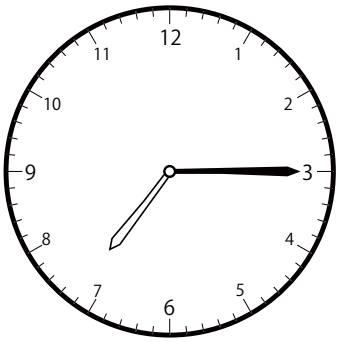

（　　）

③ 1時15分の時計を見つけよう

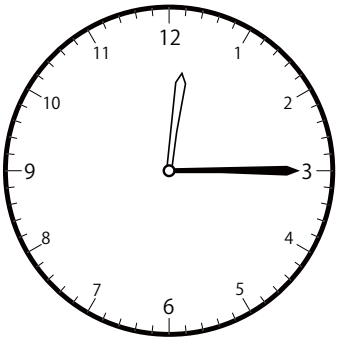

（　　）

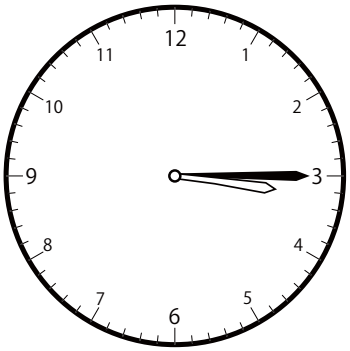

（　　）

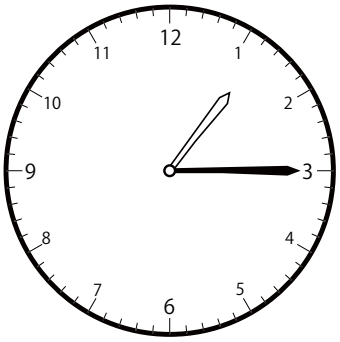

（　　）

○○時15分 単位の時計を見つけよう【C1】

問題と同じ時間の時計を見つけて（　）に○をつけましょう。

① 11時 0分の時計を見つけよう

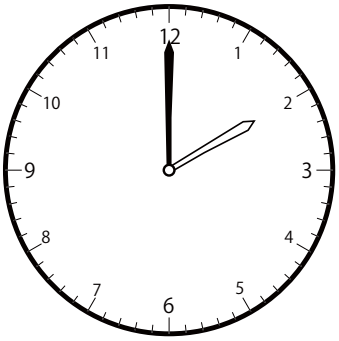

（　　）

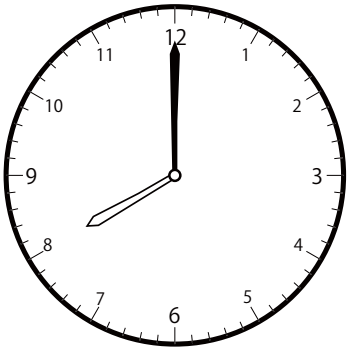

（　　）

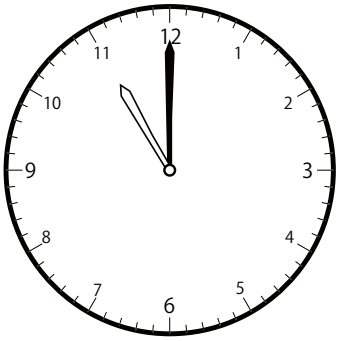

（　　）

② 11時 45分の時計を見つけよう

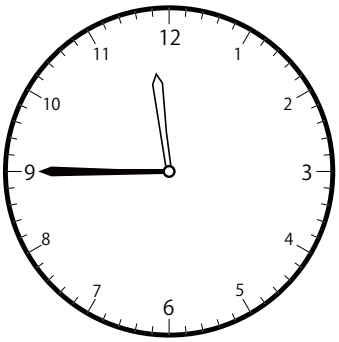

（　　）

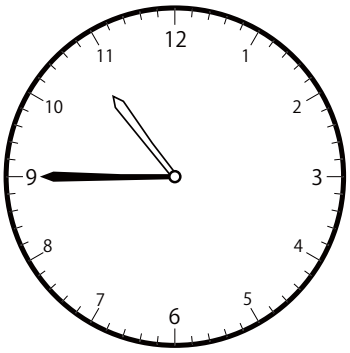

（　　）

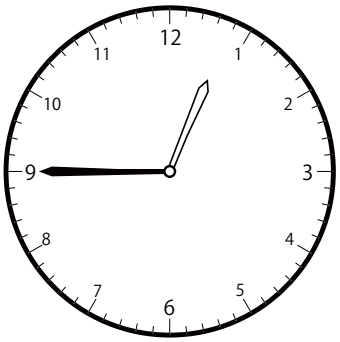

（　　）

③ 12時 45分の時計を見つけよう

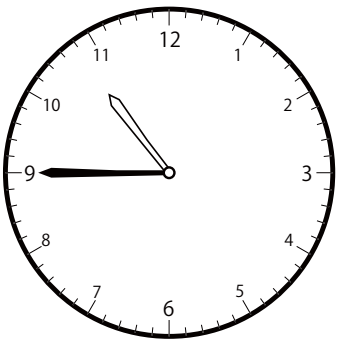

（　　）

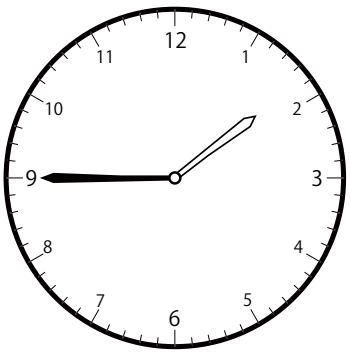

（　　）

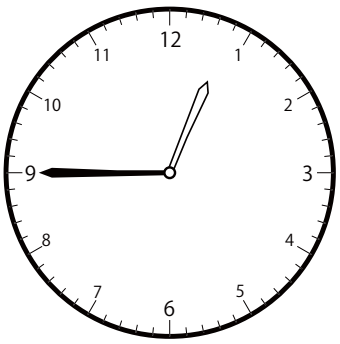

（　　）

○○時15分 単位の時計を見つけよう【C1】

問題と同じ時間の時計を見つけて（　）に○をつけましょう。

① 5時 0分の時計を見つけよう

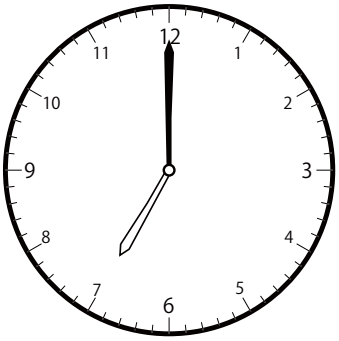

（　　）

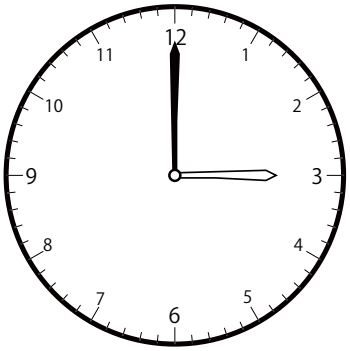

（　　）

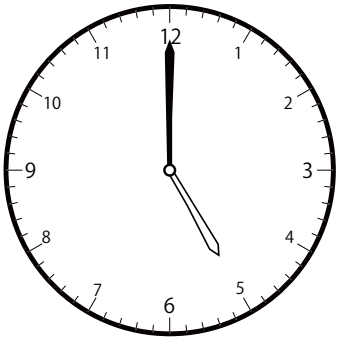

（　　）

② 4時 15分の時計を見つけよう

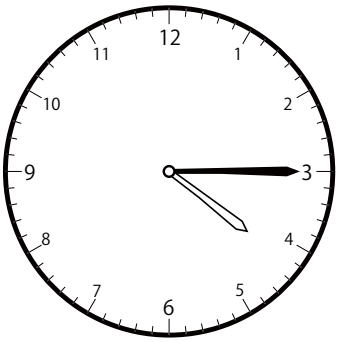

（　　）

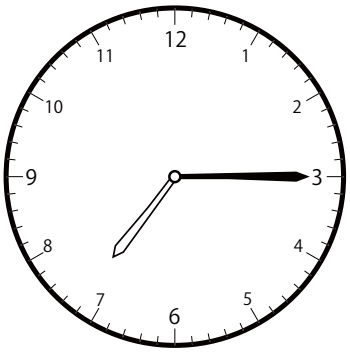

（　　）

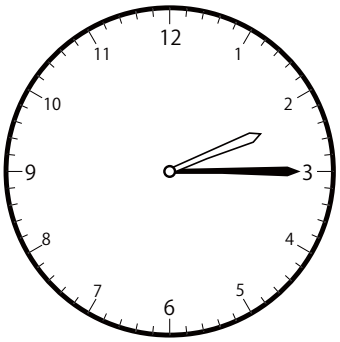

（　　）

③ 7時 15分の時計を見つけよう

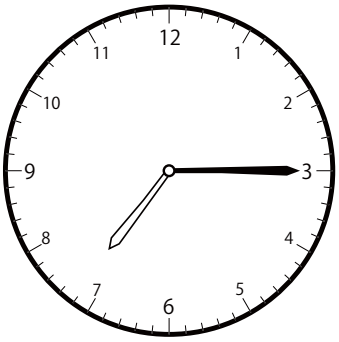

（　　）

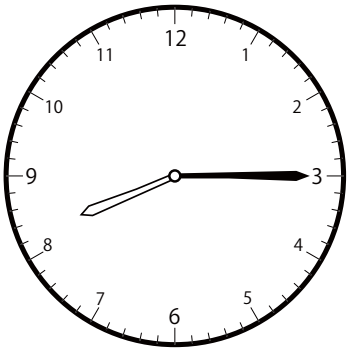

（　　）

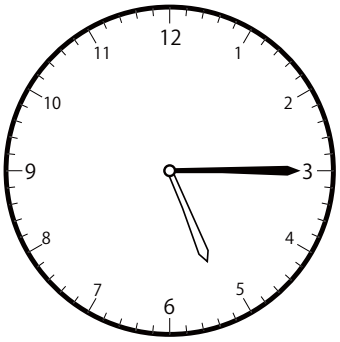

（　　）

○○時15分 単位の時計を見つけよう【C1】

問題と同じ時間の時計を見つけて（　）に○をつけましょう。

① 1時45分の時計を見つけよう

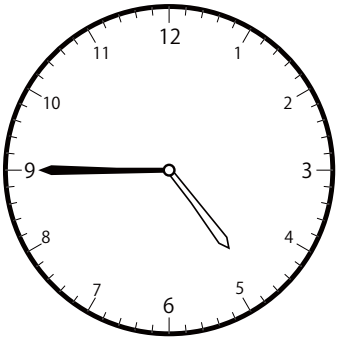

（　　）

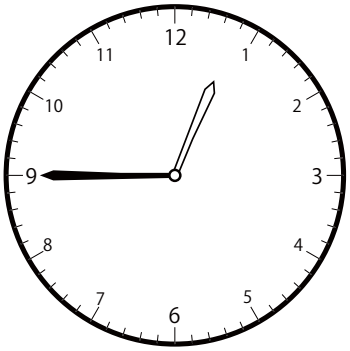

（　　）

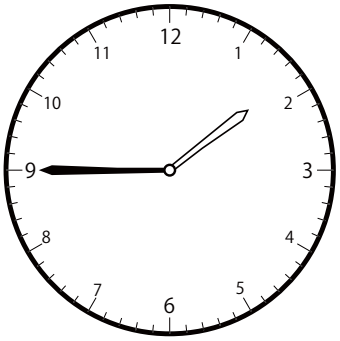

（　　）

② 9時0分の時計を見つけよう

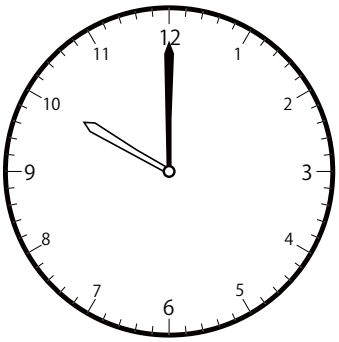

（　　）

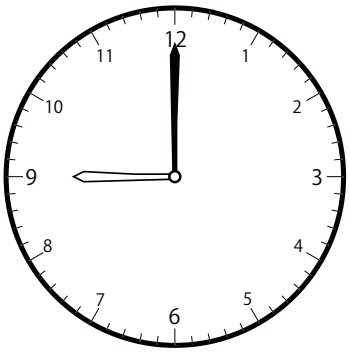

（　　）

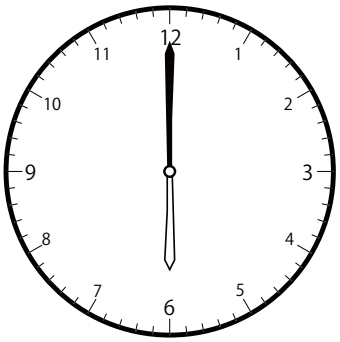

（　　）

③ 3時30分の時計を見つけよう

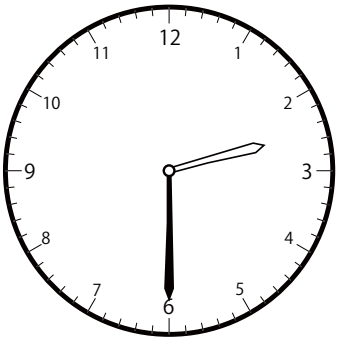

（　　）

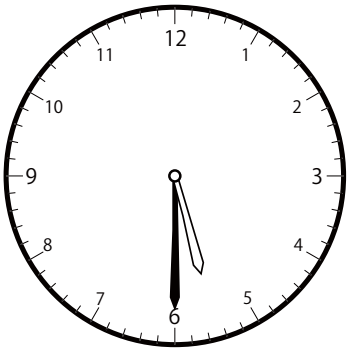

（　　）

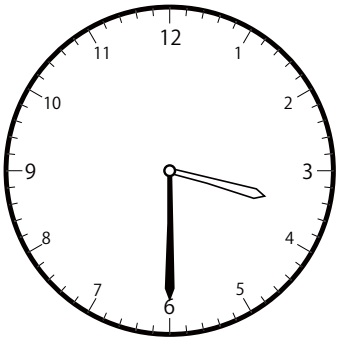

（　　）

○○時15分 単位の時計を見つけよう【C1】

問題と同じ時間の時計を見つけて（　）に○をつけましょう。

① 7時 0分の時計を見つけよう

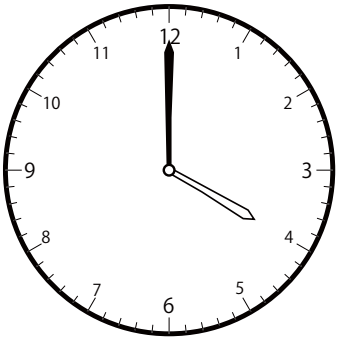

（　　）

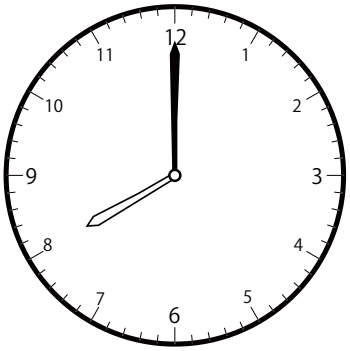

（　　）

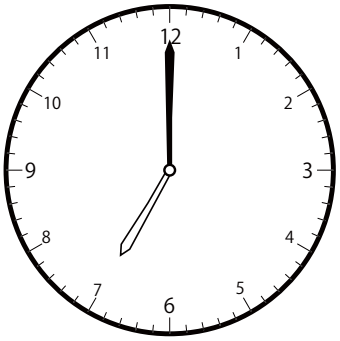

（　　）

② 2時 15分の時計を見つけよう

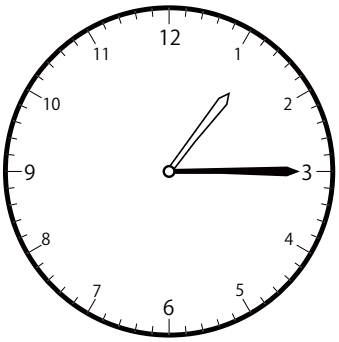

（　　）

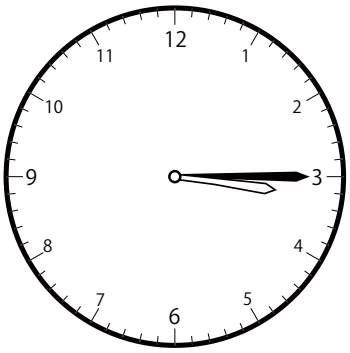

（　　）

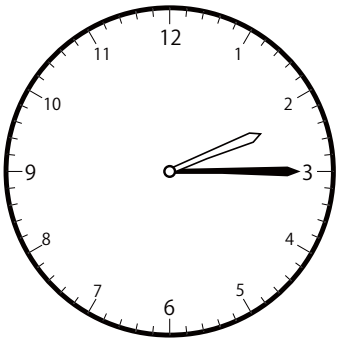

（　　）

③ 4時 30分の時計を見つけよう

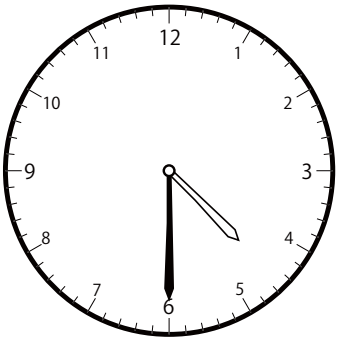

（　　）

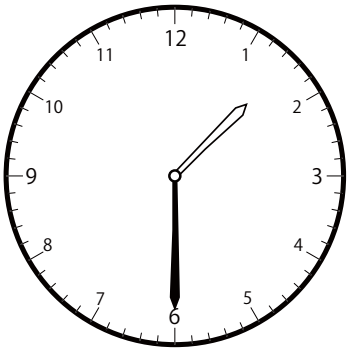

（　　）

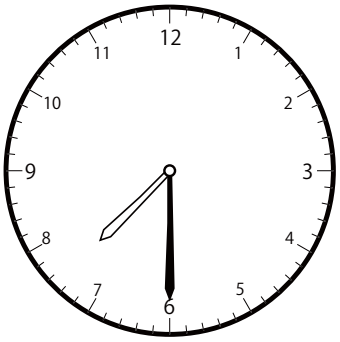

（　　）

○○時15分 単位の時計を見つけよう【C1】

問題と同じ時間の時計を見つけて（　）に○をつけましょう。

① 12時 15分の時計を見つけよう

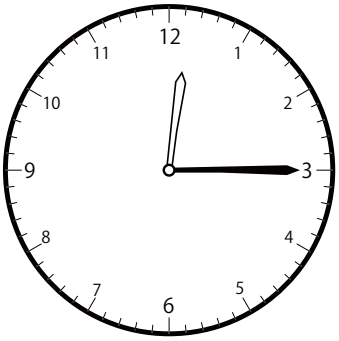

（　　）

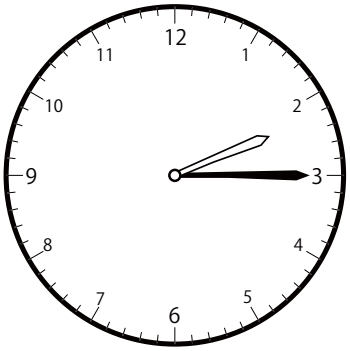

（　　）

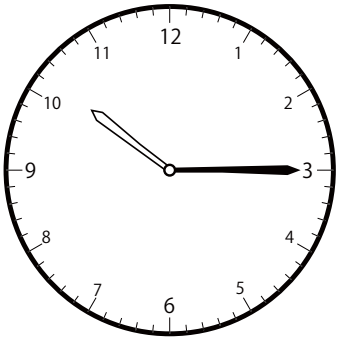

（　　）

② 6時 15分の時計を見つけよう

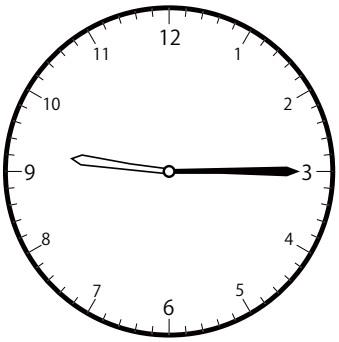

（　　）

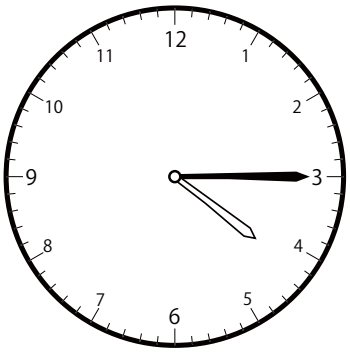

（　　）

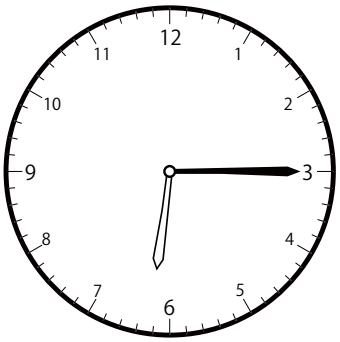

（　　）

③ 2時 0分の時計を見つけよう

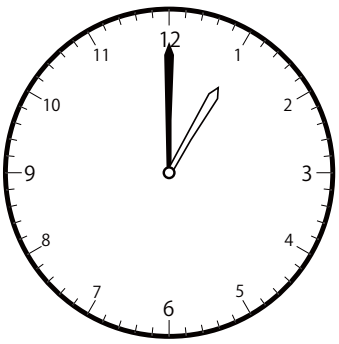

（　　）

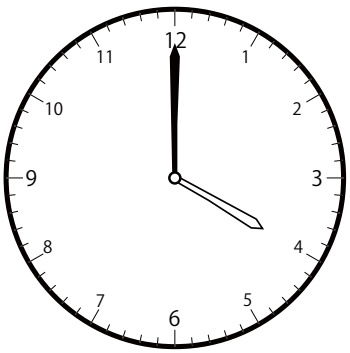

（　　）

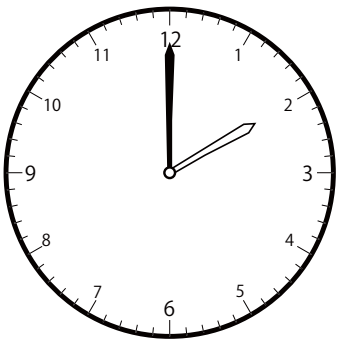

（　　）

○○時15分 単位の時計を見つけよう【C1】

問題と同じ時間の時計を見つけて（　）に○をつけましょう。

① 6時 0分の時計を見つけよう

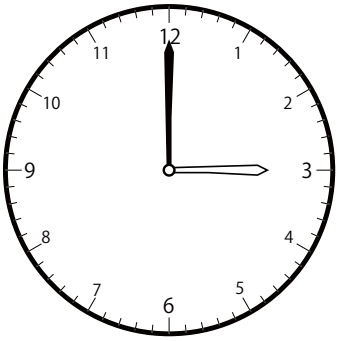

（　　）

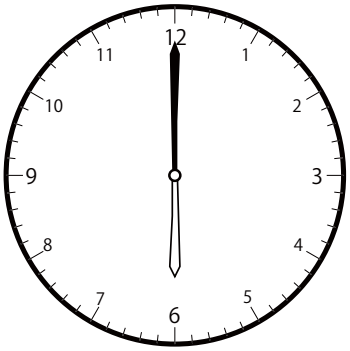

（　　）

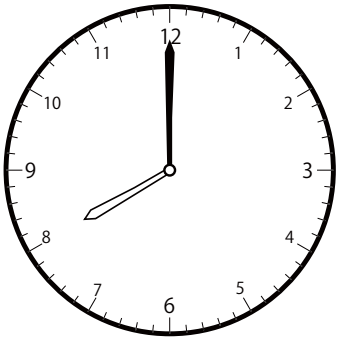

（　　）

② 9時 45分の時計を見つけよう

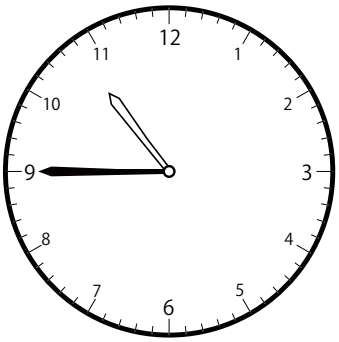

（　　）

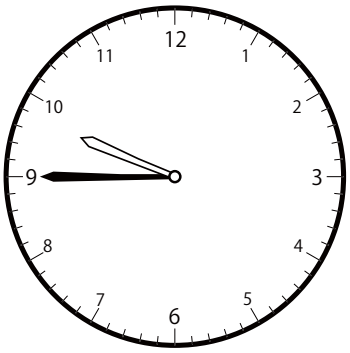

（　　）

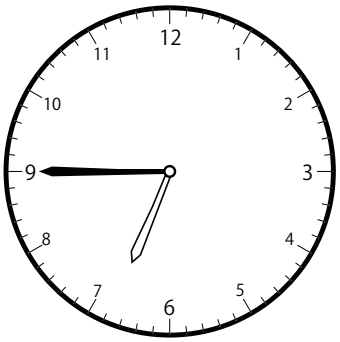

（　　）

③ 2時 30分の時計を見つけよう

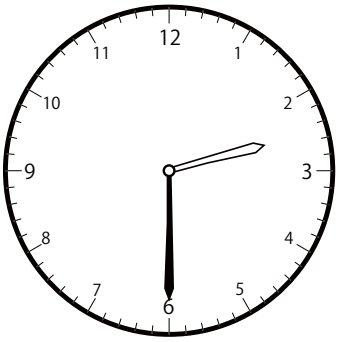

（　　）

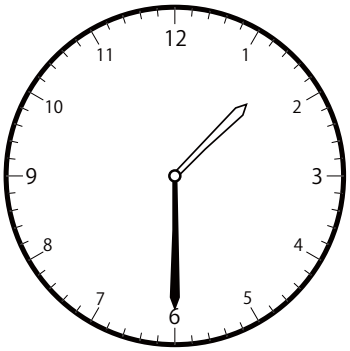

（　　）

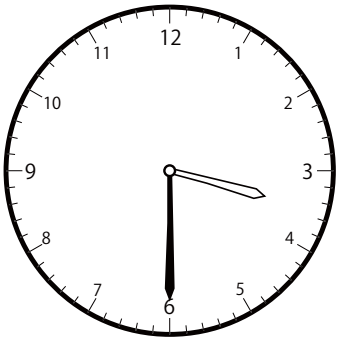

（　　）

○○時15分 単位の時計を見つけよう【C1】

問題と同じ時間の時計を見つけて（　）に○をつけましょう。

① 5時45分の時計を見つけよう

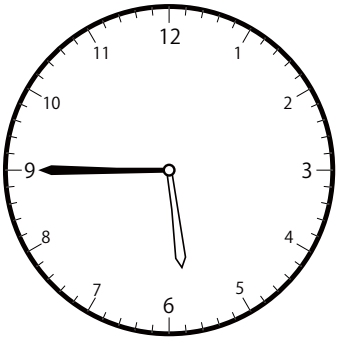

（　　）

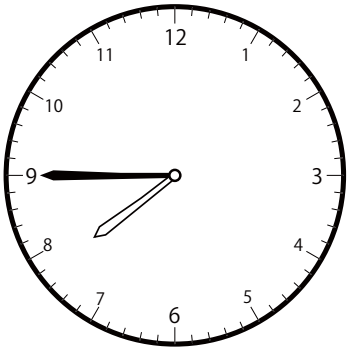

（　　）

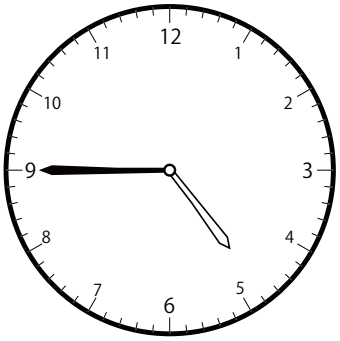

（　　）

② 2時45分の時計を見つけよう

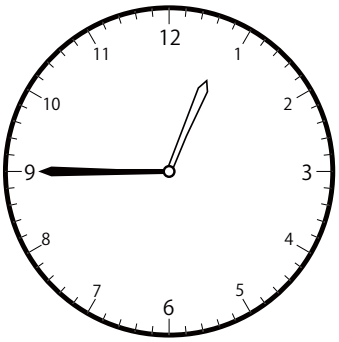

（　　）

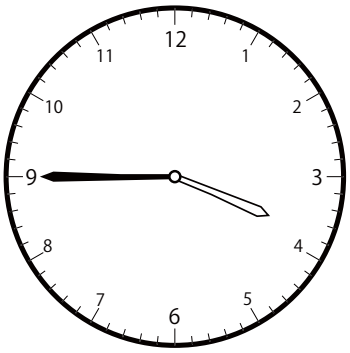

（　　）

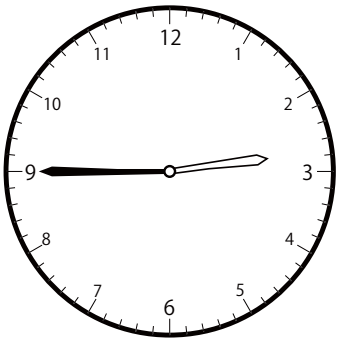

（　　）

③ 8時 0分の時計を見つけよう

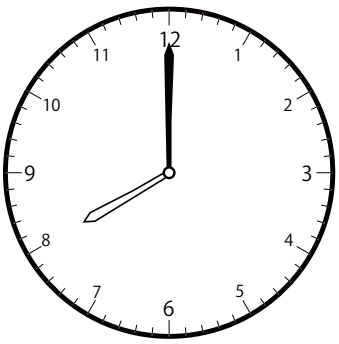

（　　）

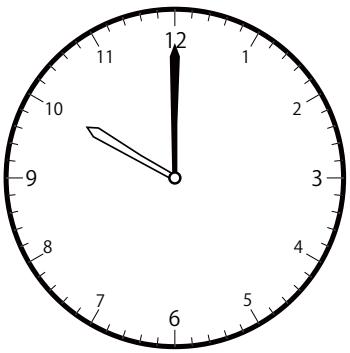

（　　）

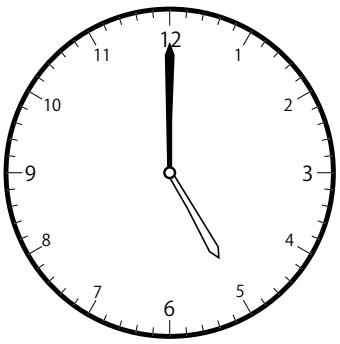

（　　）

○○時15分 単位の時計を見つけよう【C1】

問題と同じ時間の時計を見つけて（　）に○をつけましょう。

① 10時45分の時計を見つけよう

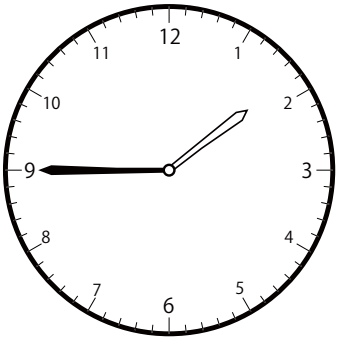

（　　）

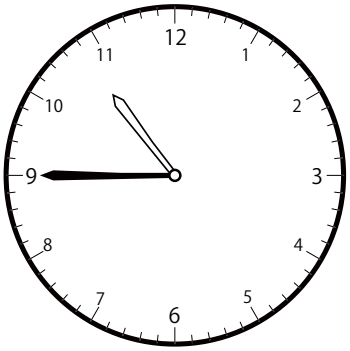

（　　）

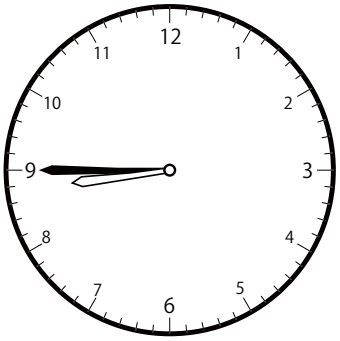

（　　）

② 1時30分の時計を見つけよう

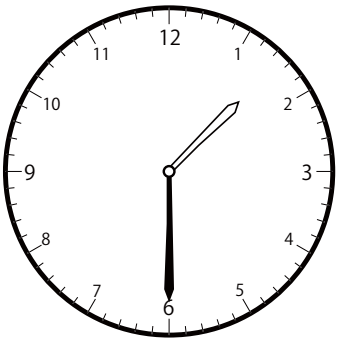

（　　）

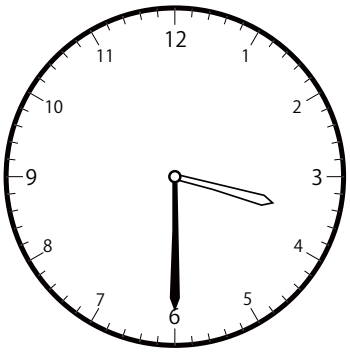

（　　）

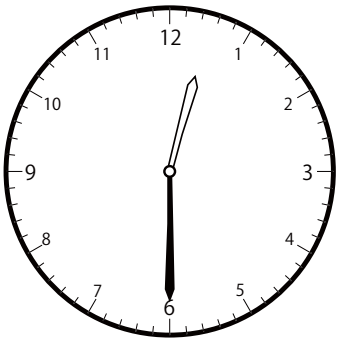

（　　）

③ 6時30分の時計を見つけよう

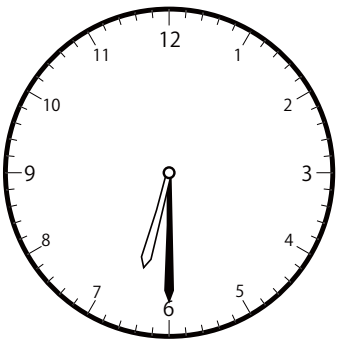

（　　）

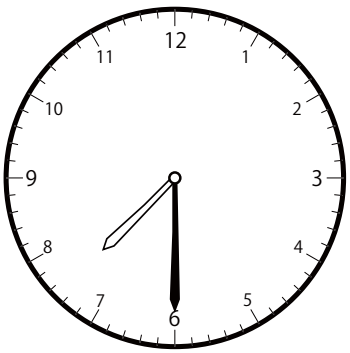

（　　）

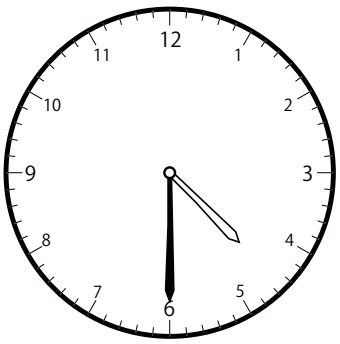

（　　）

○○時 15分 単位の時計を見つけよう【C1】

問題と同じ時間の時計を見つけて（　）に○をつけましょう。

① 9時 30分の時計を見つけよう

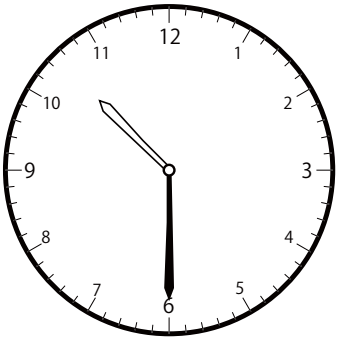

（　　）

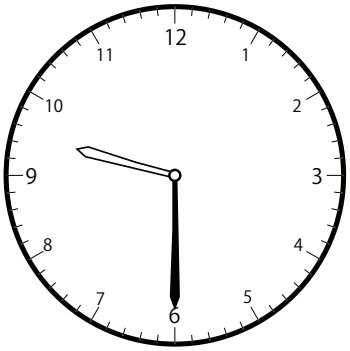

（　　）

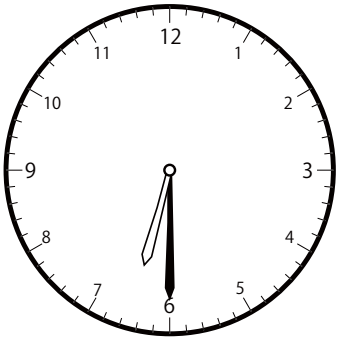

（　　）

② 7時 45分の時計を見つけよう

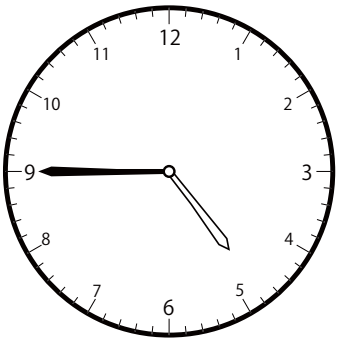

（　　）

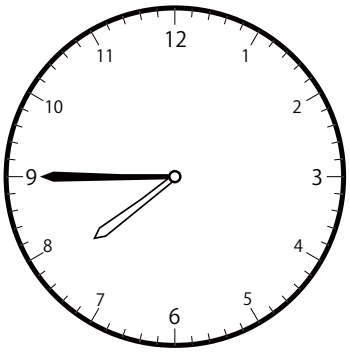

（　　）

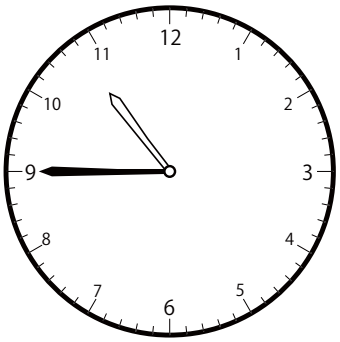

（　　）

③ 11時 15分の時計を見つけよう

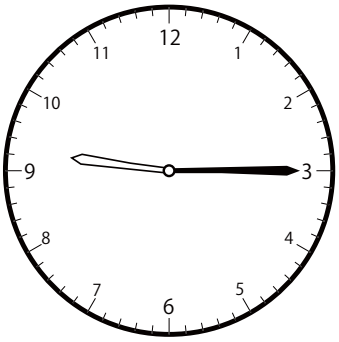

（　　）

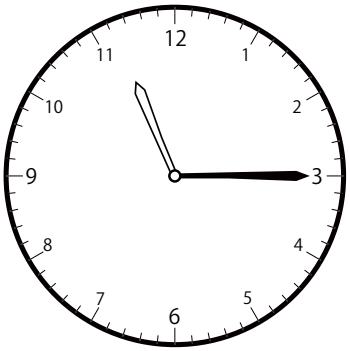

（　　）

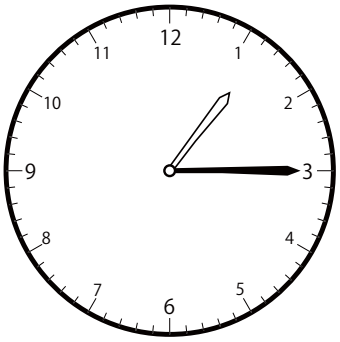

（　　）

○○時15分 単位の時計を見つけよう【C1】

問題と同じ時間の時計を見つけて（　）に○をつけましょう。

① 3時 0分の時計を見つけよう

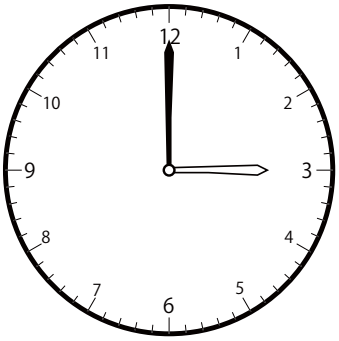

（　　）

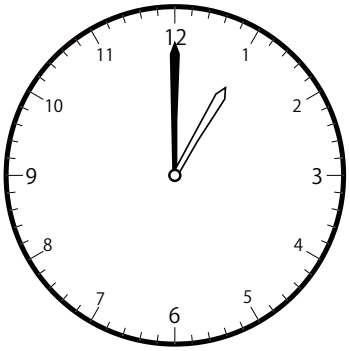

（　　）

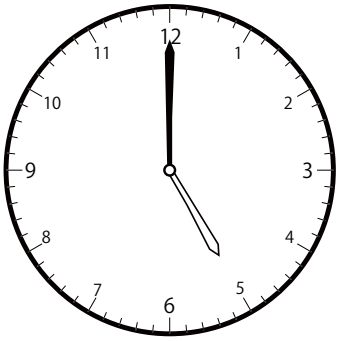

（　　）

② 1時 0分の時計を見つけよう

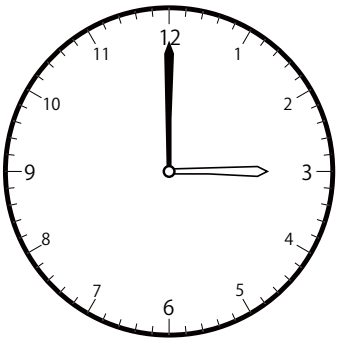

（　　）

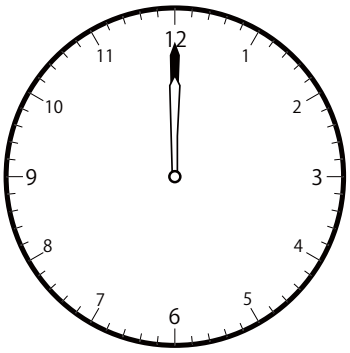

（　　）

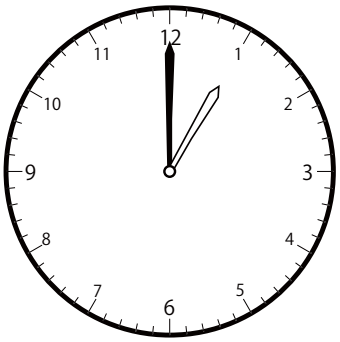

（　　）

③ 10時 30分の時計を見つけよう

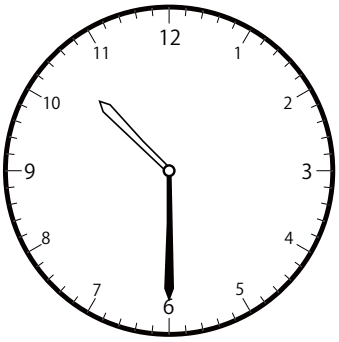

（　　）

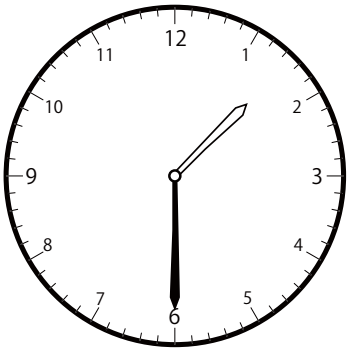

（　　）

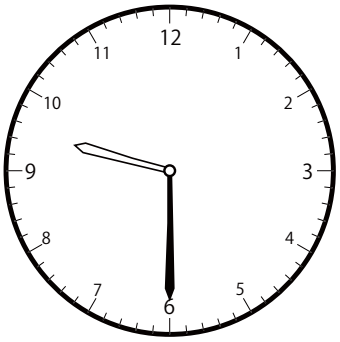

（　　）

○○時15分 単位の時計を見つけよう【C1】

問題と同じ時間の時計を見つけて（　）に○をつけましょう。

① 10時 0分の時計を見つけよう

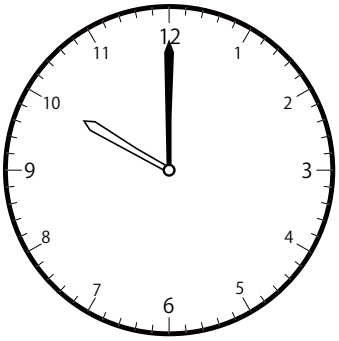

（　　）

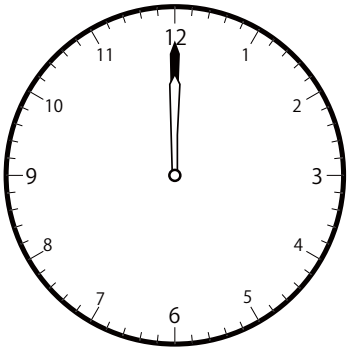

（　　）

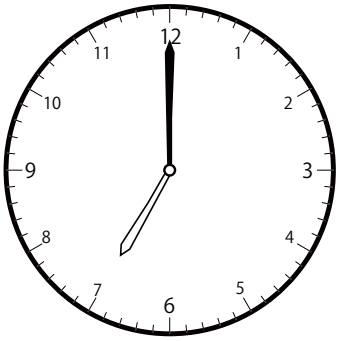

（　　）

② 4時 45分の時計を見つけよう

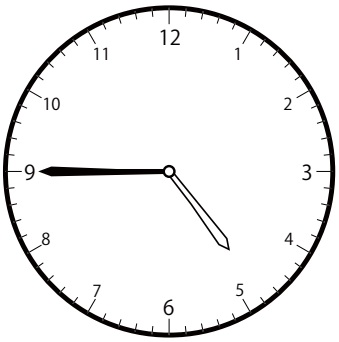

（　　）

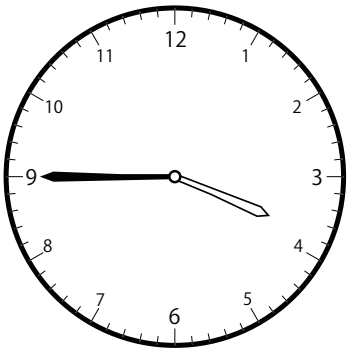

（　　）

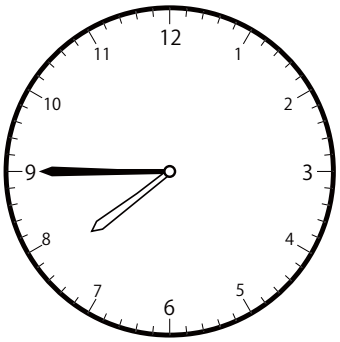

（　　）

③ 8時 45分の時計を見つけよう

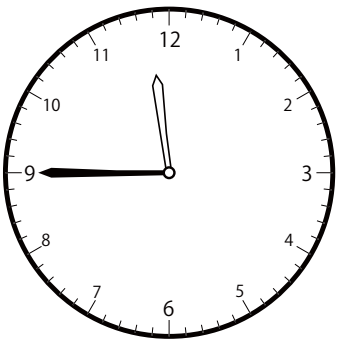

（　　）

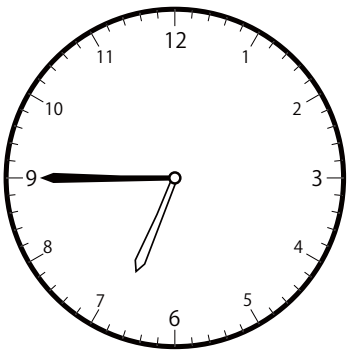

（　　）

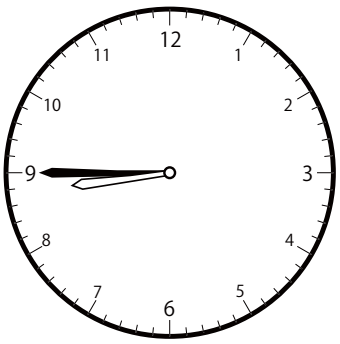

（　　）

○○時15分 単位の時計を見つけよう【C1】

問題と同じ時間の時計を見つけて（　）に○をつけましょう。

① 6時45分の時計を見つけよう

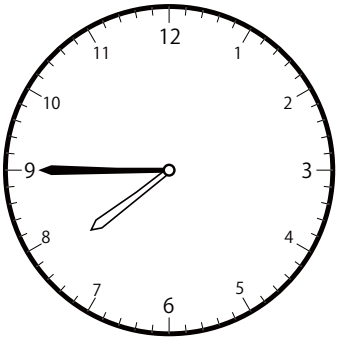

（　　）

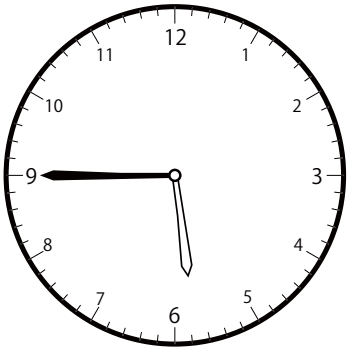

（　　）

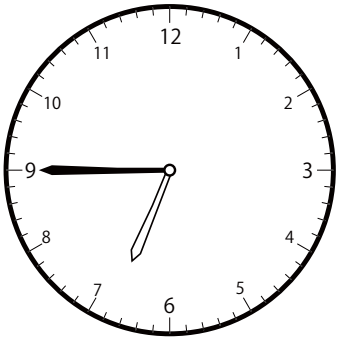

（　　）

② 8時30分の時計を見つけよう

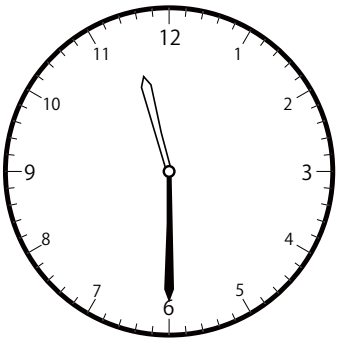

（　　）

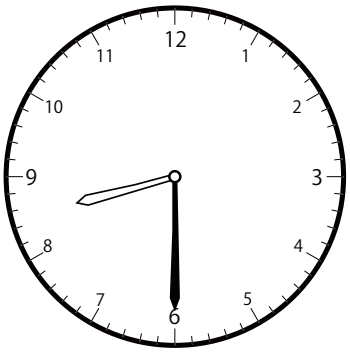

（　　）

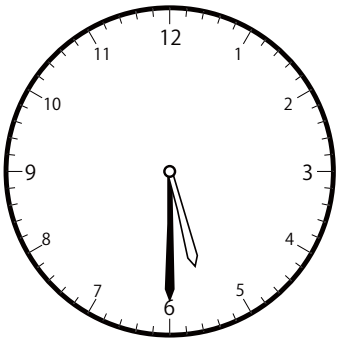

（　　）

③ 7時30分の時計を見つけよう

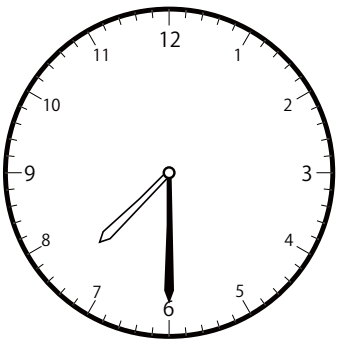

（　　）

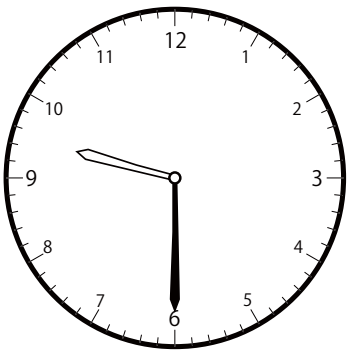

（　　）

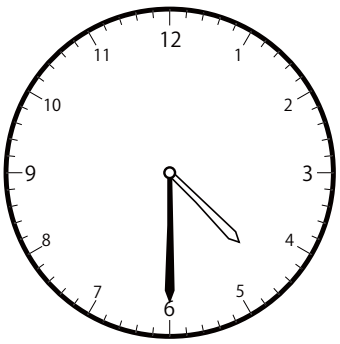

（　　）

○○時 15分 単位の時計を見つけよう【C1】

問題と同じ時間の時計を見つけて（　）に○をつけましょう。

① 10時 15分の時計を見つけよう

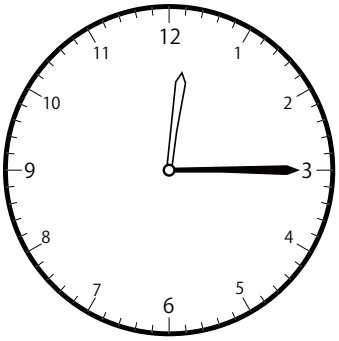

（　　）

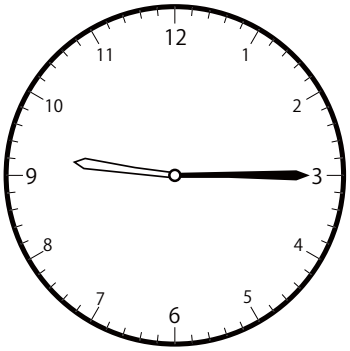

（　　）

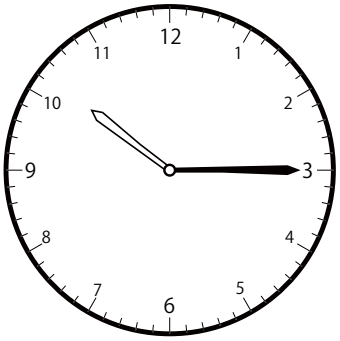

（　　）

② 4時 0分の時計を見つけよう

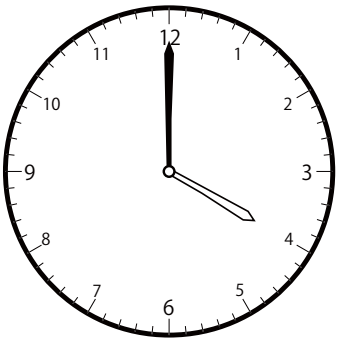

（　　）

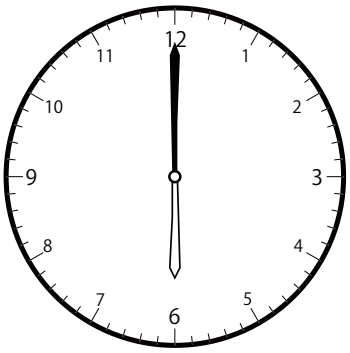

（　　）

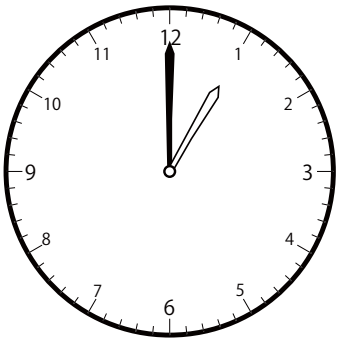

（　　）

③ 3時 15分の時計を見つけよう

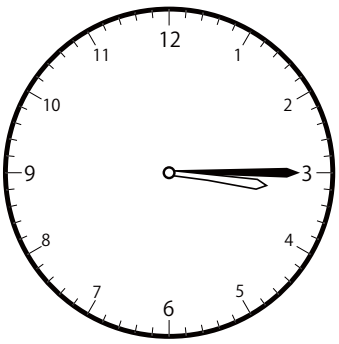

（　　）

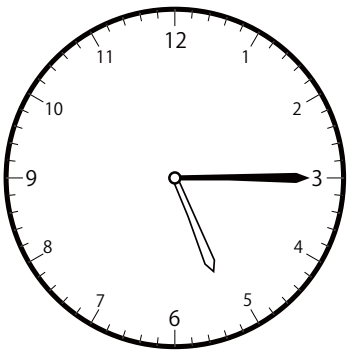

（　　）

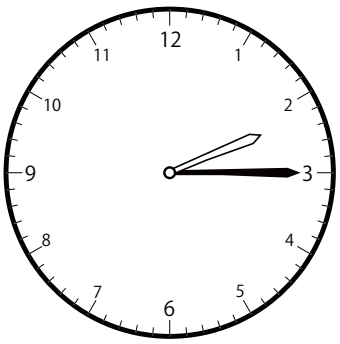

（　　）