○○時１分 単位の時計を見つけよう【E1】

問題と同じ時間の時計を見つけて（　）に○をつけましょう。

① 8時 25分の時計を見つけよう

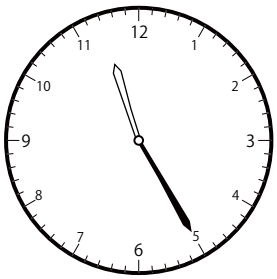

（　　）

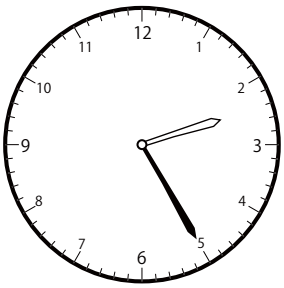

（　　）

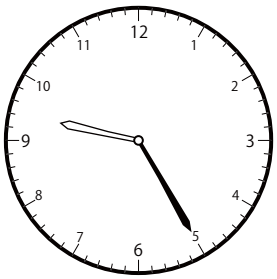

（　　）

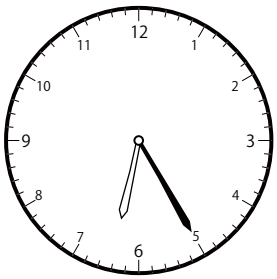

（　　）

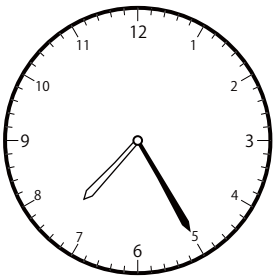

（　　）

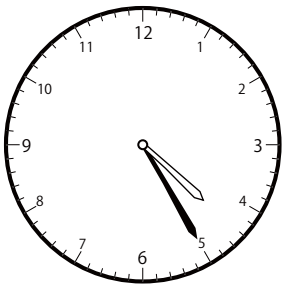

（　　）

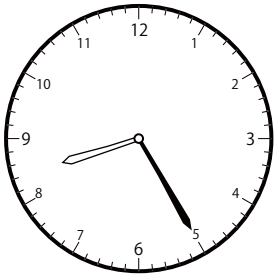

（　　）

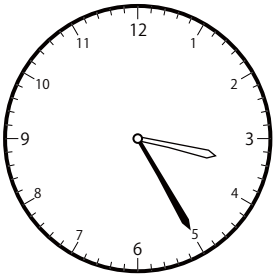

（　　）

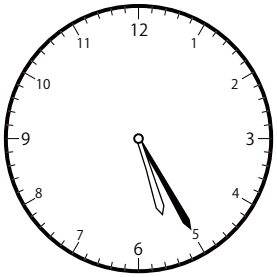

（　　）

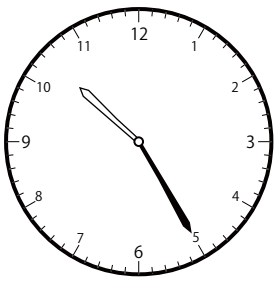

（　　）

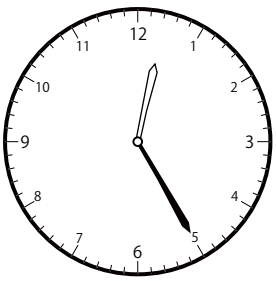

（　　）

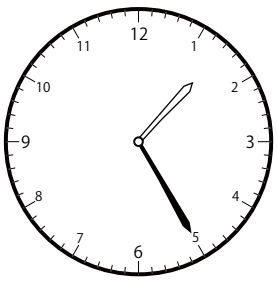

（　　）

○○時１分 単位の時計を見つけよう【E1】

問題と同じ時間の時計を見つけて（　）に○をつけましょう。

① 4時 43分の時計を見つけよう

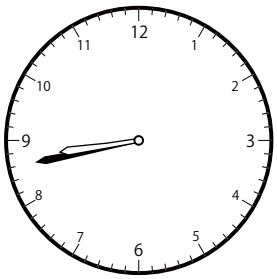

（　　）

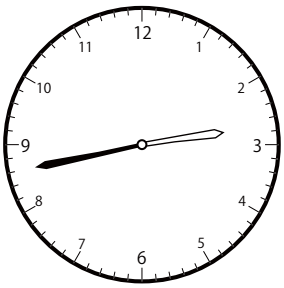

（　　）

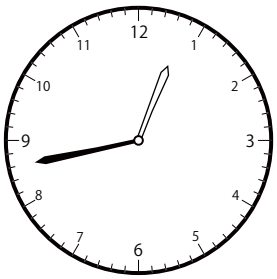

（　　）

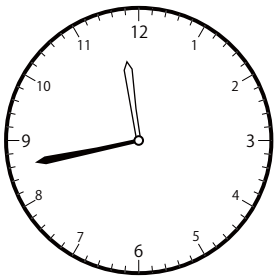

（　　）

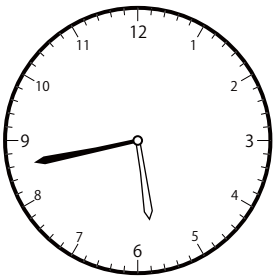

（　　）

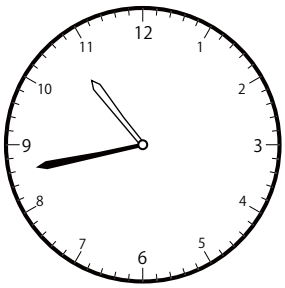

（　　）

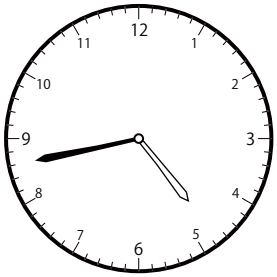

（　　）

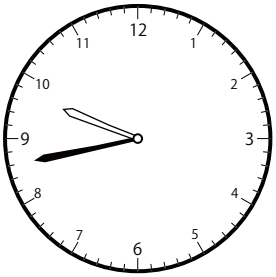

（　　）

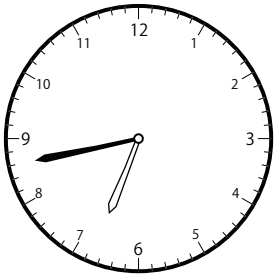

（　　）

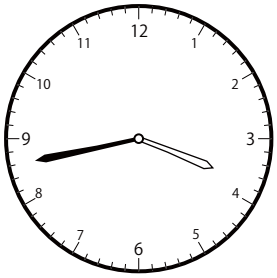

（　　）

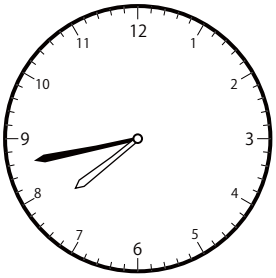

（　　）

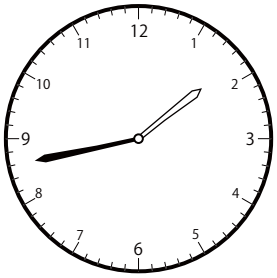

（　　）

○○時１分 単位の時計を見つけよう【E1】

問題と同じ時間の時計を見つけて（　）に○をつけましょう。

① 11時 29分の時計を見つけよう

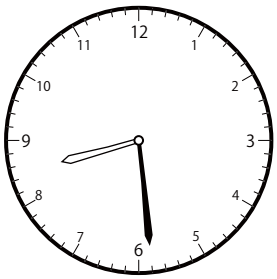

（　　）

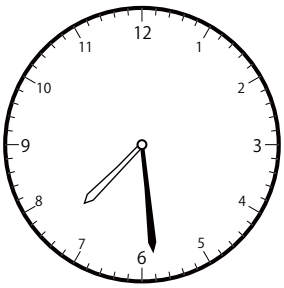

（　　）

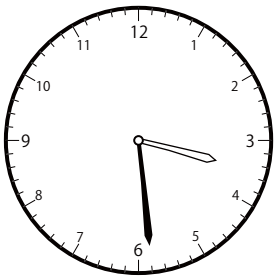

（　　）

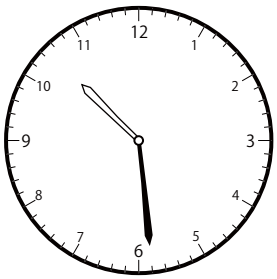

（　　）

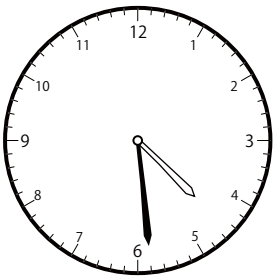

（　　）

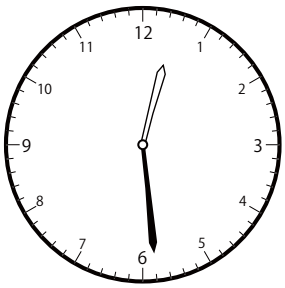

（　　）

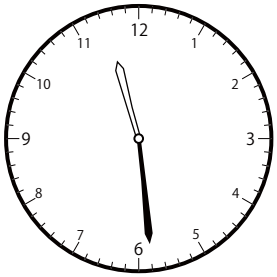

（　　）

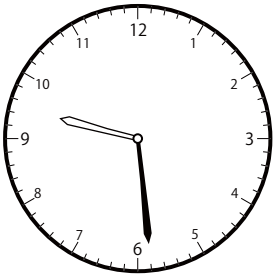

（　　）

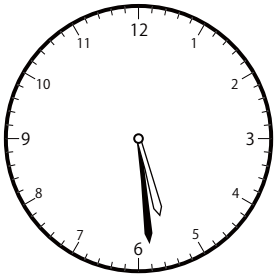

（　　）

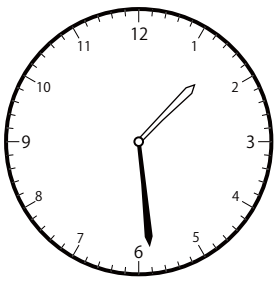

（　　）

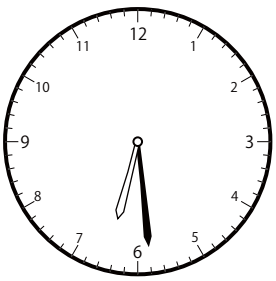

（　　）

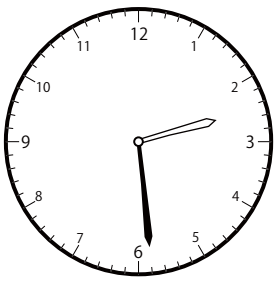

（　　）

○○時１分 単位の時計を見つけよう【E1】

問題と同じ時間の時計を見つけて（　）に○をつけましょう。

① １時 27 分の時計を見つけよう

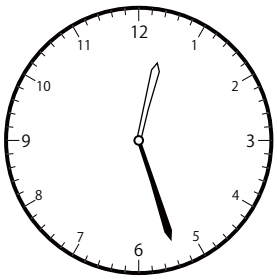

（　　）

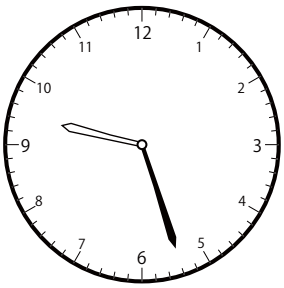

（　　）

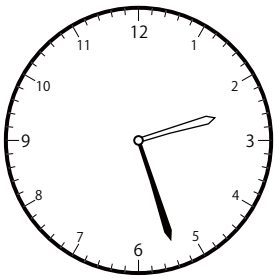

（　　）

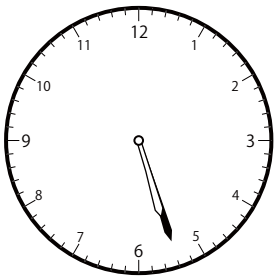

（　　）

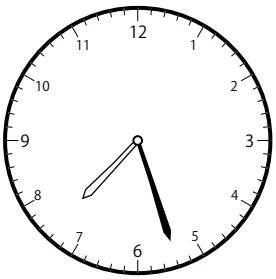

（　　）

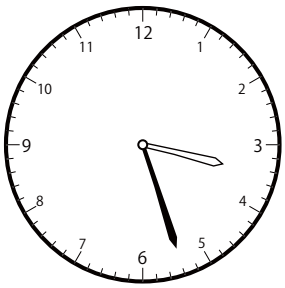

（　　）

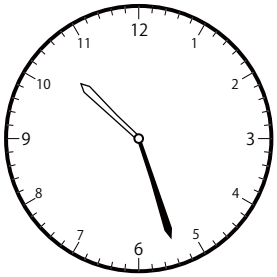

（　　）

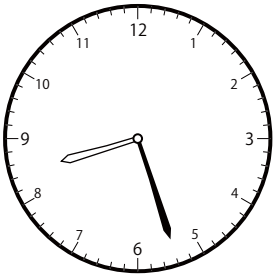

（　　）

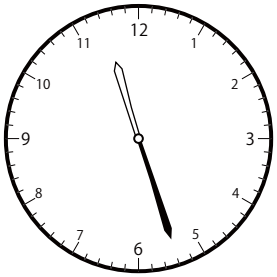

（　　）

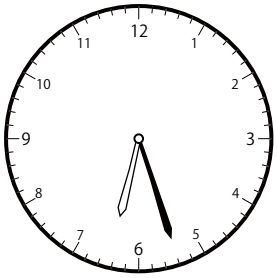

（　　）

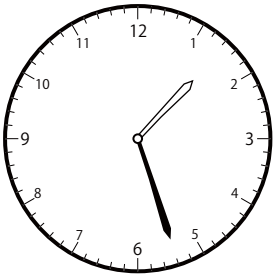

（　　）

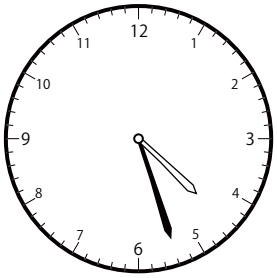

（　　）

○○時１分 単位の時計を見つけよう【E1】

問題と同じ時間の時計を見つけて（　）に○をつけましょう。

① 9時 27分の時計を見つけよう

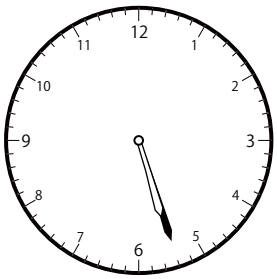

（　　）

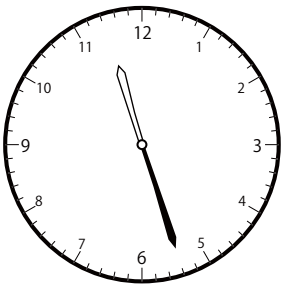

（　　）

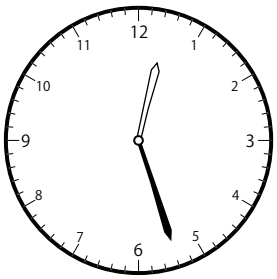

（　　）

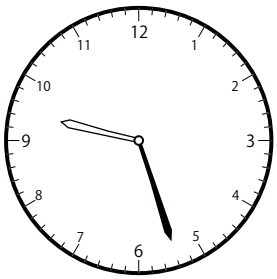

（　　）

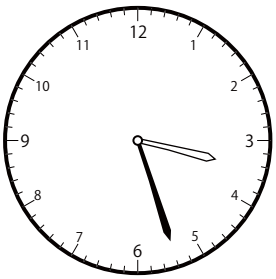

（　　）

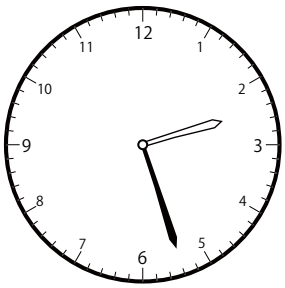

（　　）

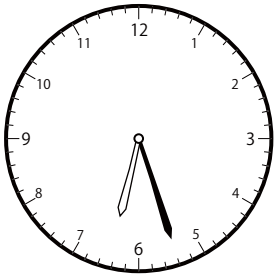

（　　）

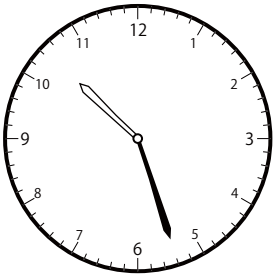

（　　）

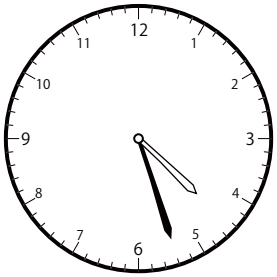

（　　）

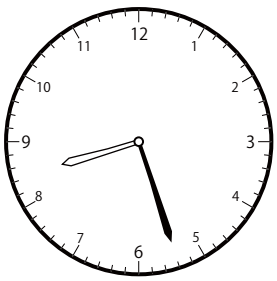

（　　）

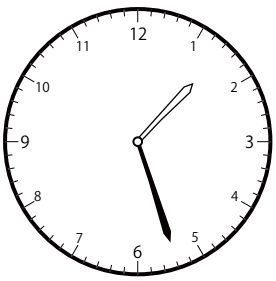

（　　）

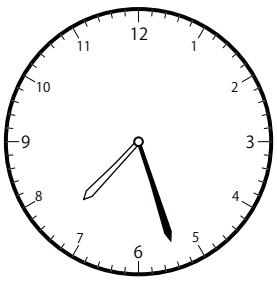

（　　）

○○時１分 単位の時計を見つけよう【E1】

問題と同じ時間の時計を見つけて（　）に○をつけましょう。

① 7時 42分の時計を見つけよう

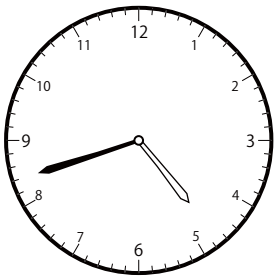

（　　）

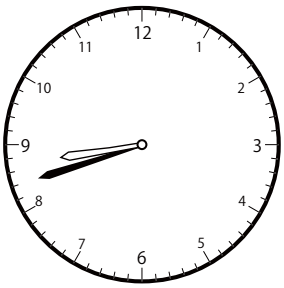

（　　）

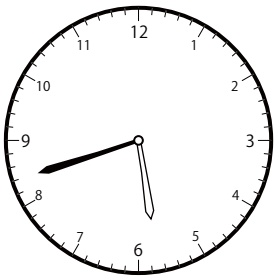

（　　）

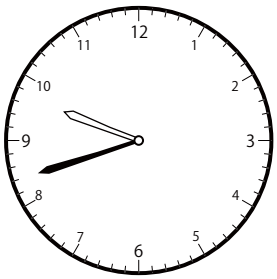

（　　）

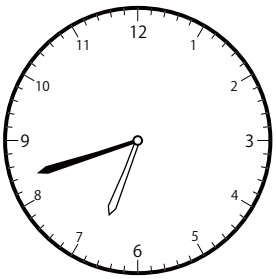

（　　）

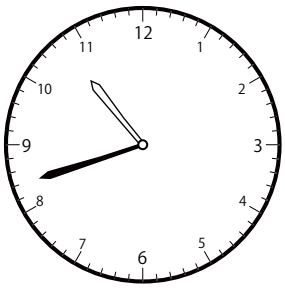

（　　）

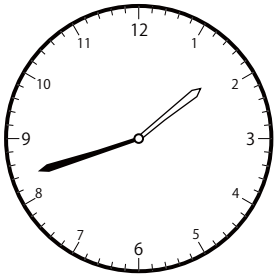

（　　）

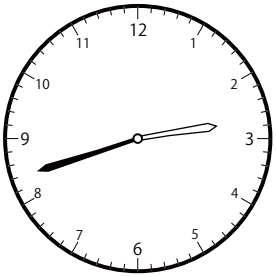

（　　）

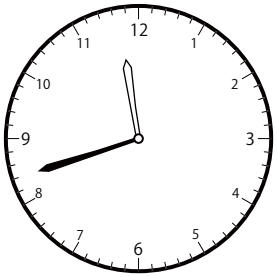

（　　）

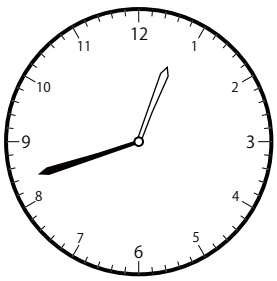

（　　）

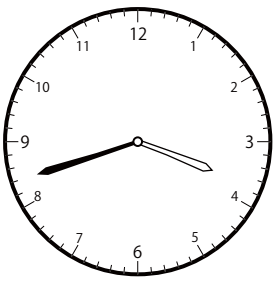

（　　）

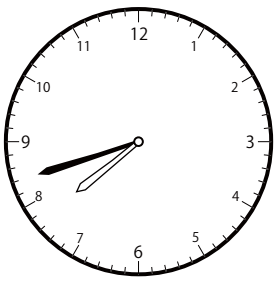

（　　）

○○時１分 単位の時計を見つけよう【E1】

問題と同じ時間の時計を見つけて（　）に○をつけましょう。

① 9時 4分の時計を見つけよう

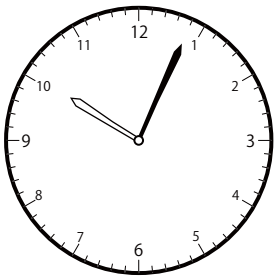

（　　）

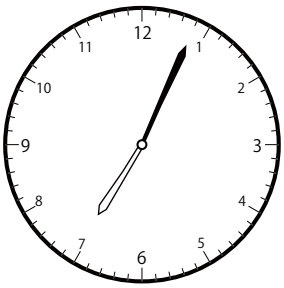

（　　）

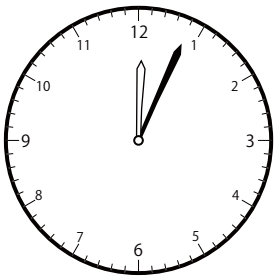

（　　）

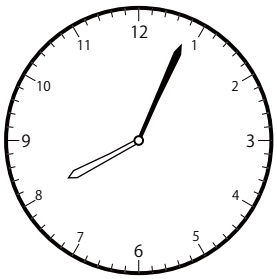

（　　）

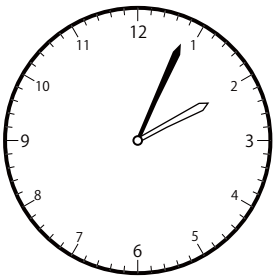

（　　）

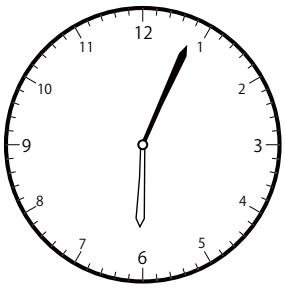

（　　）

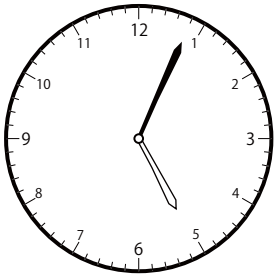

（　　）

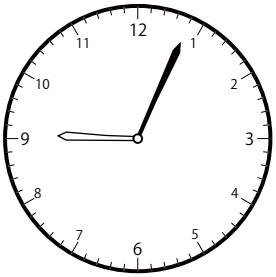

（　　）

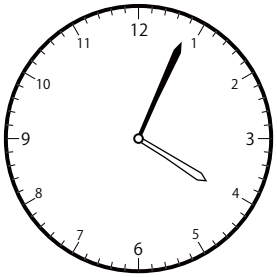

（　　）

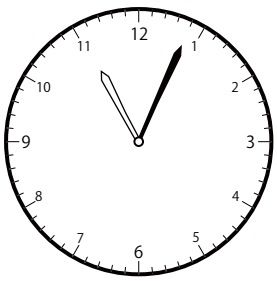

（　　）

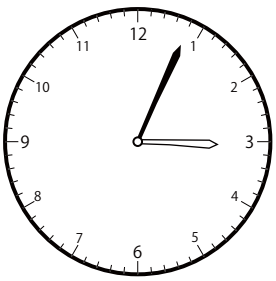

（　　）

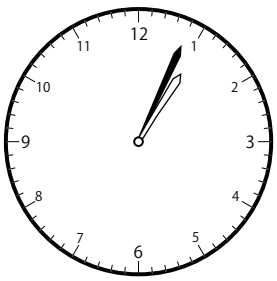

（　　）

○○時１分 単位の時計を見つけよう【E1】

問題と同じ時間の時計を見つけて（　）に○をつけましょう。

① １時 12分の時計を見つけよう

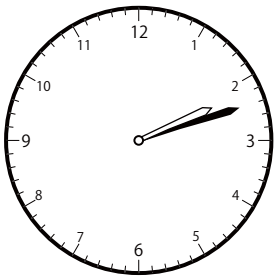

（　　）

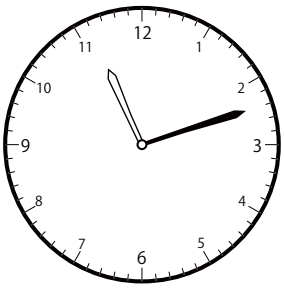

（　　）

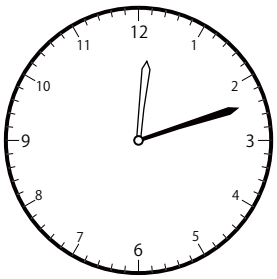

（　　）

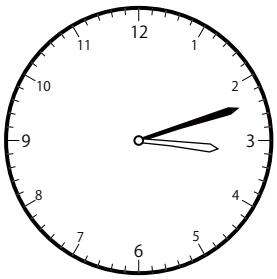

（　　）

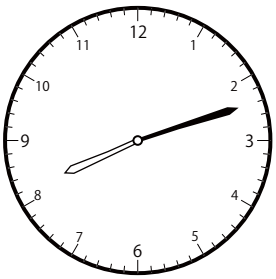

（　　）

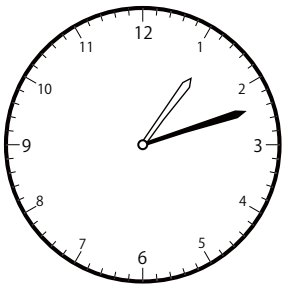

（　　）

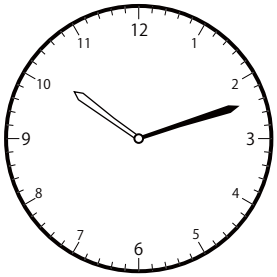

（　　）

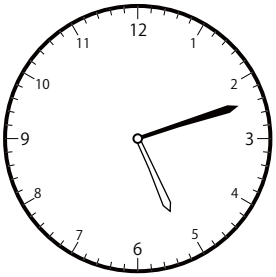

（　　）

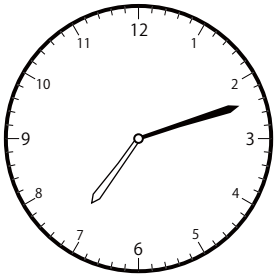

（　　）

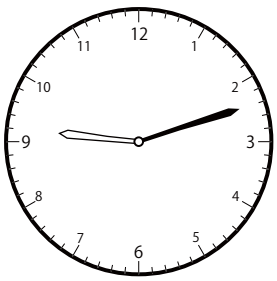

（　　）

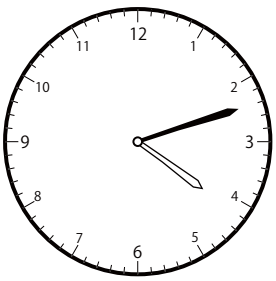

（　　）

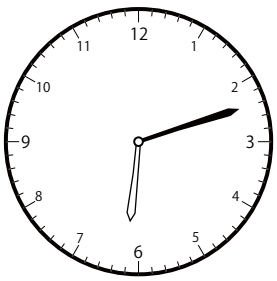

（　　）

○○時１分 単位の時計を見つけよう【E1】

問題と同じ時間の時計を見つけて（　）に○をつけましょう。

① 6時 33分の時計を見つけよう

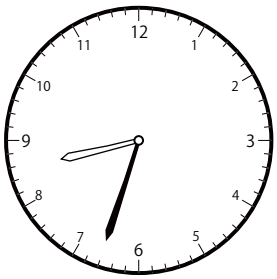

（　　）

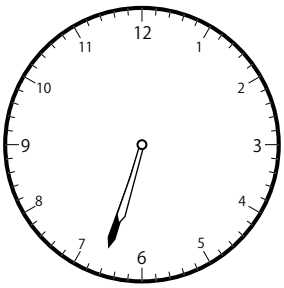

（　　）

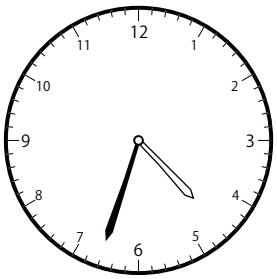

（　　）

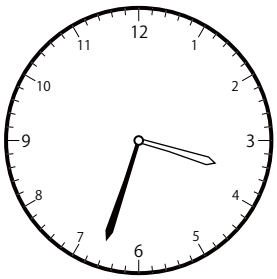

（　　）

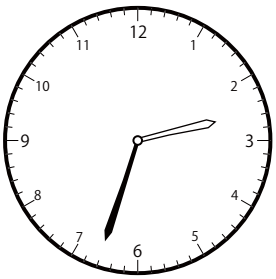

（　　）

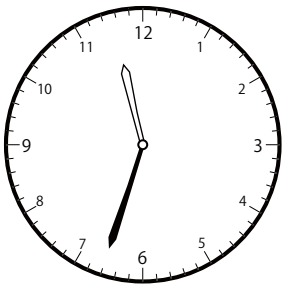

（　　）

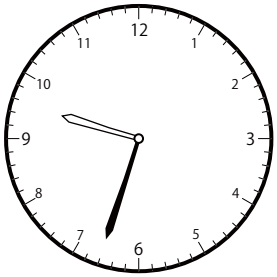

（　　）

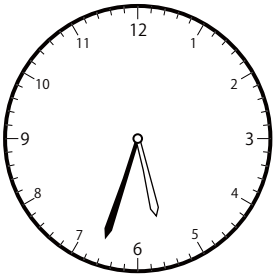

（　　）

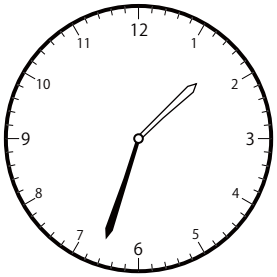

（　　）

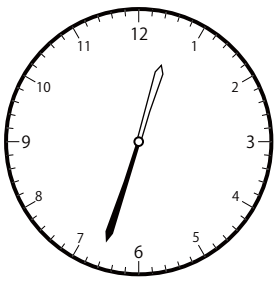

（　　）

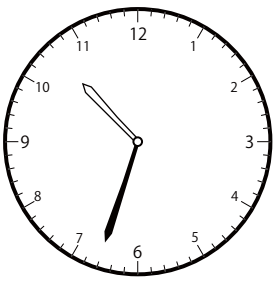

（　　）

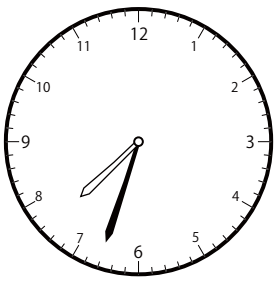

（　　）

○○時１分 単位の時計を見つけよう【E1】

問題と同じ時間の時計を見つけて（　）に○をつけましょう。

① 5時 37分の時計を見つけよう

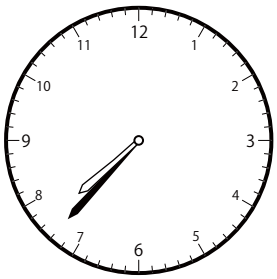

（　　）

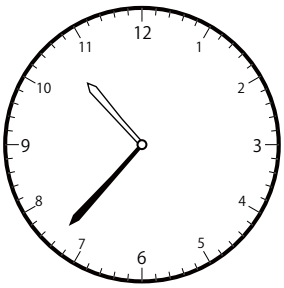

（　　）

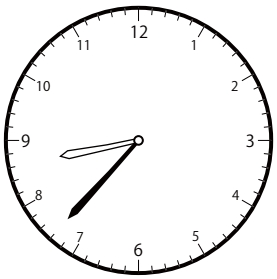

（　　）

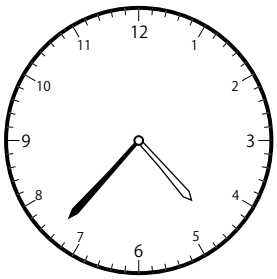

（　　）

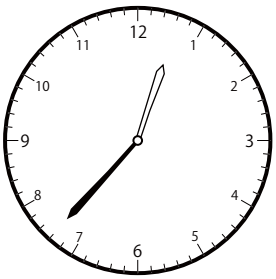

（　　）

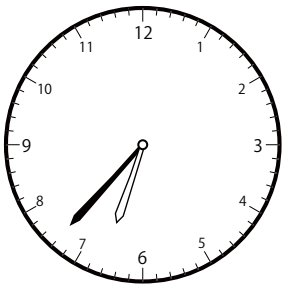

（　　）

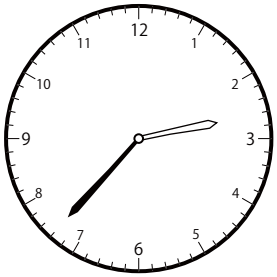

（　　）

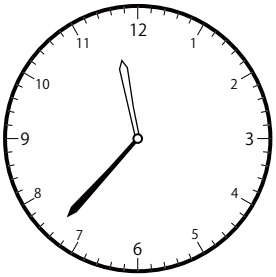

（　　）

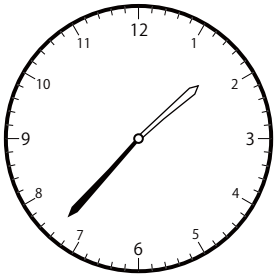

（　　）

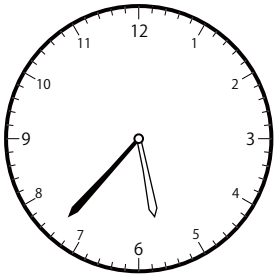

（　　）

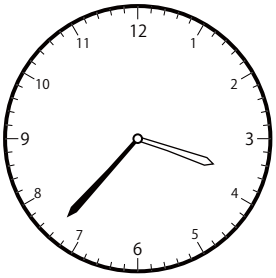

（　　）

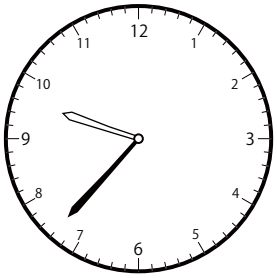

（　　）

○○時１分 単位の時計を見つけよう【E1】

問題と同じ時間の時計を見つけて（　）に○をつけましょう。

① 10時 17分の時計を見つけよう

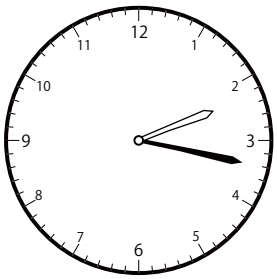

（　　）

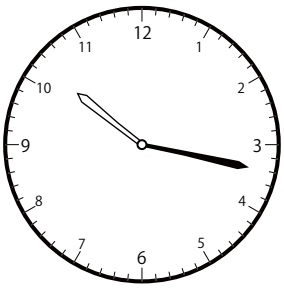

（　　）

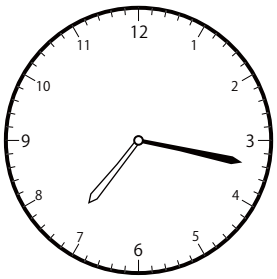

（　　）

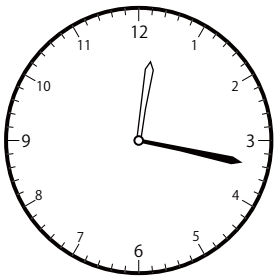

（　　）

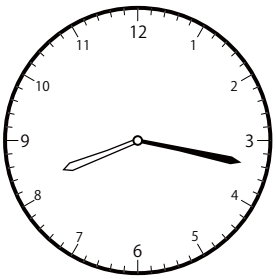

（　　）

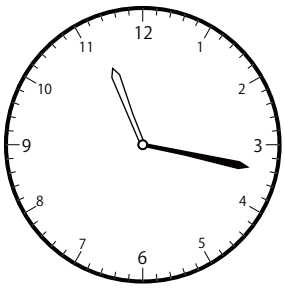

（　　）

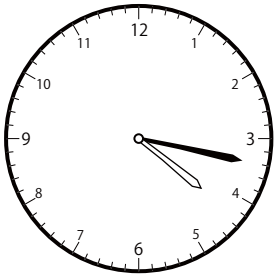

（　　）

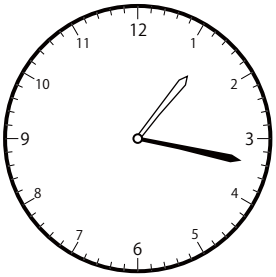

（　　）

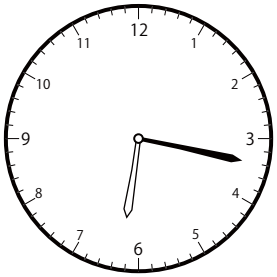

（　　）

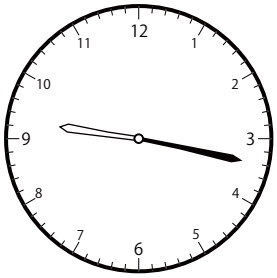

（　　）

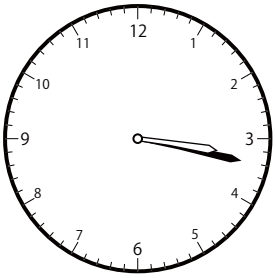

（　　）

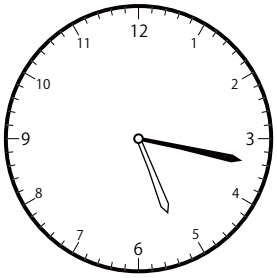

（　　）

○○時１分 単位の時計を見つけよう【E1】

問題と同じ時間の時計を見つけて（　）に○をつけましょう。

① 5時 50分の時計を見つけよう

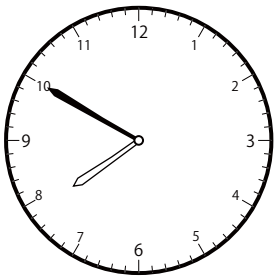

（　　）

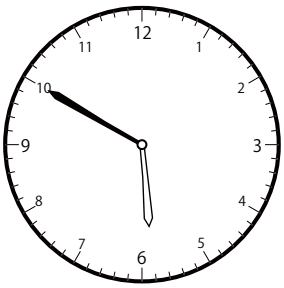

（　　）

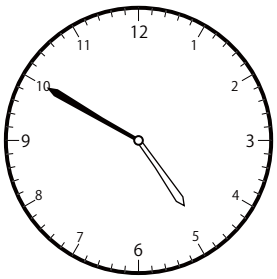

（　　）

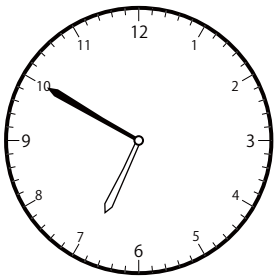

（　　）

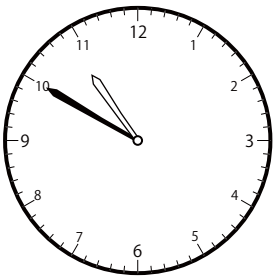

（　　）

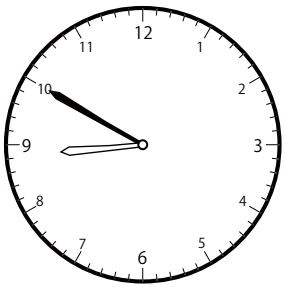

（　　）

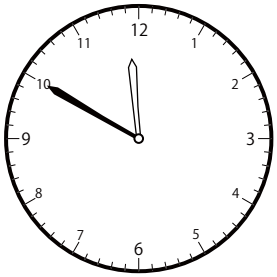

（　　）

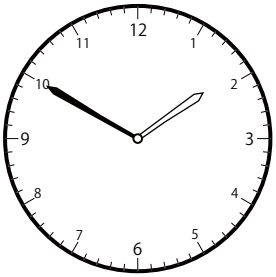

（　　）

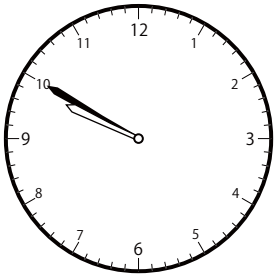

（　　）

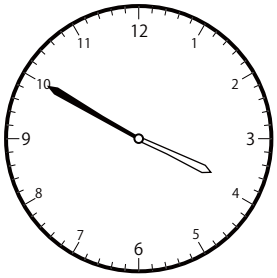

（　　）

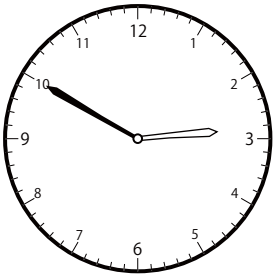

（　　）

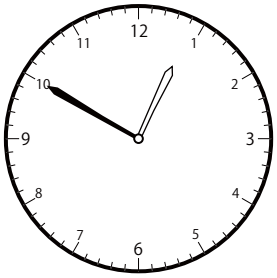

（　　）

○○時１分 単位の時計を見つけよう【E1】

問題と同じ時間の時計を見つけて（　）に○をつけましょう。

① 5時 35分の時計を見つけよう

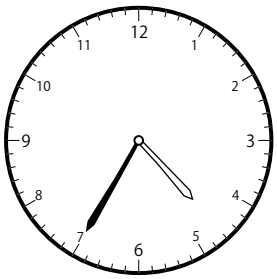

（　　）

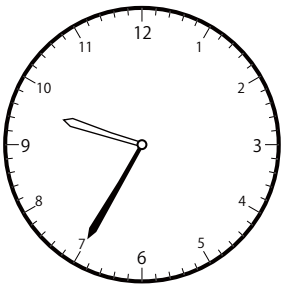

（　　）

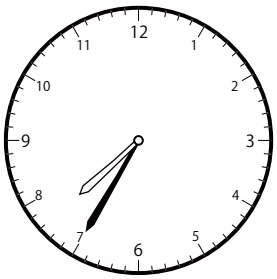

（　　）

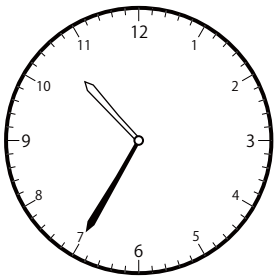

（　　）

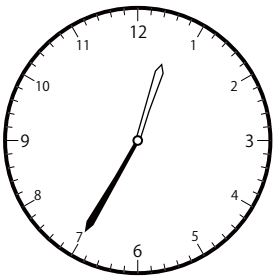

（　　）

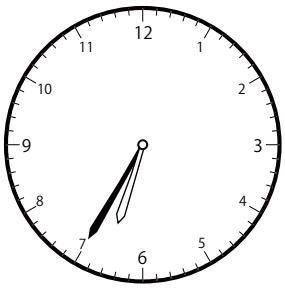

（　　）

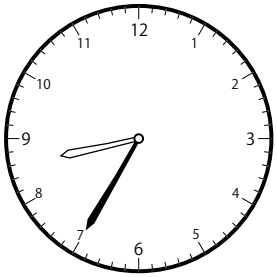

（　　）

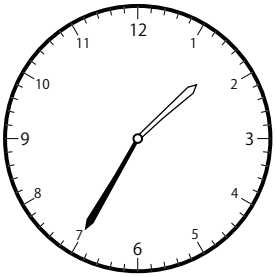

（　　）

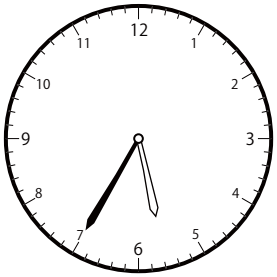

（　　）

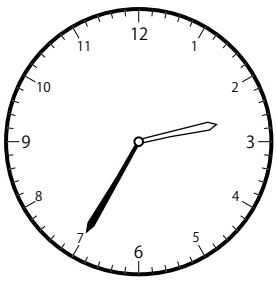

（　　）

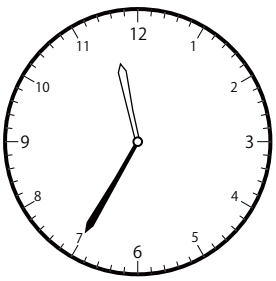

（　　）

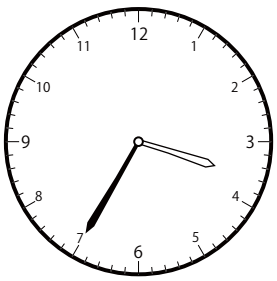

（　　）

○○時１分 単位の時計を見つけよう【E1】

問題と同じ時間の時計を見つけて（　）に○をつけましょう。

① １時 49 分の時計を見つけよう

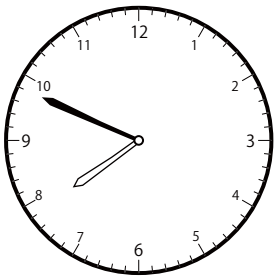

（　　）

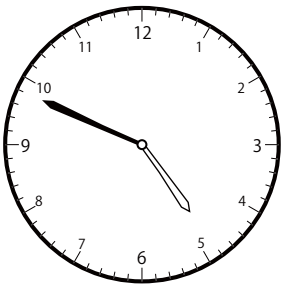

（　　）

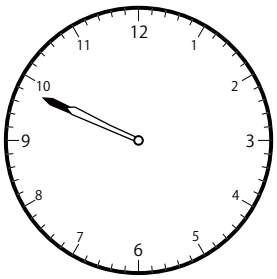

（　　）

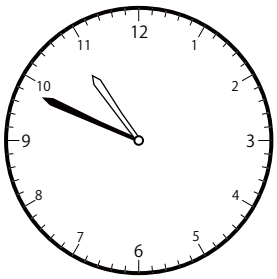

（　　）

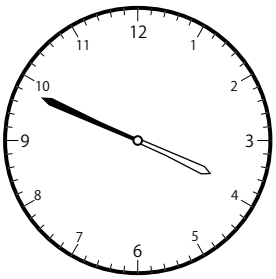

（　　）

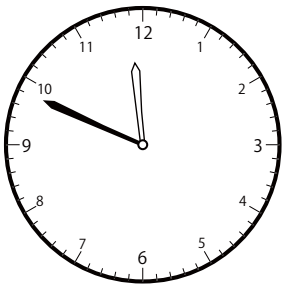

（　　）

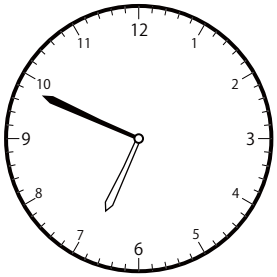

（　　）

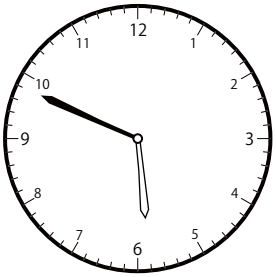

（　　）

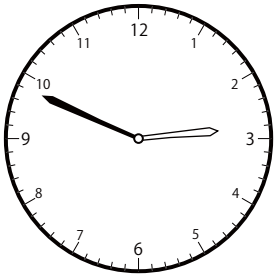

（　　）

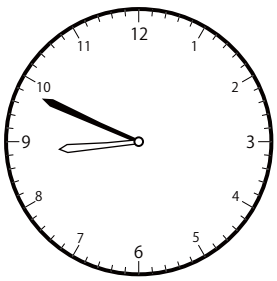

（　　）

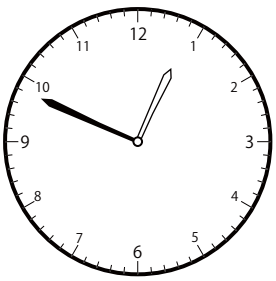

（　　）

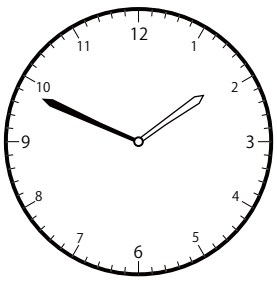

（　　）

○○時１分 単位の時計を見つけよう【E1】

問題と同じ時間の時計を見つけて（　）に○をつけましょう。

① 5時 25分の時計を見つけよう

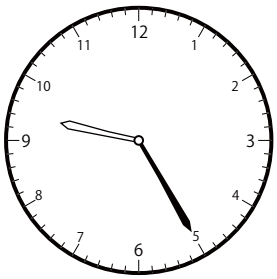

（　　）

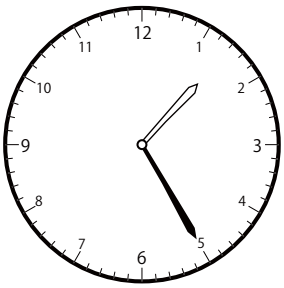

（　　）

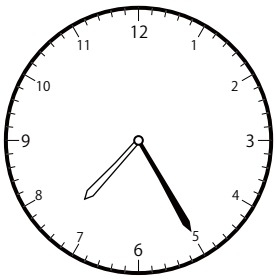

（　　）

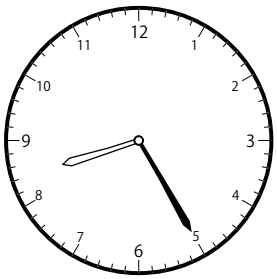

（　　）

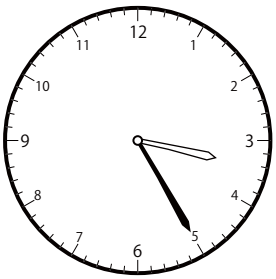

（　　）

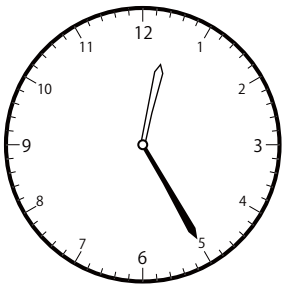

（　　）

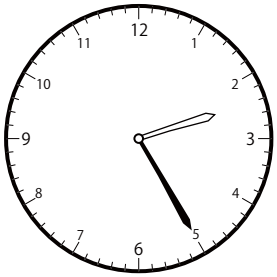

（　　）

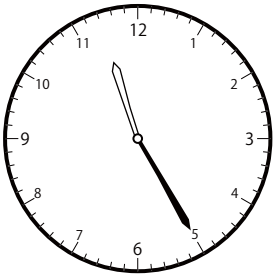

（　　）

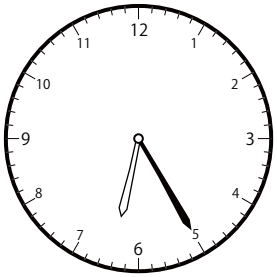

（　　）

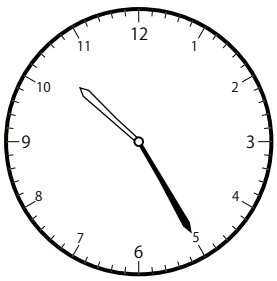

（　　）

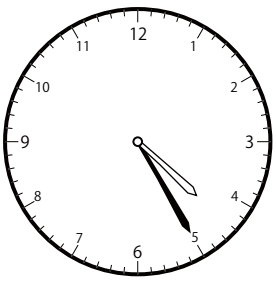

（　　）

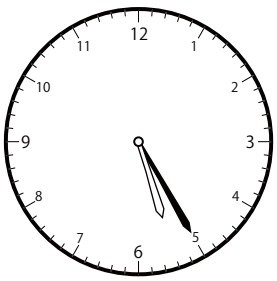

（　　）

○○時１分 単位の時計を見つけよう【E1】

問題と同じ時間の時計を見つけて（　）に○をつけましょう。

① 7時54分の時計を見つけよう

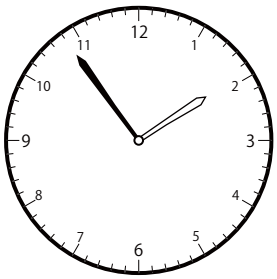

（　　）

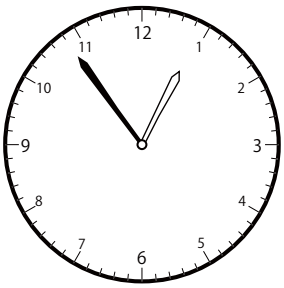

（　　）

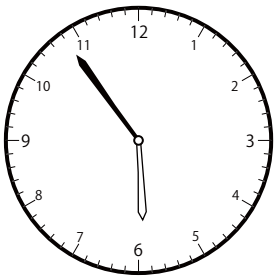

（　　）

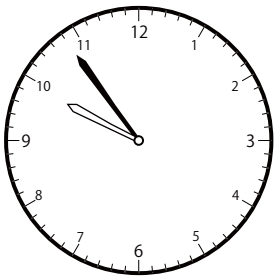

（　　）

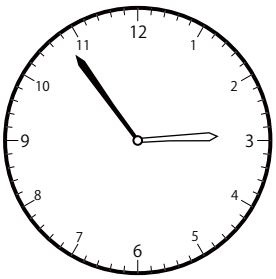

（　　）

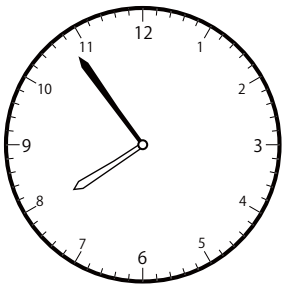

（　　）

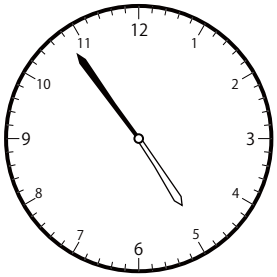

（　　）

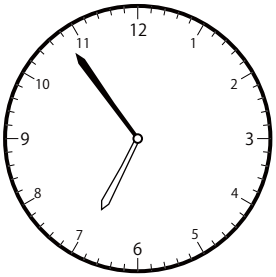

（　　）

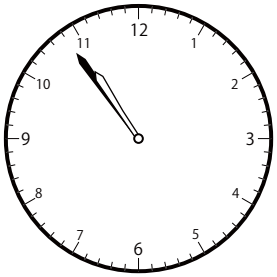

（　　）

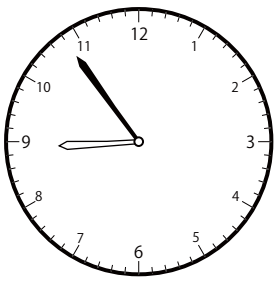

（　　）

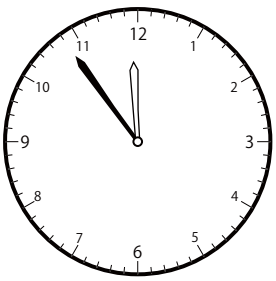

（　　）

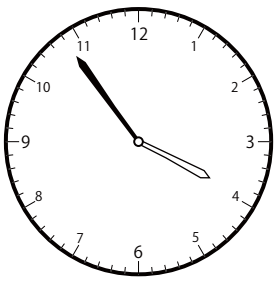

（　　）

○○時１分 単位の時計を見つけよう【E1】

問題と同じ時間の時計を見つけて（　）に○をつけましょう。

① 2時 17分の時計を見つけよう

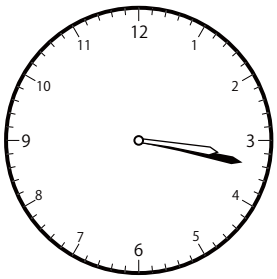

（　　）

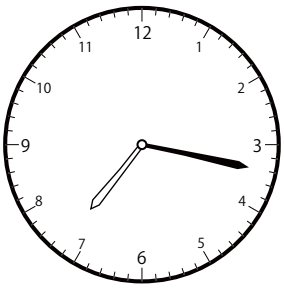

（　　）

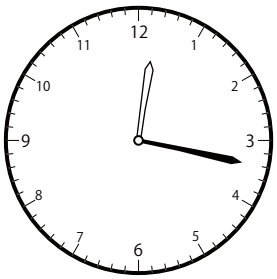

（　　）

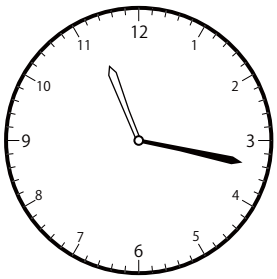

（　　）

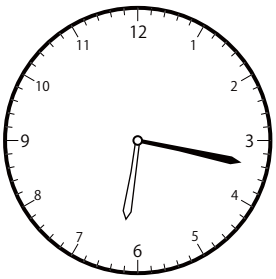

（　　）

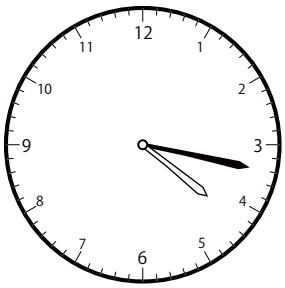

（　　）

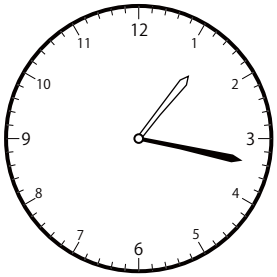

（　　）

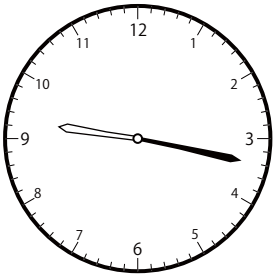

（　　）

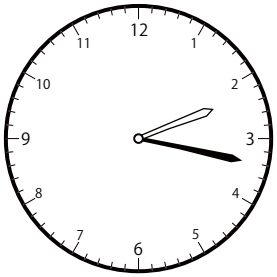

（　　）

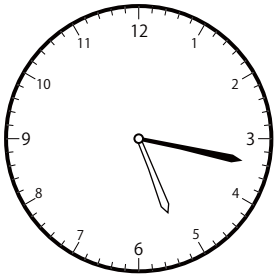

（　　）

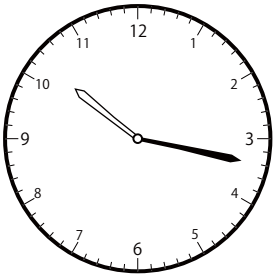

（　　）

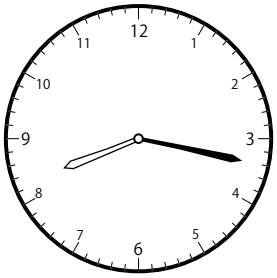

（　　）

○○時１分 単位の時計を見つけよう【E1】

問題と同じ時間の時計を見つけて（　）に○をつけましょう。

① 5時51分の時計を見つけよう

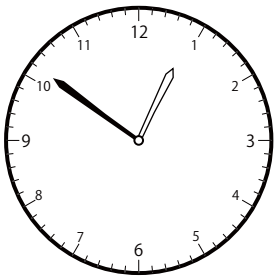

（　　）

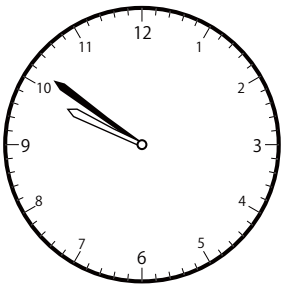

（　　）

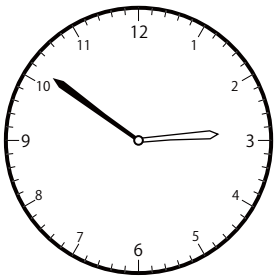

（　　）

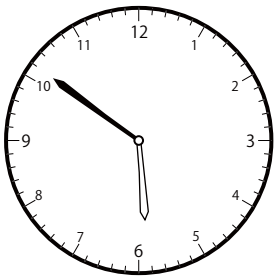

（　　）

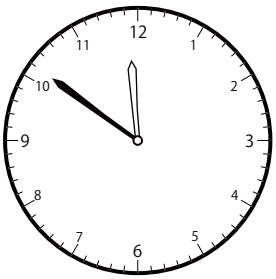

（　　）

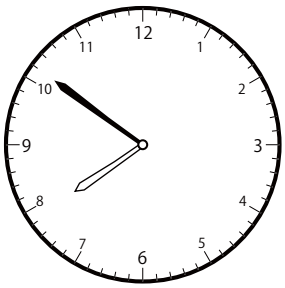

（　　）

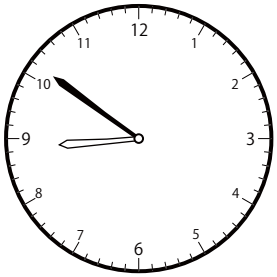

（　　）

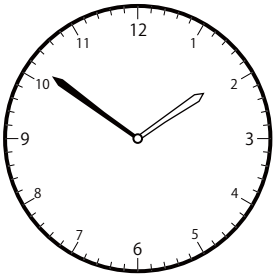

（　　）

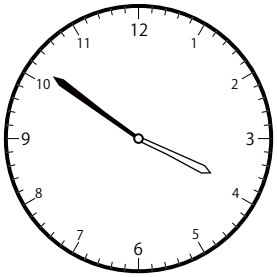

（　　）

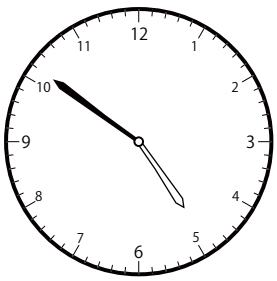

（　　）

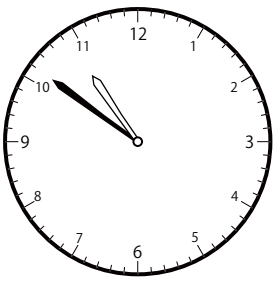

（　　）

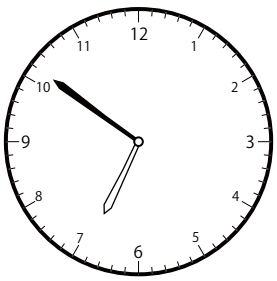

（　　）

○○時１分 単位の時計を見つけよう【E1】

問題と同じ時間の時計を見つけて（　）に○をつけましょう。

① 12時 56分の時計を見つけよう

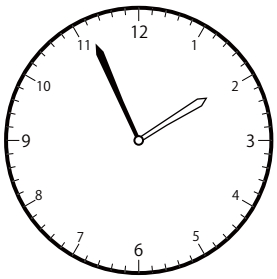

（　　）

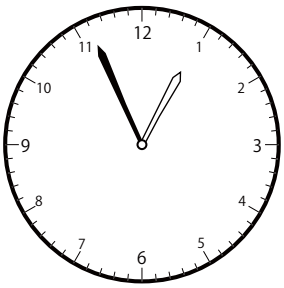

（　　）

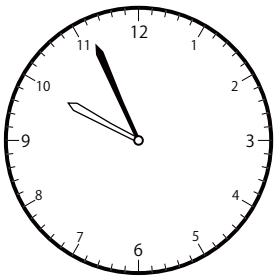

（　　）

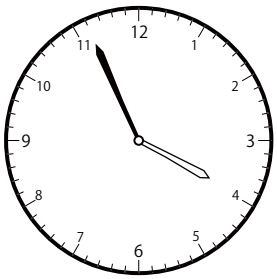

（　　）

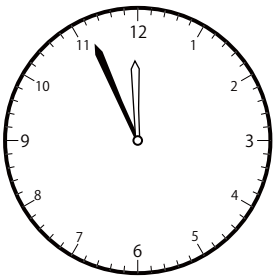

（　　）

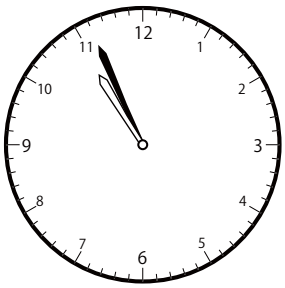

（　　）

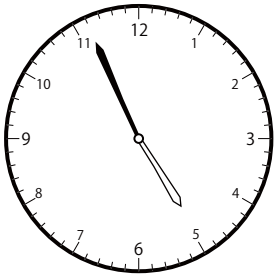

（　　）

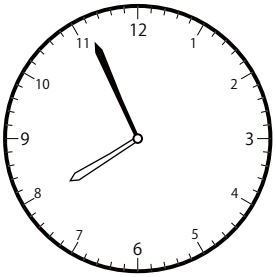

（　　）

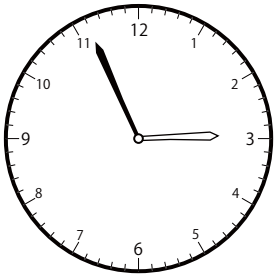

（　　）

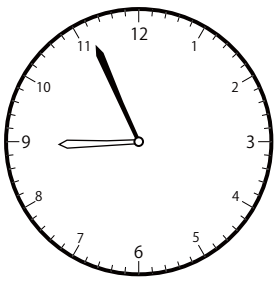

（　　）

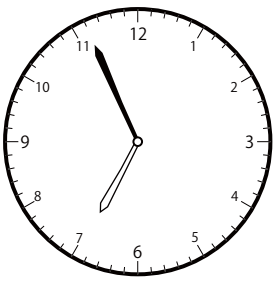

（　　）

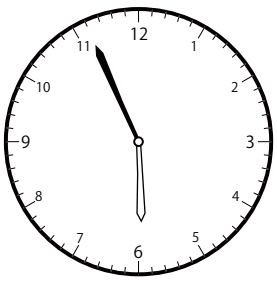

（　　）

○○時１分 単位の時計を見つけよう【E1】

問題と同じ時間の時計を見つけて（　）に○をつけましょう。

① 3時 32分の時計を見つけよう

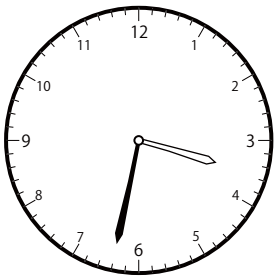

（　　）

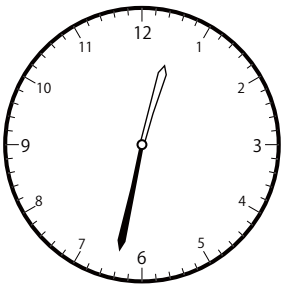

（　　）

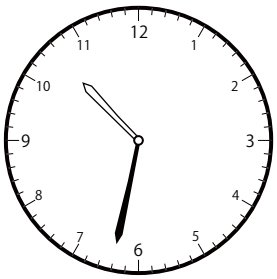

（　　）

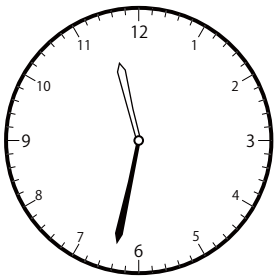

（　　）

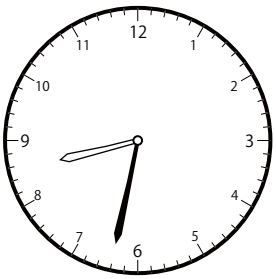

（　　）

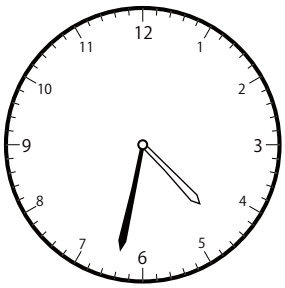

（　　）

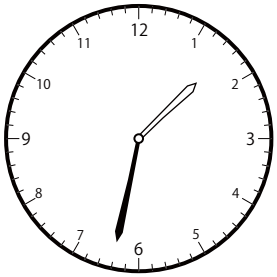

（　　）

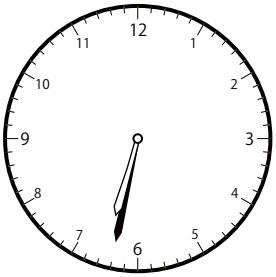

（　　）

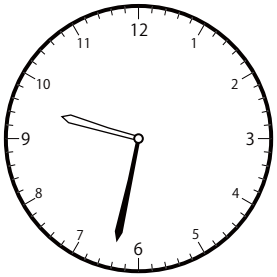

（　　）

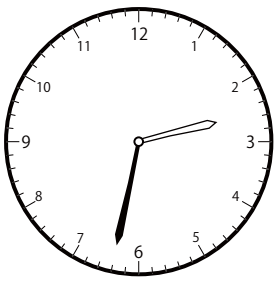

（　　）

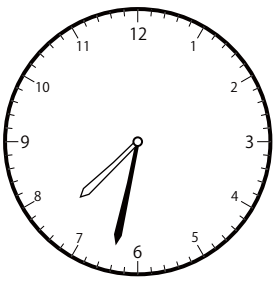

（　　）

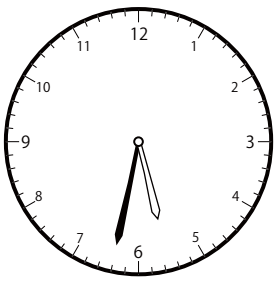

（　　）

○○時１分 単位の時計を見つけよう【E1】

問題と同じ時間の時計を見つけて（　）に○をつけましょう。

① 9時 5分の時計を見つけよう

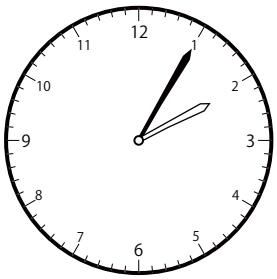

（　　）

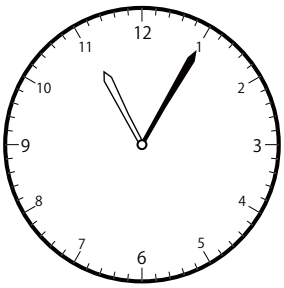

（　　）

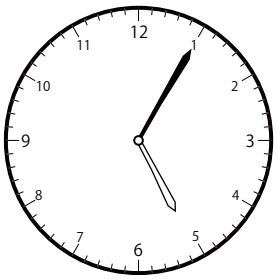

（　　）

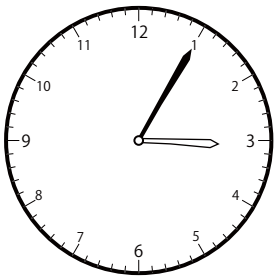

（　　）

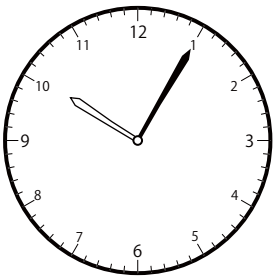

（　　）

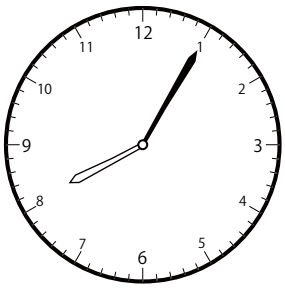

（　　）

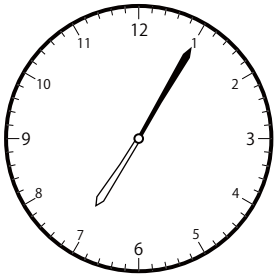

（　　）

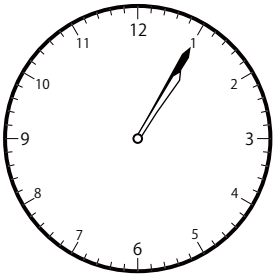

（　　）

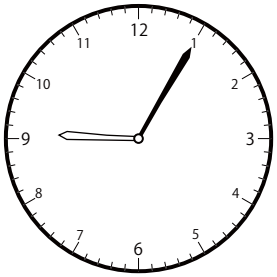

（　　）

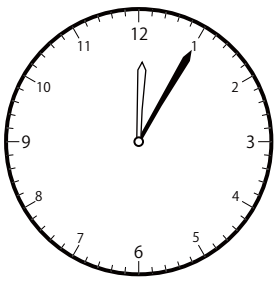

（　　）

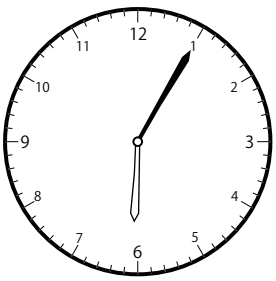

（　　）

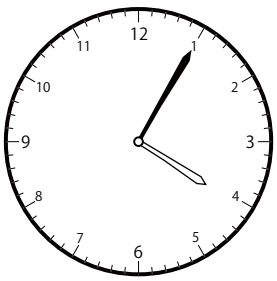

（　　）

○○時１分 単位の時計を見つけよう【E1】

問題と同じ時間の時計を見つけて（　）に○をつけましょう。

① 8時31分の時計を見つけよう

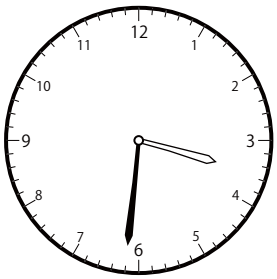

（　　）

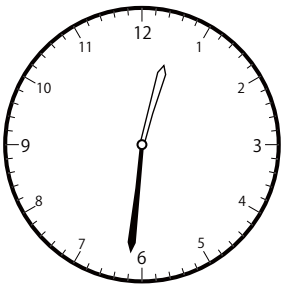

（　　）

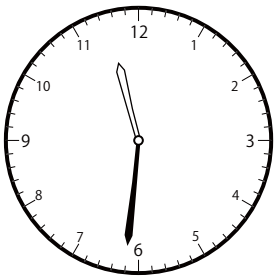

（　　）

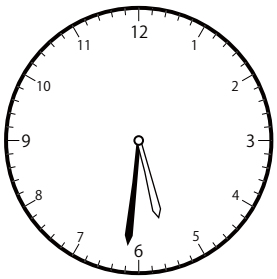

（　　）

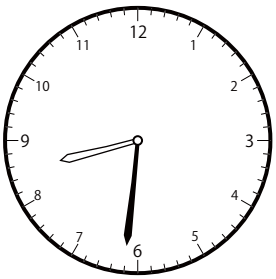

（　　）

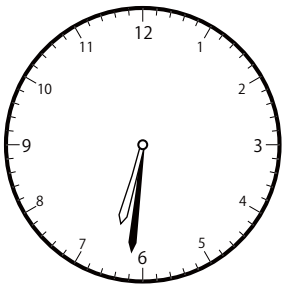

（　　）

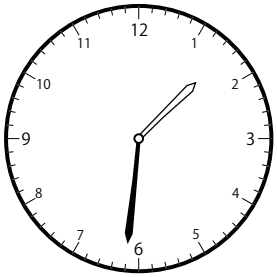

（　　）

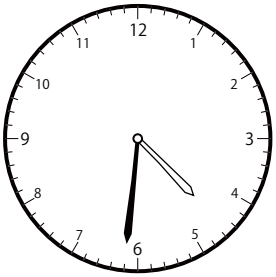

（　　）

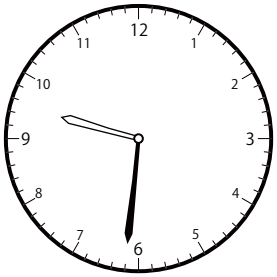

（　　）

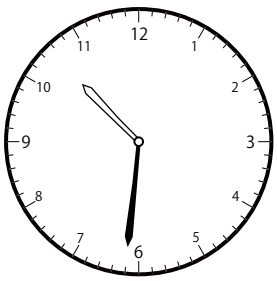

（　　）

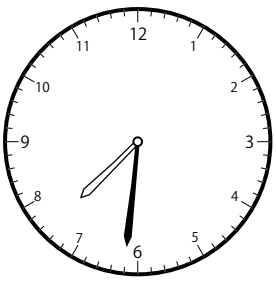

（　　）

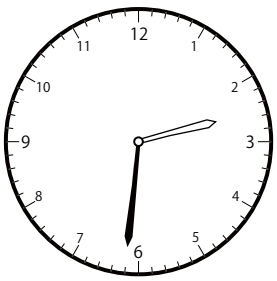

（　　）

○○時１分 単位の時計を見つけよう【E1】

問題と同じ時間の時計を見つけて（　）に○をつけましょう。

① 10時 32分の時計を見つけよう

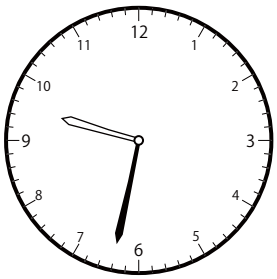

（　　）

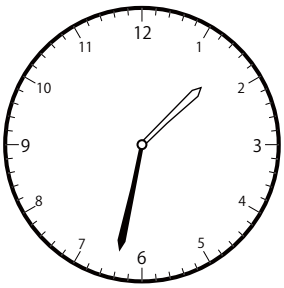

（　　）

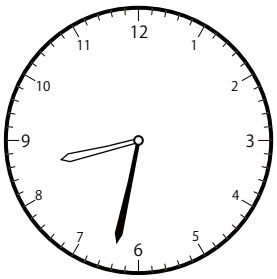

（　　）

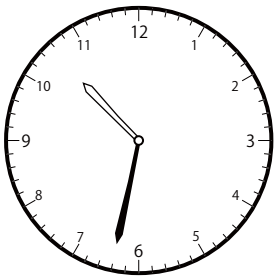

（　　）

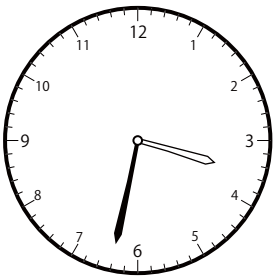

（　　）

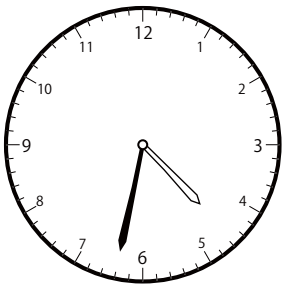

（　　）

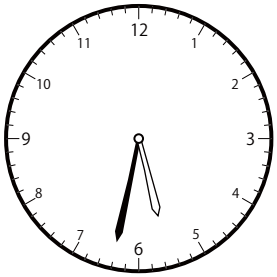

（　　）

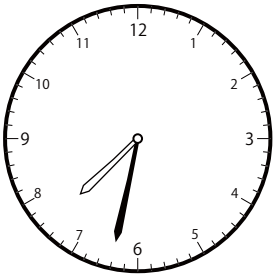

（　　）

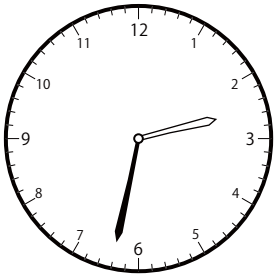

（　　）

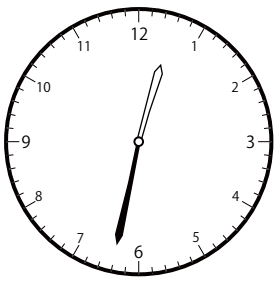

（　　）

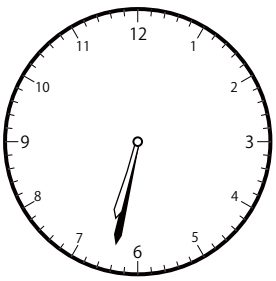

（　　）

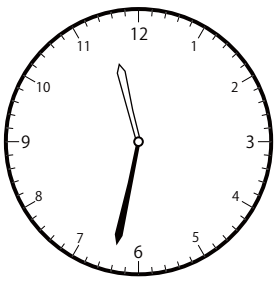

（　　）

○○時１分 単位の時計を見つけよう【E1】

問題と同じ時間の時計を見つけて（　）に○をつけましょう。

① 3時 26分の時計を見つけよう

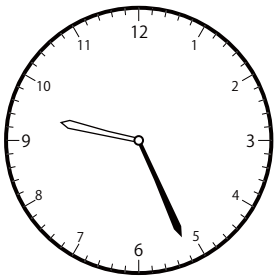

（　　）

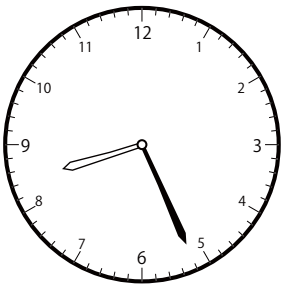

（　　）

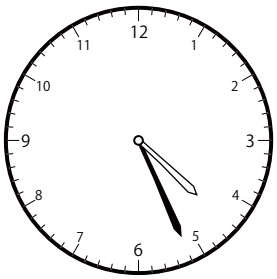

（　　）

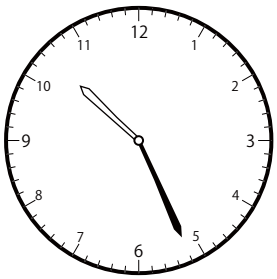

（　　）

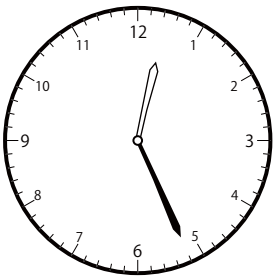

（　　）

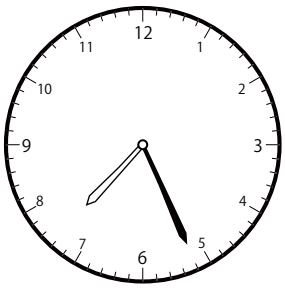

（　　）

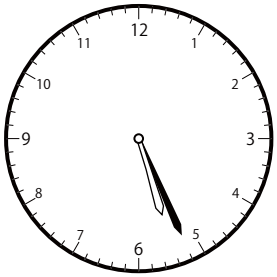

（　　）

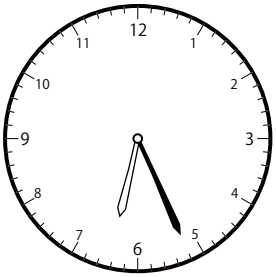

（　　）

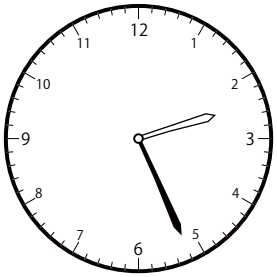

（　　）

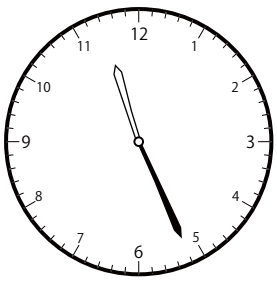

（　　）

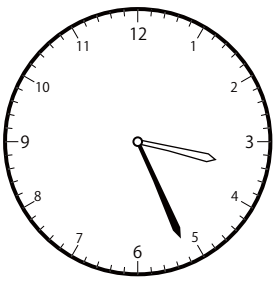

（　　）

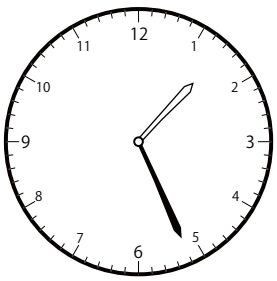

（　　）

○○時１分 単位の時計を見つけよう【E1】

問題と同じ時間の時計を見つけて（　）に○をつけましょう。

① 11時 37分の時計を見つけよう

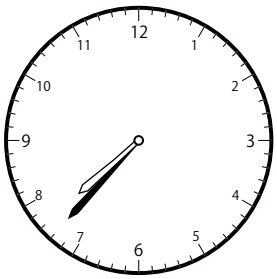

（　　）

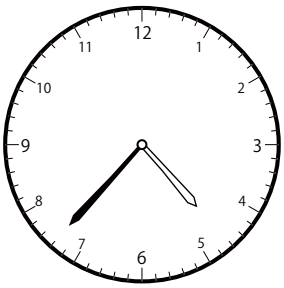

（　　）

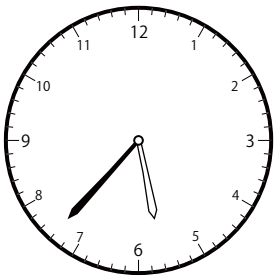

（　　）

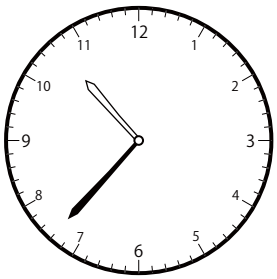

（　　）

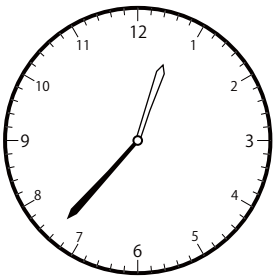

（　　）

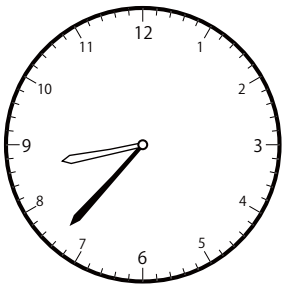

（　　）

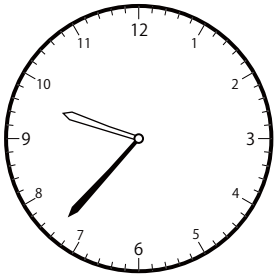

（　　）

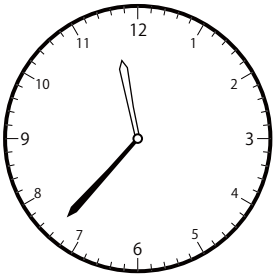

（　　）

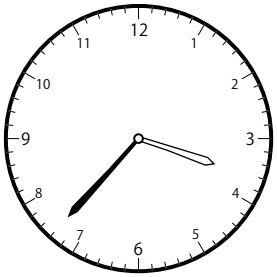

（　　）

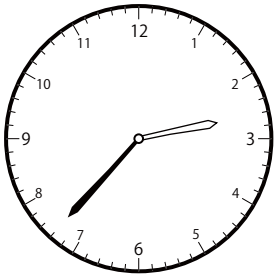

（　　）

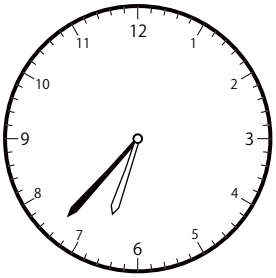

（　　）

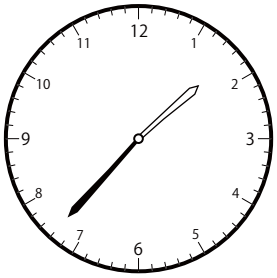

（　　）

○○時１分 単位の時計を見つけよう【E1】

問題と同じ時間の時計を見つけて（　）に○をつけましょう。

① 6時 59分の時計を見つけよう

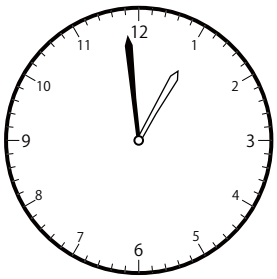

（　　）

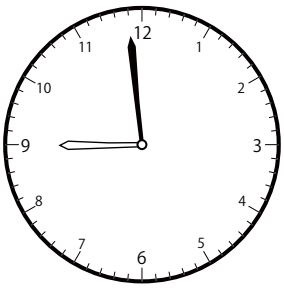

（　　）

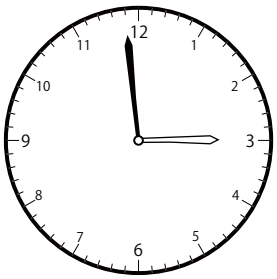

（　　）

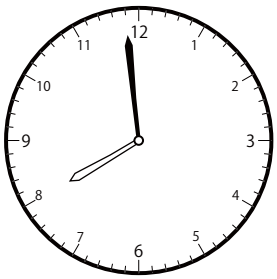

（　　）

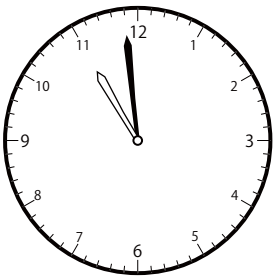

（　　）

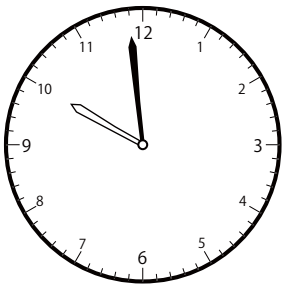

（　　）

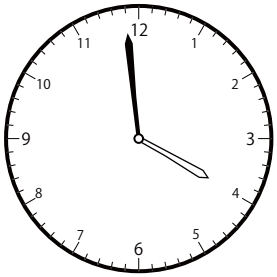

（　　）

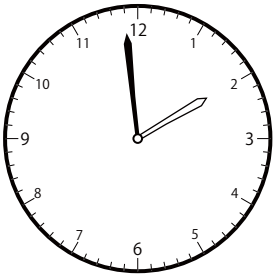

（　　）

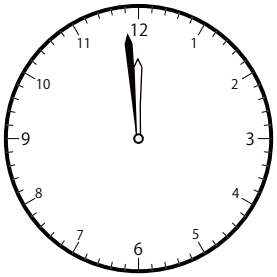

（　　）

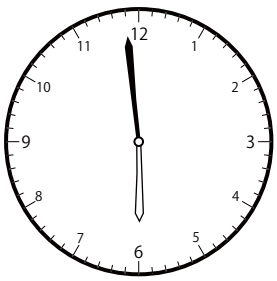

（　　）

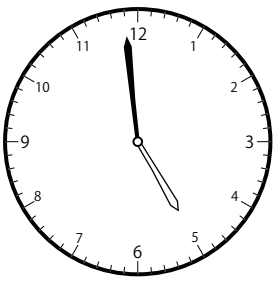

（　　）

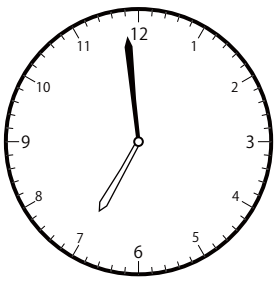

（　　）

○○時１分 単位の時計を見つけよう【E1】

問題と同じ時間の時計を見つけて（　）に○をつけましょう。

① 5時 27分の時計を見つけよう

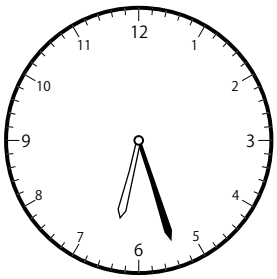

（　　）

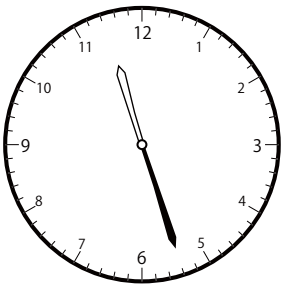

（　　）

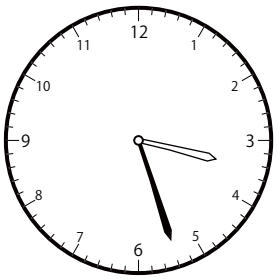

（　　）

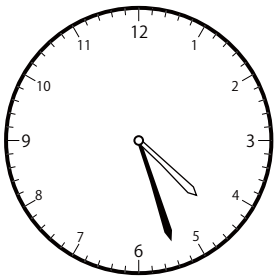

（　　）

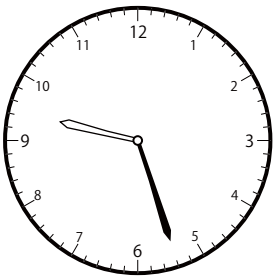

（　　）

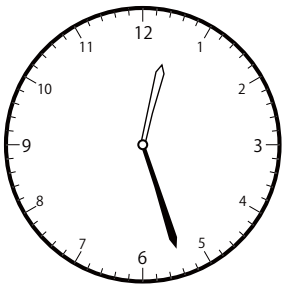

（　　）

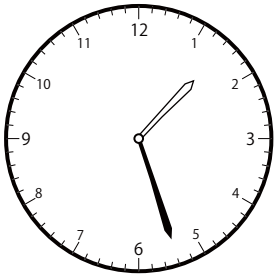

（　　）

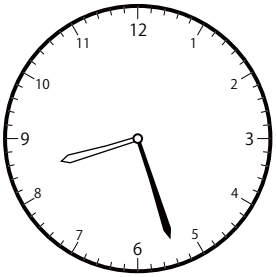

（　　）

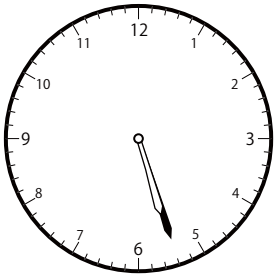

（　　）

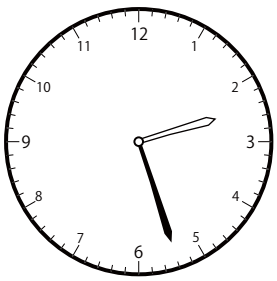

（　　）

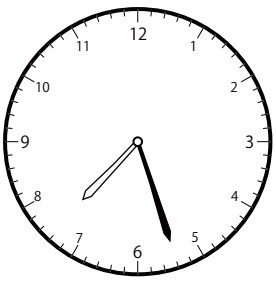

（　　）

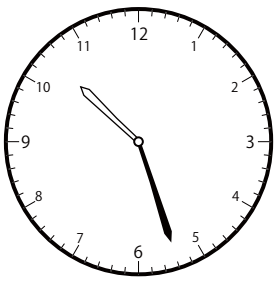

（　　）

○○時１分 単位の時計を見つけよう【E1】

問題と同じ時間の時計を見つけて（　）に○をつけましょう。

① 4時 6分の時計を見つけよう

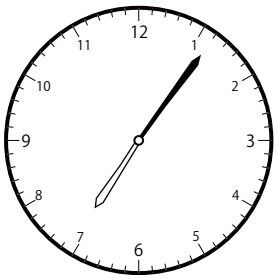

（　　）

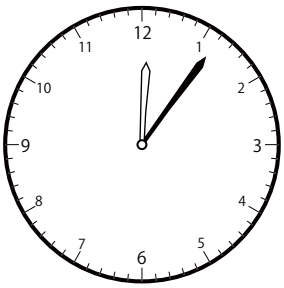

（　　）

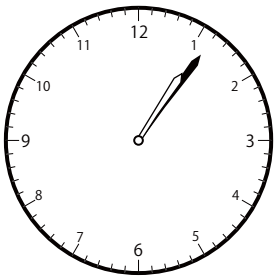

（　　）

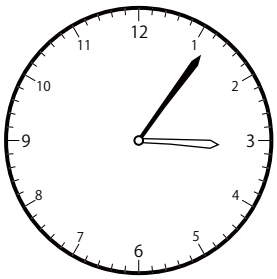

（　　）

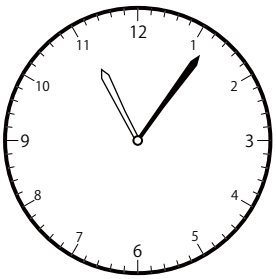

（　　）

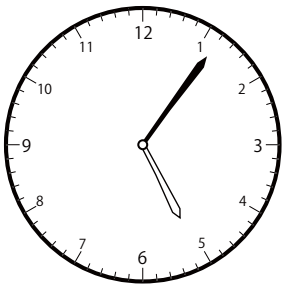

（　　）

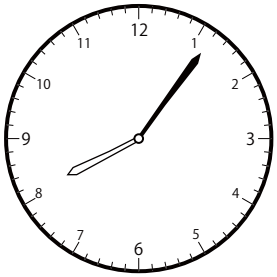

（　　）

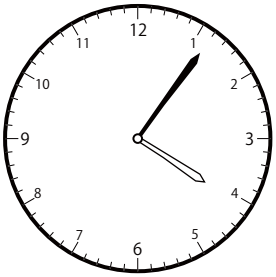

（　　）

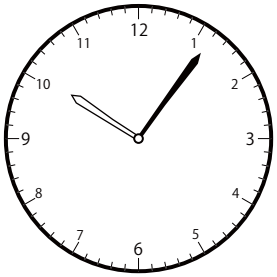

（　　）

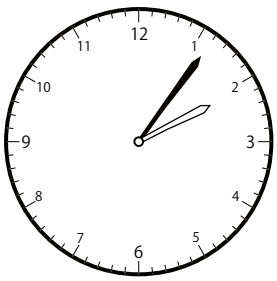

（　　）

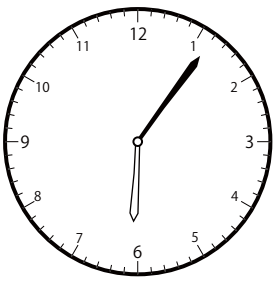

（　　）

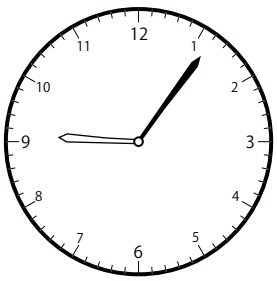

（　　）

○○時１分 単位の時計を見つけよう【E1】

問題と同じ時間の時計を見つけて（　）に○をつけましょう。

① 8時 3分の時計を見つけよう

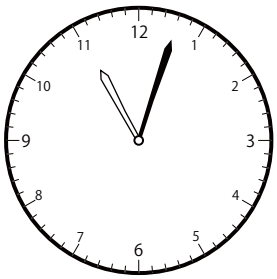

（　　）

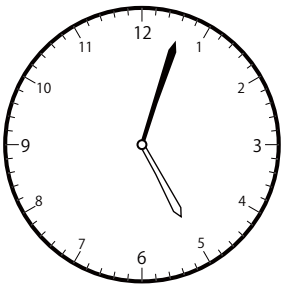

（　　）

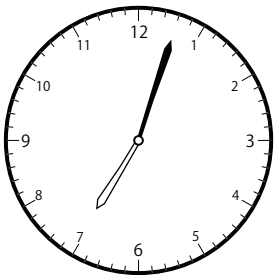

（　　）

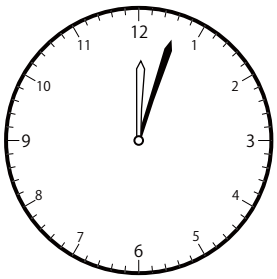

（　　）

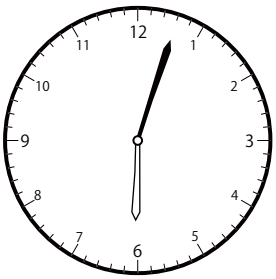

（　　）

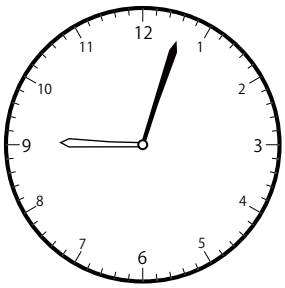

（　　）

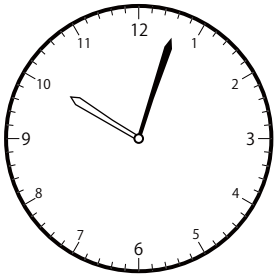

（　　）

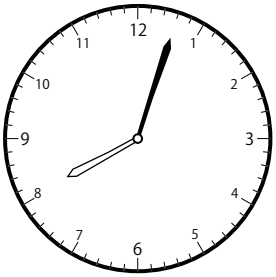

（　　）

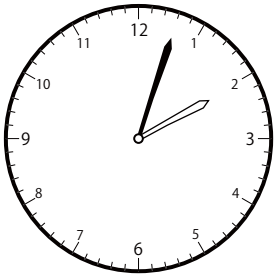

（　　）

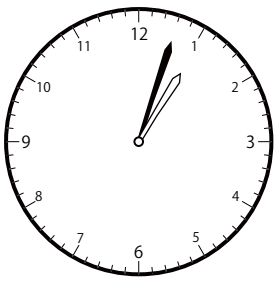

（　　）

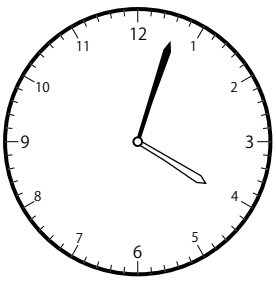

（　　）

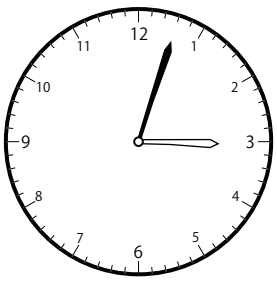

（　　）

○○時１分 単位の時計を見つけよう【E1】

問題と同じ時間の時計を見つけて（　）に○をつけましょう。

① 2時 25分の時計を見つけよう

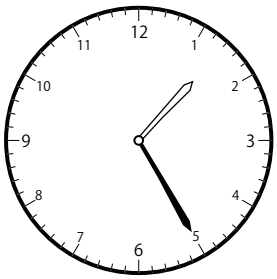

（　　）

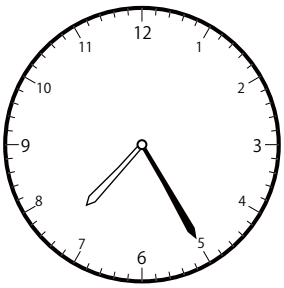

（　　）

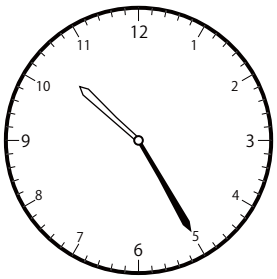

（　　）

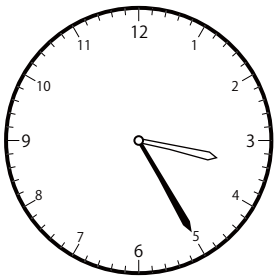

（　　）

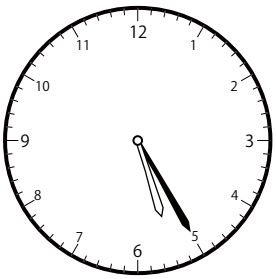

（　　）

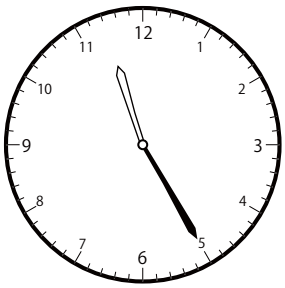

（　　）

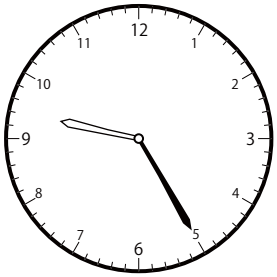

（　　）

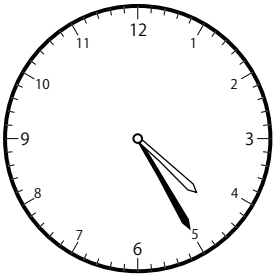

（　　）

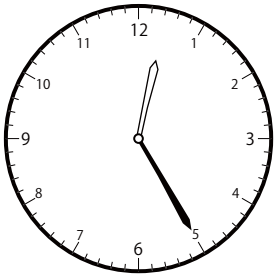

（　　）

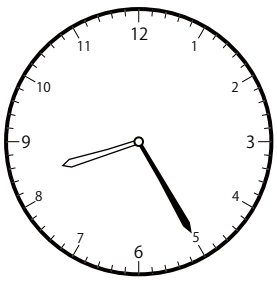

（　　）

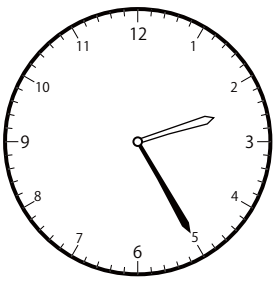

（　　）

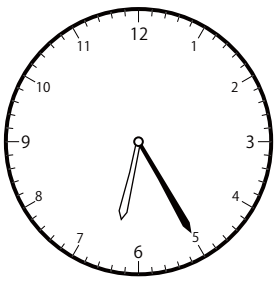

（　　）

○○時１分 単位の時計を見つけよう【E1】

問題と同じ時間の時計を見つけて（　）に○をつけましょう。

① 4時 28分の時計を見つけよう

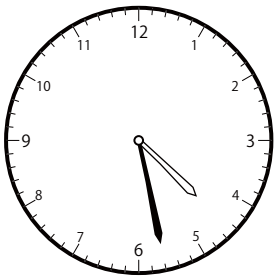

（　　）

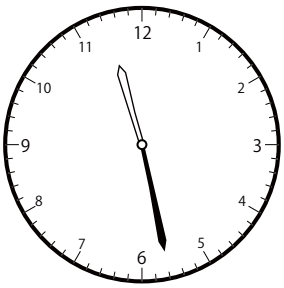

（　　）

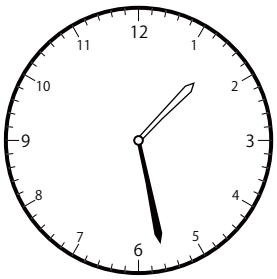

（　　）

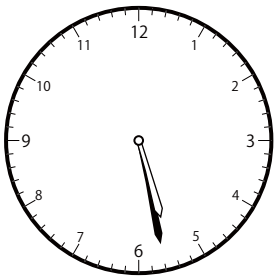

（　　）

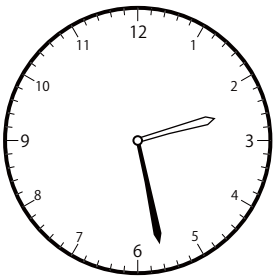

（　　）

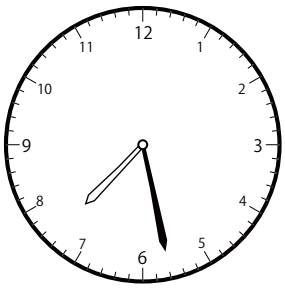

（　　）

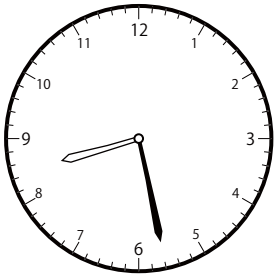

（　　）

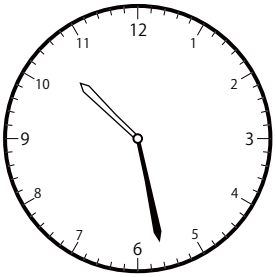

（　　）

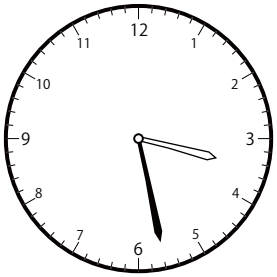

（　　）

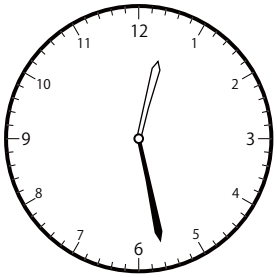

（　　）

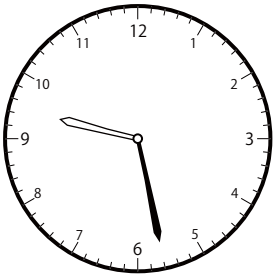

（　　）

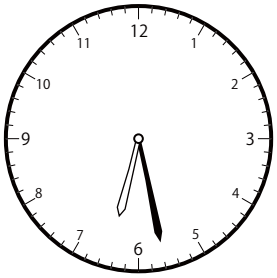

（　　）

○○時１分 単位の時計を見つけよう【E1】

問題と同じ時間の時計を見つけて（　）に○をつけましょう。

① 10時 13分の時計を見つけよう

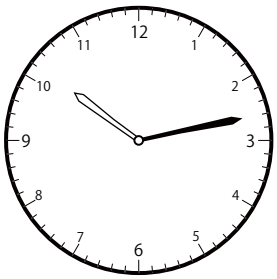

（　　）

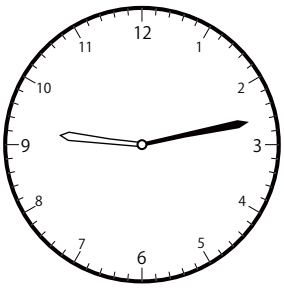

（　　）

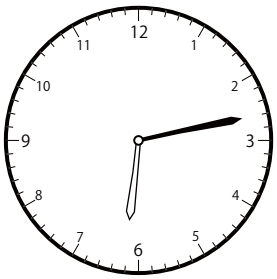

（　　）

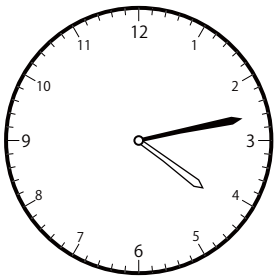

（　　）

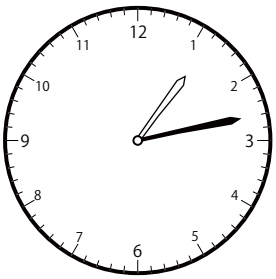

（　　）

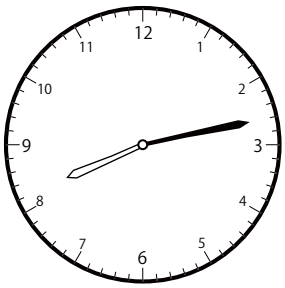

（　　）

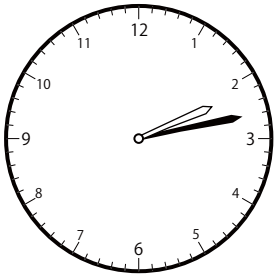

（　　）

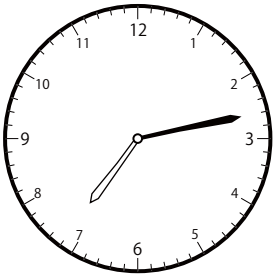

（　　）

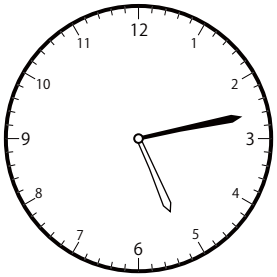

（　　）

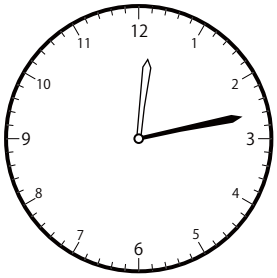

（　　）

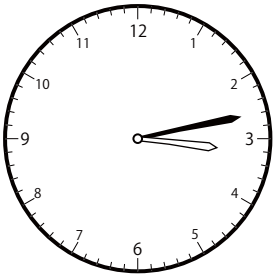

（　　）

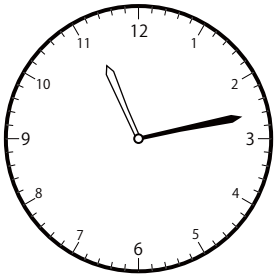

（　　）

○○時１分 単位の時計を見つけよう【E1】

問題と同じ時間の時計を見つけて（　）に○をつけましょう。

① 9時39分の時計を見つけよう

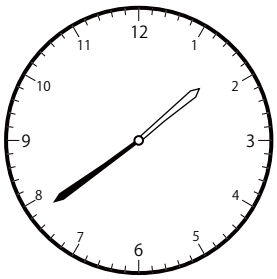

（　　）

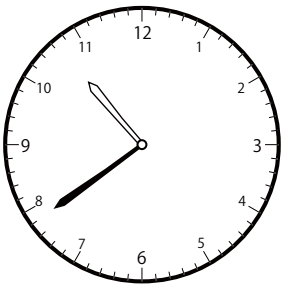

（　　）

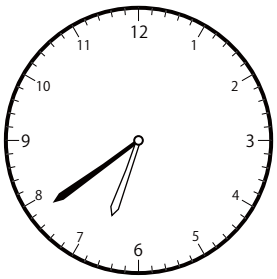

（　　）

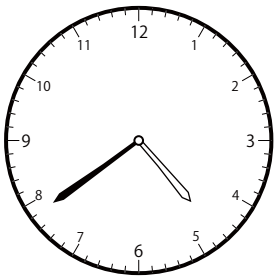

（　　）

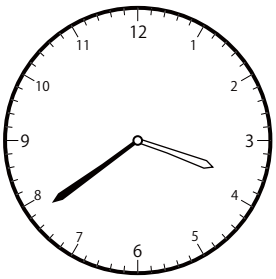

（　　）

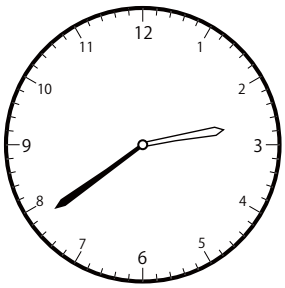

（　　）

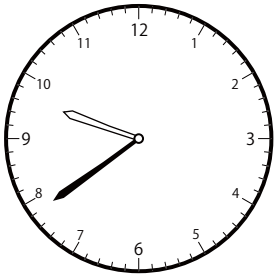

（　　）

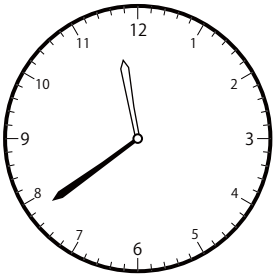

（　　）

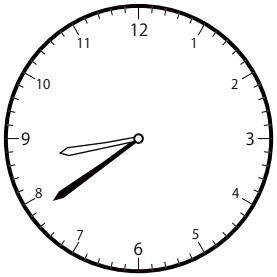

（　　）

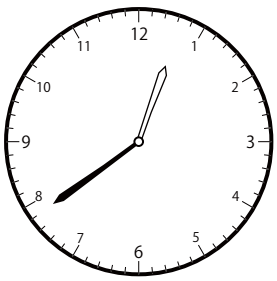

（　　）

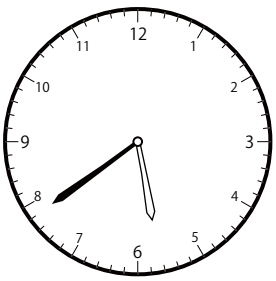

（　　）

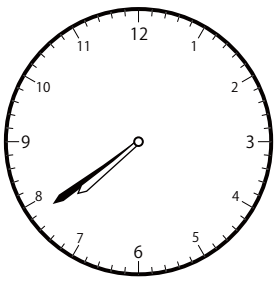

（　　）

○○時１分 単位の時計を見つけよう【E1】

問題と同じ時間の時計を見つけて（　）に○をつけましょう。

① １時 47 分の時計を見つけよう

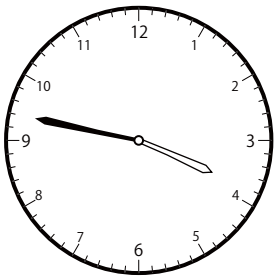

（　　）

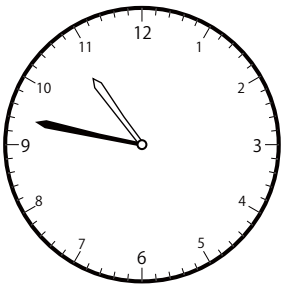

（　　）

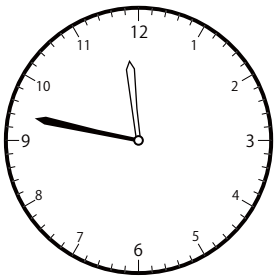

（　　）

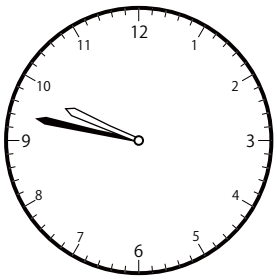

（　　）

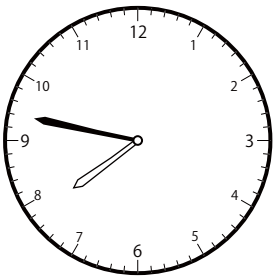

（　　）

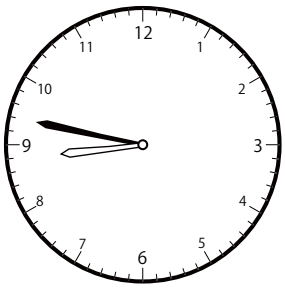

（　　）

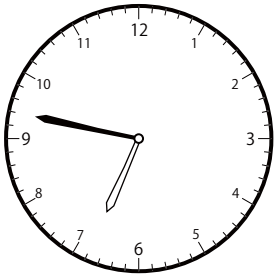

（　　）

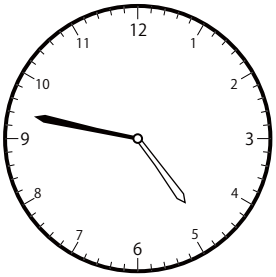

（　　）

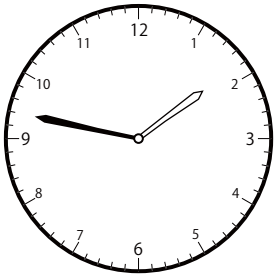

（　　）

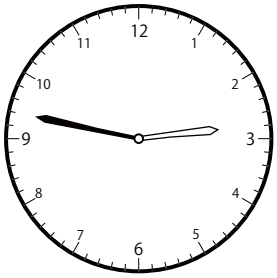

（　　）

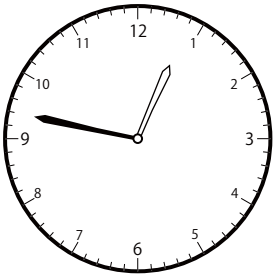

（　　）

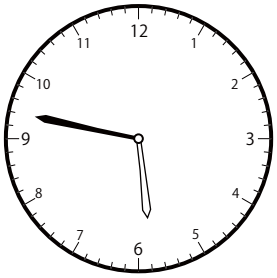

（　　）

○○時１分 単位の時計を見つけよう【E1】

問題と同じ時間の時計を見つけて（　）に○をつけましょう。

① 8時 32分の時計を見つけよう

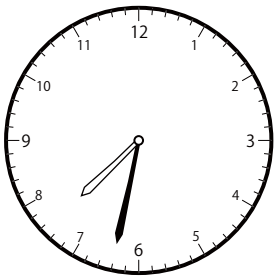

（　　）

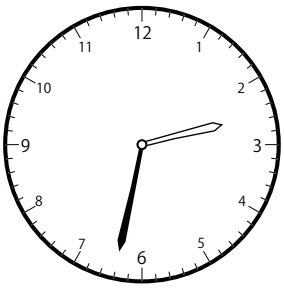

（　　）

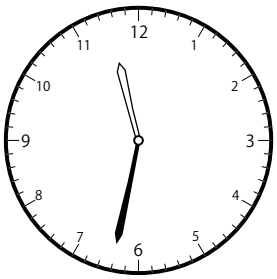

（　　）

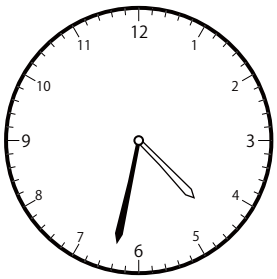

（　　）

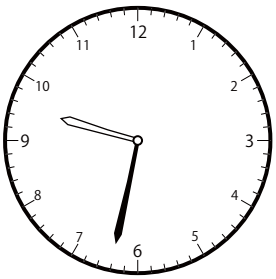

（　　）

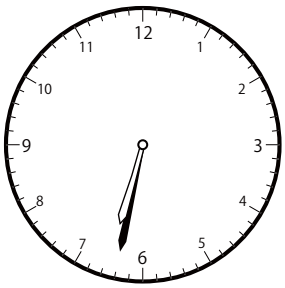

（　　）

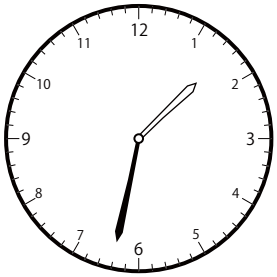

（　　）

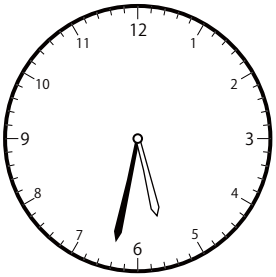

（　　）

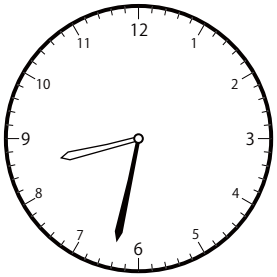

（　　）

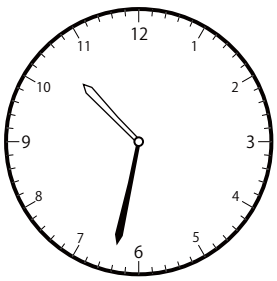

（　　）

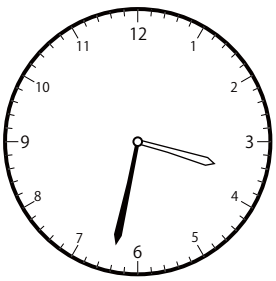

（　　）

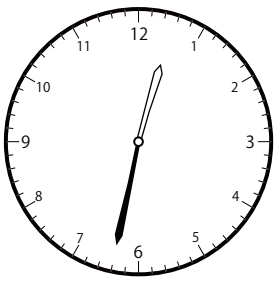

（　　）

○○時１分 単位の時計を見つけよう【E1】

問題と同じ時間の時計を見つけて（　）に○をつけましょう。

① 3時 35分の時計を見つけよう

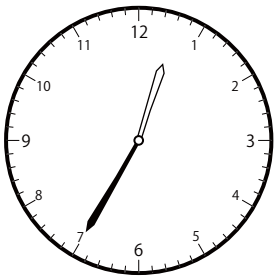

（　　）

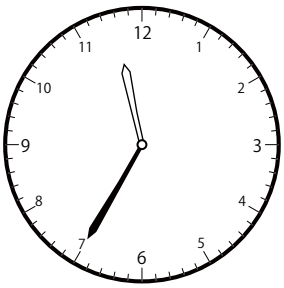

（　　）

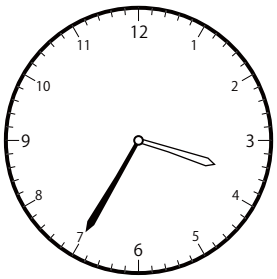

（　　）

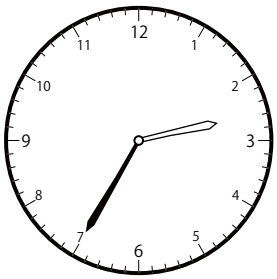

（　　）

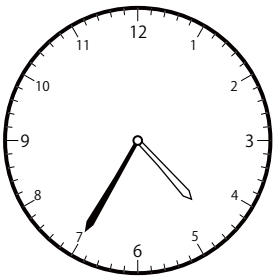

（　　）

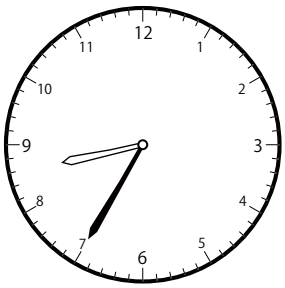

（　　）

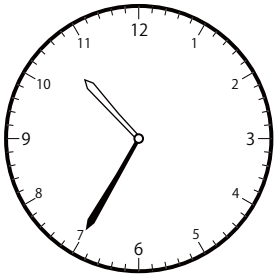

（　　）

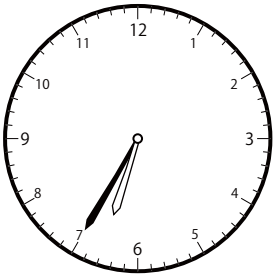

（　　）

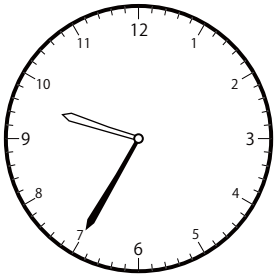

（　　）

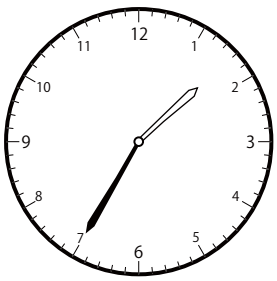

（　　）

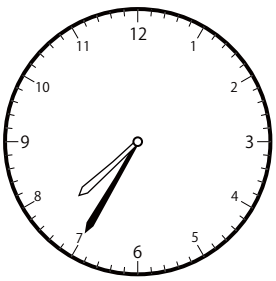

（　　）

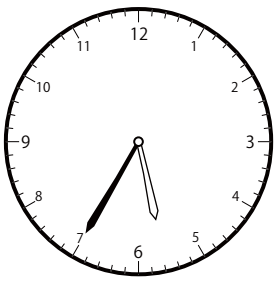

（　　）

○○時１分 単位の時計を見つけよう【E1】

問題と同じ時間の時計を見つけて（　）に○をつけましょう。

① 6時 34分の時計を見つけよう

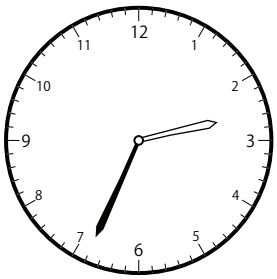

（　　）

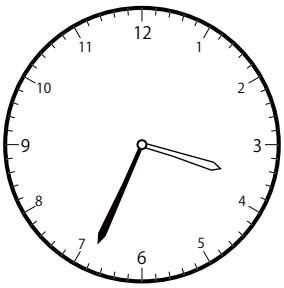

（　　）

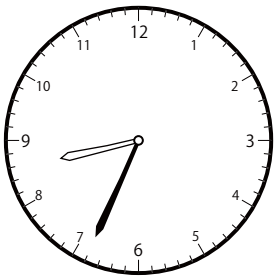

（　　）

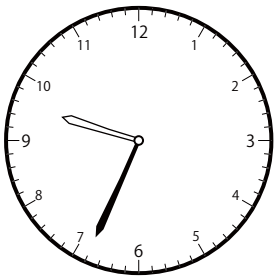

（　　）

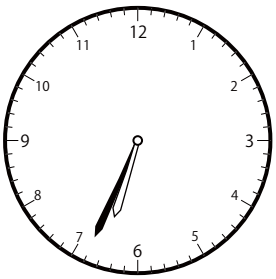

（　　）

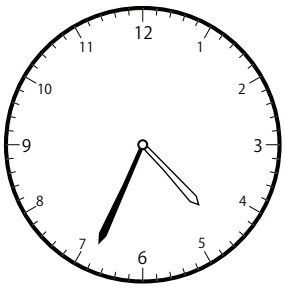

（　　）

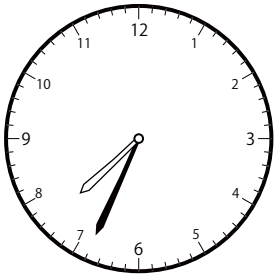

（　　）

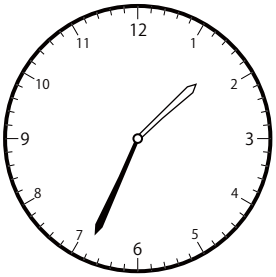

（　　）

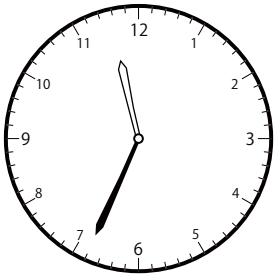

（　　）

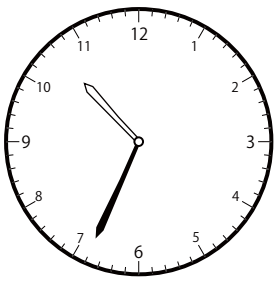

（　　）

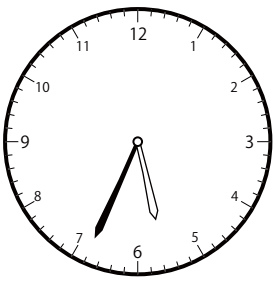

（　　）

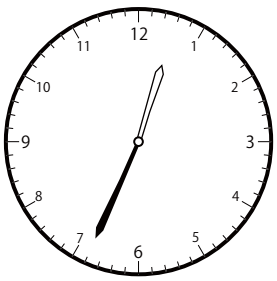

（　　）

○○時１分 単位の時計を見つけよう【E1】

問題と同じ時間の時計を見つけて（　）に○をつけましょう。

① 6時 32分の時計を見つけよう

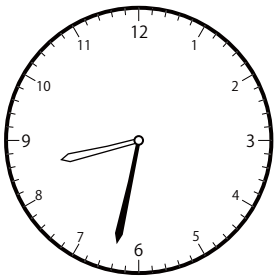

（　　）

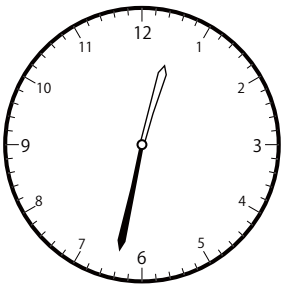

（　　）

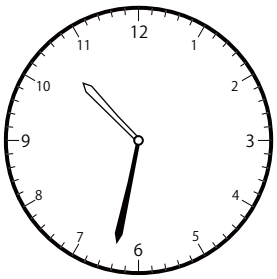

（　　）

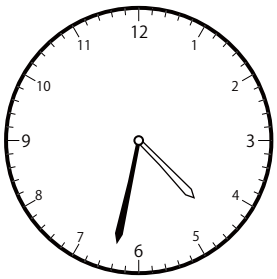

（　　）

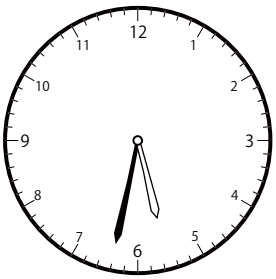

（　　）

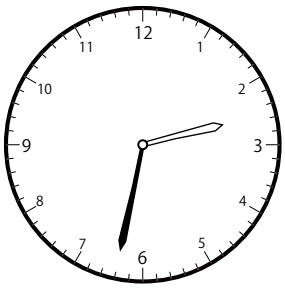

（　　）

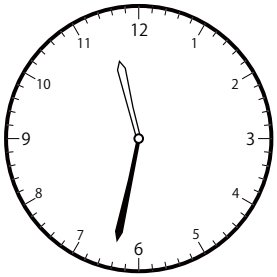

（　　）

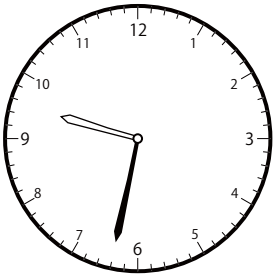

（　　）

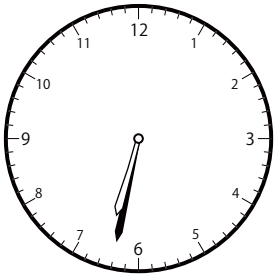

（　　）

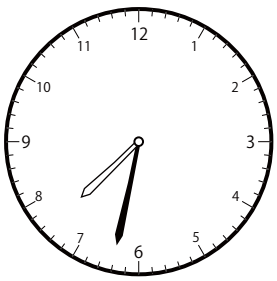

（　　）

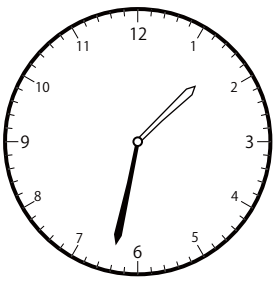

（　　）

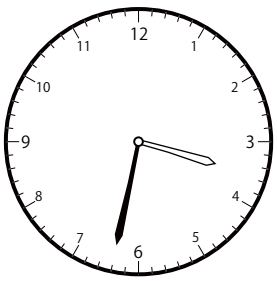

（　　）

○○時１分 単位の時計を見つけよう【E1】

問題と同じ時間の時計を見つけて（　）に○をつけましょう。

① 12時 14分の時計を見つけよう

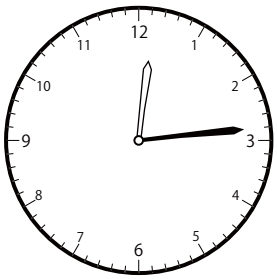

（　　）

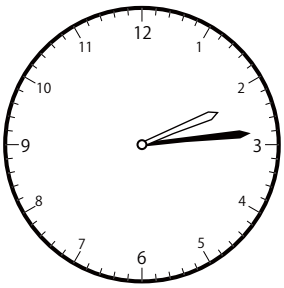

（　　）

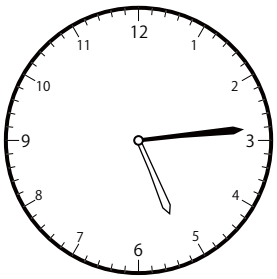

（　　）

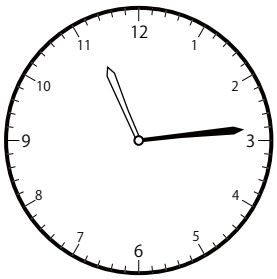

（　　）

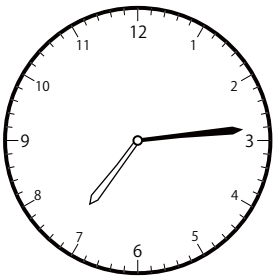

（　　）

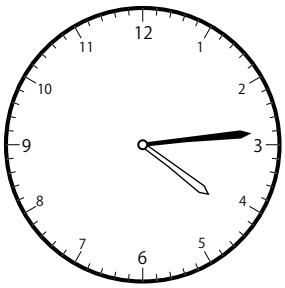

（　　）

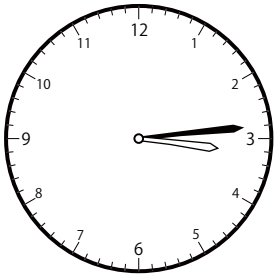

（　　）

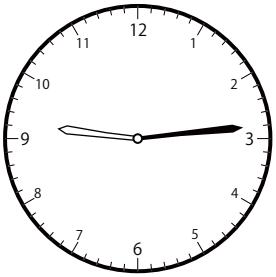

（　　）

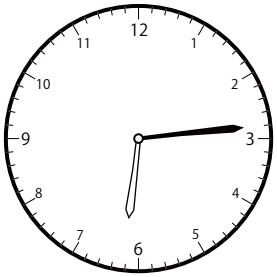

（　　）

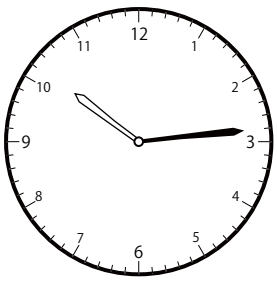

（　　）

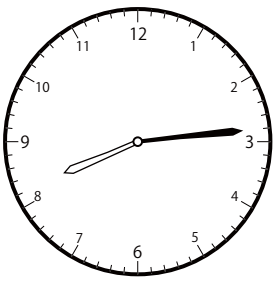

（　　）

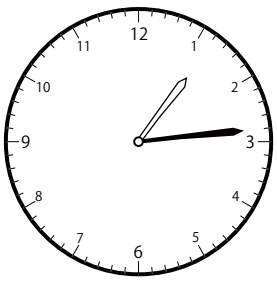

（　　）

○○時１分 単位の時計を見つけよう【E1】

問題と同じ時間の時計を見つけて（　）に○をつけましょう。

① 5時 12分の時計を見つけよう

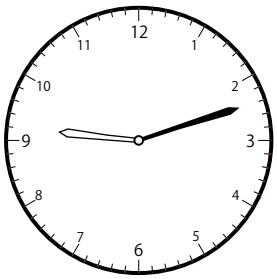

（　　）

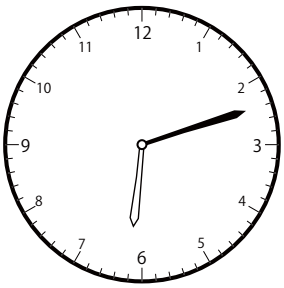

（　　）

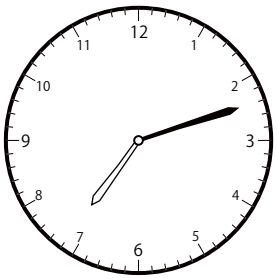

（　　）

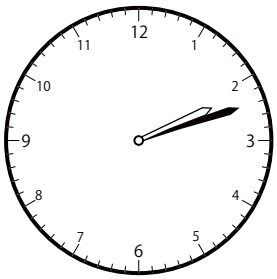

（　　）

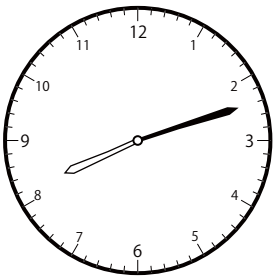

（　　）

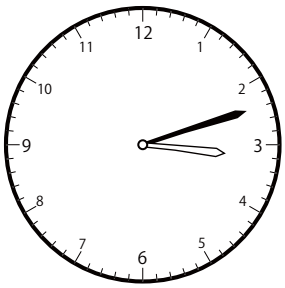

（　　）

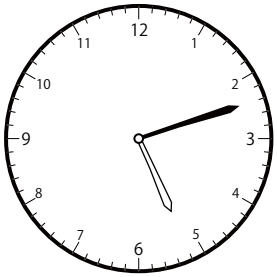

（　　）

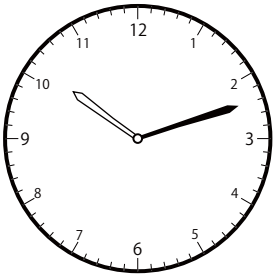

（　　）

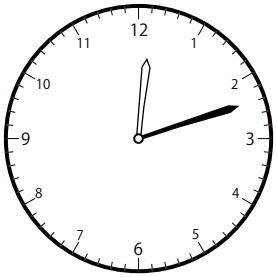

（　　）

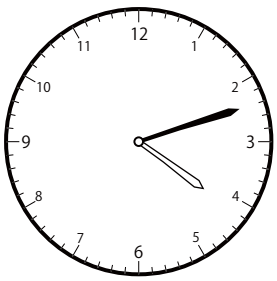

（　　）

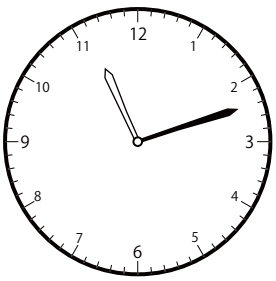

（　　）

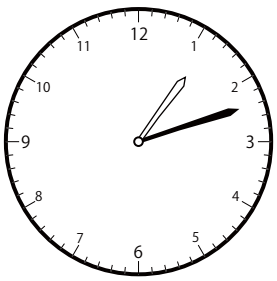

（　　）

○○時１分 単位の時計を見つけよう【E1】

問題と同じ時間の時計を見つけて（　）に○をつけましょう。

① 8時 11分の時計を見つけよう

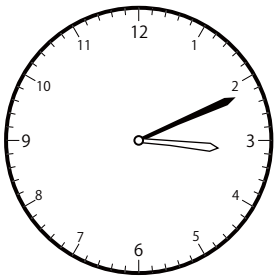

（　　）

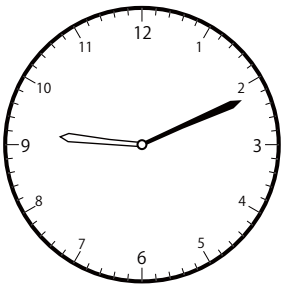

（　　）

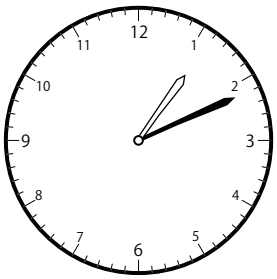

（　　）

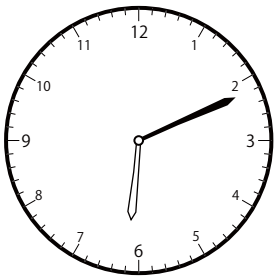

（　　）

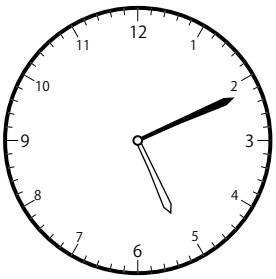

（　　）

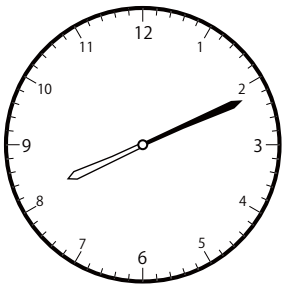

（　　）

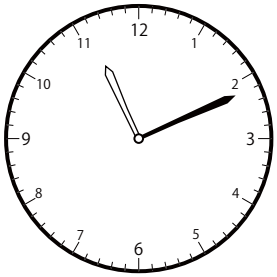

（　　）

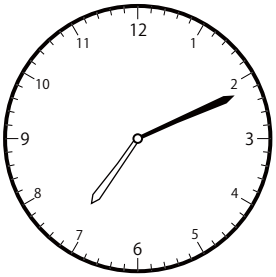

（　　）

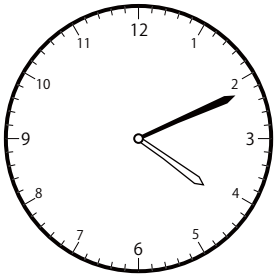

（　　）

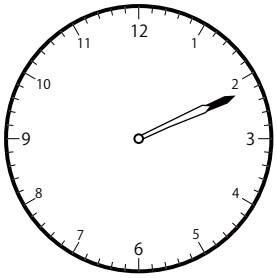

（　　）

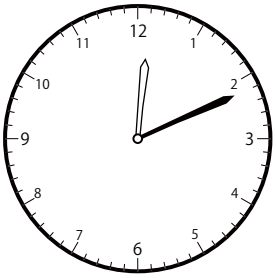

（　　）

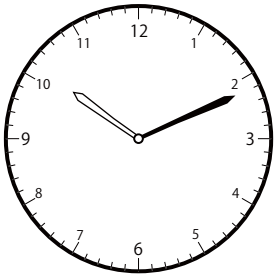

（　　）

○○時１分 単位の時計を見つけよう【E1】

問題と同じ時間の時計を見つけて（　）に○をつけましょう。

① 3時51分の時計を見つけよう

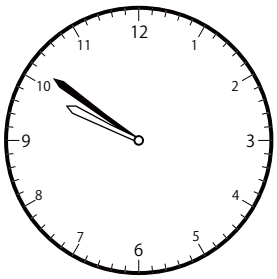

（　　）

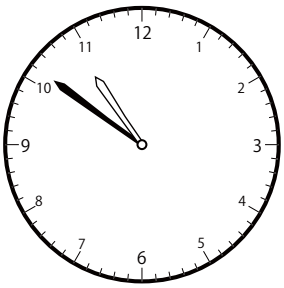

（　　）

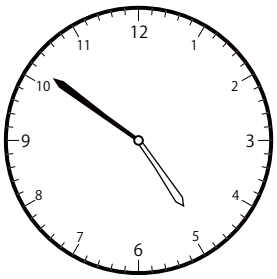

（　　）

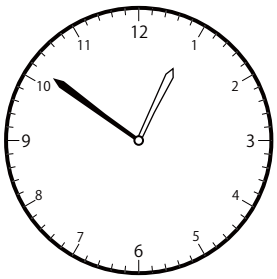

（　　）

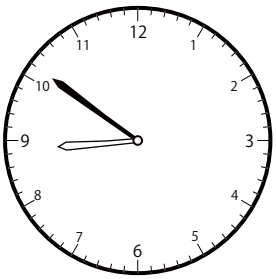

（　　）

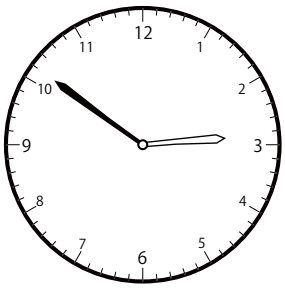

（　　）

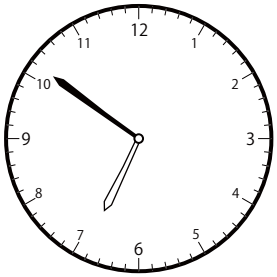

（　　）

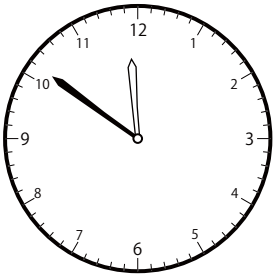

（　　）

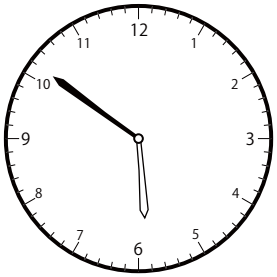

（　　）

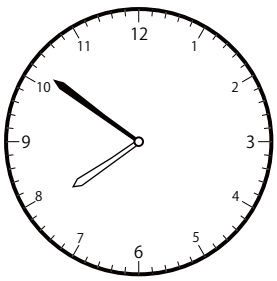

（　　）

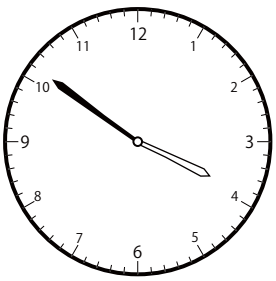

（　　）

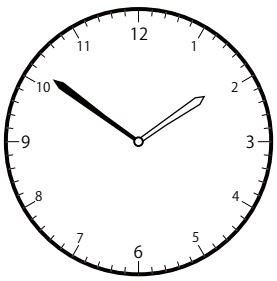

（　　）

○○時１分 単位の時計を見つけよう【E1】

問題と同じ時間の時計を見つけて（　）に○をつけましょう。

① 5時 55分の時計を見つけよう

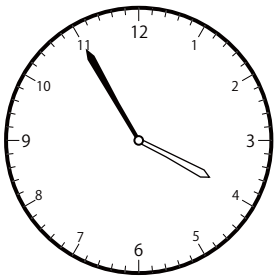

（　　）

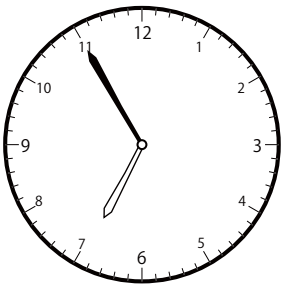

（　　）

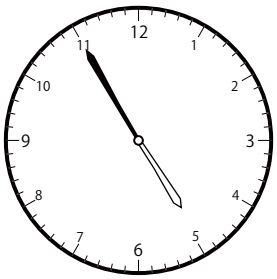

（　　）

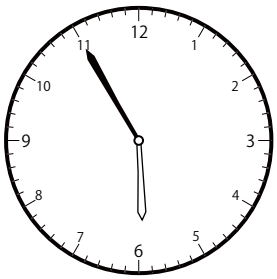

（　　）

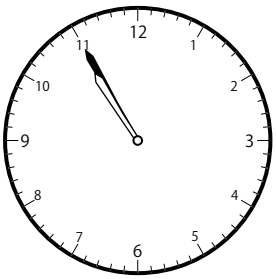

（　　）

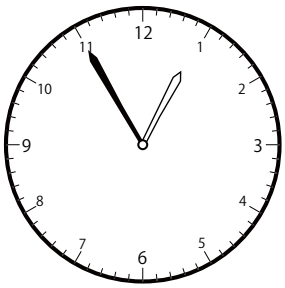

（　　）

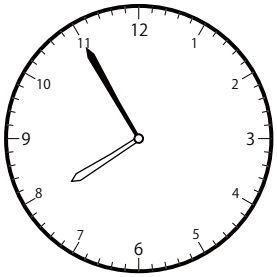

（　　）

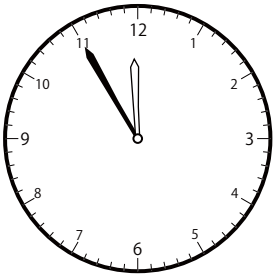

（　　）

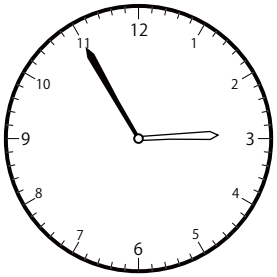

（　　）

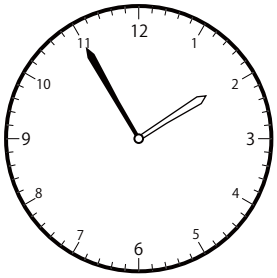

（　　）

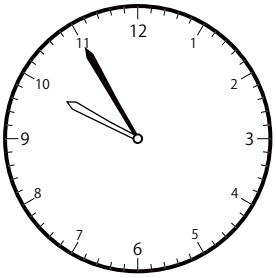

（　　）

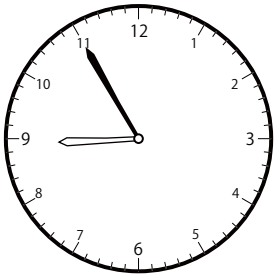

（　　）

○○時１分 単位の時計を見つけよう【E1】

問題と同じ時間の時計を見つけて（　）に○をつけましょう。

① 4時31分の時計を見つけよう

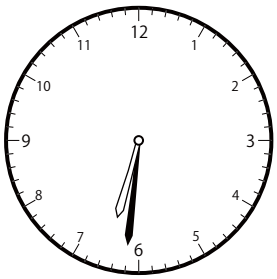

（　　）

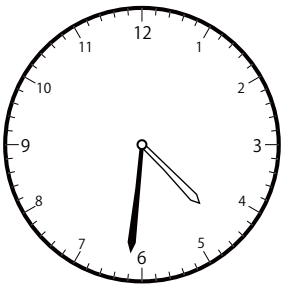

（　　）

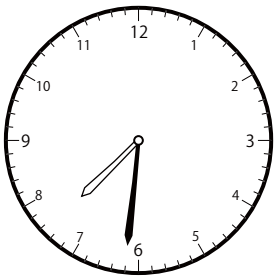

（　　）

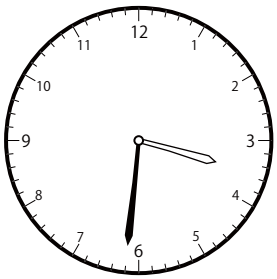

（　　）

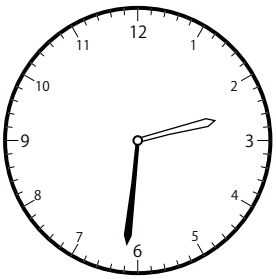

（　　）

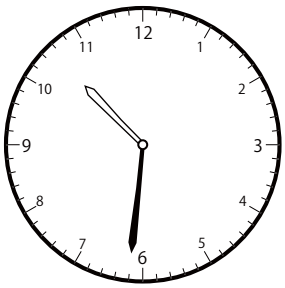

（　　）

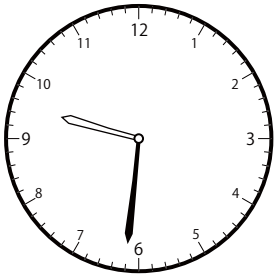

（　　）

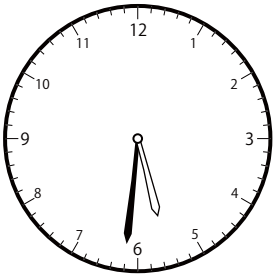

（　　）

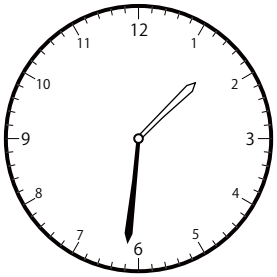

（　　）

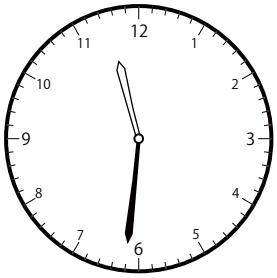

（　　）

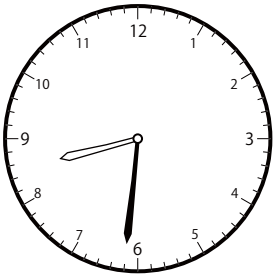

（　　）

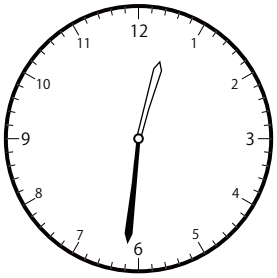

（　　）

○○時１分 単位の時計を見つけよう【E1】

問題と同じ時間の時計を見つけて（　）に○をつけましょう。

① 10時 53分の時計を見つけよう

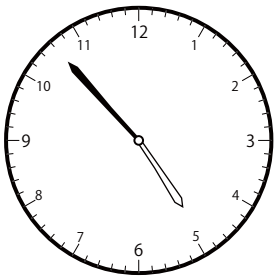

（　　）

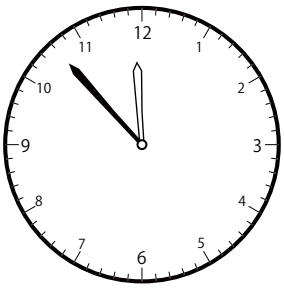

（　　）

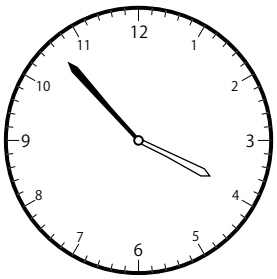

（　　）

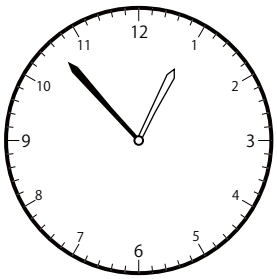

（　　）

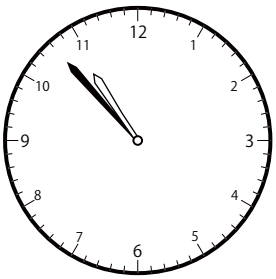

（　　）

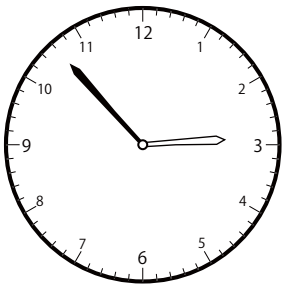

（　　）

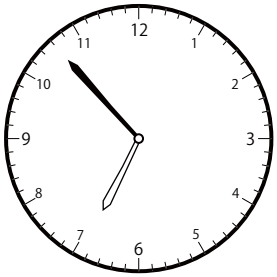

（　　）

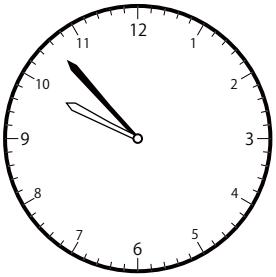

（　　）

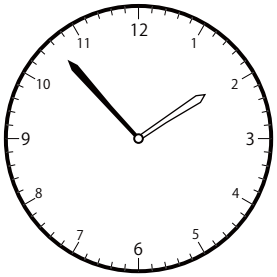

（　　）

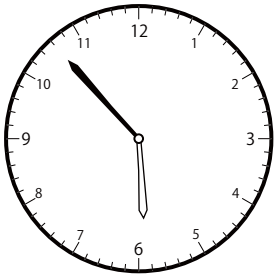

（　　）

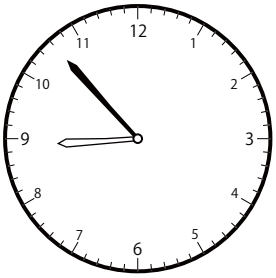

（　　）

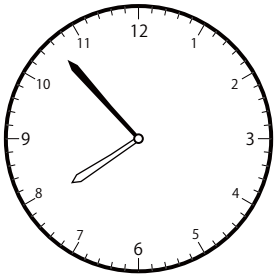

（　　）

○○時１分 単位の時計を見つけよう【E1】

問題と同じ時間の時計を見つけて（　）に○をつけましょう。

① 6時 7分の時計を見つけよう

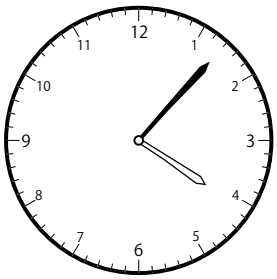

（　　）

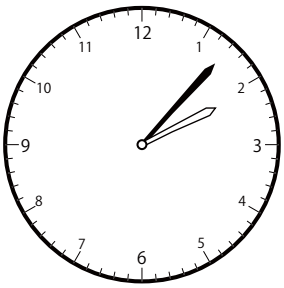

（　　）

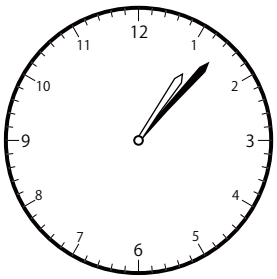

（　　）

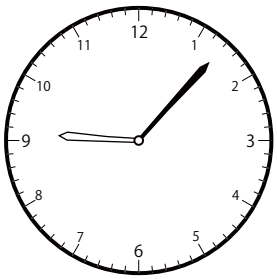

（　　）

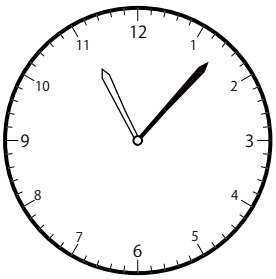

（　　）

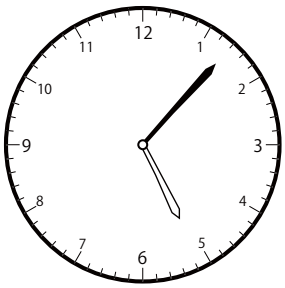

（　　）

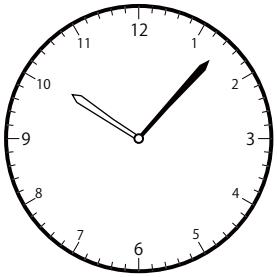

（　　）

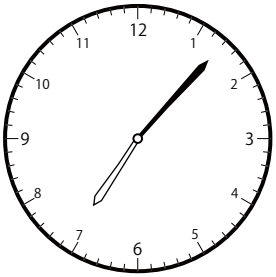

（　　）

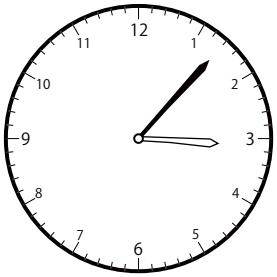

（　　）

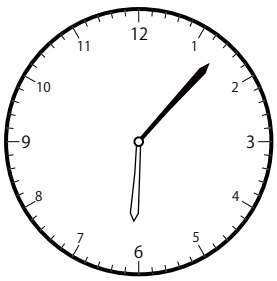

（　　）

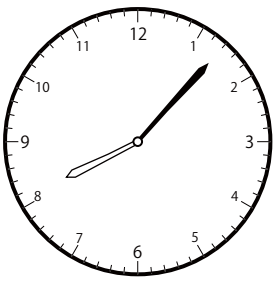

（　　）

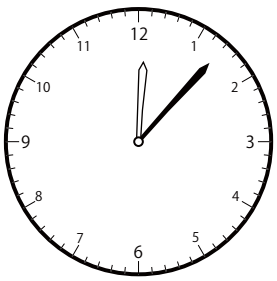

（　　）

○○時１分 単位の時計を見つけよう【E1】

問題と同じ時間の時計を見つけて（　）に○をつけましょう。

① 2時 15分の時計を見つけよう

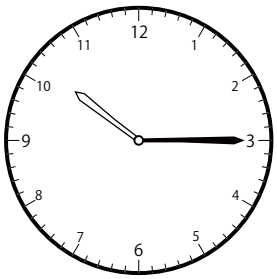

（　　）

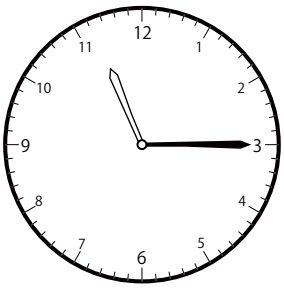

（　　）

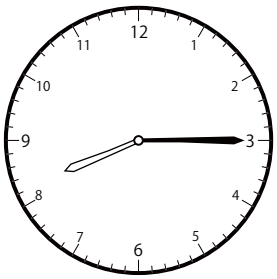

（　　）

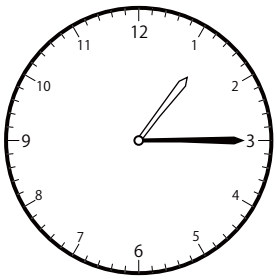

（　　）

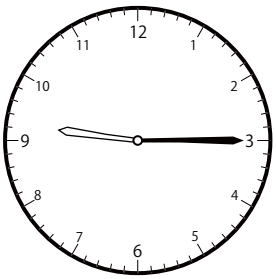

（　　）

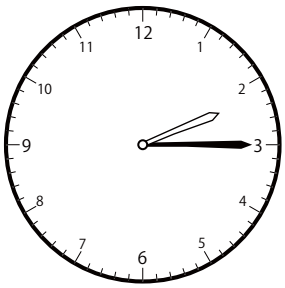

（　　）

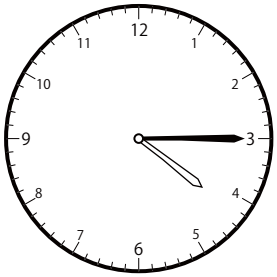

（　　）

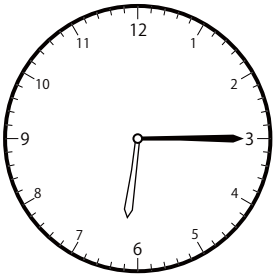

（　　）

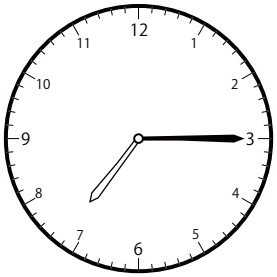

（　　）

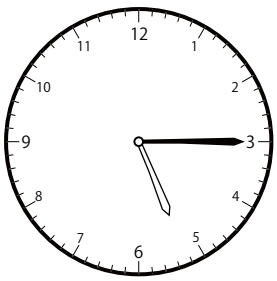

（　　）

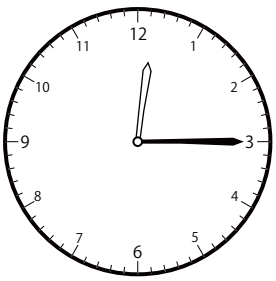

（　　）

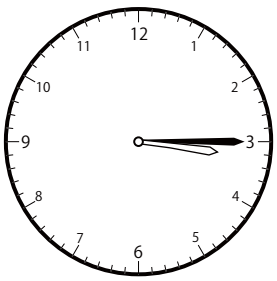

（　　）

○○時１分 単位の時計を見つけよう【E1】

問題と同じ時間の時計を見つけて（　）に○をつけましょう。

① 12時 47分の時計を見つけよう

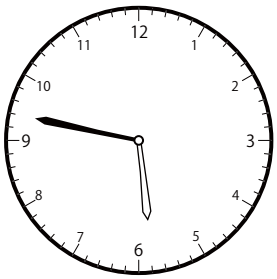

（　　）

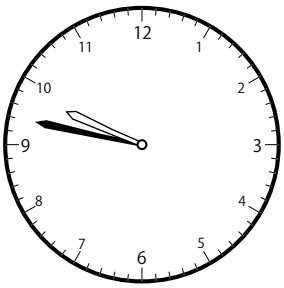

（　　）

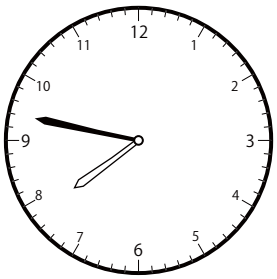

（　　）

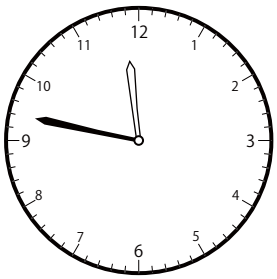

（　　）

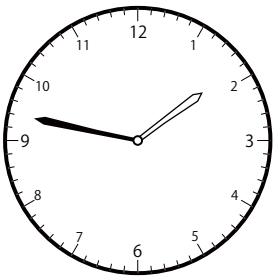

（　　）

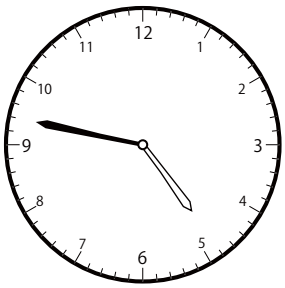

（　　）

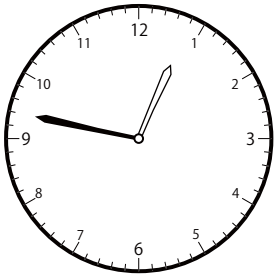

（　　）

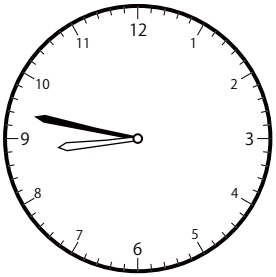

（　　）

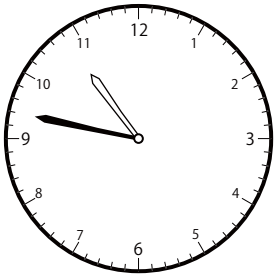

（　　）

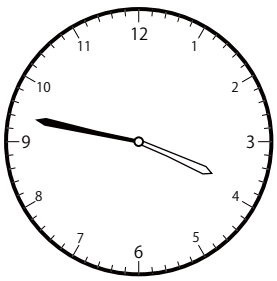

（　　）

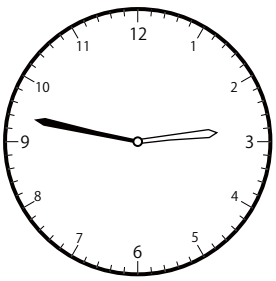

（　　）

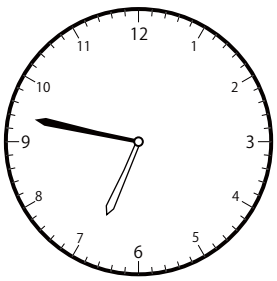

（　　）

○○時１分 単位の時計を見つけよう【E1】

問題と同じ時間の時計を見つけて（　）に○をつけましょう。

① 7時40分の時計を見つけよう

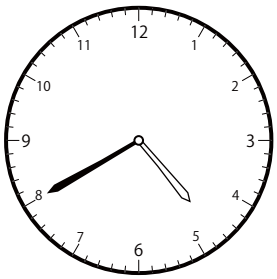

（　　）

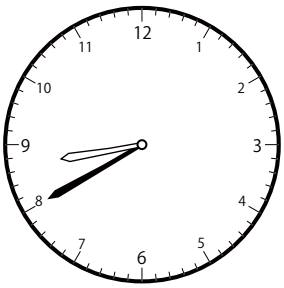

（　　）

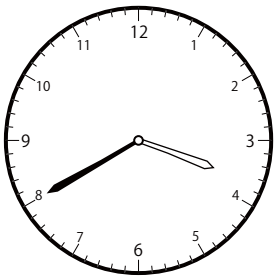

（　　）

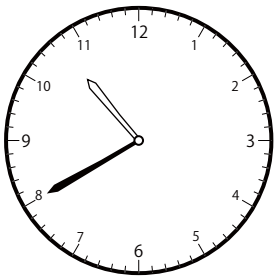

（　　）

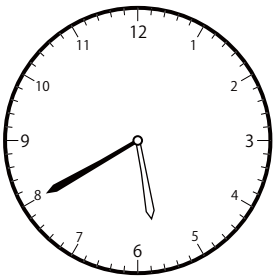

（　　）

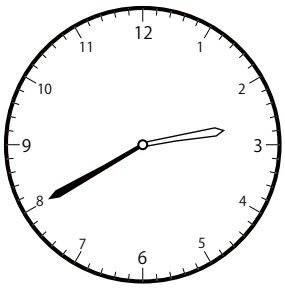

（　　）

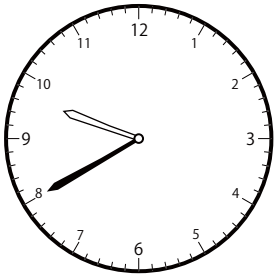

（　　）

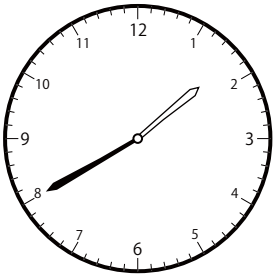

（　　）

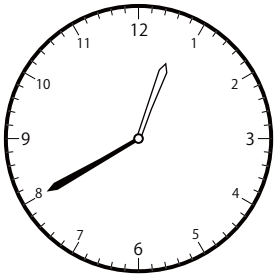

（　　）

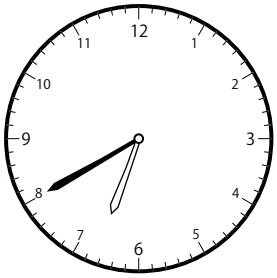

（　　）

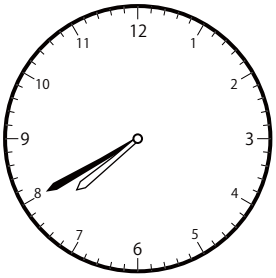

（　　）

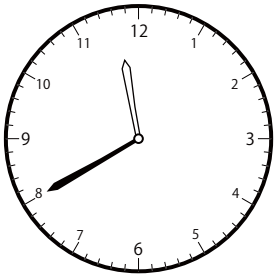

（　　）

○○時１分 単位の時計を見つけよう【E1】

問題と同じ時間の時計を見つけて（　）に○をつけましょう。

① 9時 24分の時計を見つけよう

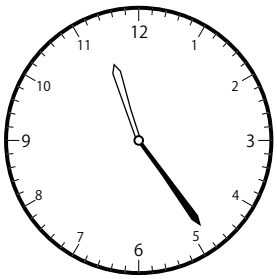

（　　）

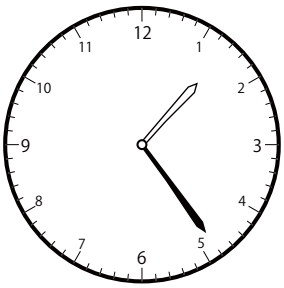

（　　）

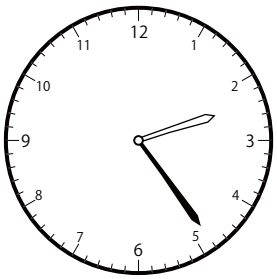

（　　）

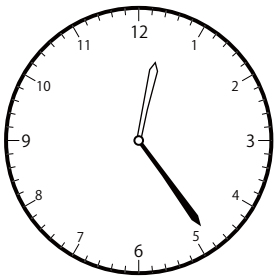

（　　）

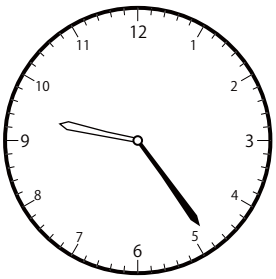

（　　）

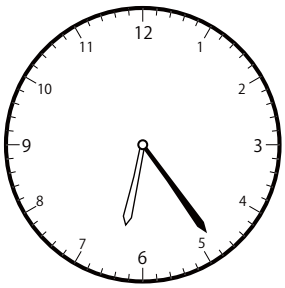

（　　）

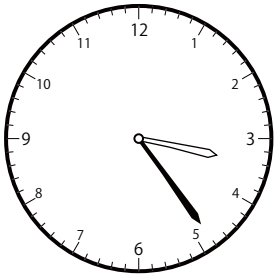

（　　）

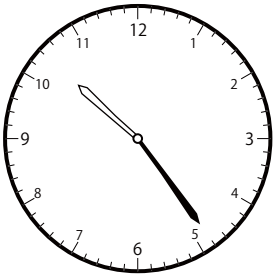

（　　）

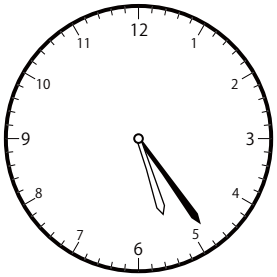

（　　）

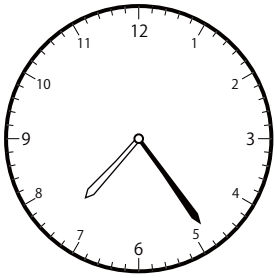

（　　）

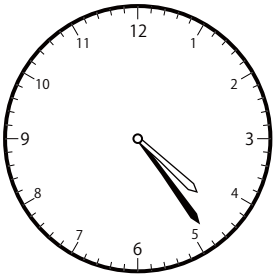

（　　）

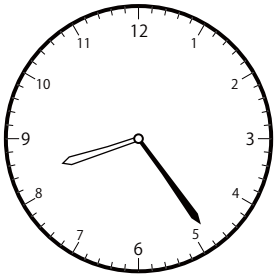

（　　）