○○時15分 単位の時計を見つけよう【C1】

問題と同じ時間の時計を見つけて（　）に○をつけましょう。

答え

① 8時 0分の時計を見つけよう

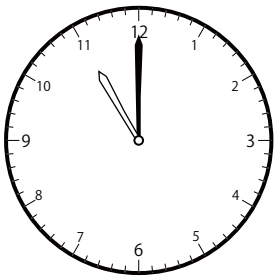

（　　）

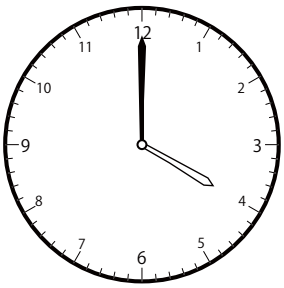

（　　）

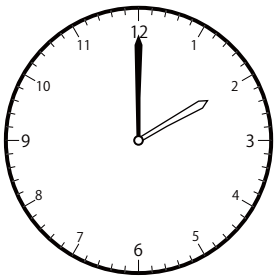

（　　）

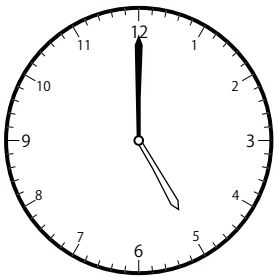

（　　）

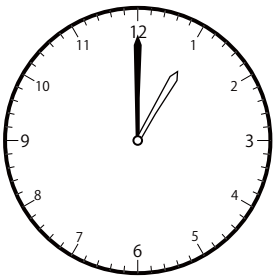

（　　）

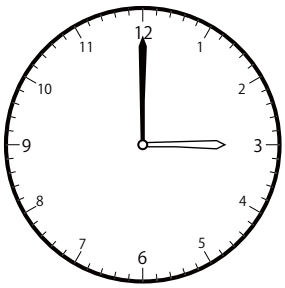

（　　）

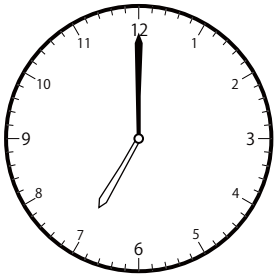

（　　）

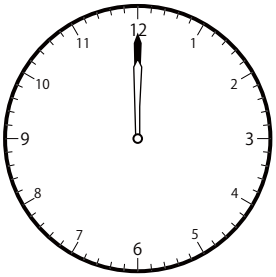

（　　）

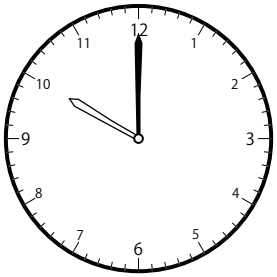

（　　）

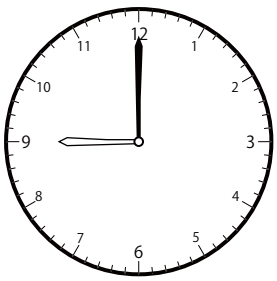

（　　）

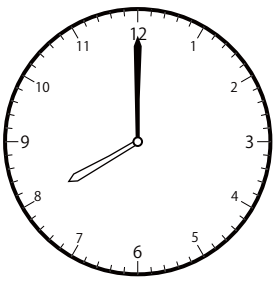

（○）

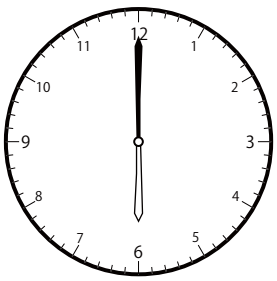

（　　）

○○時15分 単位の時計を見つけよう【C1】
問題と同じ時間の時計を見つけて（　）に○をつけましょう。

答え

① 12時 45分の時計を見つけよう

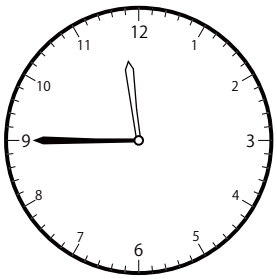
（　　）

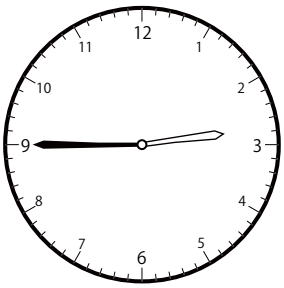
（　　）

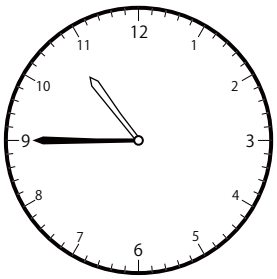
（　　）

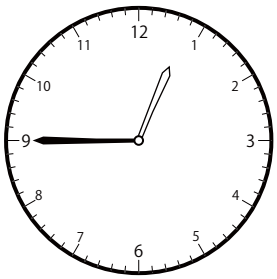
（○）

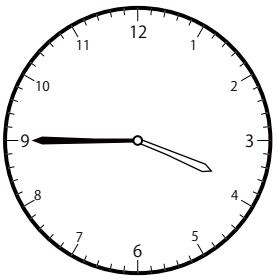
（　　）

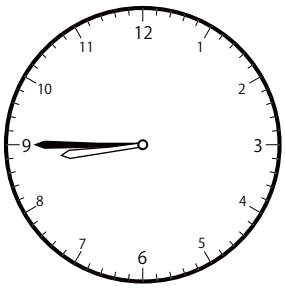
（　　）

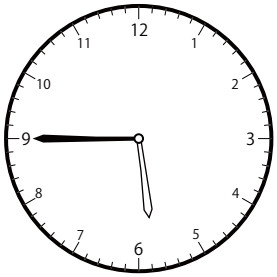
（　　）

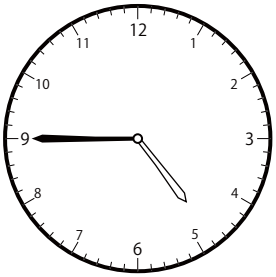
（　　）

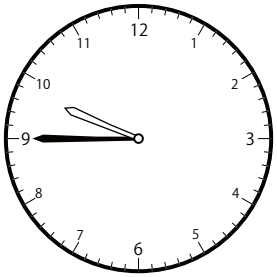
（　　）

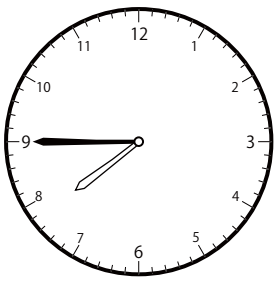
（　　）

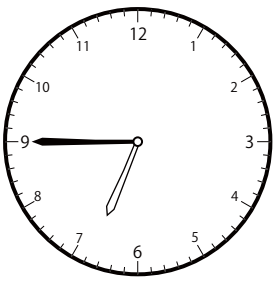
（　　）

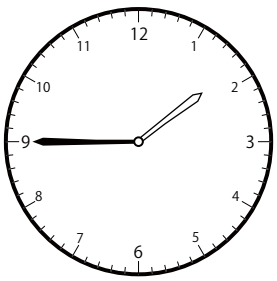
（　　）

○○時15分 単位の時計を見つけよう【C1】

問題と同じ時間の時計を見つけて（　）に○をつけましょう。

答え

① 5時 30分の時計を見つけよう

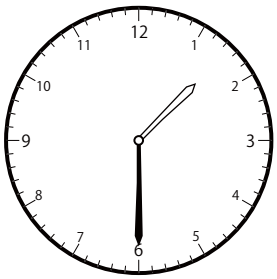

（　　）

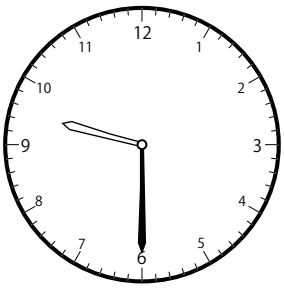

（　　）

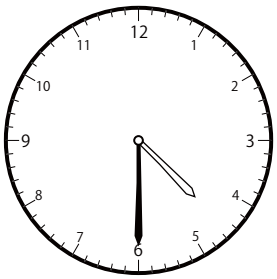

（　　）

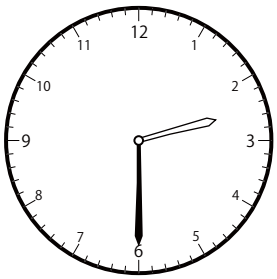

（　　）

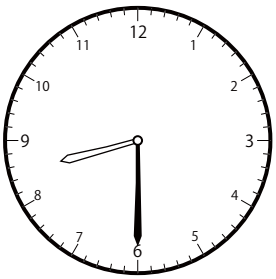

（　　）

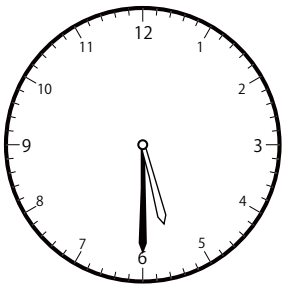

（○）

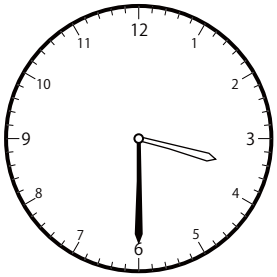

（　　）

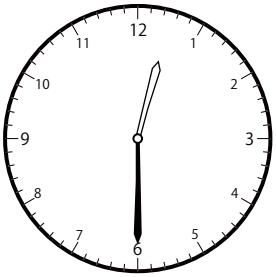

（　　）

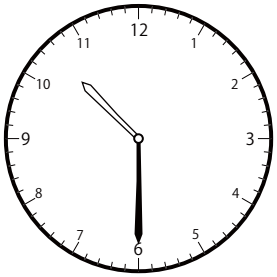

（　　）

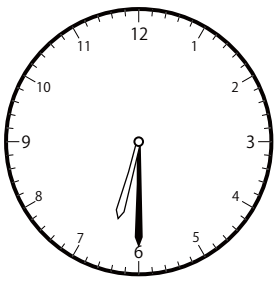

（　　）

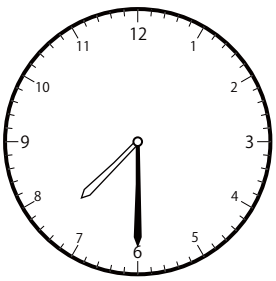

（　　）

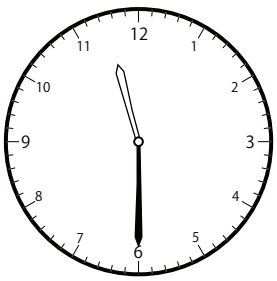

（　　）

○○時15分 単位の時計を見つけよう【C1】

問題と同じ時間の時計を見つけて（　）に○をつけましょう。

答え

① 9時 15分の時計を見つけよう

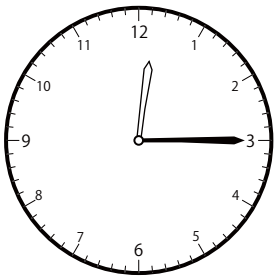

（　　）

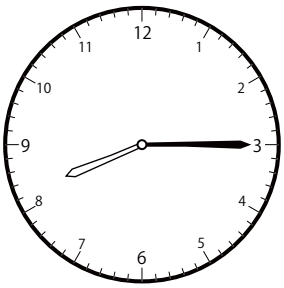

（　　）

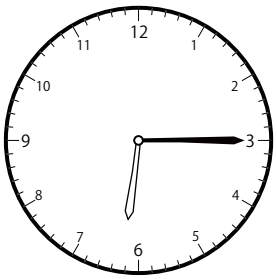

（　　）

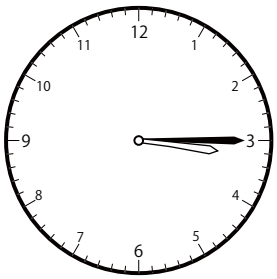

（　　）

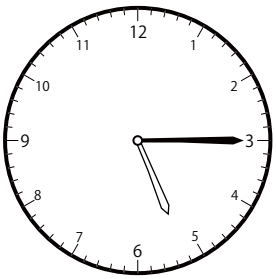

（　　）

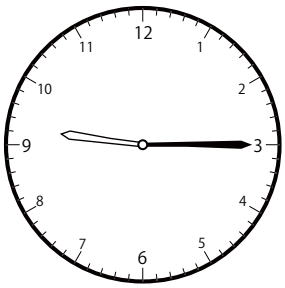

（○）

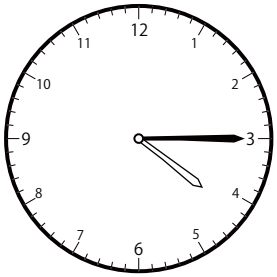

（　　）

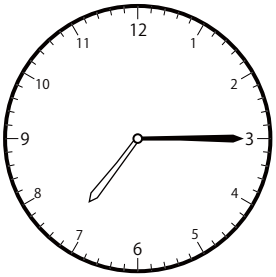

（　　）

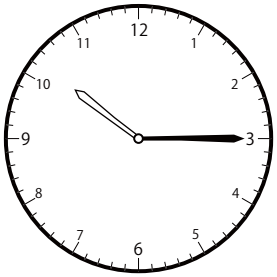

（　　）

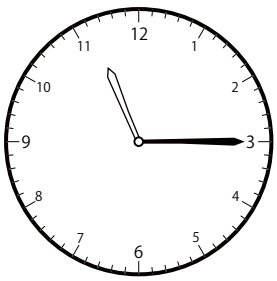

（　　）

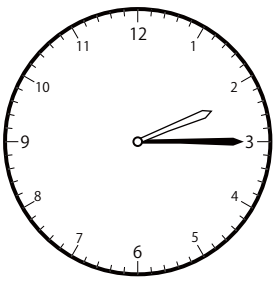

（　　）

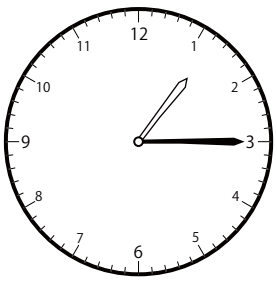

（　　）

○○時15分 単位の時計を見つけよう【C1】

問題と同じ時間の時計を見つけて（　）に○をつけましょう。

答え

① 1時 15分の時計を見つけよう

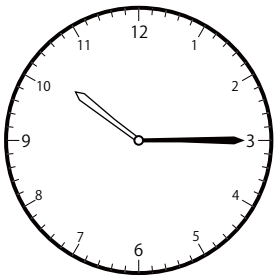

（　　）

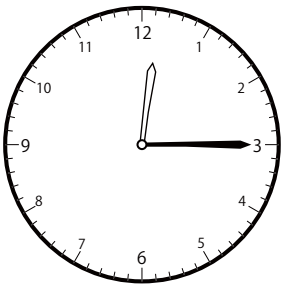

（　　）

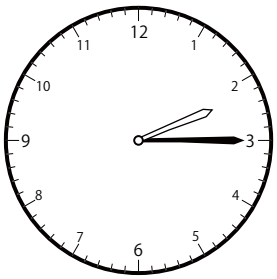

（　　）

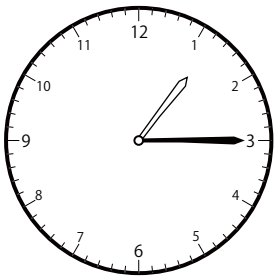

（○）

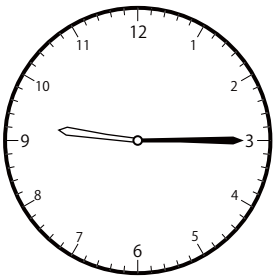

（　　）

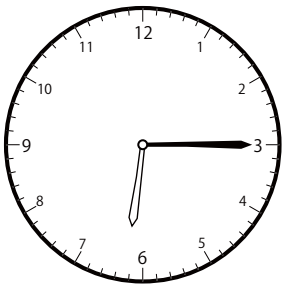

（　　）

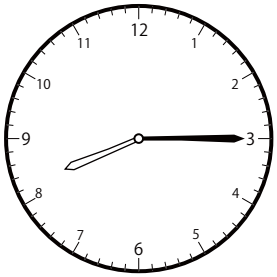

（　　）

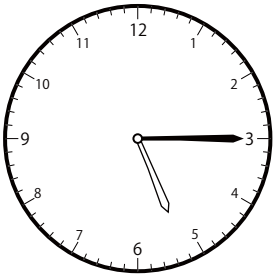

（　　）

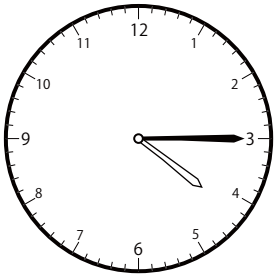

（　　）

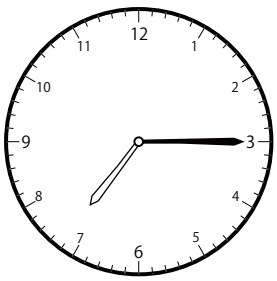

（　　）

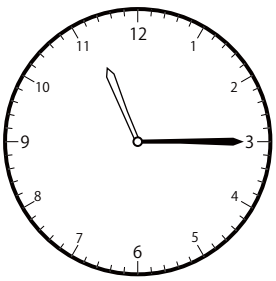

（　　）

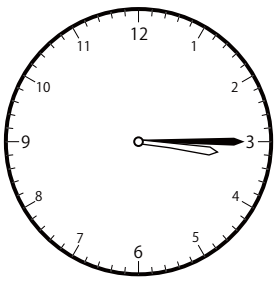

（　　）

○○時15分 単位の時計を見つけよう【C1】

問題と同じ時間の時計を見つけて（　）に○をつけましょう。

答え

① 10時 0分の時計を見つけよう

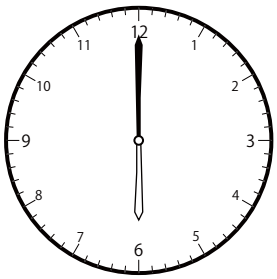

（　　）

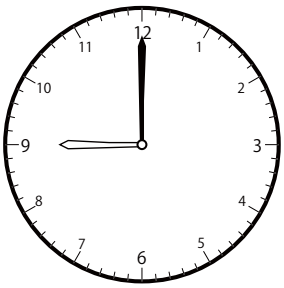

（　　）

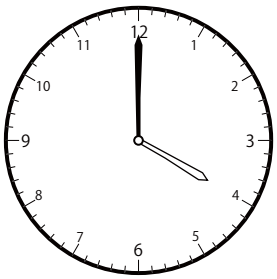

（　　）

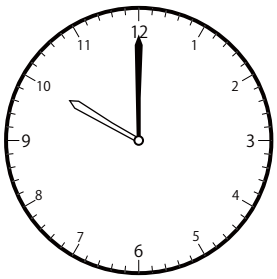

（○）

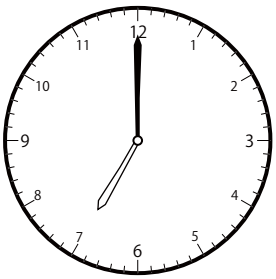

（　　）

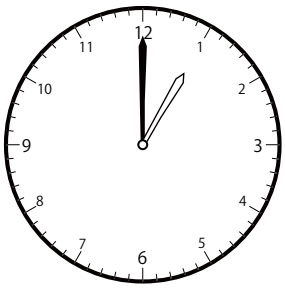

（　　）

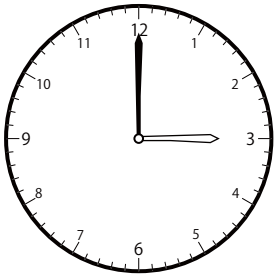

（　　）

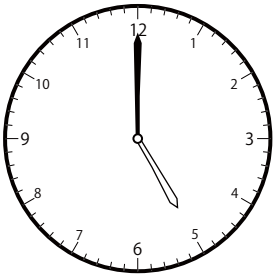

（　　）

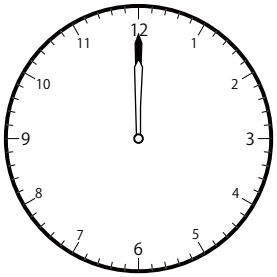

（　　）

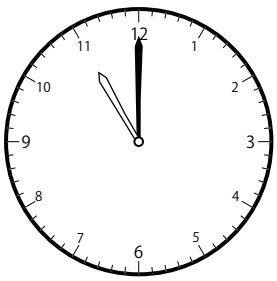

（　　）

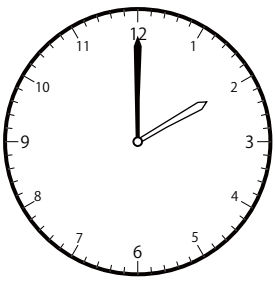

（　　）

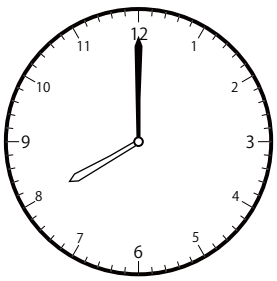

（　　）

○○時15分 単位の時計を見つけよう【C1】

問題と同じ時間の時計を見つけて（　）に○をつけましょう。

答え

① 11時 45分の時計を見つけよう

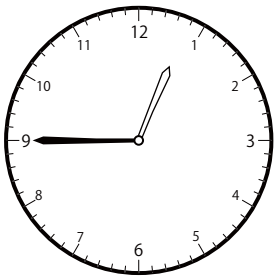

（　　）

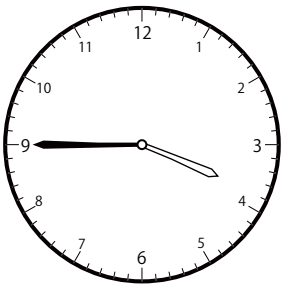

（　　）

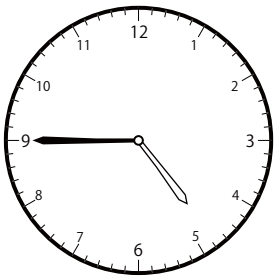

（　　）

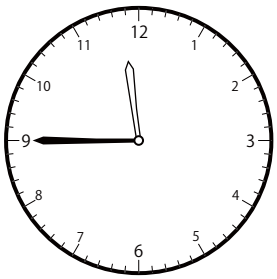

（○）

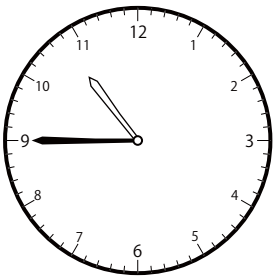

（　　）

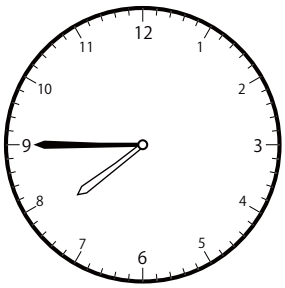

（　　）

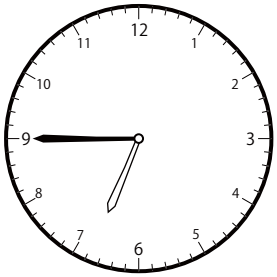

（　　）

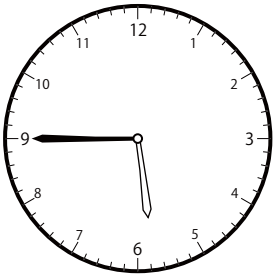

（　　）

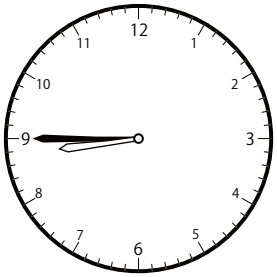

（　　）

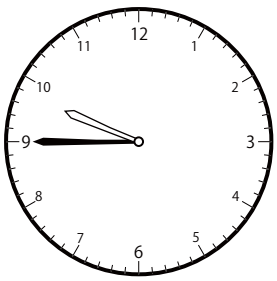

（　　）

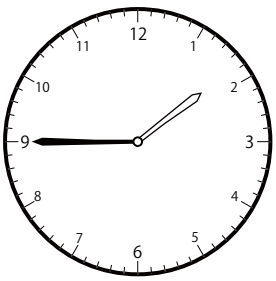

（　　）

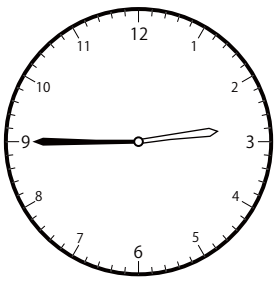

（　　）

○○時15分 単位の時計を見つけよう【C1】

問題と同じ時間の時計を見つけて（　）に○をつけましょう。

答え

① 12時 45分の時計を見つけよう

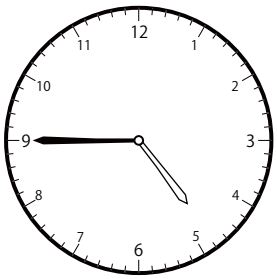

（　　）

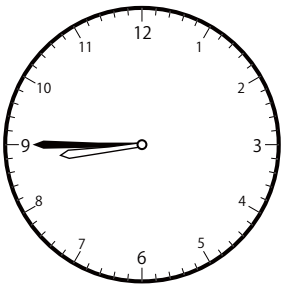

（　　）

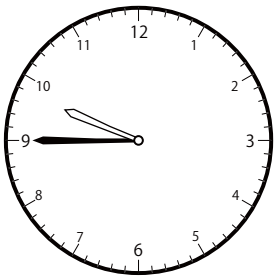

（　　）

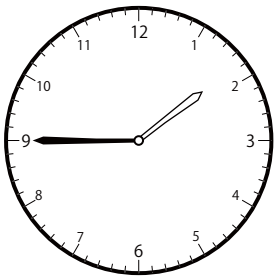

（　　）

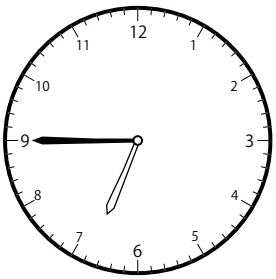

（　　）

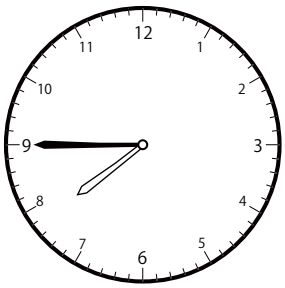

（　　）

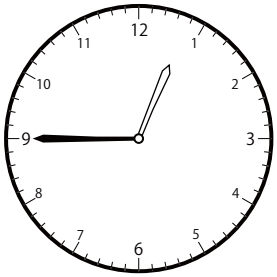

（○）

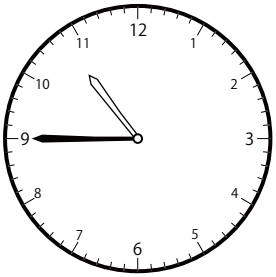

（　　）

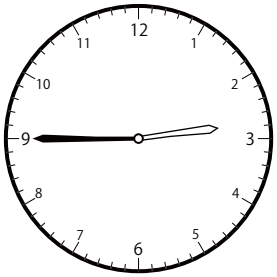

（　　）

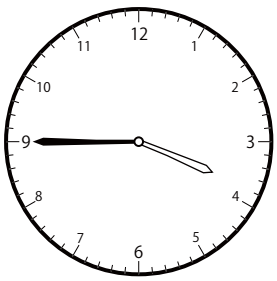

（　　）

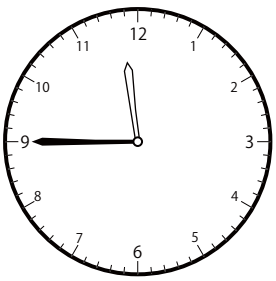

（　　）

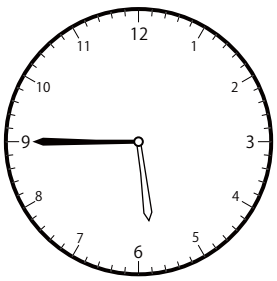

（　　）

○○時15分 単位の時計を見つけよう【C1】

問題と同じ時間の時計を見つけて（　）に○をつけましょう。

答え

① 5時 0分の時計を見つけよう

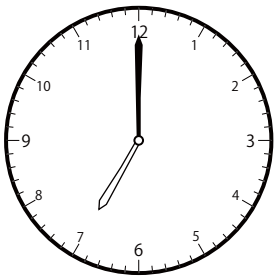

（　　）

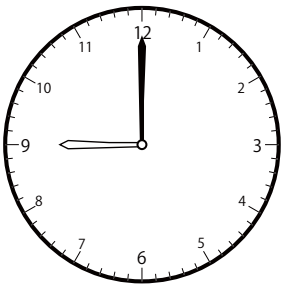

（　　）

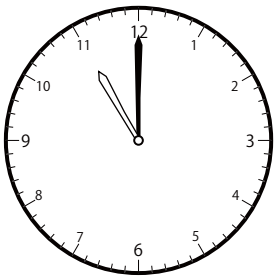

（　　）

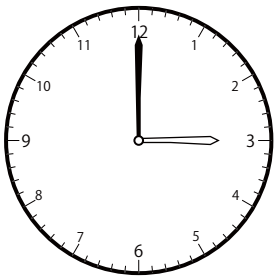

（　　）

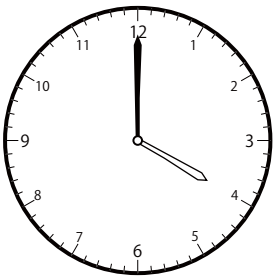

（　　）

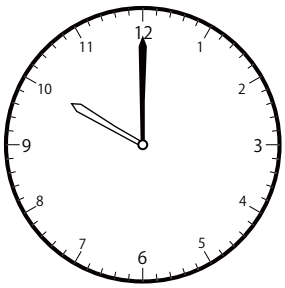

（　　）

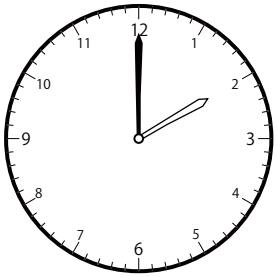

（　　）

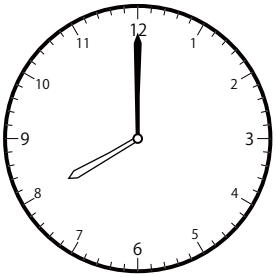

（　　）

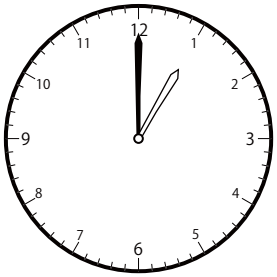

（　　）

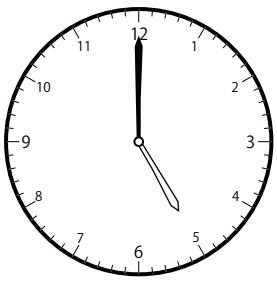

（○）

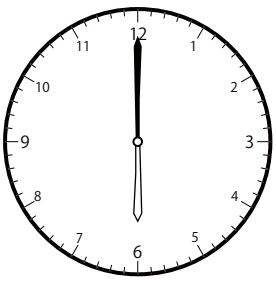

（　　）

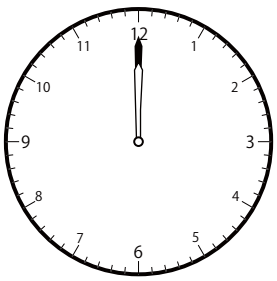

（　　）

○○時15分 単位の時計を見つけよう【C1】

問題と同じ時間の時計を見つけて（　）に○をつけましょう。

答え

① 4時 15分の時計を見つけよう

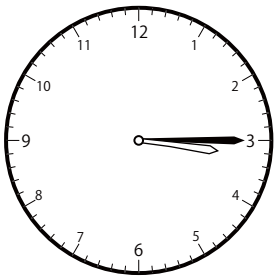

（　　）

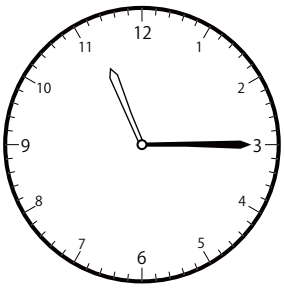

（　　）

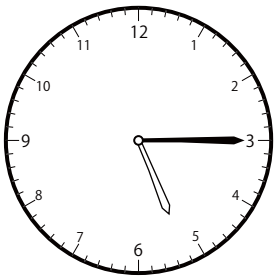

（　　）

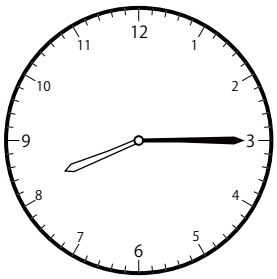

（　　）

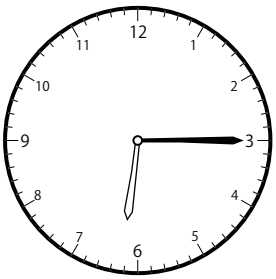

（　　）

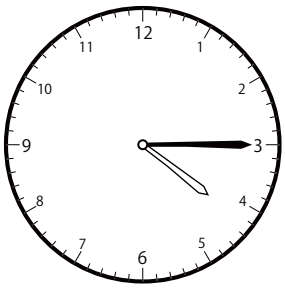

（○）

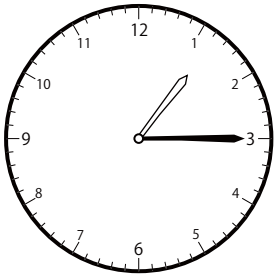

（　　）

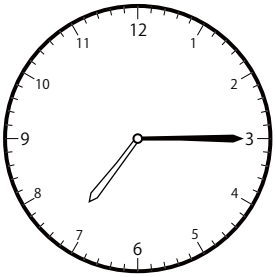

（　　）

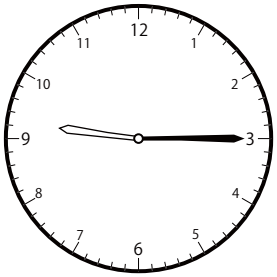

（　　）

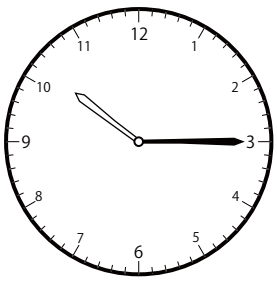

（　　）

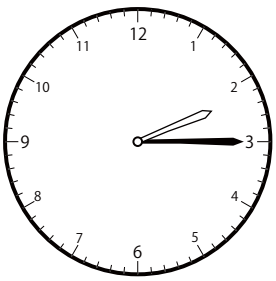

（　　）

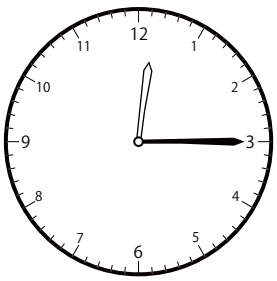

（　　）

○○時15分 単位の時計を見つけよう【C1】

問題と同じ時間の時計を見つけて（　）に○をつけましょう。

答え

① 7時 15分の時計を見つけよう

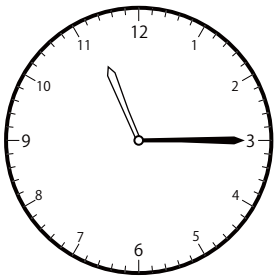

（　　）

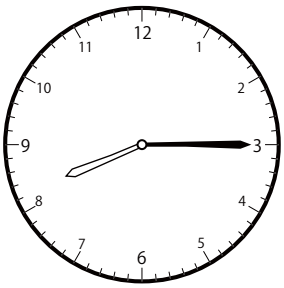

（　　）

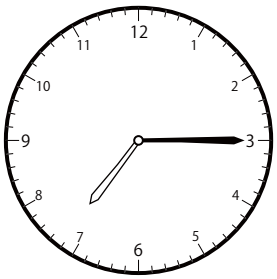

（○）

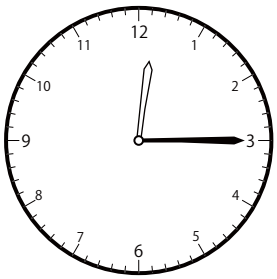

（　　）

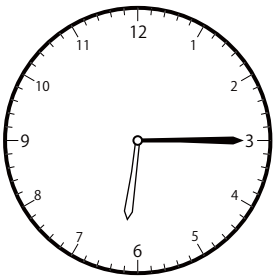

（　　）

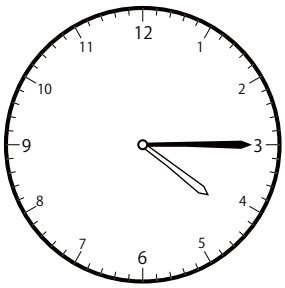

（　　）

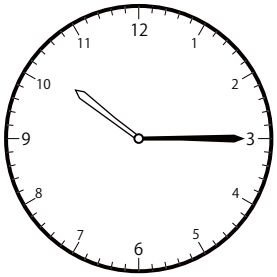

（　　）

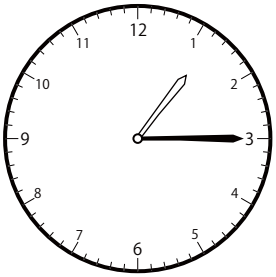

（　　）

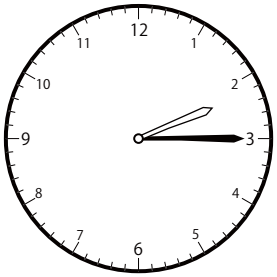

（　　）

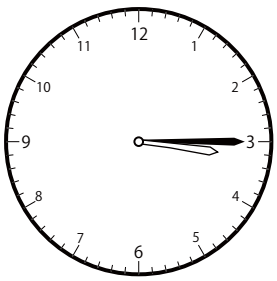

（　　）

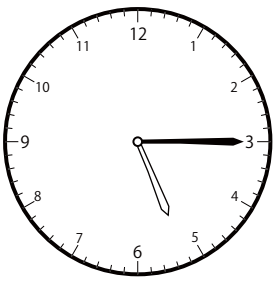

（　　）

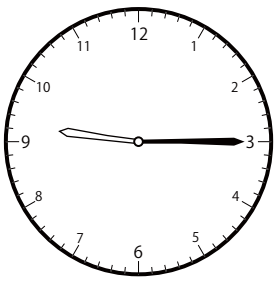

（　　）

○○時15分 単位の時計を見つけよう【C1】

問題と同じ時間の時計を見つけて（　）に○をつけましょう。

答え

① 1時45分の時計を見つけよう

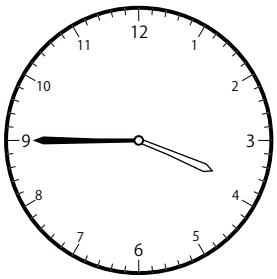

（　　）

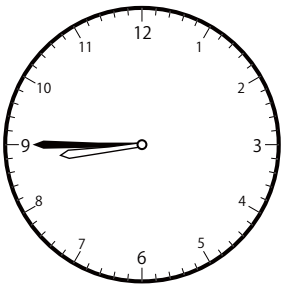

（　　）

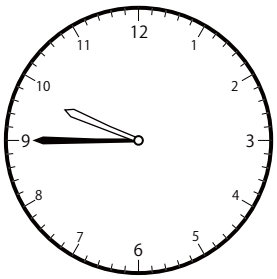

（　　）

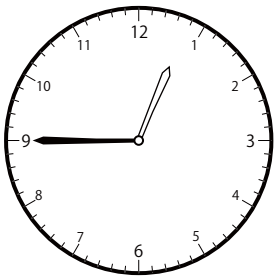

（　　）

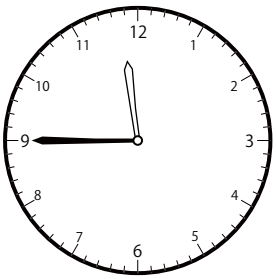

（　　）

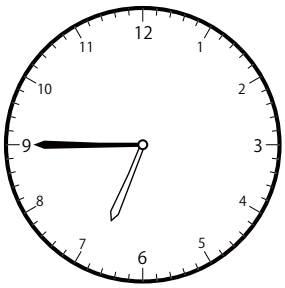

（　　）

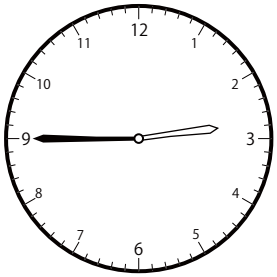

（　　）

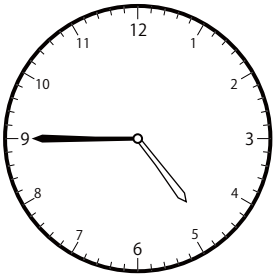

（　　）

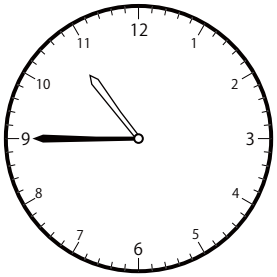

（　　）

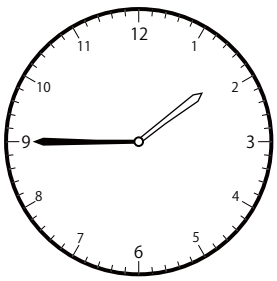

（○）

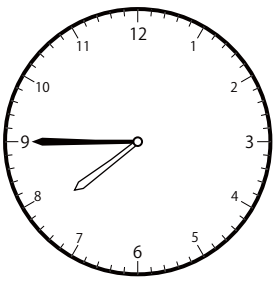

（　　）

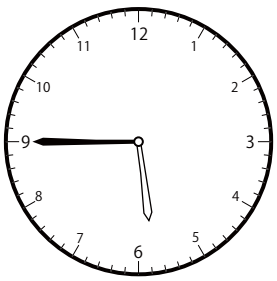

（　　）

○○時15分 単位の時計を見つけよう【C1】

問題と同じ時間の時計を見つけて（　）に○をつけましょう。

答え

① 9時 0分の時計を見つけよう

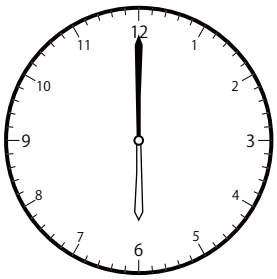

（　　）

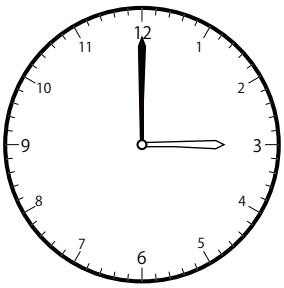

（　　）

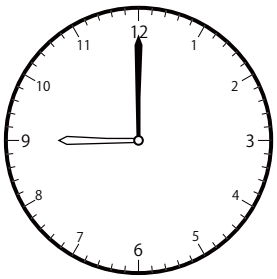

（○）

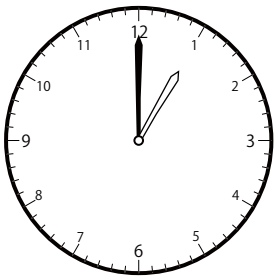

（　　）

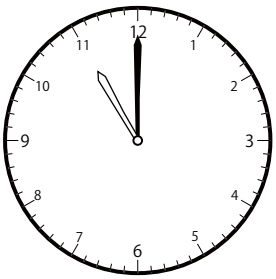

（　　）

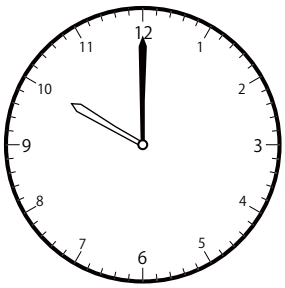

（　　）

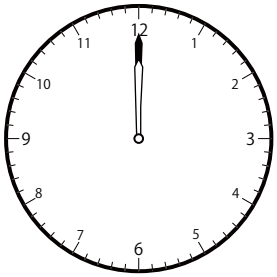

（　　）

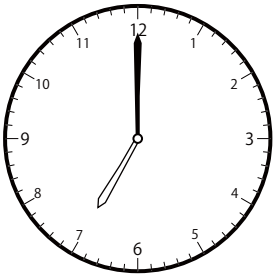

（　　）

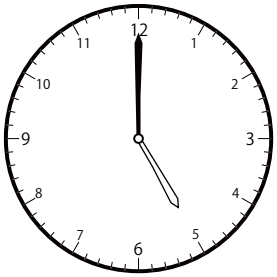

（　　）

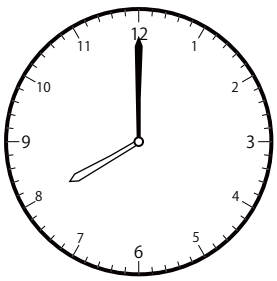

（　　）

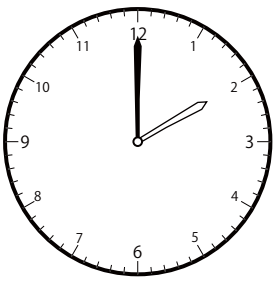

（　　）

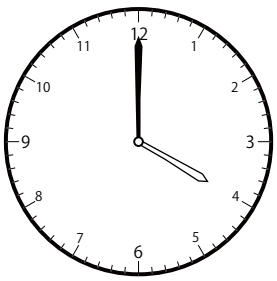

（　　）

○○時15分 単位の時計を見つけよう【C1】
問題と同じ時間の時計を見つけて（　）に○をつけましょう。

答え

① 3時 30分の時計を見つけよう

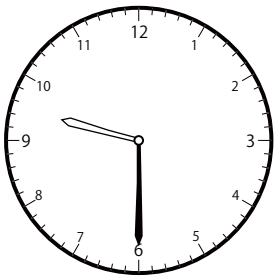
（　　）

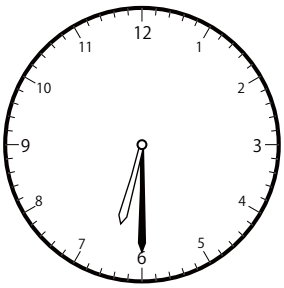
（　　）

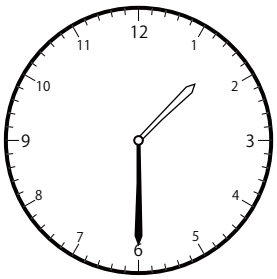
（　　）

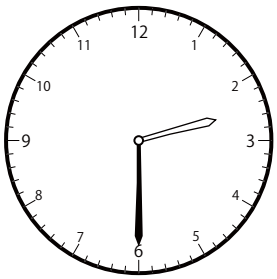
（　　）

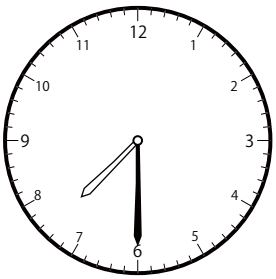
（　　）

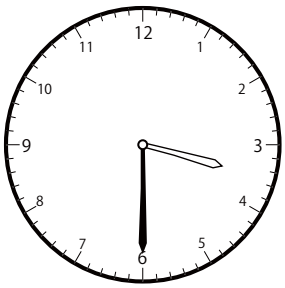
（○）

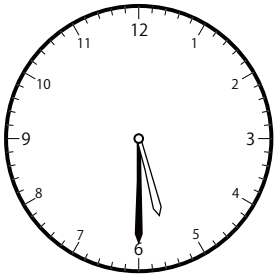
（　　）

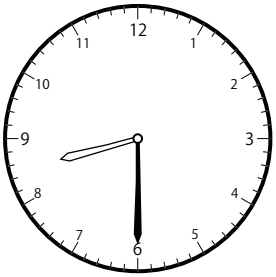
（　　）

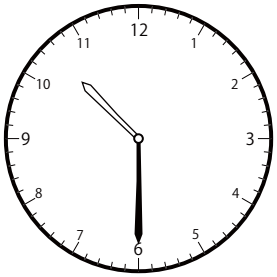
（　　）

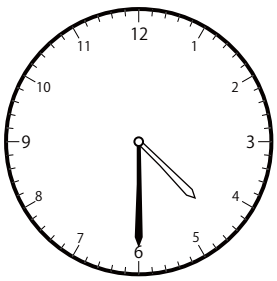
（　　）

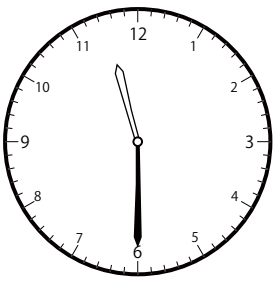
（　　）

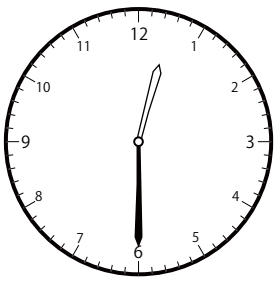
（　　）

○○時15分 単位の時計を見つけよう【C1】

問題と同じ時間の時計を見つけて（　）に○をつけましょう。

答え

① 7時 0分の時計を見つけよう

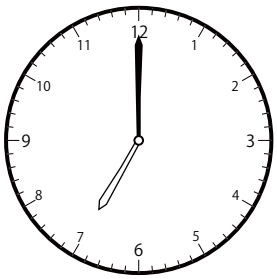

（○）

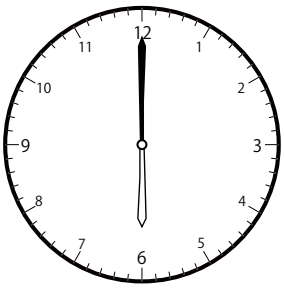

（　）

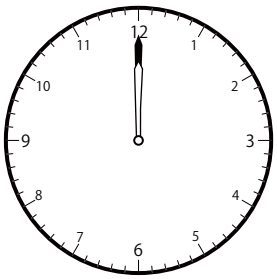

（　）

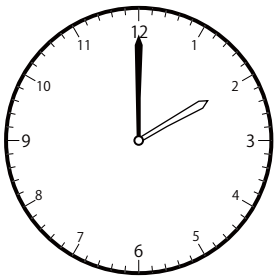

（　）

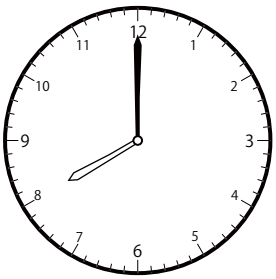

（　）

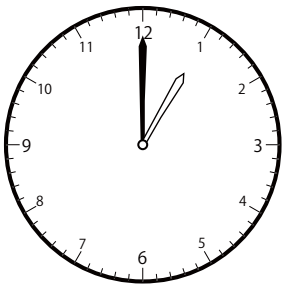

（　）

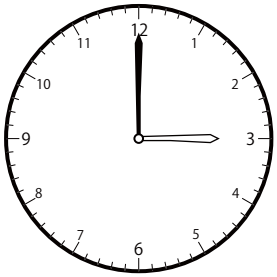

（　）

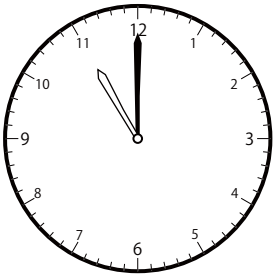

（　）

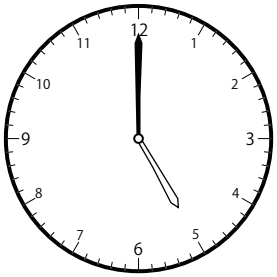

（　）

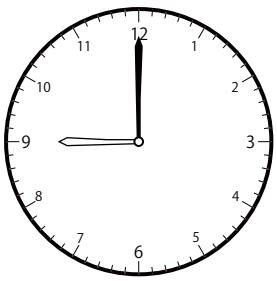

（　）

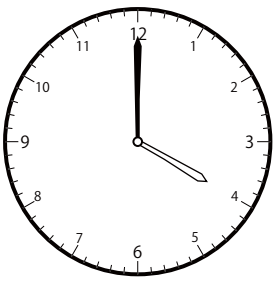

（　）

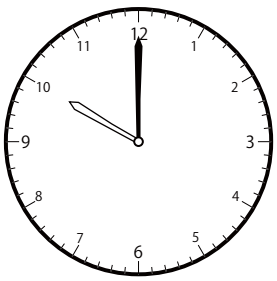

（　）

○○時15分 単位の時計を見つけよう【C1】

問題と同じ時間の時計を見つけて（　）に○をつけましょう。

答え

① 2時 15分の時計を見つけよう

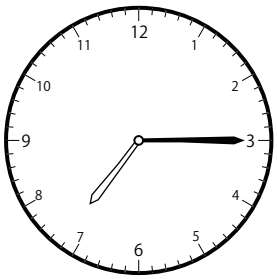

（　　）

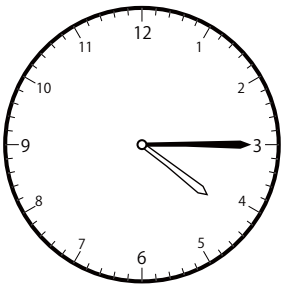

（　　）

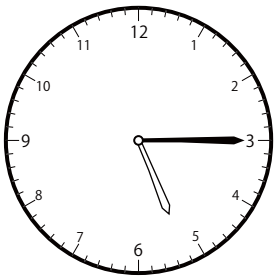

（　　）

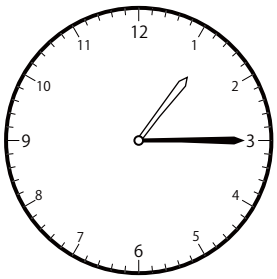

（　　）

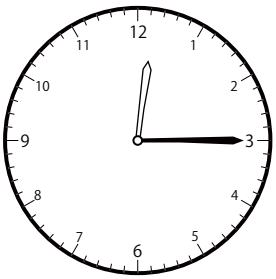

（　　）

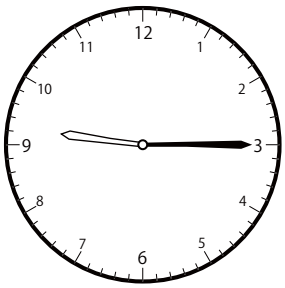

（　　）

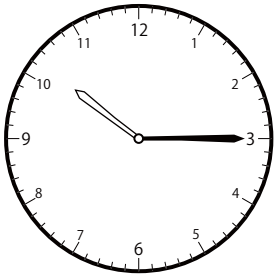

（　　）

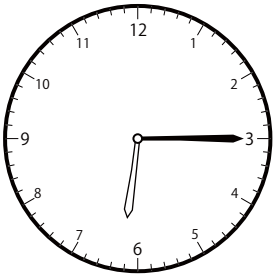

（　　）

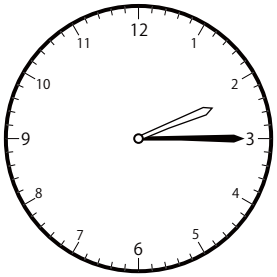

（○）

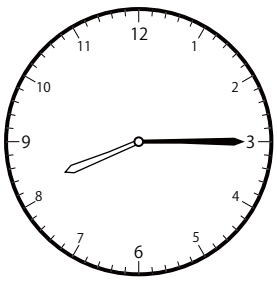

（　　）

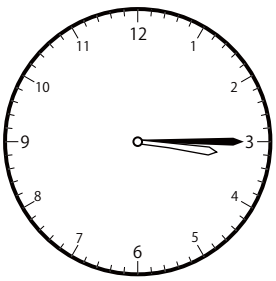

（　　）

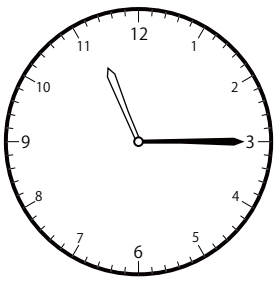

（　　）

○○時15分 単位の時計を見つけよう【C1】

問題と同じ時間の時計を見つけて（　）に○をつけましょう。

答え

① 4時 30分の時計を見つけよう

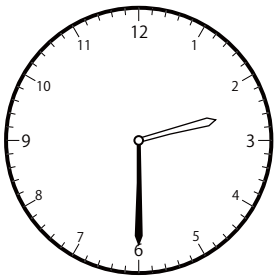

（　　）

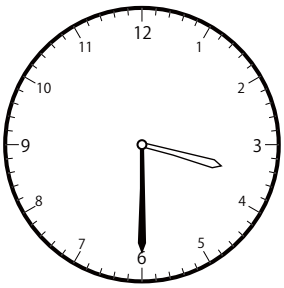

（　　）

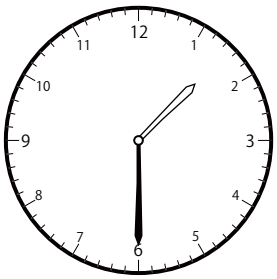

（　　）

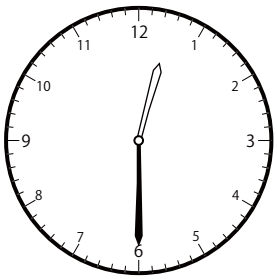

（　　）

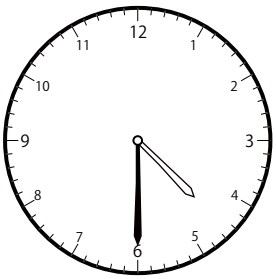

（○）

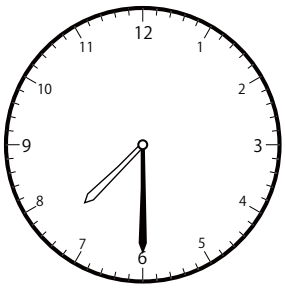

（　　）

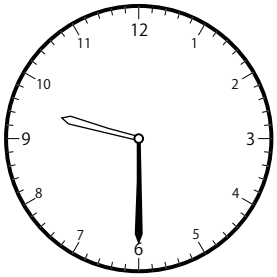

（　　）

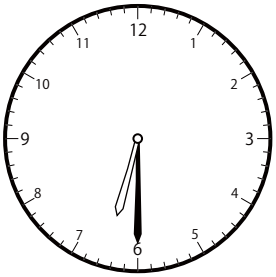

（　　）

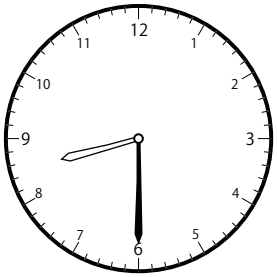

（　　）

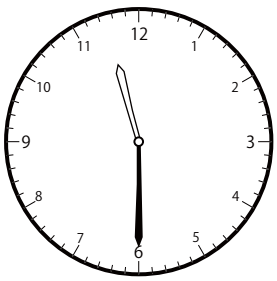

（　　）

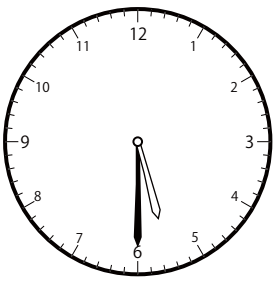

（　　）

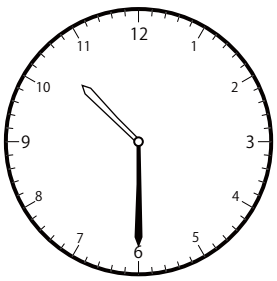

（　　）

○○時15分 単位の時計を見つけよう【C1】

問題と同じ時間の時計を見つけて（　）に○をつけましょう。

答え

① 12時 15分の時計を見つけよう

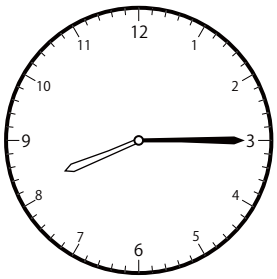

（　　）

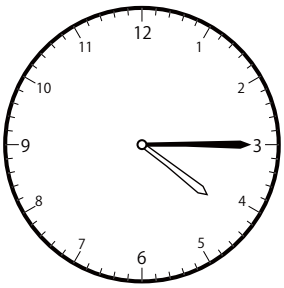

（　　）

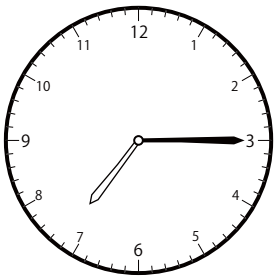

（　　）

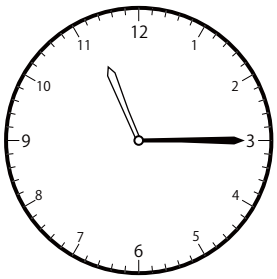

（　　）

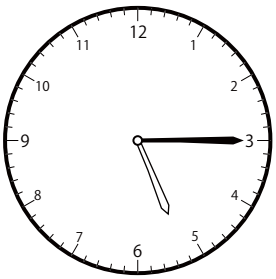

（　　）

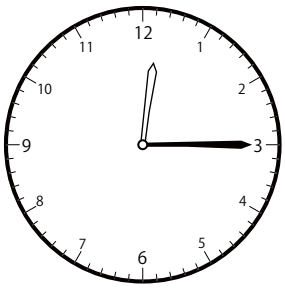

（○）

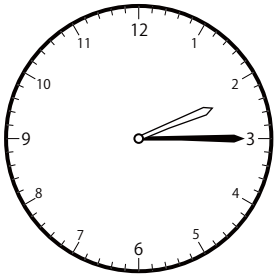

（　　）

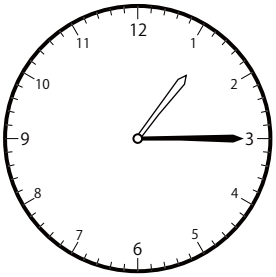

（　　）

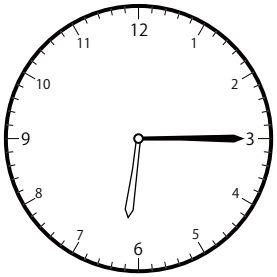

（　　）

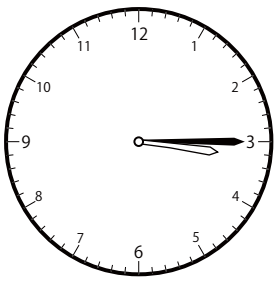

（　　）

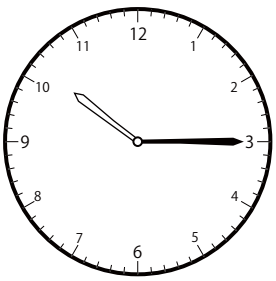

（　　）

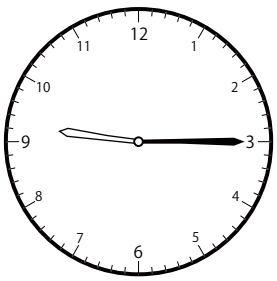

（　　）

○○時15分 単位の時計を見つけよう【C1】

問題と同じ時間の時計を見つけて（　）に○をつけましょう。

答え

① 6時 15分の時計を見つけよう

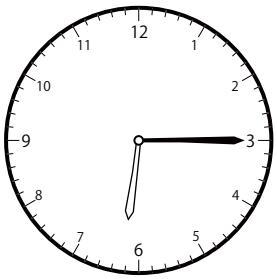

（○）

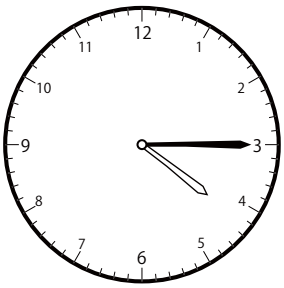

（　）

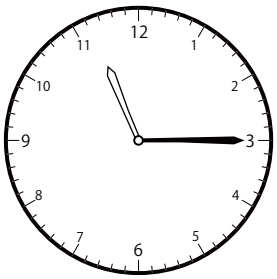

（　）

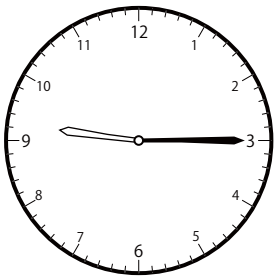

（　）

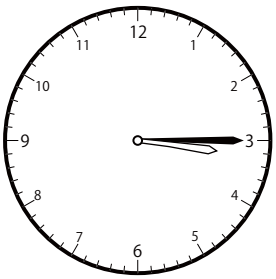

（　）

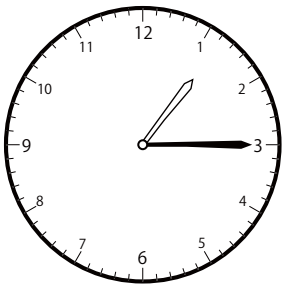

（　）

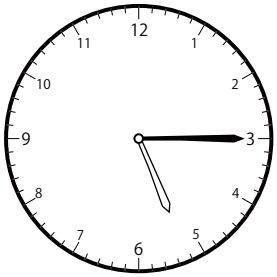

（　）

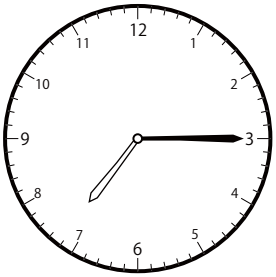

（　）

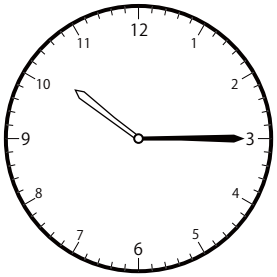

（　）

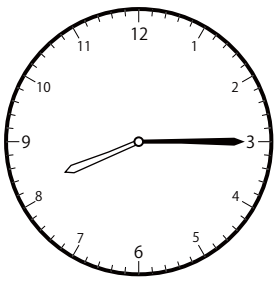

（　）

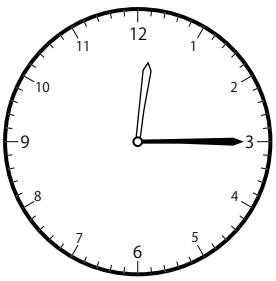

（　）

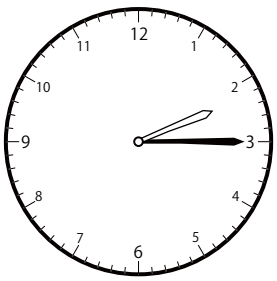

（　）

○○時15分 単位の時計を見つけよう【C1】

問題と同じ時間の時計を見つけて（　）に○をつけましょう。

答え

① 2時 0分の時計を見つけよう

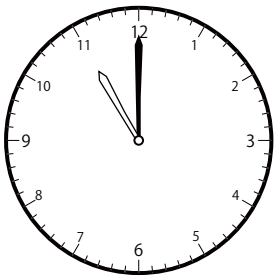

（　　）

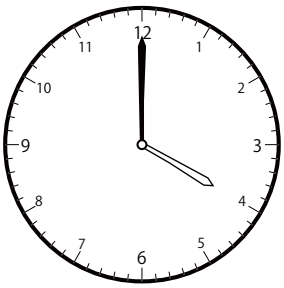

（　　）

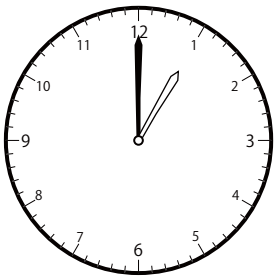

（　　）

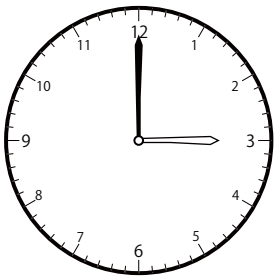

（　　）

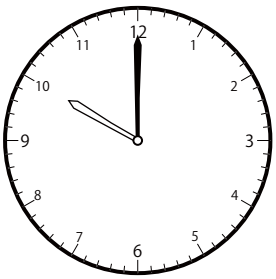

（　　）

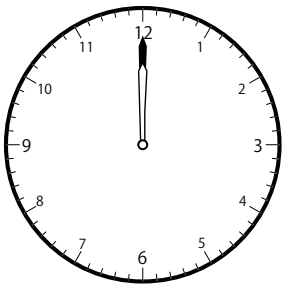

（　　）

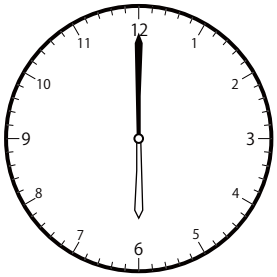

（　　）

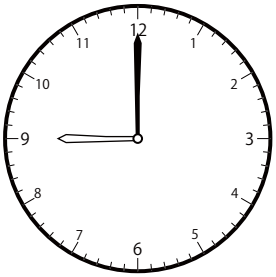

（　　）

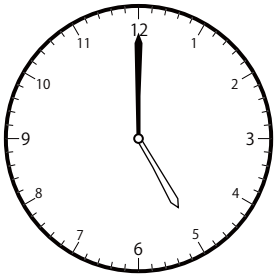

（　　）

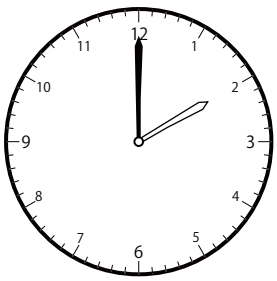

（○）

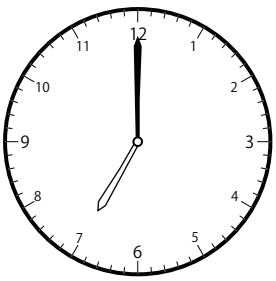

（　　）

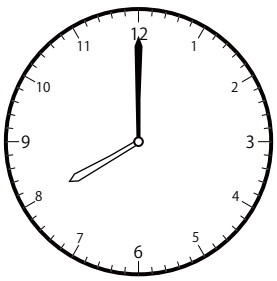

（　　）

○○時15分 単位の時計を見つけよう【C1】

問題と同じ時間の時計を見つけて（　）に○をつけましょう。

答え

① 6時 0分の時計を見つけよう

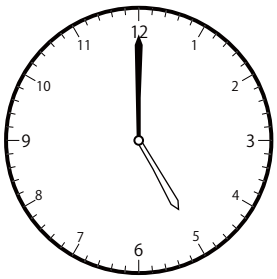

（　　）

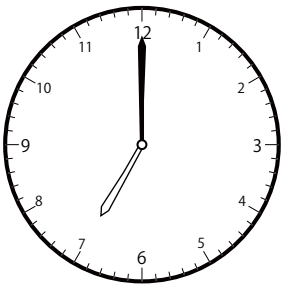

（　　）

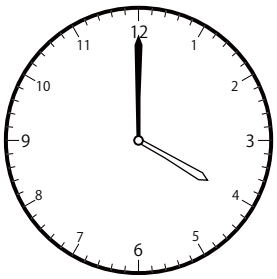

（　　）

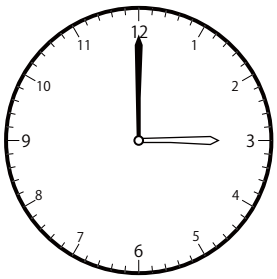

（　　）

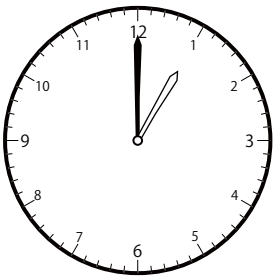

（　　）

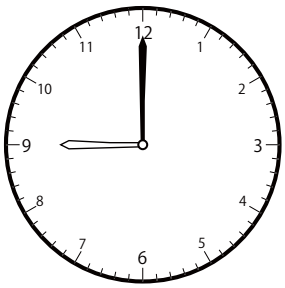

（　　）

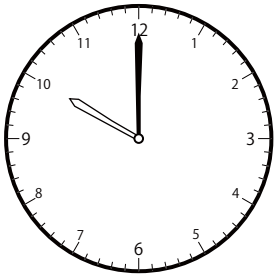

（　　）

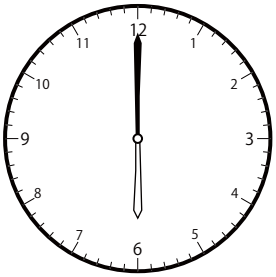

（○）

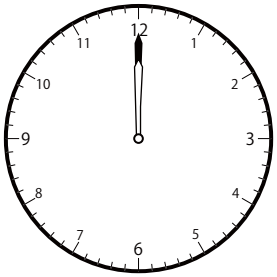

（　　）

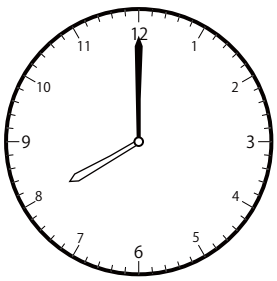

（　　）

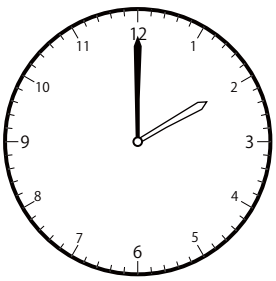

（　　）

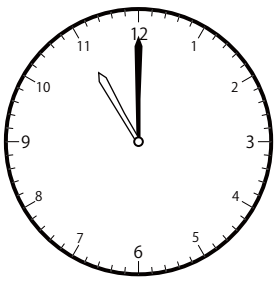

（　　）

○○時15分 単位の時計を見つけよう【C1】

問題と同じ時間の時計を見つけて（　）に○をつけましょう。

答え

① 9時45分の時計を見つけよう

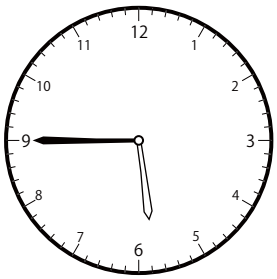

（　　）

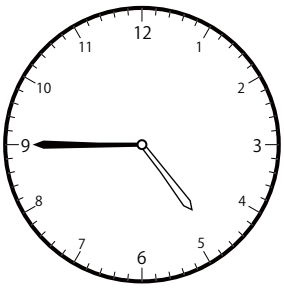

（　　）

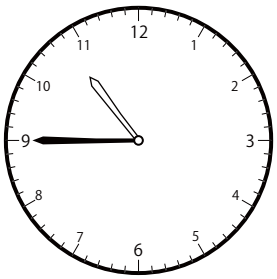

（　　）

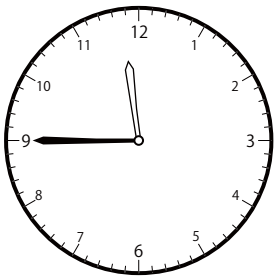

（　　）

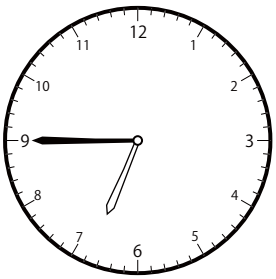

（　　）

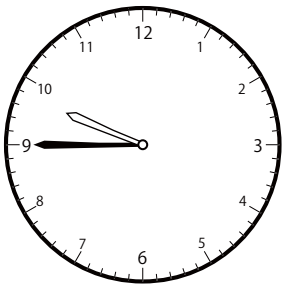

（○）

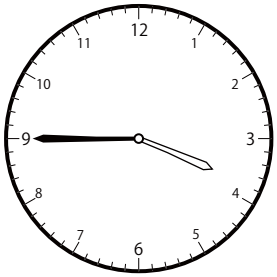

（　　）

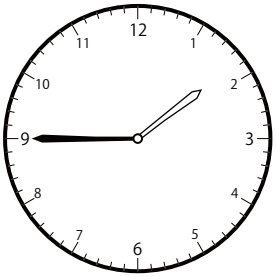

（　　）

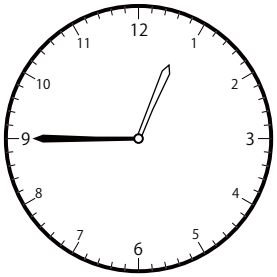

（　　）

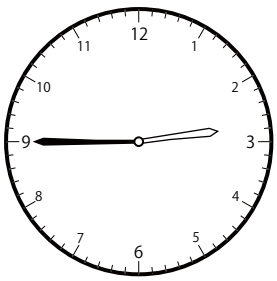

（　　）

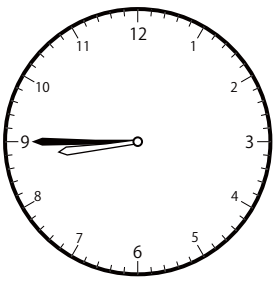

（　　）

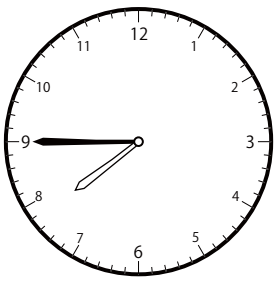

（　　）

○○時15分 単位の時計を見つけよう【C1】

問題と同じ時間の時計を見つけて（　）に○をつけましょう。

答え

① 2時 30分の時計を見つけよう

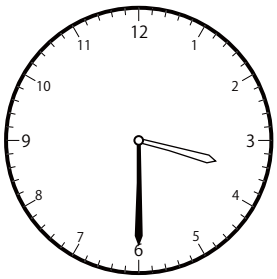

（　　）

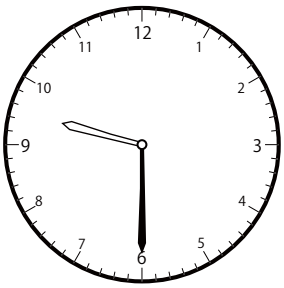

（　　）

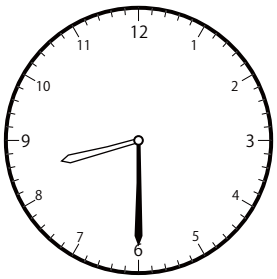

（　　）

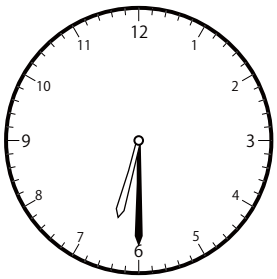

（　　）

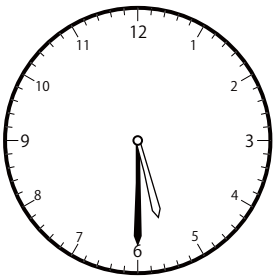

（　　）

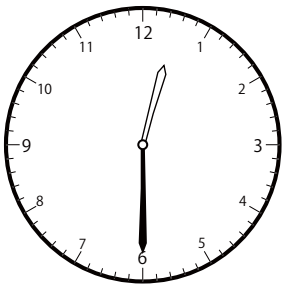

（　　）

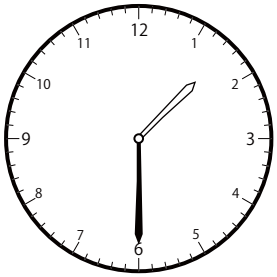

（　　）

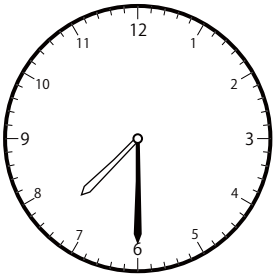

（　　）

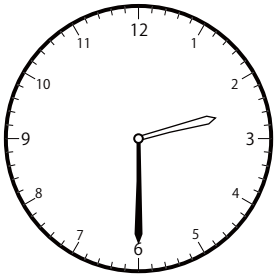

（○）

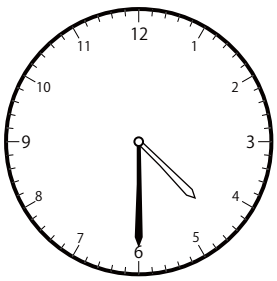

（　　）

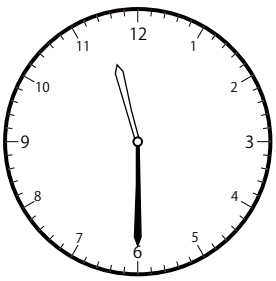

（　　）

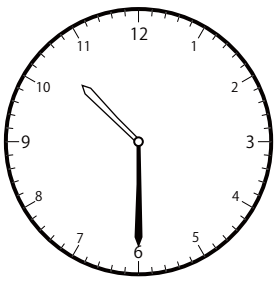

（　　）

○○時15分 単位の時計を見つけよう【C1】
問題と同じ時間の時計を見つけて（　）に○をつけましょう。

答え

① 5時45分の時計を見つけよう

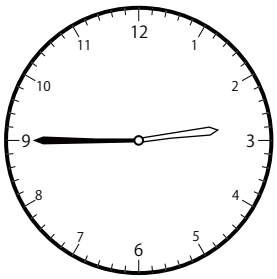
（　　）

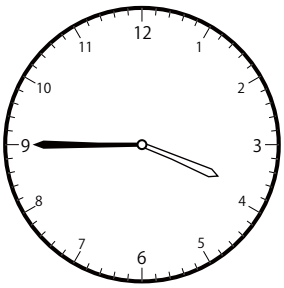
（　　）

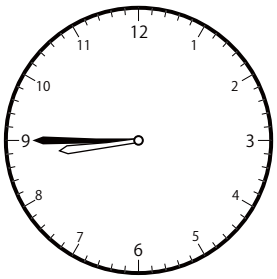
（　　）

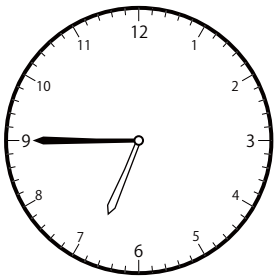
（　　）

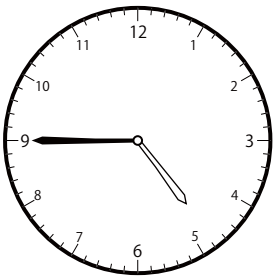
（　　）

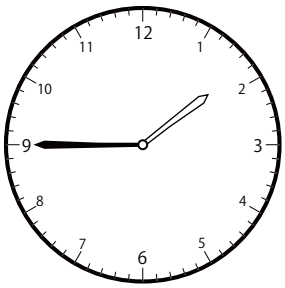
（　　）

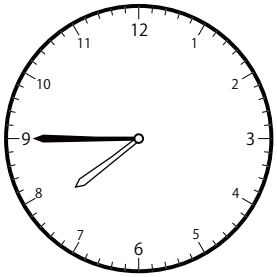
（　　）

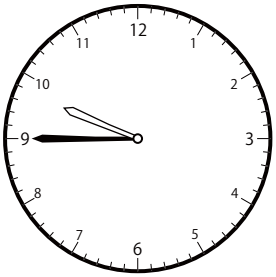
（　　）

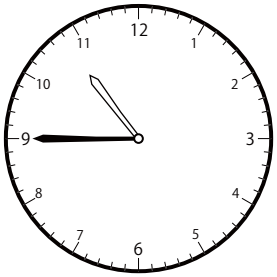
（　　）

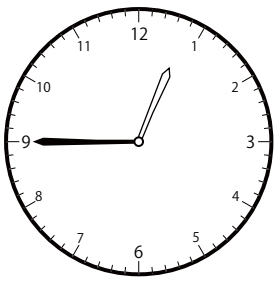
（　　）

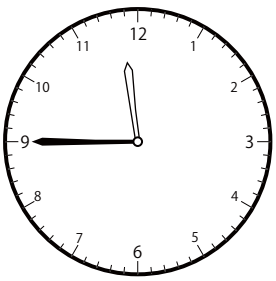
（　　）

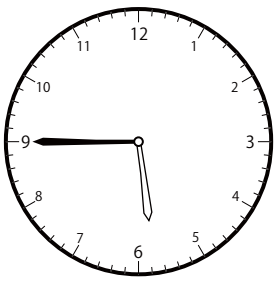
（○）

○○時15分 単位の時計を見つけよう【C1】

問題と同じ時間の時計を見つけて（　）に○をつけましょう。

答え

① 2時 45分の時計を見つけよう

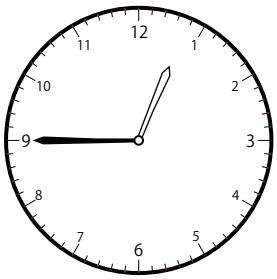

（　　）

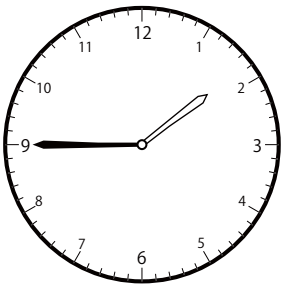

（　　）

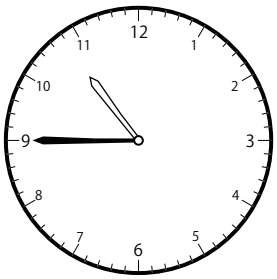

（　　）

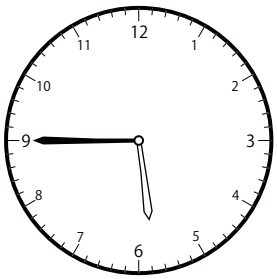

（　　）

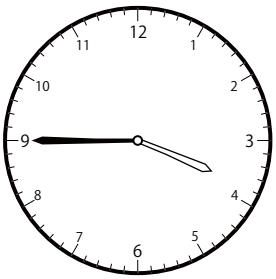

（　　）

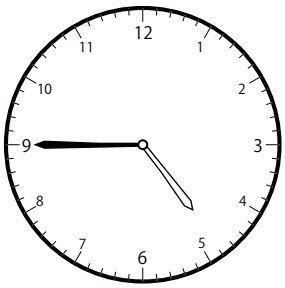

（　　）

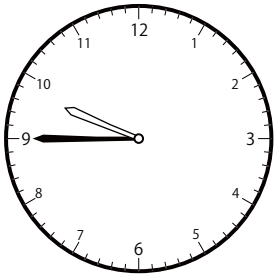

（　　）

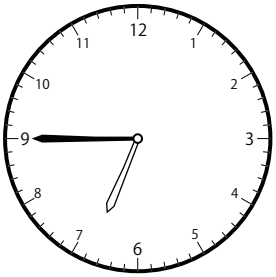

（　　）

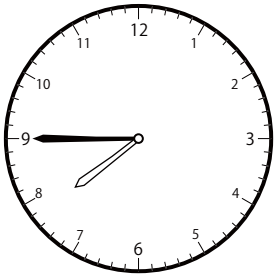

（　　）

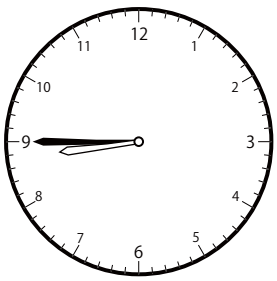

（　　）

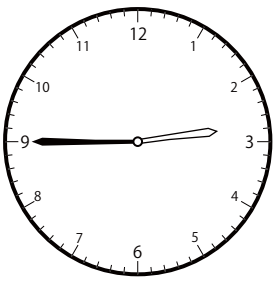

（○）

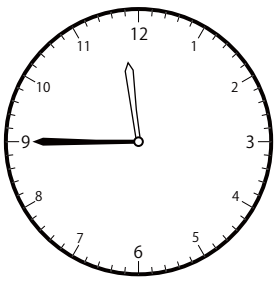

（　　）

○○時15分 単位の時計を見つけよう【C1】

問題と同じ時間の時計を見つけて（　）に○をつけましょう。

答え

① 8時 15分の時計を見つけよう

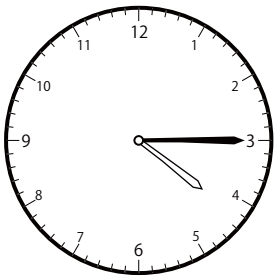

（　　）

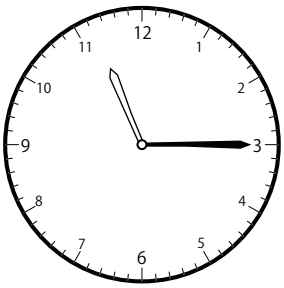

（　　）

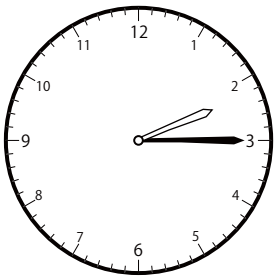

（　　）

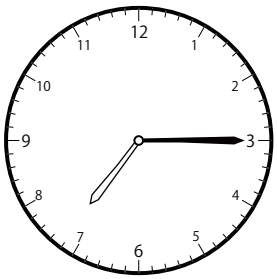

（　　）

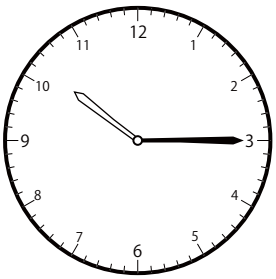

（　　）

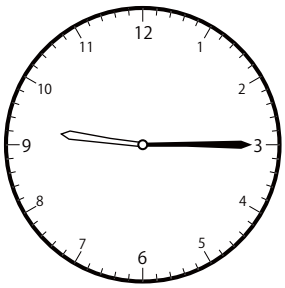

（　　）

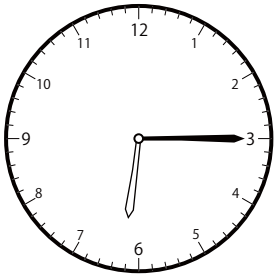

（　　）

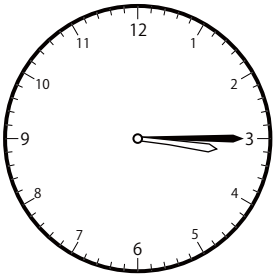

（　　）

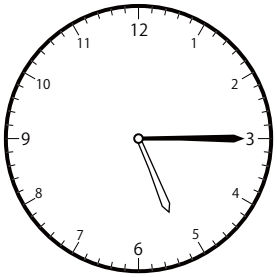

（　　）

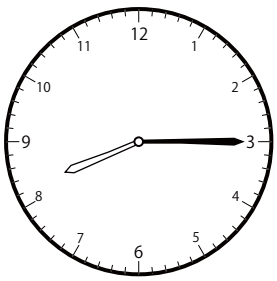

（○）

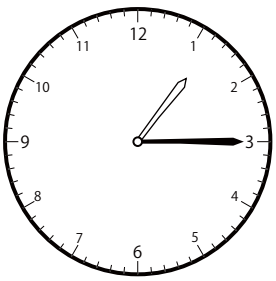

（　　）

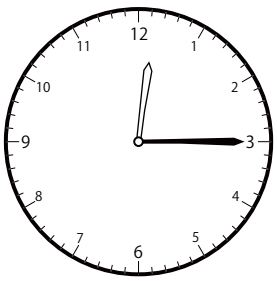

（　　）

○○時15分 単位の時計を見つけよう【C1】

問題と同じ時間の時計を見つけて（　）に○をつけましょう。

答え

① 10時 45分の時計を見つけよう

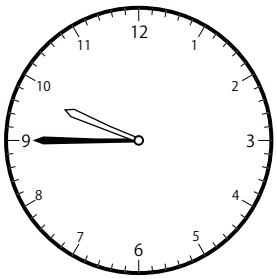

（　　）

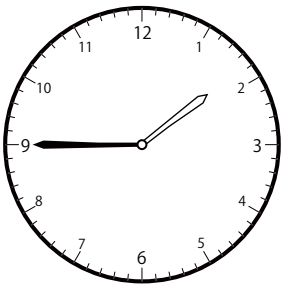

（　　）

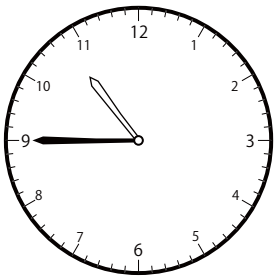

（○）

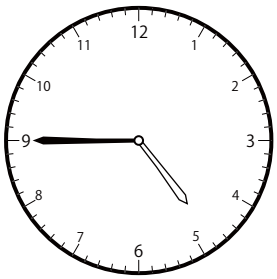

（　　）

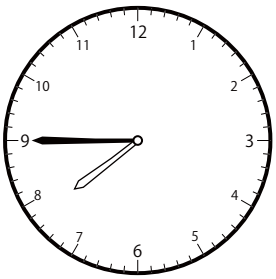

（　　）

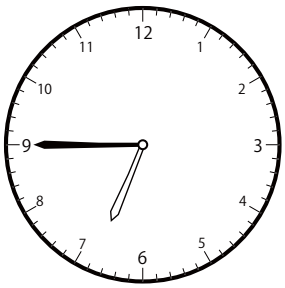

（　　）

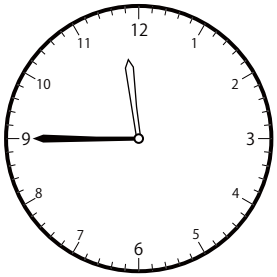

（　　）

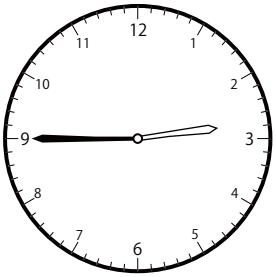

（　　）

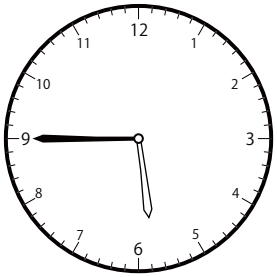

（　　）

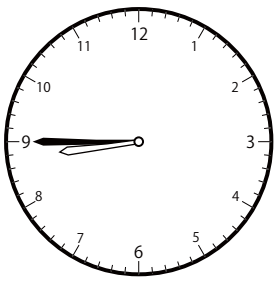

（　　）

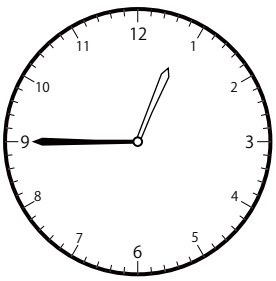

（　　）

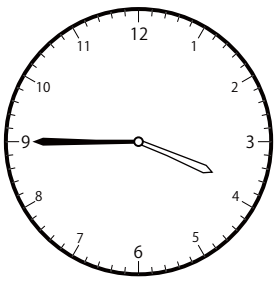

（　　）

○○時15分 単位の時計を見つけよう【C1】

問題と同じ時間の時計を見つけて（　）に○をつけましょう。

答え

① 1時 30分の時計を見つけよう

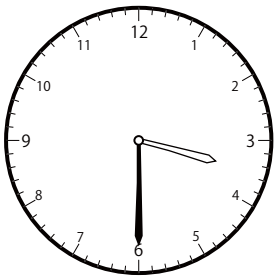

（　　）

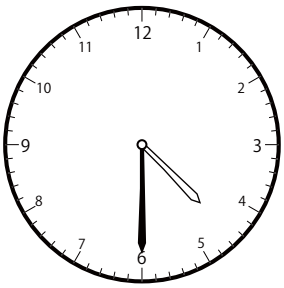

（　　）

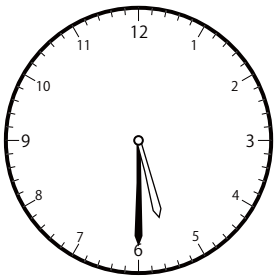

（　　）

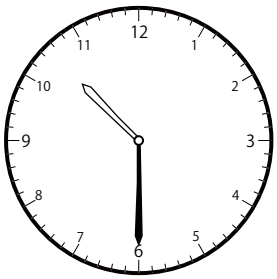

（　　）

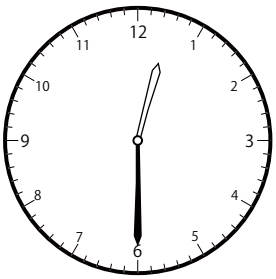

（　　）

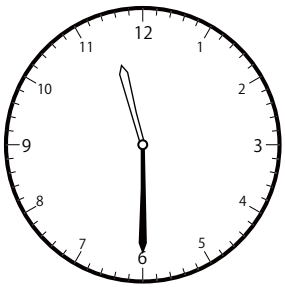

（　　）

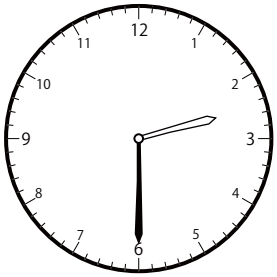

（　　）

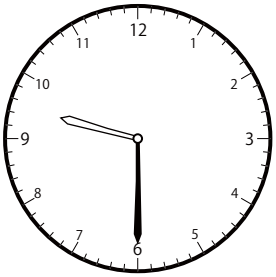

（　　）

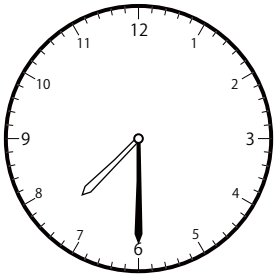

（　　）

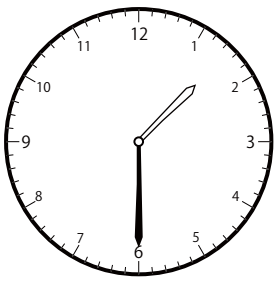

（○）

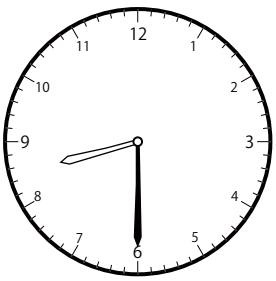

（　　）

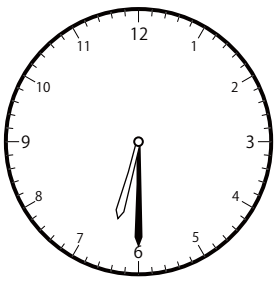

（　　）

○○時15分 単位の時計を見つけよう【C1】

問題と同じ時間の時計を見つけて（　）に○をつけましょう。

答え

① 6時 30分の時計を見つけよう

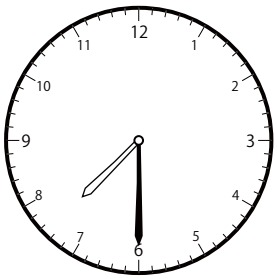

（　　）

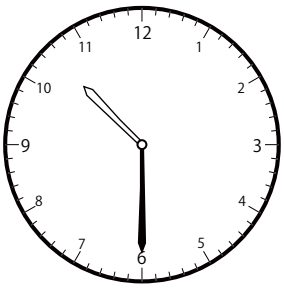

（　　）

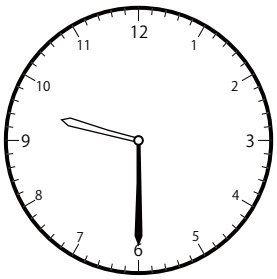

（　　）

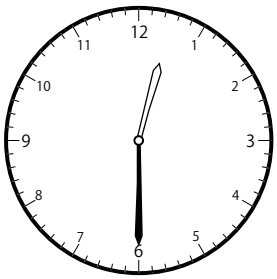

（　　）

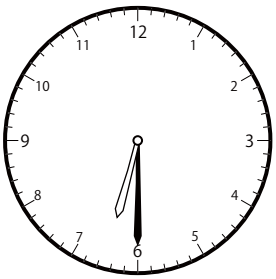

（○）

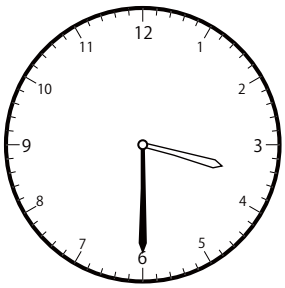

（　　）

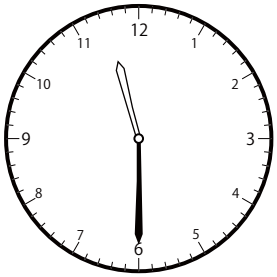

（　　）

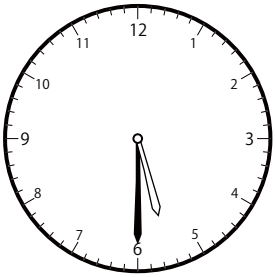

（　　）

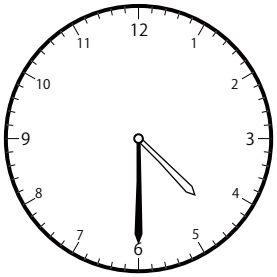

（　　）

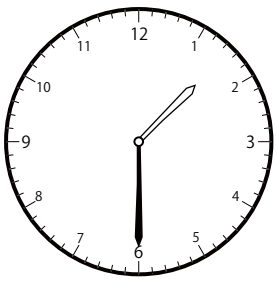

（　　）

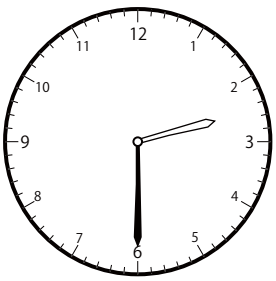

（　　）

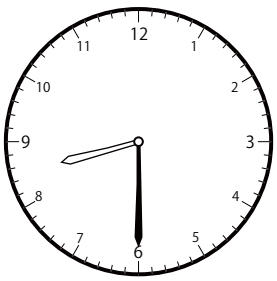

（　　）

○○時15分 単位の時計を見つけよう【C1】

問題と同じ時間の時計を見つけて（　）に○をつけましょう。

答え

① 9時30分の時計を見つけよう

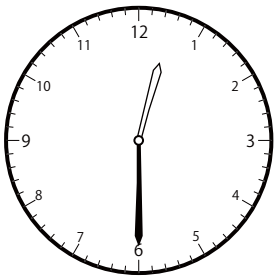

（　　）

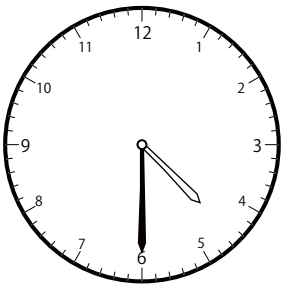

（　　）

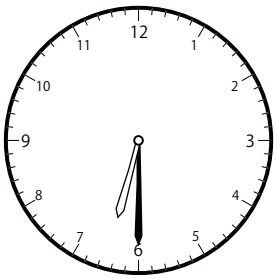

（　　）

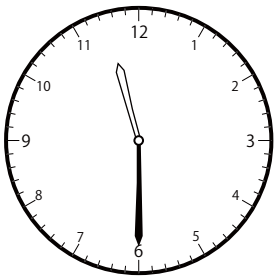

（　　）

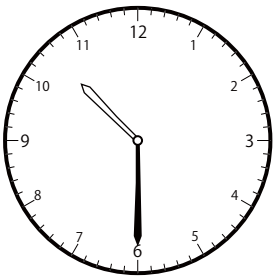

（　　）

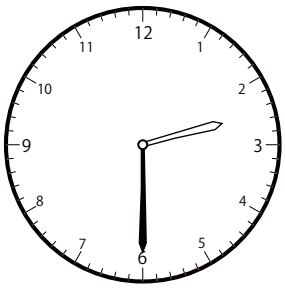

（　　）

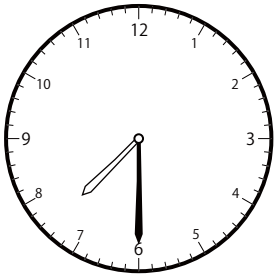

（　　）

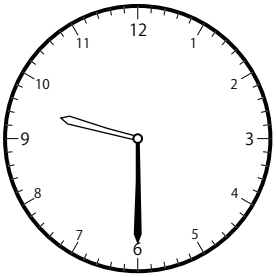

（○）

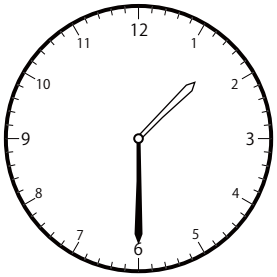

（　　）

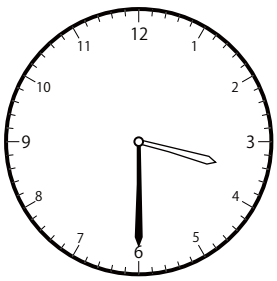

（　　）

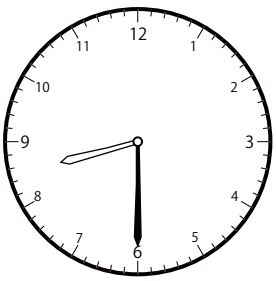

（　　）

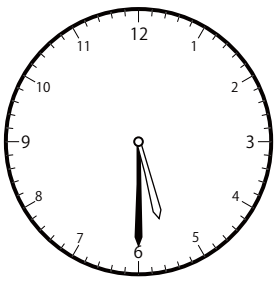

（　　）

○○時15分 単位の時計を見つけよう【C1】

問題と同じ時間の時計を見つけて（　）に○をつけましょう。

答え

① 7時45分の時計を見つけよう

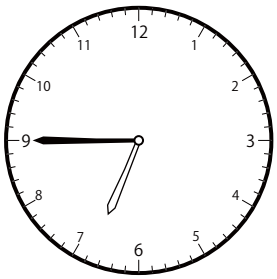

（　　）

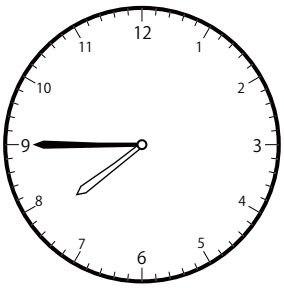

（○）

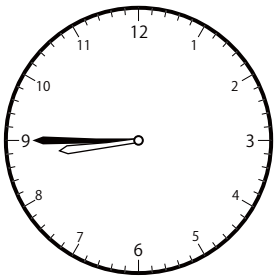

（　　）

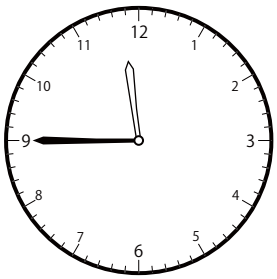

（　　）

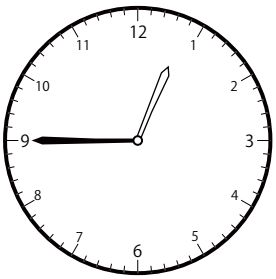

（　　）

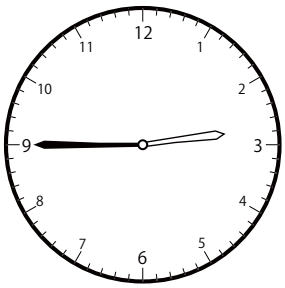

（　　）

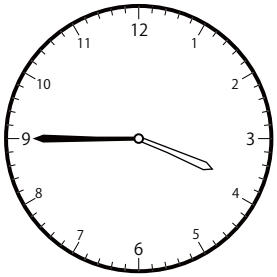

（　　）

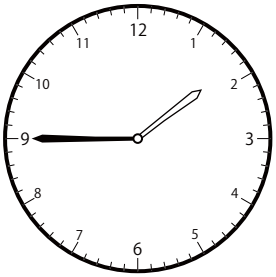

（　　）

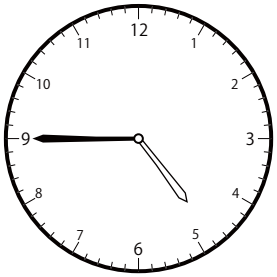

（　　）

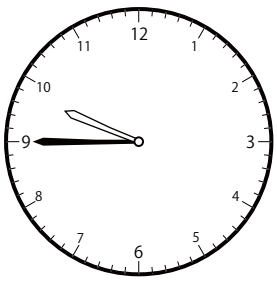

（　　）

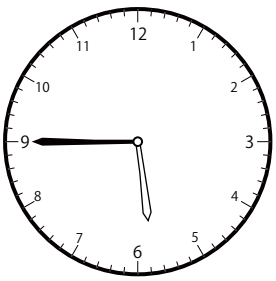

（　　）

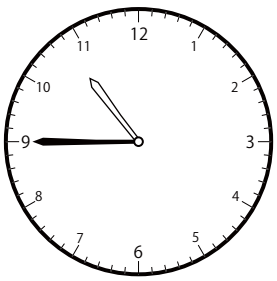

（　　）

○○時15分 単位の時計を見つけよう【C1】

問題と同じ時間の時計を見つけて（　）に○をつけましょう。

答え

① 11時 15分の時計を見つけよう

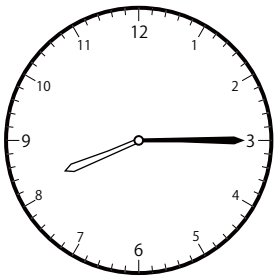

（　　）

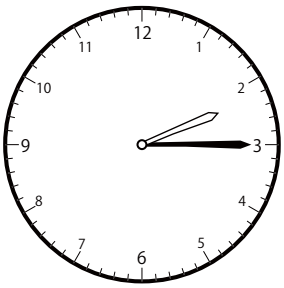

（　　）

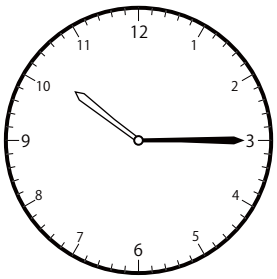

（　　）

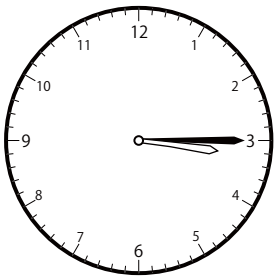

（　　）

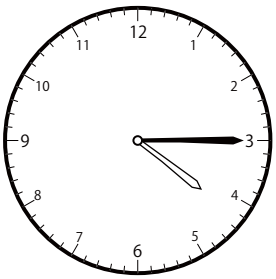

（　　）

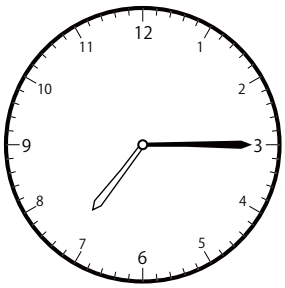

（　　）

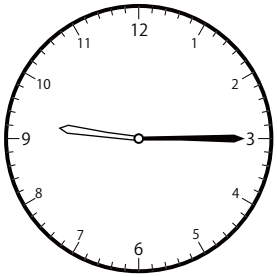

（　　）

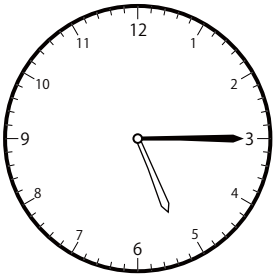

（　　）

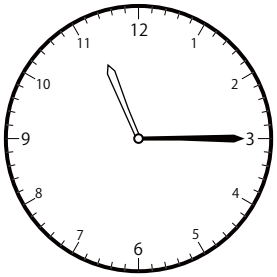

（○）

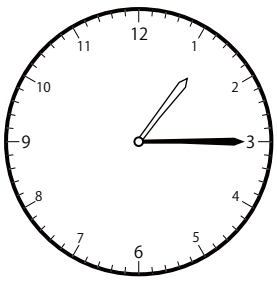

（　　）

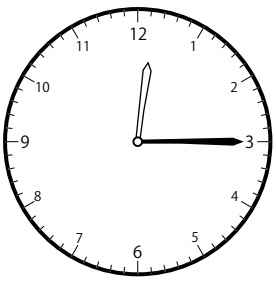

（　　）

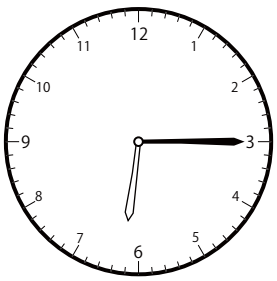

（　　）

○○時15分 単位の時計を見つけよう【C1】

問題と同じ時間の時計を見つけて（　）に○をつけましょう。

答え

① 3時 0分の時計を見つけよう

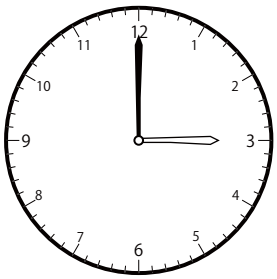

（○）

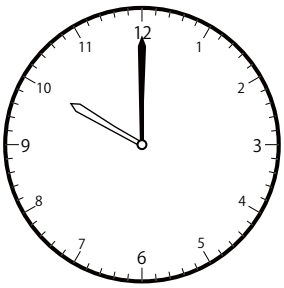

（　）

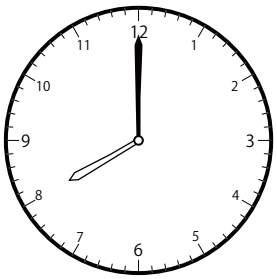

（　）

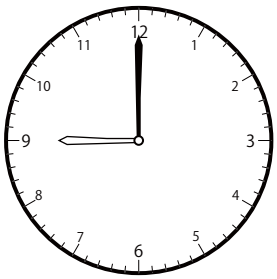

（　）

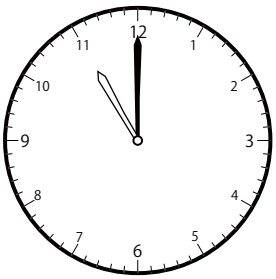

（　）

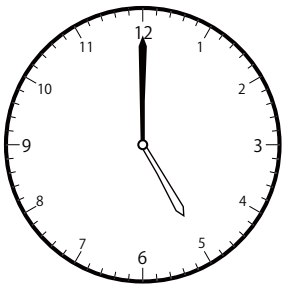

（　）

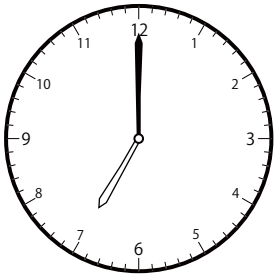

（　）

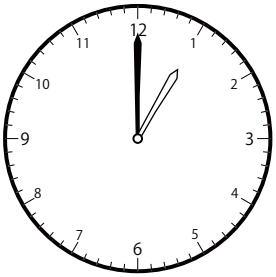

（　）

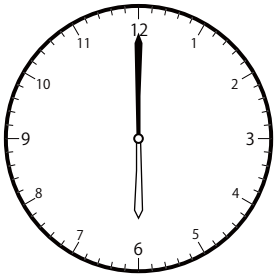

（　）

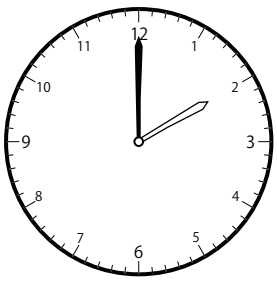

（　）

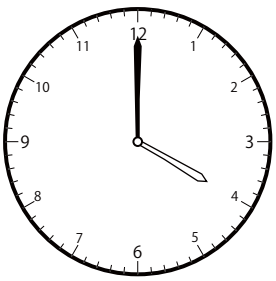

（　）

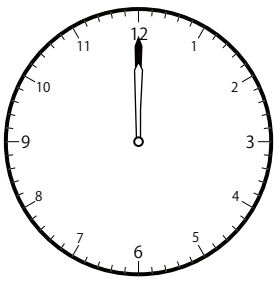

（　）

○○時15分 単位の時計を見つけよう【C1】

問題と同じ時間の時計を見つけて（　）に○をつけましょう。

答え

① 1時 0分の時計を見つけよう

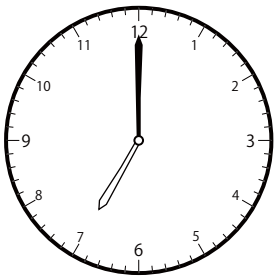

（　　）

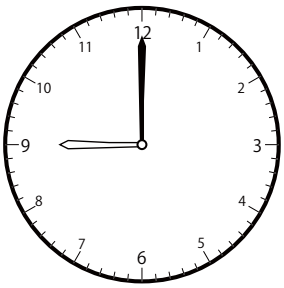

（　　）

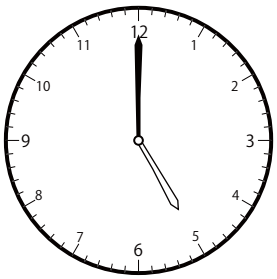

（　　）

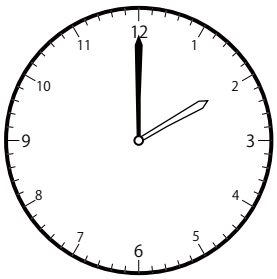

（　　）

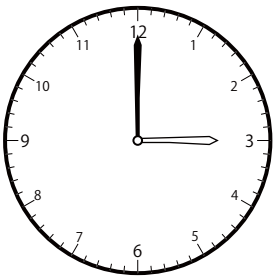

（　　）

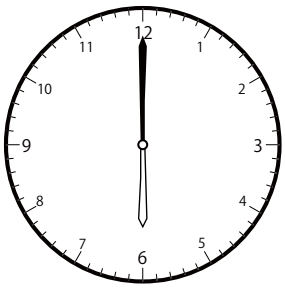

（　　）

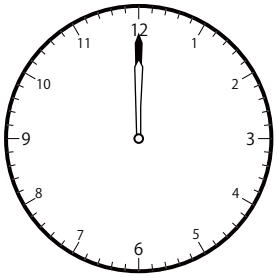

（　　）

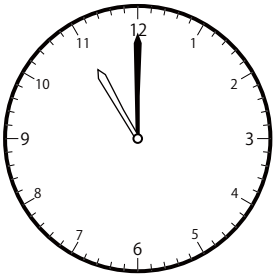

（　　）

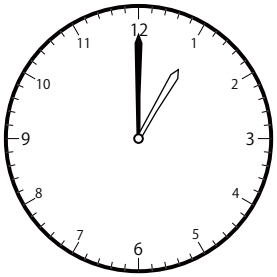

（○）

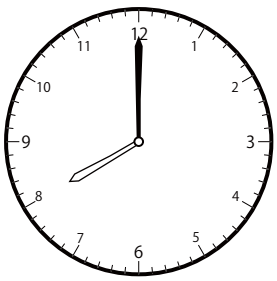

（　　）

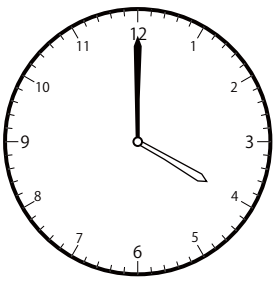

（　　）

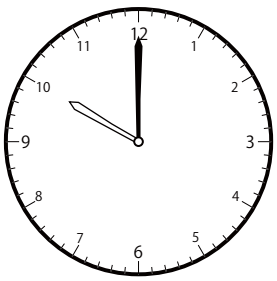

（　　）

○○時15分 単位の時計を見つけよう【C1】

問題と同じ時間の時計を見つけて（　）に○をつけましょう。

答え

① 10時 30分の時計を見つけよう

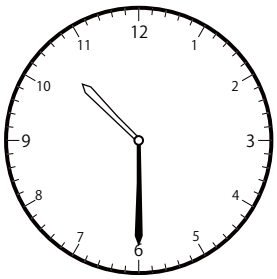

（○）

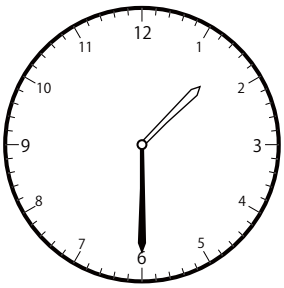

（　）

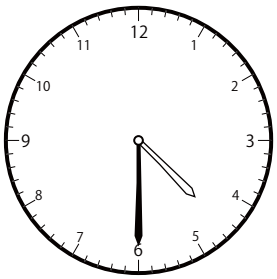

（　）

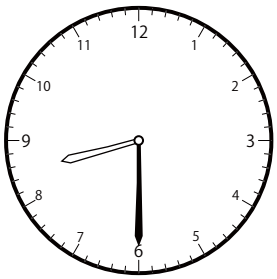

（　）

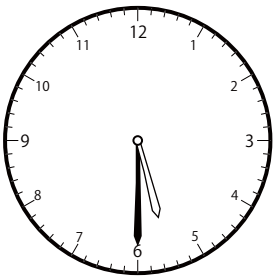

（　）

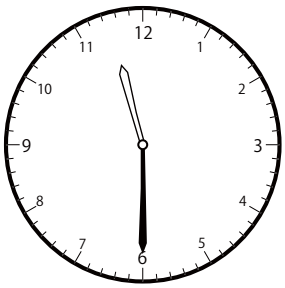

（　）

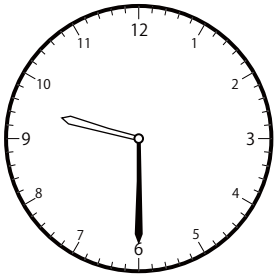

（　）

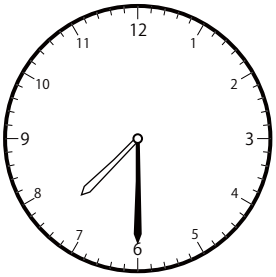

（　）

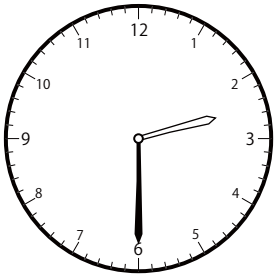

（　）

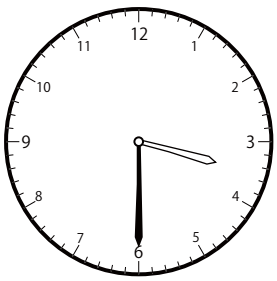

（　）

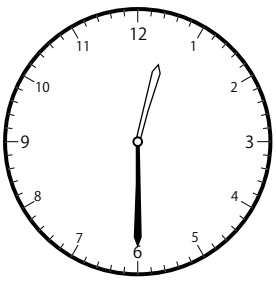

（　）

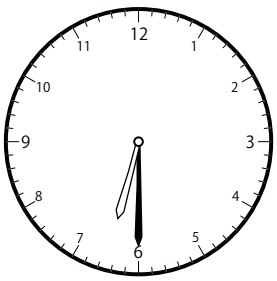

（　）

○○時15分 単位の時計を見つけよう【C1】

問題と同じ時間の時計を見つけて（　）に○をつけましょう。

答え

① 10時 0分の時計を見つけよう

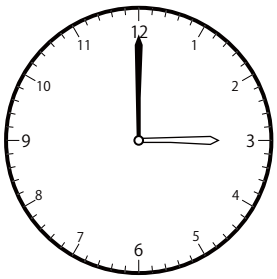

（　　）

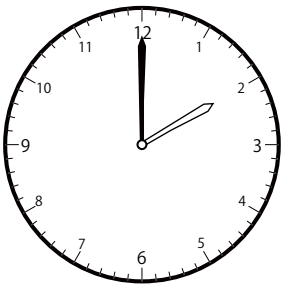

（　　）

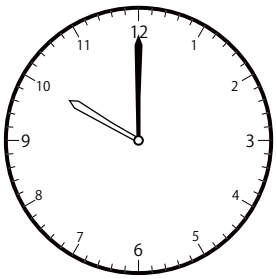

（○）

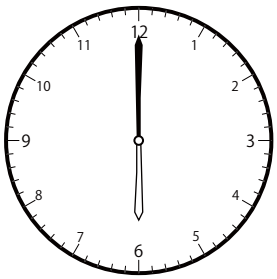

（　　）

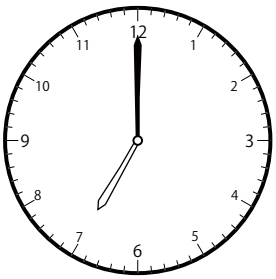

（　　）

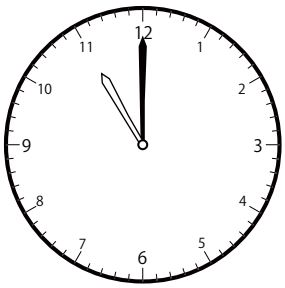

（　　）

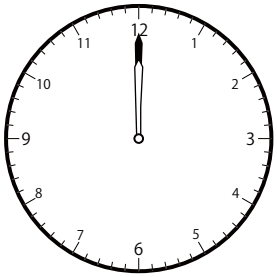

（　　）

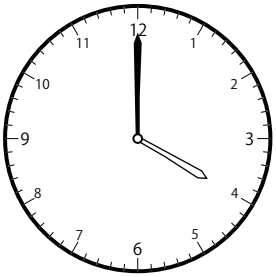

（　　）

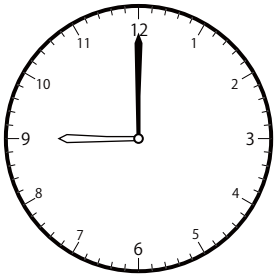

（　　）

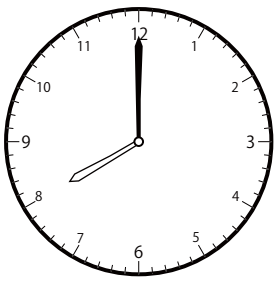

（　　）

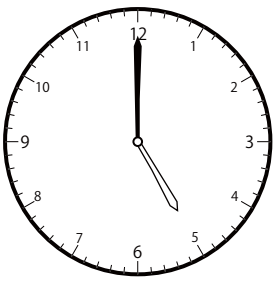

（　　）

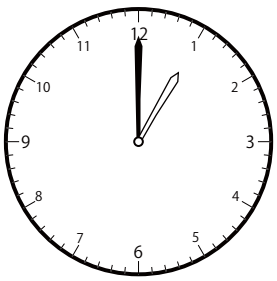

（　　）

○○時15分 単位の時計を見つけよう【C1】

問題と同じ時間の時計を見つけて（　）に○をつけましょう。

答え

① 4時45分の時計を見つけよう

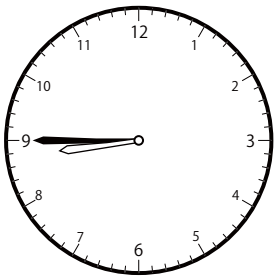

（　　）

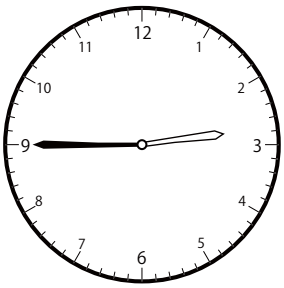

（　　）

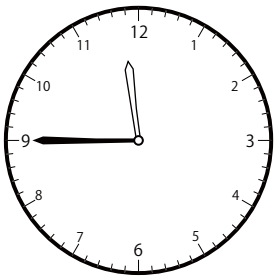

（　　）

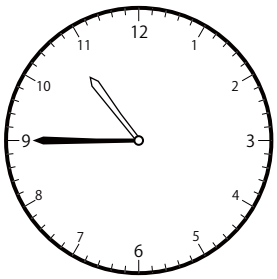

（　　）

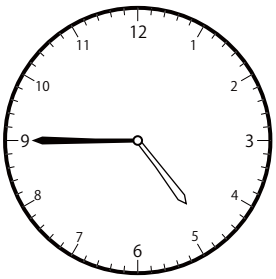

（○）

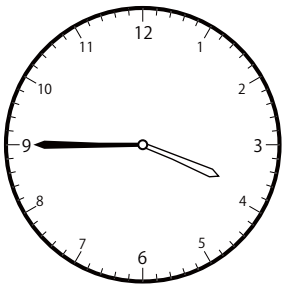

（　　）

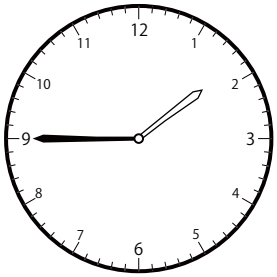

（　　）

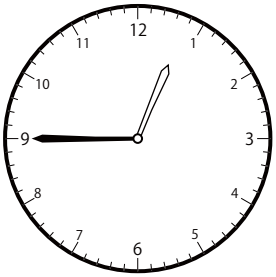

（　　）

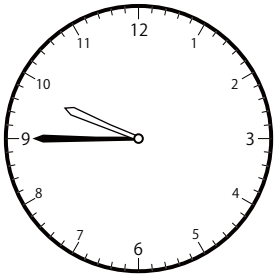

（　　）

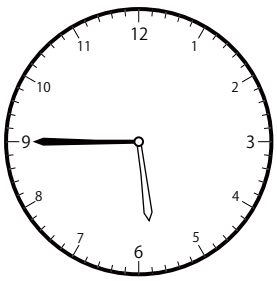

（　　）

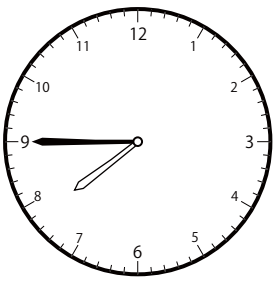

（　　）

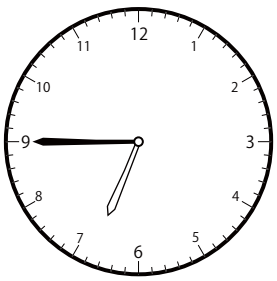

（　　）

○○時15分 単位の時計を見つけよう【C1】
問題と同じ時間の時計を見つけて（　）に○をつけましょう。

答え

① 8時45分の時計を見つけよう

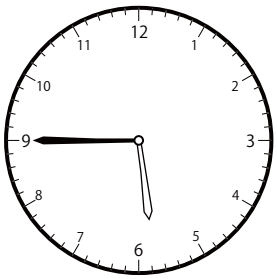
（　　）

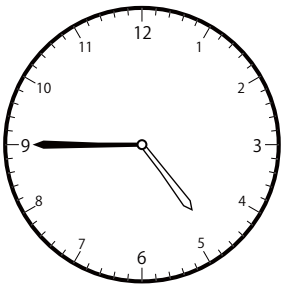
（　　）

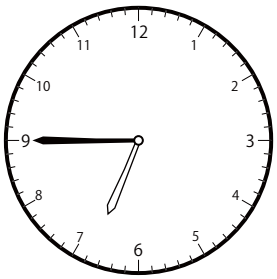
（　　）

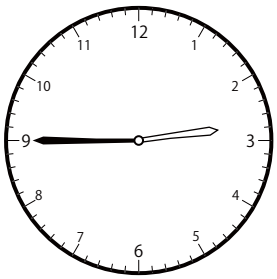
（　　）

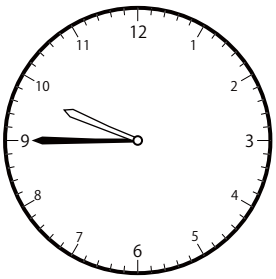
（　　）

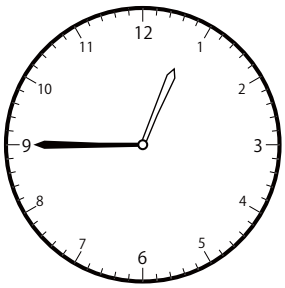
（　　）

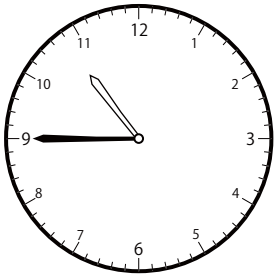
（　　）

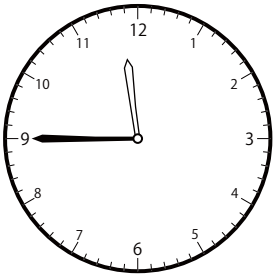
（　　）

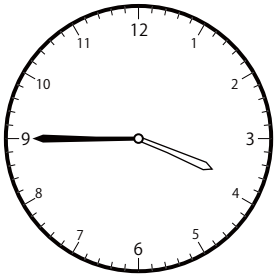
（　　）

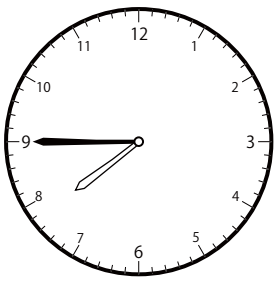
（　　）

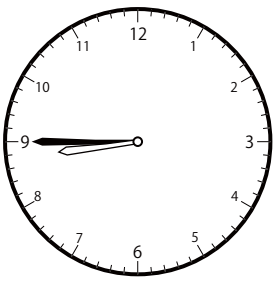
（○）

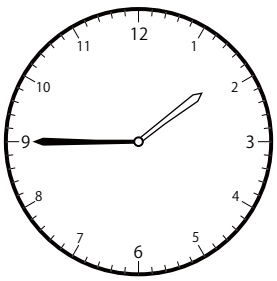
（　　）

○○時15分 単位の時計を見つけよう【C1】

問題と同じ時間の時計を見つけて（　）に○をつけましょう。

答え

① 6時45分の時計を見つけよう

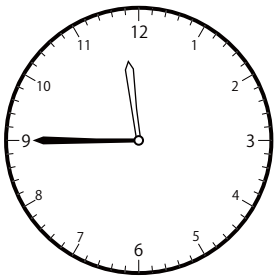

（　　）

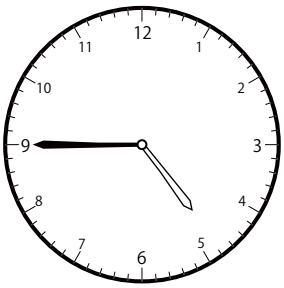

（　　）

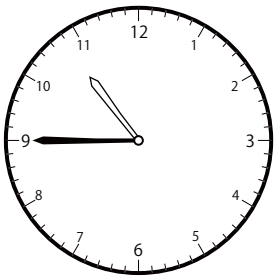

（　　）

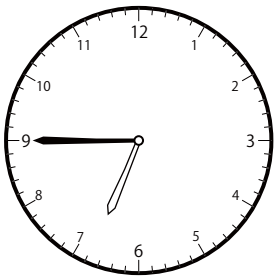

（○）

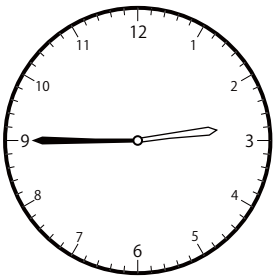

（　　）

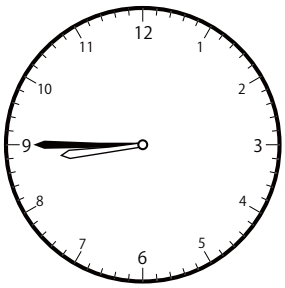

（　　）

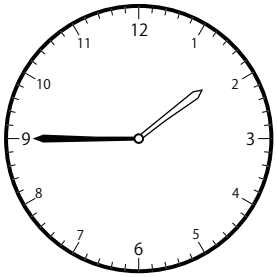

（　　）

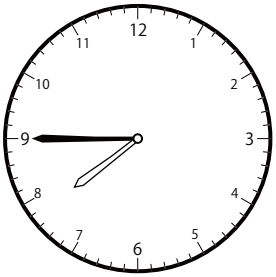

（　　）

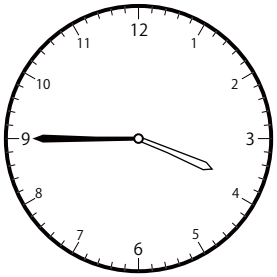

（　　）

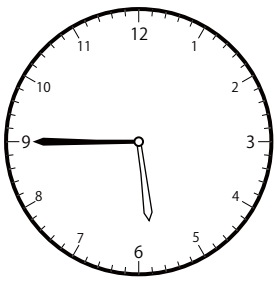

（　　）

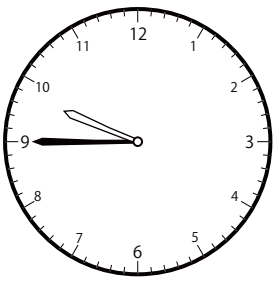

（　　）

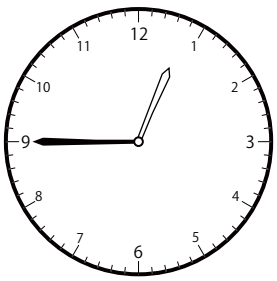

（　　）

○○時15分 単位の時計を見つけよう【C1】

問題と同じ時間の時計を見つけて（　）に○をつけましょう。

答え

① 8時 30分の時計を見つけよう

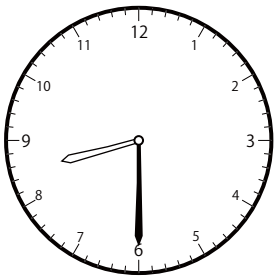

（○）

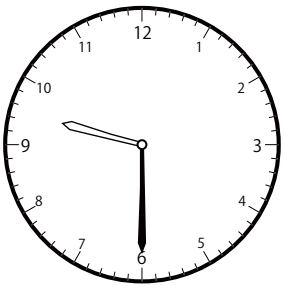

（　）

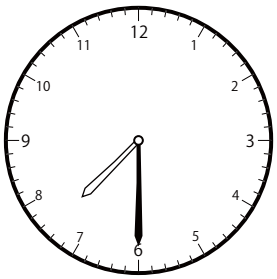

（　）

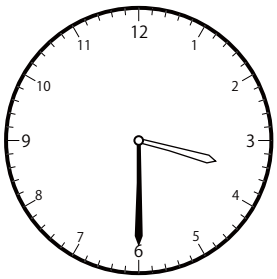

（　）

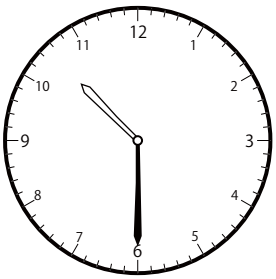

（　）

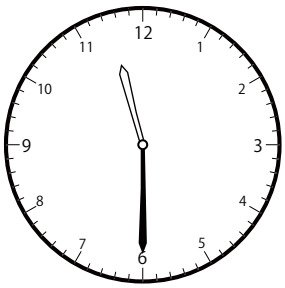

（　）

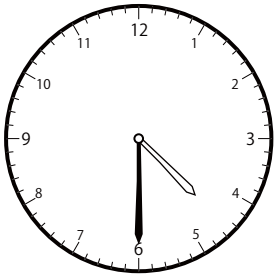

（　）

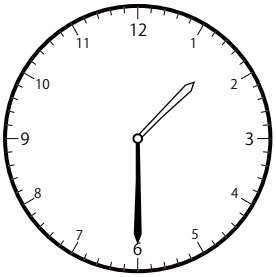

（　）

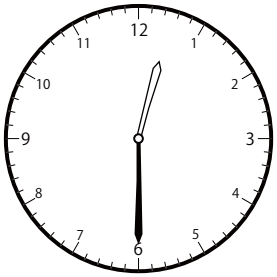

（　）

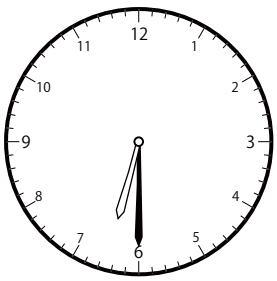

（　）

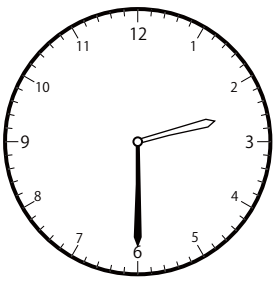

（　）

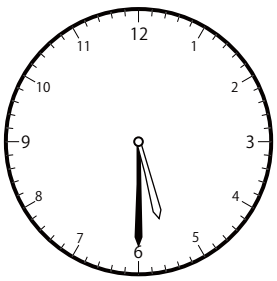

（　）

○○時15分 単位の時計を見つけよう【C1】

問題と同じ時間の時計を見つけて（　）に○をつけましょう。

答え

① 7時 30分の時計を見つけよう

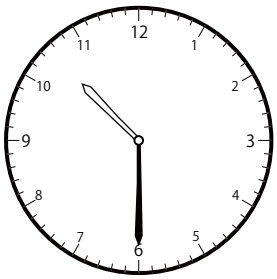

（　　）

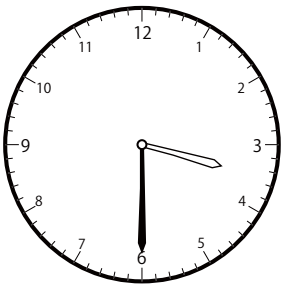

（　　）

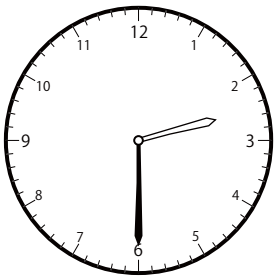

（　　）

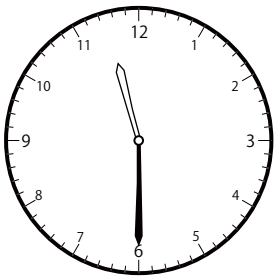

（　　）

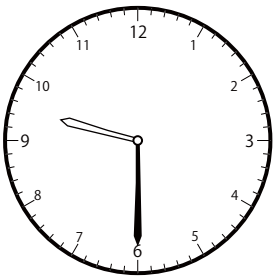

（　　）

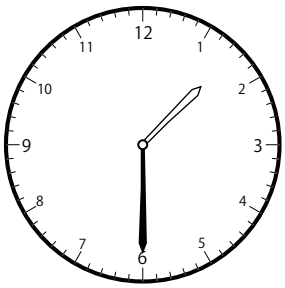

（　　）

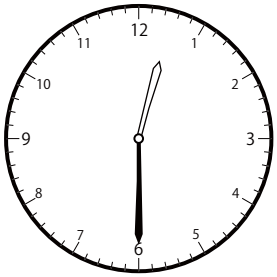

（　　）

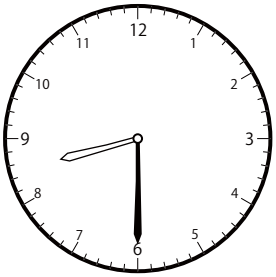

（　　）

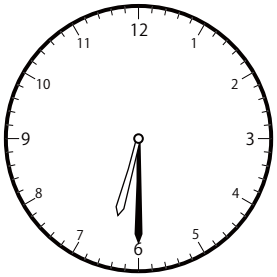

（　　）

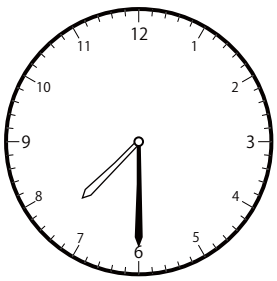

（○）

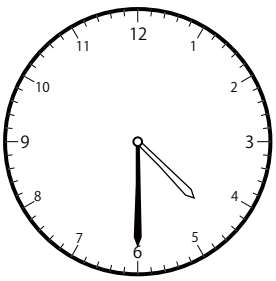

（　　）

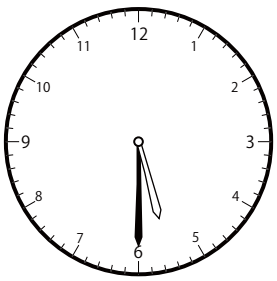

（　　）

○○時15分 単位の時計を見つけよう【C1】

問題と同じ時間の時計を見つけて（　）に○をつけましょう。

答え

① 10時 15分の時計を見つけよう

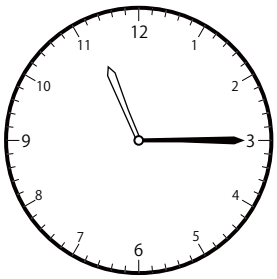

（　　）

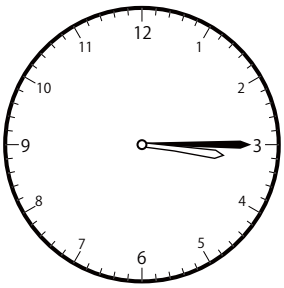

（　　）

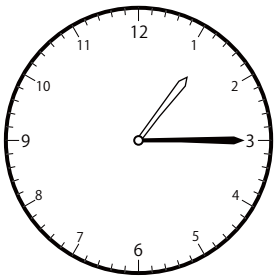

（　　）

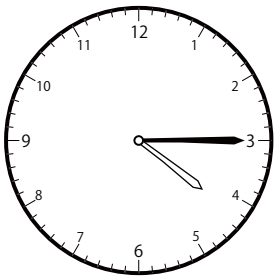

（　　）

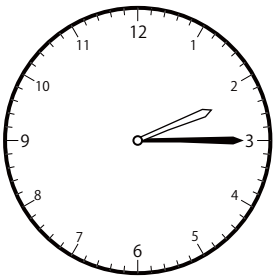

（　　）

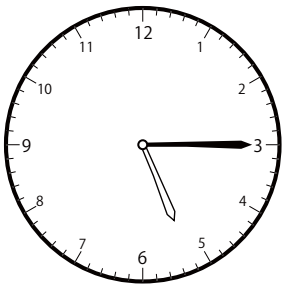

（　　）

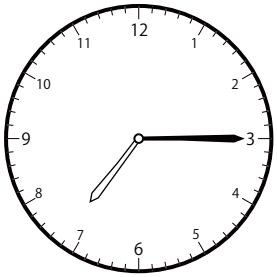

（　　）

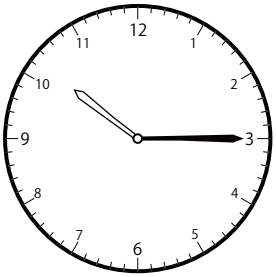

（○）

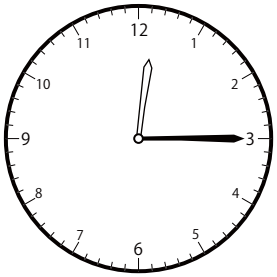

（　　）

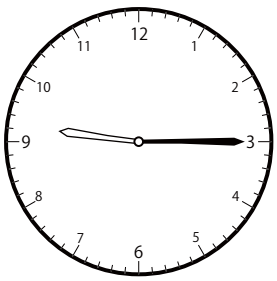

（　　）

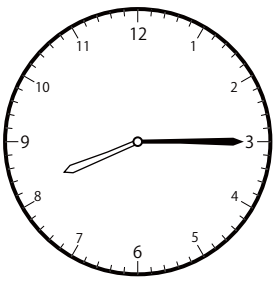

（　　）

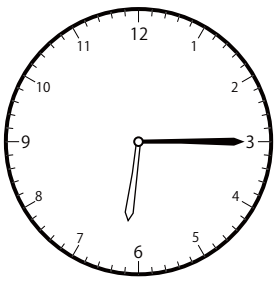

（　　）

○○時15分 単位の時計を見つけよう【C1】

問題と同じ時間の時計を見つけて（　）に○をつけましょう。

答え

① 4時 0分の時計を見つけよう

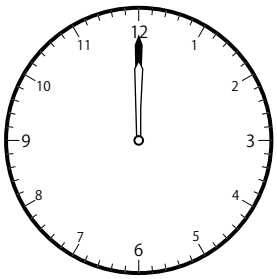

（　　）

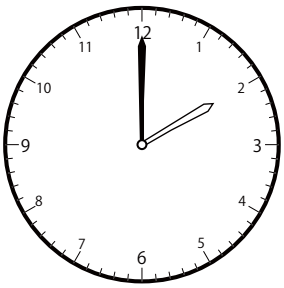

（　　）

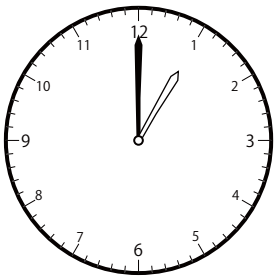

（　　）

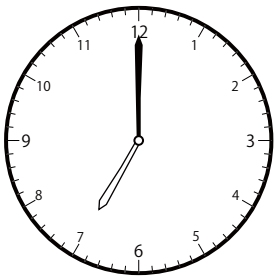

（　　）

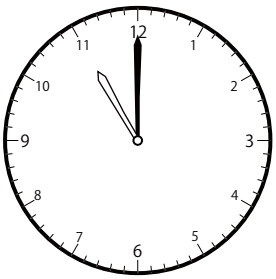

（　　）

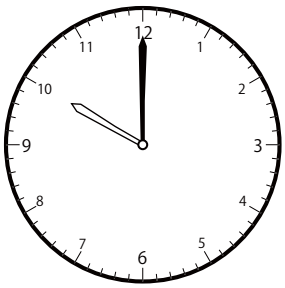

（　　）

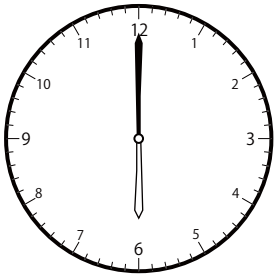

（　　）

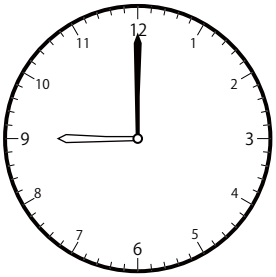

（　　）

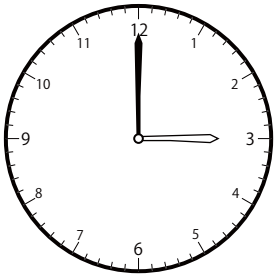

（　　）

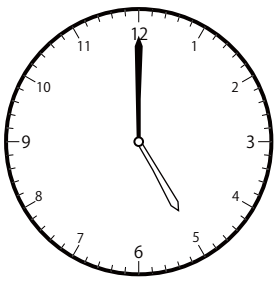

（　　）

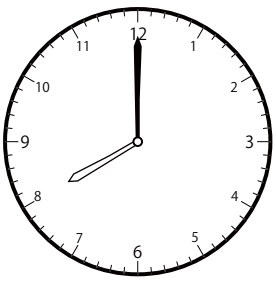

（　　）

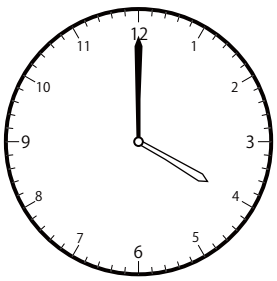

（○）

○○時15分 単位の時計を見つけよう【C1】

問題と同じ時間の時計を見つけて（　）に○をつけましょう。

答え

① 3時 15分の時計を見つけよう

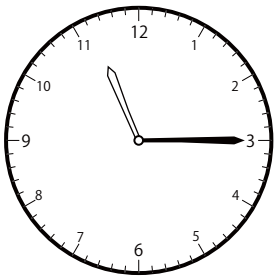

（　　）

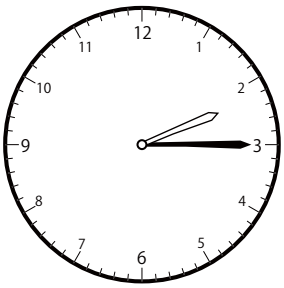

（　　）

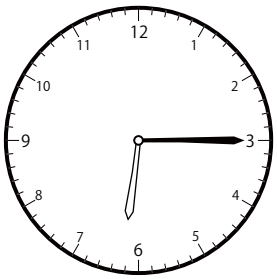

（　　）

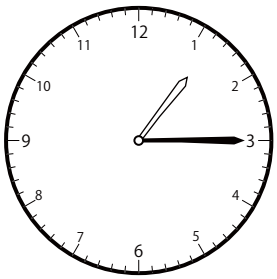

（　　）

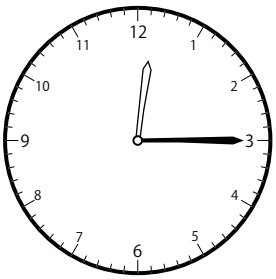

（　　）

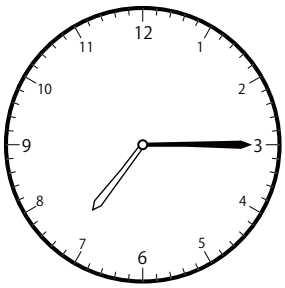

（　　）

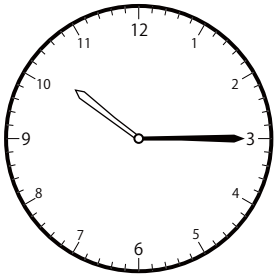

（　　）

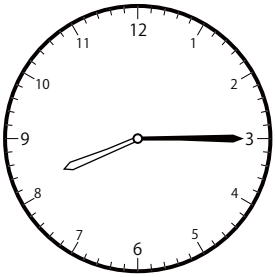

（　　）

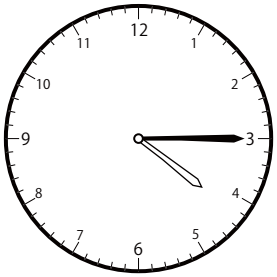

（　　）

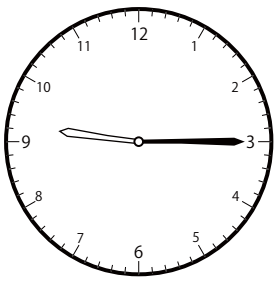

（　　）

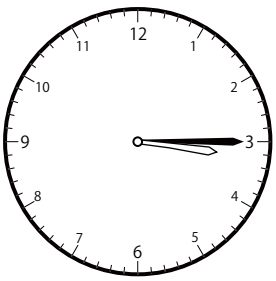

（○）

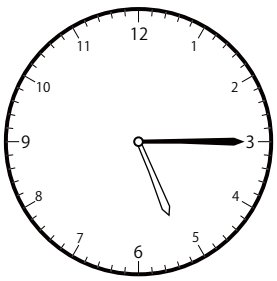

（　　）

○○時15分 単位の時計を見つけよう【C1】

問題と同じ時間の時計を見つけて（　）に○をつけましょう。

答え

① 8時 15分の時計を見つけよう

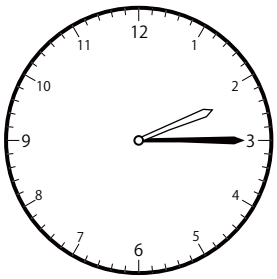

（　　）

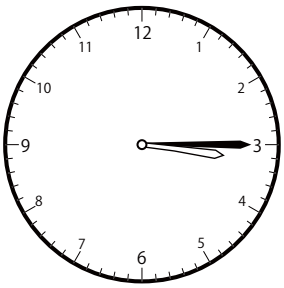

（　　）

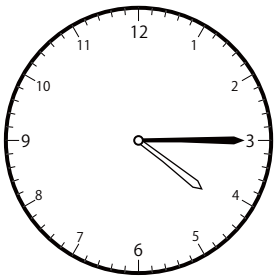

（　　）

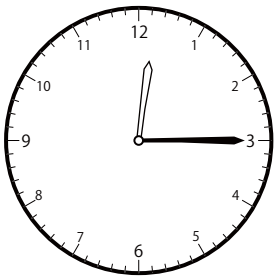

（　　）

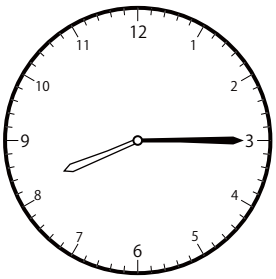

（○）

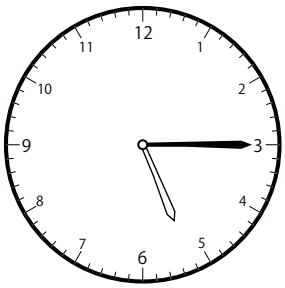

（　　）

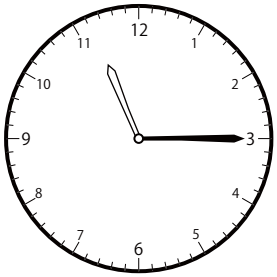

（　　）

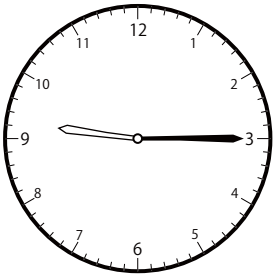

（　　）

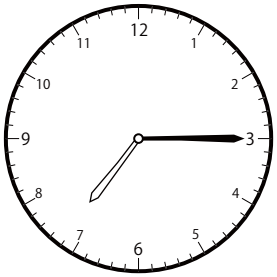

（　　）

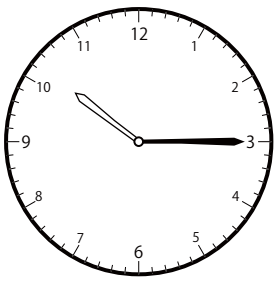

（　　）

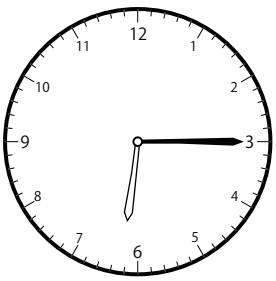

（　　）

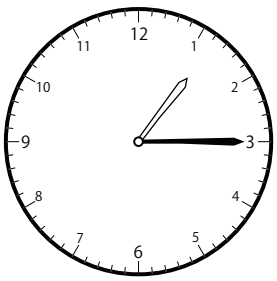

（　　）

○○時15分 単位の時計を見つけよう【C1】

問題と同じ時間の時計を見つけて（　）に○をつけましょう。

答え

① 5時 15分の時計を見つけよう

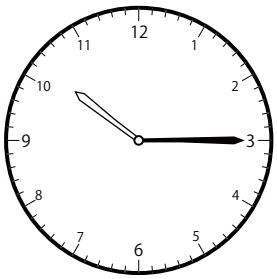

（　　）

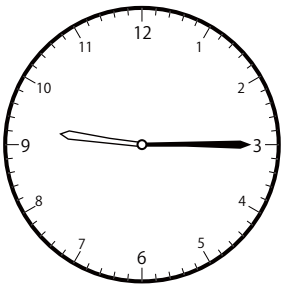

（　　）

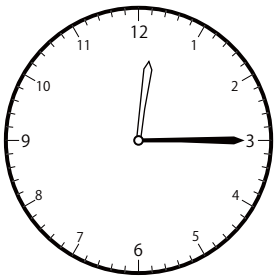

（　　）

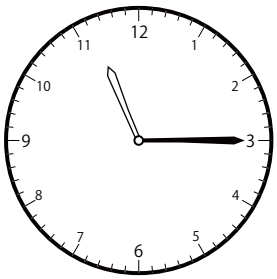

（　　）

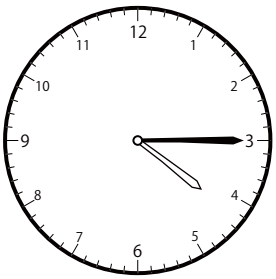

（　　）

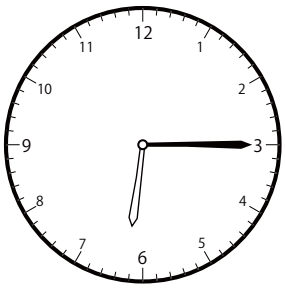

（　　）

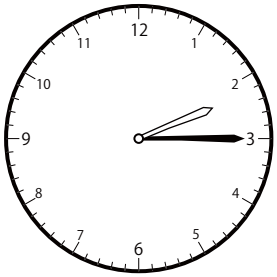

（　　）

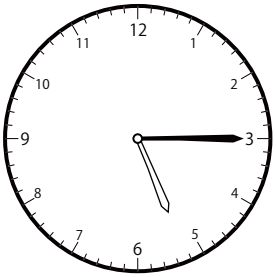

（○）

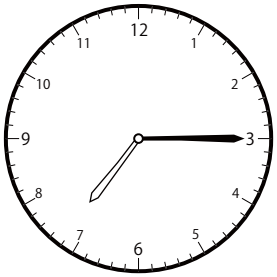

（　　）

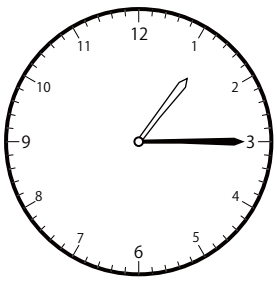

（　　）

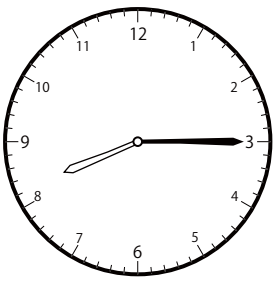

（　　）

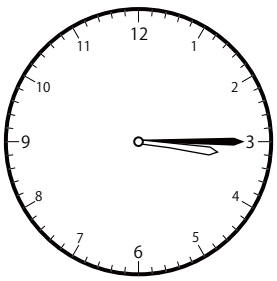

（　　）

○○時15分 単位の時計を見つけよう【C1】
問題と同じ時間の時計を見つけて（　）に○をつけましょう。

答え

① 11時 30分の時計を見つけよう

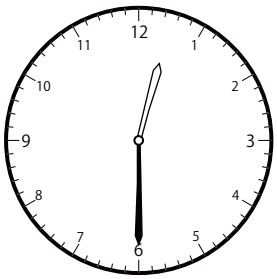
（　　）

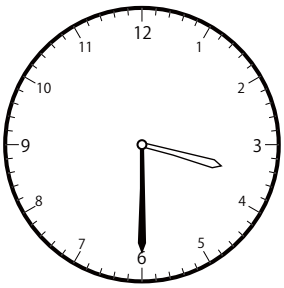
（　　）

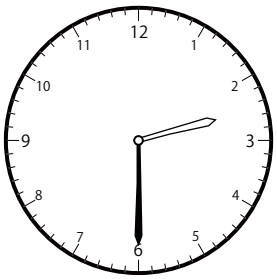
（　　）

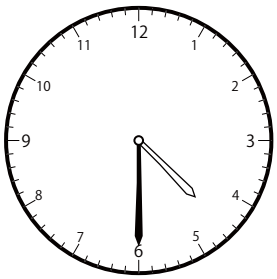
（　　）

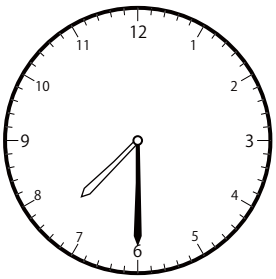
（　　）

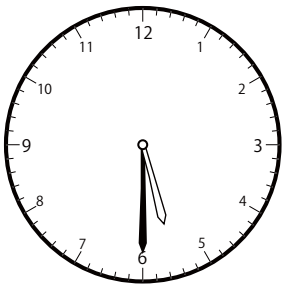
（　　）

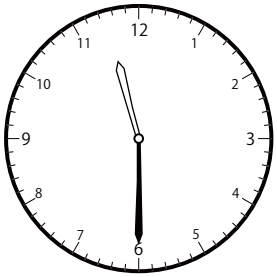
（○）

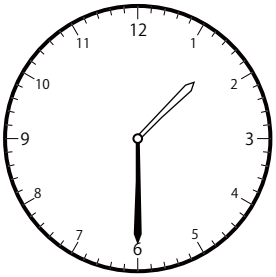
（　　）

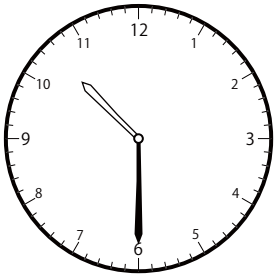
（　　）

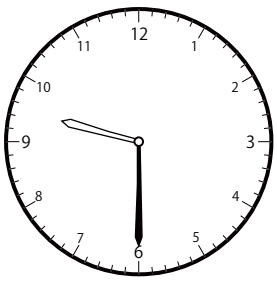
（　　）

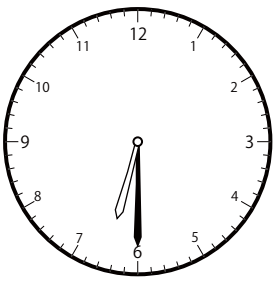
（　　）

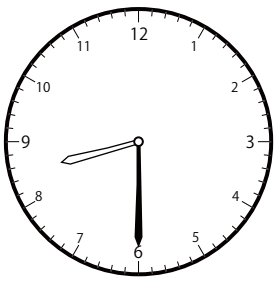
（　　）

○○時15分 単位の時計を見つけよう【C1】

問題と同じ時間の時計を見つけて（　）に○をつけましょう。

答え

① 12時 0分の時計を見つけよう

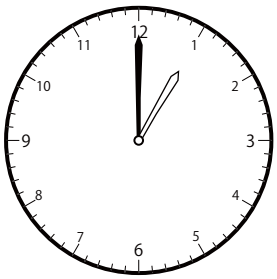

（　　）

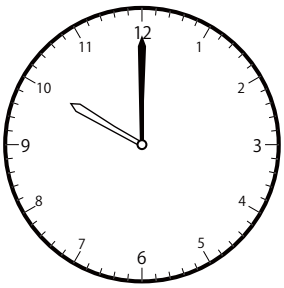

（　　）

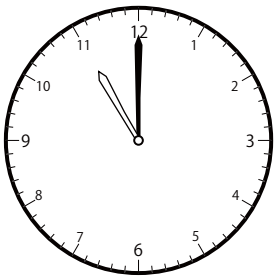

（　　）

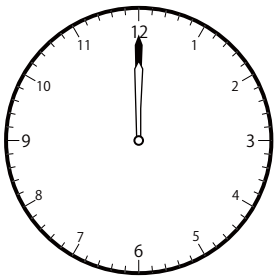

（○）

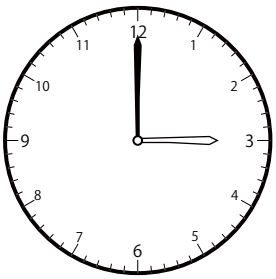

（　　）

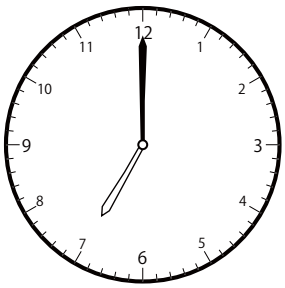

（　　）

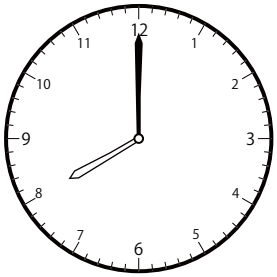

（　　）

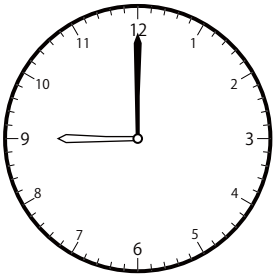

（　　）

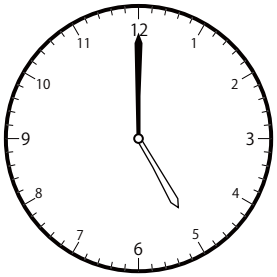

（　　）

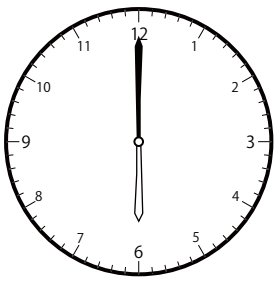

（　　）

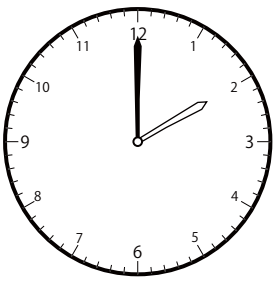

（　　）

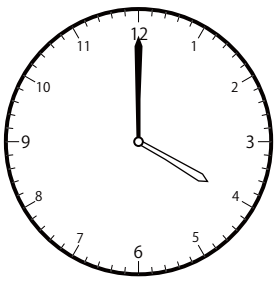

（　　）

○○時15分 単位の時計を見つけよう【C1】
問題と同じ時間の時計を見つけて（　）に○をつけましょう。

答え

① 3時45分の時計を見つけよう

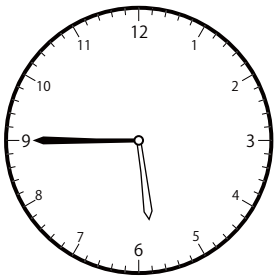
（　　）

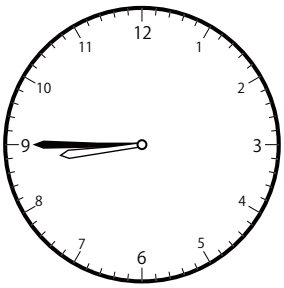
（　　）

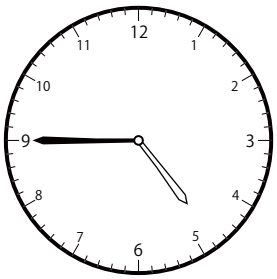
（　　）

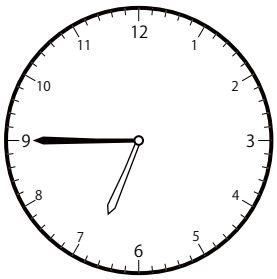
（　　）

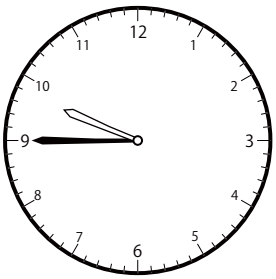
（　　）

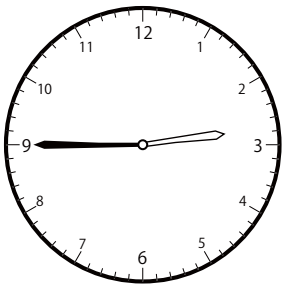
（　　）

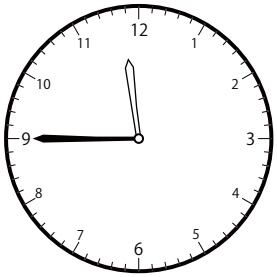
（　　）

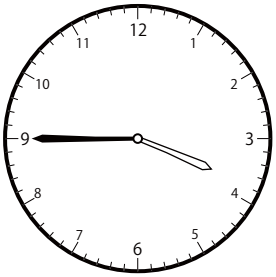
（○）

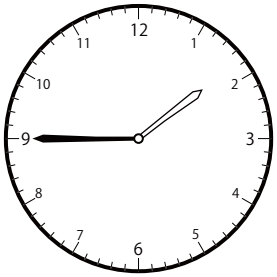
（　　）

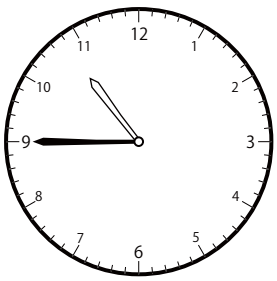
（　　）

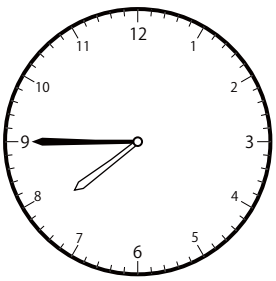
（　　）

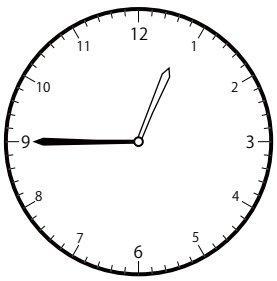
（　　）

○○時15分 単位の時計を見つけよう【C1】
問題と同じ時間の時計を見つけて（　）に○をつけましょう。

答え

① 12時 30分の時計を見つけよう

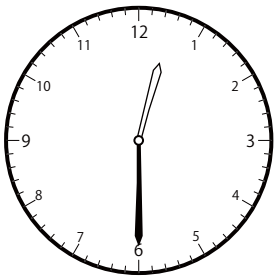
（○）

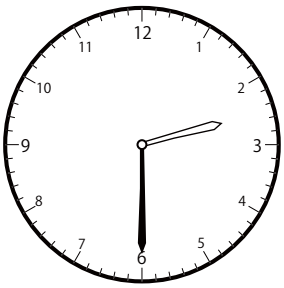
（　）

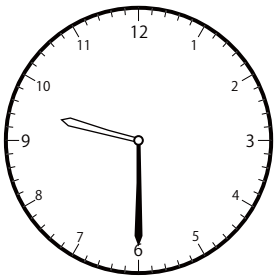
（　）

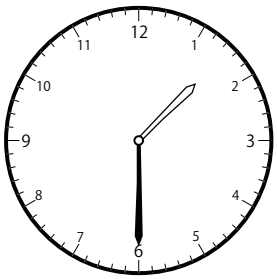
（　）

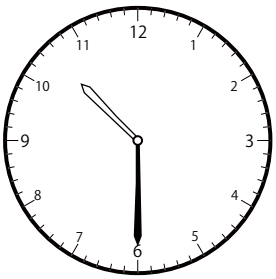
（　）

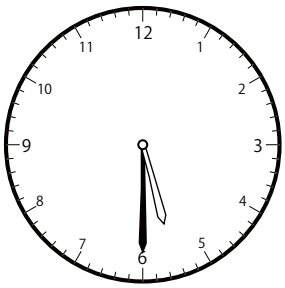
（　）

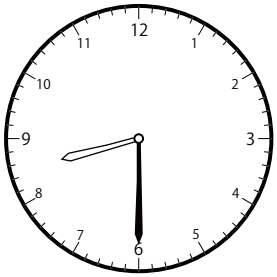
（　）

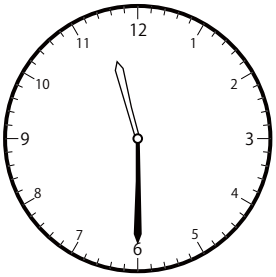
（　）

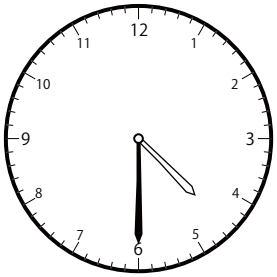
（　）

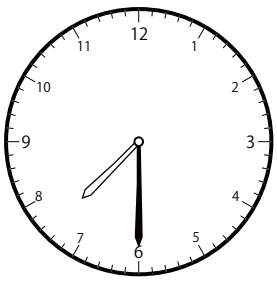
（　）

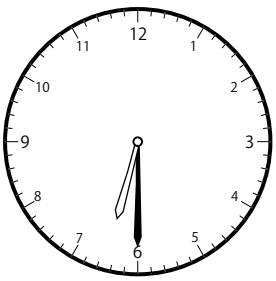
（　）

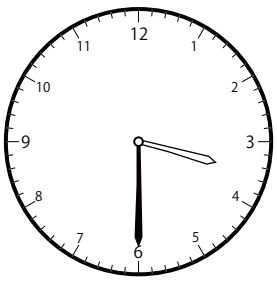
（　）