○○時15分 単位の時計を見つけよう【C1】

問題と同じ時間の時計を見つけて（　）に○をつけましょう。

① 8時 0分の時計を見つけよう

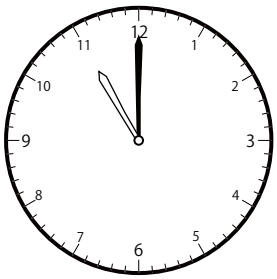

（　　）

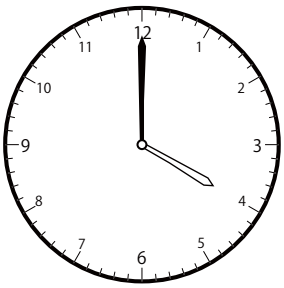

（　　）

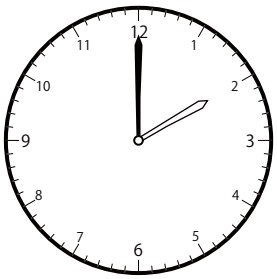

（　　）

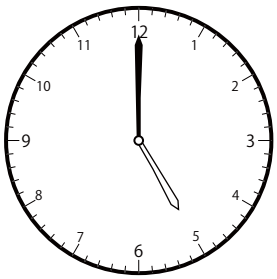

（　　）

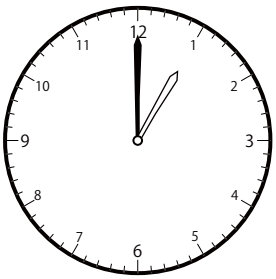

（　　）

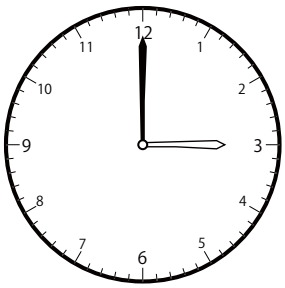

（　　）

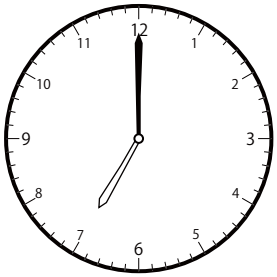

（　　）

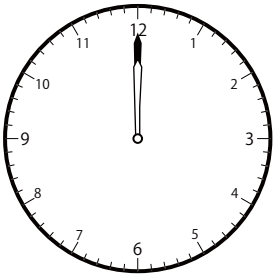

（　　）

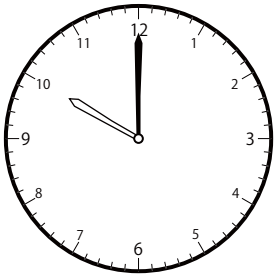

（　　）

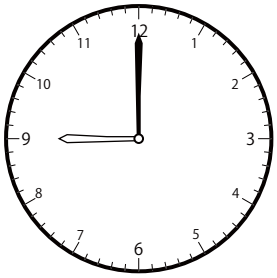

（　　）

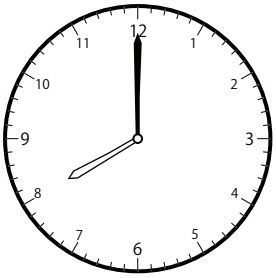

（　　）

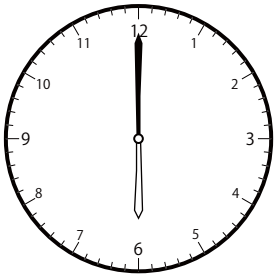

（　　）

○○時15分 単位の時計を見つけよう【C1】

問題と同じ時間の時計を見つけて（　）に○をつけましょう。

① 12時 45分の時計を見つけよう

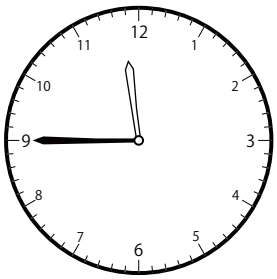

（　　）

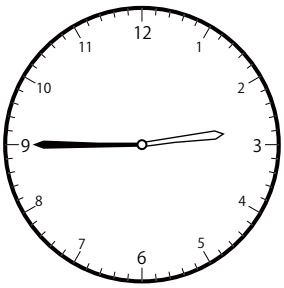

（　　）

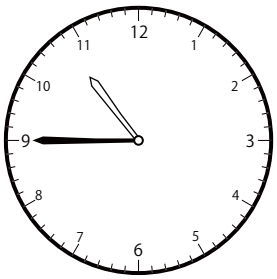

（　　）

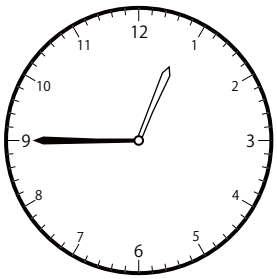

（　　）

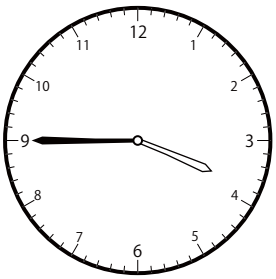

（　　）

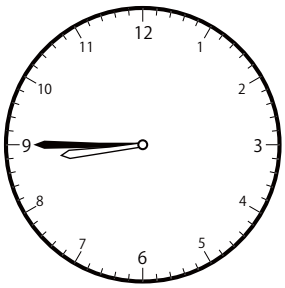

（　　）

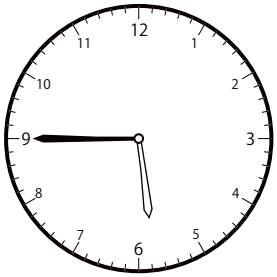

（　　）

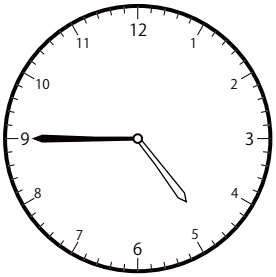

（　　）

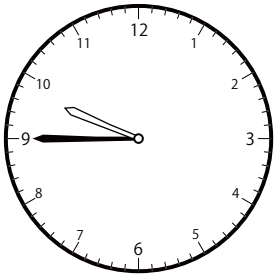

（　　）

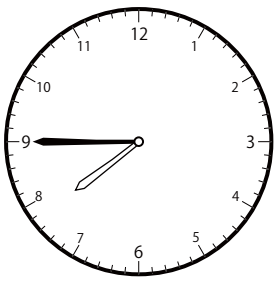

（　　）

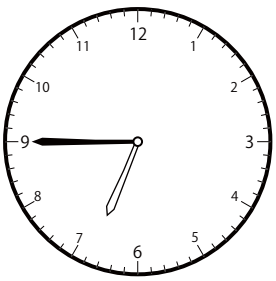

（　　）

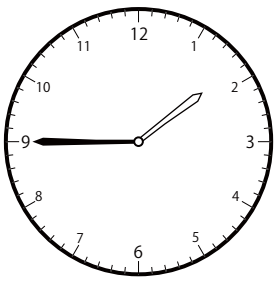

（　　）

○○時15分 単位の時計を見つけよう【C1】

問題と同じ時間の時計を見つけて（　）に○をつけましょう。

① 5時 30分の時計を見つけよう

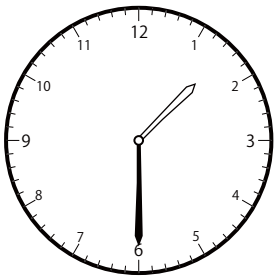

（　　）

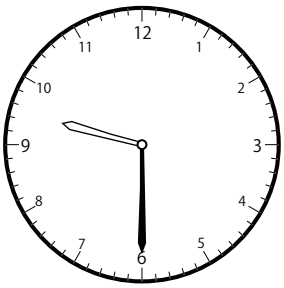

（　　）

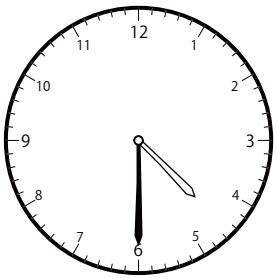

（　　）

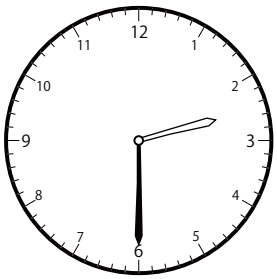

（　　）

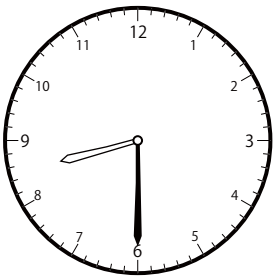

（　　）

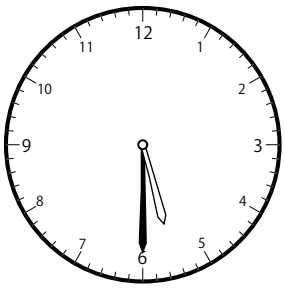

（　　）

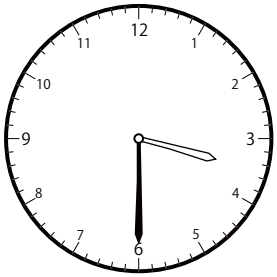

（　　）

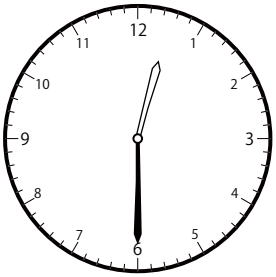

（　　）

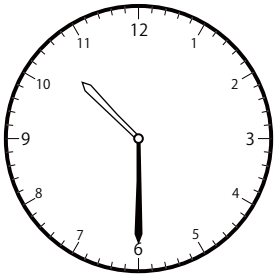

（　　）

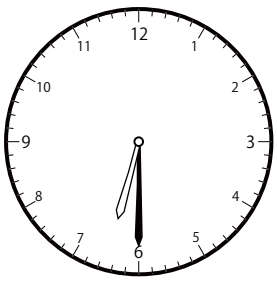

（　　）

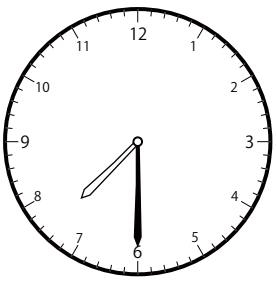

（　　）

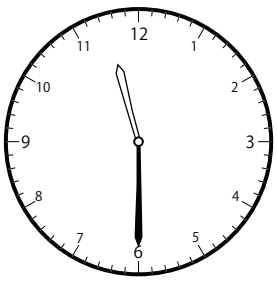

（　　）

○○時15分 単位の時計を見つけよう【C1】

問題と同じ時間の時計を見つけて（　）に○をつけましょう。

① 9時 15分の時計を見つけよう

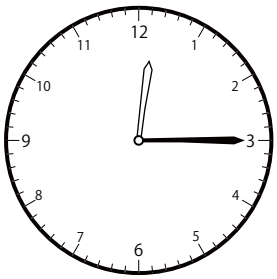

（　　）

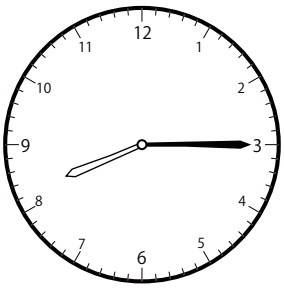

（　　）

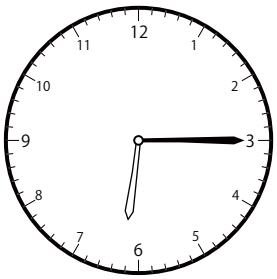

（　　）

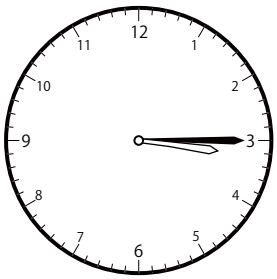

（　　）

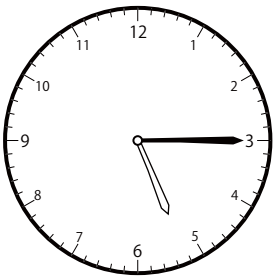

（　　）

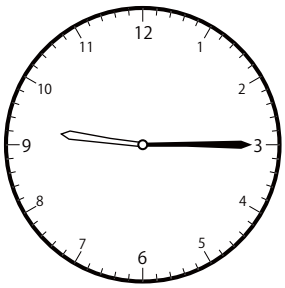

（　　）

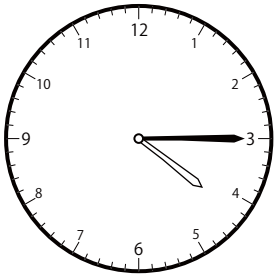

（　　）

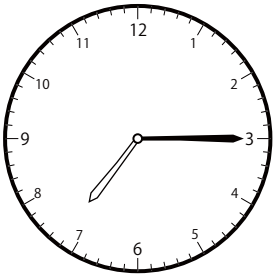

（　　）

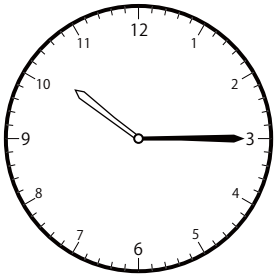

（　　）

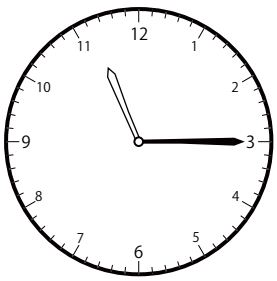

（　　）

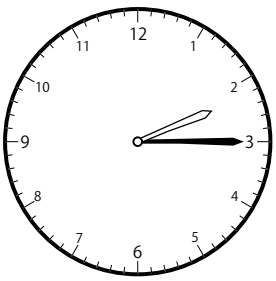

（　　）

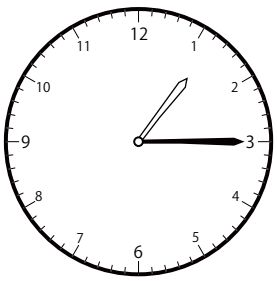

（　　）

○○時15分 単位の時計を見つけよう【C1】

問題と同じ時間の時計を見つけて（　）に○をつけましょう。

① 1時15分の時計を見つけよう

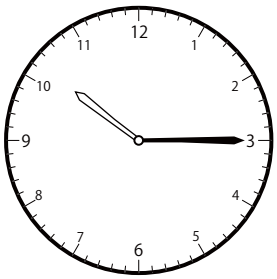

（　　）

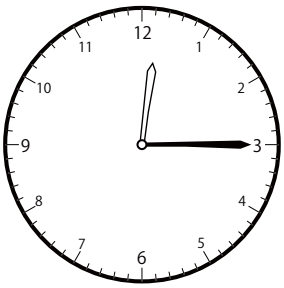

（　　）

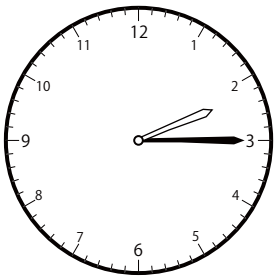

（　　）

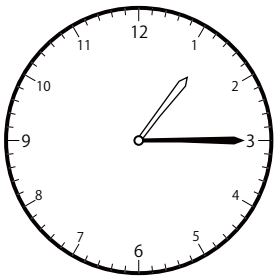

（　　）

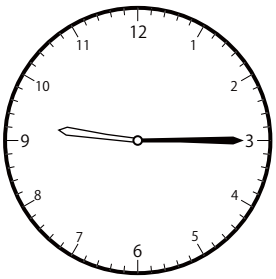

（　　）

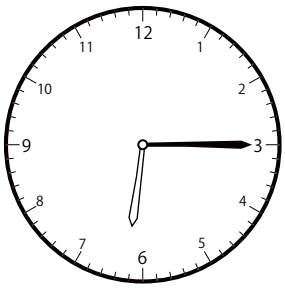

（　　）

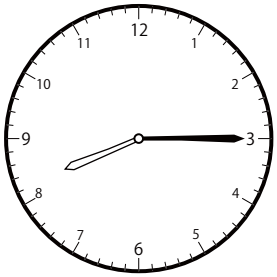

（　　）

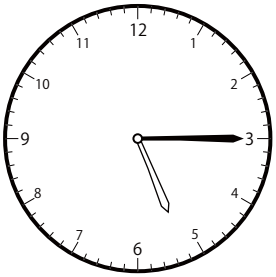

（　　）

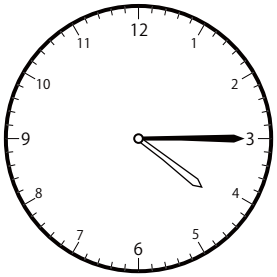

（　　）

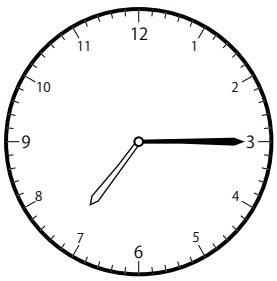

（　　）

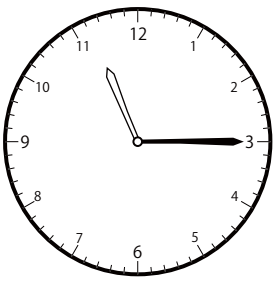

（　　）

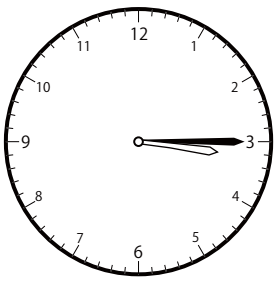

（　　）

○○時15分 単位の時計を見つけよう【C1】

問題と同じ時間の時計を見つけて（　）に○をつけましょう。

① 10時 0 分の時計を見つけよう

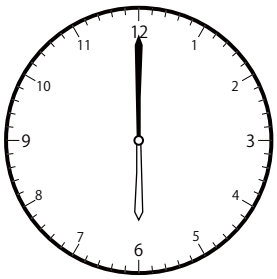

（　　）

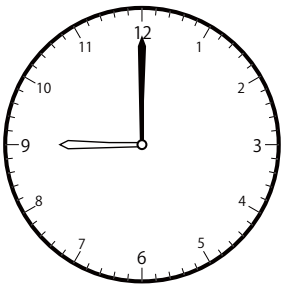

（　　）

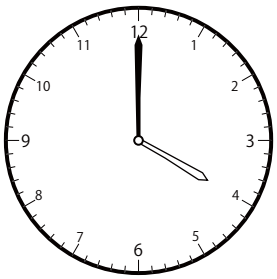

（　　）

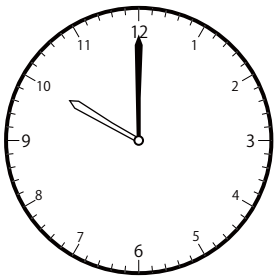

（　　）

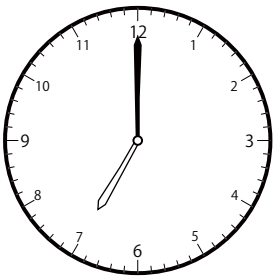

（　　）

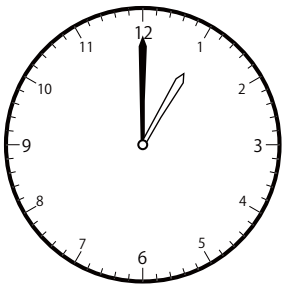

（　　）

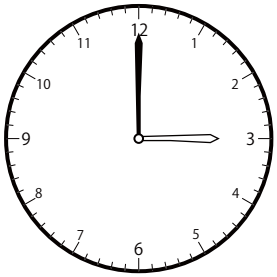

（　　）

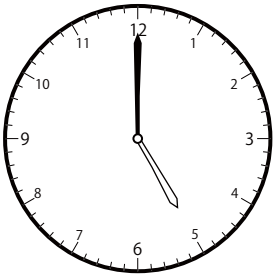

（　　）

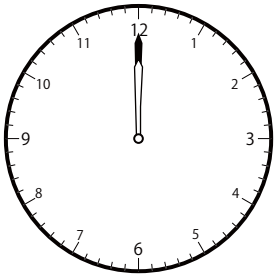

（　　）

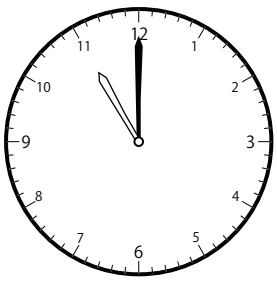

（　　）

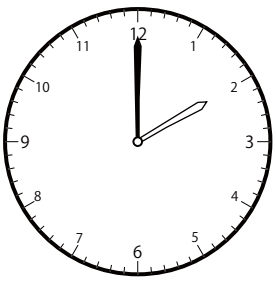

（　　）

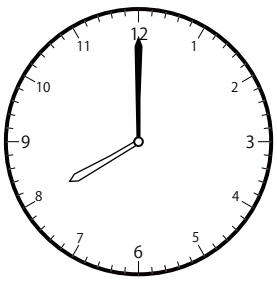

（　　）

○○時15分 単位の時計を見つけよう【C1】

問題と同じ時間の時計を見つけて（　）に○をつけましょう。

① 11時 45分の時計を見つけよう

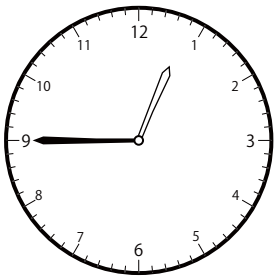

（　　）

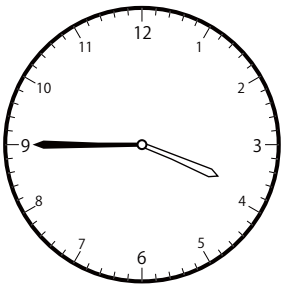

（　　）

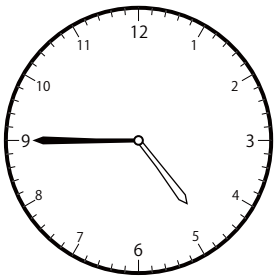

（　　）

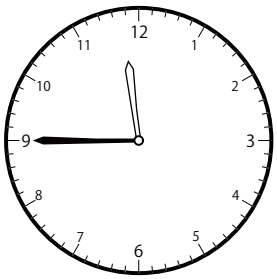

（　　）

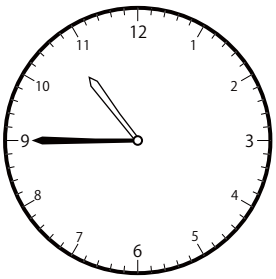

（　　）

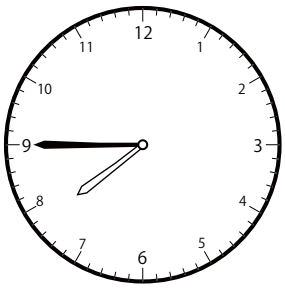

（　　）

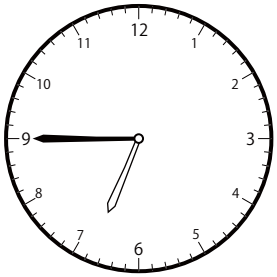

（　　）

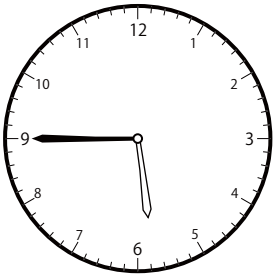

（　　）

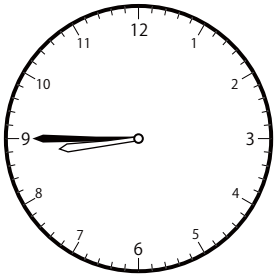

（　　）

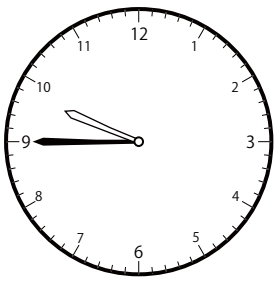

（　　）

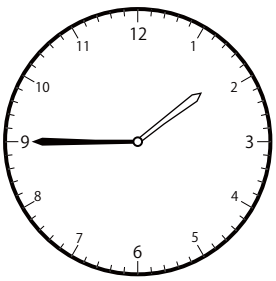

（　　）

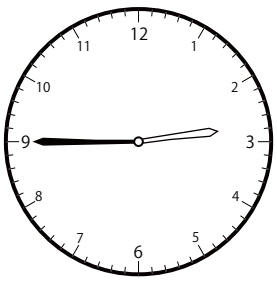

（　　）

○○時15分 単位の時計を見つけよう【C1】

問題と同じ時間の時計を見つけて（　）に○をつけましょう。

① 12時 45分の時計を見つけよう

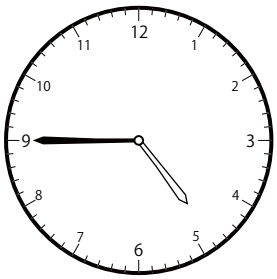

（　　）

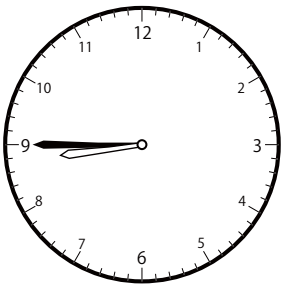

（　　）

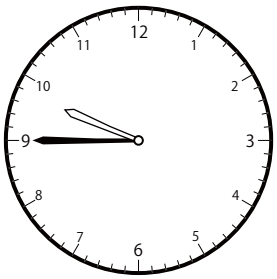

（　　）

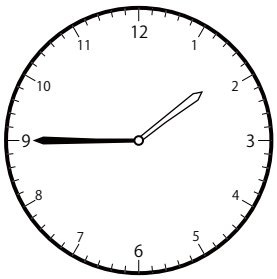

（　　）

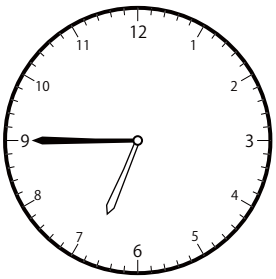

（　　）

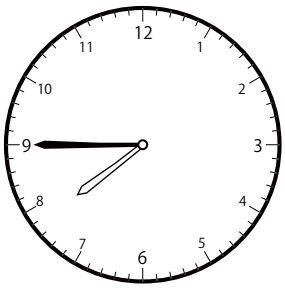

（　　）

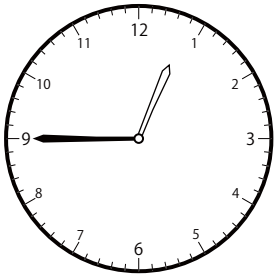

（　　）

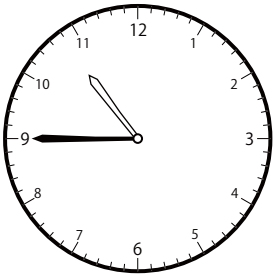

（　　）

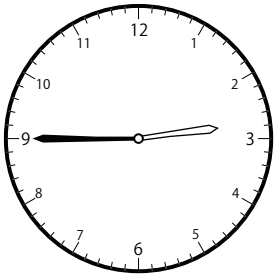

（　　）

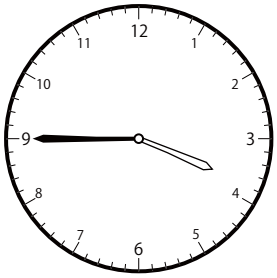

（　　）

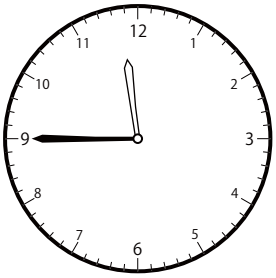

（　　）

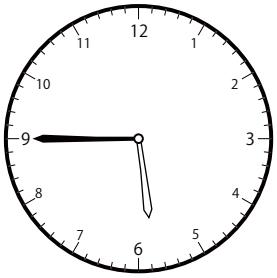

（　　）

○○時15分 単位の時計を見つけよう【C1】

問題と同じ時間の時計を見つけて（　）に○をつけましょう。

① 5時 0分の時計を見つけよう

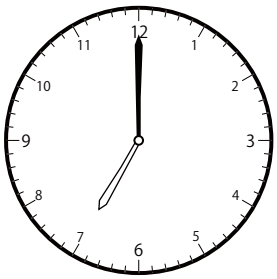

（　　）

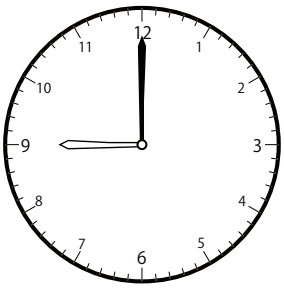

（　　）

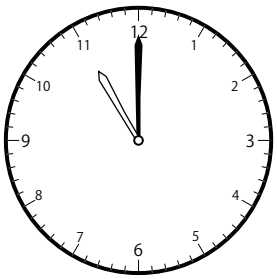

（　　）

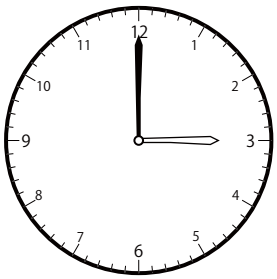

（　　）

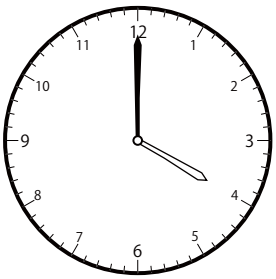

（　　）

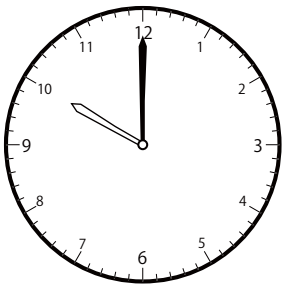

（　　）

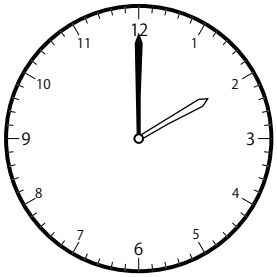

（　　）

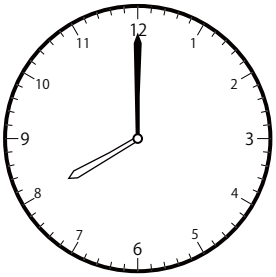

（　　）

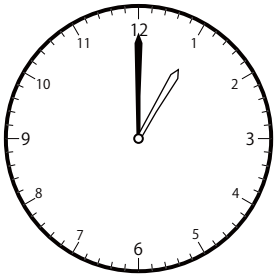

（　　）

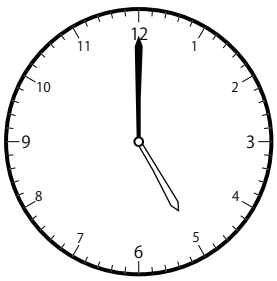

（　　）

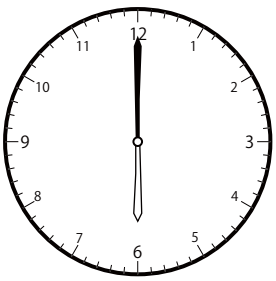

（　　）

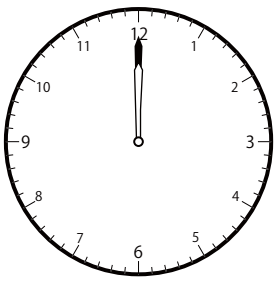

（　　）

○○時15分 単位の時計を見つけよう【C1】

問題と同じ時間の時計を見つけて（　）に○をつけましょう。

① 4時 15分の時計を見つけよう

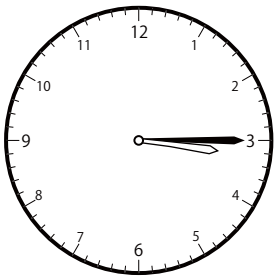

（　　）

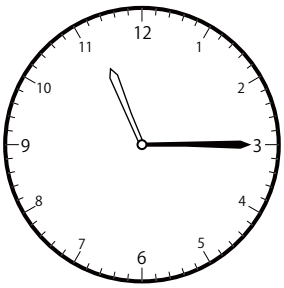

（　　）

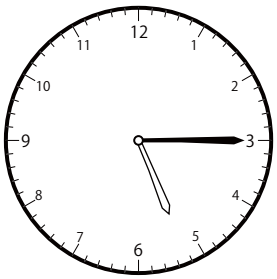

（　　）

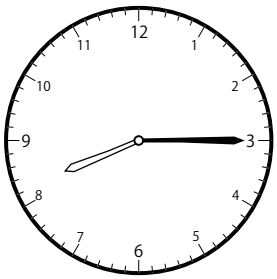

（　　）

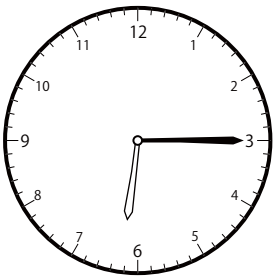

（　　）

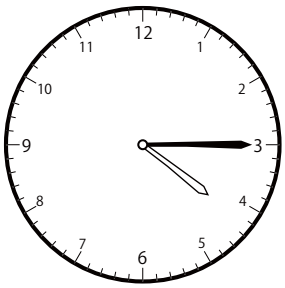

（　　）

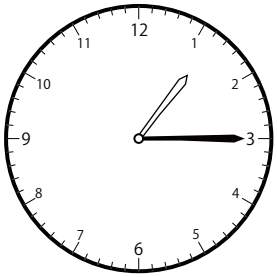

（　　）

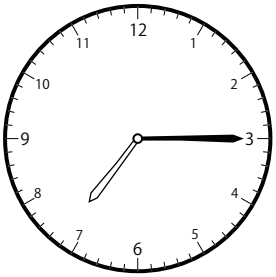

（　　）

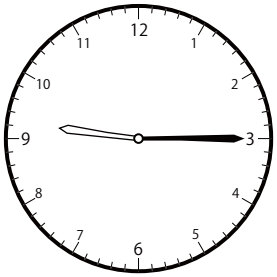

（　　）

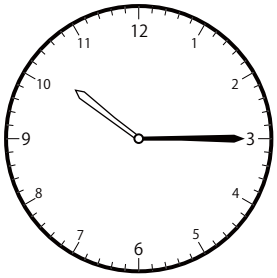

（　　）

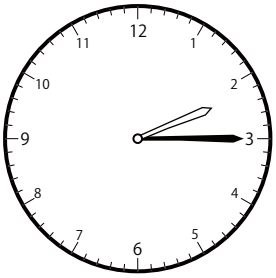

（　　）

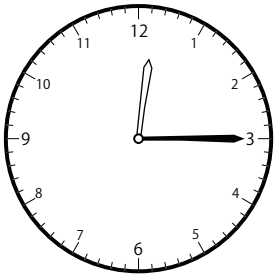

（　　）

○○時15分 単位の時計を見つけよう【C1】

問題と同じ時間の時計を見つけて（　）に○をつけましょう。

① 7時 15分の時計を見つけよう

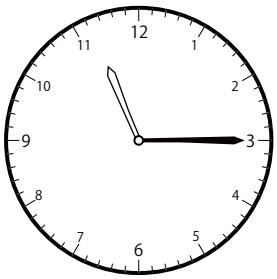

（　　）

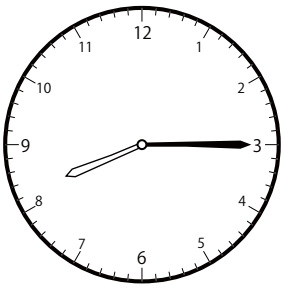

（　　）

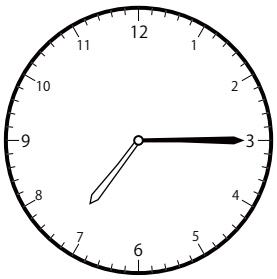

（　　）

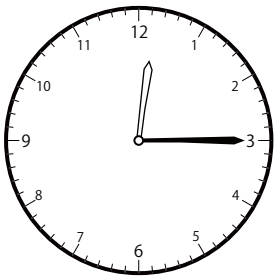

（　　）

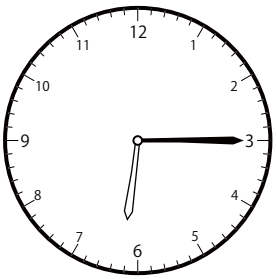

（　　）

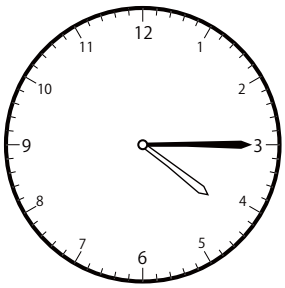

（　　）

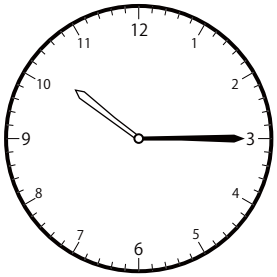

（　　）

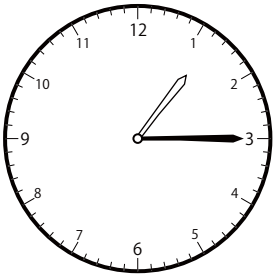

（　　）

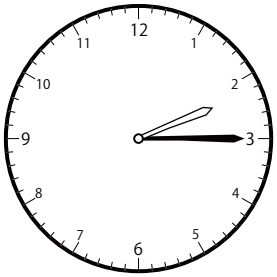

（　　）

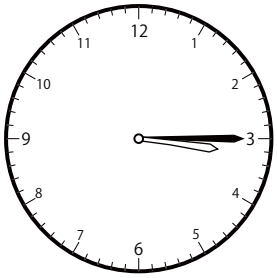

（　　）

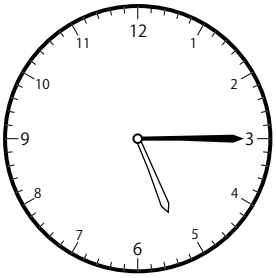

（　　）

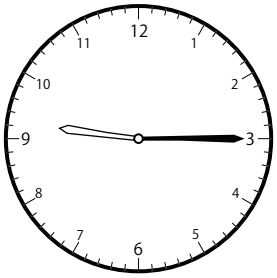

（　　）

○○時15分 単位の時計を見つけよう【C1】

問題と同じ時間の時計を見つけて（　）に○をつけましょう。

① 1時45分の時計を見つけよう

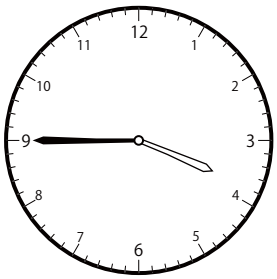

（　　）

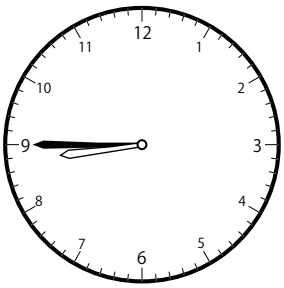

（　　）

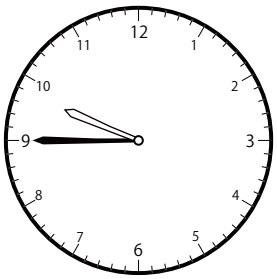

（　　）

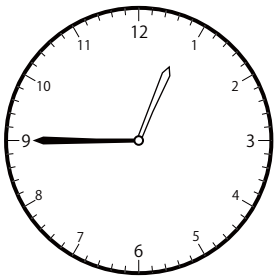

（　　）

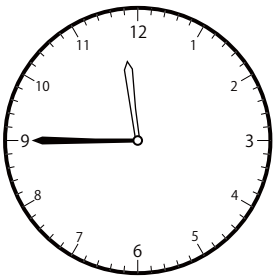

（　　）

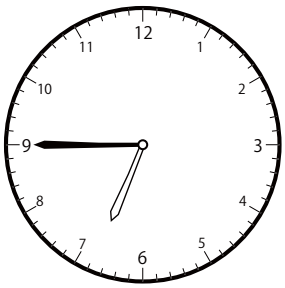

（　　）

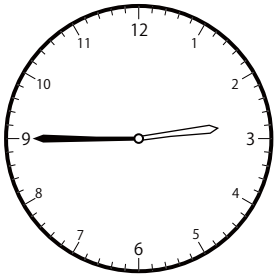

（　　）

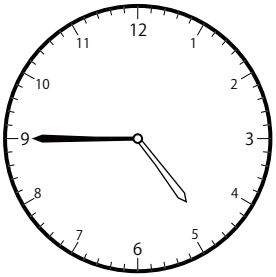

（　　）

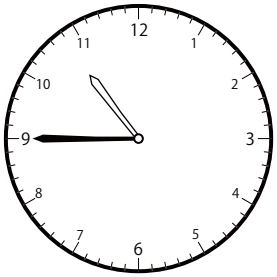

（　　）

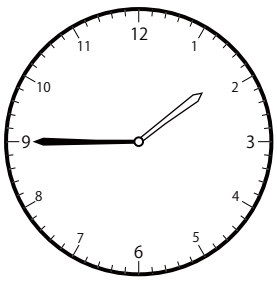

（　　）

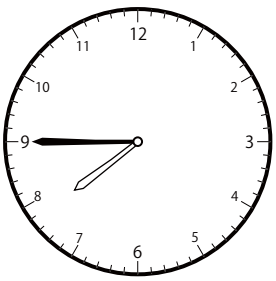

（　　）

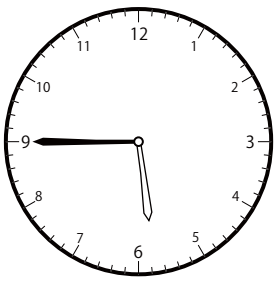

（　　）

○○時15分 単位の時計を見つけよう【C1】

問題と同じ時間の時計を見つけて（　）に○をつけましょう。

① 9時 0分の時計を見つけよう

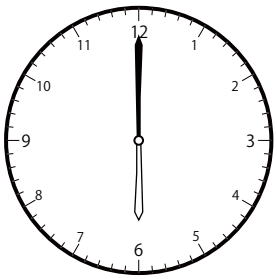

（　　）

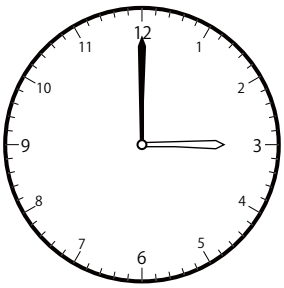

（　　）

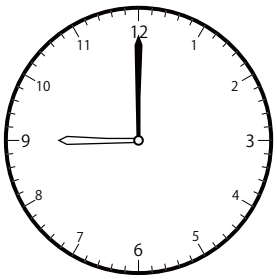

（　　）

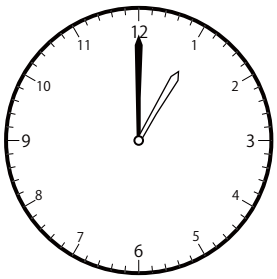

（　　）

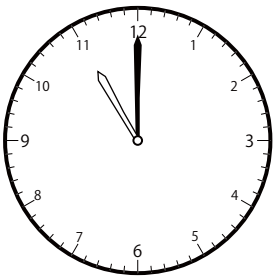

（　　）

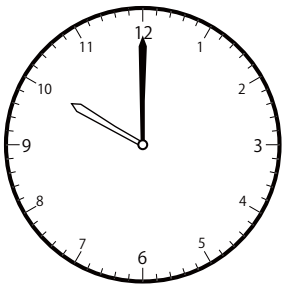

（　　）

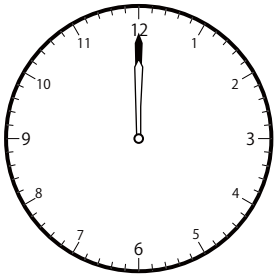

（　　）

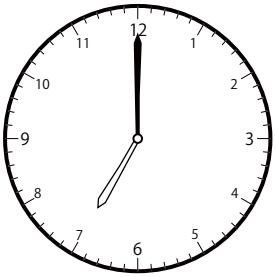

（　　）

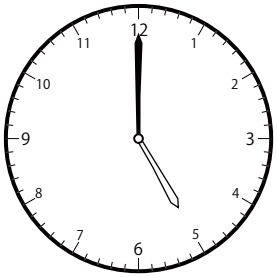

（　　）

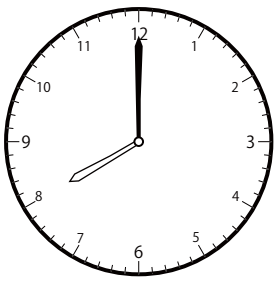

（　　）

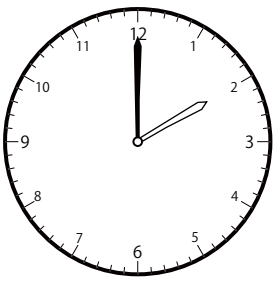

（　　）

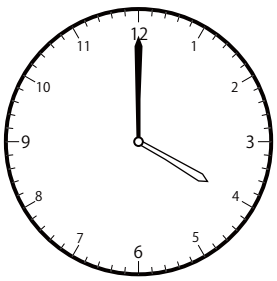

（　　）

○○時15分 単位の時計を見つけよう【C1】

問題と同じ時間の時計を見つけて（　）に○をつけましょう。

① 3時30分の時計を見つけよう

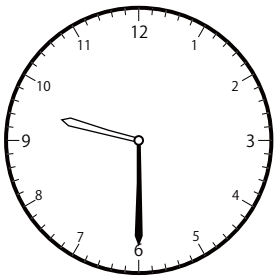

（　　）

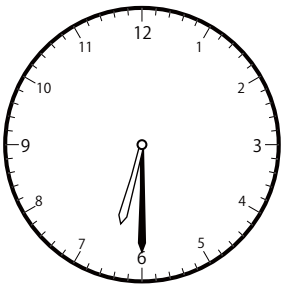

（　　）

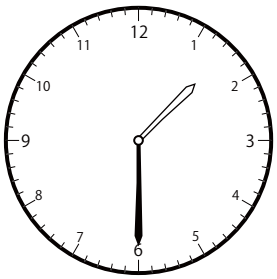

（　　）

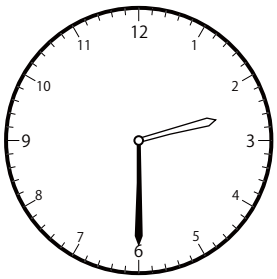

（　　）

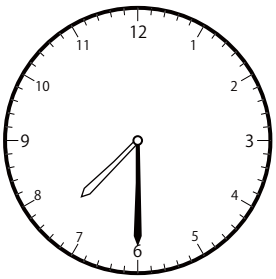

（　　）

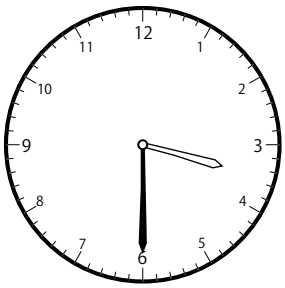

（　　）

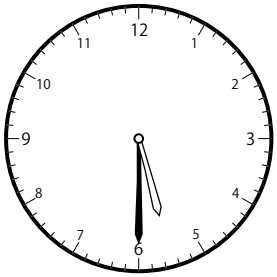

（　　）

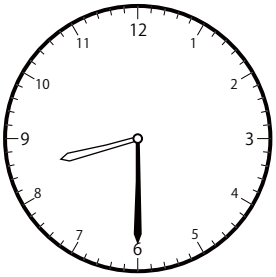

（　　）

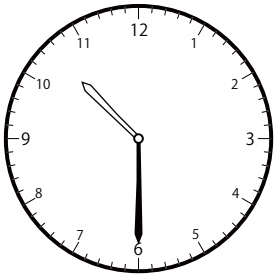

（　　）

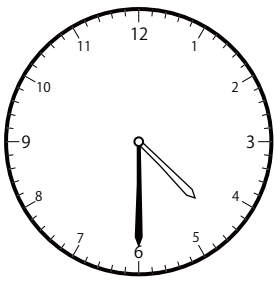

（　　）

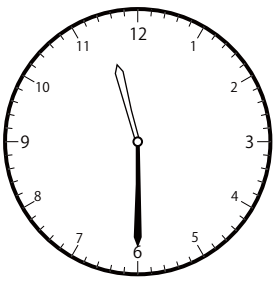

（　　）

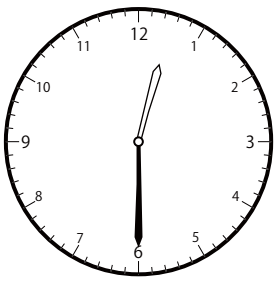

（　　）

○○時15分 単位の時計を見つけよう【C1】

問題と同じ時間の時計を見つけて（　）に○をつけましょう。

① 7時 0分の時計を見つけよう

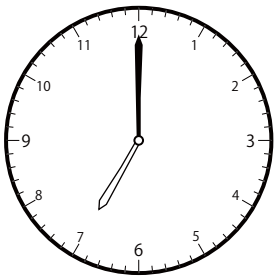

（　　）

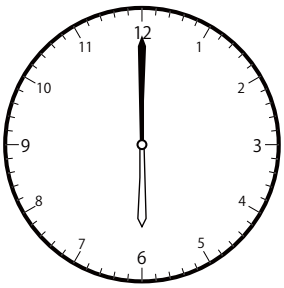

（　　）

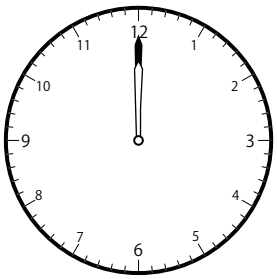

（　　）

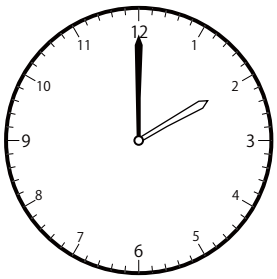

（　　）

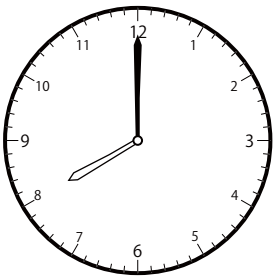

（　　）

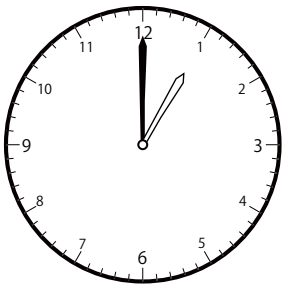

（　　）

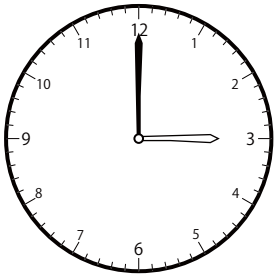

（　　）

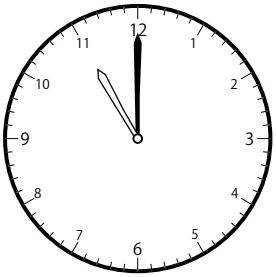

（　　）

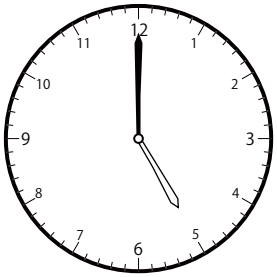

（　　）

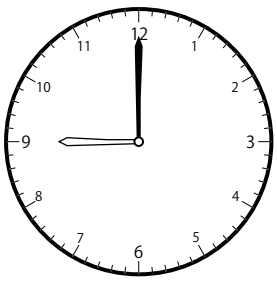

（　　）

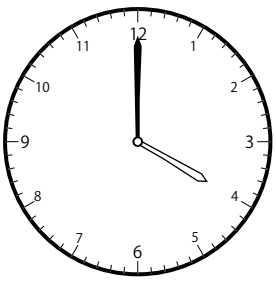

（　　）

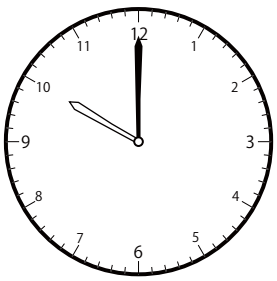

（　　）

○○時15分 単位の時計を見つけよう【C1】

問題と同じ時間の時計を見つけて（　）に○をつけましょう。

① 2時 15分の時計を見つけよう

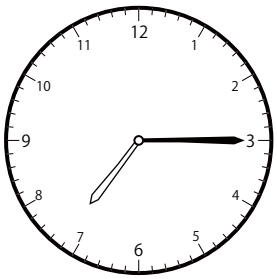

（　　）

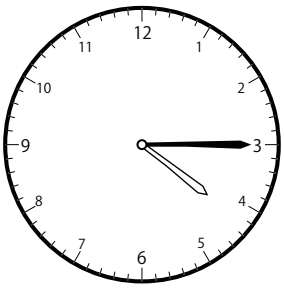

（　　）

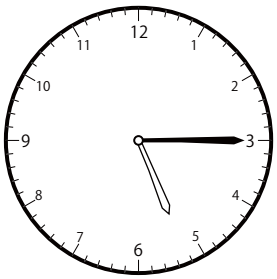

（　　）

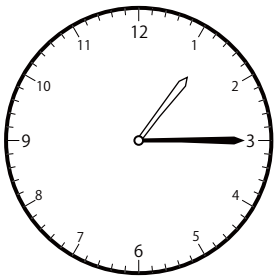

（　　）

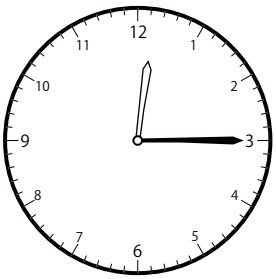

（　　）

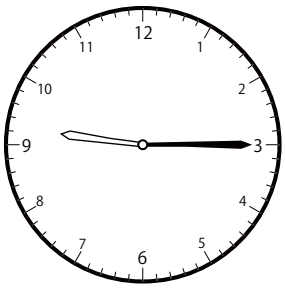

（　　）

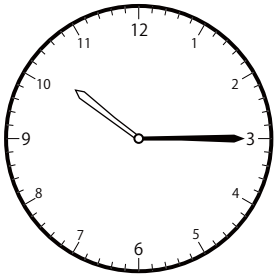

（　　）

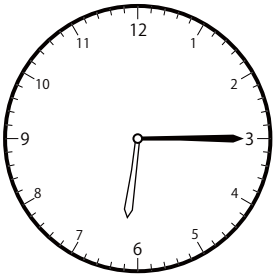

（　　）

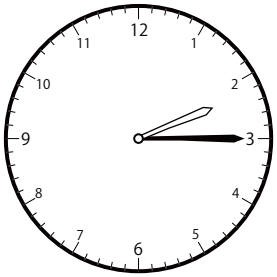

（　　）

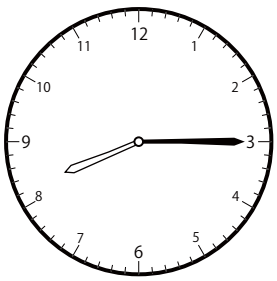

（　　）

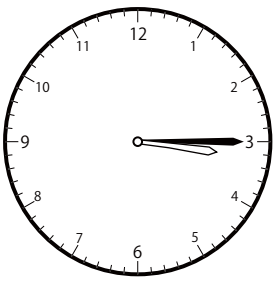

（　　）

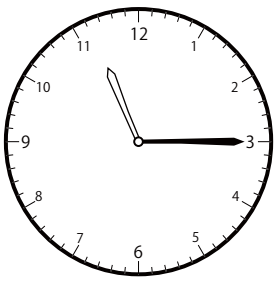

（　　）

○○時15分 単位の時計を見つけよう【C1】

問題と同じ時間の時計を見つけて（　）に○をつけましょう。

① 4時 30分の時計を見つけよう

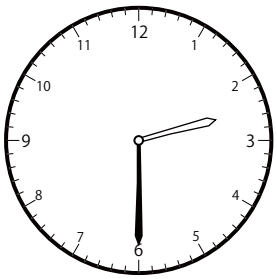

（　　）

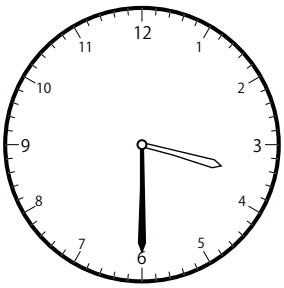

（　　）

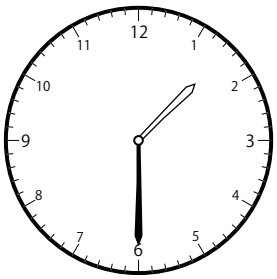

（　　）

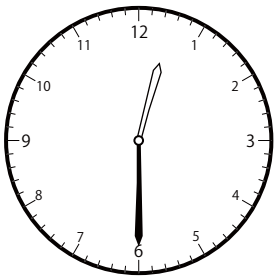

（　　）

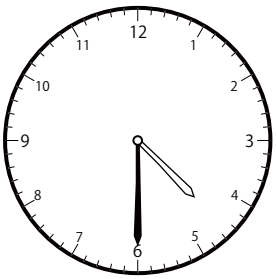

（　　）

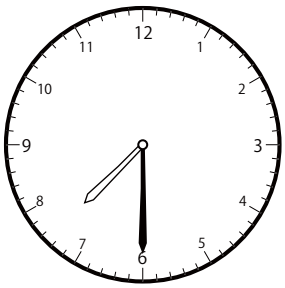

（　　）

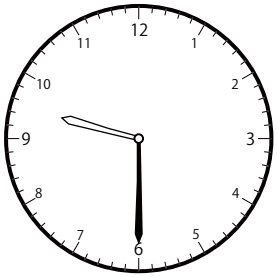

（　　）

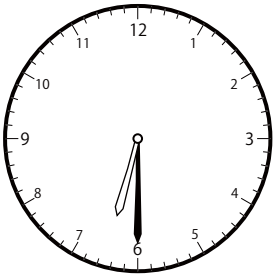

（　　）

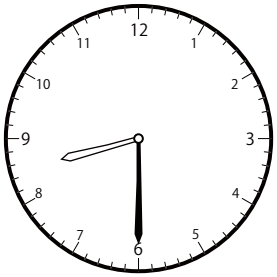

（　　）

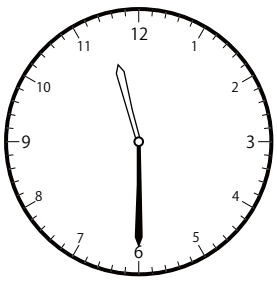

（　　）

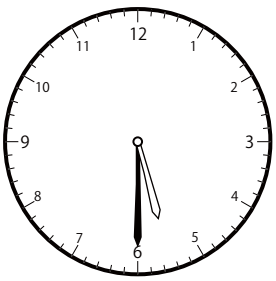

（　　）

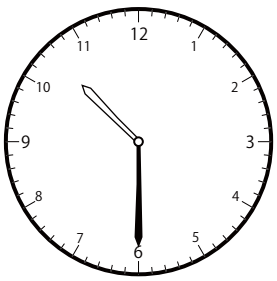

（　　）

○○時15分 単位の時計を見つけよう【C1】

問題と同じ時間の時計を見つけて（　）に○をつけましょう。

① 12時 15分の時計を見つけよう

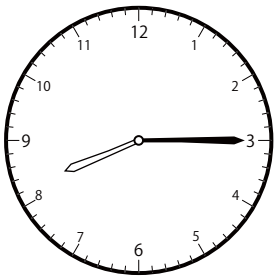

（　　）

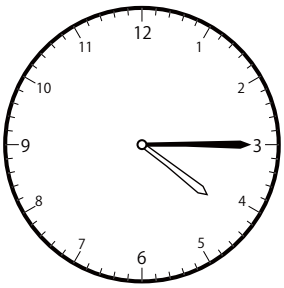

（　　）

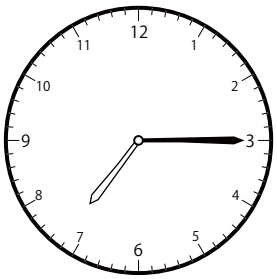

（　　）

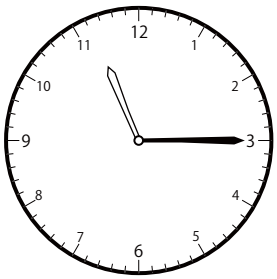

（　　）

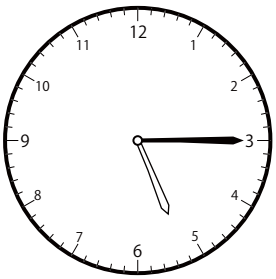

（　　）

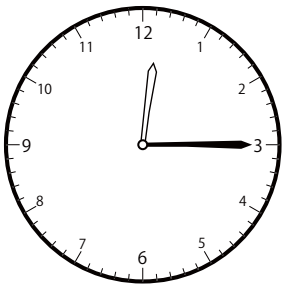

（　　）

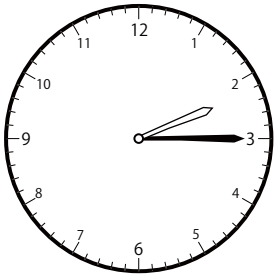

（　　）

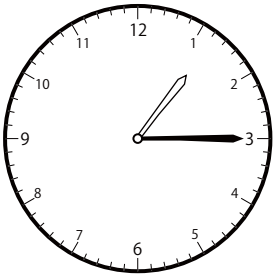

（　　）

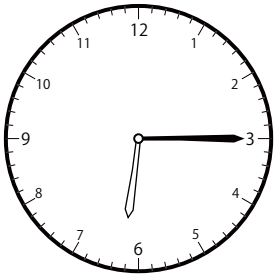

（　　）

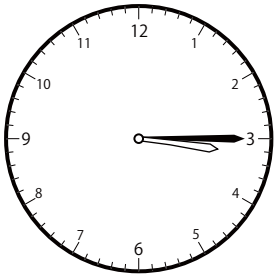

（　　）

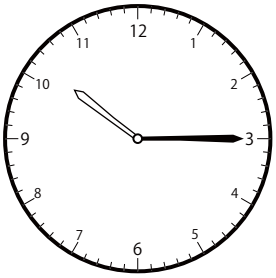

（　　）

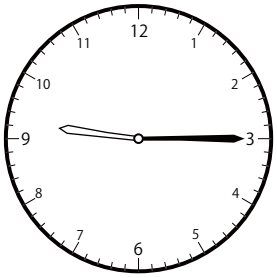

（　　）

○○時15分 単位の時計を見つけよう【C1】

問題と同じ時間の時計を見つけて（　）に○をつけましょう。

① 6時 15分の時計を見つけよう

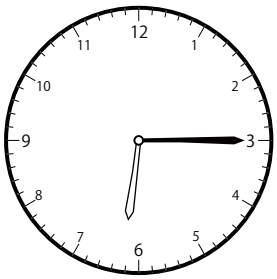

（　　）

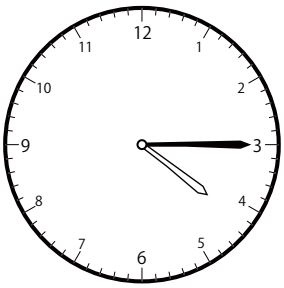

（　　）

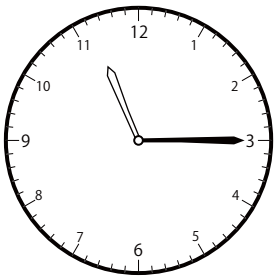

（　　）

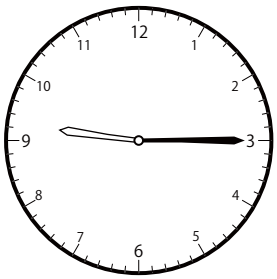

（　　）

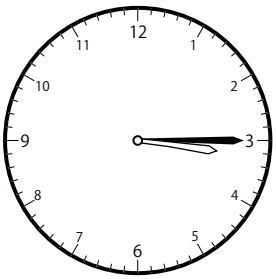

（　　）

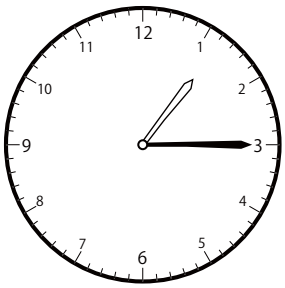

（　　）

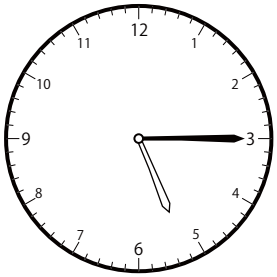

（　　）

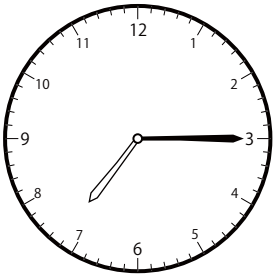

（　　）

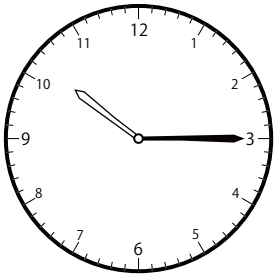

（　　）

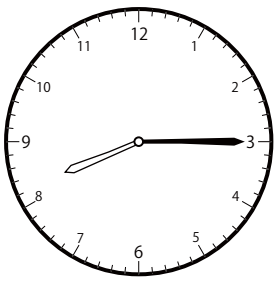

（　　）

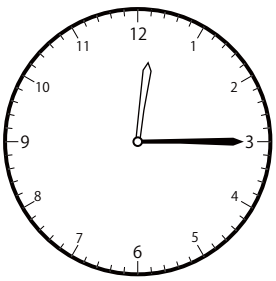

（　　）

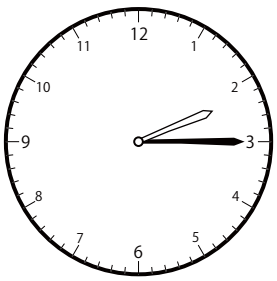

（　　）

○○時15分 単位の時計を見つけよう【C1】

問題と同じ時間の時計を見つけて（　）に○をつけましょう。

① 2時 0分の時計を見つけよう

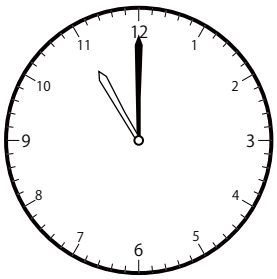

（　　）

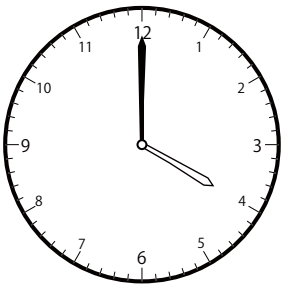

（　　）

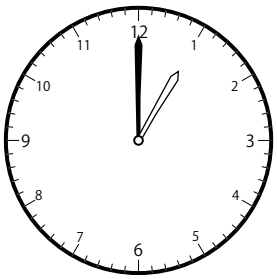

（　　）

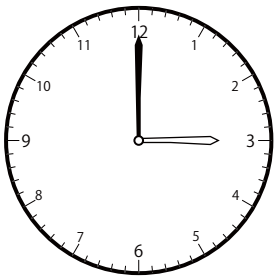

（　　）

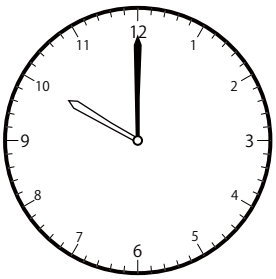

（　　）

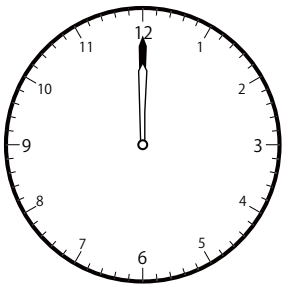

（　　）

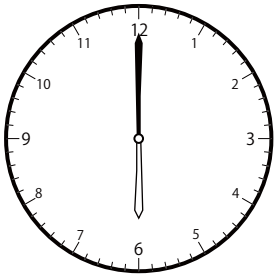

（　　）

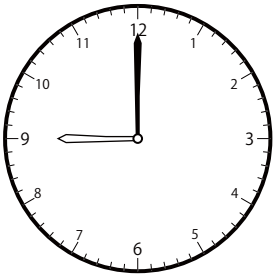

（　　）

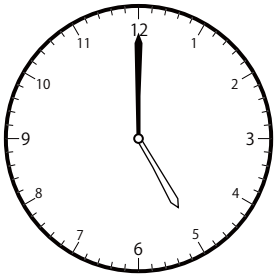

（　　）

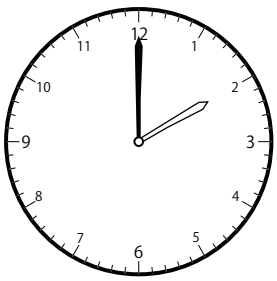

（　　）

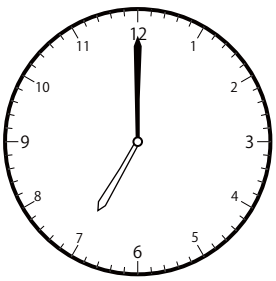

（　　）

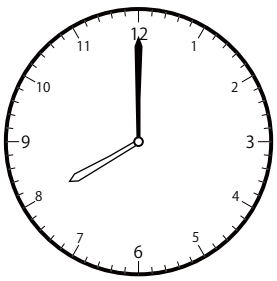

（　　）

○○時15分 単位の時計を見つけよう【C1】

問題と同じ時間の時計を見つけて（　）に○をつけましょう。

① 6時 0分の時計を見つけよう

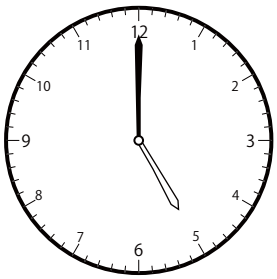

（　　）

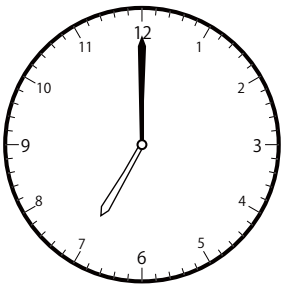

（　　）

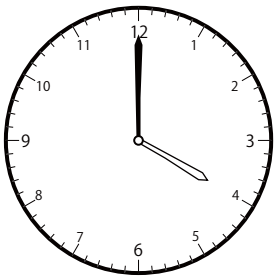

（　　）

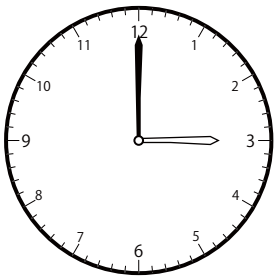

（　　）

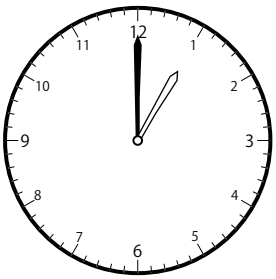

（　　）

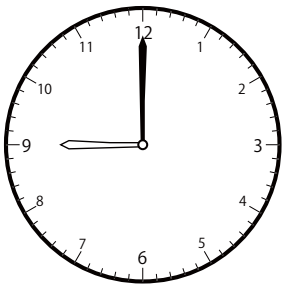

（　　）

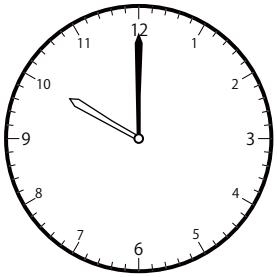

（　　）

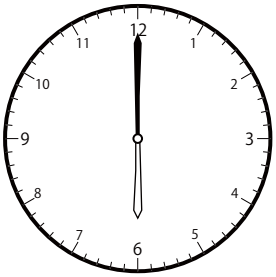

（　　）

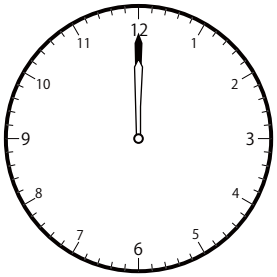

（　　）

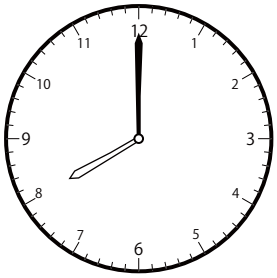

（　　）

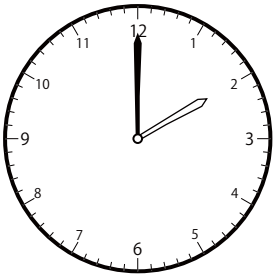

（　　）

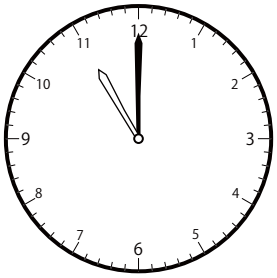

（　　）

○○時15分 単位の時計を見つけよう【C1】

問題と同じ時間の時計を見つけて（　）に○をつけましょう。

① 9時45分の時計を見つけよう

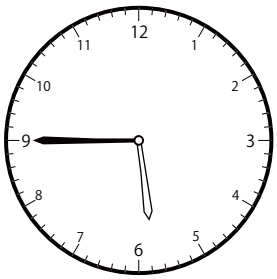

（　　）

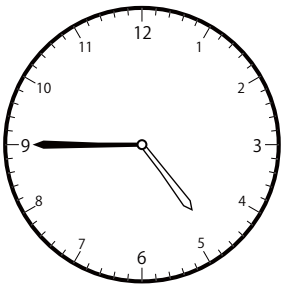

（　　）

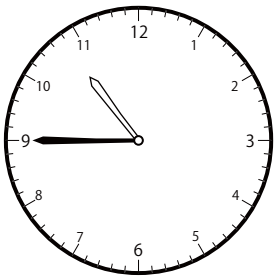

（　　）

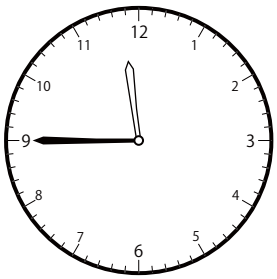

（　　）

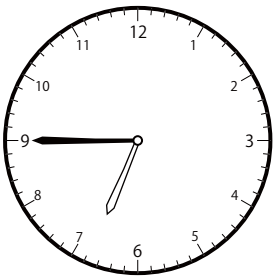

（　　）

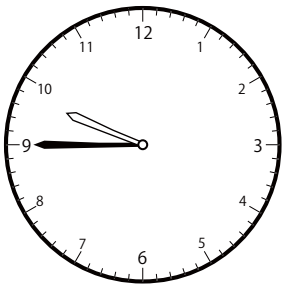

（　　）

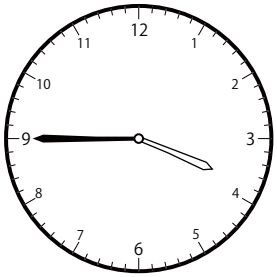

（　　）

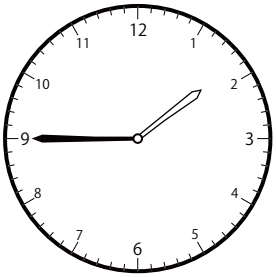

（　　）

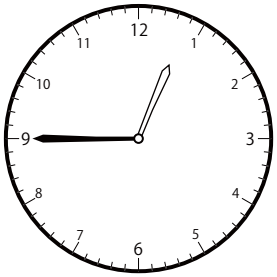

（　　）

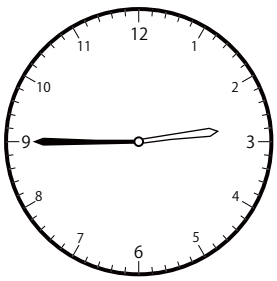

（　　）

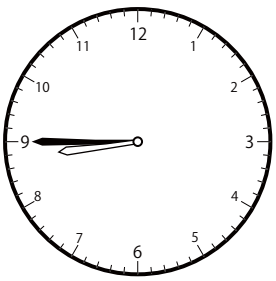

（　　）

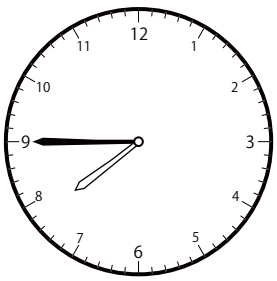

（　　）

○○時15分 単位の時計を見つけよう【C1】

問題と同じ時間の時計を見つけて（　）に○をつけましょう。

① 2時 30分の時計を見つけよう

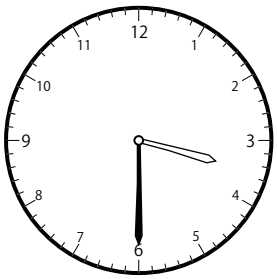

（　　）

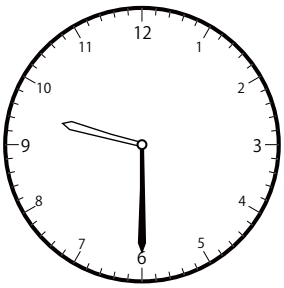

（　　）

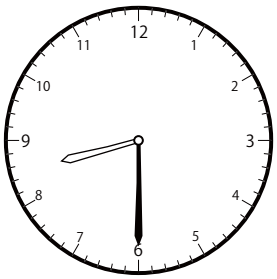

（　　）

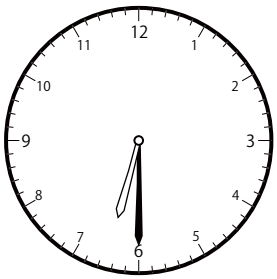

（　　）

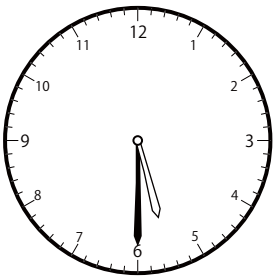

（　　）

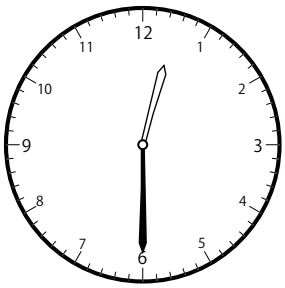

（　　）

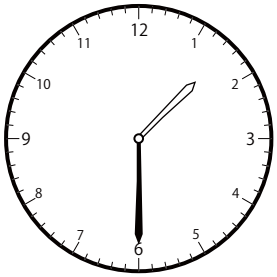

（　　）

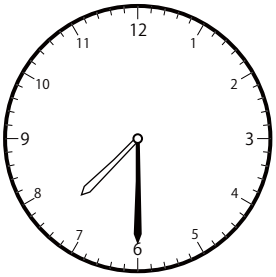

（　　）

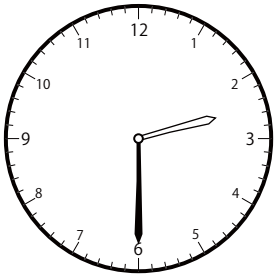

（　　）

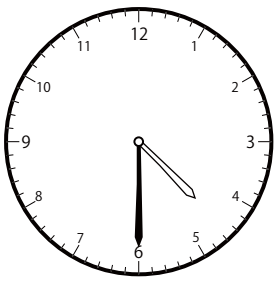

（　　）

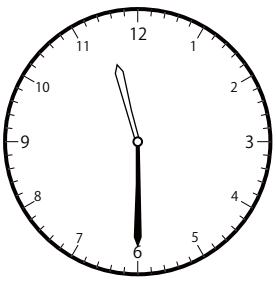

（　　）

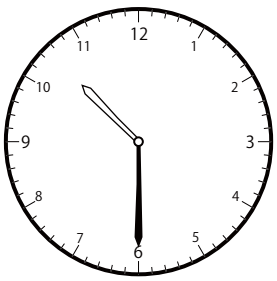

（　　）

○○時15分 単位の時計を見つけよう【C1】

問題と同じ時間の時計を見つけて（　）に○をつけましょう。

① 5時45分の時計を見つけよう

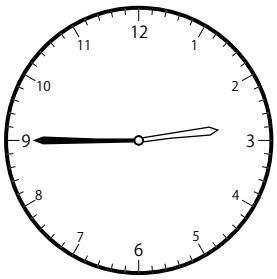

（　　）

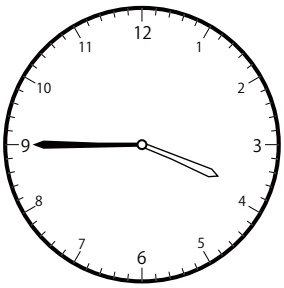

（　　）

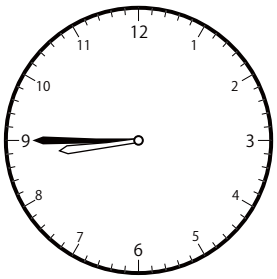

（　　）

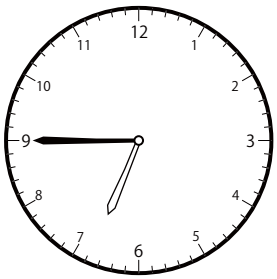

（　　）

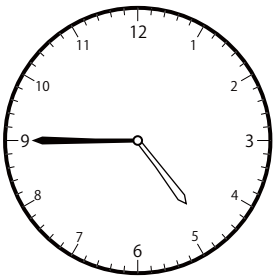

（　　）

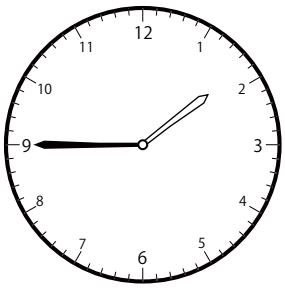

（　　）

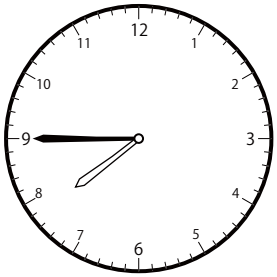

（　　）

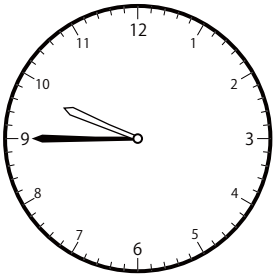

（　　）

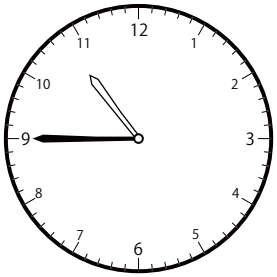

（　　）

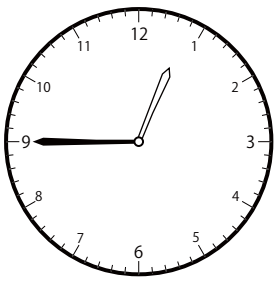

（　　）

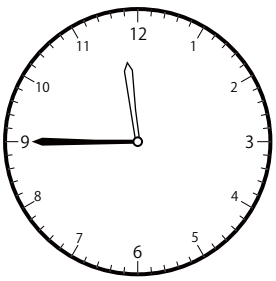

（　　）

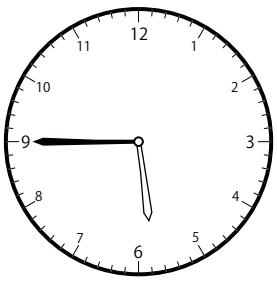

（　　）

○○時15分 単位の時計を見つけよう【C1】

問題と同じ時間の時計を見つけて（　）に○をつけましょう。

① 2時 45分の時計を見つけよう

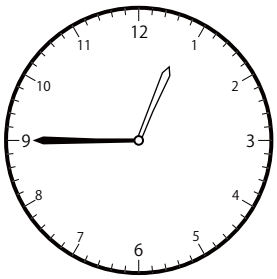

（　　）

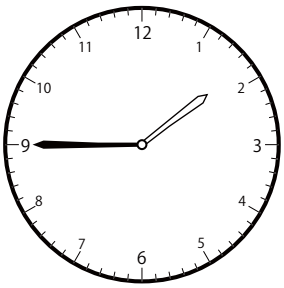

（　　）

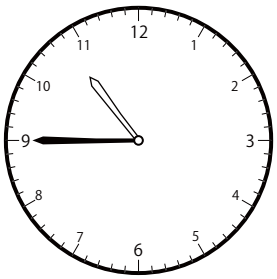

（　　）

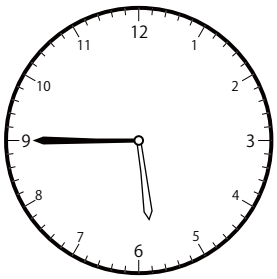

（　　）

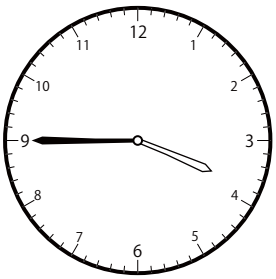

（　　）

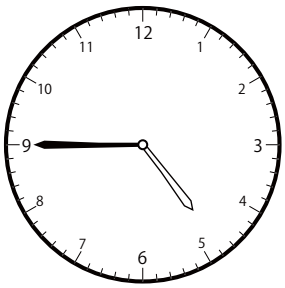

（　　）

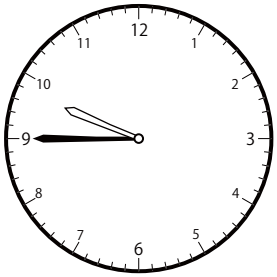

（　　）

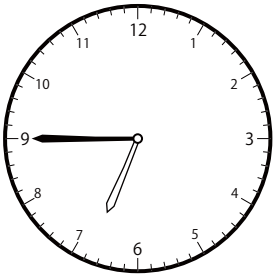

（　　）

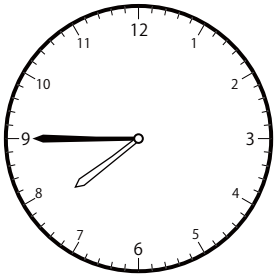

（　　）

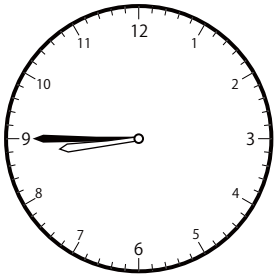

（　　）

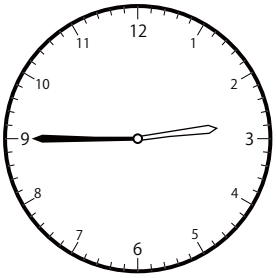

（　　）

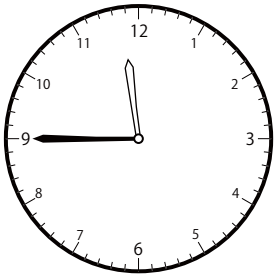

（　　）

○○時15分 単位の時計を見つけよう【C1】

問題と同じ時間の時計を見つけて（　）に○をつけましょう。

① 8時 15分の時計を見つけよう

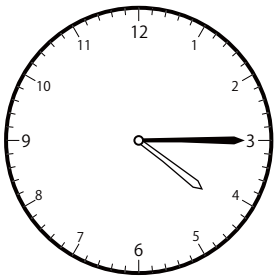

（　　）

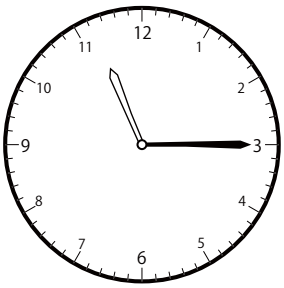

（　　）

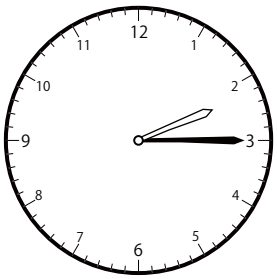

（　　）

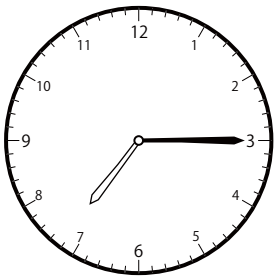

（　　）

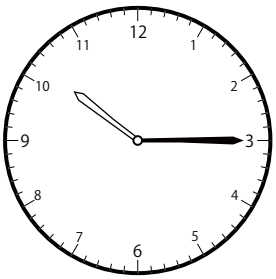

（　　）

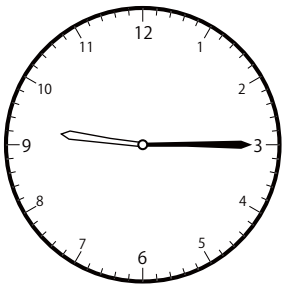

（　　）

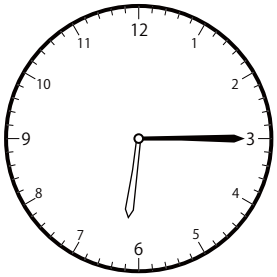

（　　）

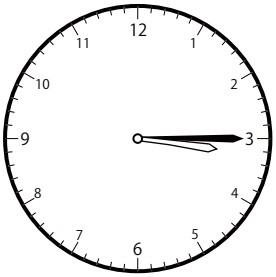

（　　）

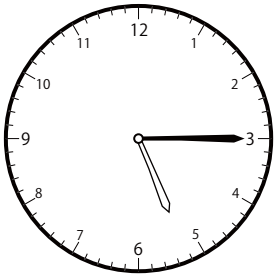

（　　）

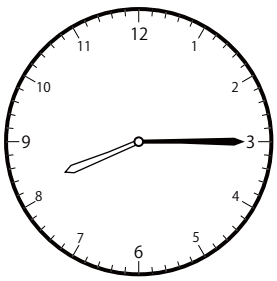

（　　）

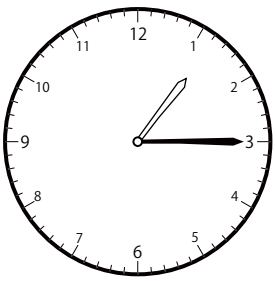

（　　）

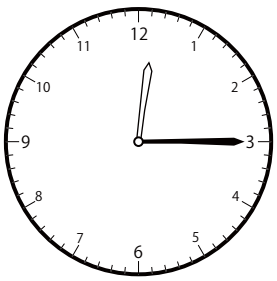

（　　）

○○時15分 単位の時計を見つけよう【C1】

問題と同じ時間の時計を見つけて（　）に○をつけましょう。

① 10時 45分の時計を見つけよう

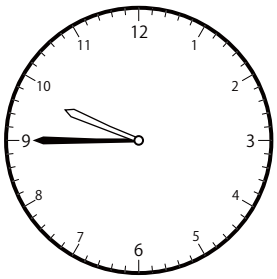

（　　）

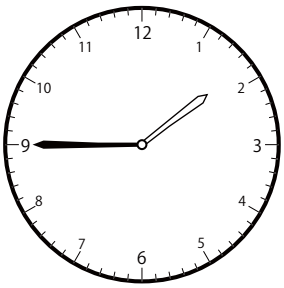

（　　）

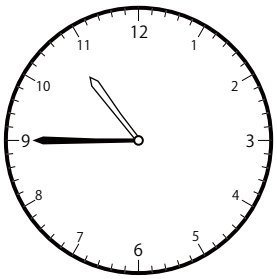

（　　）

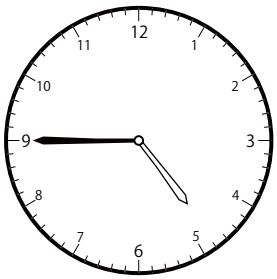

（　　）

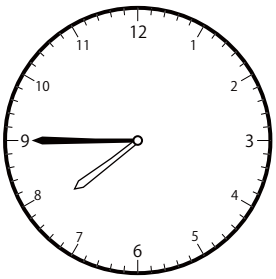

（　　）

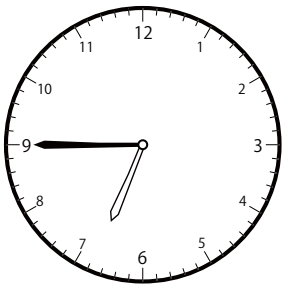

（　　）

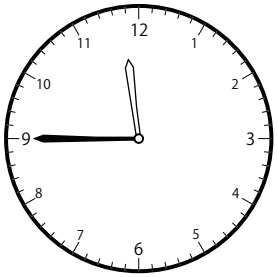

（　　）

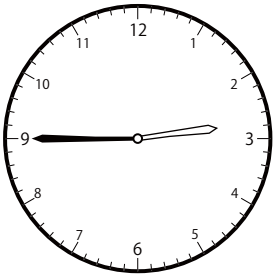

（　　）

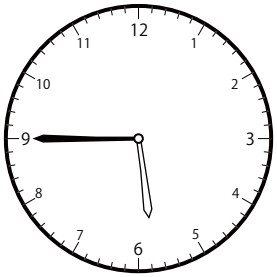

（　　）

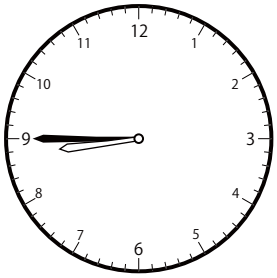

（　　）

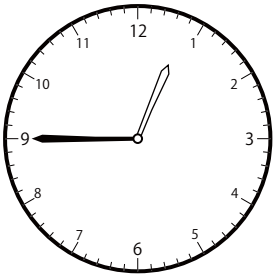

（　　）

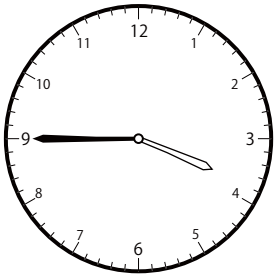

（　　）

○○時15分 単位の時計を見つけよう【C1】

問題と同じ時間の時計を見つけて（　）に○をつけましょう。

① 1時30分の時計を見つけよう

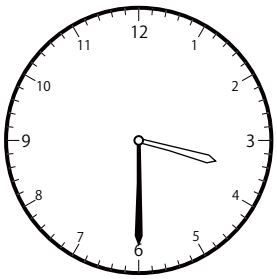

（　　）

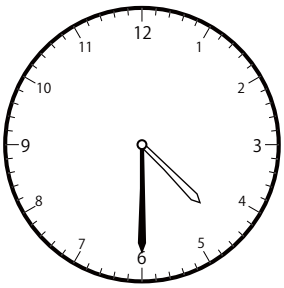

（　　）

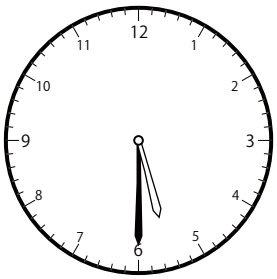

（　　）

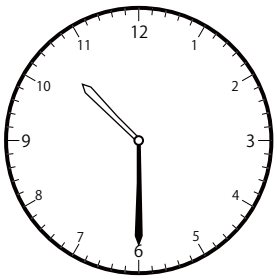

（　　）

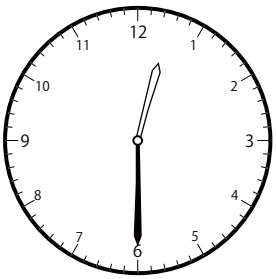

（　　）

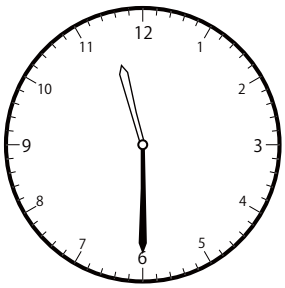

（　　）

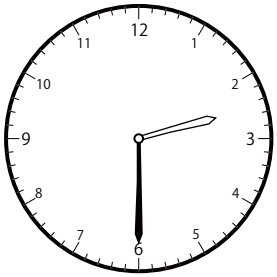

（　　）

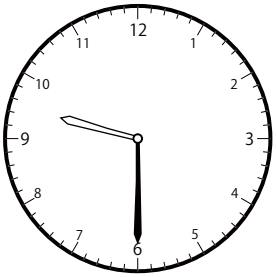

（　　）

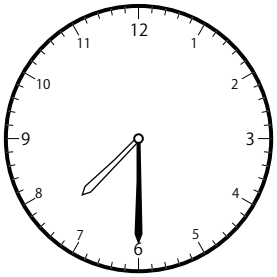

（　　）

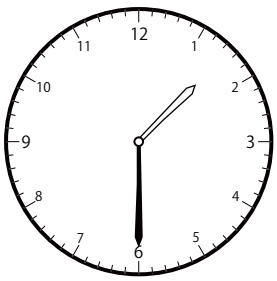

（　　）

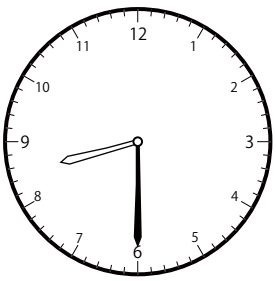

（　　）

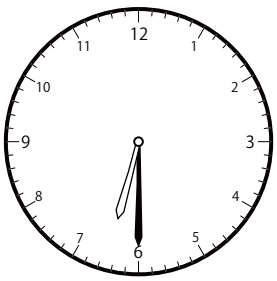

（　　）

○○時15分 単位の時計を見つけよう【C1】

問題と同じ時間の時計を見つけて（　）に○をつけましょう。

① 6時 30分の時計を見つけよう

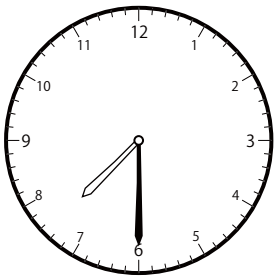

（　　）

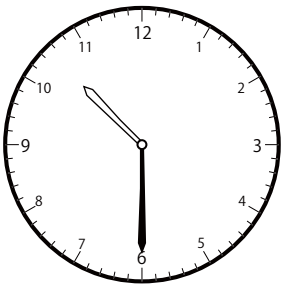

（　　）

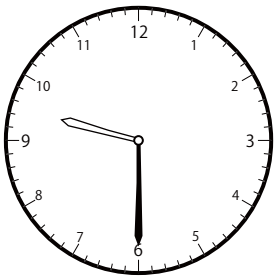

（　　）

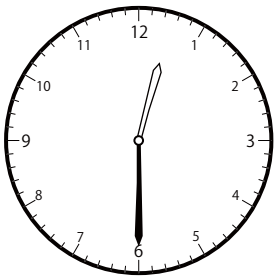

（　　）

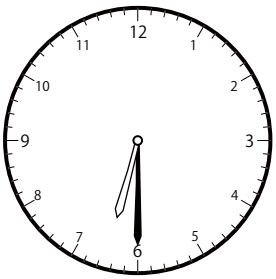

（　　）

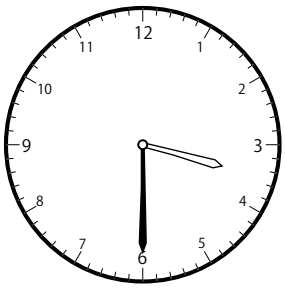

（　　）

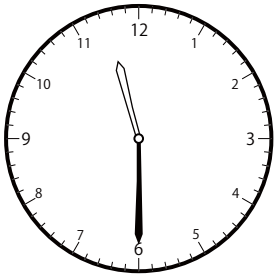

（　　）

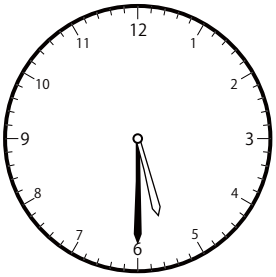

（　　）

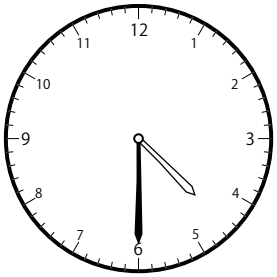

（　　）

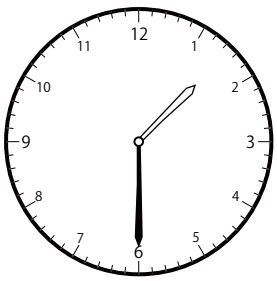

（　　）

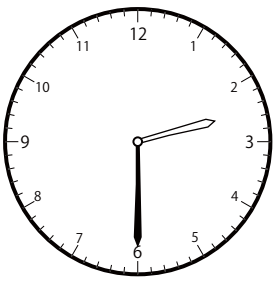

（　　）

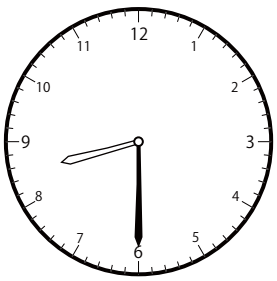

（　　）

○○時15分 単位の時計を見つけよう【C1】

問題と同じ時間の時計を見つけて（　）に○をつけましょう。

① 9時30分の時計を見つけよう

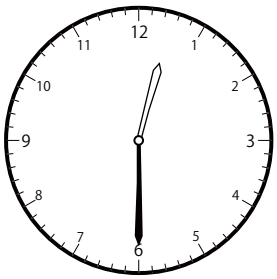

（　　）

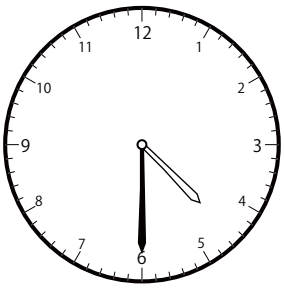

（　　）

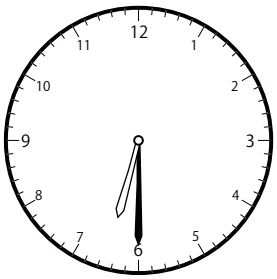

（　　）

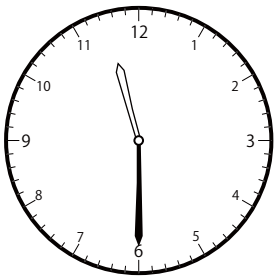

（　　）

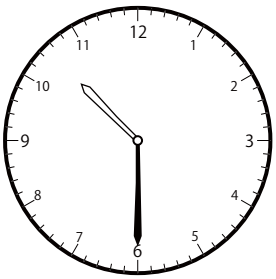

（　　）

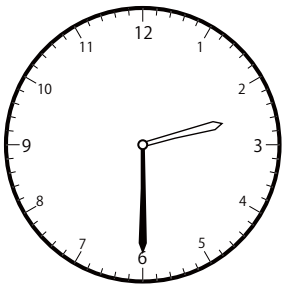

（　　）

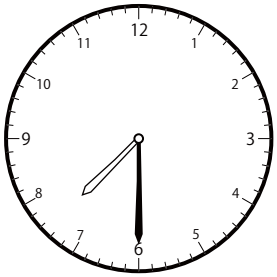

（　　）

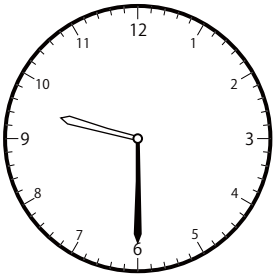

（　　）

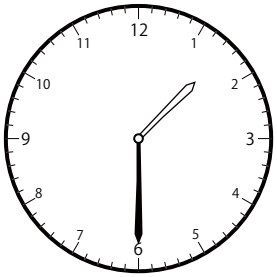

（　　）

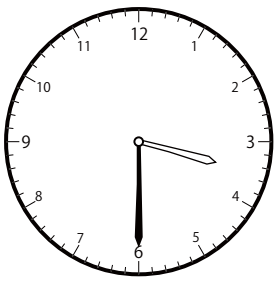

（　　）

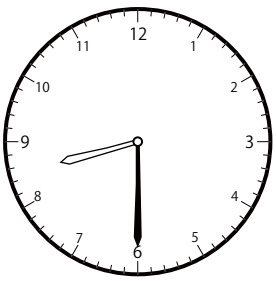

（　　）

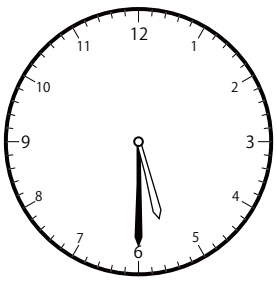

（　　）

○○時15分 単位の時計を見つけよう【C1】

問題と同じ時間の時計を見つけて（　）に○をつけましょう。

① 7時45分の時計を見つけよう

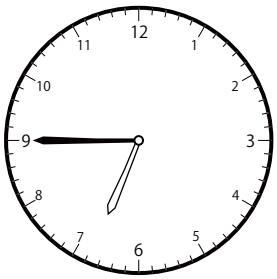

（　　）

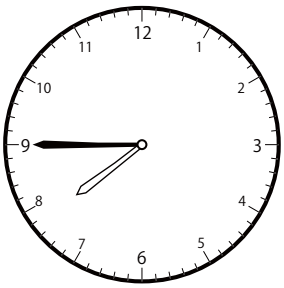

（　　）

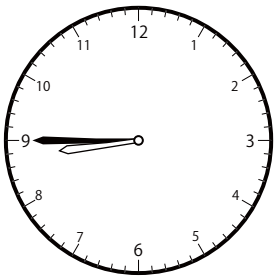

（　　）

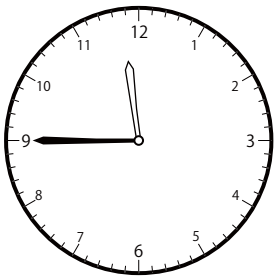

（　　）

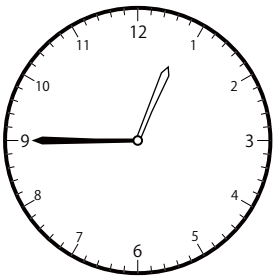

（　　）

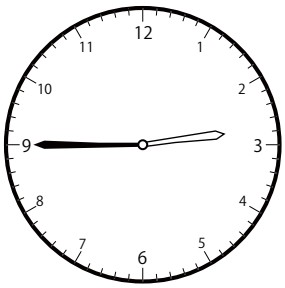

（　　）

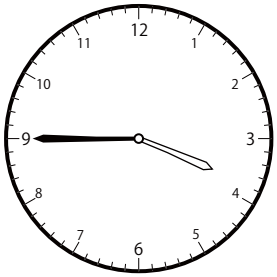

（　　）

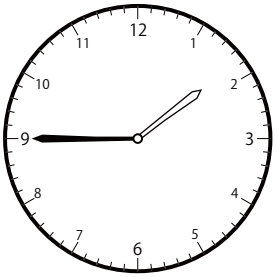

（　　）

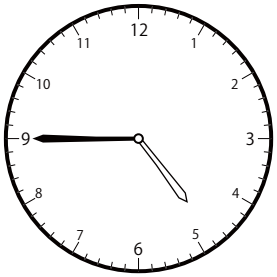

（　　）

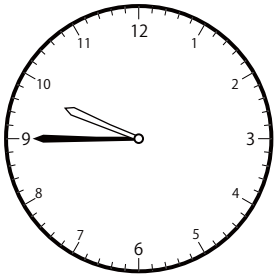

（　　）

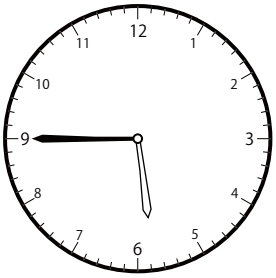

（　　）

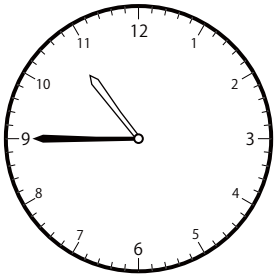

（　　）

○○時15分 単位の時計を見つけよう【C1】

問題と同じ時間の時計を見つけて（　）に○をつけましょう。

① 11時 15分の時計を見つけよう

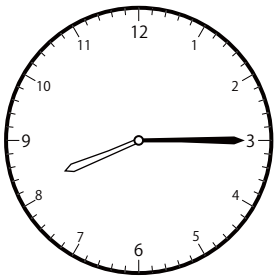

（　　）

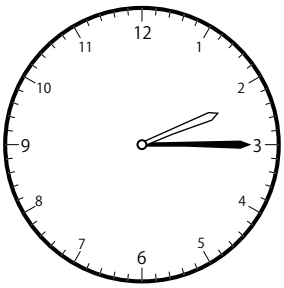

（　　）

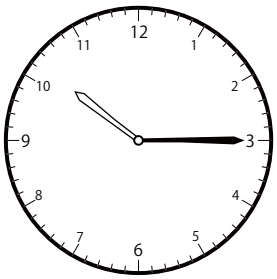

（　　）

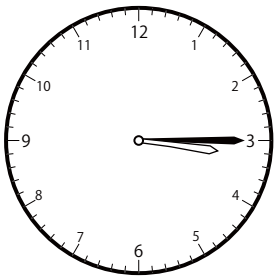

（　　）

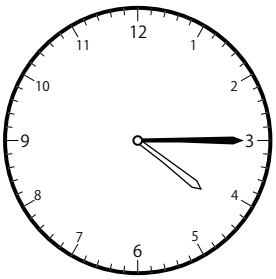

（　　）

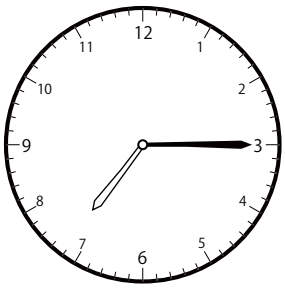

（　　）

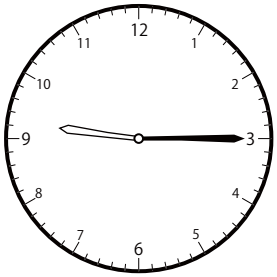

（　　）

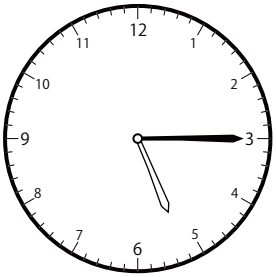

（　　）

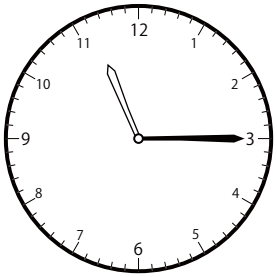

（　　）

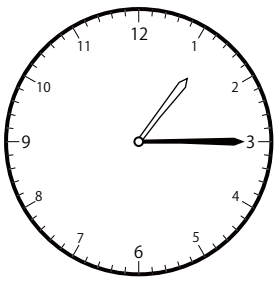

（　　）

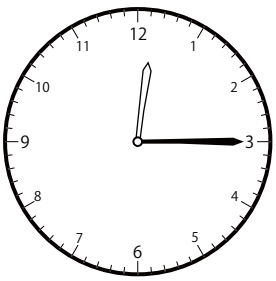

（　　）

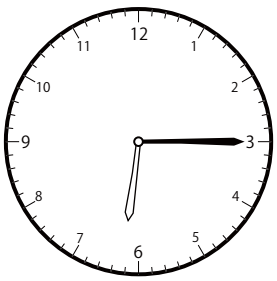

（　　）

○○時15分 単位の時計を見つけよう【C1】

問題と同じ時間の時計を見つけて（　）に○をつけましょう。

① 3時 0分の時計を見つけよう

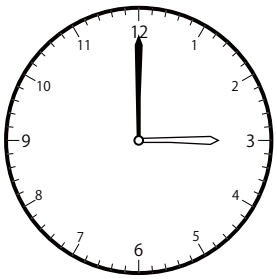

（　　）

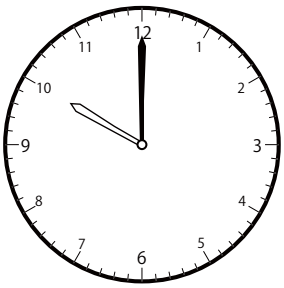

（　　）

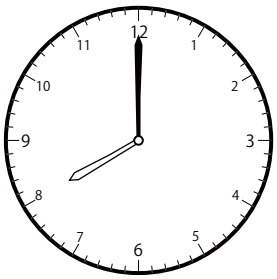

（　　）

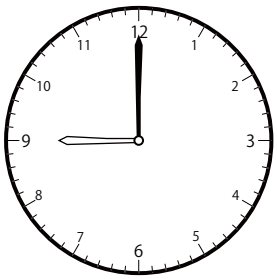

（　　）

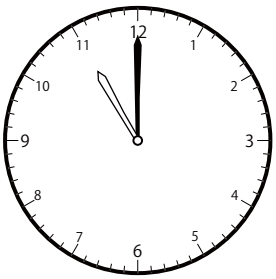

（　　）

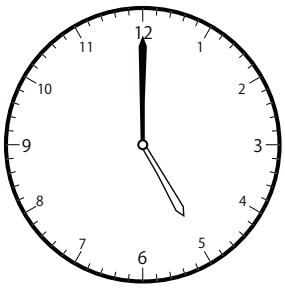

（　　）

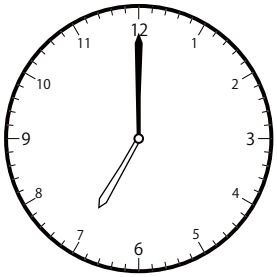

（　　）

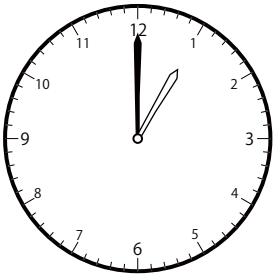

（　　）

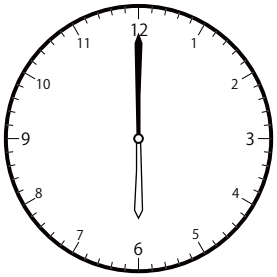

（　　）

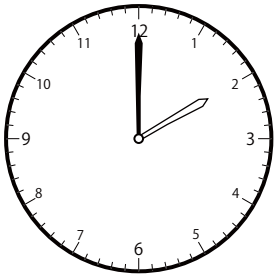

（　　）

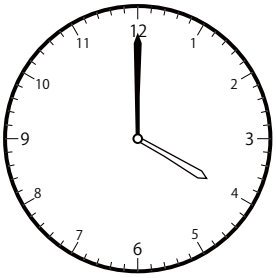

（　　）

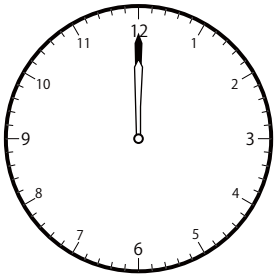

（　　）

○○時15分 単位の時計を見つけよう【C1】

問題と同じ時間の時計を見つけて（　）に○をつけましょう。

① 1時 0分の時計を見つけよう

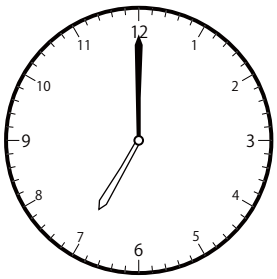

（　　）

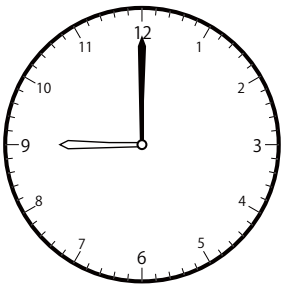

（　　）

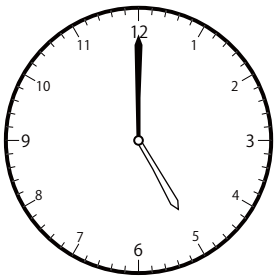

（　　）

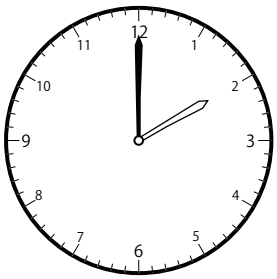

（　　）

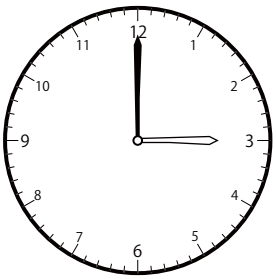

（　　）

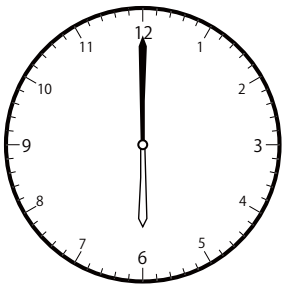

（　　）

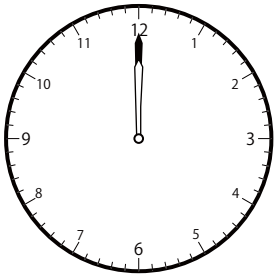

（　　）

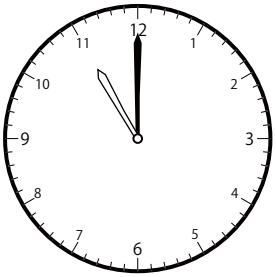

（　　）

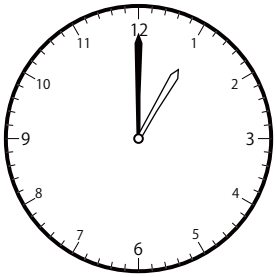

（　　）

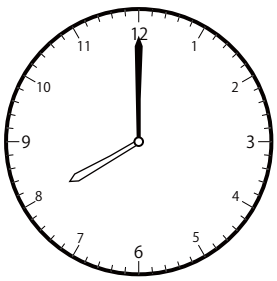

（　　）

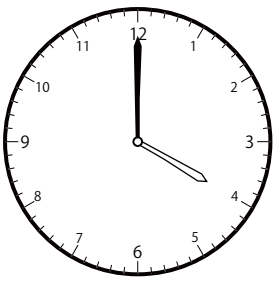

（　　）

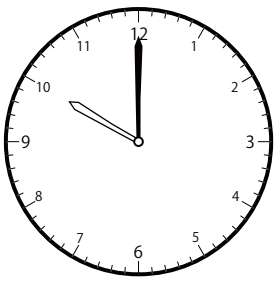

（　　）

○○時15分 単位の時計を見つけよう【C1】

問題と同じ時間の時計を見つけて（　）に○をつけましょう。

① 10時 30分の時計を見つけよう

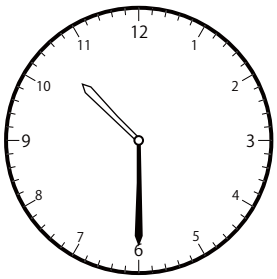

（　　）

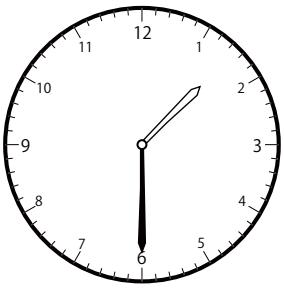

（　　）

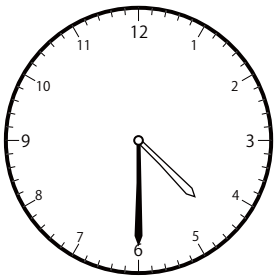

（　　）

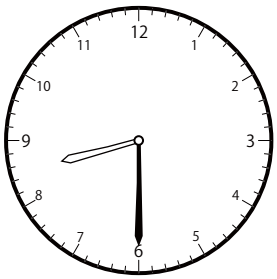

（　　）

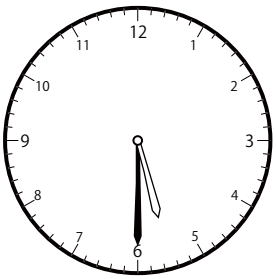

（　　）

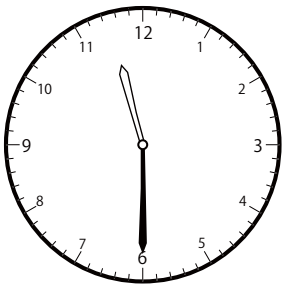

（　　）

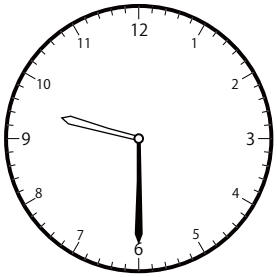

（　　）

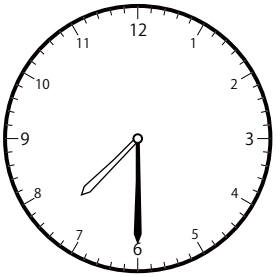

（　　）

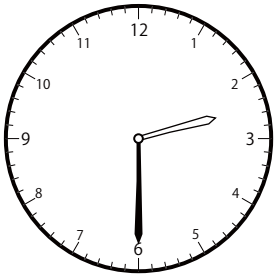

（　　）

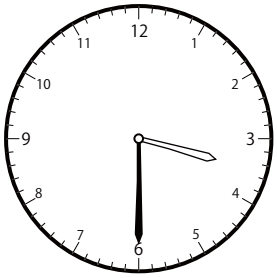

（　　）

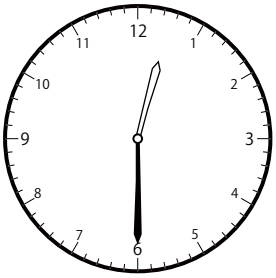

（　　）

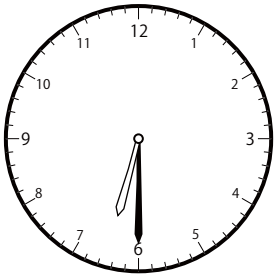

（　　）

○○時15分 単位の時計を見つけよう【C1】

問題と同じ時間の時計を見つけて（　）に○をつけましょう。

① 10時 0 分の時計を見つけよう

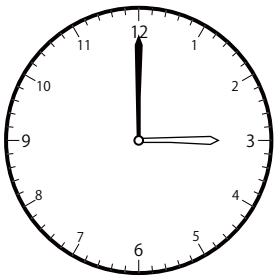

（　　）

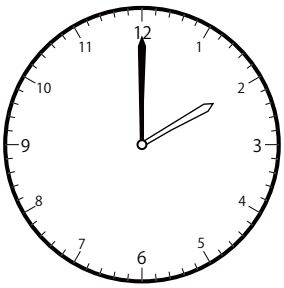

（　　）

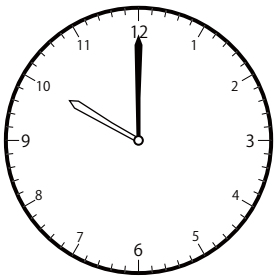

（　　）

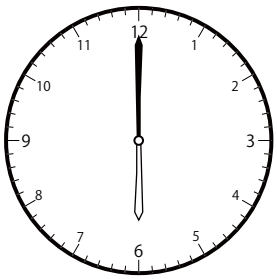

（　　）

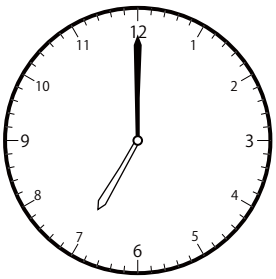

（　　）

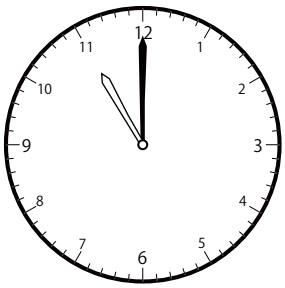

（　　）

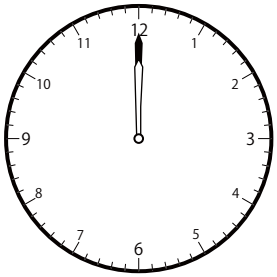

（　　）

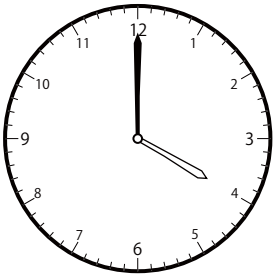

（　　）

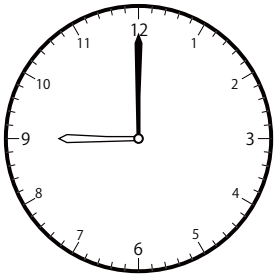

（　　）

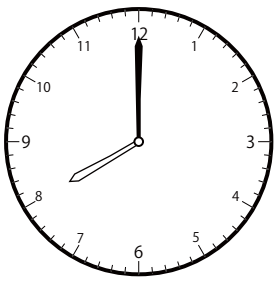

（　　）

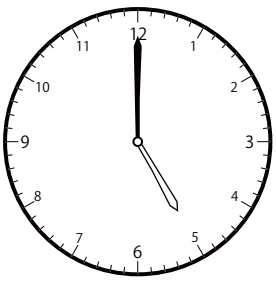

（　　）

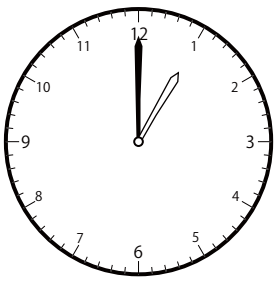

（　　）

○○時15分 単位の時計を見つけよう【C1】

問題と同じ時間の時計を見つけて（　）に○をつけましょう。

① 4時45分の時計を見つけよう

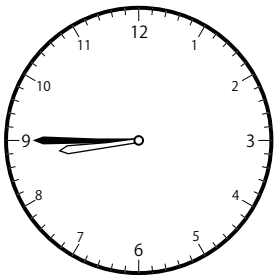

（　　）

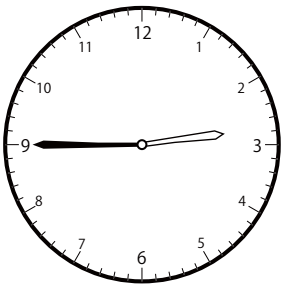

（　　）

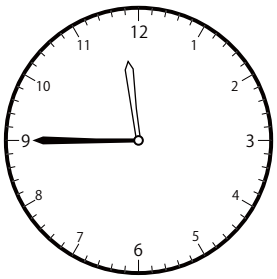

（　　）

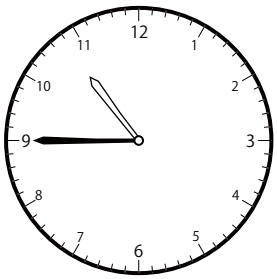

（　　）

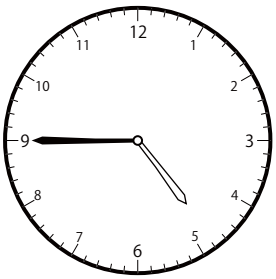

（　　）

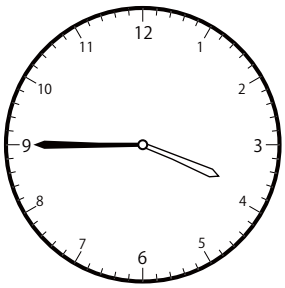

（　　）

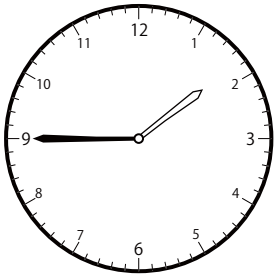

（　　）

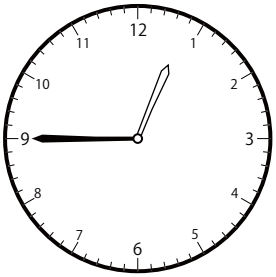

（　　）

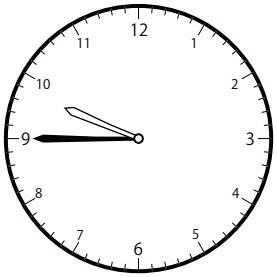

（　　）

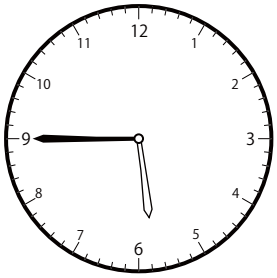

（　　）

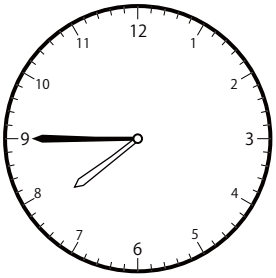

（　　）

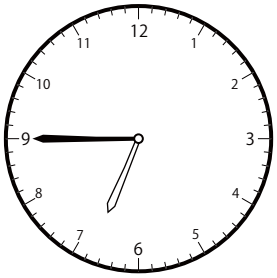

（　　）

○○時15分 単位の時計を見つけよう【C1】

問題と同じ時間の時計を見つけて（　）に○をつけましょう。

① 8時45分の時計を見つけよう

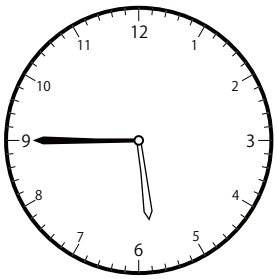

（　　）

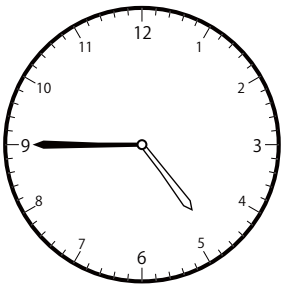

（　　）

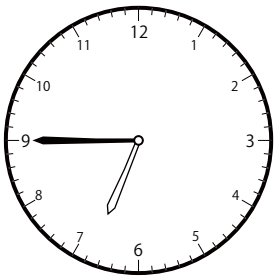

（　　）

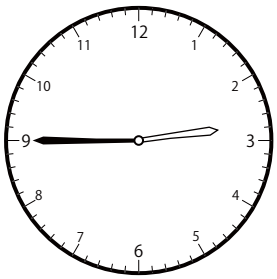

（　　）

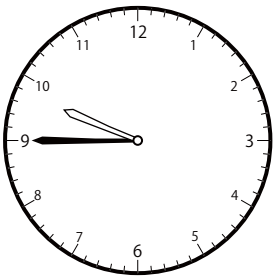

（　　）

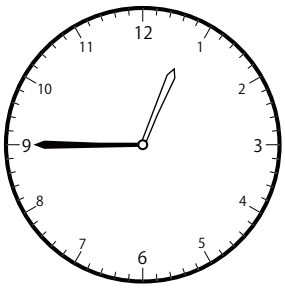

（　　）

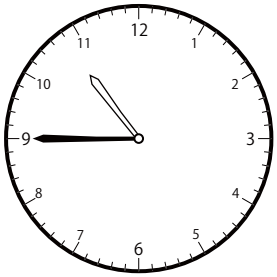

（　　）

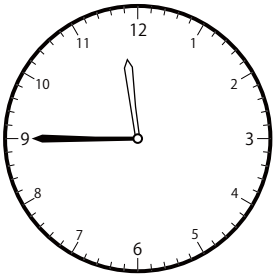

（　　）

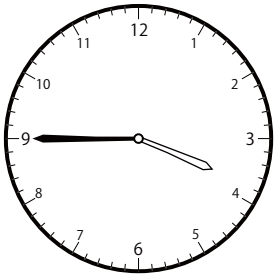

（　　）

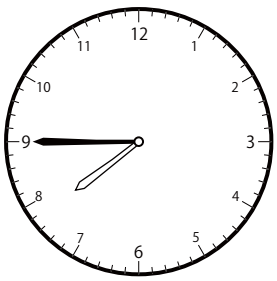

（　　）

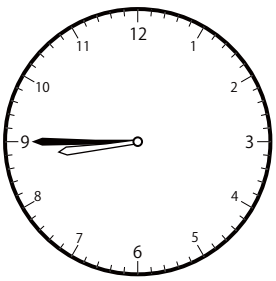

（　　）

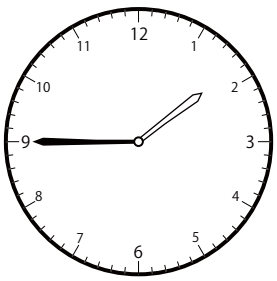

（　　）

○○時15分 単位の時計を見つけよう【C1】

問題と同じ時間の時計を見つけて（　）に○をつけましょう。

① 6時45分の時計を見つけよう

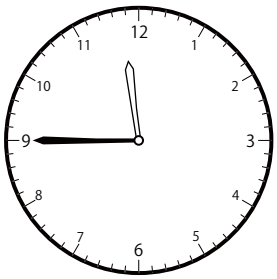

（　　）

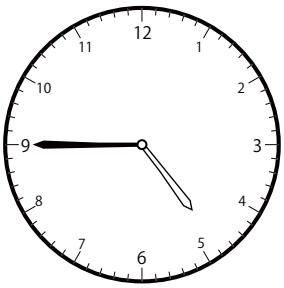

（　　）

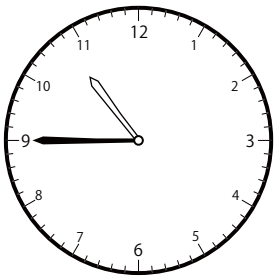

（　　）

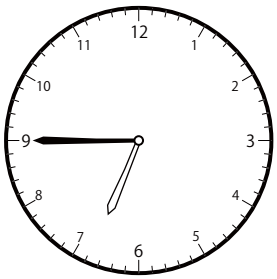

（　　）

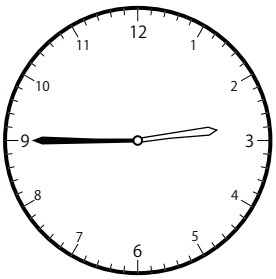

（　　）

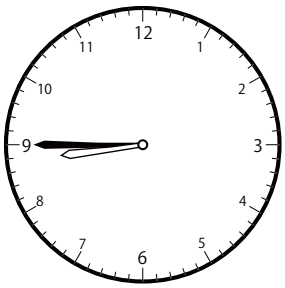

（　　）

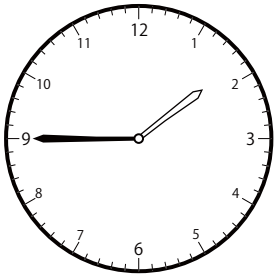

（　　）

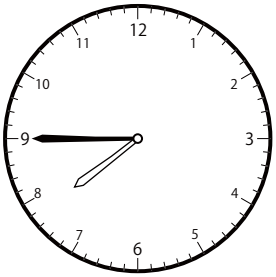

（　　）

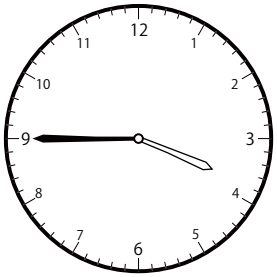

（　　）

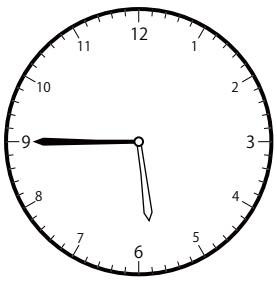

（　　）

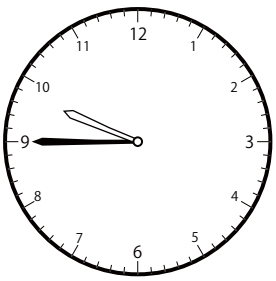

（　　）

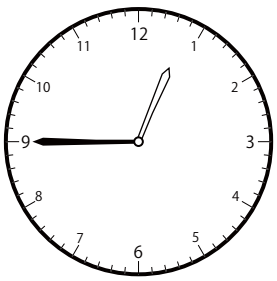

（　　）

○○時15分 単位の時計を見つけよう【C1】

問題と同じ時間の時計を見つけて（　）に○をつけましょう。

① 8時30分の時計を見つけよう

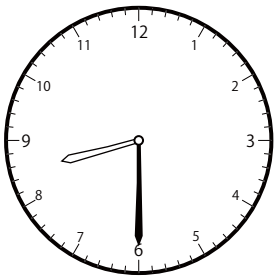

（　　）

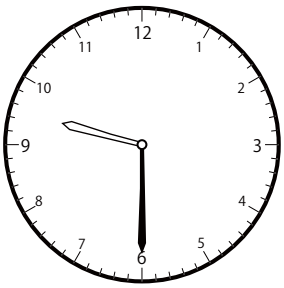

（　　）

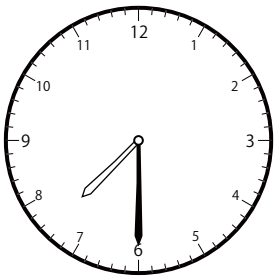

（　　）

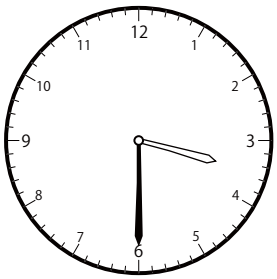

（　　）

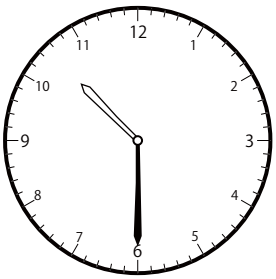

（　　）

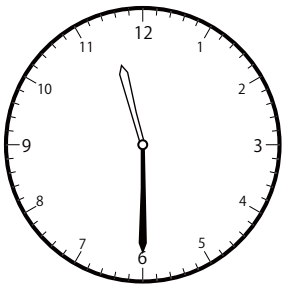

（　　）

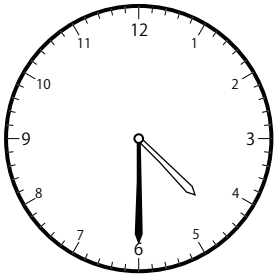

（　　）

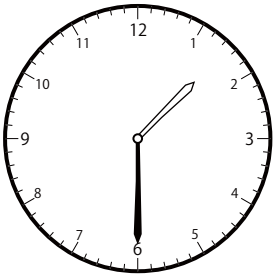

（　　）

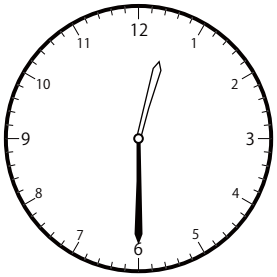

（　　）

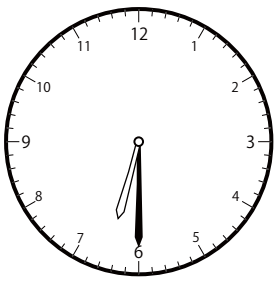

（　　）

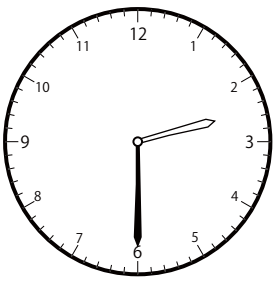

（　　）

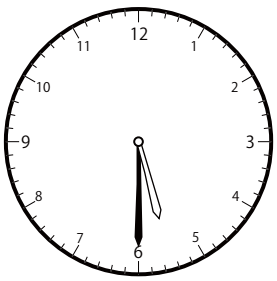

（　　）

○○時15分 単位の時計を見つけよう【C1】

問題と同じ時間の時計を見つけて（　）に○をつけましょう。

① 7時 30分の時計を見つけよう

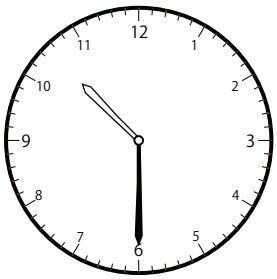

（　　）

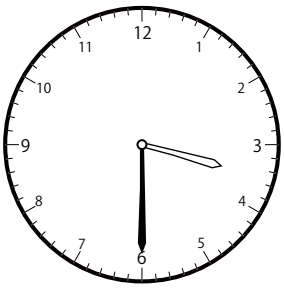

（　　）

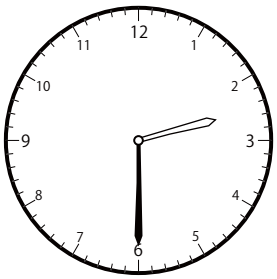

（　　）

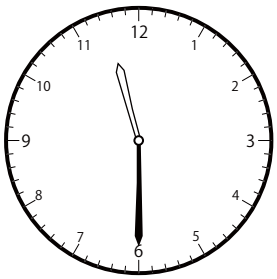

（　　）

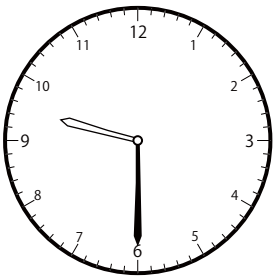

（　　）

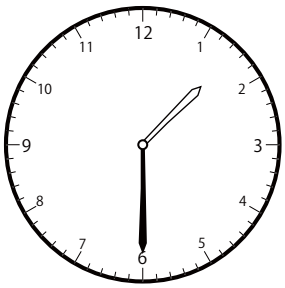

（　　）

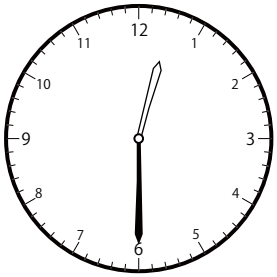

（　　）

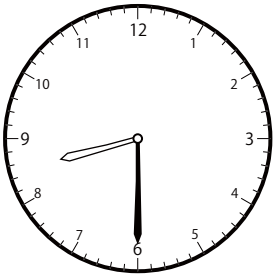

（　　）

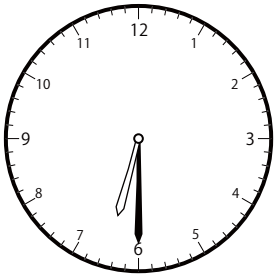

（　　）

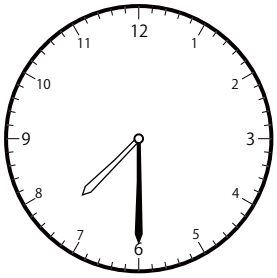

（　　）

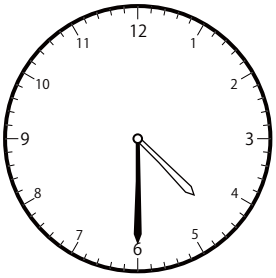

（　　）

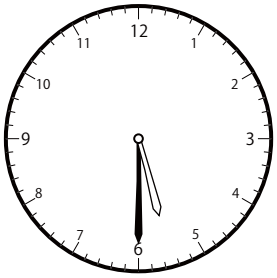

（　　）

○○時15分 単位の時計を見つけよう【C1】

問題と同じ時間の時計を見つけて（　）に○をつけましょう。

① 10時 15分の時計を見つけよう

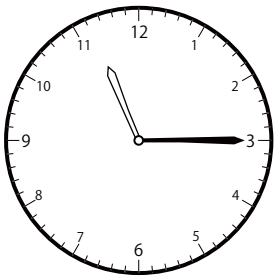

（　　）

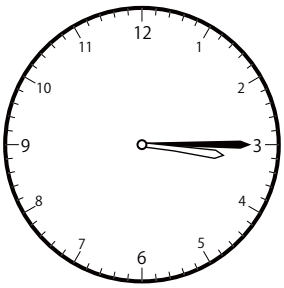

（　　）

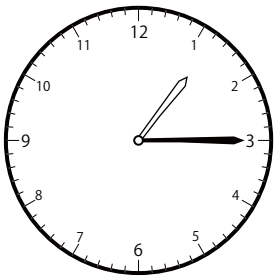

（　　）

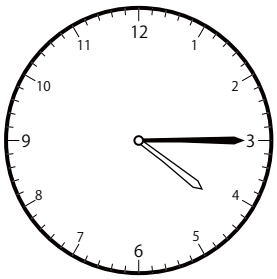

（　　）

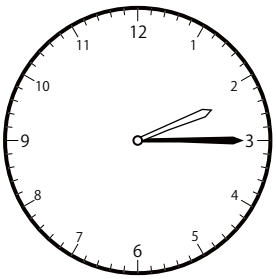

（　　）

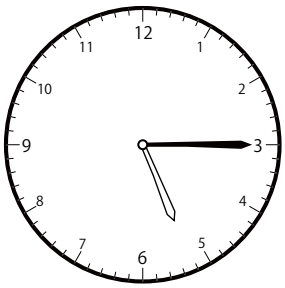

（　　）

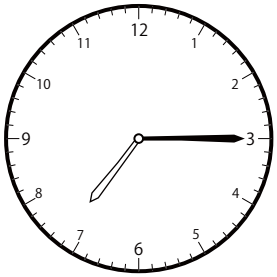

（　　）

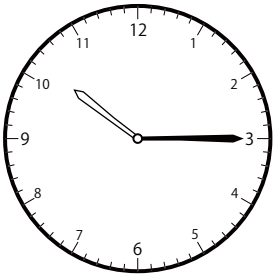

（　　）

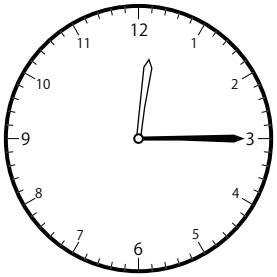

（　　）

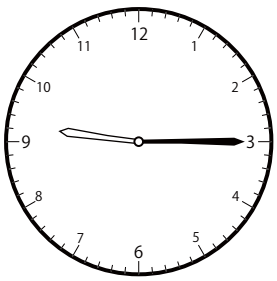

（　　）

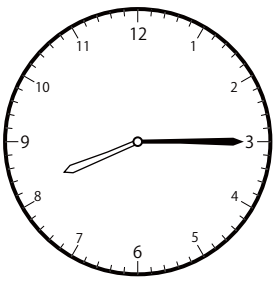

（　　）

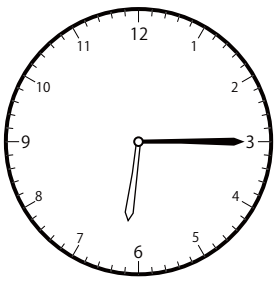

（　　）

○○時15分 単位の時計を見つけよう【C1】

問題と同じ時間の時計を見つけて（　）に○をつけましょう。

① 4時 0分の時計を見つけよう

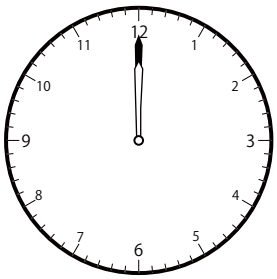

（　　）

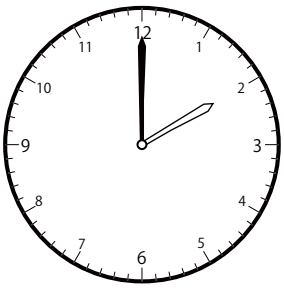

（　　）

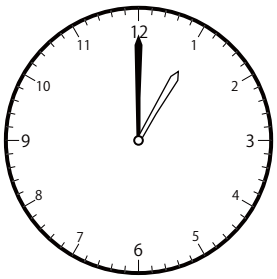

（　　）

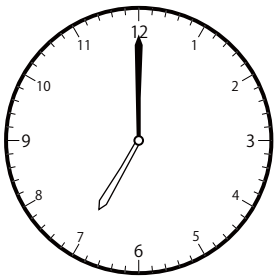

（　　）

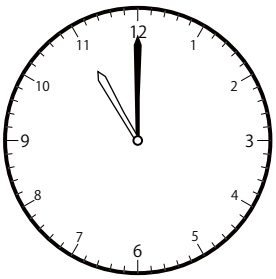

（　　）

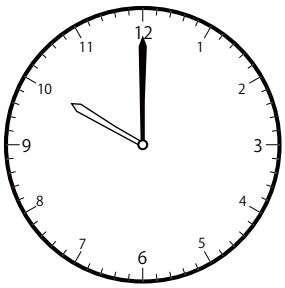

（　　）

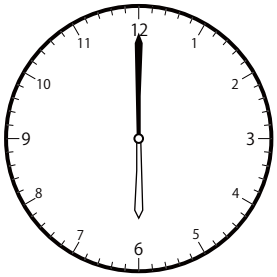

（　　）

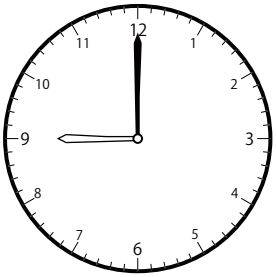

（　　）

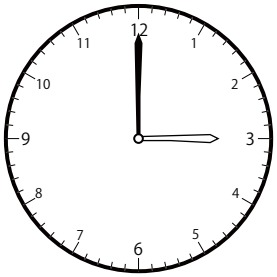

（　　）

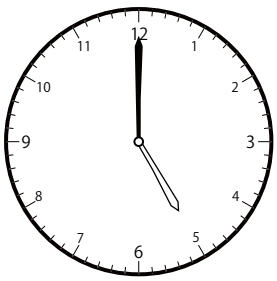

（　　）

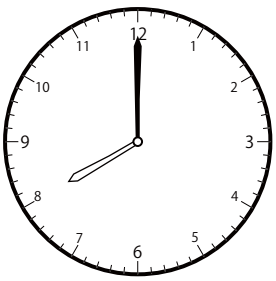

（　　）

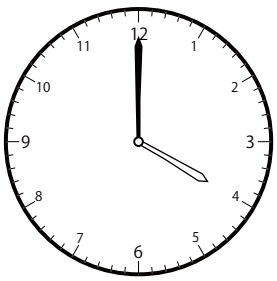

（　　）

○○時15分 単位の時計を見つけよう【C1】
問題と同じ時間の時計を見つけて（　）に○をつけましょう。

① 3時 15分の時計を見つけよう

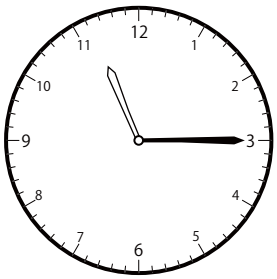
（　　）

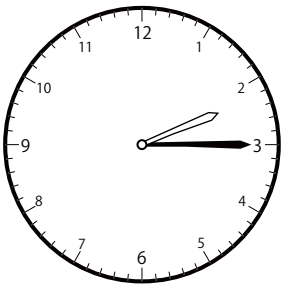
（　　）

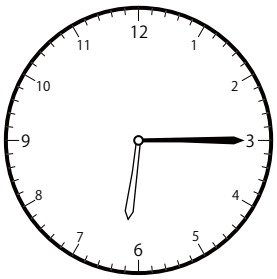
（　　）

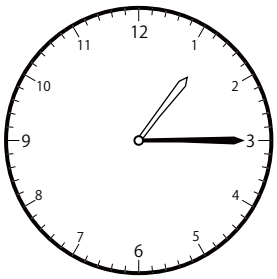
（　　）

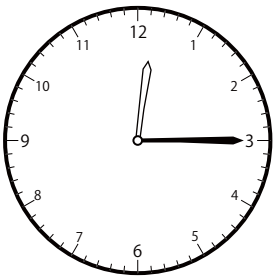
（　　）

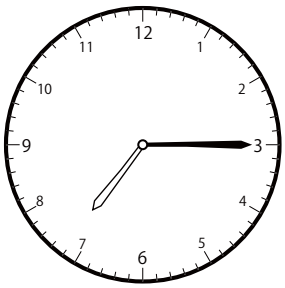
（　　）

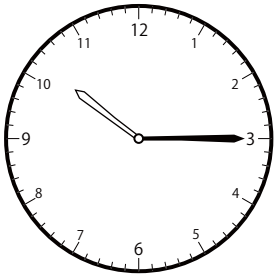
（　　）

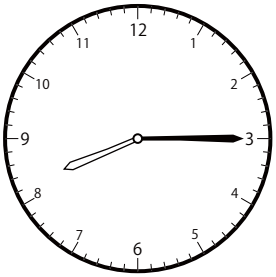
（　　）

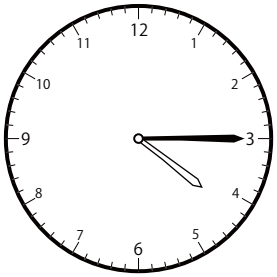
（　　）

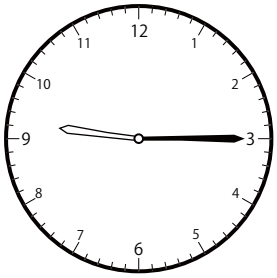
（　　）

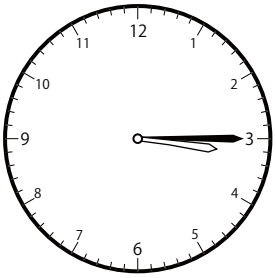
（　　）

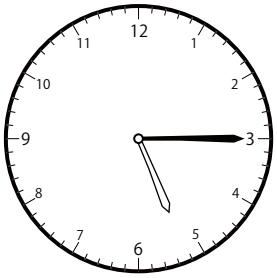
（　　）

○○時15分 単位の時計を見つけよう【C1】

問題と同じ時間の時計を見つけて（　）に○をつけましょう。

① 8時 15分の時計を見つけよう

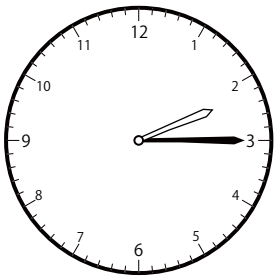

（　　）

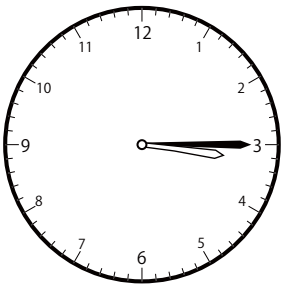

（　　）

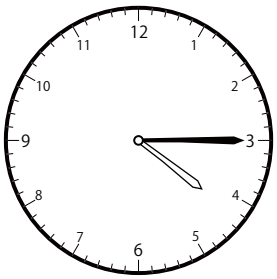

（　　）

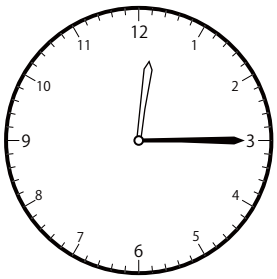

（　　）

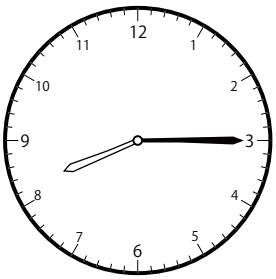

（　　）

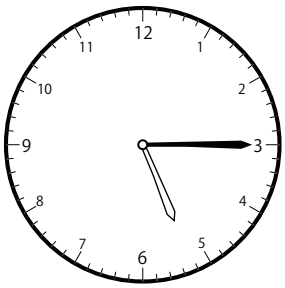

（　　）

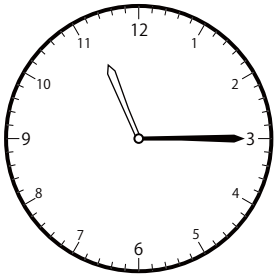

（　　）

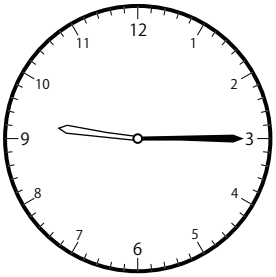

（　　）

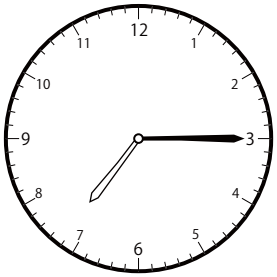

（　　）

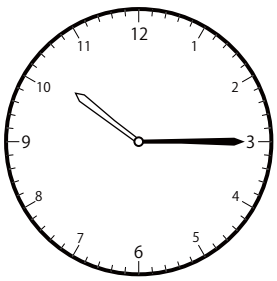

（　　）

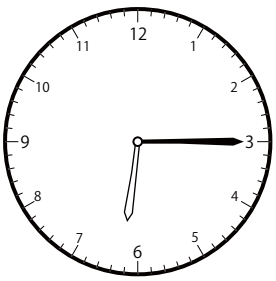

（　　）

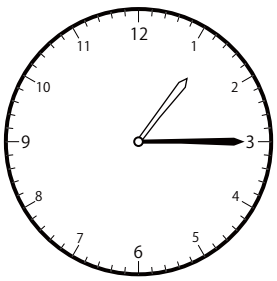

（　　）

○○時15分 単位の時計を見つけよう【C1】

問題と同じ時間の時計を見つけて（　）に○をつけましょう。

① 5時 15分の時計を見つけよう

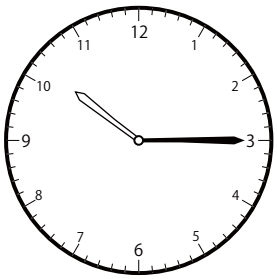

（　　）

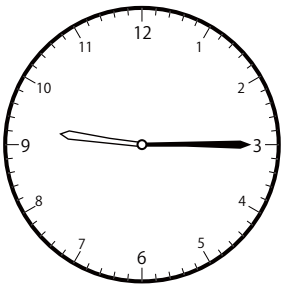

（　　）

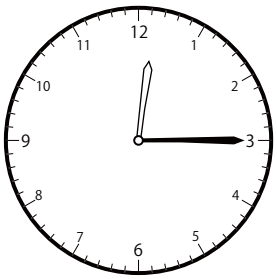

（　　）

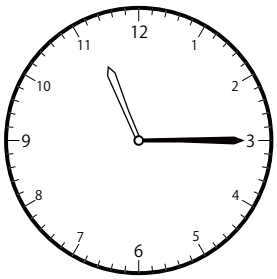

（　　）

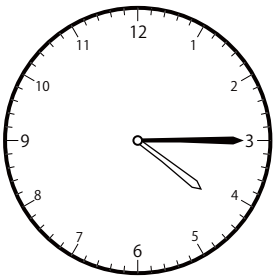

（　　）

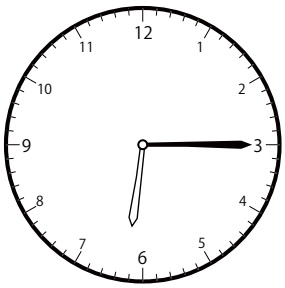

（　　）

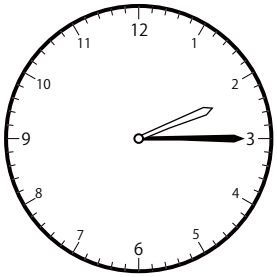

（　　）

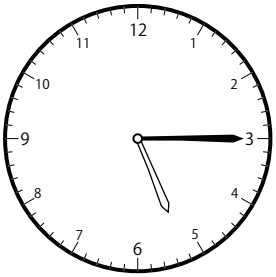

（　　）

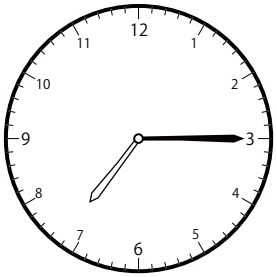

（　　）

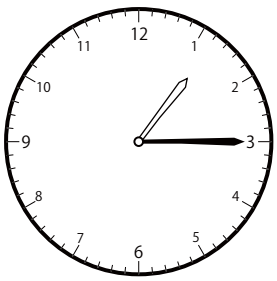

（　　）

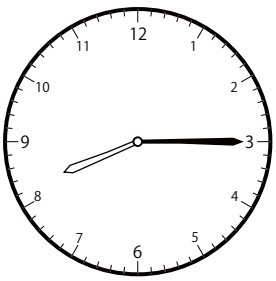

（　　）

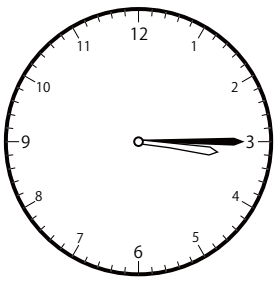

（　　）

○○時15分 単位の時計を見つけよう【C1】
問題と同じ時間の時計を見つけて（　）に○をつけましょう。

① 11時 30分の時計を見つけよう

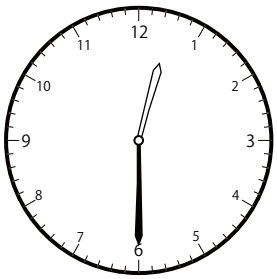
（　　）

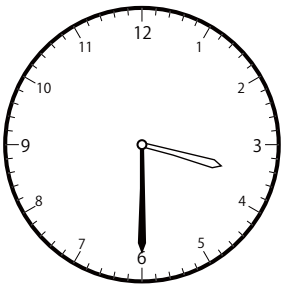
（　　）

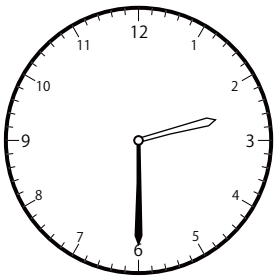
（　　）

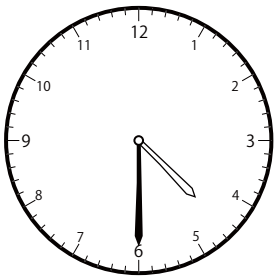
（　　）

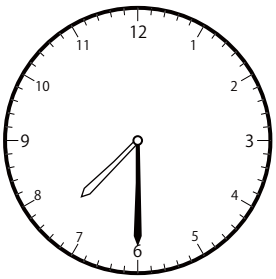
（　　）

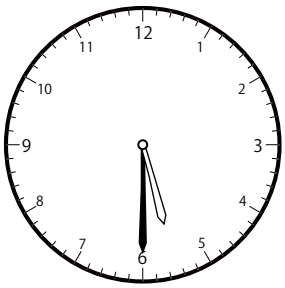
（　　）

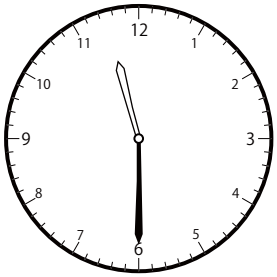
（　　）

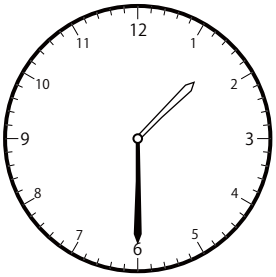
（　　）

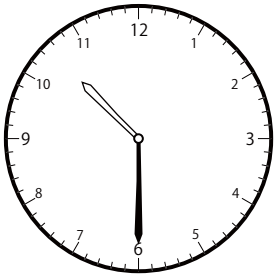
（　　）

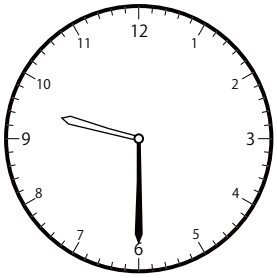
（　　）

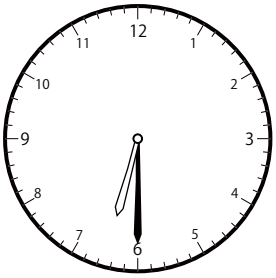
（　　）

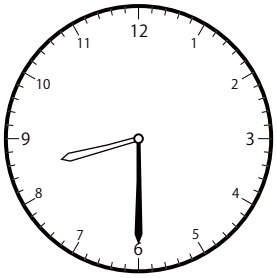
（　　）

○○時15分 単位の時計を見つけよう【C1】

問題と同じ時間の時計を見つけて（　）に○をつけましょう。

① 12時 0 分の時計を見つけよう

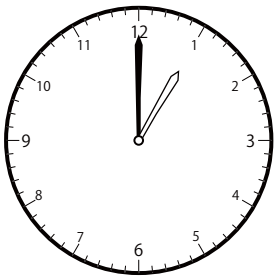

（　　）

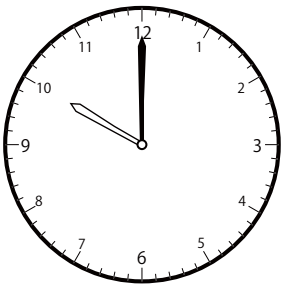

（　　）

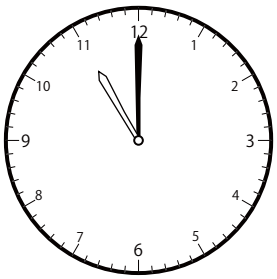

（　　）

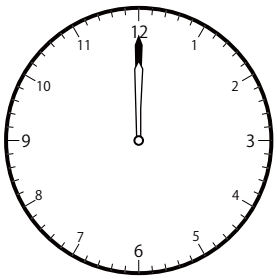

（　　）

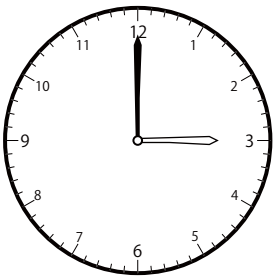

（　　）

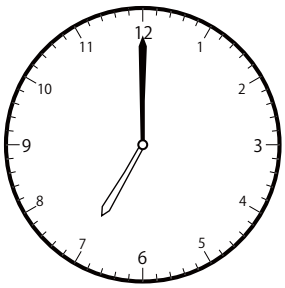

（　　）

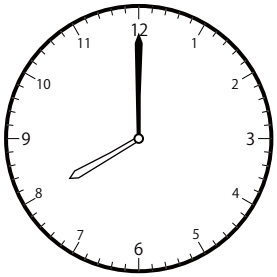

（　　）

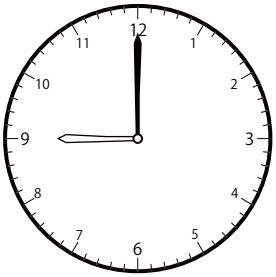

（　　）

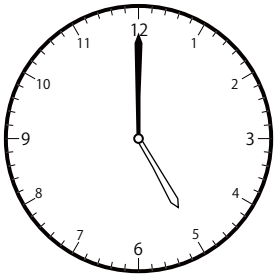

（　　）

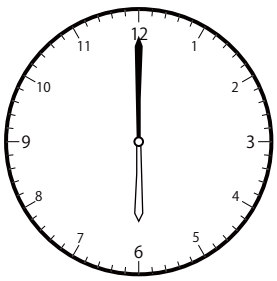

（　　）

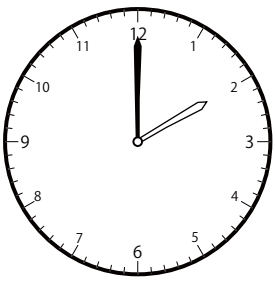

（　　）

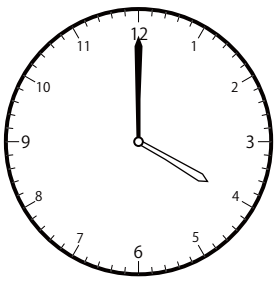

（　　）

○○時15分 単位の時計を見つけよう【C1】

問題と同じ時間の時計を見つけて（　）に○をつけましょう。

① 3時45分の時計を見つけよう

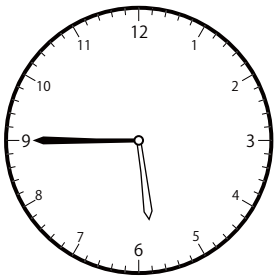

（　　）

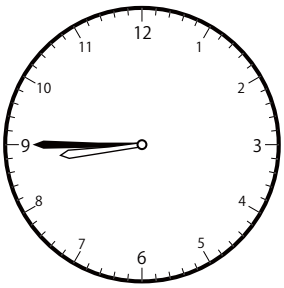

（　　）

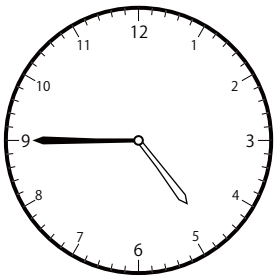

（　　）

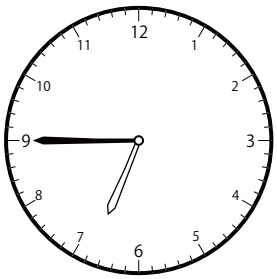

（　　）

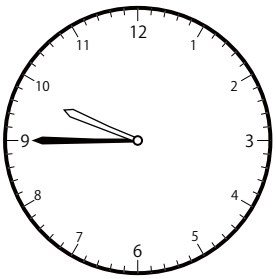

（　　）

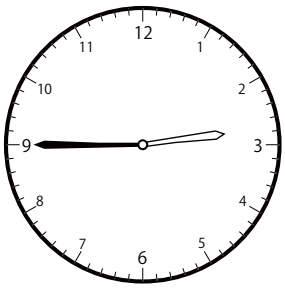

（　　）

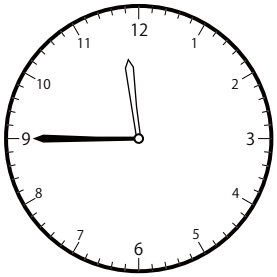

（　　）

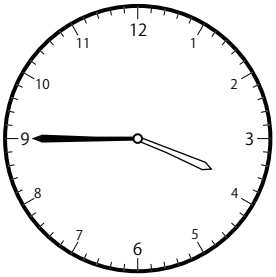

（　　）

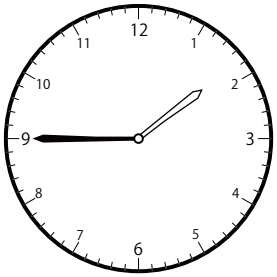

（　　）

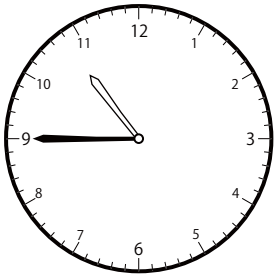

（　　）

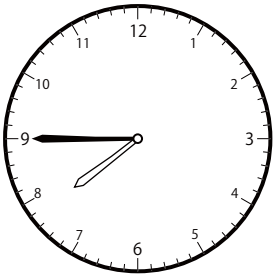

（　　）

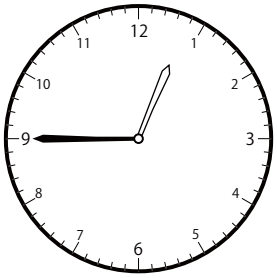

（　　）

○○時15分 単位の時計を見つけよう【C1】

問題と同じ時間の時計を見つけて（　）に○をつけましょう。

① 12時 30分の時計を見つけよう

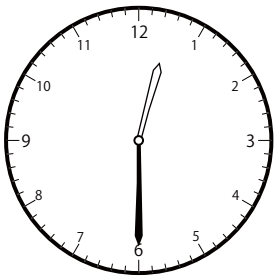

（　　）

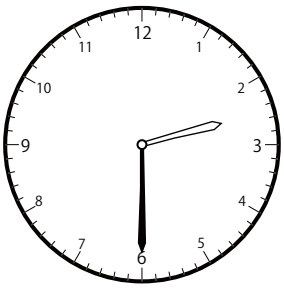

（　　）

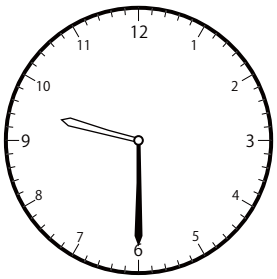

（　　）

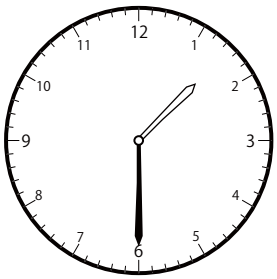

（　　）

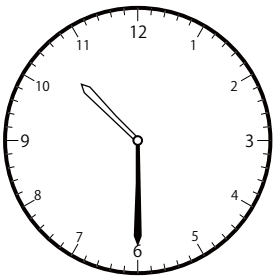

（　　）

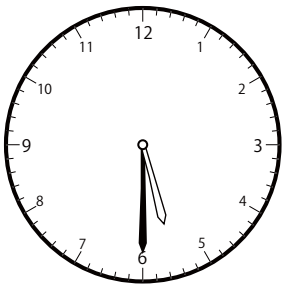

（　　）

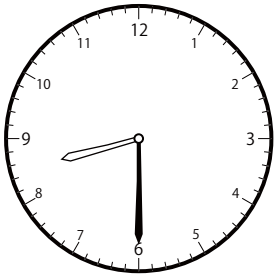

（　　）

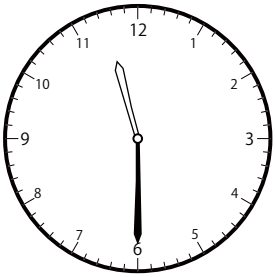

（　　）

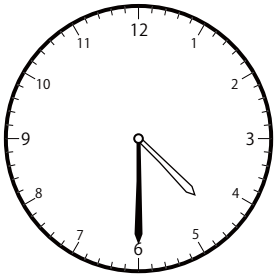

（　　）

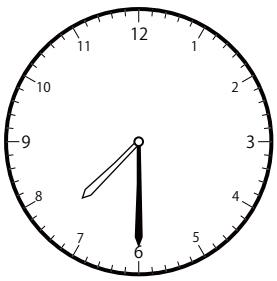

（　　）

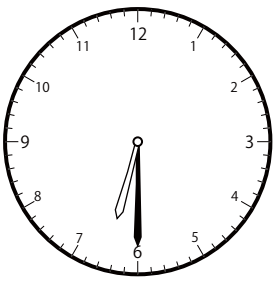

（　　）

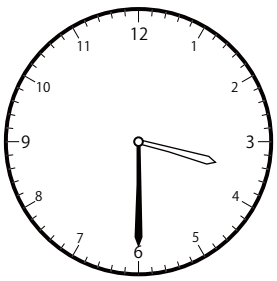

（　　）