




ひ ざん
引き算

くろまる かぞ ひ ざん
黒丸を数えて引き算 (STEP1)





くろまる かず かぞ けいざん
黒丸の数を数えながら計算しましょう。

問1

$$2 - 1 = \boxed{1}$$

問2

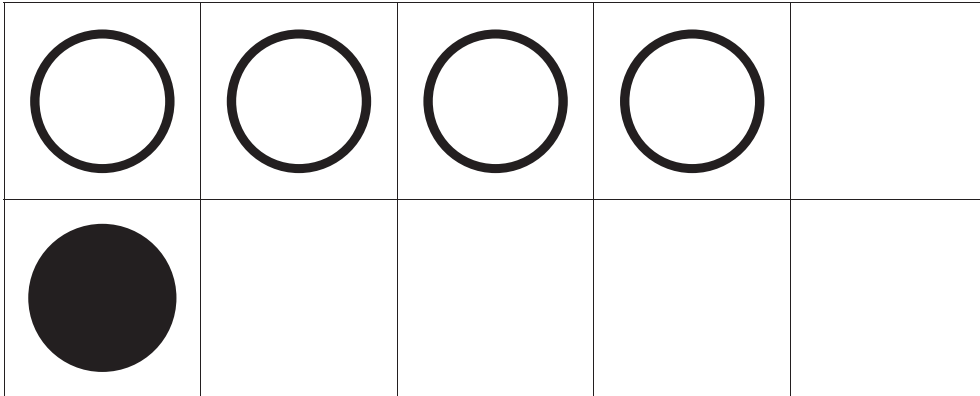
$$3 - 1 = \boxed{2}$$

ひ ざん
引き算

くろまる かぞ ひ ざん
黒丸を数えて引き算 (STEP1)

くろまる かず かぞ けいさん
黒丸の数を数えながら計算しましょう。

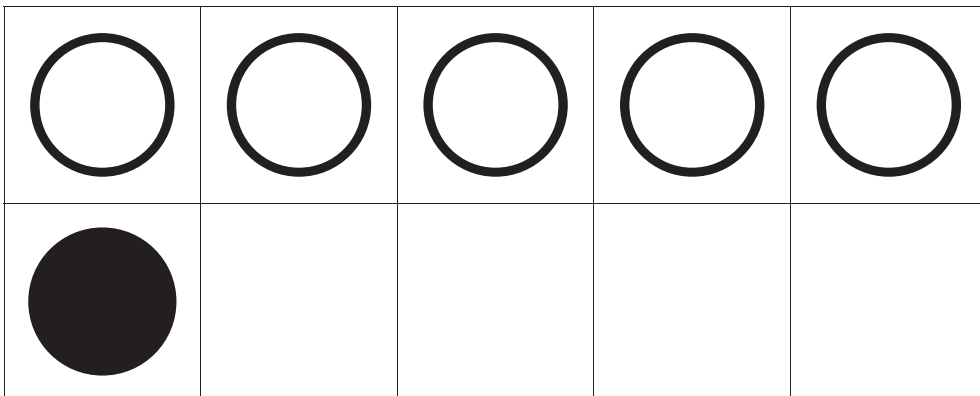
問1



$$4 - 1 =$$

3

問2



$$5 - 1 =$$






4

ひ ざん
引き算

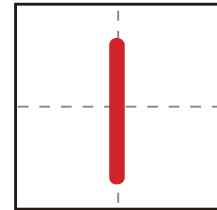
くろまる かぞ ひ ざん
黒丸を数えて引き算 (STEP1)

くろまる かず かぞ けいざん
黒丸の数を数えながら計算しましょう。







問1

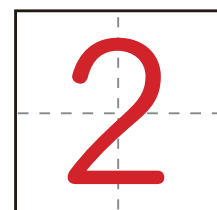
$$3 - 2 =$$



問2

$$4 - 2 =$$










ひ ざん
引き算

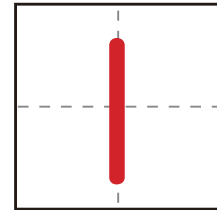
くろまる かぞ ひ ざん
黒丸を数えて引き算 (STEP1)

くろまる かず かぞ けいざん
黒丸の数を数えながら計算しましょう。








問1

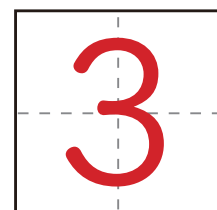
$$4 - 3 =$$



問2

$$5 - 2 =$$

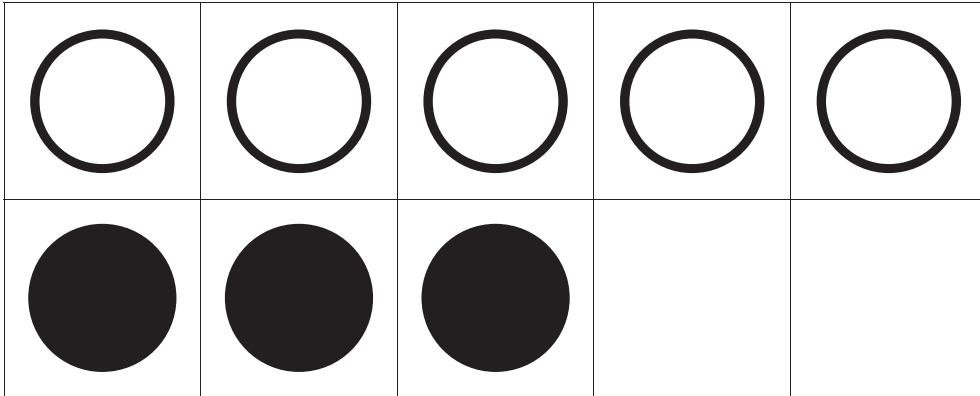


ひ ざん
引き算

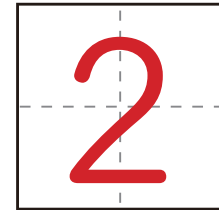
くろまる かぞ ひ ざん
黒丸を数えて引き算 (STEP1)

くろまる かず かぞ けいざん
黒丸の数を数えながら計算しましょう。


問1



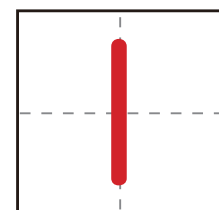
$$5 - 3 =$$



問2



$$5 - 4 =$$

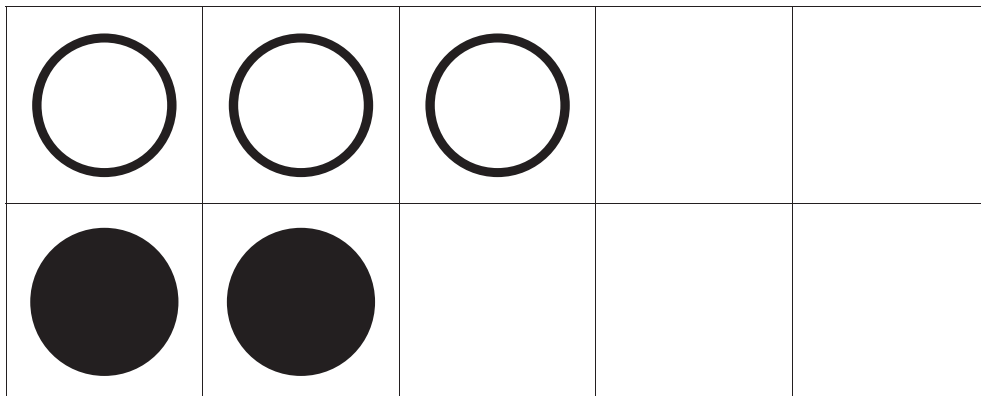


ひ ざん
引き算

くろまる かぞ ひ ざん
黒丸を数えて引き算 (STEP1)

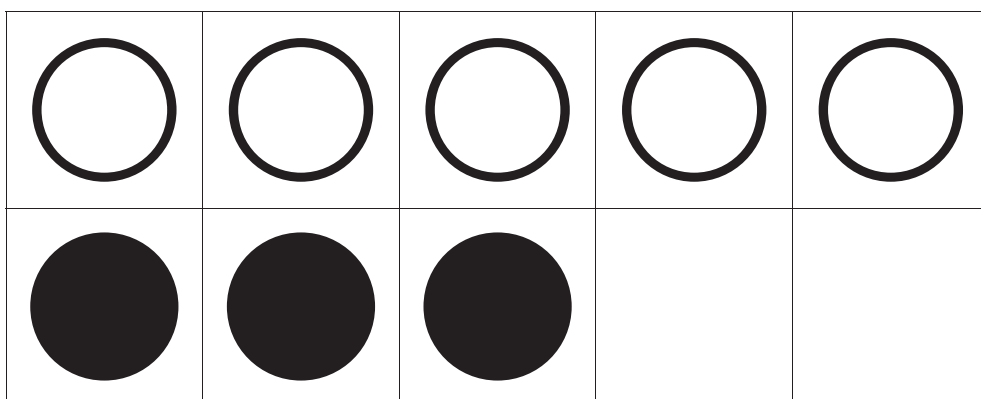
くろまる かず かぞ けいざん
黒丸の数を数えながら計算しましょう。

問1



$$3 - 2 = \boxed{1}$$

問2










$$5 - 3 = \boxed{2}$$

ひ ざん
引き算

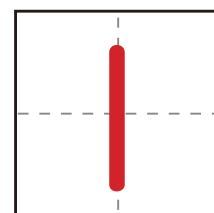
くろまる かぞ ひ ざん
黒丸を数えて引き算 (STEP1)

くろまる かず かぞ けいざん
黒丸の数を数えながら計算しましょう。








問1

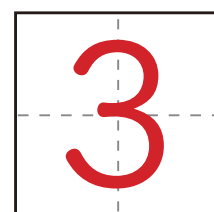
$$4 - 3 =$$



問2

$$5 - 2 =$$




ひ ざん
引き算

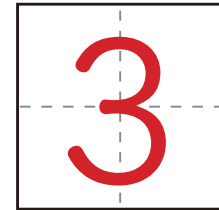
くろまる かぞ ひ ざん
黒丸を数えて引き算 (STEP1)

くろまる かず かぞ けいざん
黒丸の数を数えながら計算しましょう。

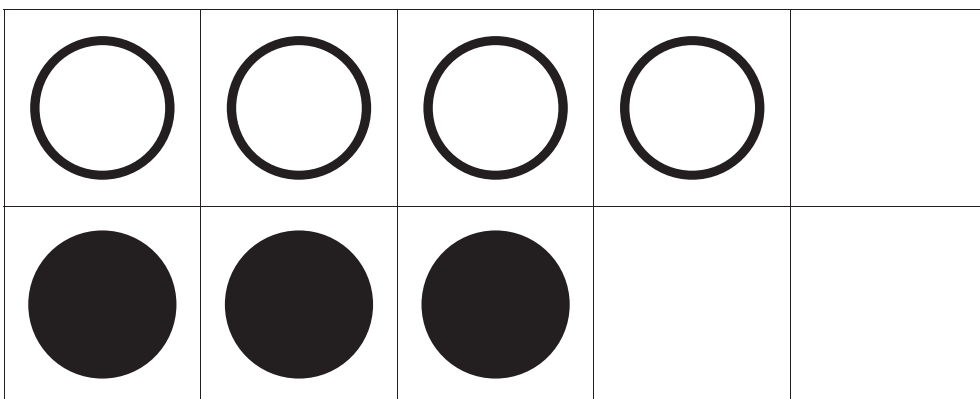
問1



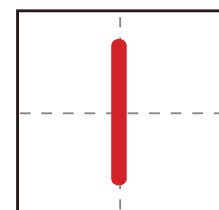
$$5 - 2 =$$



問2



$$4 - 3 =$$









ひ ざん
引き算

くろまる かぞ ひ ざん
黒丸を数えて引き算 (STEP1)






くろまる かず かぞ けいさん
黒丸の数を数えながら計算しましょう。

問1

$$5 - 1 = 4$$

問2


$$3 - 2 = 1$$

ひ ざん
引き算

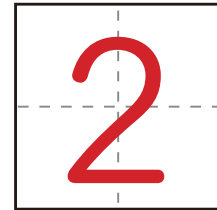
くろまる かぞ ひ ざん
黒丸を数えて引き算 (STEP1)

くろまる かず かぞ けいざん
黒丸の数を数えながら計算しましょう。


問1



$$4 - 2 =$$



問2



$$5 - 4 =$$

