すうじ
Numbers

1から5まで すうじのれんしゅう（ちがいはいくつ？）

Number Formation Worksheets (How many differences?)

月　　日

イラストをヒントにして、楽しく数を引いていきましょう。

①

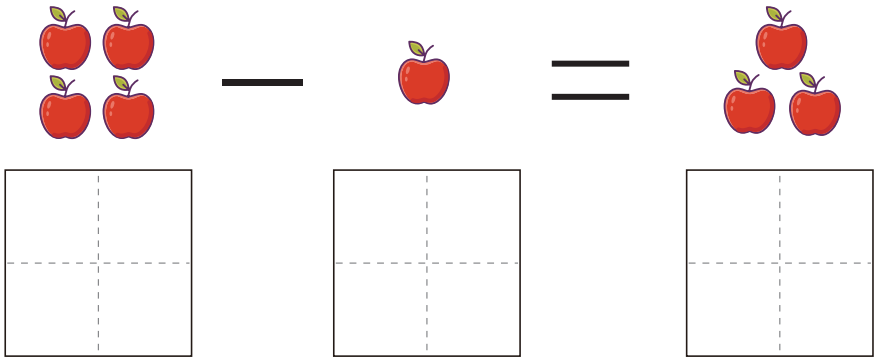

②

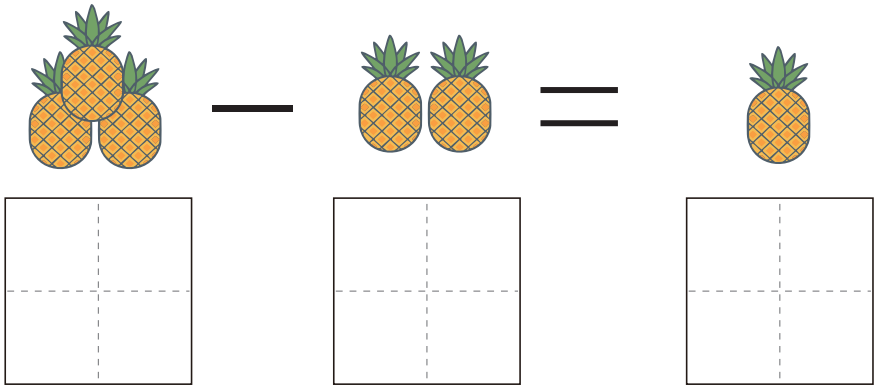

③

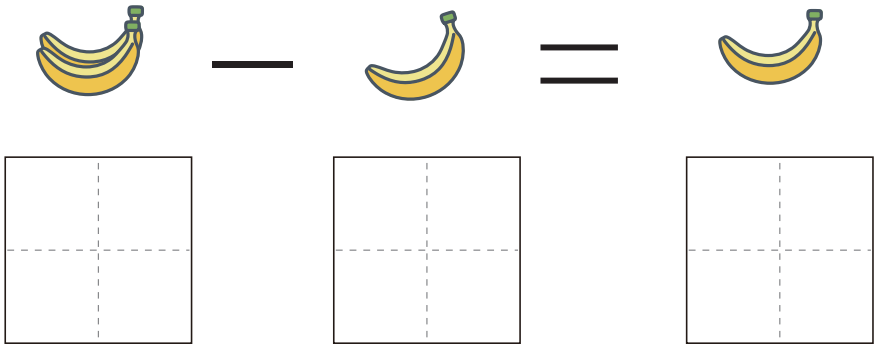

④

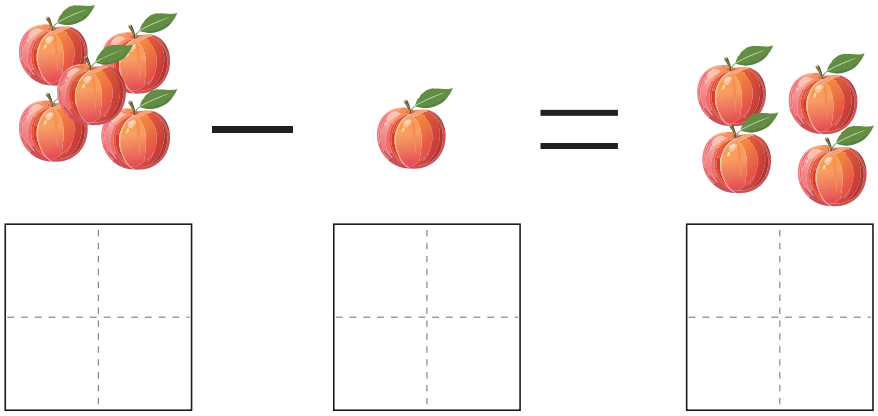

すうじ
Numbers

1から5まで すうじのれんしゅう（ちがいはいくつ？）

Number Formation Worksheets (How many differences?)

月　　日

イラストをヒントにして、楽しく数を引いていきましょう。

①

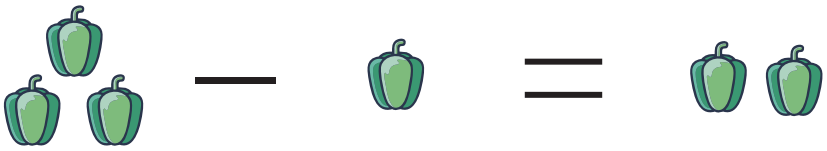

②

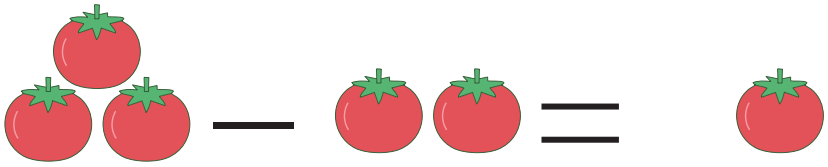

③

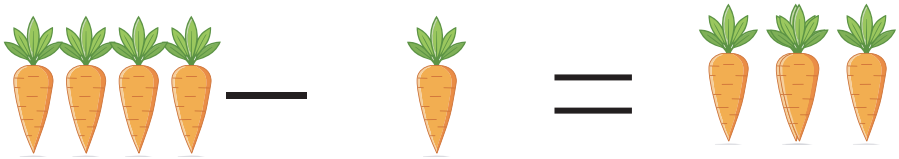

④

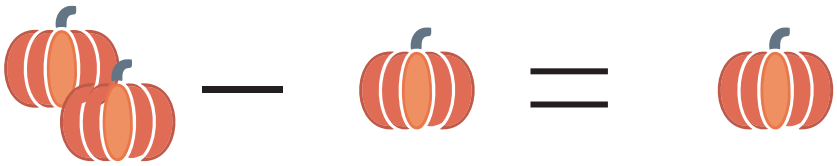

すうじ
Numbers

1から5まで すうじのれんしゅう（ちがいはいくつ？）

Number Formation Worksheets (How many differences?)

月　　日

イラストをヒントにして、楽しく数を引いていきましょう。

①

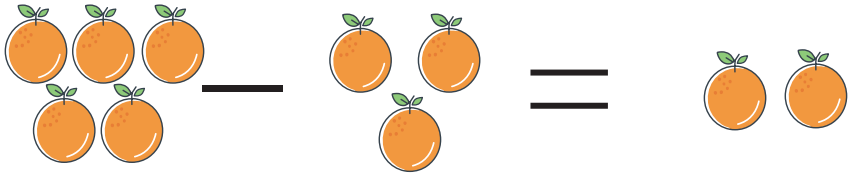

②

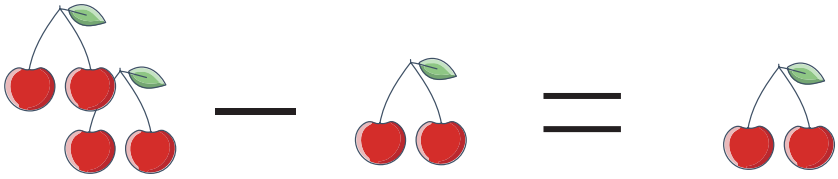

③

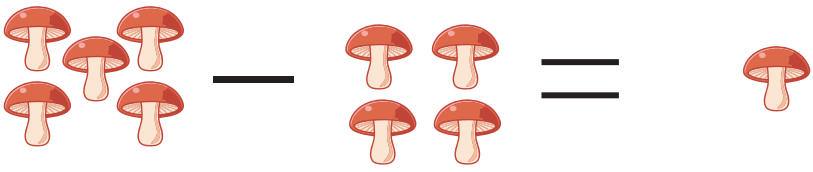

④

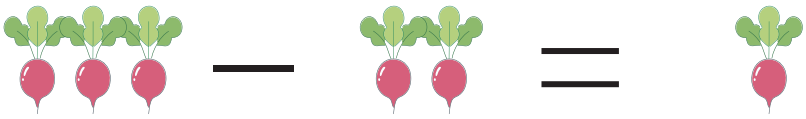

すうじ
Numbers

1から5まで すうじのれんしゅう（ちがいはいくつ？）

Number Formation Worksheets (How many differences?)

月　　日

イラストをヒントにして、楽しく数を引いていきましょう。

①

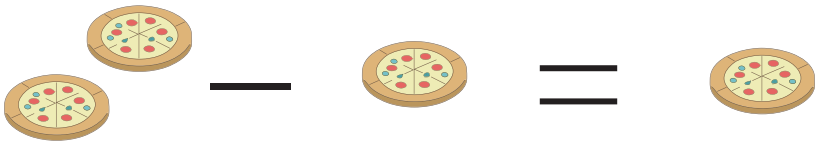

②

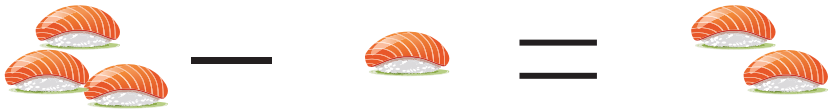

③

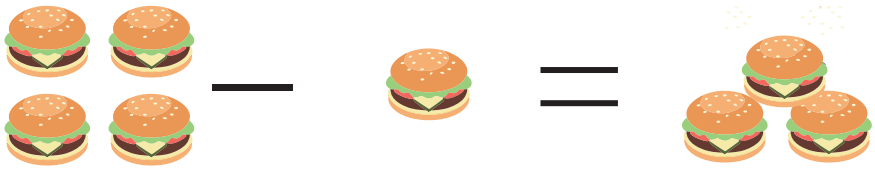

④

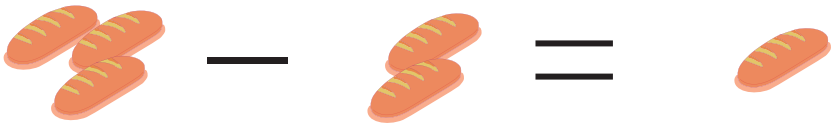

すうじ
Numbers

1から5まで すうじのれんしゅう（ちがいはいくつ？）

Number Formation Worksheets (How many differences?)

月　　日

イラストをヒントにして、楽しく数を引いていきましょう。

①

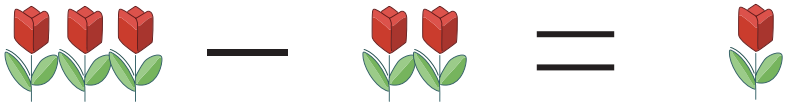

②

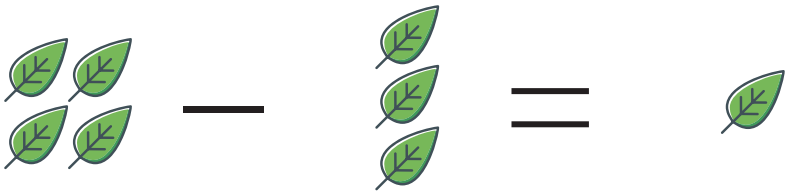

③

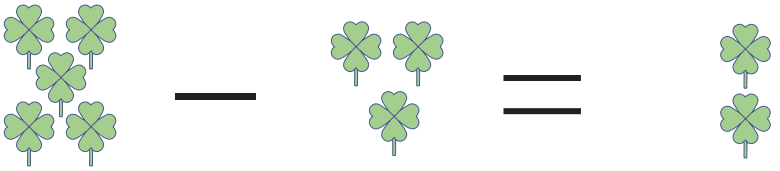

④

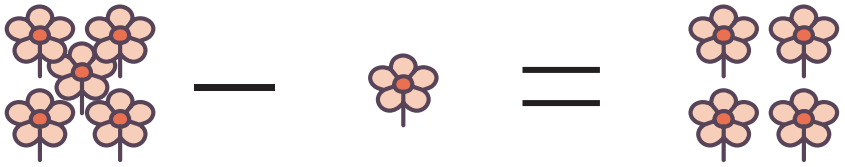

すうじ
Numbers

1から5まで すうじのれんしゅう（ちがいはいくつ？）

Number Formation Worksheets (How many differences?)

月　　日

イラストをヒントにして、楽しく数を引いていきましょう。

①

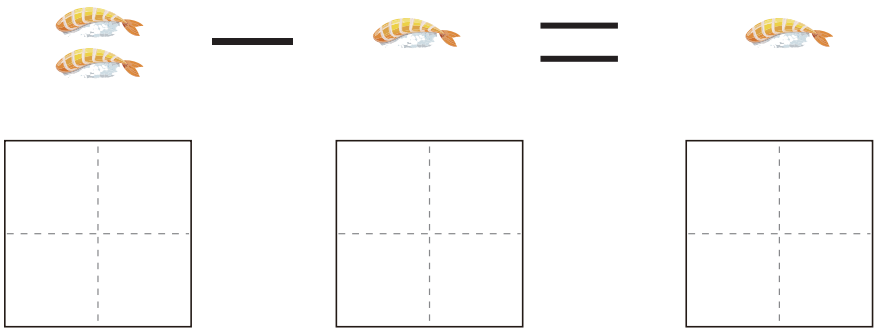

②

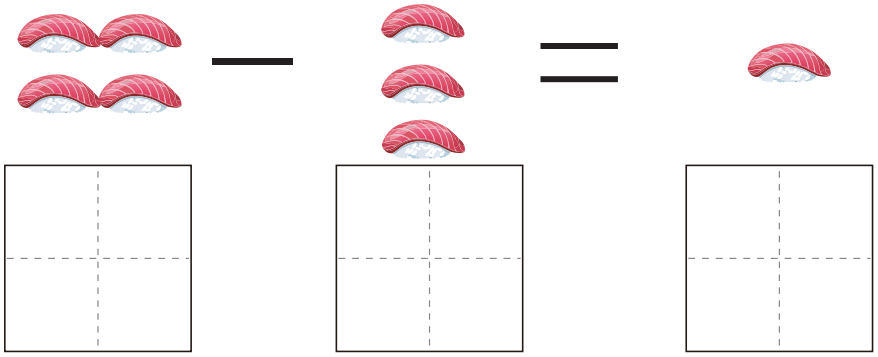

③

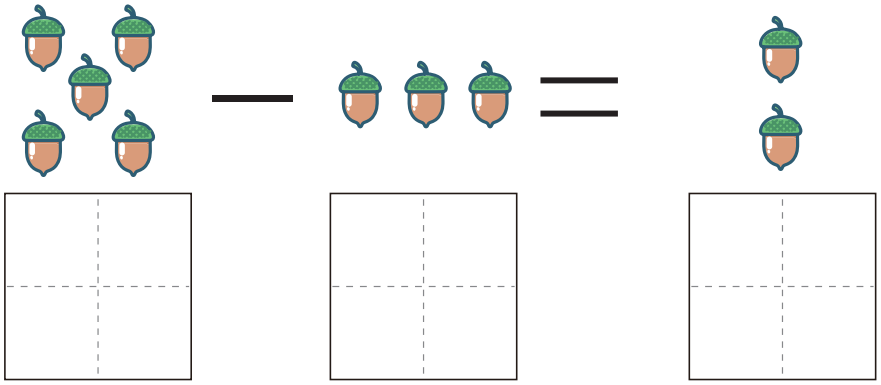

④

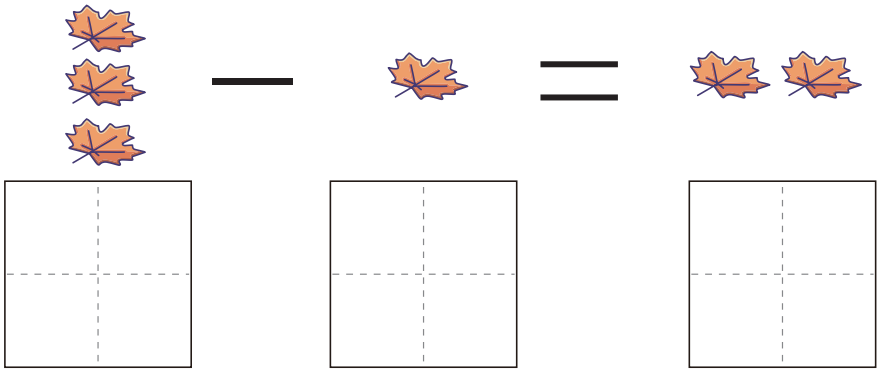

すうじ
Numbers

1から5まで すうじのれんしゅう（ちがいはいくつ？）

Number Formation Worksheets (How many differences?)

月　　日

イラストをヒントにして、楽(たの)しく数(かず)を引(ひ)いていきましょう。

①

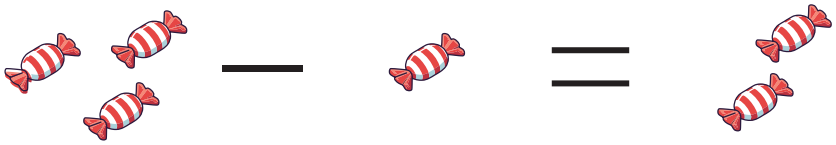

②

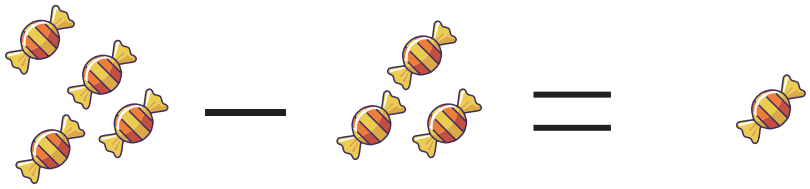

③

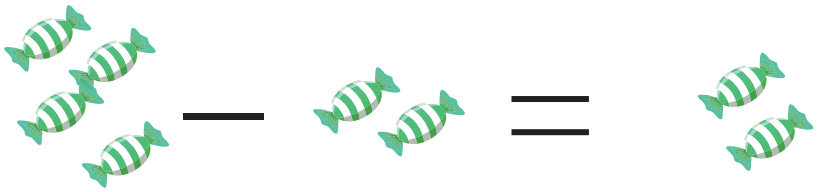

④

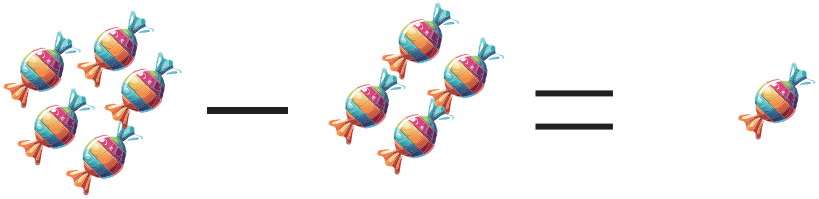

すうじ
Numbers

1から5まで すうじのれんしゅう（ちがいはいくつ？）

Number Formation Worksheets (How many differences?)

月　　日

イラストをヒントにして、楽しく数を引いていきましょう。

①

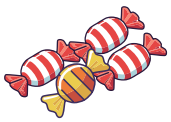

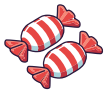

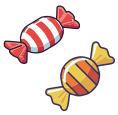

②

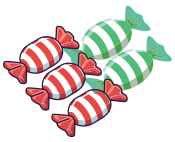

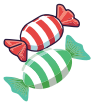

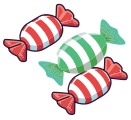

③

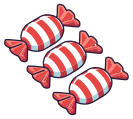

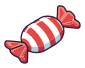

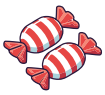

④

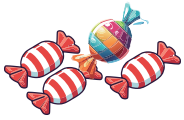

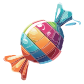

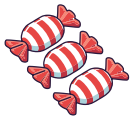

すうじ
Numbers

1から5まで すうじのれんしゅう（ちがいはいくつ？）

Number Formation Worksheets (How many differences?)

月　　日

イラストをヒントにして、楽しく数を引いていきましょう。

①

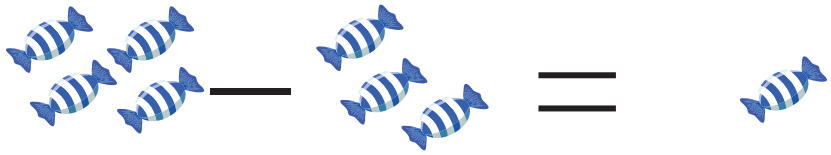

②

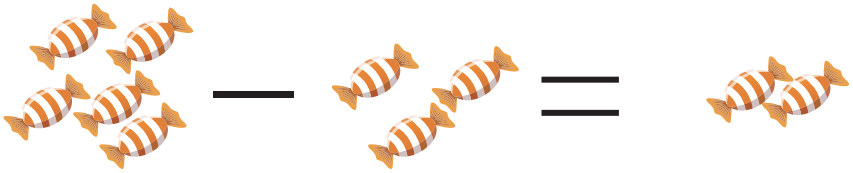

③

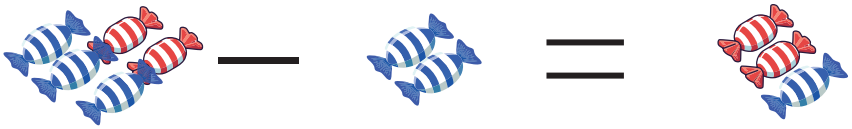

④

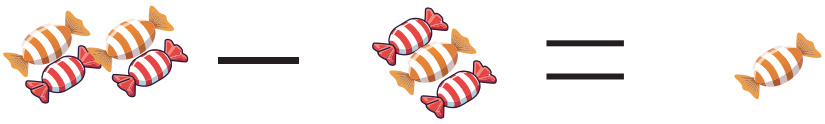