すうじ
Numbers

1から5まで すうじのれんしゅう（あわせていくつ）

Number Formation Worksheets (How many in total?)

月　　日

イラストをヒントにして、楽しく数を足していきましょう。

①

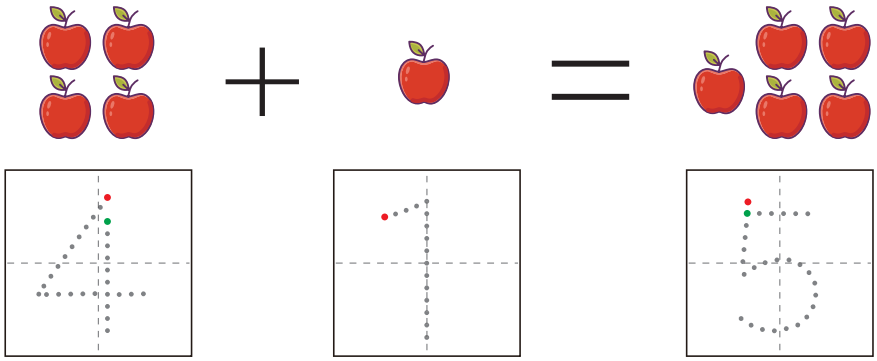

②

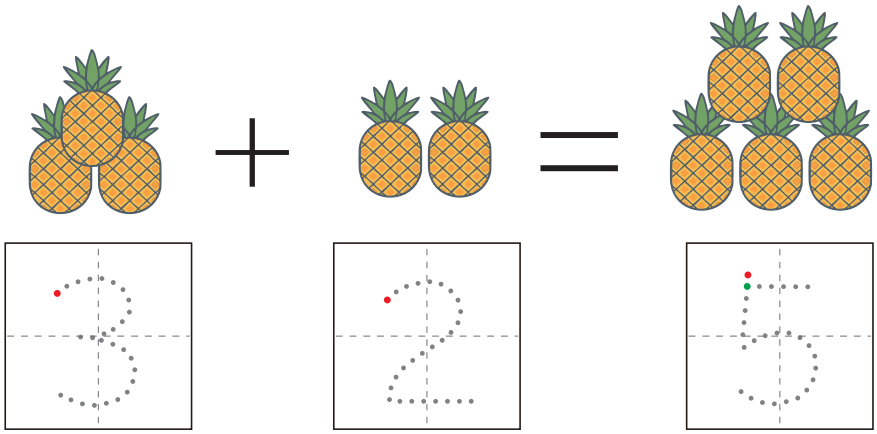

③

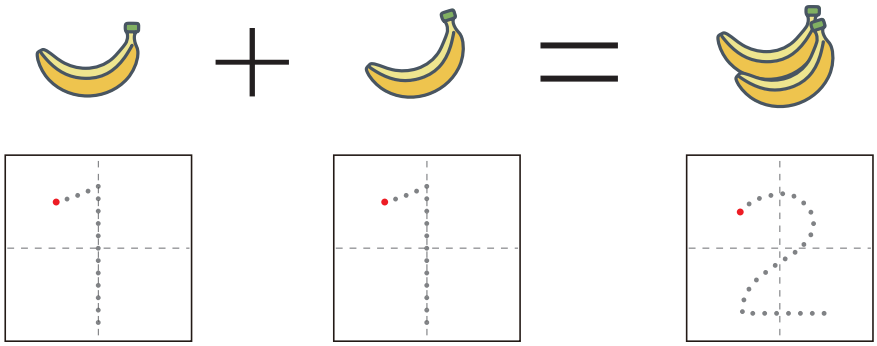

④

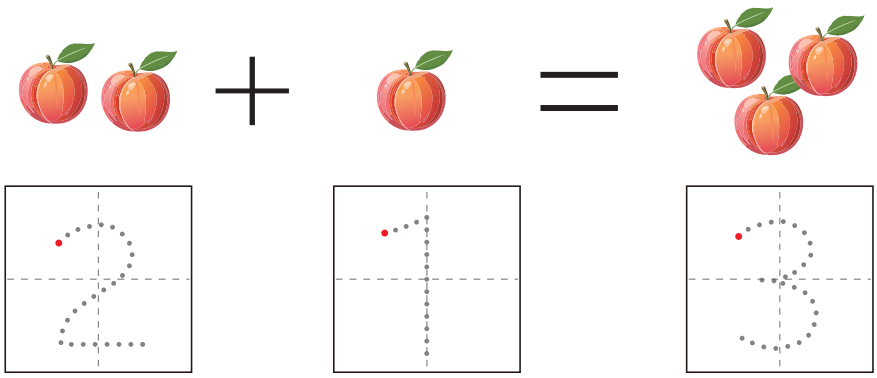

すうじ
Numbers

1から5まで すうじのれんしゅう（あわせていくつ）

Number Formation Worksheets (How many in total?)

月　　日

イラストをヒントにして、楽(たの)しく数(かず)を足(た)していきましょう。

①

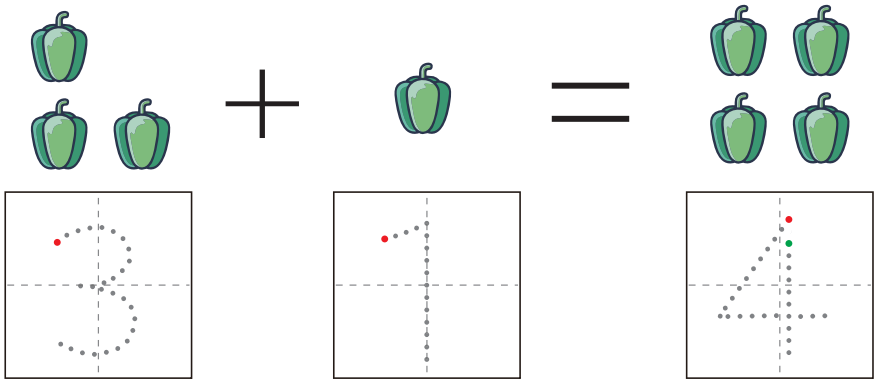

②

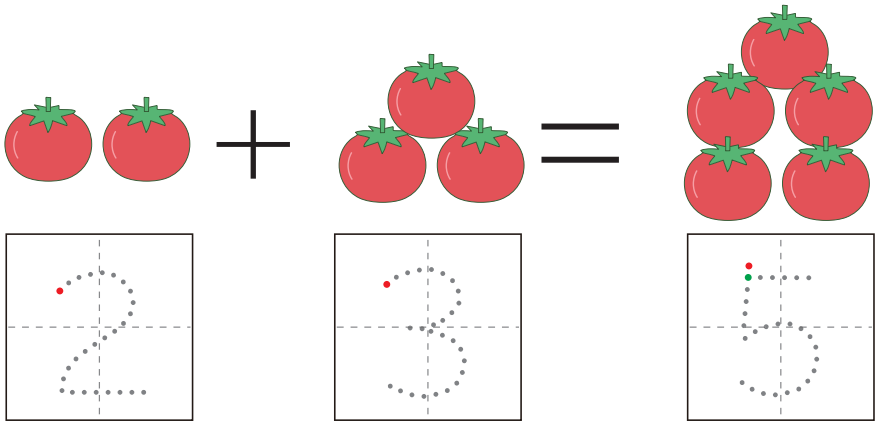

③

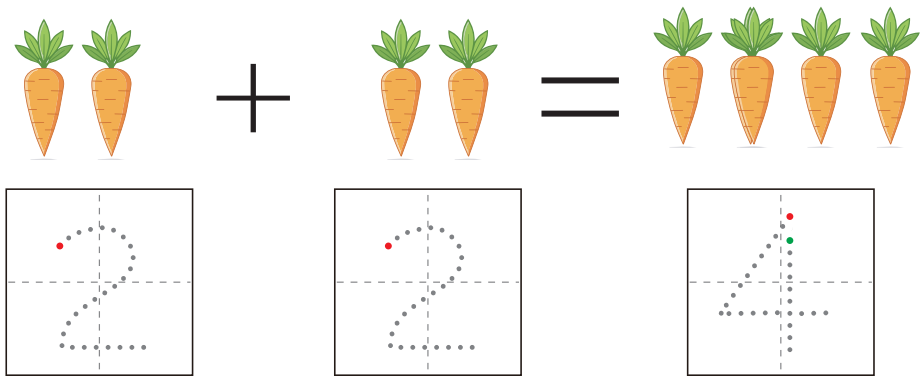

④

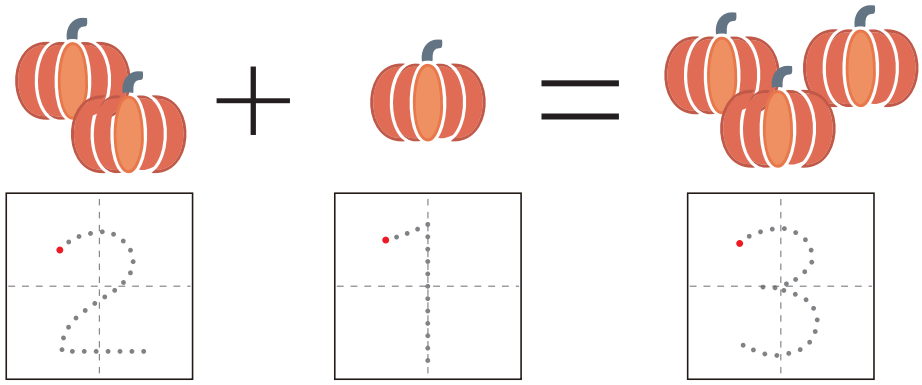

すうじ
Numbers

1から5まで すうじのれんしゅう（あわせていくつ）

Number Formation Worksheets (How many in total?)

月　　日

イラストをヒントにして、楽(たの)しく数(かず)を足(た)していきましょう。

①

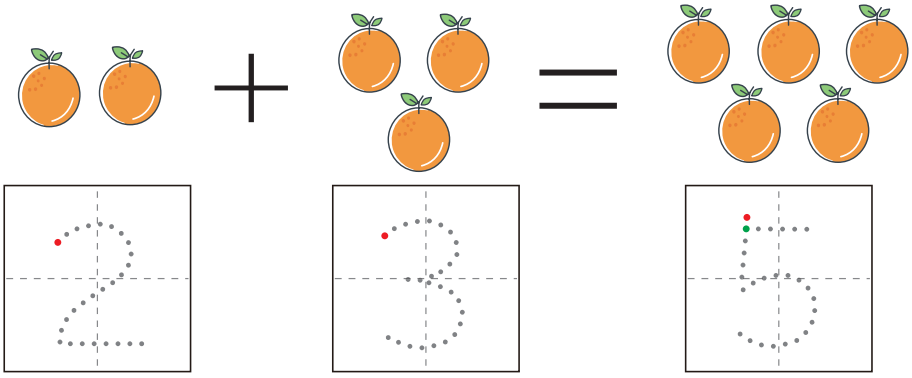

②

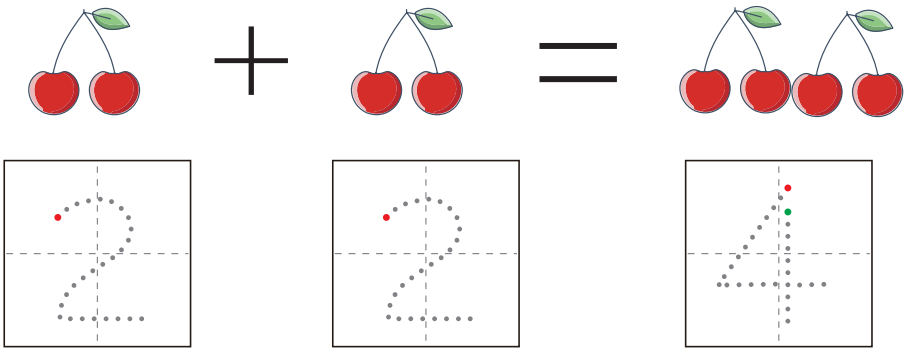

③

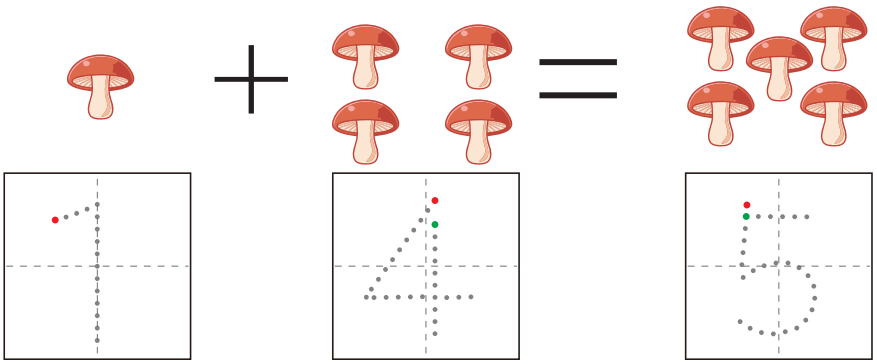

④

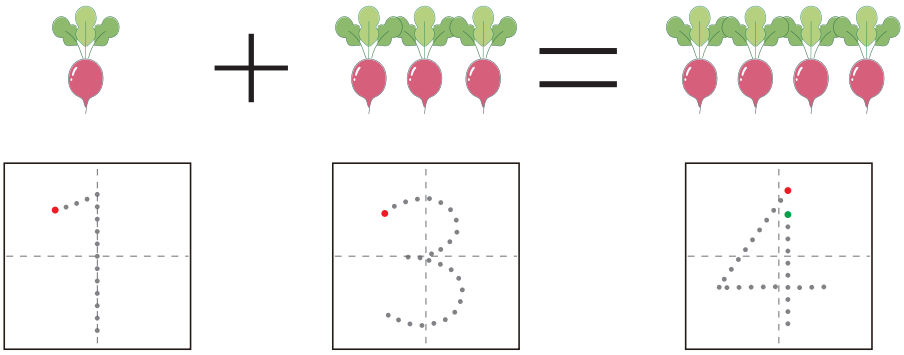

すうじ
Numbers

1から5まで すうじのれんしゅう（あわせていくつ）

Number Formation Worksheets (How many in total?)

月　　日

イラストをヒントにして、楽(たの)しく数(かず)を足(た)していきましょう。

①

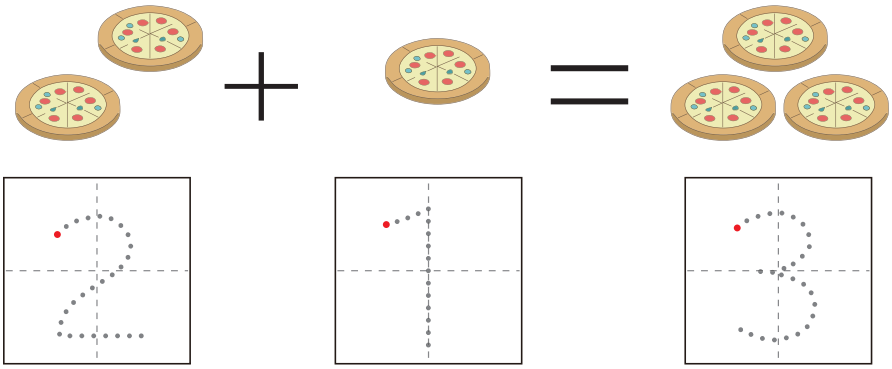

②

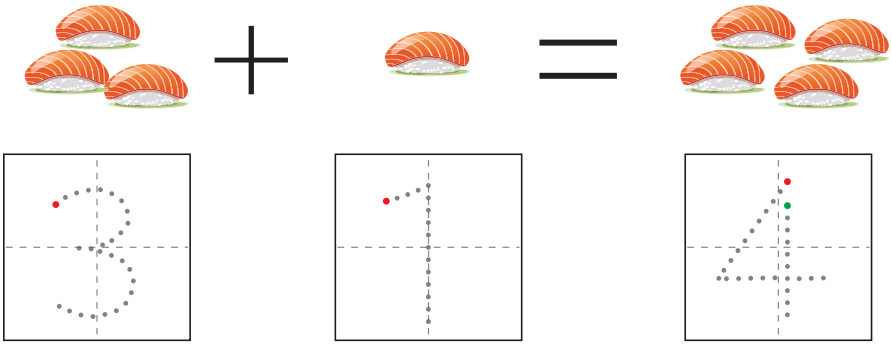

③

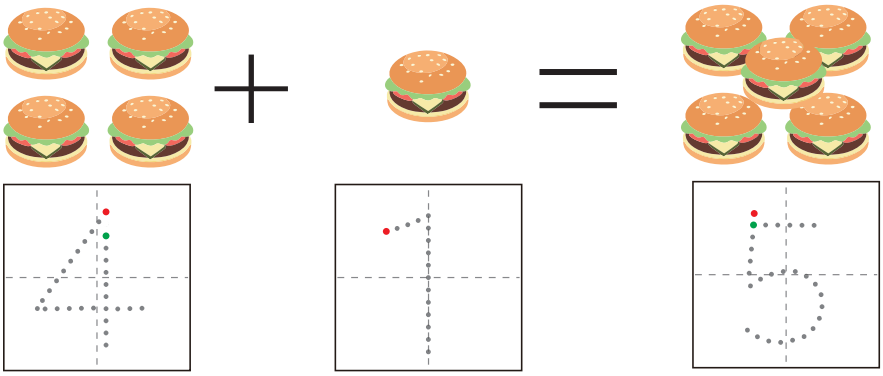

④

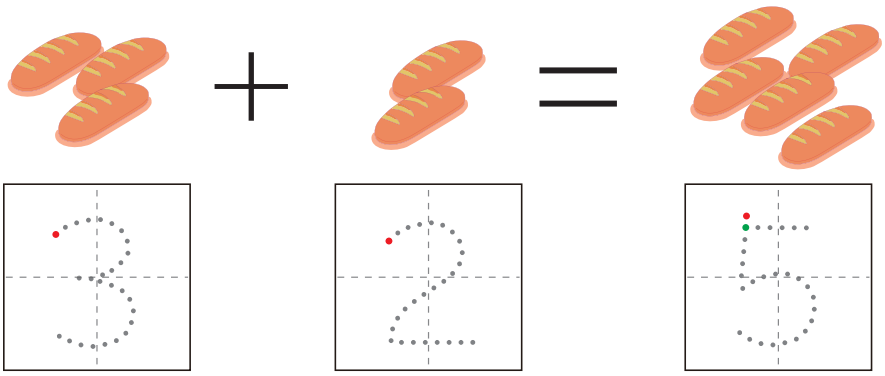

すうじ
Numbers

1から5まで すうじのれんしゅう（あわせていくつ）

Number Formation Worksheets (How many in total?)

月　　日

イラストをヒントにして、楽(たの)しく数(かず)を足(た)していきましょう。

①

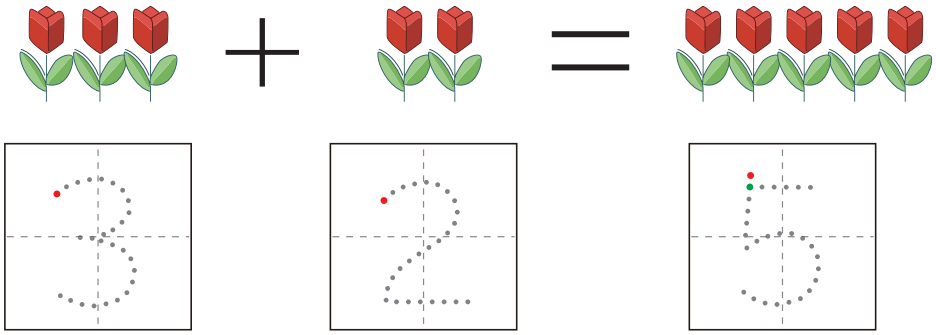

②

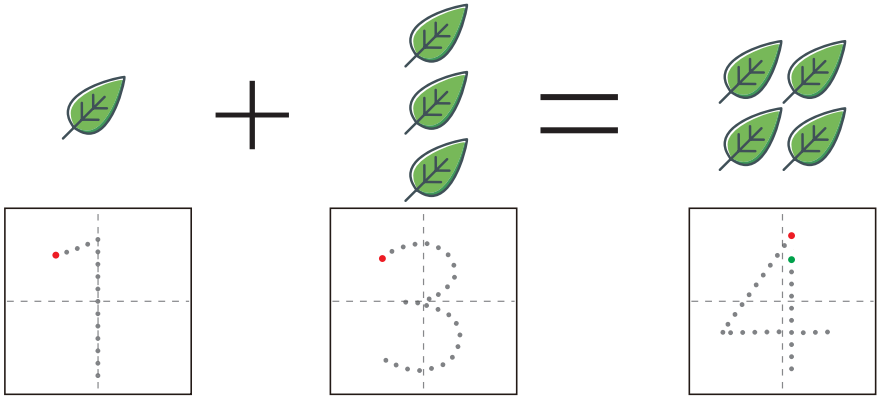

③

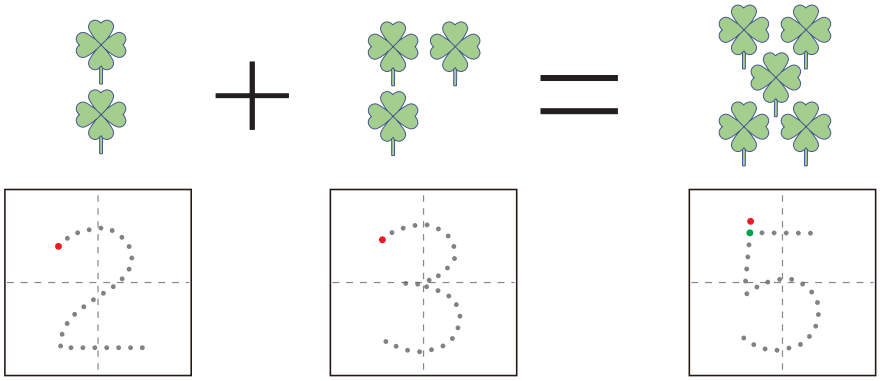

④

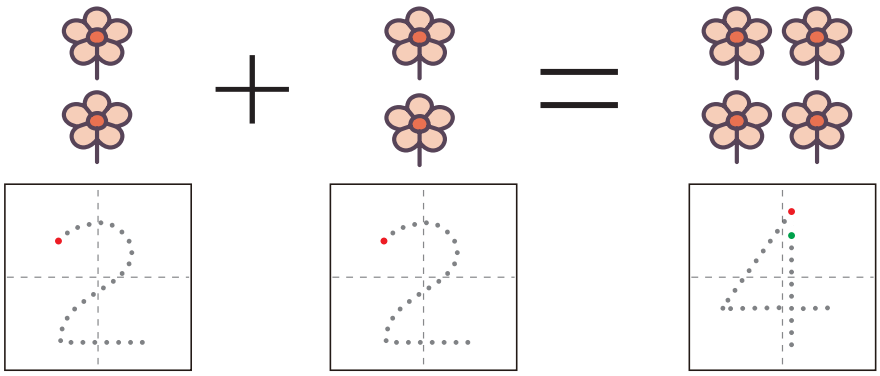

すうじ
Numbers

1から5まで すうじのれんしゅう（あわせていくつ）

Number Formation Worksheets (How many in total?)

月　　日

イラストをヒントにして、楽(たの)しく数(かず)を足(た)していきましょう。

①

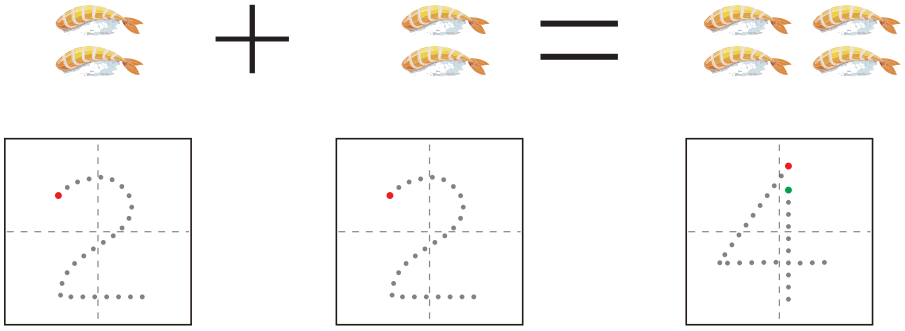

②

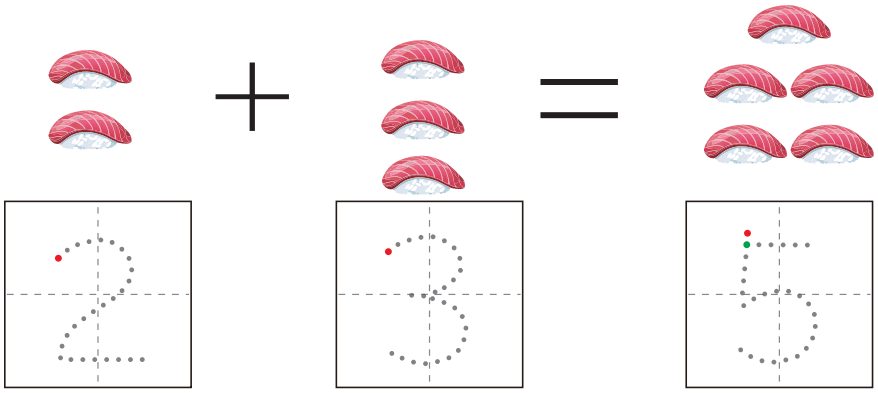

③

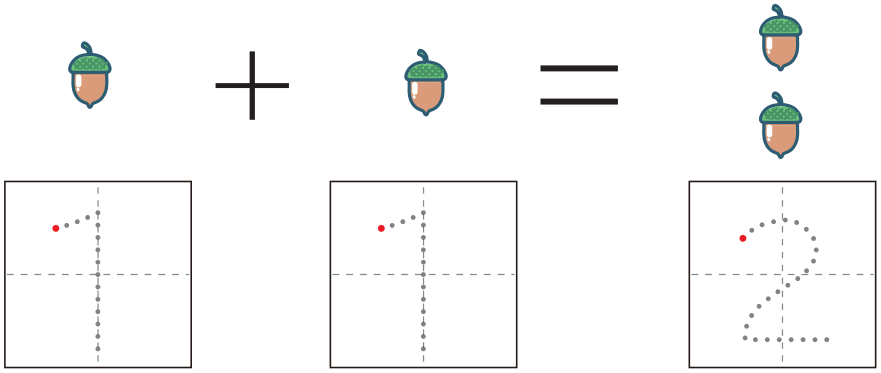

④

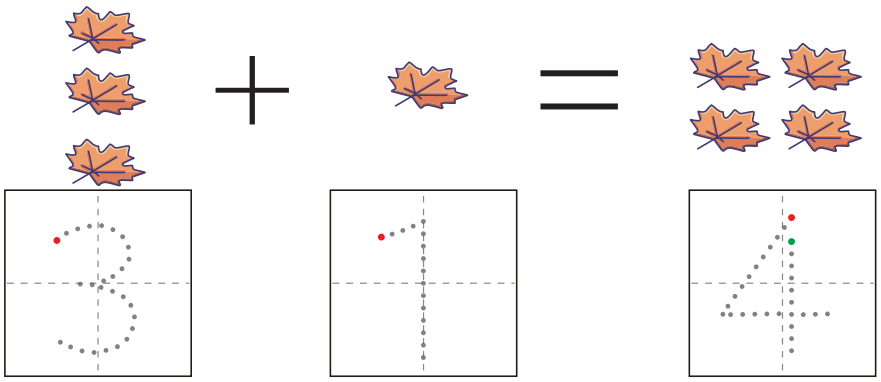

すうじ
Numbers

1から5まで すうじのれんしゅう（あわせていくつ）

Number Formation Worksheets (How many in total?)

月　　日

イラストをヒントにして、楽(たの)しく数(かず)を足(た)していきましょう。

①

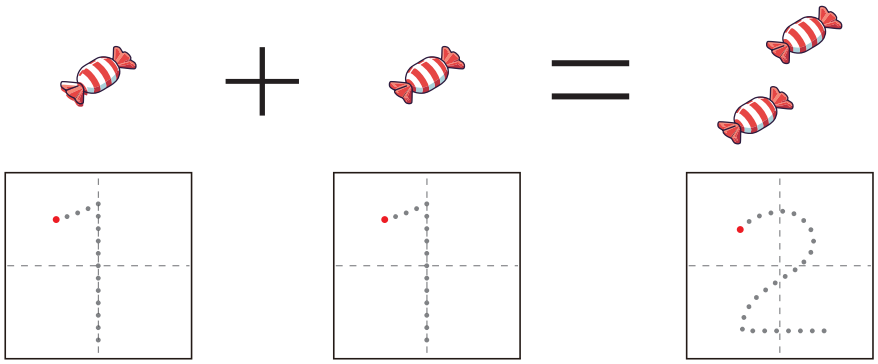

②

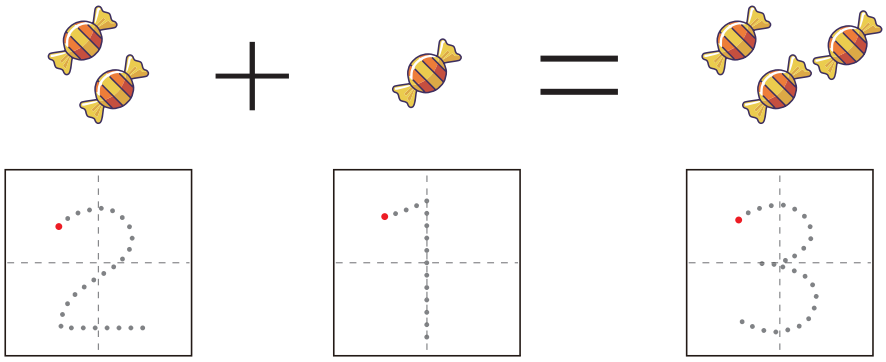

③

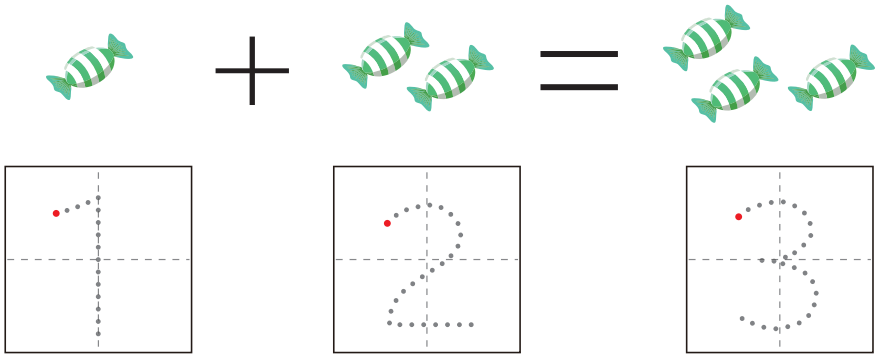

④

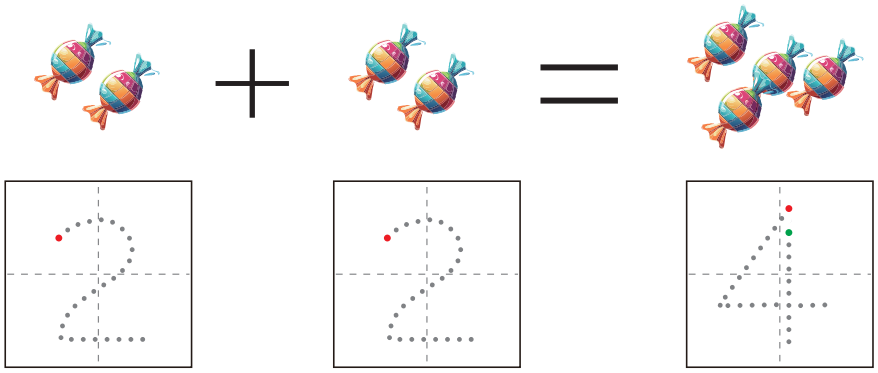

すうじ
Numbers

1から5まで すうじのれんしゅう（あわせていくつ）

Number Formation Worksheets (How many in total?)

月　　日

イラストをヒントにして、楽(たの)しく数(かず)を足(た)していきましょう。

①

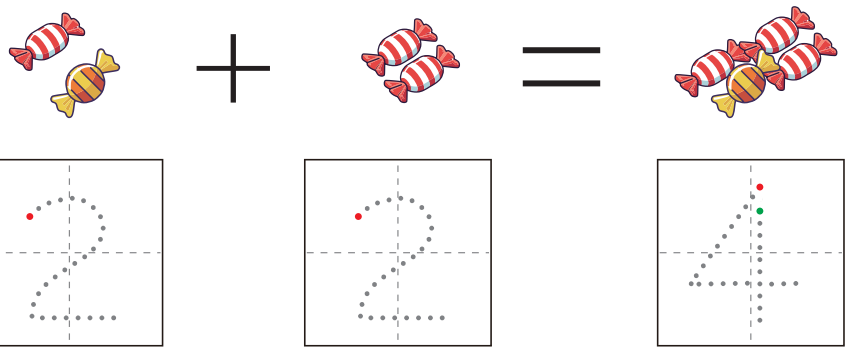

②

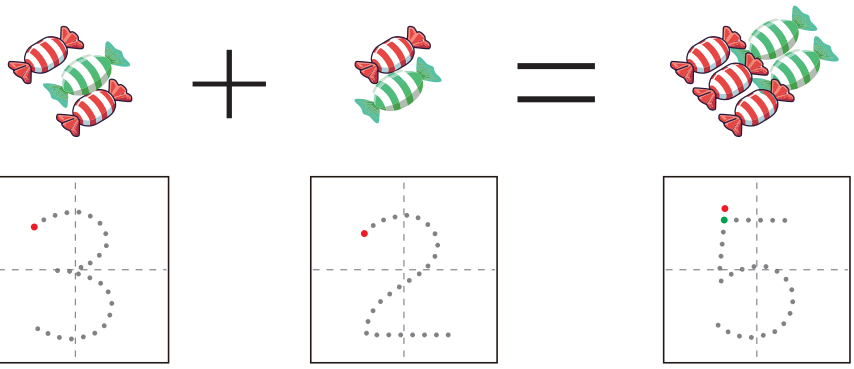

③

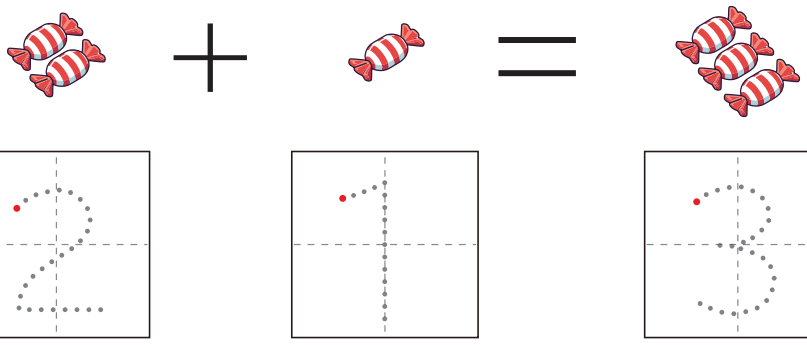

④

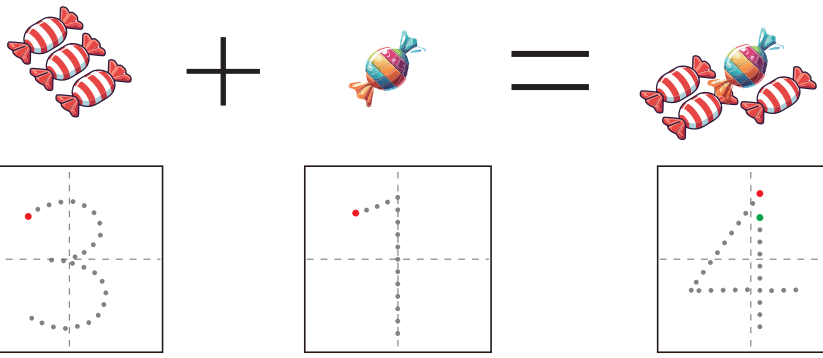

すうじ
Numbers

1から5まで すうじのれんしゅう（あわせていくつ）

Number Formation Worksheets (How many in total?)

月　　日

イラストをヒントにして、楽(たの)しく数(かず)を足(た)していきましょう。

①

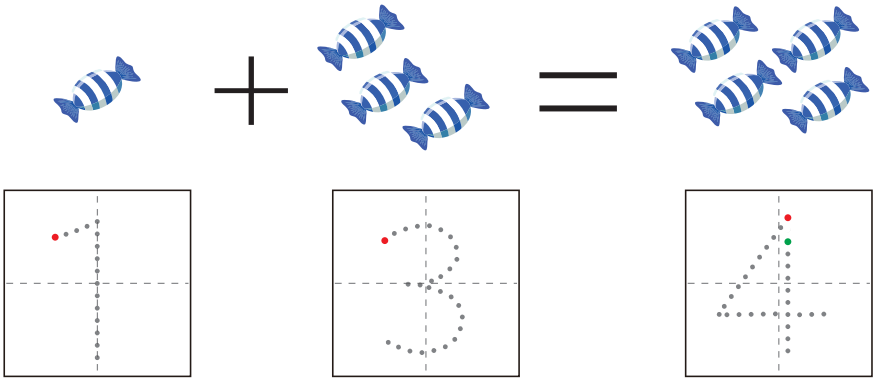

②

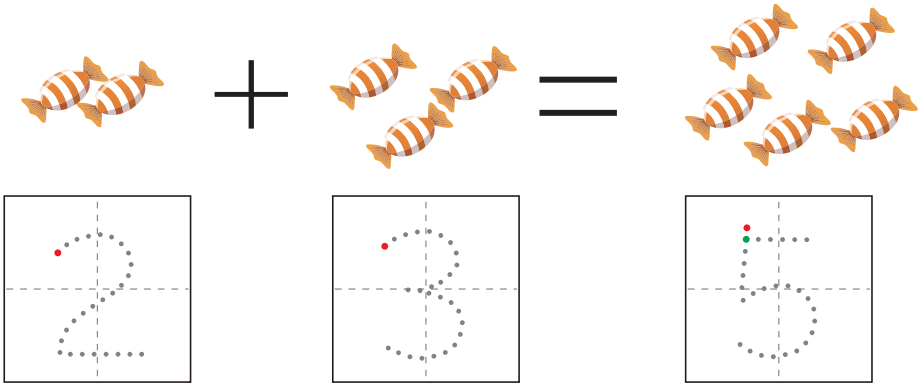

③

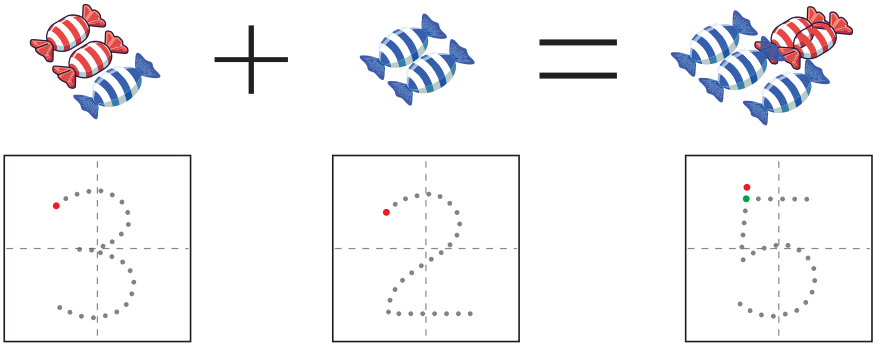

④

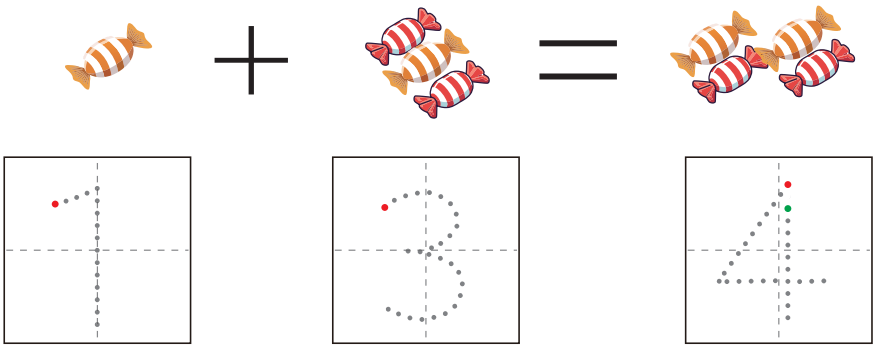