すうじ
Numbers

1から5まで すうじのれんしゅう（ちがいはいくつ？）

Number Formation Worksheets (How many differences?)

月　　日

イラストをヒントにして、楽しく数を引いていきましょう。

①

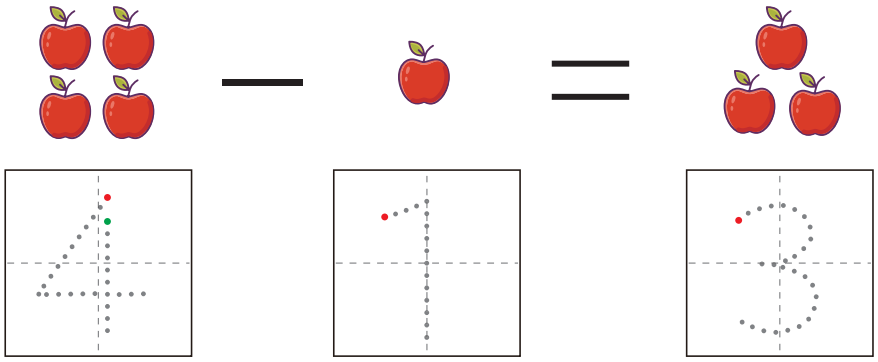

②

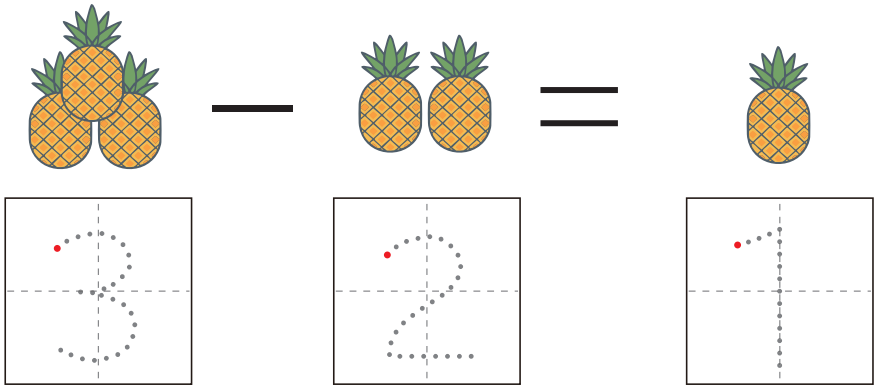

③

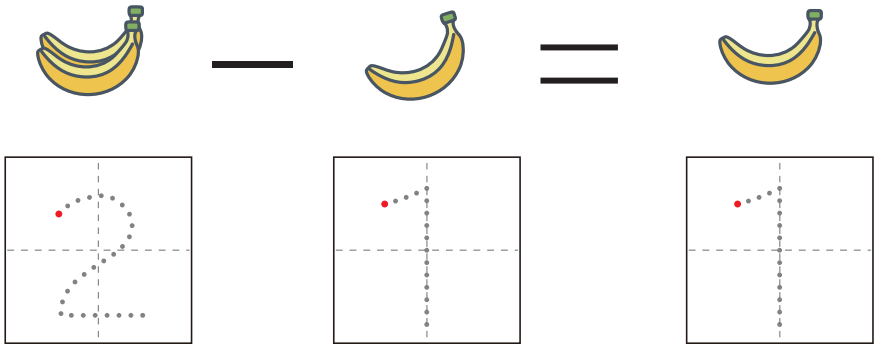

④

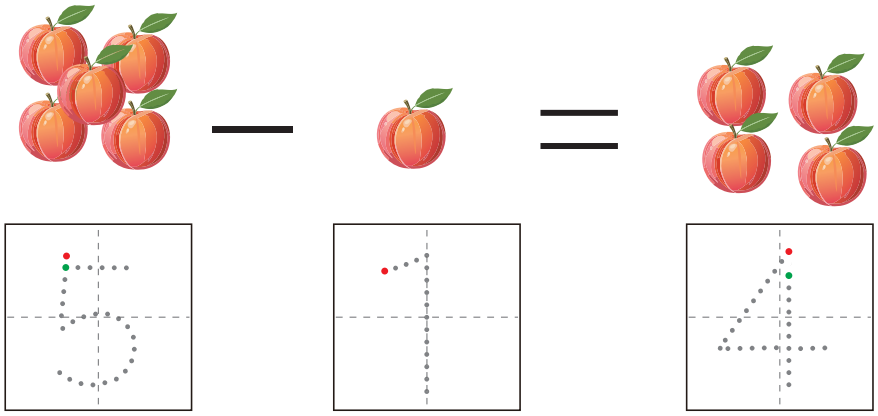

すうじ
Numbers

1から5まで すうじのれんしゅう（ちがいはいくつ？）

Number Formation Worksheets (How many differences?)

月　　日

イラストをヒントにして、楽しく数を引いていきましょう。

①

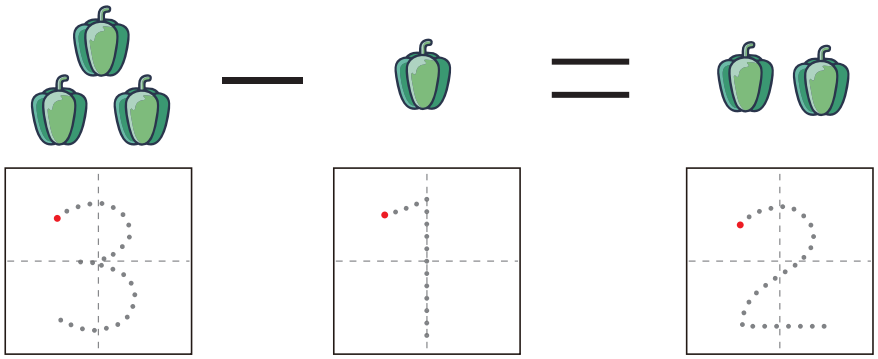

②

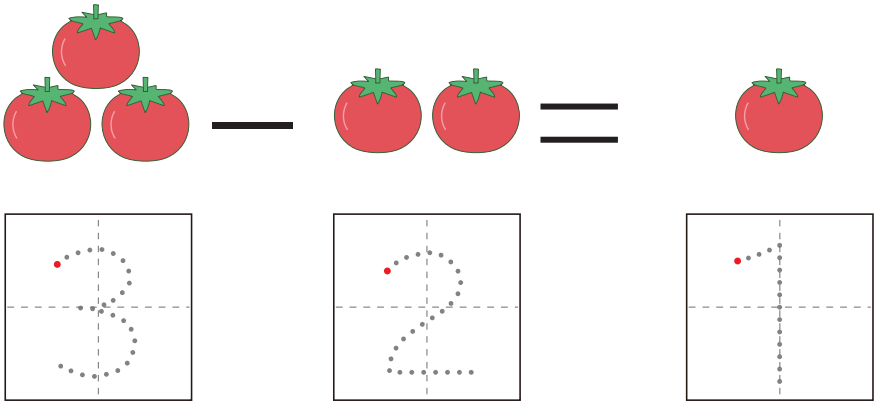

③

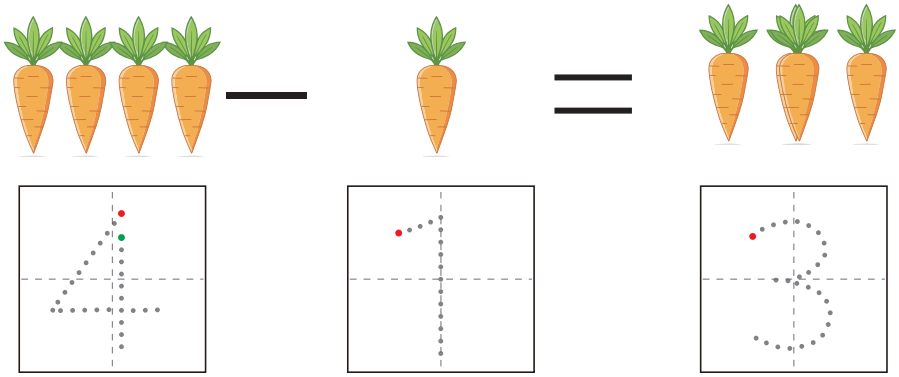

④

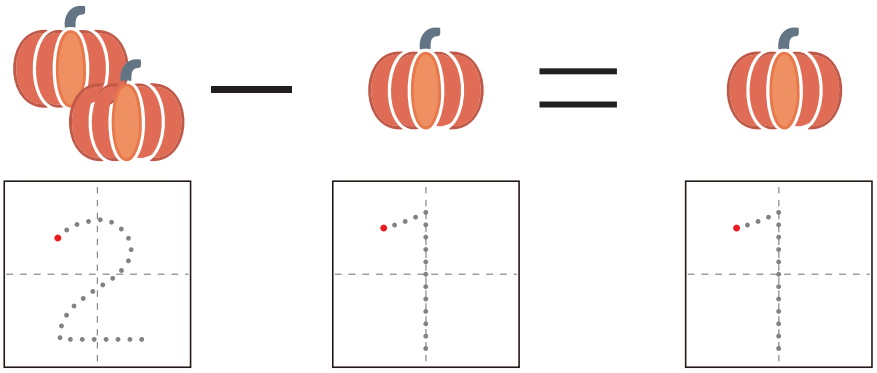

すうじ
Numbers

1から5まで すうじのれんしゅう（ちがいはいくつ？）

Number Formation Worksheets (How many differences?)

月　　日

イラストをヒントにして、楽しく数を引いていきましょう。

①

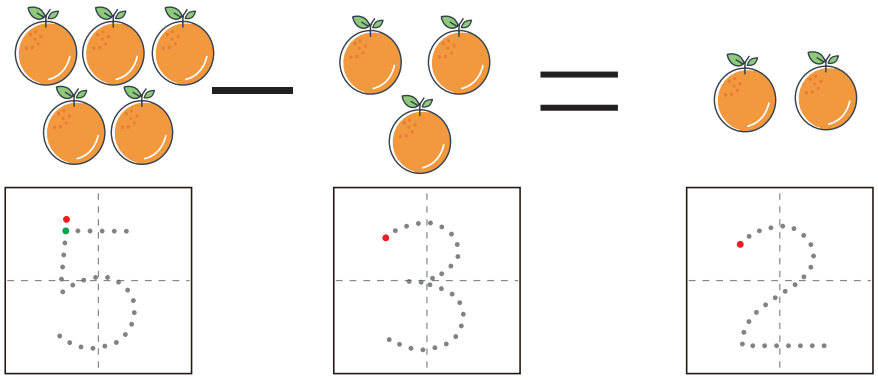

②

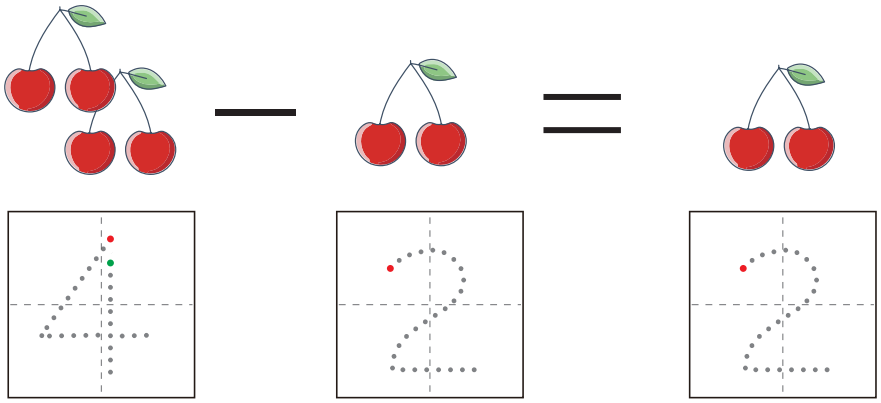

③

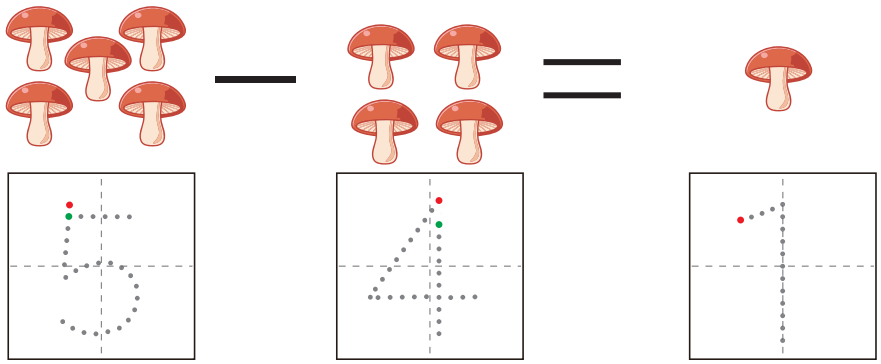

④

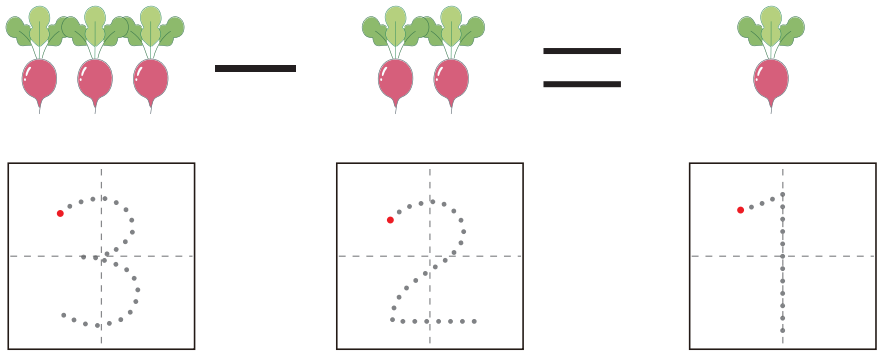

すうじ
Numbers

1から5まで すうじのれんしゅう（ちがいはいくつ？）

Number Formation Worksheets (How many differences?)

月　　日

イラストをヒントにして、楽しく数を引いていきましょう。

①

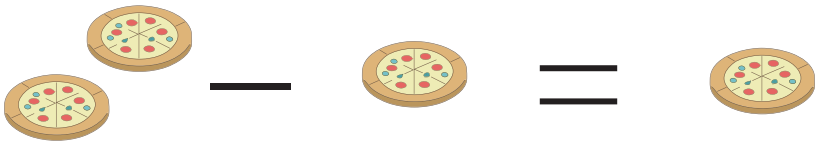

②

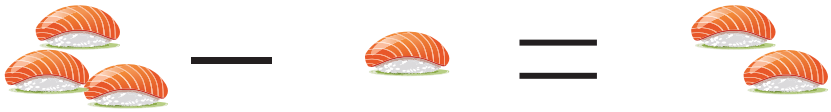

③

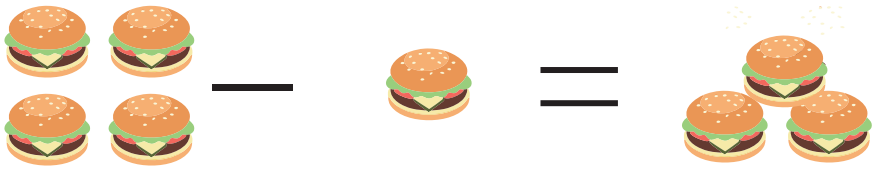

④

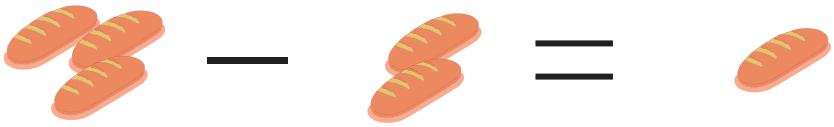

すうじ
Numbers

1から5まで すうじのれんしゅう（ちがいはいくつ？）

Number Formation Worksheets (How many differences?)

月　　日

イラストをヒントにして、楽しく数を引いていきましょう。

①

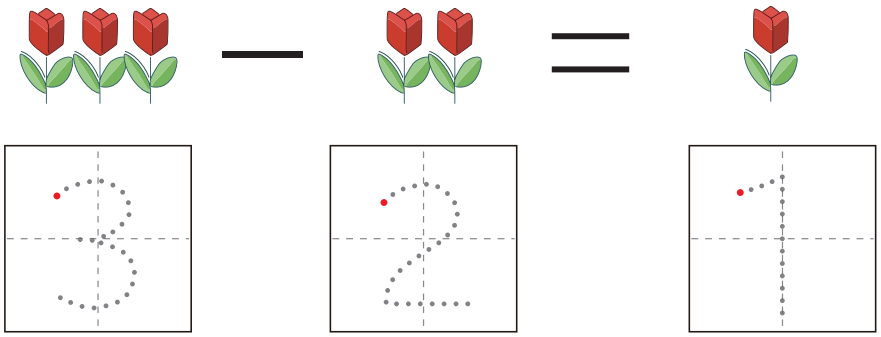

②

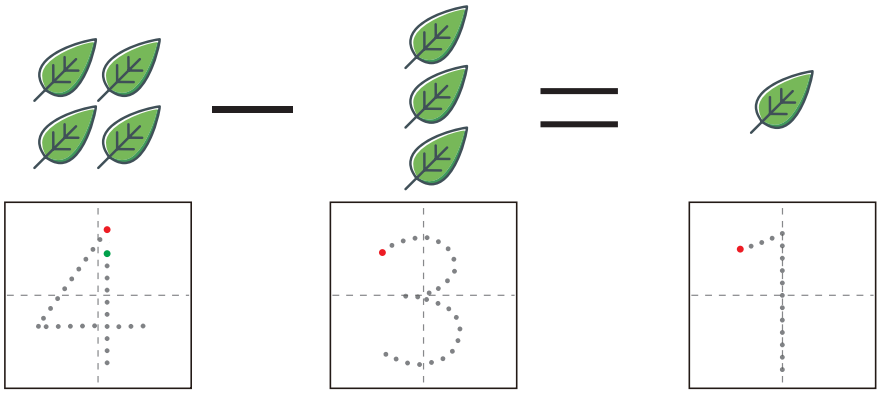

③

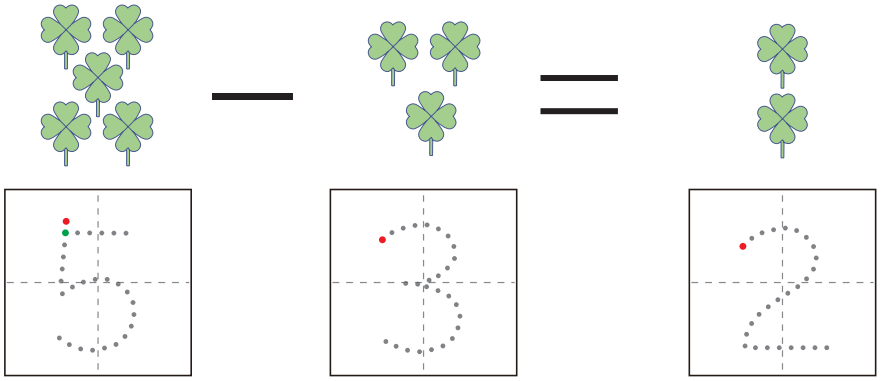

④

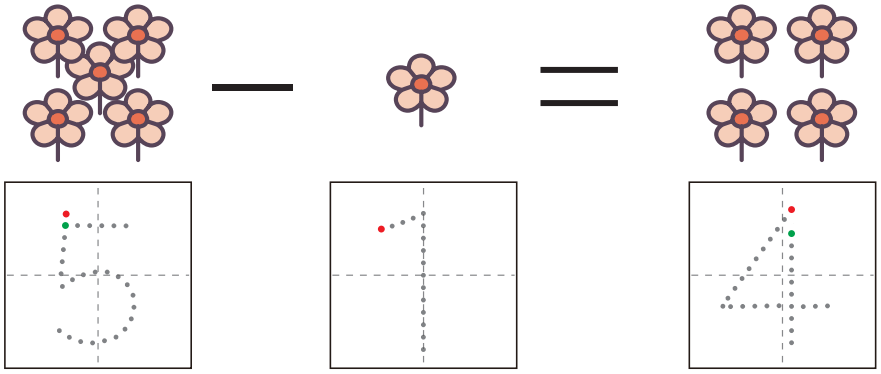

すうじ
Numbers

1から5まで すうじのれんしゅう（ちがいはいくつ？）

Number Formation Worksheets (How many differences?)

月　　日

イラストをヒントにして、楽しく数を引いていきましょう。

①

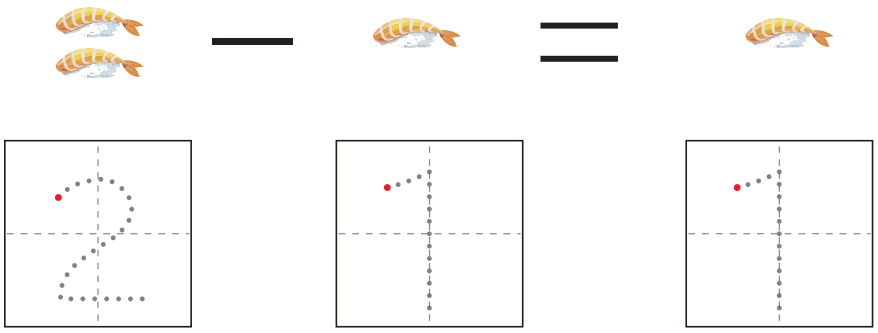

②

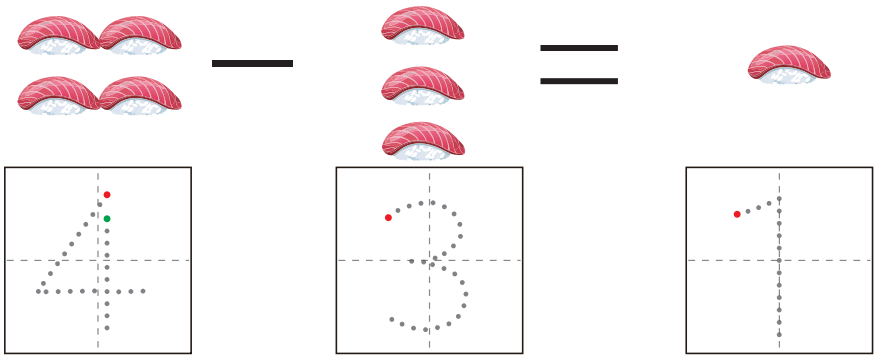

③

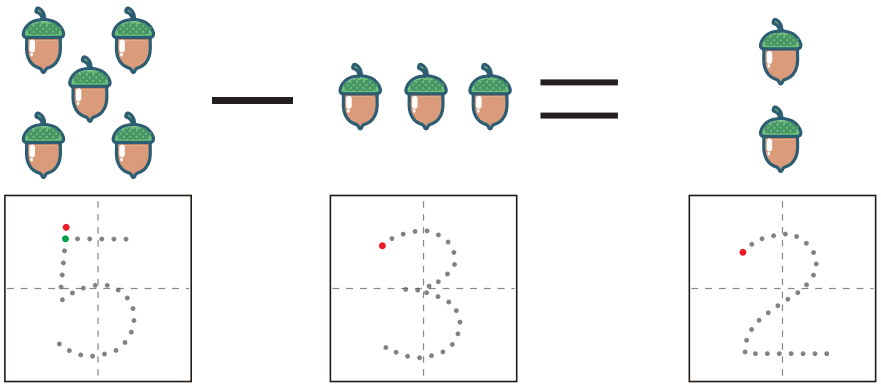

④

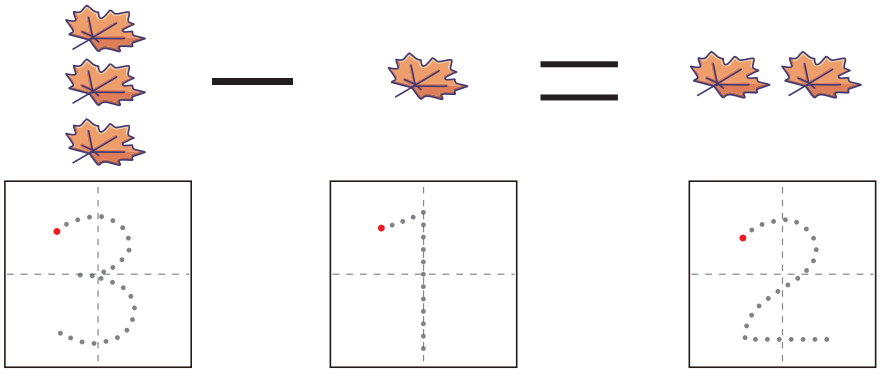

すうじ
Numbers

1から5まで すうじのれんしゅう（ちがいはいくつ？）

Number Formation Worksheets (How many differences?)

月　　日

イラストをヒントにして、楽しく数を引いていきましょう。

①

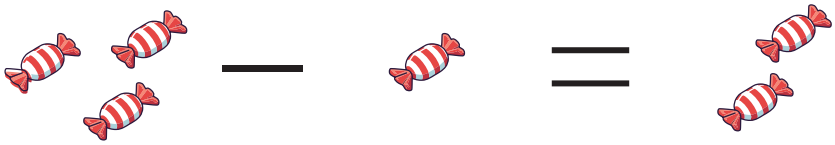

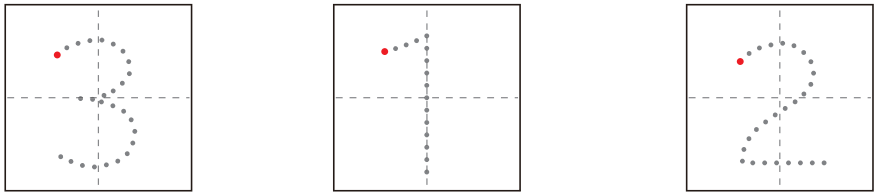

②

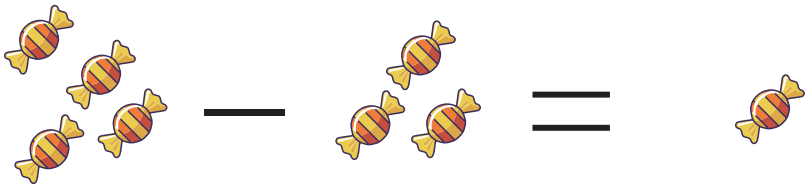

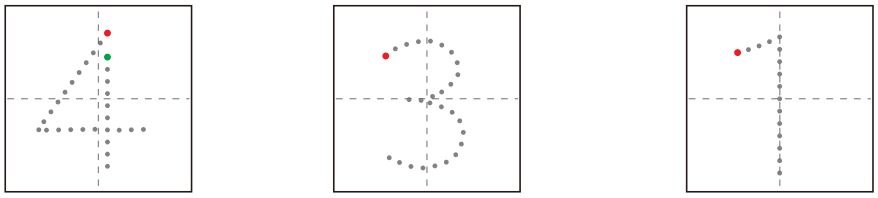

③

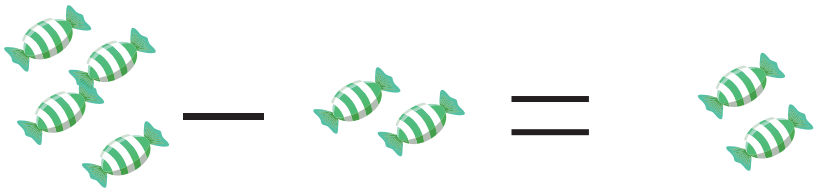

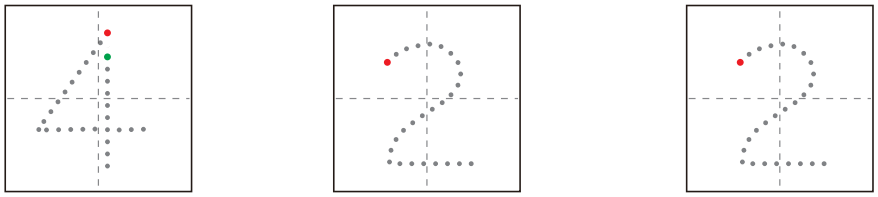

④

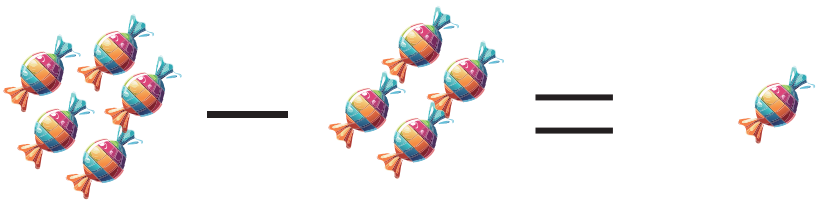

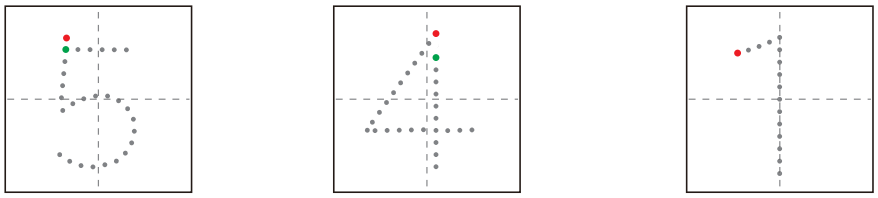

1から5まで すうじのれんしゅう（ちがいはいくつ？）

Number Formation Worksheets (How many differences?)

月　　日

イラストをヒントにして、楽しく数を引いていきましょう。

①

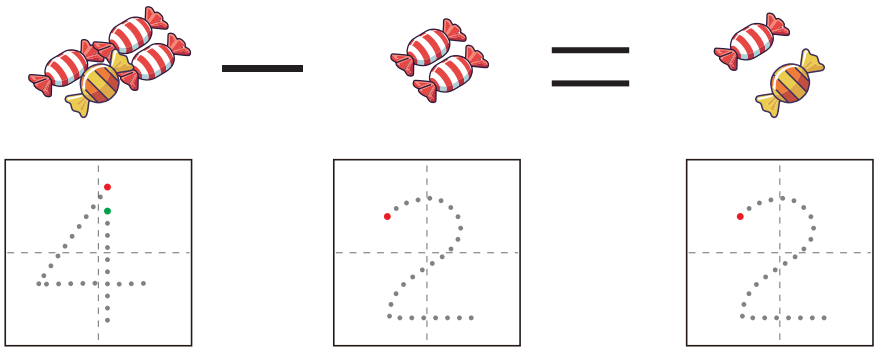

②

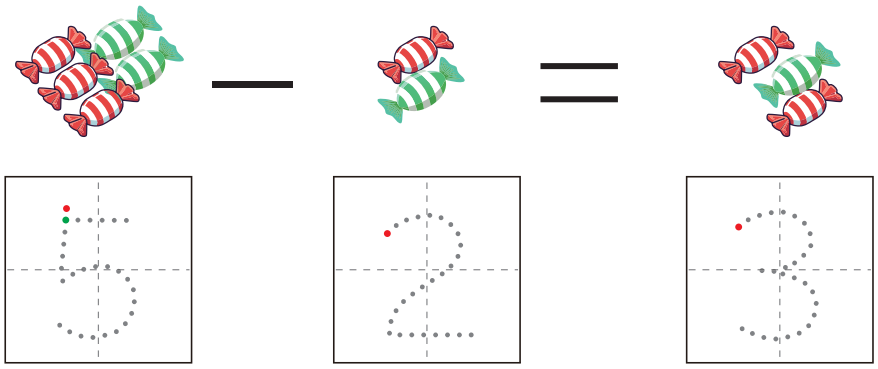

③

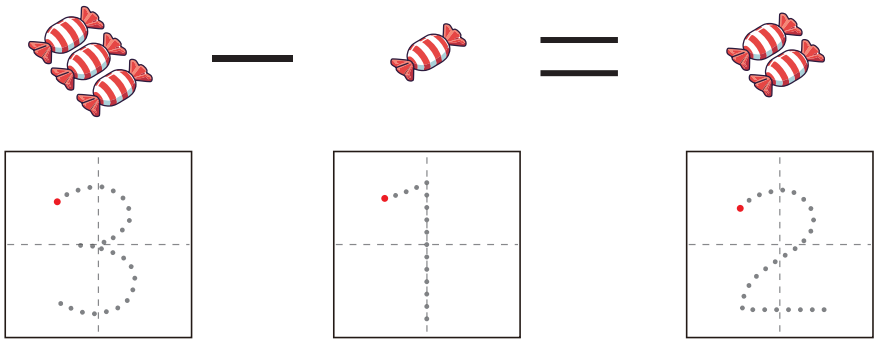

④

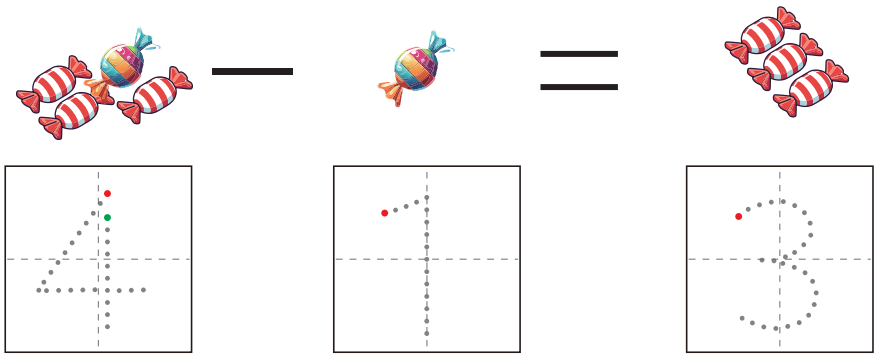

すうじ
Numbers

1から5まで すうじのれんしゅう（ちがいはいくつ？）

Number Formation Worksheets (How many differences?)

月　　日

イラストをヒントにして、楽しく数を引いていきましょう。

①

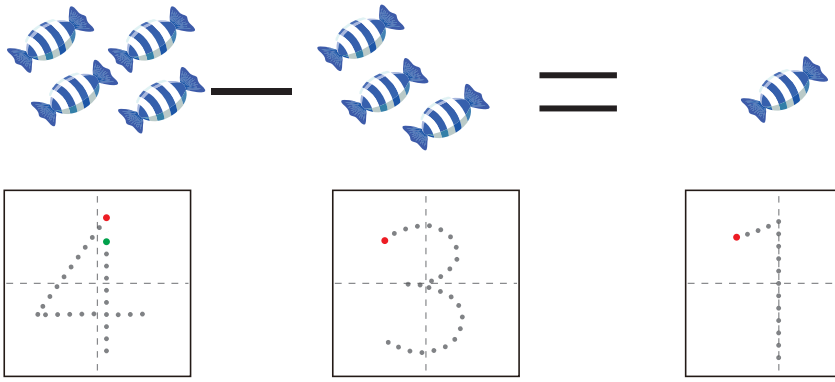

②

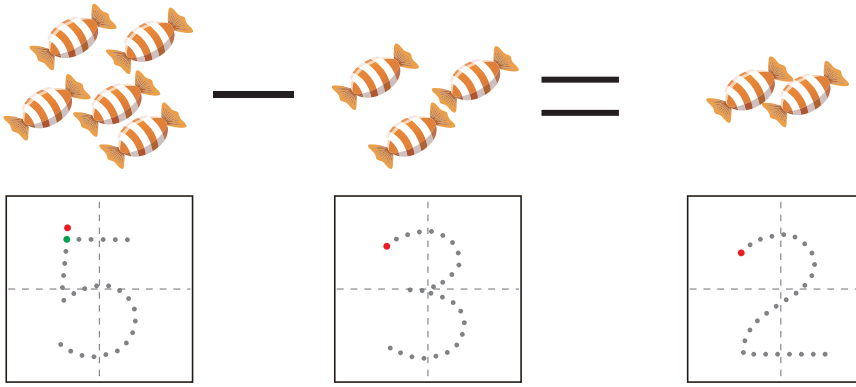

③

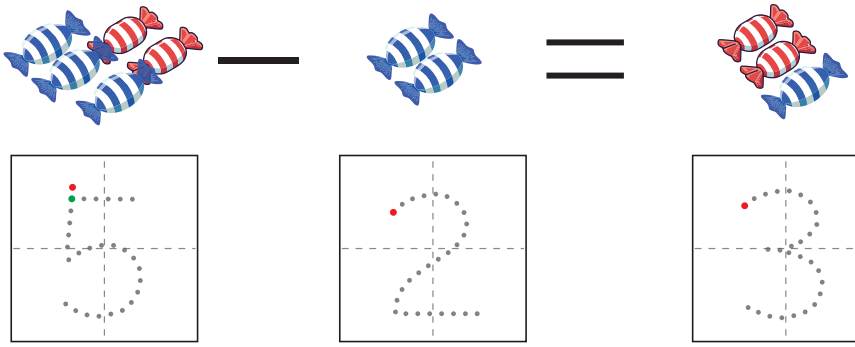

④

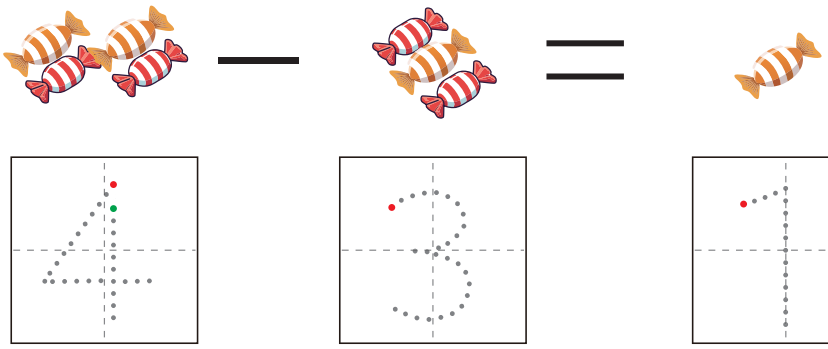