かず
数

黒丸を数えて数を書く（STEP1）

黒丸の数を数えて その数を書きましょう。

問1

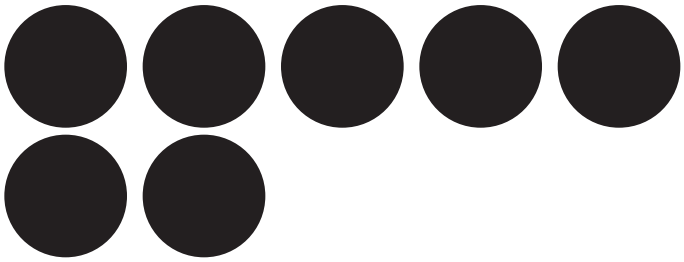

問2

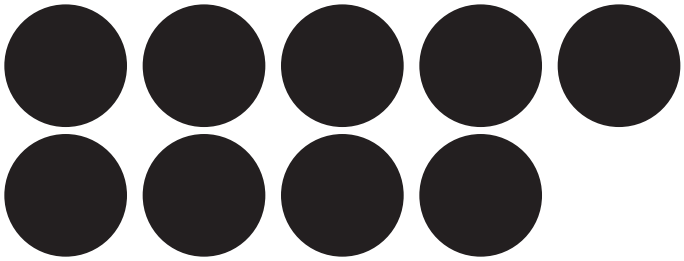

問3

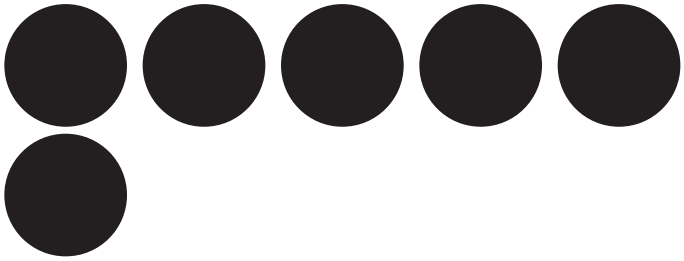

問4

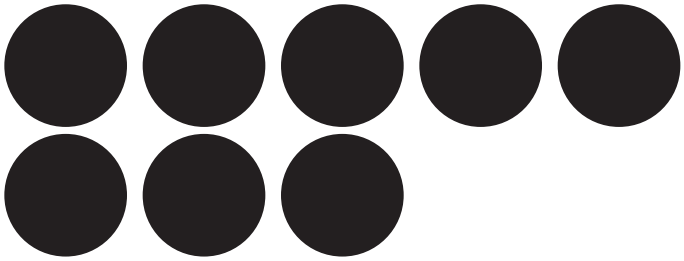

問5

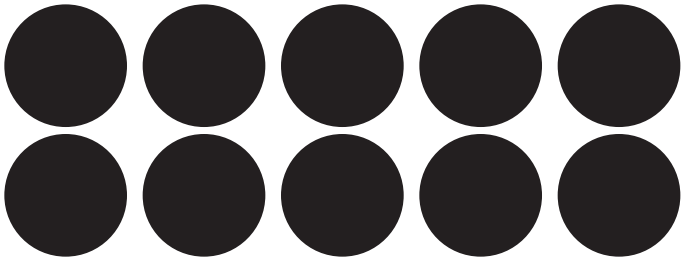