いくつ積み木を減らすか考える問題C　（答え）

左の積み木から いくつ積み木を減らすと
右の積み木の形になりますか？ 減らす数を（　　）に答えましょう。

1

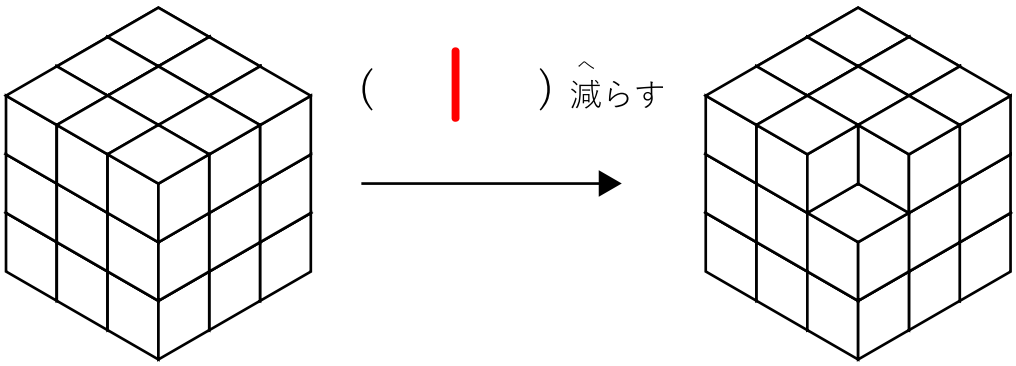

（ 1 ）減らす

2

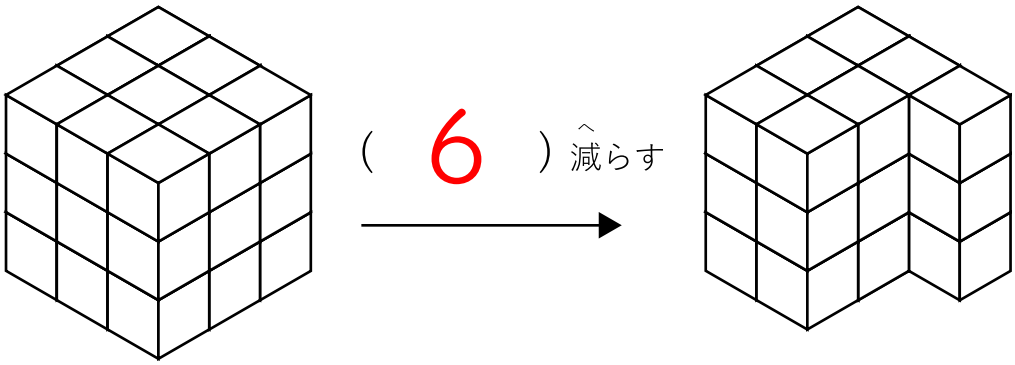

（ 6 ）減らす

3

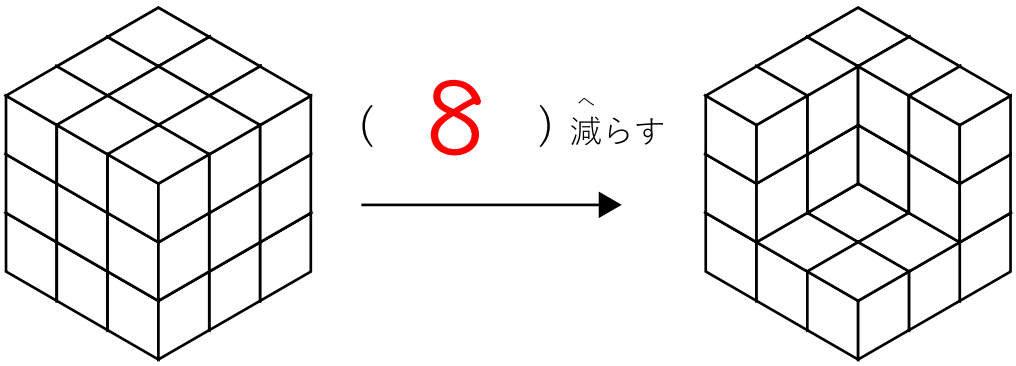

（ 8 ）減らす

いくつ積み木を減らすか考える問題C　（答え）

左の積み木から いくつ積み木を減らすと
右の積み木の形になりますか？ 減らす数を（　　）に答えましょう。

1

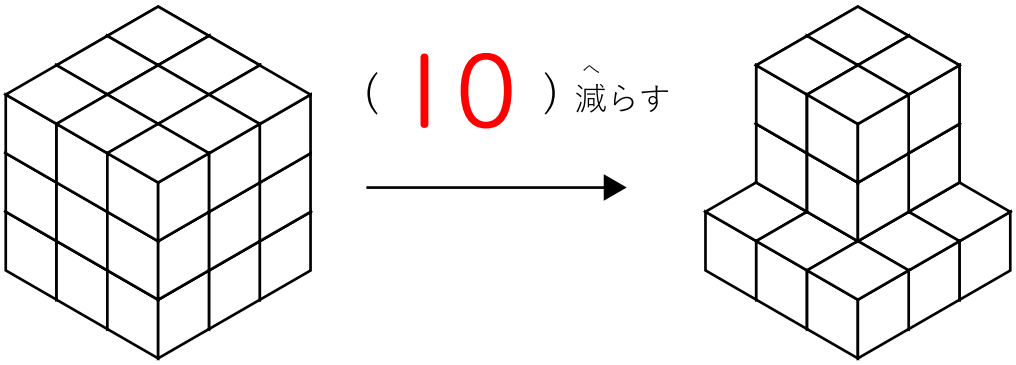

2

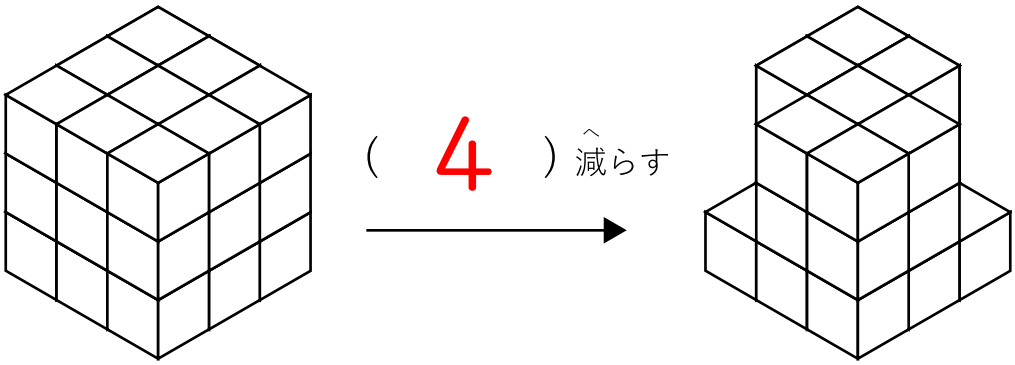

3

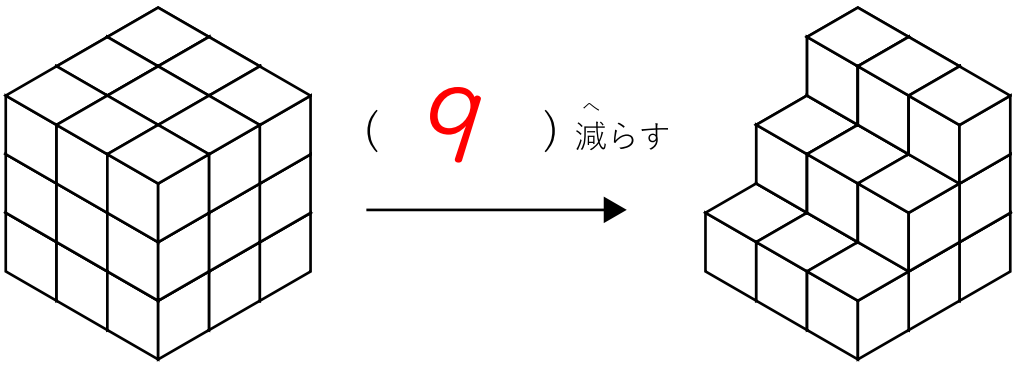

いくつ積み木を減らすか考える問題C　（答え）

左の積み木から いくつ積み木を減らすと
右の積み木の形になりますか？ 減らす数を（　　）に答えましょう。

1

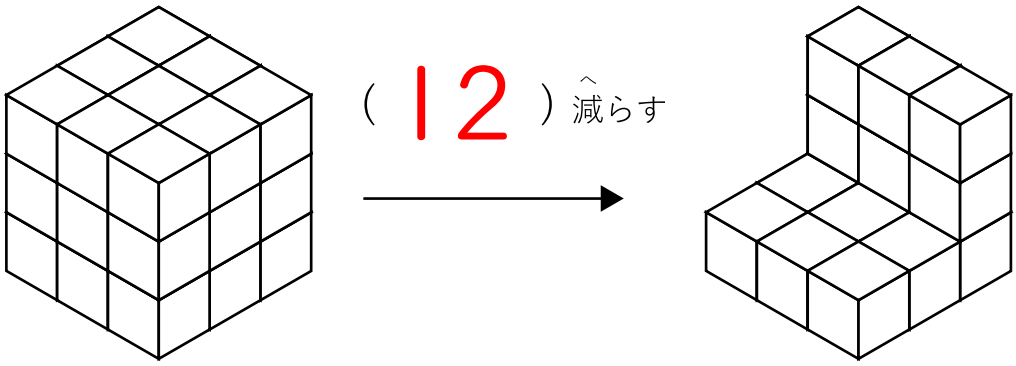

2

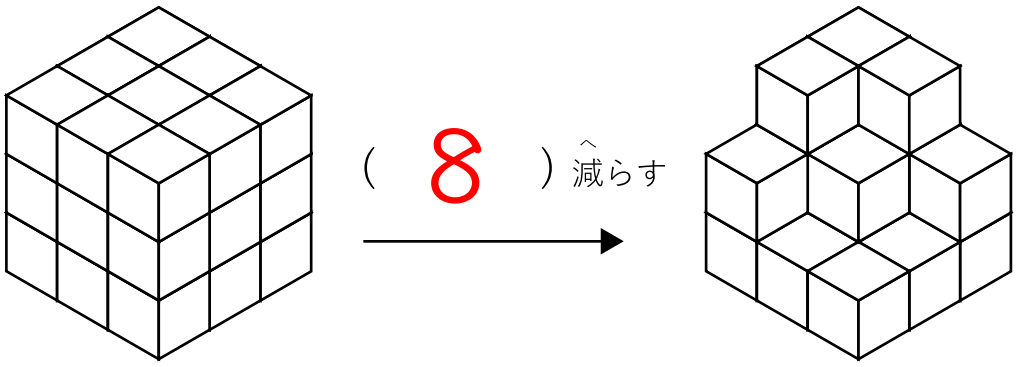

3

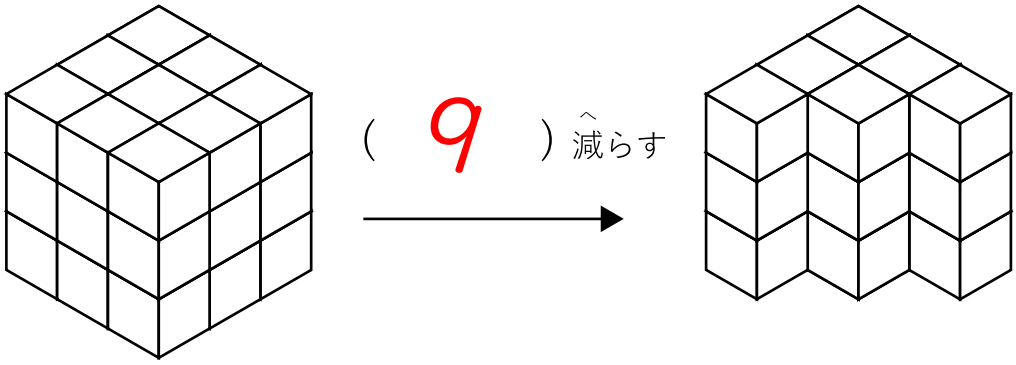

いくつ積み木を減らすか考える問題C　（答え）

左の積み木から いくつ積み木を減らすと
右の積み木の形になりますか？ 減らす数を（　　）に答えましょう。

1

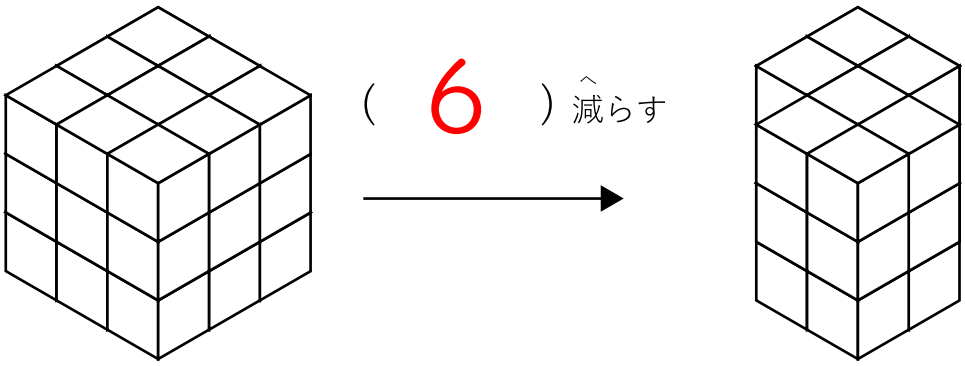

2

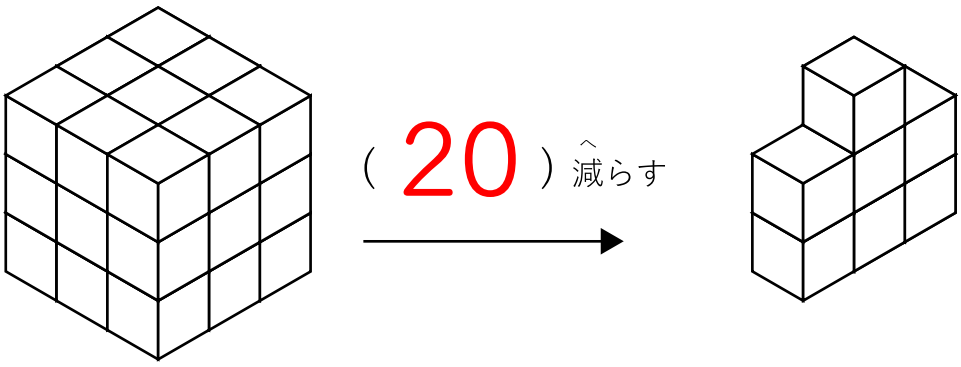

3

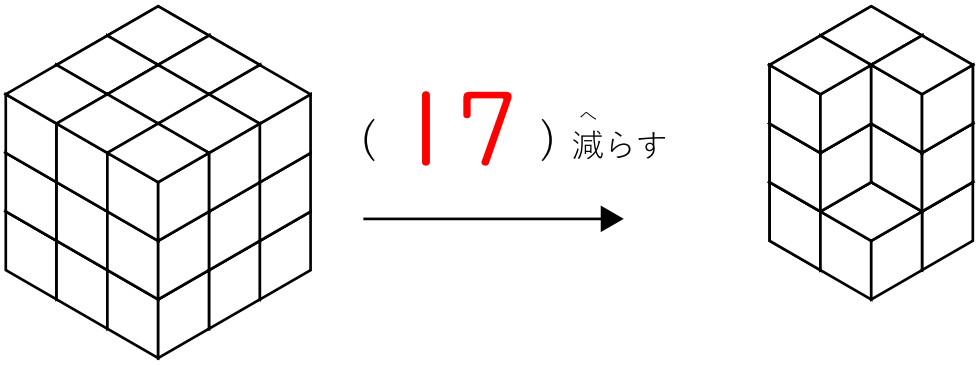