# 積み木を真上から見る問題

左の積み木を真上から見たらどのような形に見えますか？
正しい見え方に○、別の見え方には×を書きましょう。

1

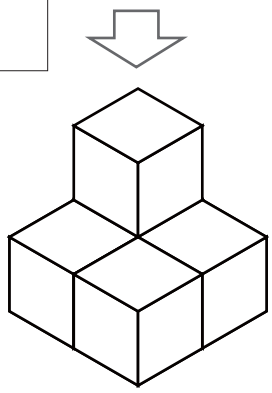

（　　）　（　　）　（　　）

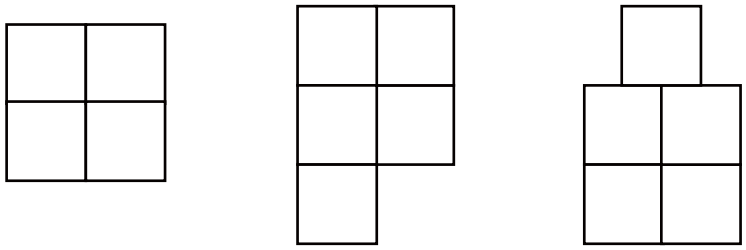

2

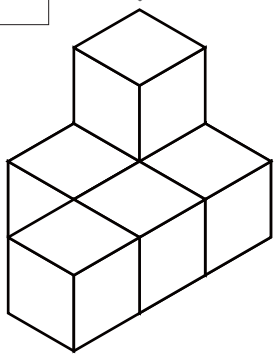

（　　）　（　　）　（　　）

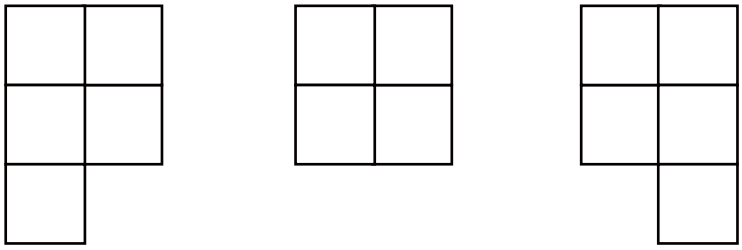

3

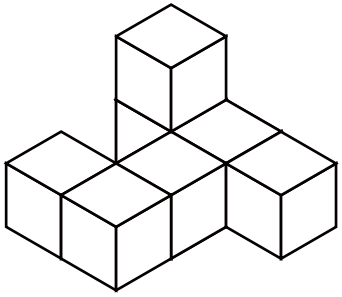

（　　）　（　　）　（　　）

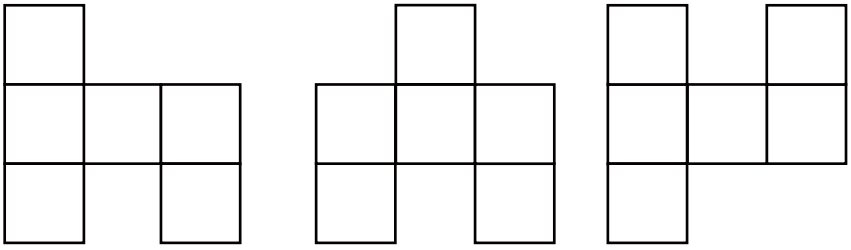