積み木を側面（左）から見る問題

左の積み木を矢印の方向から見たらどのような形に見えますか？
正しい見え方に○、違う見え方には×を書きましょう。

1

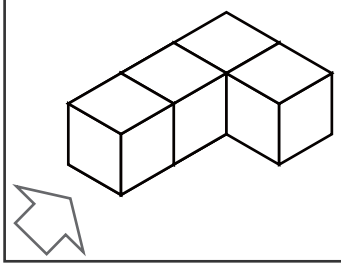

（　　）　（　　）　（　　）

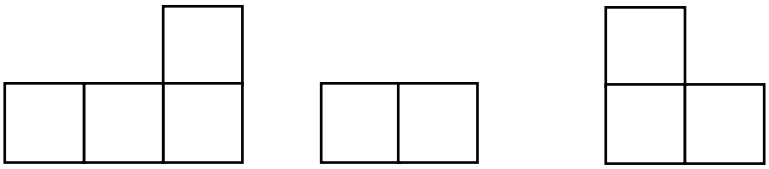

2

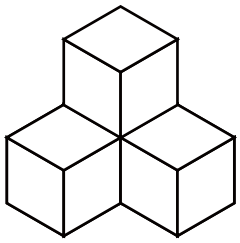

（　　）　（　　）　（　　）

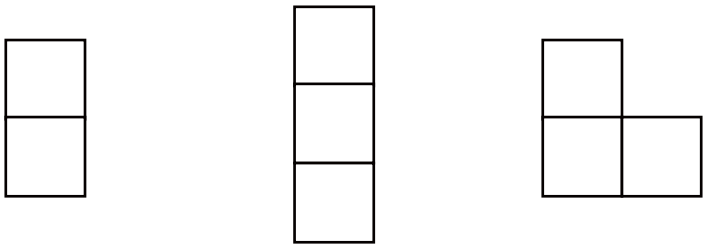

3

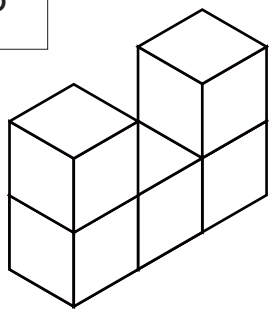

（　　）　（　　）　（　　）

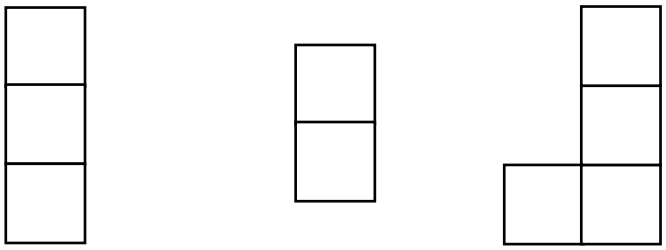

積み木を側面（左）から見る問題

左の積み木を矢印の方向から見たらどのような形に見えますか？
正しい見え方に○、違う見え方には×を書きましょう。

1

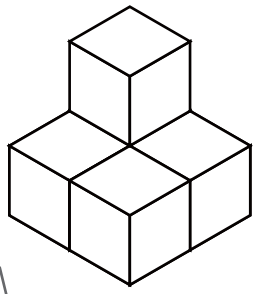

（　　）　（　　）　（　　）

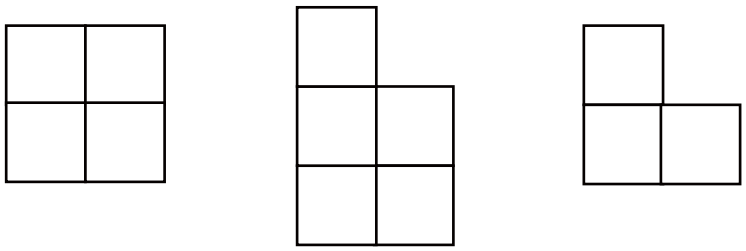

2

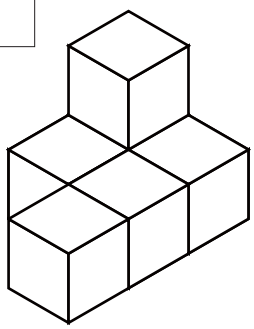

（　　）　（　　）　（　　）

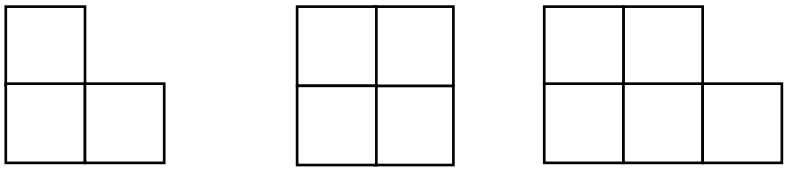

3

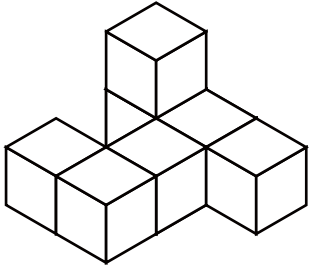

（　　）　（　　）　（　　）

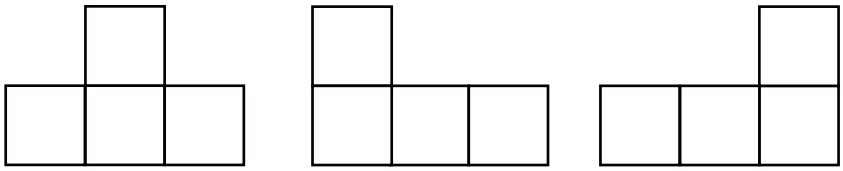

積み木を側面（左）から見る問題

左の積み木を矢印の方向から見たらどのような形に見えますか？
正しい見え方に○、違う見え方には×を書きましょう。

1

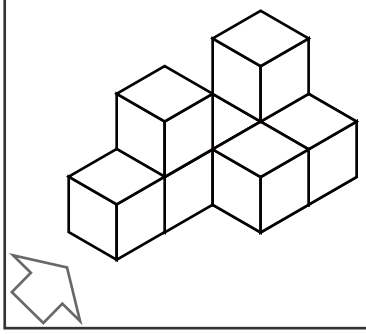

（　　）　（　　）　（　　）

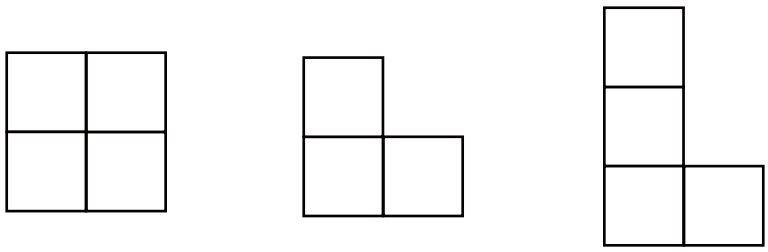

2

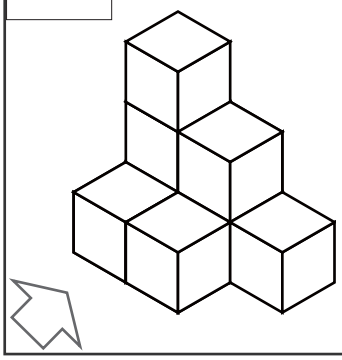

（　　）　（　　）　（　　）

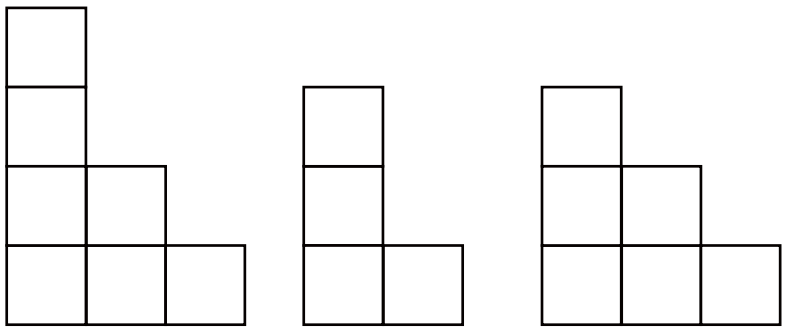

3

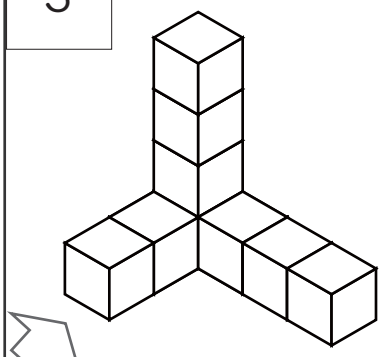

（　　）　（　　）　（　　）

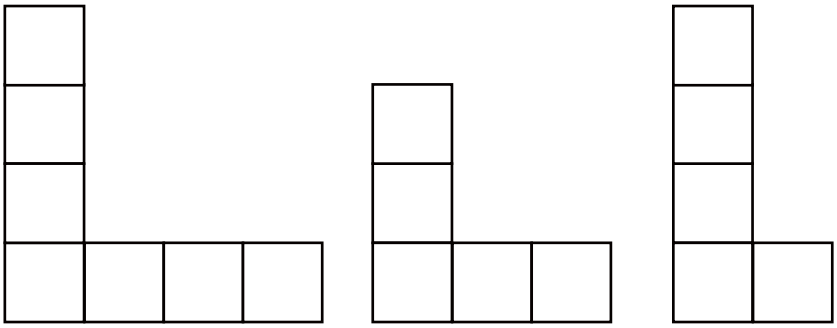

積み木を側面（左）から見る問題

左の積み木を矢印の方向から見たらどのような形に見えますか？
正しい見え方に○、違う見え方には×を書きましょう。

1

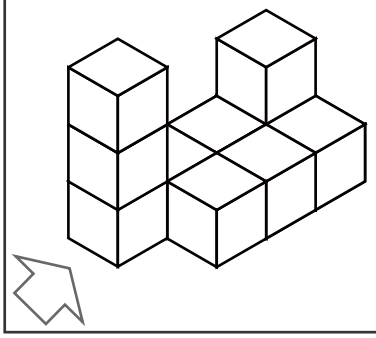

（　　）　（　　）　（　　）

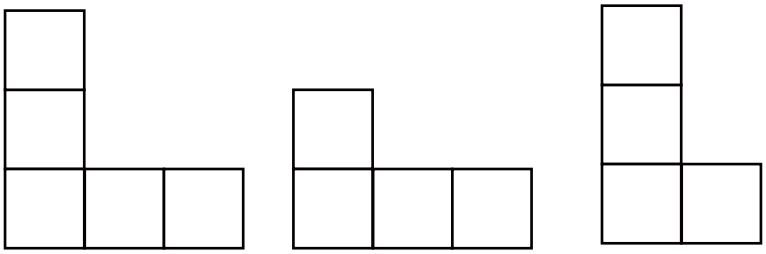

2

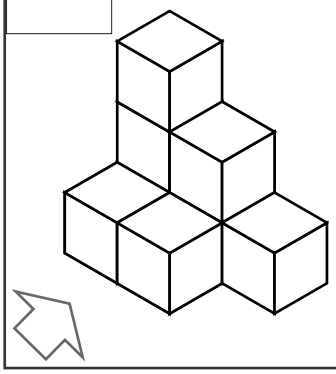

（　　）　（　　）　（　　）

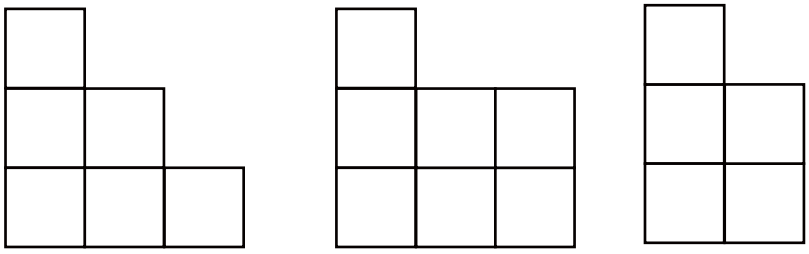

3

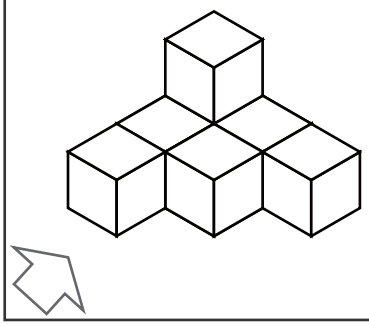

（　　）　（　　）　（　　）

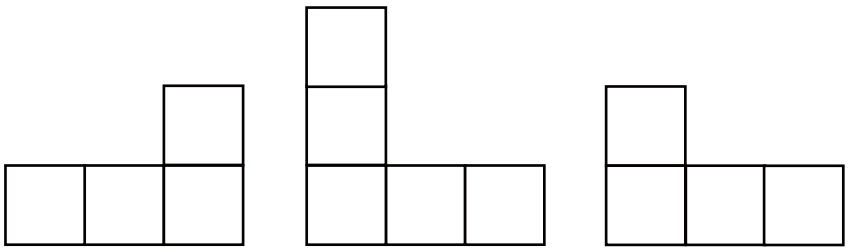