積み木の計算問題②（足し算）（答え）

右と左の積み木をあわせるといくつの積み木になりますか。

1

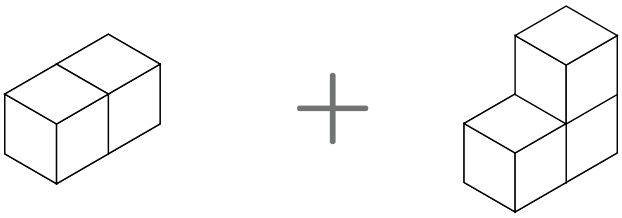

＝ 5

2

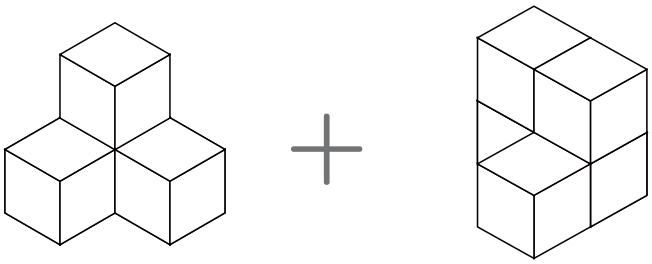

＝ 9

3

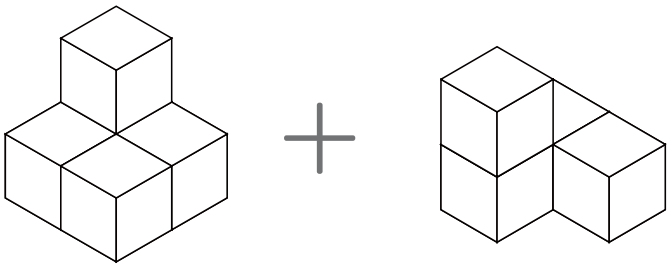

＝ 9

積み木の計算問題②（足し算）（答え）

右と左の積み木をあわせるといくつの積み木になりますか。

1

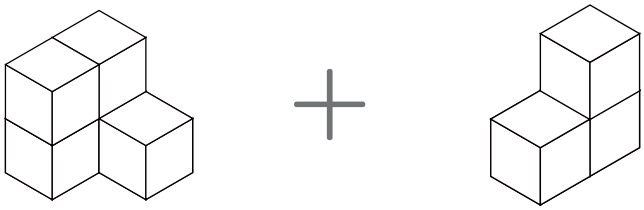

＝ 8

2

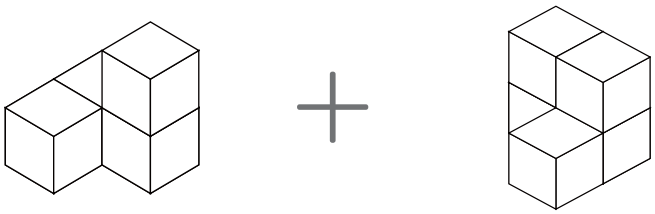

＝ 9

3

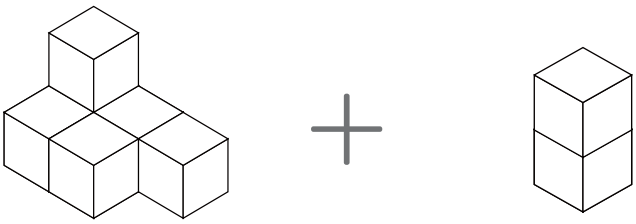

＝ 8

積み木の計算問題②（足し算）（答え）

右と左の積み木をあわせるといくつの積み木になりますか。

1

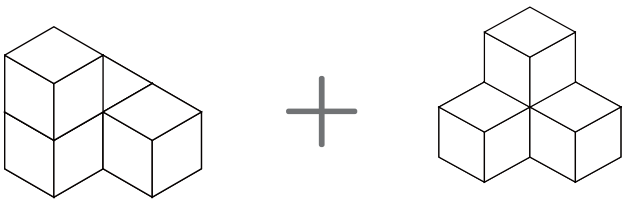

＝ 8

2

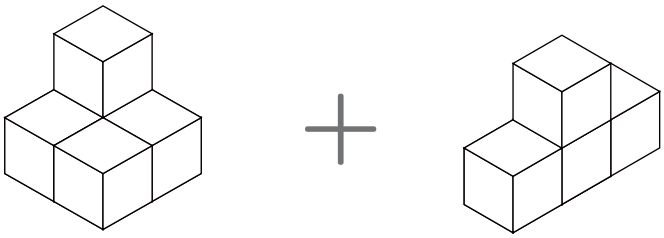

＝ 9

3

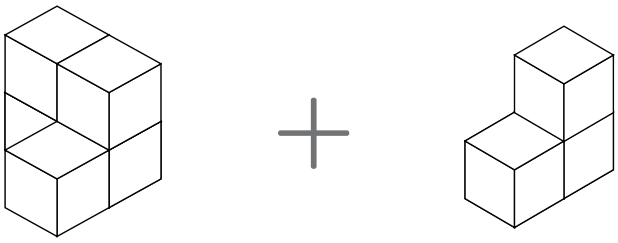

＝ 8

積み木の計算問題②（足し算）（答え）

右と左の積み木をあわせるといくつの積み木になりますか。

1

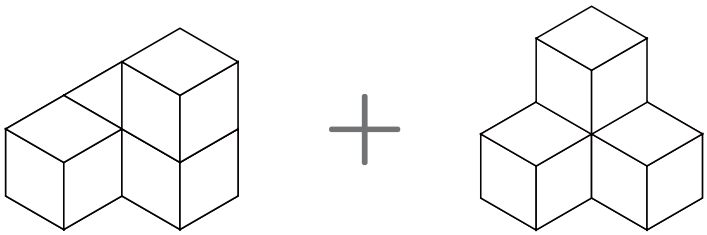

＝ 8

2

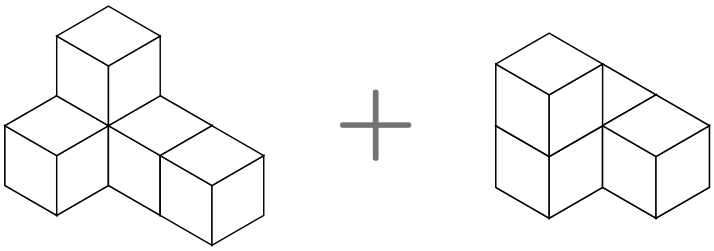

＝ 9

3

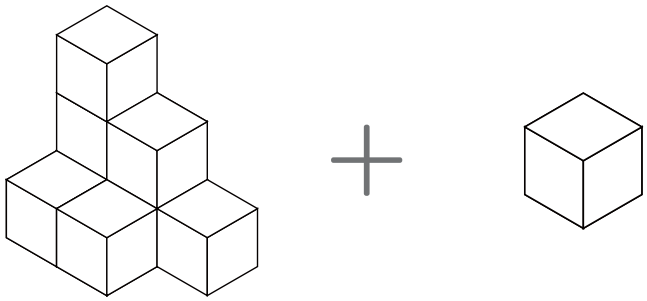

＝ 9