積み木を数える問題①

積み木（同じ大きさのブロック）を数えて（　）に数を書きましょう。

1

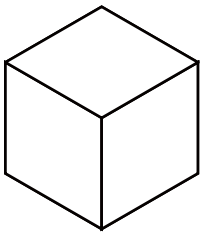

（　　）

2

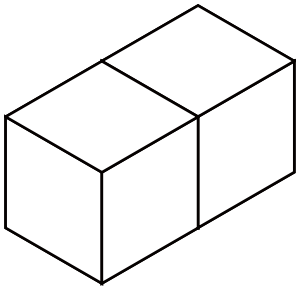

（　　）

3

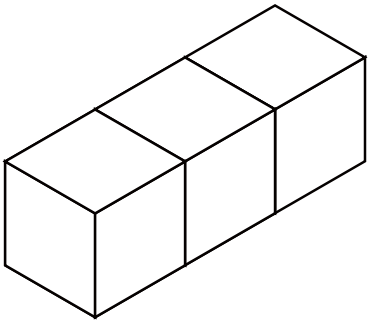

（　　）

4

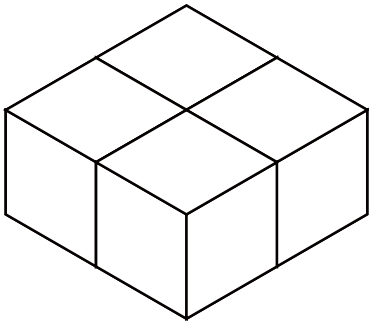

（　　）

5

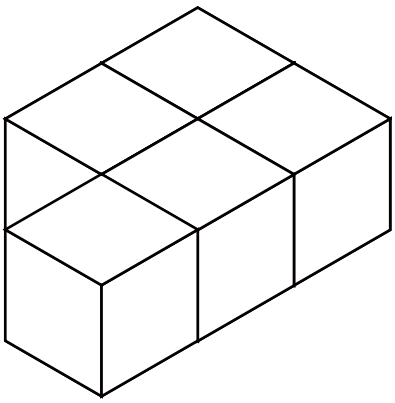

（　　）

6

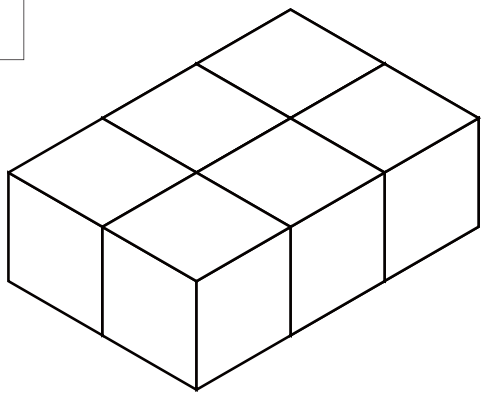

（　　）

積み木を数える問題①

積み木（同じ大きさのブロック）を数えて（　）に数を書きましょう。

1

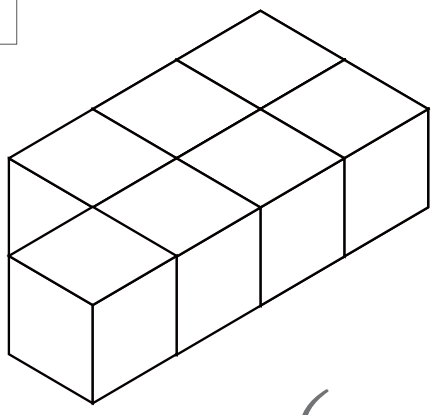

（　　）

2

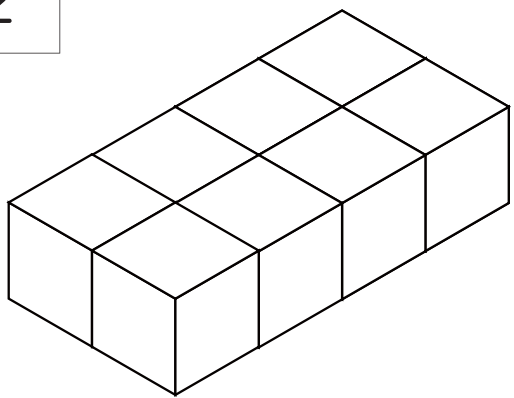

（　　）

3

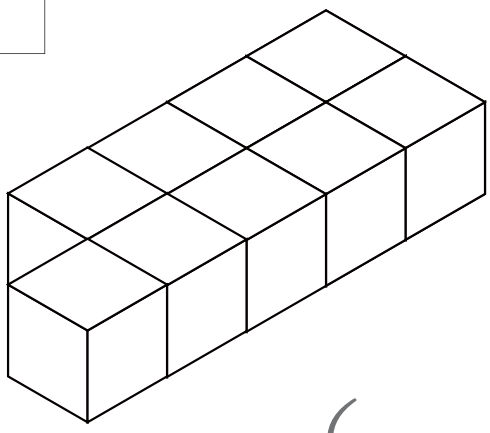

（　　）

4

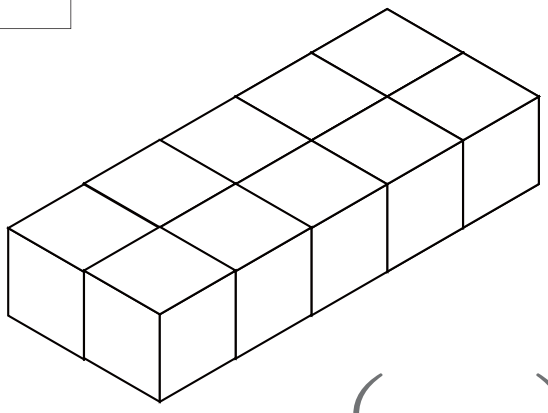

（　　）

5

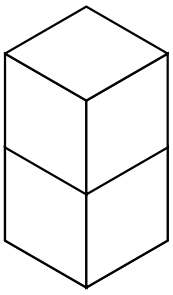

（　　）

6

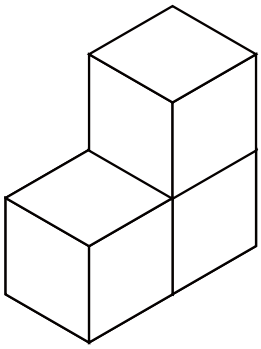

（　　）

積み木を数える問題①

積み木（同じ大きさのブロック）を数えて（　）に数を書きましょう。

1

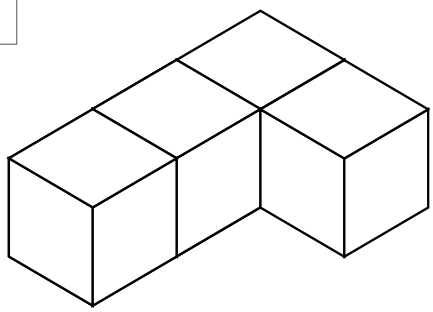

（　　）

2

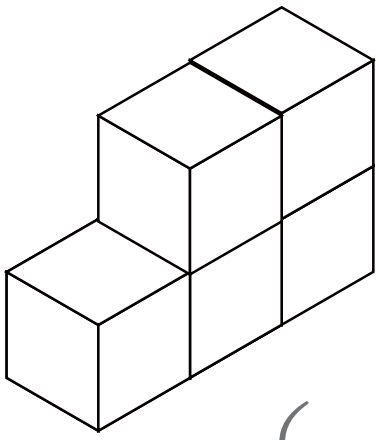

（　　）

3

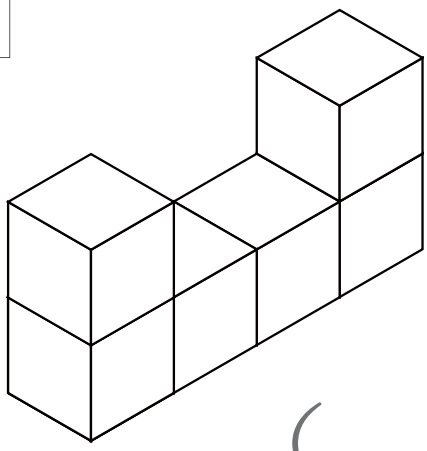

（　　）

4

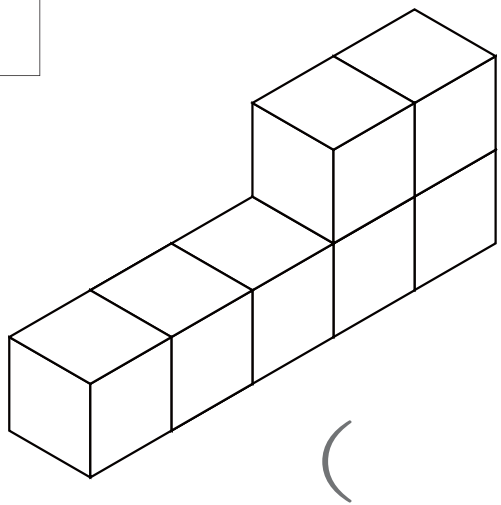

（　　）

5

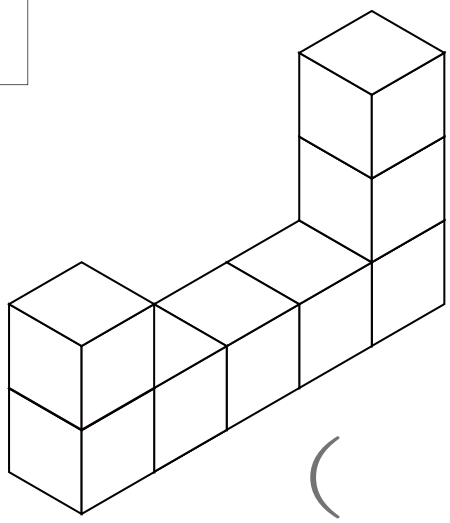

（　　）

6

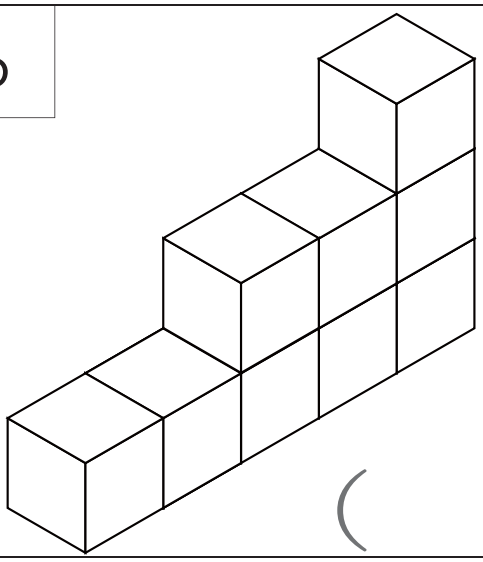

（　　）

積み木を数える問題①

積み木（同じ大きさのブロック）を数えて（　）に数を書きましょう。

1

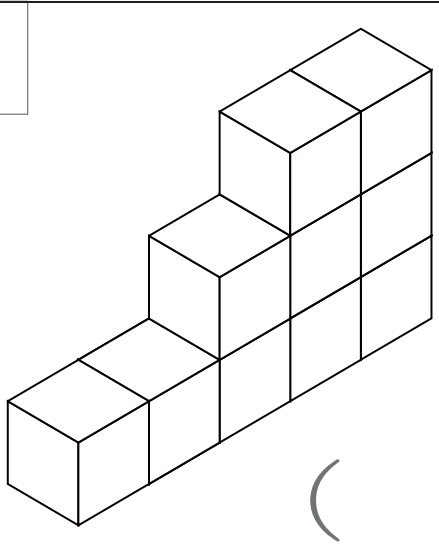

（　　）

2

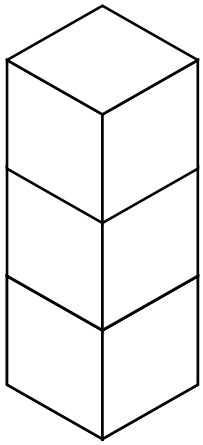

（　　）

3

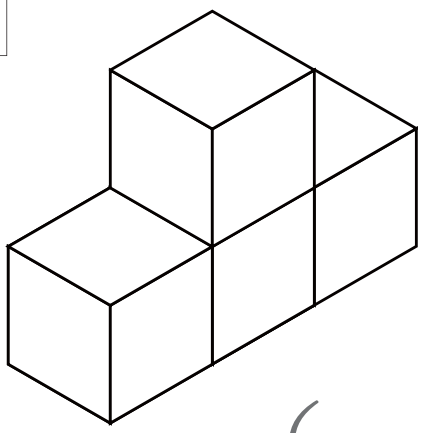

（　　）

4

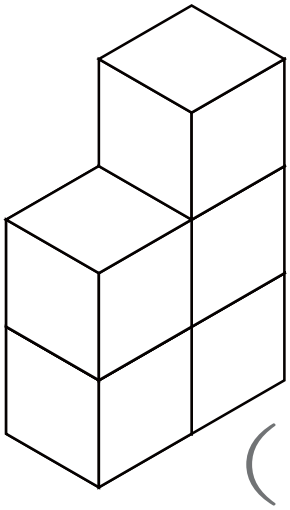

（　　）

5

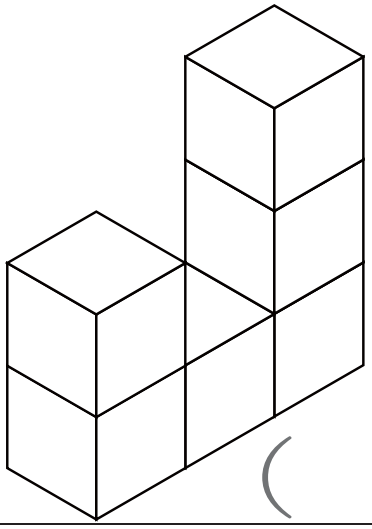

（　　）

6

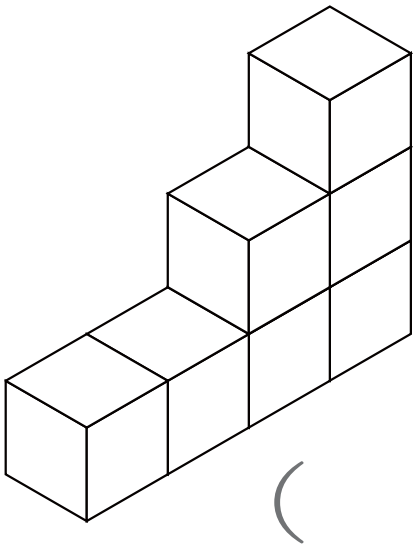

（　　）

積み木を数える問題①

積み木（同じ大きさのブロック）を数えて（　）に数を書きましょう。

1

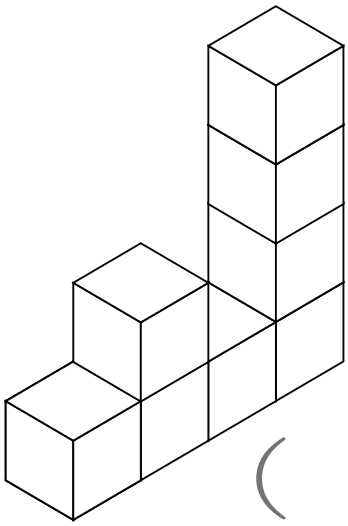

（　　）

2

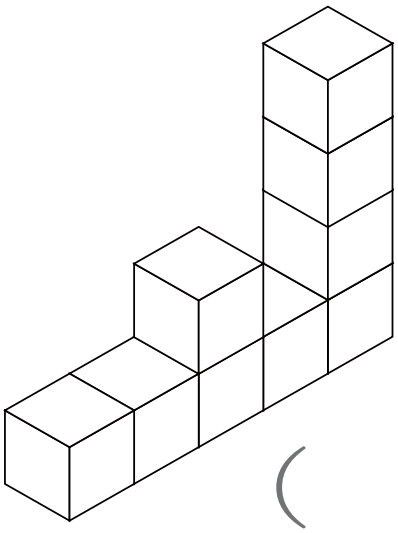

（　　）

3

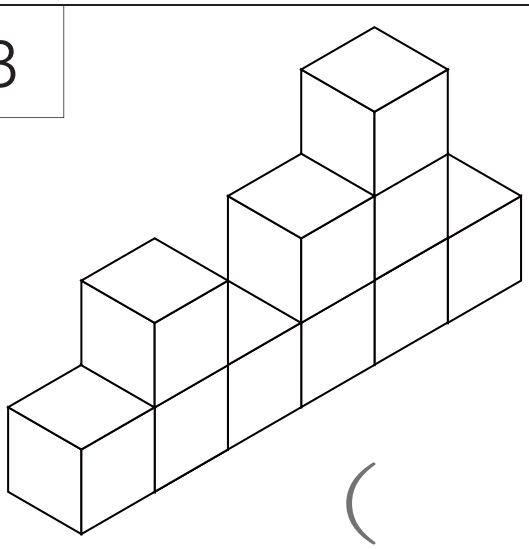

（　　）

4

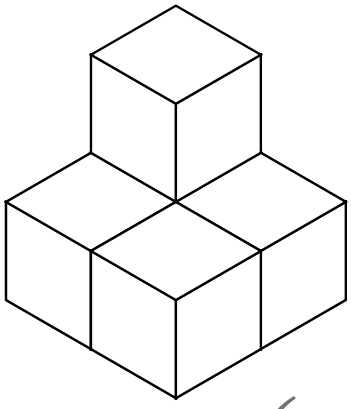

（　　）

5

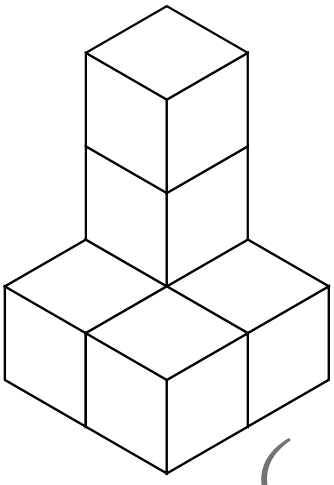

（　　）

6

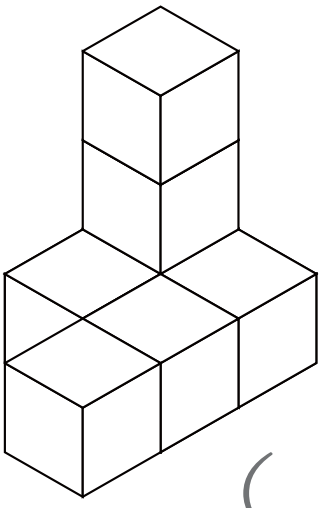

（　　）

積み木を数える問題①

積み木（同じ大きさのブロック）を数えて（　）に数を書きましょう。

1

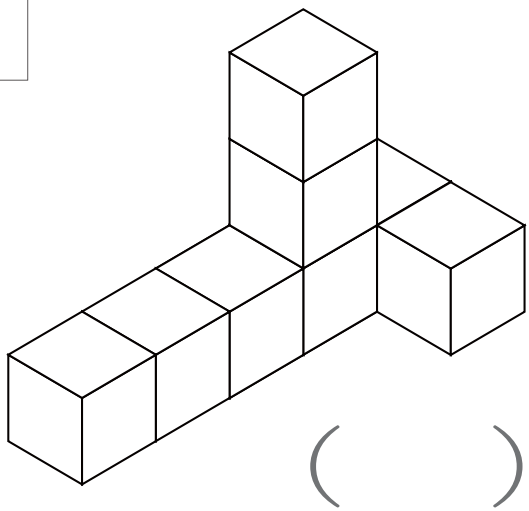

（　　）

2

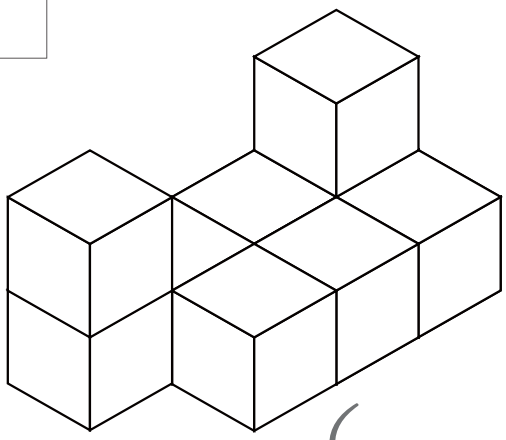

（　　）

3

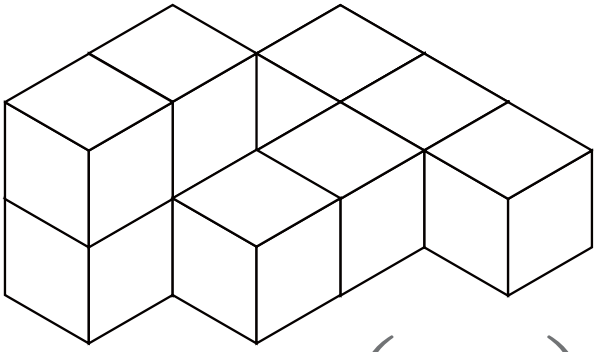

（　　）

4

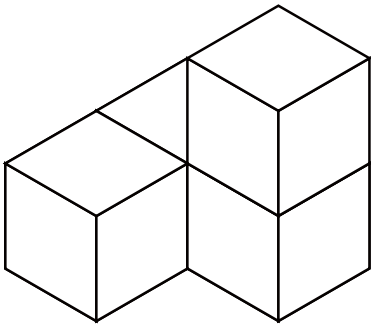

（　　）

5

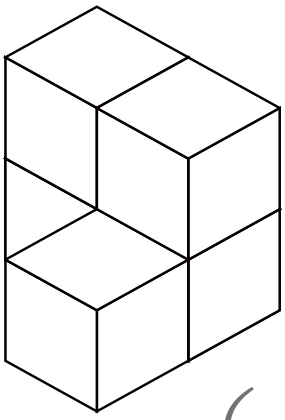

（　　）

6

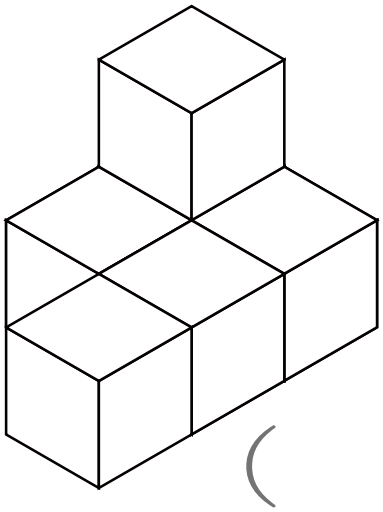

（　　）

積み木を数える問題①

積み木（同じ大きさのブロック）を数えて（　）に数を書きましょう。

1

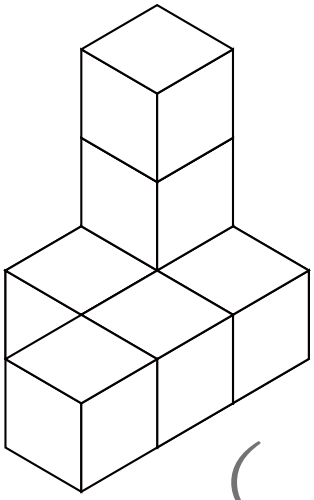

（　　）

2

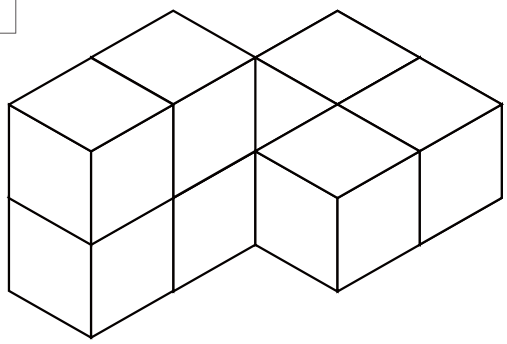

（　　）

3

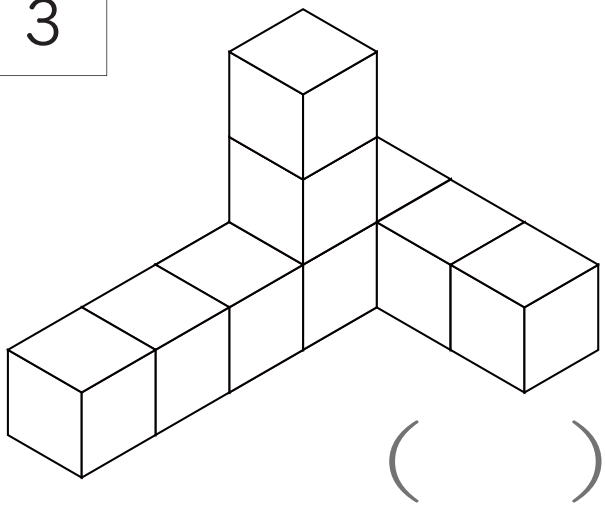

（　　）

4

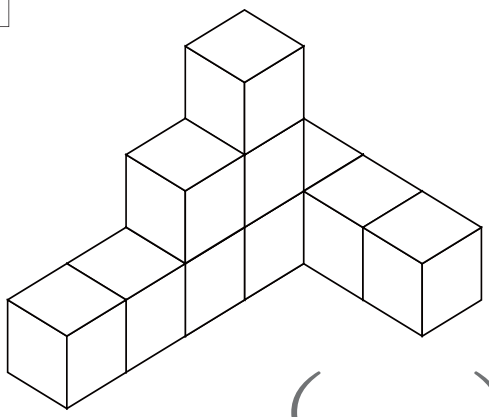

（　　）

5

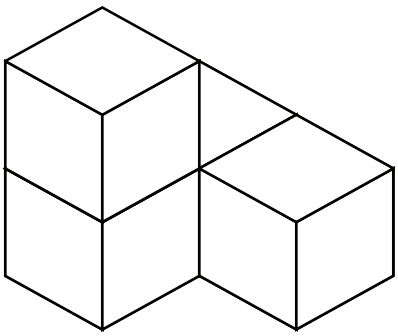

（　　）

6

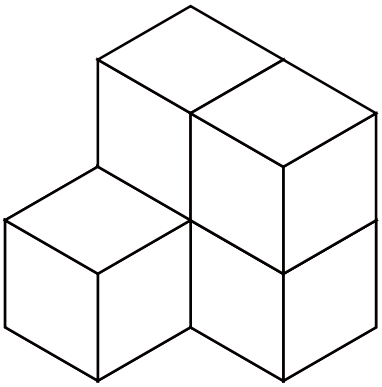

（　　）

積み木を数える問題①

積み木（同じ大きさのブロック）を数えて（　）に数を書きましょう。

1

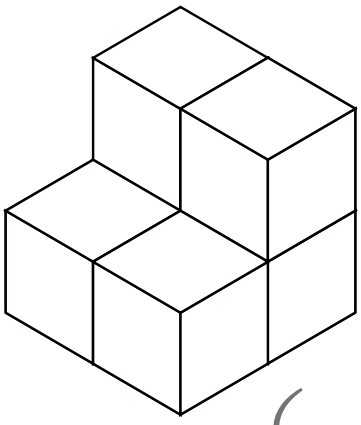

（　　）

2

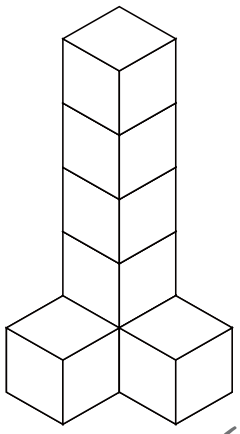

（　　）

3

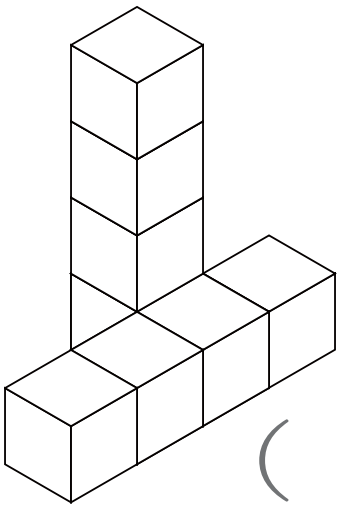

（　　）

4

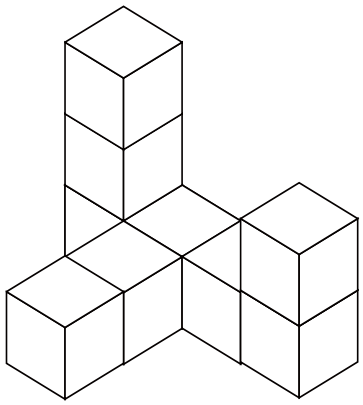

（　　）

5

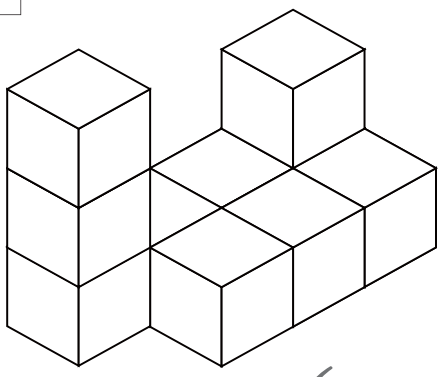

（　　）

6

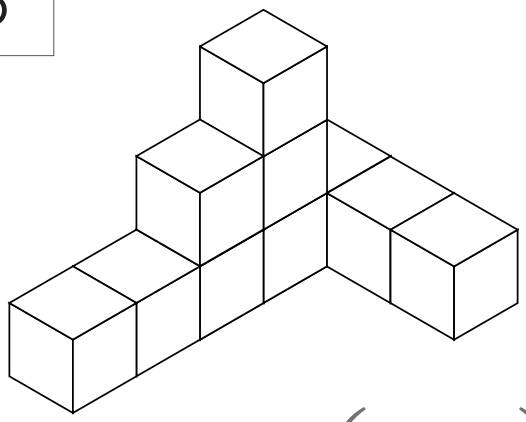

（　　）