月　　日

足し算

さくらんぼ計算（繰り上がりのある足し算）D

次の計算をしましょう。

① 6 ＋ 7 ＝

② 8 ＋ 5 ＝

③ 2 ＋ 9 ＝

④ 9 ＋ 3 ＝

⑤ 8 ＋ 3 ＝

⑥ 5 ＋ 7 ＝

⑦ 6 ＋ 6 ＝

⑧ 7 ＋ 7 ＝

⑨ 7 ＋ 6 ＝

⑩ 5 ＋ 9 ＝