月　　日

足し算

さくらんぼ計算（繰り上がりのある足し算）D

次の計算をしましょう。

① 9 ＋ 2 ＝

② 9 ＋ 3 ＝

③ 3 ＋ 9 ＝

④ 5 ＋ 8 ＝

⑤ 9 ＋ 9 ＝

⑥ 4 ＋ 7 ＝

⑦ 6 ＋ 6 ＝

⑧ 7 ＋ 9 ＝

⑨ 7 ＋ 5 ＝

⑩ 6 ＋ 8 ＝