月　　日

足し算

さくらんぼ計算（繰り上がりのある足し算）C

次の計算をしましょう。

① 7 ＋ 9 ＝

② 4 ＋ 9 ＝

③ 2 ＋ 9 ＝

④ 5 ＋ 7 ＝

⑤ 3 ＋ 9 ＝

⑥ 6 ＋ 9 ＝

⑦ 9 ＋ 8 ＝

⑧ 6 ＋ 6 ＝

⑨ 7 ＋ 5 ＝

⑩ 7 ＋ 4 ＝