月　　日

足し算

さくらんぼ計算（繰り上がりのある足し算）C

次の計算をしましょう。

① 5 ＋ 7 ＝ □

5　2

② 9 ＋ 6 ＝ □

1　5

③ 9 ＋ 2 ＝ □

1　1

④ 8 ＋ 3 ＝ □

2　1

⑤ 2 ＋ 9 ＝ □

8　1

⑥ 7 ＋ 7 ＝ □

3　4

⑦ 9 ＋ 9 ＝ □

1　8

⑧ 6 ＋ 5 ＝ □

4　1

⑨ 9 ＋ 3 ＝ □

1　2

⑩ 7 ＋ 5 ＝ □

3　2