月　　日

足し算

さくらんぼ計算（繰り上がりのある足し算）B

次の計算をしましょう。

① 7 ＋ 4 ＝ □

② 4 ＋ 9 ＝ □

③ 3 ＋ 8 ＝ □

④ 8 ＋ 9 ＝ □

⑤ 8 ＋ 8 ＝ □

⑥ 7 ＋ 7 ＝ □

⑦ 6 ＋ 5 ＝ □

⑧ 8 ＋ 4 ＝ □

⑨ 5 ＋ 6 ＝ □

⑩ 6 ＋ 7 ＝ □