月　　日

足し算

さくらんぼ計算（繰り上がりのある足し算）B

次の計算をしましょう。

①

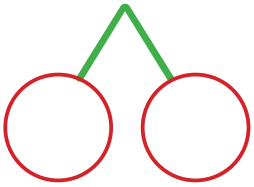

9 ＋ 9 ＝ □

②

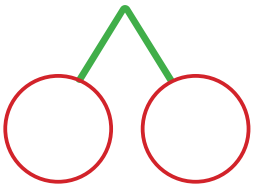

8 ＋ 5 ＝ □

③

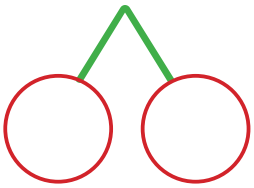

8 ＋ 9 ＝ □

④

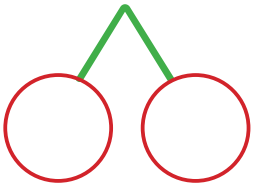

3 ＋ 8 ＝ □

⑤

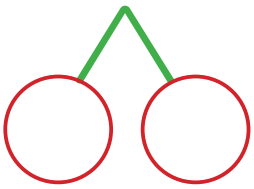

4 ＋ 9 ＝ □

⑥

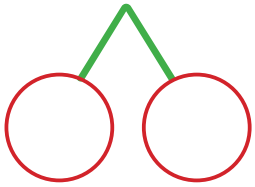

9 ＋ 6 ＝ □

⑦

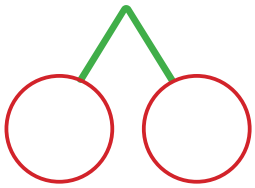

5 ＋ 8 ＝ □

⑧

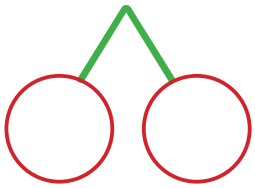

3 ＋ 9 ＝ □

⑨

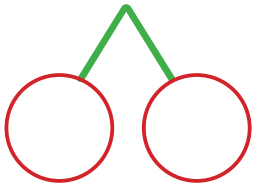

8 ＋ 6 ＝ □

⑩

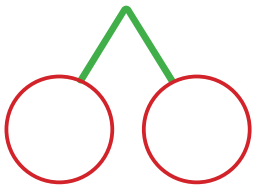

8 ＋ 3 ＝ □