月　　日

足し算

さくらんぼ計算（繰り上がりのある足し算）B

次の計算をしましょう。

① 9 ＋ 8 ＝ □

② 6 ＋ 6 ＝ □

③ 8 ＋ 6 ＝ □

④ 8 ＋ 8 ＝ □

⑤ 8 ＋ 4 ＝ □

⑥ 4 ＋ 8 ＝ □

⑦ 3 ＋ 8 ＝ □

⑧ 5 ＋ 9 ＝ □

⑨ 9 ＋ 9 ＝ □

⑩ 7 ＋ 5 ＝ □