月　　日

足し算

さくらんぼ計算（繰り上がりのある足し算）B

次の計算をしましょう。

① 3 ＋ 8 ＝ □

② 9 ＋ 2 ＝ □

③ 7 ＋ 9 ＝ □

④ 5 ＋ 7 ＝ □

⑤ 7 ＋ 7 ＝ □

⑥ 6 ＋ 8 ＝ □

⑦ 8 ＋ 4 ＝ □

⑧ 6 ＋ 7 ＝ □

⑨ 4 ＋ 7 ＝ □

⑩ 6 ＋ 5 ＝ □