月　　日

足し算

さくらんぼ計算（繰り上がりのある足し算）B

次の計算をしましょう。

① 7 ＋ 5 ＝ □

② 9 ＋ 3 ＝ □

③ 9 ＋ 7 ＝ □

④ 8 ＋ 3 ＝ □

⑤ 7 ＋ 9 ＝ □

⑥ 6 ＋ 6 ＝ □

⑦ 4 ＋ 9 ＝ □

⑧ 7 ＋ 8 ＝ □

⑨ 2 ＋ 9 ＝ □

⑩ 7 ＋ 4 ＝ □