月　　日

足し算

さくらんぼ計算（繰り上がりのある足し算）A

次の計算をしましょう。

① 6 ＋ 6 ＝

② 8 ＋ 5 ＝

③ 7 ＋ 5 ＝

④ 2 ＋ 9 ＝

⑤ 9 ＋ 8 ＝

⑥ 6 ＋ 8 ＝

⑦ 4 ＋ 8 ＝

⑧ 6 ＋ 7 ＝

⑨ 5 ＋ 8 ＝

⑩ 8 ＋ 9 ＝