月　　日

足し算

さくらんぼ計算（繰り上がりのある足し算）A

次の計算をしましょう。

① 5 ＋ 8 ＝ □

② 5 ＋ 9 ＝ □

③ 9 ＋ 9 ＝ □

④ 5 ＋ 6 ＝ □

⑤ 5 ＋ 8 ＝ □

⑥ 9 ＋ 6 ＝ □

⑦ 7 ＋ 8 ＝ □

⑧ 5 ＋ 7 ＝ □

⑨ 9 ＋ 2 ＝ □

⑩ 3 ＋ 9 ＝ □