月　　日

足し算

さくらんぼ計算（繰り上がりのある足し算）A

次の計算をしましょう。

① 3 ＋ 8 ＝ □

② 9 ＋ 8 ＝ □

③ 3 ＋ 9 ＝ □

④ 9 ＋ 3 ＝ □

⑤ 7 ＋ 4 ＝ □

⑥ 9 ＋ 4 ＝ □

⑦ 8 ＋ 8 ＝ □

⑧ 7 ＋ 8 ＝ □

⑨ 4 ＋ 9 ＝ □

⑩ 9 ＋ 2 ＝ □