月　　日

足し算

さくらんぼ計算（繰り上がりのある足し算）A

次の計算をしましょう。

① 4 ＋ 8 ＝ □

2　2

② 4 ＋ 9 ＝ □

3　1

③ 7 ＋ 9 ＝ □

6　1

④ 8 ＋ 5 ＝ □

3　5

⑤ 8 ＋ 9 ＝ □

7　1

⑥ 7 ＋ 5 ＝ □

2　5

⑦ 9 ＋ 6 ＝ □

5　4

⑧ 6 ＋ 8 ＝ □

4　2

⑨ 8 ＋ 6 ＝ □

4　4

⑩ 4 ＋ 7 ＝ □

1　3